Representar Números (J)

¿Qué número se muestra en cada grupo de bloques base diez?

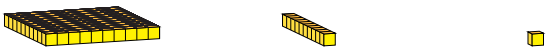

100 10 1

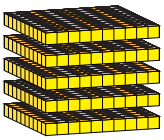

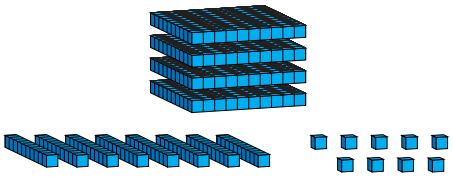

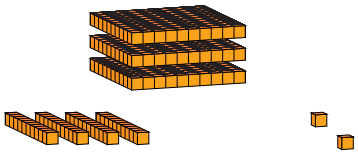

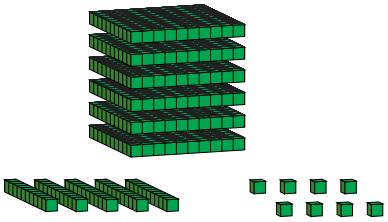

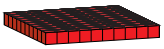

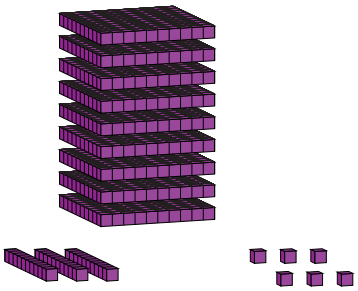

Representar Números (J) Respuestas

¿Qué número se muestra en cada grupo de bloques base diez?

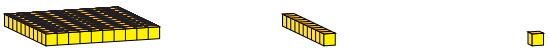

100 10 1

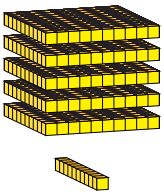

510

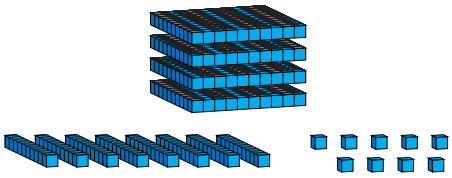

489

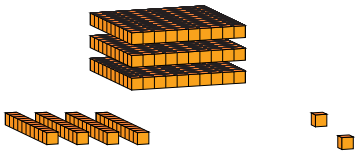

342

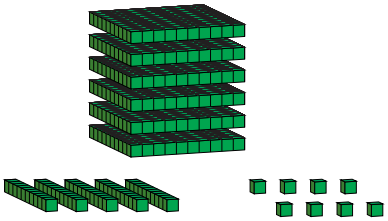

658

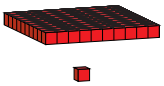

101

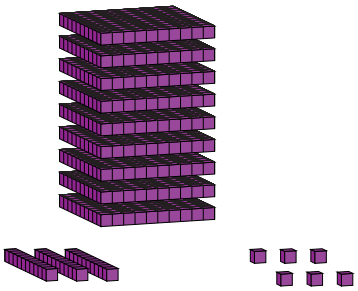

936