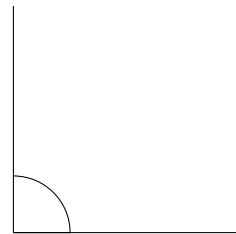
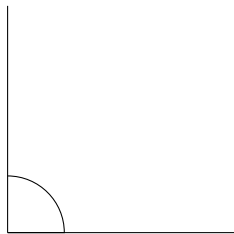
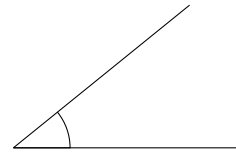
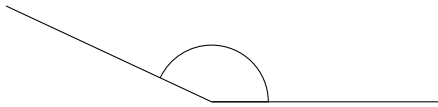
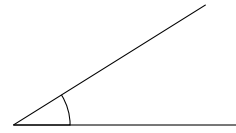
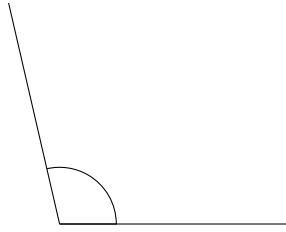


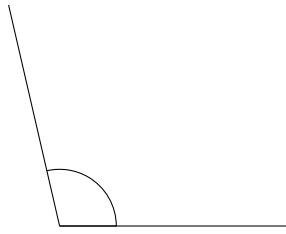
Clasificar Ángulos (H)

Clasifique cada ángulo como agudo, recto, u obtuso.

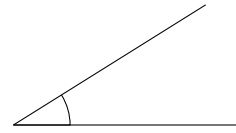


Clasificar Ángulos (H) Respuestas

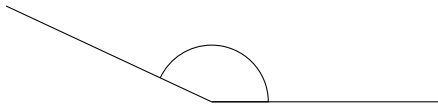
Clasifique cada ángulo como agudo, recto, u obtuso.



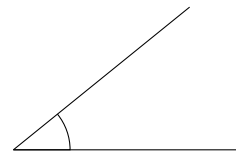
obtuso




agudo




obtuso



agudo



recto



recto