Representar Números (G)

¿Qué número se muestra en cada grupo de bloques base diez?

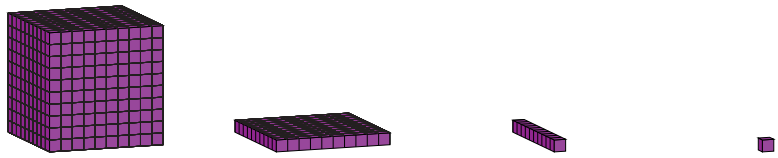

1000 100 10 1

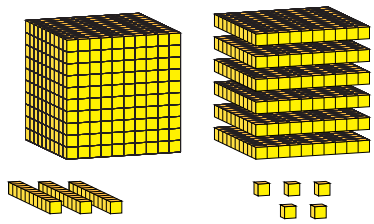

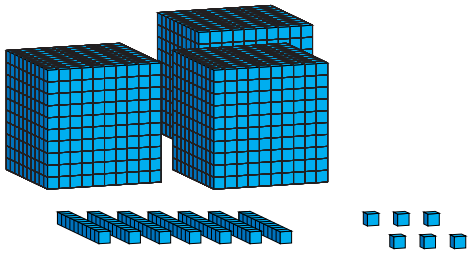

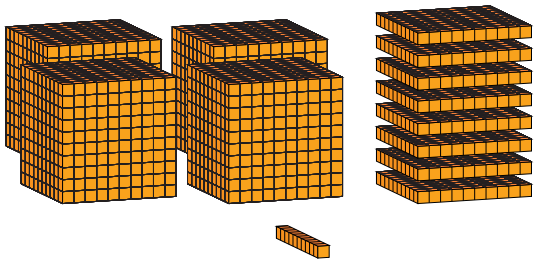

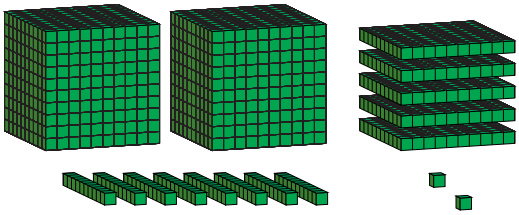

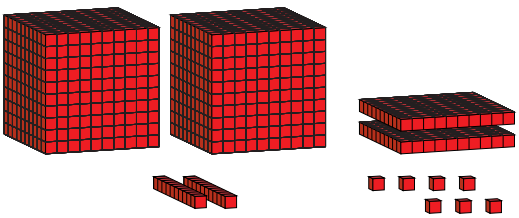

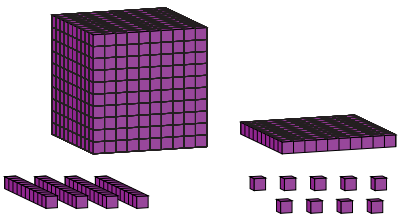

Representar Números (G) Respuestas

¿Qué número se muestra en cada grupo de bloques base diez?

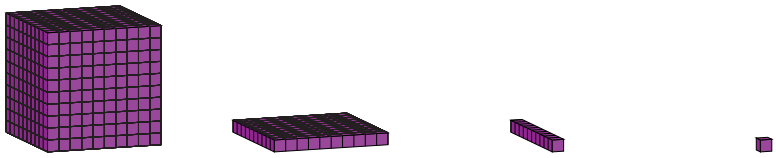

1000 100 10 1

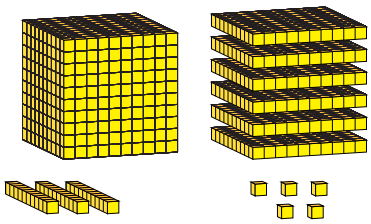

1635

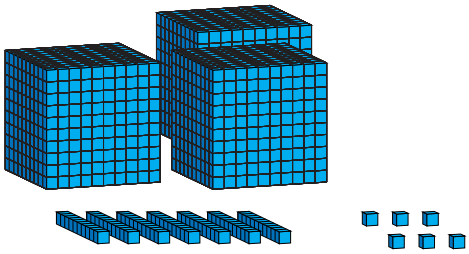

3076

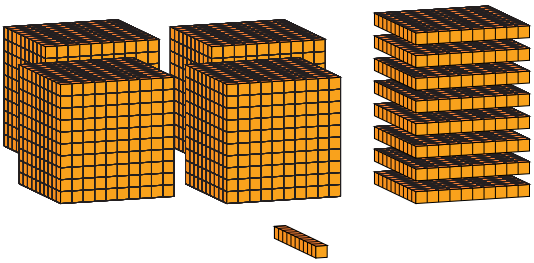

4810

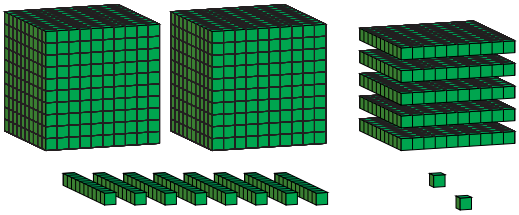

2582

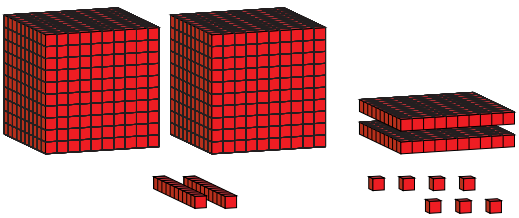

2227

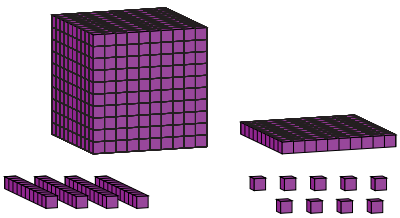

1149