Representar Números (I)

¿Qué número se muestra en cada grupo de bloques base diez?

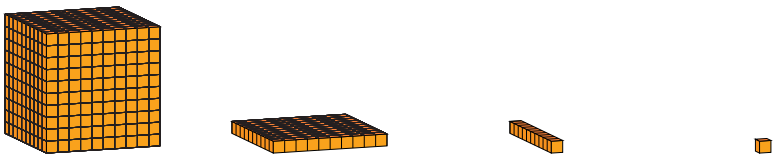

1000 100 10 1

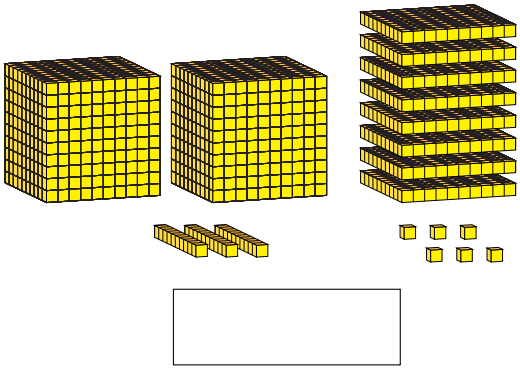

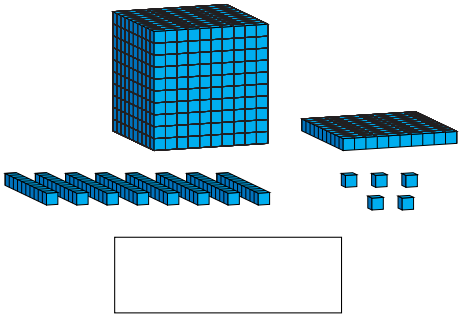

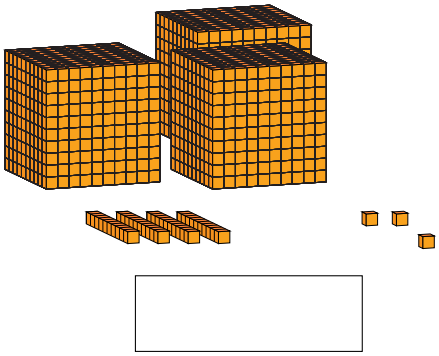

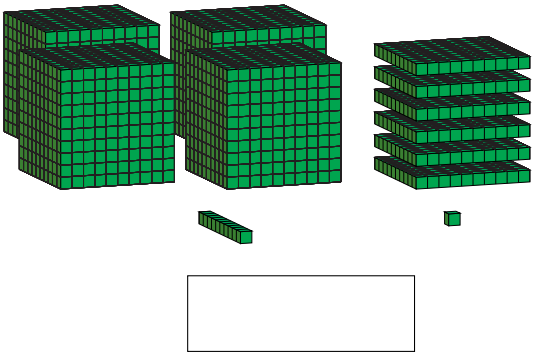

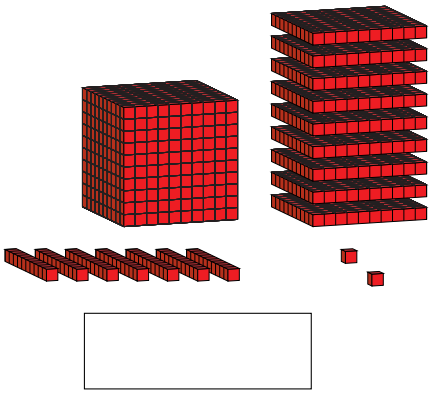

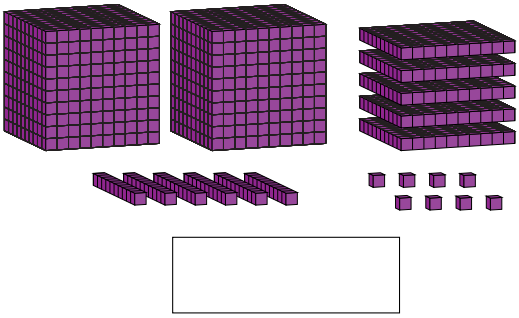

Representar Números (I) Respuestas

¿Qué número se muestra en cada grupo de bloques base diez?

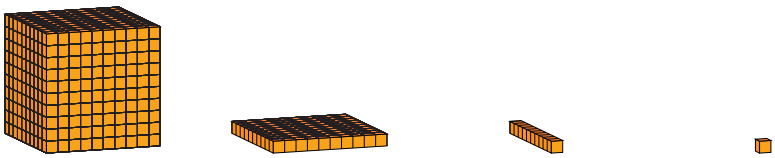

1000 100 10 1

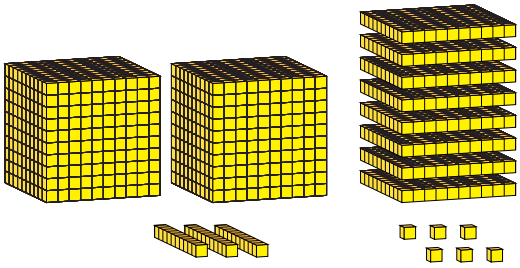

2836

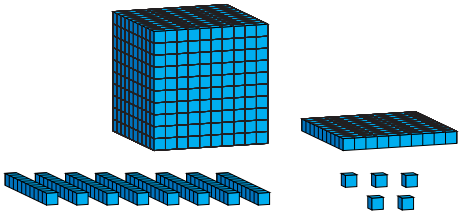

1185

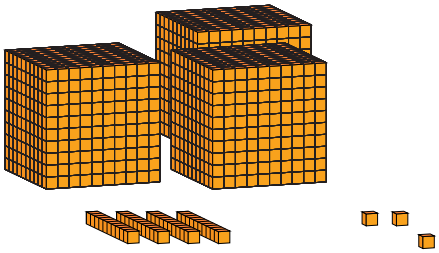

3043

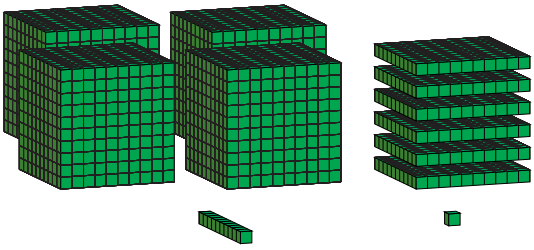

4611

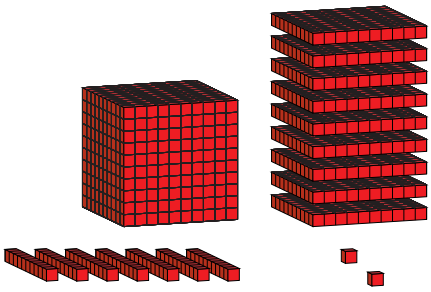

1972

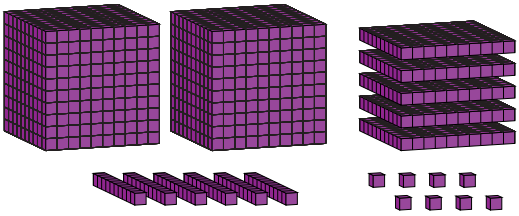

2568