Representar Números (A)

¿Qué número se muestra en cada grupo de bloques base diez?

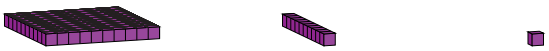

100 10 1

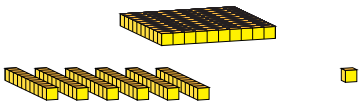

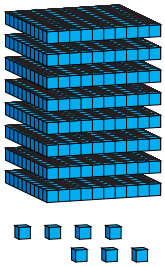

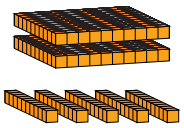

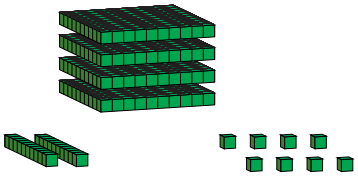

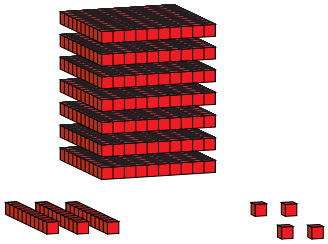

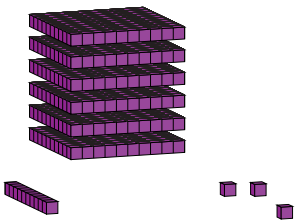

Representar Números (A) Respuestas

¿Qué número se muestra en cada grupo de bloques base diez?

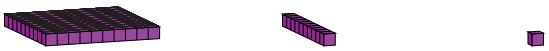

100 10 1

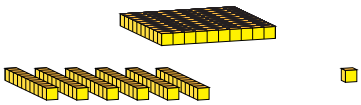

161

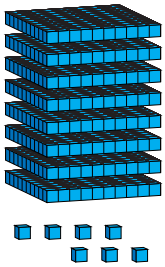

807

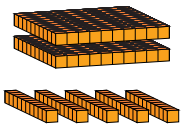

250

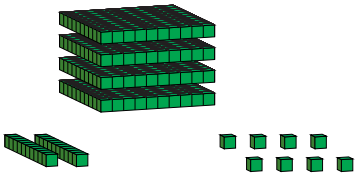

428

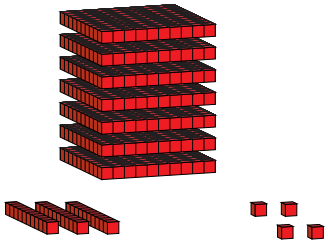

734

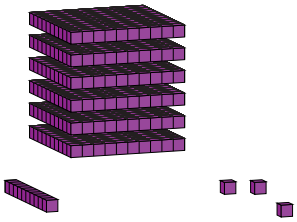

613