Representar Números (I)

¿Qué número se muestra en cada grupo de bloques base diez?

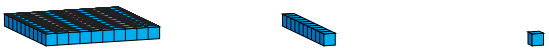

100 10 1

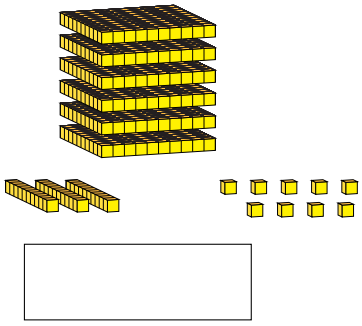

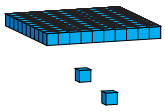

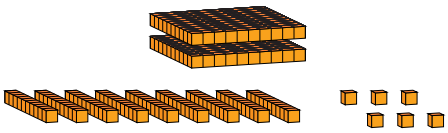

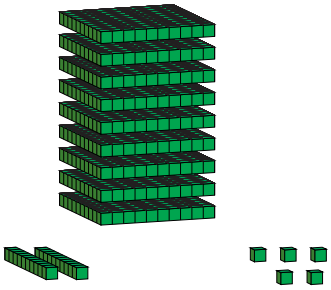

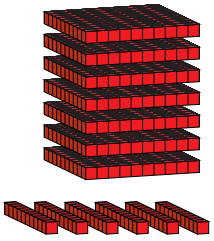

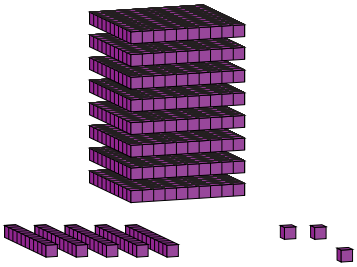

Representar Números (I) Respuestas

¿Qué número se muestra en cada grupo de bloques base diez?

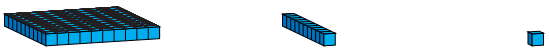

100 10 1

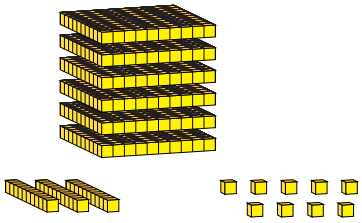

639

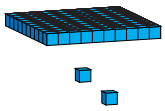

102

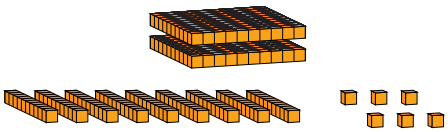

296

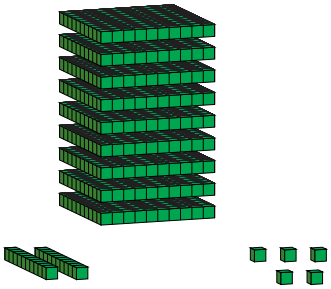

925

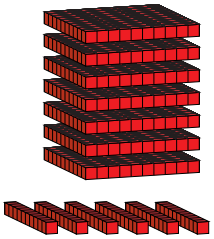

760

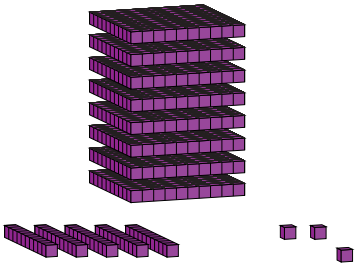

853