Colorear Fracciones (F)

Coloreen cada grupo de figuras para representar la fracción correspondiente.

1.

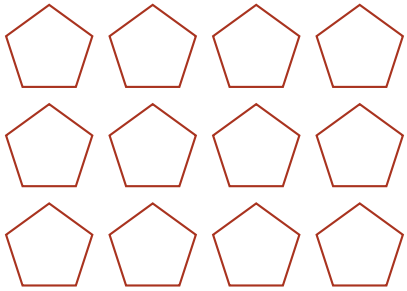

$\frac{1}{3}$

2.

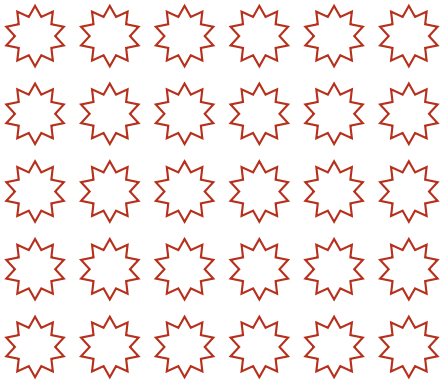

$\frac{2}{3}$

3.

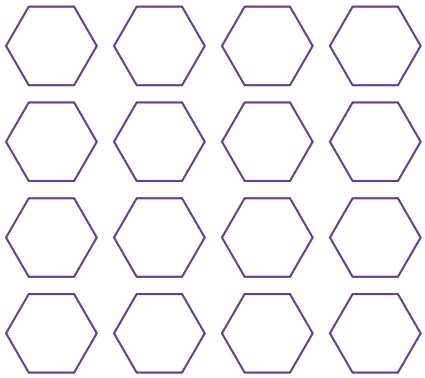

$\frac{1}{2}$

4.

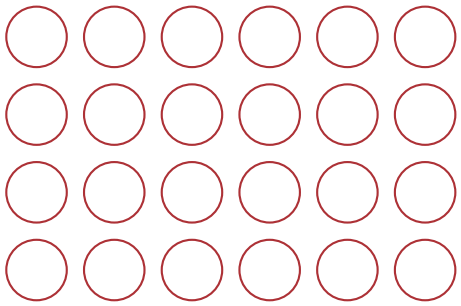

$\frac{1}{2}$

5.

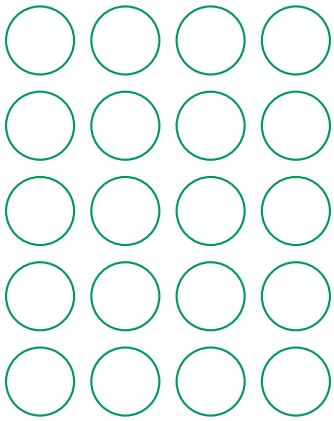

$\frac{3}{4}$

6.

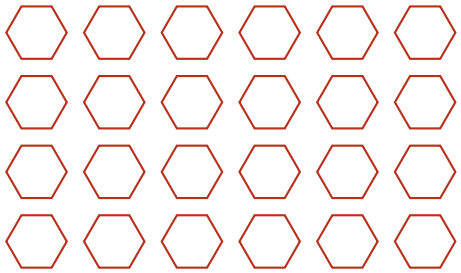

$\frac{1}{4}$

Colorear Fracciones (F) Respuestas

Coloreen cada grupo de figuras para representar la fracción correspondiente.

1.

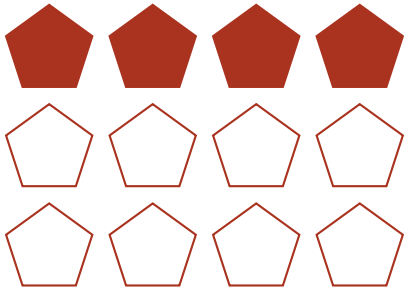

$\frac{1}{3}$

2.

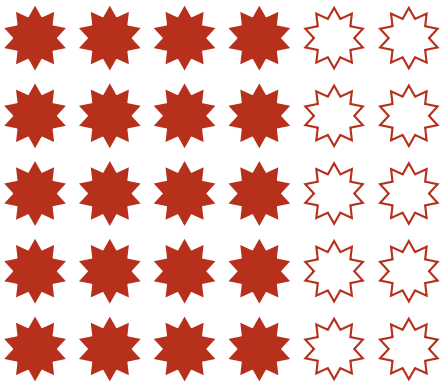

$\frac{2}{3}$

3.

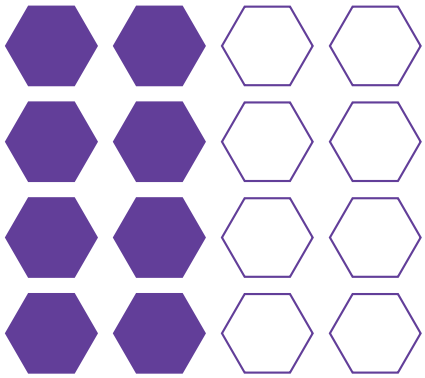

$\frac{1}{2}$

4.

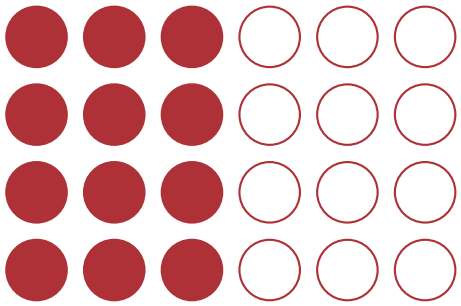

$\frac{1}{2}$

5.

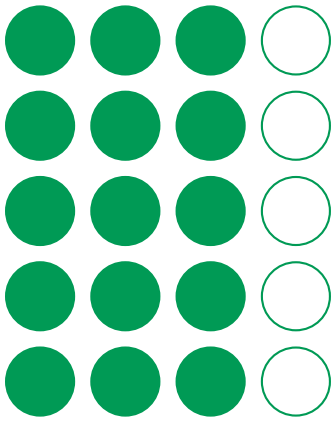

$\frac{3}{4}$

6.

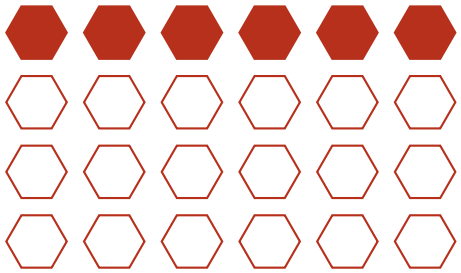

$\frac{1}{4}$