Proporciones de Verano (E)

Escriba cada proporción en números, y simplifique de ser necesario.

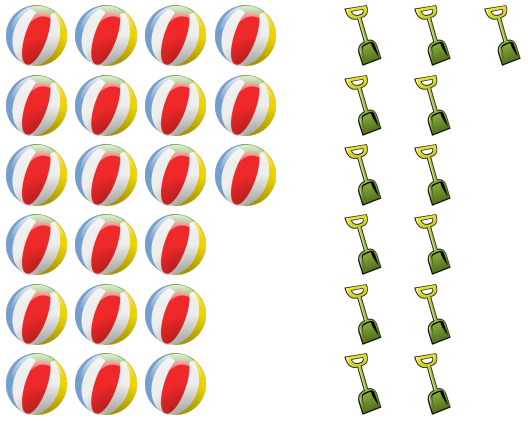

: =

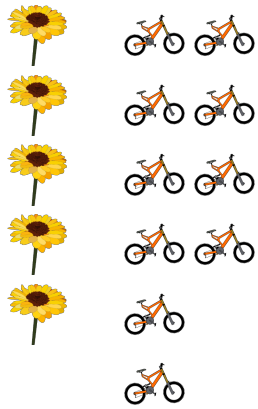

: =

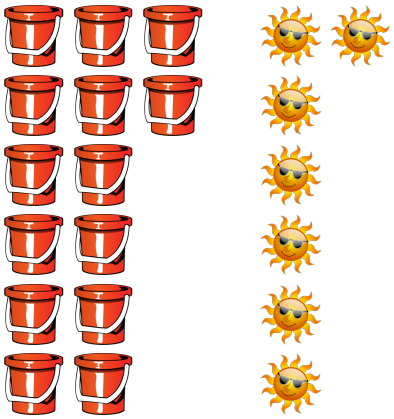

: =

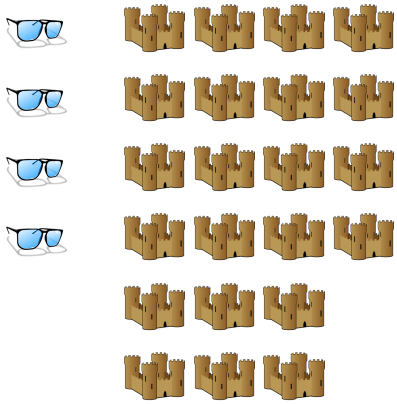

: =

Proporciones de Verano (E) Respuestas

Escriba cada proporción en números, y simplifique de ser necesario.

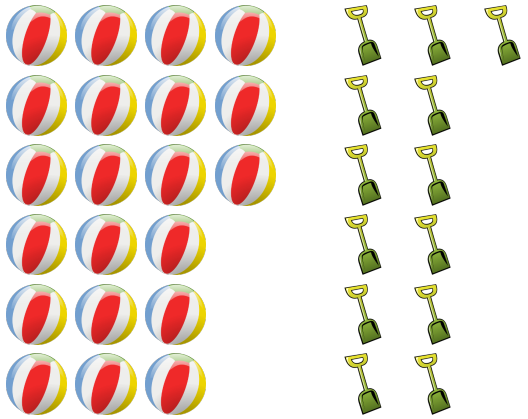

: = 21 : 13

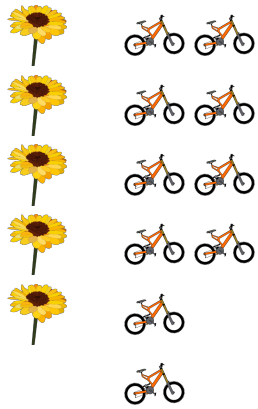

: = 5 : 10
= 1 : 2

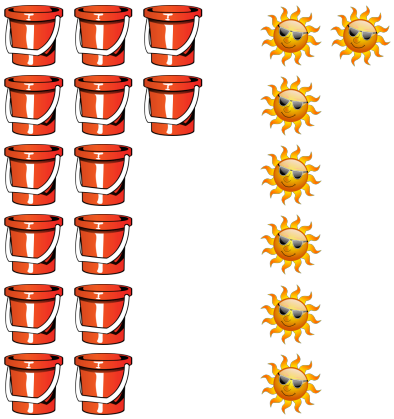

: = 14 : 7
= 2 : 1

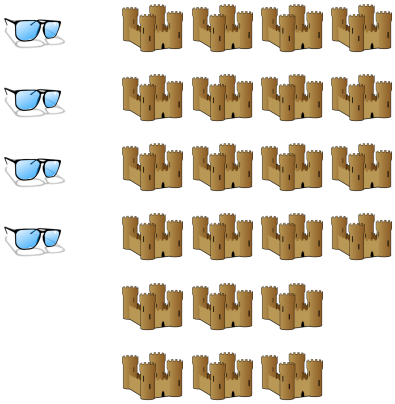

: = 4 : 22
= 2 : 11