Proporciones de Verano (G)

Escriba cada proporción en números, y simplifique de ser necesario.

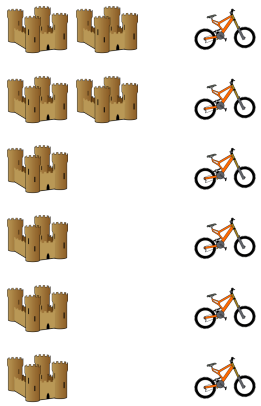

: =

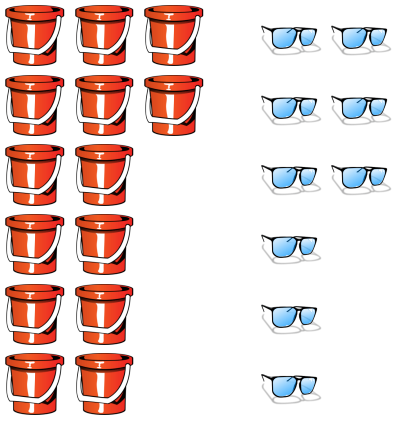

: =

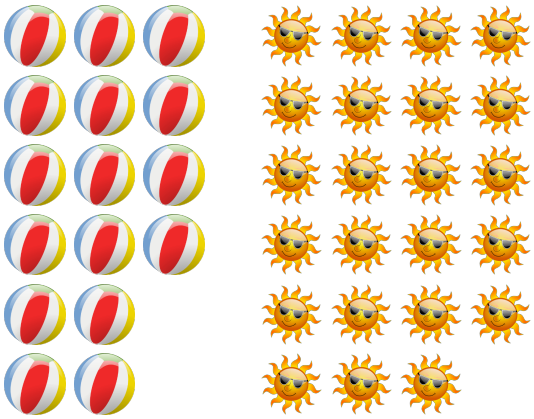

: =

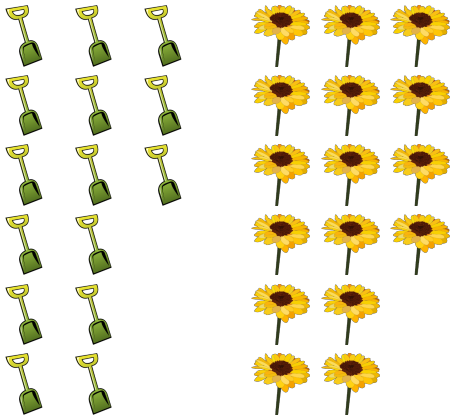

: =

Proporciones de Verano (G) Respuestas

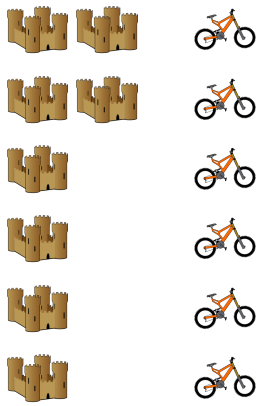

Escriba cada proporción en números, y simplifique de ser necesario.

: = 8 : 6
= 4 : 3

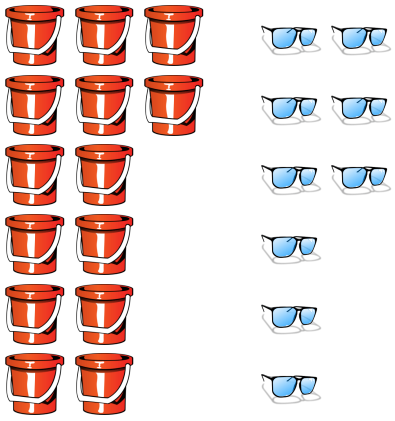

: = 14 : 9

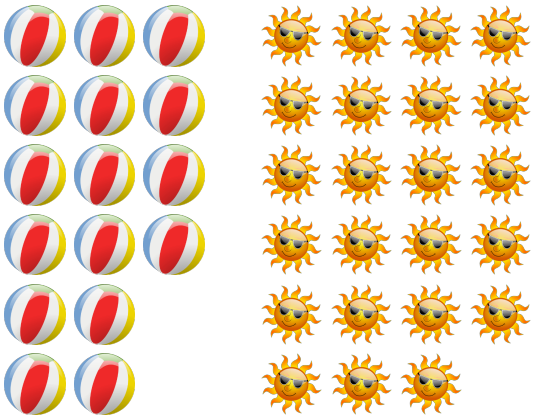

: = 16 : 23

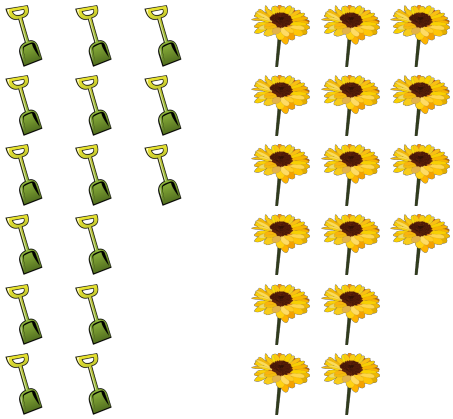

: = 15 : 16