Redondear Fracciones (A)

Nombre: _____ Fecha: _____

Redondee cada fracción hasta el entero más cercano. Redondee por exceso.

1.

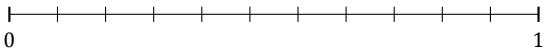

$\frac{5}{11} \simeq$

2.

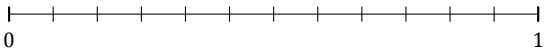

$\frac{2}{12} \simeq$

3.

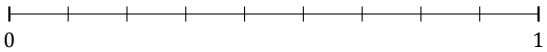

$\frac{3}{9} \simeq$

4.

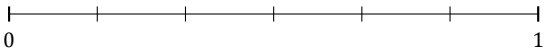

$\frac{1}{6} \simeq$

5.

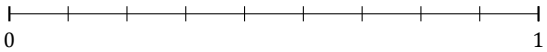

$\frac{7}{9} \simeq$

6.

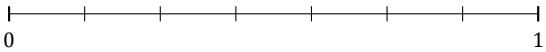

$\frac{1}{7} \simeq$

7.

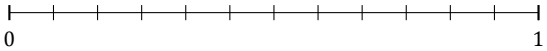

$\frac{6}{12} \simeq$

8.

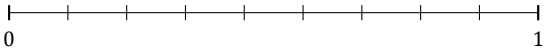

$\frac{2}{9} \simeq$

9.

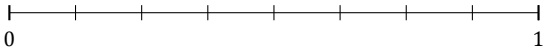

$\frac{5}{8} \simeq$

10.

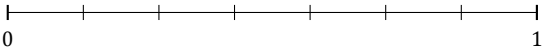

$\frac{4}{7} \simeq$

11.

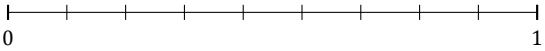

$\frac{6}{9} \simeq$

12.

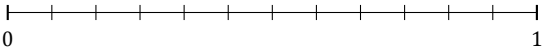

$\frac{5}{12} \simeq$

13.

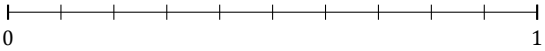

$\frac{8}{10} \simeq$

14.

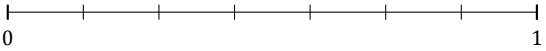

$\frac{2}{7} \simeq$

15.

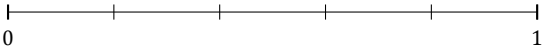

$\frac{2}{5} \simeq$

16.

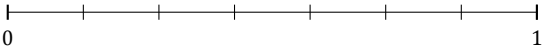

$\frac{5}{7} \simeq$

17.

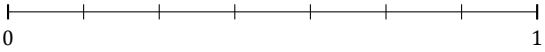

$\frac{6}{7} \simeq$

18.

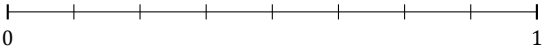

$\frac{2}{8} \simeq$

19.

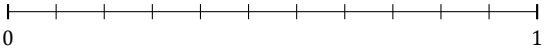

$\frac{8}{11} \simeq$

20.

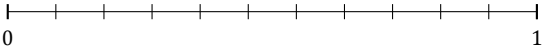

$\frac{10}{11} \simeq$

Redondear Fracciones (A) Respuestas

Nombre: _____ Fecha: _____

Redondee cada fracción hasta el entero más cercano. Redondee por exceso.

1.

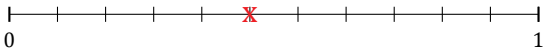

$\frac{5}{11} \simeq 0$

2.

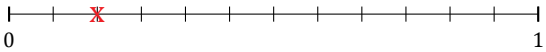

$\frac{2}{12} \simeq 0$

3.

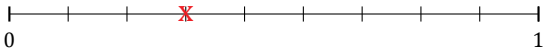

$\frac{3}{9} \simeq 0$

4.

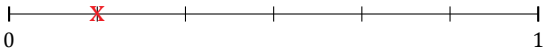

$\frac{1}{6} \simeq 0$

5.

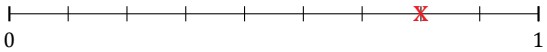

$\frac{7}{9} \simeq 1$

6.

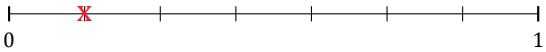

$\frac{1}{7} \simeq 0$

7.

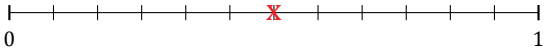

$\frac{6}{12} \simeq 1$

8.

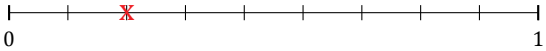

$\frac{2}{9} \simeq 0$

9.

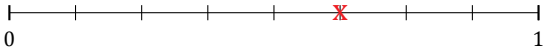

$\frac{5}{8} \simeq 1$

10.

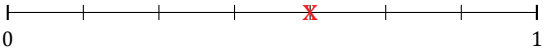

$\frac{4}{7} \simeq 1$

11.

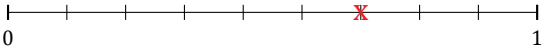

$\frac{6}{9} \simeq 1$

12.

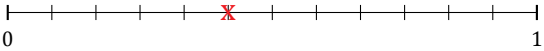

$\frac{5}{12} \simeq 0$

13.

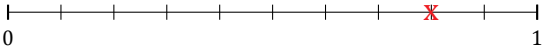

$\frac{8}{10} \simeq 1$

14.

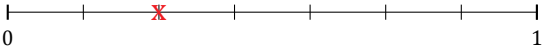

$\frac{2}{7} \simeq 0$

15.

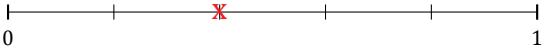

$\frac{2}{5} \simeq 0$

16.

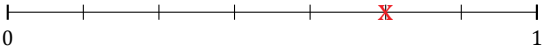

$\frac{5}{7} \simeq 1$

17.

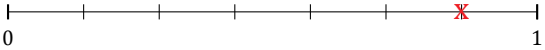

$\frac{6}{7} \simeq 1$

18.

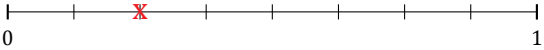

$\frac{2}{8} \simeq 0$

19.

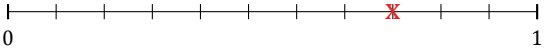

$\frac{8}{11} \simeq 1$

20.

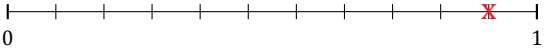

$\frac{10}{11} \simeq 1$

Redondear Fracciones (B)

Nombre: _____ Fecha: _____

Redondee cada fracción hasta el entero más cercano. Redondee por exceso.

1.

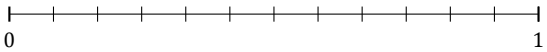

$\frac{8}{12} \simeq$

2.

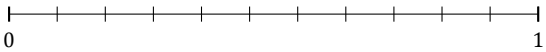

$\frac{8}{11} \simeq$

3.

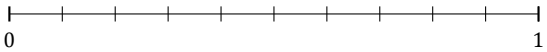

$\frac{7}{10} \simeq$

4.

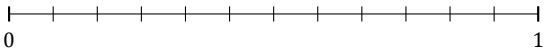

$\frac{11}{12} \simeq$

5.

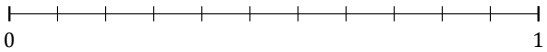

$\frac{10}{11} \simeq$

6.

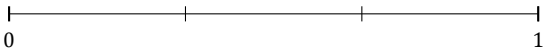

$\frac{1}{3} \simeq$

7.

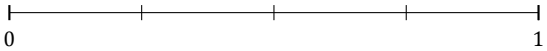

$\frac{1}{4} \simeq$

8.

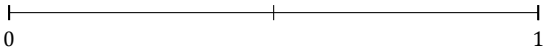

$\frac{1}{2} \simeq$

9.

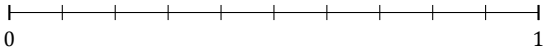

$\frac{9}{10} \simeq$

10.

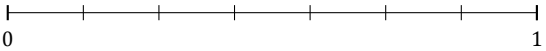

$\frac{5}{7} \simeq$

11.

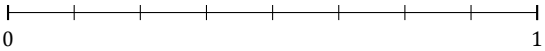

$\frac{5}{8} \simeq$

12.

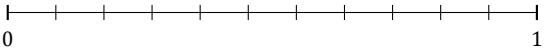

$\frac{5}{11} \simeq$

13.

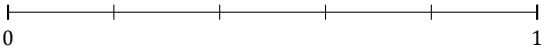

$\frac{2}{5} \simeq$

14.

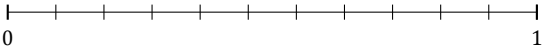

$\frac{3}{11} \simeq$

15.

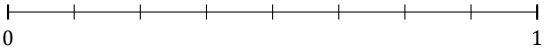

$\frac{4}{8} \simeq$

16.

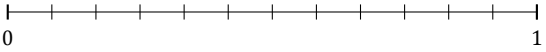

$\frac{1}{12} \simeq$

17.

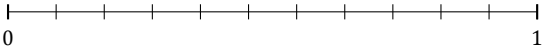

$\frac{6}{11} \simeq$

18.

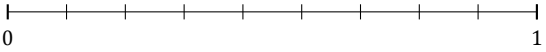

$\frac{4}{9} \simeq$

19.

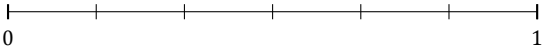

$\frac{3}{6} \simeq$

20.

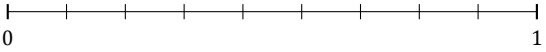

$\frac{7}{9} \simeq$

Redondear Fracciones (B) Respuestas

Nombre: _____ Fecha: _____

Redondee cada fracción hasta el entero más cercano. Redondee por exceso.

1.

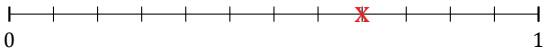

$\frac{8}{12} \simeq 1$

2.

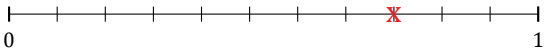

$\frac{8}{11} \simeq 1$

3.

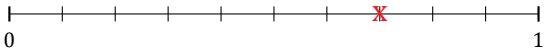

$\frac{7}{10} \simeq 1$

4.

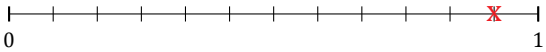

$\frac{11}{12} \simeq 1$

5.

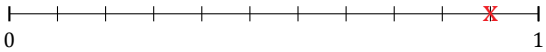

$\frac{10}{11} \simeq 1$

6.

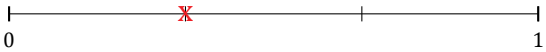

$\frac{1}{3} \simeq 0$

7.

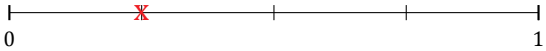

$\frac{1}{4} \simeq 0$

8.

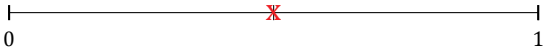

$\frac{1}{2} \simeq 1$

9.

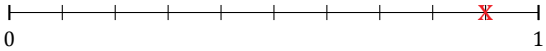

$\frac{9}{10} \simeq 1$

10.

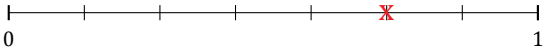

$\frac{5}{7} \simeq 1$

11.

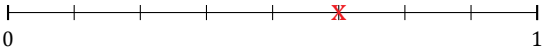

$\frac{5}{8} \simeq 1$

12.

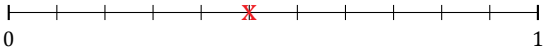

$\frac{5}{11} \simeq 0$

13.

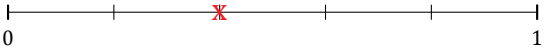

$\frac{2}{5} \simeq 0$

14.

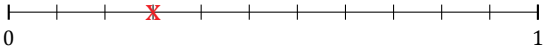

$\frac{3}{11} \simeq 0$

15.

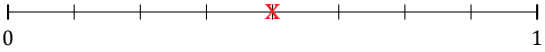

$\frac{4}{8} \simeq 1$

16.

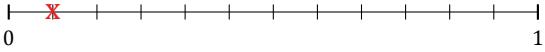

$\frac{1}{12} \simeq 0$

17.

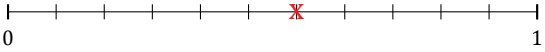

$\frac{6}{11} \simeq 1$

18.

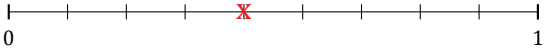

$\frac{4}{9} \simeq 0$

19.

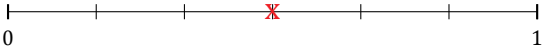

$\frac{3}{6} \simeq 1$

20.

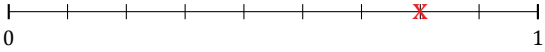

$\frac{7}{9} \simeq 1$

Redondear Fracciones (C)

Nombre: _____ Fecha: _____

Redondee cada fracción hasta el entero más cercano. Redondee por exceso.

1.

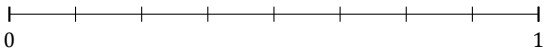

$\frac{2}{8} \simeq$

2.

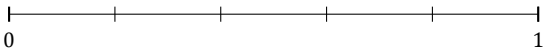

$\frac{2}{5} \simeq$

3.

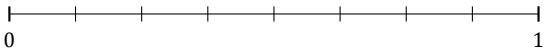

$\frac{4}{8} \simeq$

4.

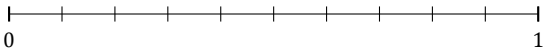

$\frac{1}{10} \simeq$

5.

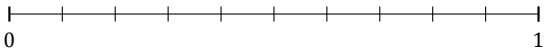

$\frac{5}{10} \simeq$

6.

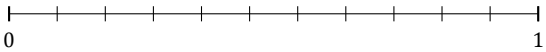

$\frac{1}{11} \simeq$

7.

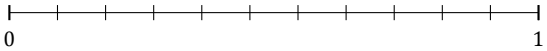

$\frac{2}{11} \simeq$

8.

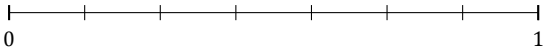

$\frac{4}{7} \simeq$

9.

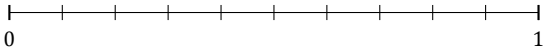

$\frac{3}{10} \simeq$

10.

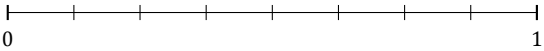

$\frac{1}{8} \simeq$

11.

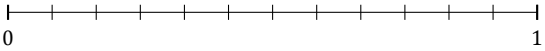

$\frac{8}{12} \simeq$

12.

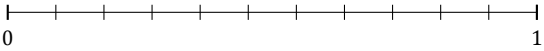

$\frac{8}{11} \simeq$

13.

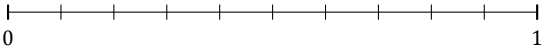

$\frac{7}{10} \simeq$

14.

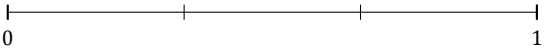

$\frac{2}{3} \simeq$

15.

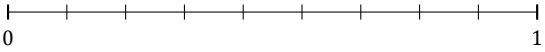

$\frac{2}{9} \simeq$

16.

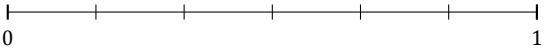

$\frac{2}{6} \simeq$

17.

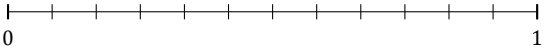

$\frac{7}{12} \simeq$

18.

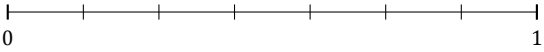

$\frac{5}{7} \simeq$

19.

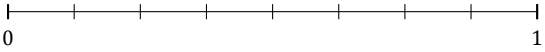

$\frac{7}{8} \simeq$

20.

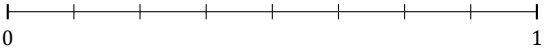

$\frac{6}{8} \simeq$

Redondear Fracciones (C) Respuestas

Nombre: _____ Fecha: _____

Redondee cada fracción hasta el entero más cercano. Redondee por exceso.

1.

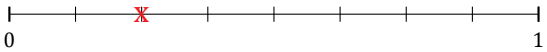

$\frac{2}{8} \simeq 0$

2.

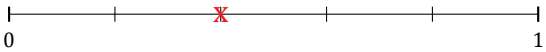

$\frac{2}{5} \simeq 0$

3.

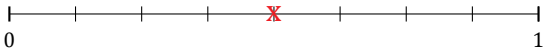

$\frac{4}{8} \simeq 1$

4.

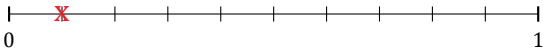

$\frac{1}{10} \simeq 0$

5.

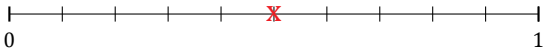

$\frac{5}{10} \simeq 1$

6.

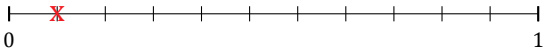

$\frac{1}{11} \simeq 0$

7.

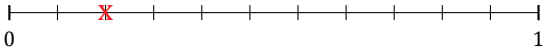

$\frac{2}{11} \simeq 0$

8.

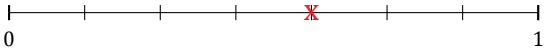

$\frac{4}{7} \simeq 1$

9.

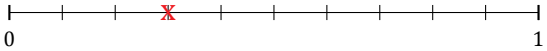

$\frac{3}{10} \simeq 0$

10.

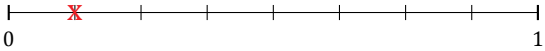

$\frac{1}{8} \simeq 0$

11.

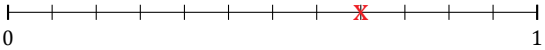

$\frac{8}{12} \simeq 1$

12.

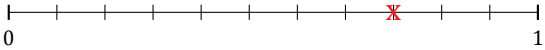

$\frac{8}{11} \simeq 1$

13.

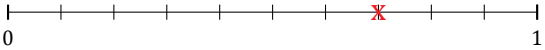

$\frac{7}{10} \simeq 1$

14.

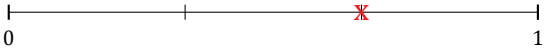

$\frac{2}{3} \simeq 1$

15.

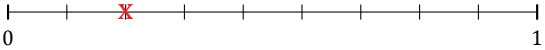

$\frac{2}{9} \simeq 0$

16.

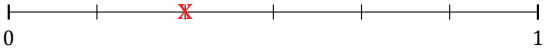

$\frac{2}{6} \simeq 0$

17.

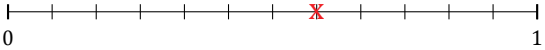

$\frac{7}{12} \simeq 1$

18.

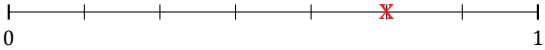

$\frac{5}{7} \simeq 1$

19.

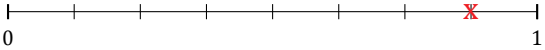

$\frac{7}{8} \simeq 1$

20.

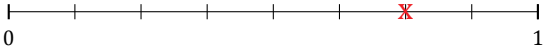

$\frac{6}{8} \simeq 1$

Redondear Fracciones (D)

Nombre: _____ Fecha: _____

Redondee cada fracción hasta el entero más cercano. Redondee por exceso.

1.

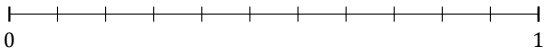

$\frac{9}{11} \simeq$

2.

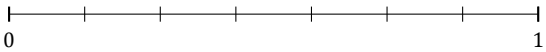

$\frac{2}{7} \simeq$

3.

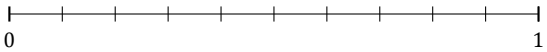

$\frac{1}{10} \simeq$

4.

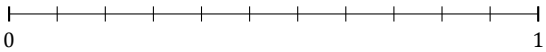

$\frac{2}{11} \simeq$

5.

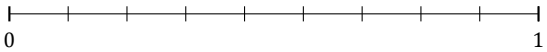

$\frac{1}{9} \simeq$

6.

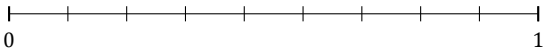

$\frac{7}{9} \simeq$

7.

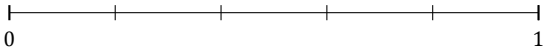

$\frac{3}{5} \simeq$

8.

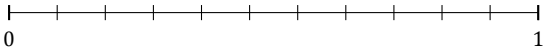

$\frac{4}{11} \simeq$

9.

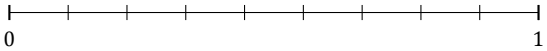

$\frac{8}{9} \simeq$

10.

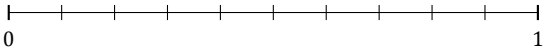

$\frac{8}{10} \simeq$

11.

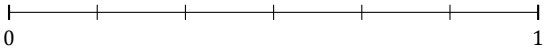

$\frac{4}{6} \simeq$

12.

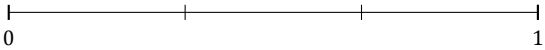

$\frac{2}{3} \simeq$

13.

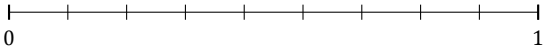

$\frac{6}{9} \simeq$

14.

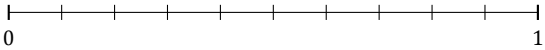

$\frac{5}{10} \simeq$

15.

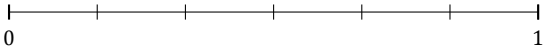

$\frac{1}{6} \simeq$

16.

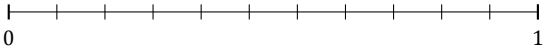

$\frac{7}{11} \simeq$

17.

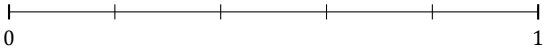

$\frac{1}{5} \simeq$

18.

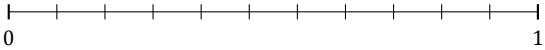

$\frac{10}{11} \simeq$

19.

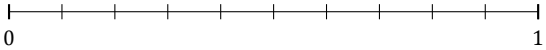

$\frac{6}{10} \simeq$

20.

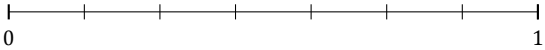

$\frac{5}{7} \simeq$

Redondear Fracciones (D) Respuestas

Nombre: _____ Fecha: _____

Redondee cada fracción hasta el entero más cercano. Redondee por exceso.

1.

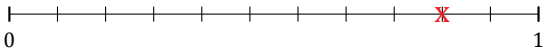

$\frac{9}{11} \simeq 1$

2.

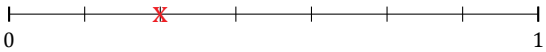

$\frac{2}{7} \simeq 0$

3.

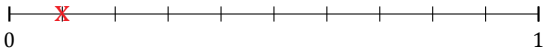

$\frac{1}{10} \simeq 0$

4.

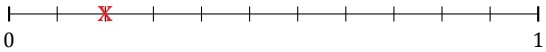

$\frac{2}{11} \simeq 0$

5.

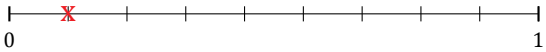

$\frac{1}{9} \simeq 0$

6.

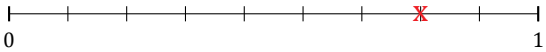

$\frac{7}{9} \simeq 1$

7.

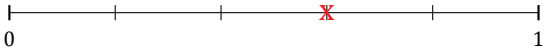

$\frac{3}{5} \simeq 1$

8.

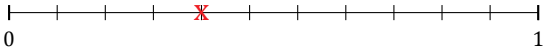

$\frac{4}{11} \simeq 0$

9.

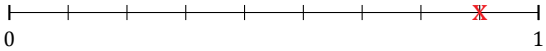

$\frac{8}{9} \simeq 1$

10.

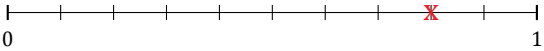

$\frac{8}{10} \simeq 1$

11.

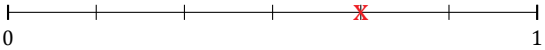

$\frac{4}{6} \simeq 1$

12.

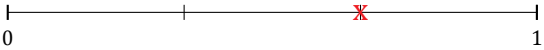

$\frac{2}{3} \simeq 1$

13.

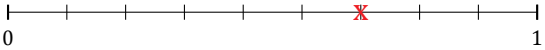

$\frac{6}{9} \simeq 1$

14.

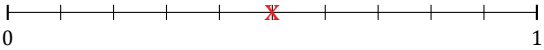

$\frac{5}{10} \simeq 1$

15.

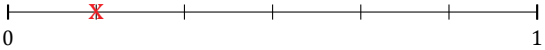

$\frac{1}{6} \simeq 0$

16.

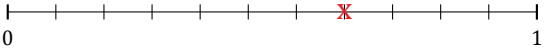

$\frac{7}{11} \simeq 1$

17.

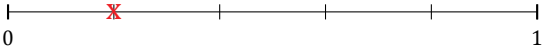

$\frac{1}{5} \simeq 0$

18.

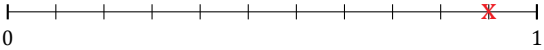

$\frac{10}{11} \simeq 1$

19.

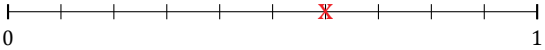

$\frac{6}{10} \simeq 1$

20.

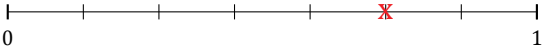

$\frac{5}{7} \simeq 1$

Redondear Fracciones (E)

Nombre: _____ Fecha: _____

Redondee cada fracción hasta el entero más cercano. Redondee por exceso.

1.

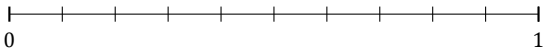

$\frac{4}{10} \simeq$

2.

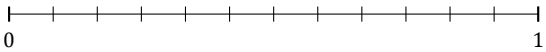

$\frac{4}{12} \simeq$

3.

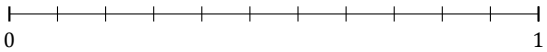

$\frac{9}{11} \simeq$

4.

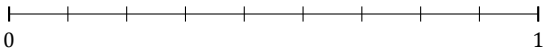

$\frac{3}{9} \simeq$

5.

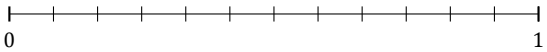

$\frac{5}{12} \simeq$

6.

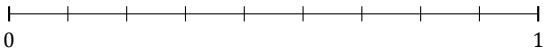

$\frac{1}{9} \simeq$

7.

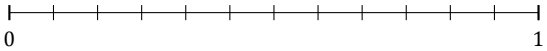

$\frac{6}{12} \simeq$

8.

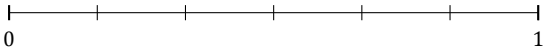

$\frac{3}{6} \simeq$

9.

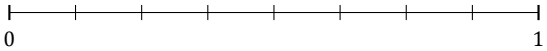

$\frac{3}{8} \simeq$

10.

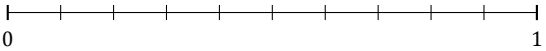

$\frac{9}{10} \simeq$

11.

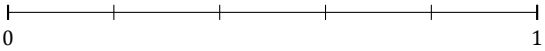

$\frac{1}{5} \simeq$

12.

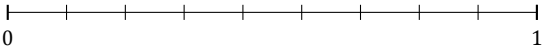

$\frac{6}{9} \simeq$

13.

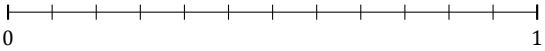

$\frac{3}{12} \simeq$

14.

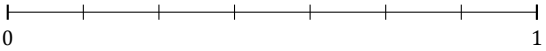

$\frac{6}{7} \simeq$

15.

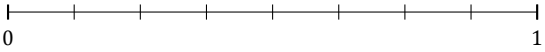

$\frac{2}{8} \simeq$

16.

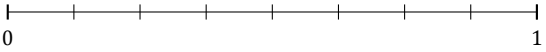

$\frac{7}{8} \simeq$

17.

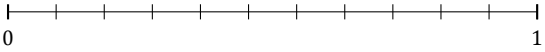

$\frac{6}{11} \simeq$

18.

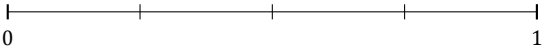

$\frac{1}{4} \simeq$

19.

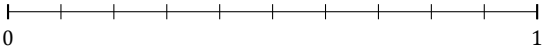

$\frac{2}{10} \simeq$

20.

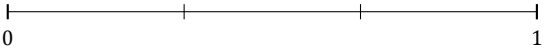

$\frac{1}{3} \simeq$

Redondear Fracciones (E) Respuestas

Nombre: _____ Fecha: _____

Redondee cada fracción hasta el entero más cercano. Redondee por exceso.

1.

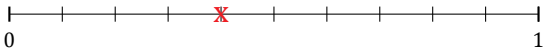

$\frac{4}{10} \simeq 0$

2.

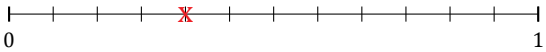

$\frac{4}{12} \simeq 0$

3.

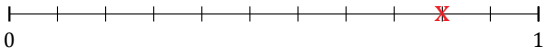

$\frac{9}{11} \simeq 1$

4.

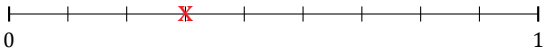

$\frac{3}{9} \simeq 0$

5.

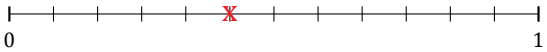

$\frac{5}{12} \simeq 0$

6.

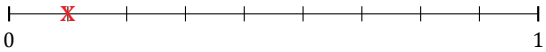

$\frac{1}{9} \simeq 0$

7.

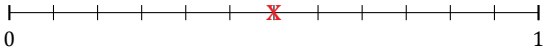

$\frac{6}{12} \simeq 1$

8.

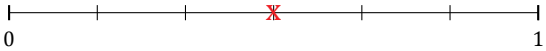

$\frac{3}{6} \simeq 1$

9.

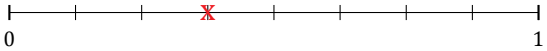

$\frac{3}{8} \simeq 0$

10.

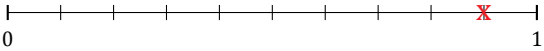

$\frac{9}{10} \simeq 1$

11.

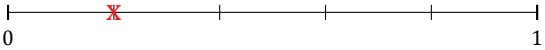

$\frac{1}{5} \simeq 0$

12.

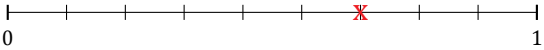

$\frac{6}{9} \simeq 1$

13.

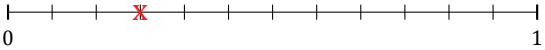

$\frac{3}{12} \simeq 0$

14.

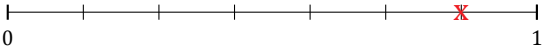

$\frac{6}{7} \simeq 1$

15.

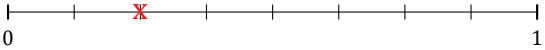

$\frac{2}{8} \simeq 0$

16.

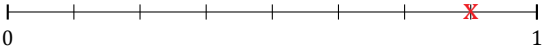

$\frac{7}{8} \simeq 1$

17.

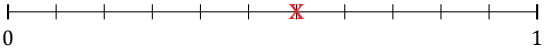

$\frac{6}{11} \simeq 1$

18.

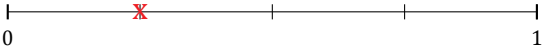

$\frac{1}{4} \simeq 0$

19.

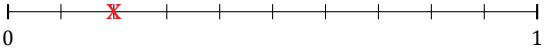

$\frac{2}{10} \simeq 0$

20.

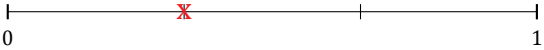

$\frac{1}{3} \simeq 0$

Redondear Fracciones (F)

Nombre: _____ Fecha: _____

Redondee cada fracción hasta el entero más cercano. Redondee por exceso.

1.

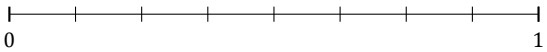

$\frac{2}{8} \simeq$

2.

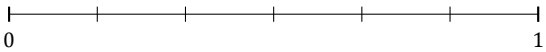

$\frac{1}{6} \simeq$

3.

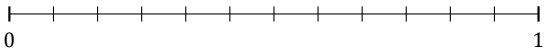

$\frac{9}{12} \simeq$

4.

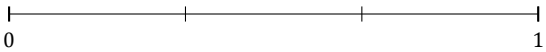

$\frac{1}{3} \simeq$

5.

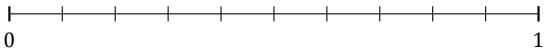

$\frac{1}{10} \simeq$

6.

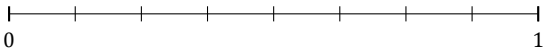

$\frac{6}{8} \simeq$

7.

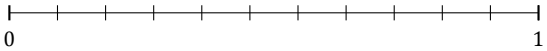

$\frac{5}{11} \simeq$

8.

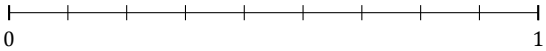

$\frac{2}{9} \simeq$

9.

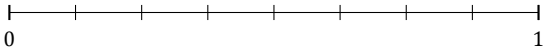

$\frac{4}{8} \simeq$

10.

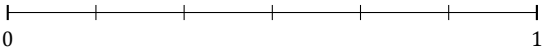

$\frac{2}{6} \simeq$

11.

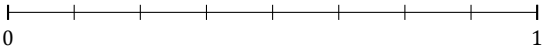

$\frac{3}{8} \simeq$

12.

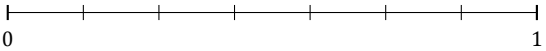

$\frac{5}{7} \simeq$

13.

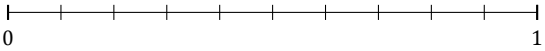

$\frac{5}{10} \simeq$

14.

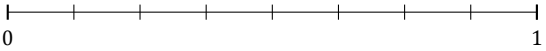

$\frac{7}{8} \simeq$

15.

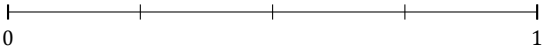

$\frac{1}{4} \simeq$

16.

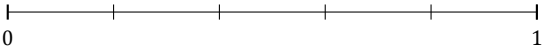

$\frac{3}{5} \simeq$

17.

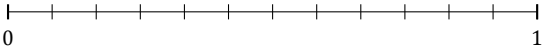

$\frac{11}{12} \simeq$

18.

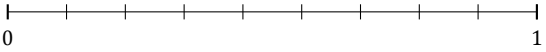

$\frac{4}{9} \simeq$

19.

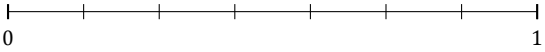

$\frac{4}{7} \simeq$

20.

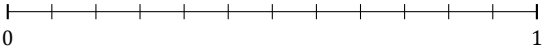

$\frac{8}{12} \simeq$

Redondear Fracciones (F) Respuestas

Nombre: _____ Fecha: _____

Redondee cada fracción hasta el entero más cercano. Redondee por exceso.

1.

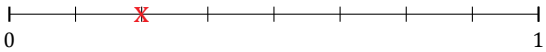

$\frac{2}{8} \simeq 0$

2.

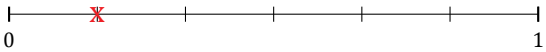

$\frac{1}{6} \simeq 0$

3.

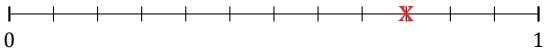

$\frac{9}{12} \simeq 1$

4.

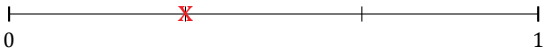

$\frac{1}{3} \simeq 0$

5.

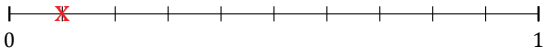

$\frac{1}{10} \simeq 0$

6.

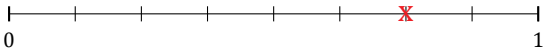

$\frac{6}{8} \simeq 1$

7.

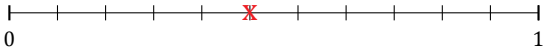

$\frac{5}{11} \simeq 0$

8.

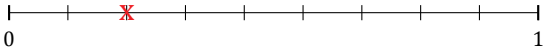

$\frac{2}{9} \simeq 0$

9.

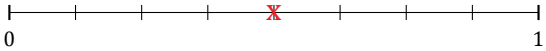

$\frac{4}{8} \simeq 1$

10.

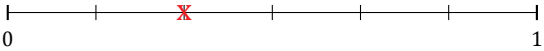

$\frac{2}{6} \simeq 0$

11.

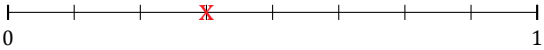

$\frac{3}{8} \simeq 0$

12.

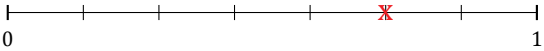

$\frac{5}{7} \simeq 1$

13.

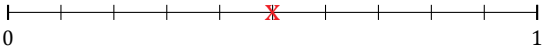

$\frac{5}{10} \simeq 1$

14.

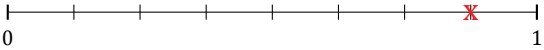

$\frac{7}{8} \simeq 1$

15.

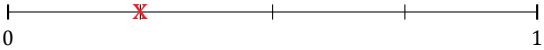

$\frac{1}{4} \simeq 0$

16.

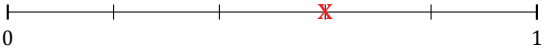

$\frac{3}{5} \simeq 1$

17.

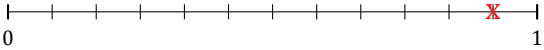

$\frac{11}{12} \simeq 1$

18.

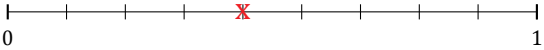

$\frac{4}{9} \simeq 0$

19.

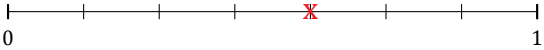

$\frac{4}{7} \simeq 1$

20.

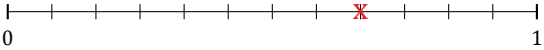

$\frac{8}{12} \simeq 1$

Redondear Fracciones (G)

Nombre: _____ Fecha: _____

Redondee cada fracción hasta el entero más cercano. Redondee por exceso.

1.

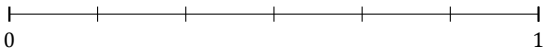

$\frac{4}{6} \simeq$

2.

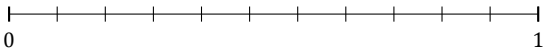

$\frac{4}{11} \simeq$

3.

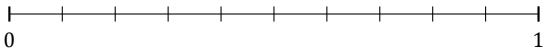

$\frac{3}{10} \simeq$

4.

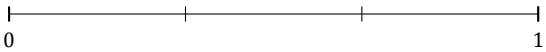

$\frac{1}{3} \simeq$

5.

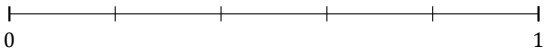

$\frac{3}{5} \simeq$

6.

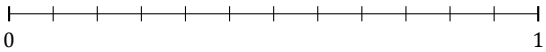

$\frac{11}{12} \simeq$

7.

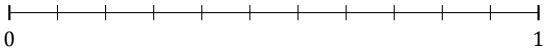

$\frac{6}{11} \simeq$

8.

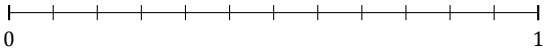

$\frac{1}{12} \simeq$

9.

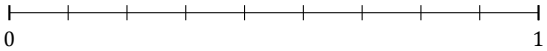

$\frac{5}{9} \simeq$

10.

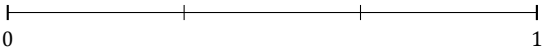

$\frac{2}{3} \simeq$

11.

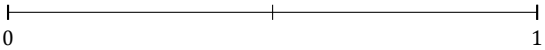

$\frac{1}{2} \simeq$

12.

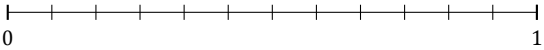

$\frac{8}{12} \simeq$

13.

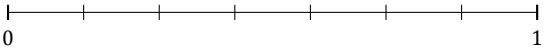

$\frac{5}{7} \simeq$

14.

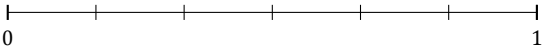

$\frac{5}{6} \simeq$

15.

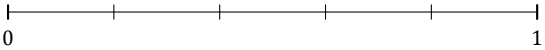

$\frac{4}{5} \simeq$

16.

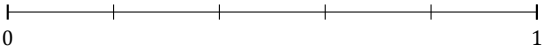

$\frac{1}{5} \simeq$

17.

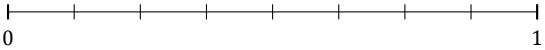

$\frac{2}{8} \simeq$

18.

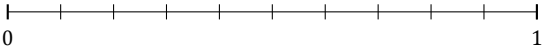

$\frac{4}{10} \simeq$

19.

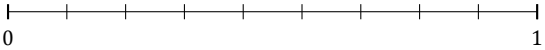

$\frac{6}{9} \simeq$

20.

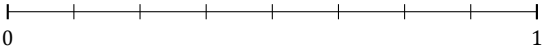

$\frac{1}{8} \simeq$

Redondear Fracciones (G) Respuestas

Nombre: _____ Fecha: _____

Redondee cada fracción hasta el entero más cercano. Redondee por exceso.

1.

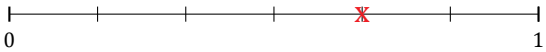

$\frac{4}{6} \simeq 1$

2.

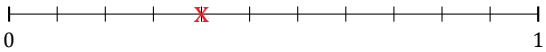

$\frac{4}{11} \simeq 0$

3.

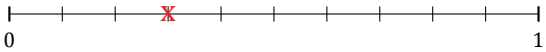

$\frac{3}{10} \simeq 0$

4.

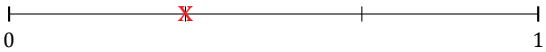

$\frac{1}{3} \simeq 0$

5.

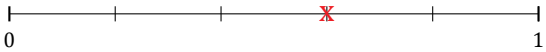

$\frac{3}{5} \simeq 1$

6.

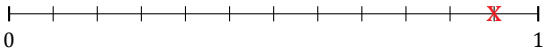

$\frac{11}{12} \simeq 1$

7.

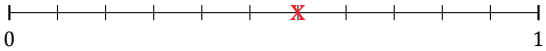

$\frac{6}{11} \simeq 1$

8.

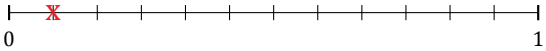

$\frac{1}{12} \simeq 0$

9.

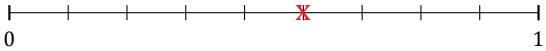

$\frac{5}{9} \simeq 1$

10.

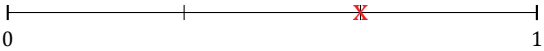

$\frac{2}{3} \simeq 1$

11.

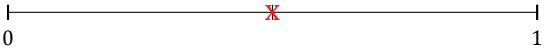

$\frac{1}{2} \simeq 1$

12.

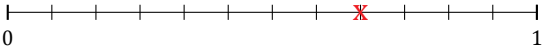

$\frac{8}{12} \simeq 1$

13.

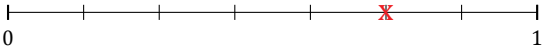

$\frac{5}{7} \simeq 1$

14.

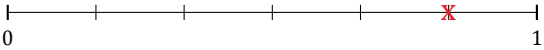

$\frac{5}{6} \simeq 1$

15.

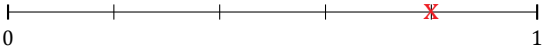

$\frac{4}{5} \simeq 1$

16.

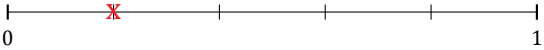

$\frac{1}{5} \simeq 0$

17.

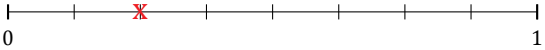

$\frac{2}{8} \simeq 0$

18.

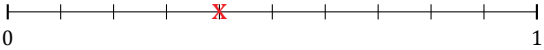

$\frac{4}{10} \simeq 0$

19.

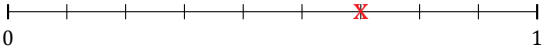

$\frac{6}{9} \simeq 1$

20.

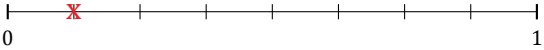

$\frac{1}{8} \simeq 0$

Redondear Fracciones (H)

Nombre: _____ Fecha: _____

Redondee cada fracción hasta el entero más cercano. Redondee por exceso.

1.

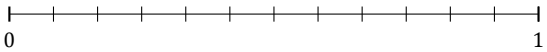

$\frac{4}{12} \simeq$

2.

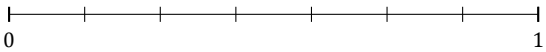

$\frac{5}{7} \simeq$

3.

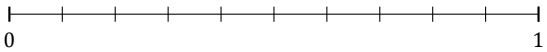

$\frac{5}{10} \simeq$

4.

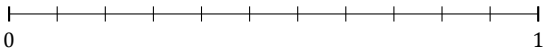

$\frac{8}{11} \simeq$

5.

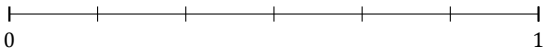

$\frac{5}{6} \simeq$

6.

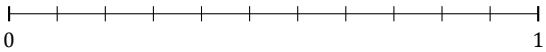

$\frac{4}{11} \simeq$

7.

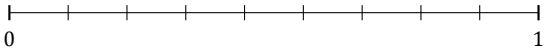

$\frac{3}{9} \simeq$

8.

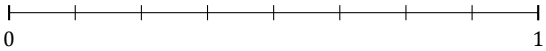

$\frac{2}{8} \simeq$

9.

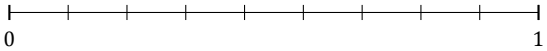

$\frac{7}{9} \simeq$

10.

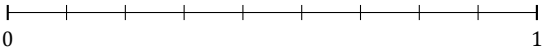

$\frac{2}{9} \simeq$

11.

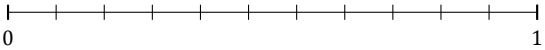

$\frac{7}{11} \simeq$

12.

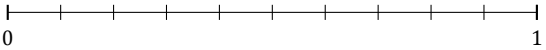

$\frac{2}{10} \simeq$

13.

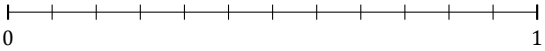

$\frac{1}{12} \simeq$

14.

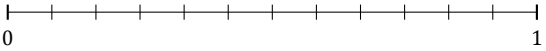

$\frac{2}{12} \simeq$

15.

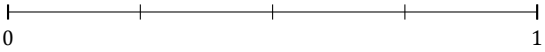

$\frac{2}{4} \simeq$

16.

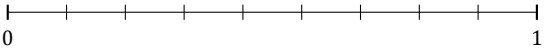

$\frac{5}{9} \simeq$

17.

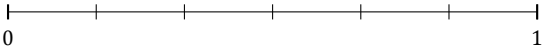

$\frac{2}{6} \simeq$

18.

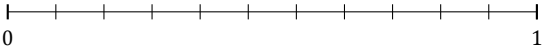

$\frac{9}{11} \simeq$

19.

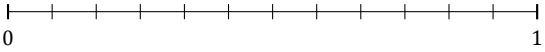

$\frac{8}{12} \simeq$

20.

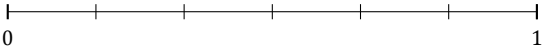

$\frac{1}{6} \simeq$

Redondear Fracciones (H) Respuestas

Nombre: _____ Fecha: _____

Redondee cada fracción hasta el entero más cercano. Redondee por exceso.

1.

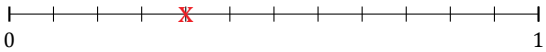

$\frac{4}{12} \simeq 0$

2.

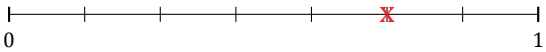

$\frac{5}{7} \simeq 1$

3.

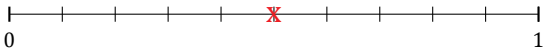

$\frac{5}{10} \simeq 1$

4.

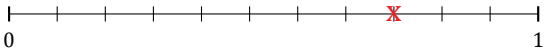

$\frac{8}{11} \simeq 1$

5.

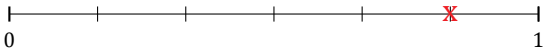

$\frac{5}{6} \simeq 1$

6.

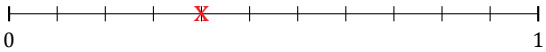

$\frac{4}{11} \simeq 0$

7.

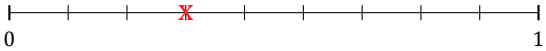

$\frac{3}{9} \simeq 0$

8.

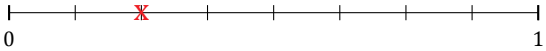

$\frac{2}{8} \simeq 0$

9.

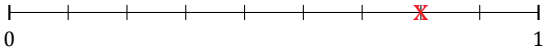

$\frac{7}{9} \simeq 1$

10.

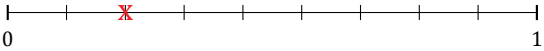

$\frac{2}{9} \simeq 0$

11.

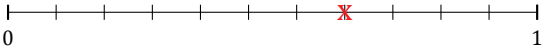

$\frac{7}{11} \simeq 1$

12.

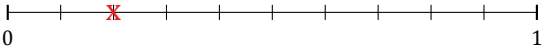

$\frac{2}{10} \simeq 0$

13.

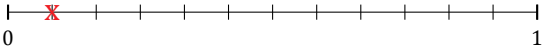

$\frac{1}{12} \simeq 0$

14.

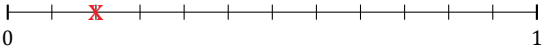

$\frac{2}{12} \simeq 0$

15.

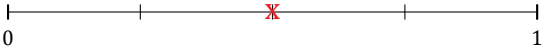

$\frac{2}{4} \simeq 1$

16.

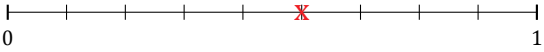

$\frac{5}{9} \simeq 1$

17.

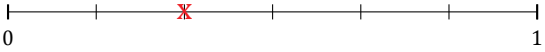

$\frac{2}{6} \simeq 0$

18.

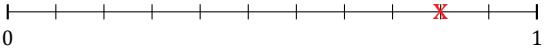

$\frac{9}{11} \simeq 1$

19.

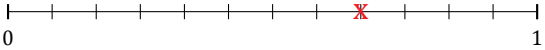

$\frac{8}{12} \simeq 1$

20.

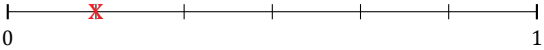

$\frac{1}{6} \simeq 0$

Redondear Fracciones (I)

Nombre: _____ Fecha: _____

Redondee cada fracción hasta el entero más cercano. Redondee por exceso.

1.

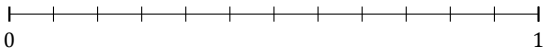

$\frac{2}{12} \simeq$

2.

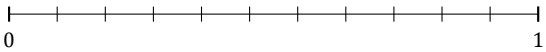

$\frac{10}{11} \simeq$

3.

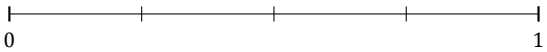

$\frac{3}{4} \simeq$

4.

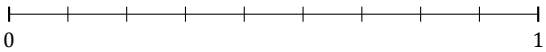

$\frac{5}{9} \simeq$

5.

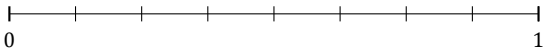

$\frac{1}{8} \simeq$

6.

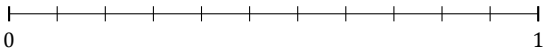

$\frac{9}{11} \simeq$

7.

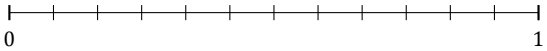

$\frac{3}{12} \simeq$

8.

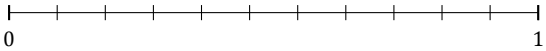

$\frac{1}{11} \simeq$

9.

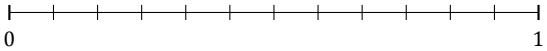

$\frac{6}{12} \simeq$

10.

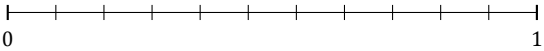

$\frac{2}{11} \simeq$

11.

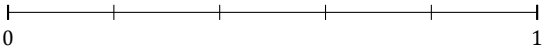

$\frac{3}{5} \simeq$

12.

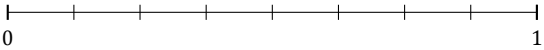

$\frac{7}{8} \simeq$

13.

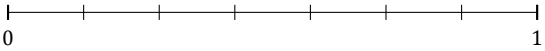

$\frac{5}{7} \simeq$

14.

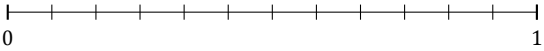

$\frac{9}{12} \simeq$

15.

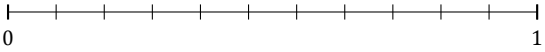

$\frac{6}{11} \simeq$

16.

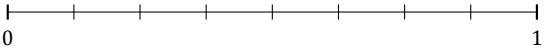

$\frac{2}{8} \simeq$

17.

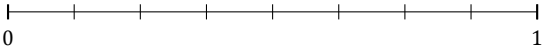

$\frac{4}{8} \simeq$

18.

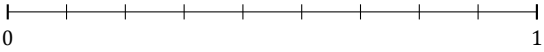

$\frac{1}{9} \simeq$

19.

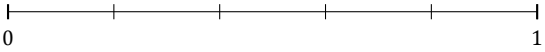

$\frac{2}{5} \simeq$

20.

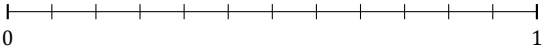

$\frac{10}{12} \simeq$

Redondear Fracciones (I) Respuestas

Nombre: _____ Fecha: _____

Redondee cada fracción hasta el entero más cercano. Redondee por exceso.

1.

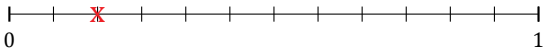

$\frac{2}{12} \simeq 0$

2.

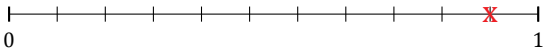

$\frac{10}{11} \simeq 1$

3.

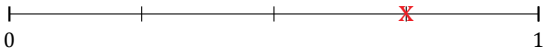

$\frac{3}{4} \simeq 1$

4.

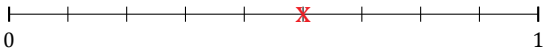

$\frac{5}{9} \simeq 1$

5.

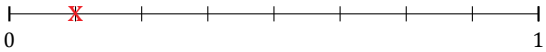

$\frac{1}{8} \simeq 0$

6.

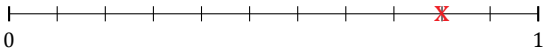

$\frac{9}{11} \simeq 1$

7.

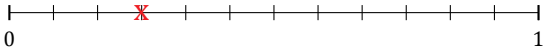

$\frac{3}{12} \simeq 0$

8.

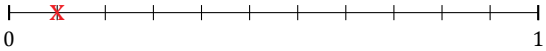

$\frac{1}{11} \simeq 0$

9.

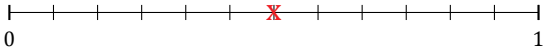

$\frac{6}{12} \simeq 1$

10.

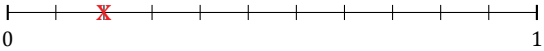

$\frac{2}{11} \simeq 0$

11.

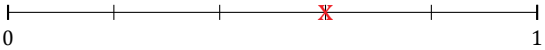

$\frac{3}{5} \simeq 1$

12.

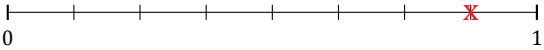

$\frac{7}{8} \simeq 1$

13.

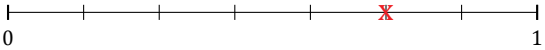

$\frac{5}{7} \simeq 1$

14.

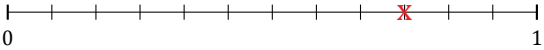

$\frac{9}{12} \simeq 1$

15.

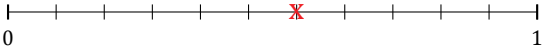

$\frac{6}{11} \simeq 1$

16.

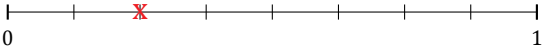

$\frac{2}{8} \simeq 0$

17.

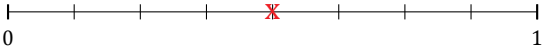

$\frac{4}{8} \simeq 1$

18.

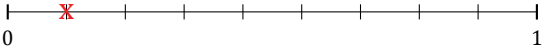

$\frac{1}{9} \simeq 0$

19.

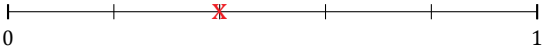

$\frac{2}{5} \simeq 0$

20.

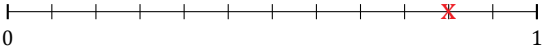

$\frac{10}{12} \simeq 1$

Redondear Fracciones (J)

Nombre: _____ Fecha: _____

Redondee cada fracción hasta el entero más cercano. Redondee por exceso.

1.

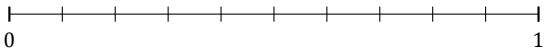

$\frac{4}{10} \simeq$

2.

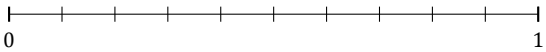

$\frac{6}{10} \simeq$

3.

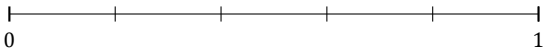

$\frac{3}{5} \simeq$

4.

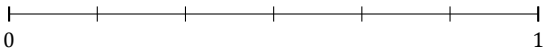

$\frac{1}{6} \simeq$

5.

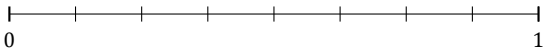

$\frac{5}{8} \simeq$

6.

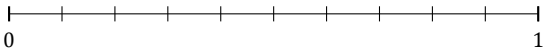

$\frac{1}{10} \simeq$

7.

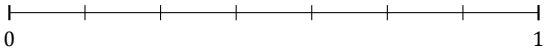

$\frac{3}{7} \simeq$

8.

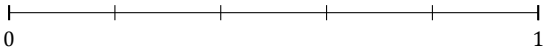

$\frac{2}{5} \simeq$

9.

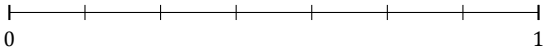

$\frac{4}{7} \simeq$

10.

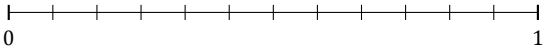

$\frac{7}{12} \simeq$

11.

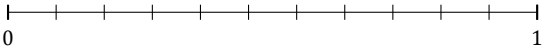

$\frac{7}{11} \simeq$

12.

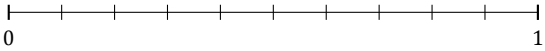

$\frac{7}{10} \simeq$

13.

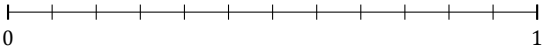

$\frac{4}{12} \simeq$

14.

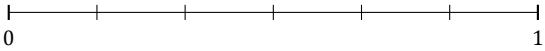

$\frac{5}{6} \simeq$

15.

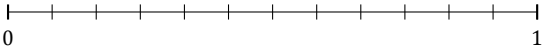

$\frac{3}{12} \simeq$

16.

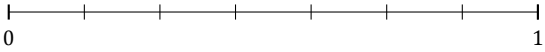

$\frac{1}{7} \simeq$

17.

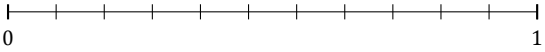

$\frac{6}{11} \simeq$

18.

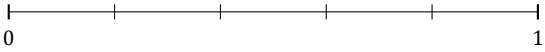

$\frac{4}{5} \simeq$

19.

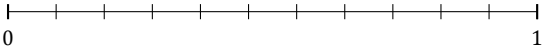

$\frac{3}{11} \simeq$

20.

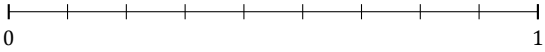

$\frac{2}{9} \simeq$

Redondear Fracciones (J) Respuestas

Nombre: _____ Fecha: _____

Redondee cada fracción hasta el entero más cercano. Redondee por exceso.

1.

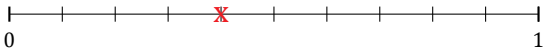

$\frac{4}{10} \simeq 0$

2.

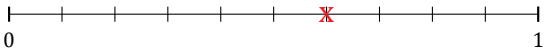

$\frac{6}{10} \simeq 1$

3.

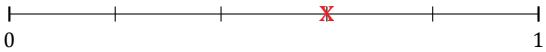

$\frac{3}{5} \simeq 1$

4.

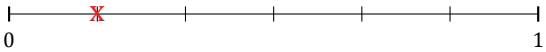

$\frac{1}{6} \simeq 0$

5.

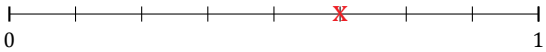

$\frac{5}{8} \simeq 1$

6.

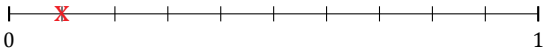

$\frac{1}{10} \simeq 0$

7.

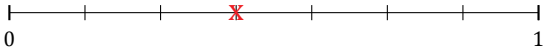

$\frac{3}{7} \simeq 0$

8.

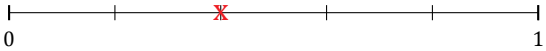

$\frac{2}{5} \simeq 0$

9.

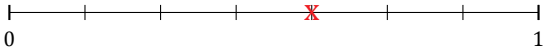

$\frac{4}{7} \simeq 1$

10.

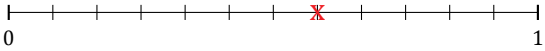

$\frac{7}{12} \simeq 1$

11.

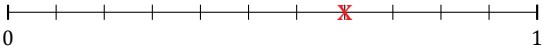

$\frac{7}{11} \simeq 1$

12.

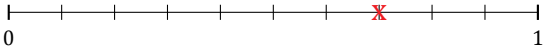

$\frac{7}{10} \simeq 1$

13.

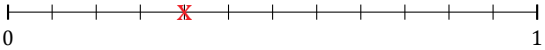

$\frac{4}{12} \simeq 0$

14.

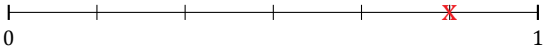

$\frac{5}{6} \simeq 1$

15.

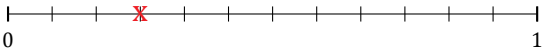

$\frac{3}{12} \simeq 0$

16.

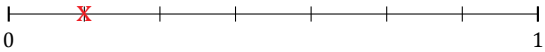

$\frac{1}{7} \simeq 0$

17.

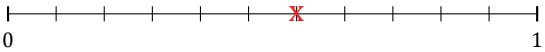

$\frac{6}{11} \simeq 1$

18.

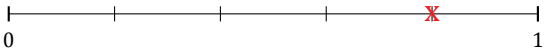

$\frac{4}{5} \simeq 1$

19.

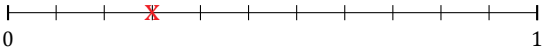

$\frac{3}{11} \simeq 0$

20.

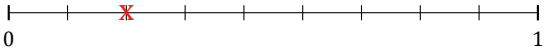

$\frac{2}{9} \simeq 0$