Clasificar Ángulos (F)

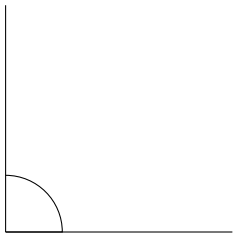

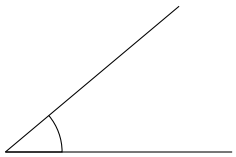

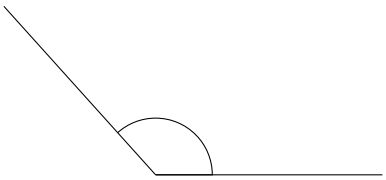

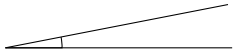

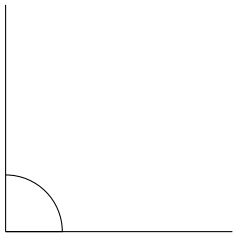

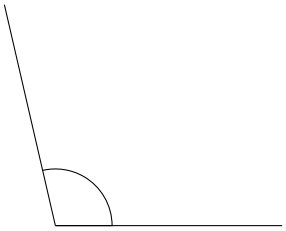

Clasifique cada ángulo como agudo, recto, u obtuso.

Clasificar Ángulos (F) Respuestas

Clasifique cada ángulo como agudo, recto, u obtuso.

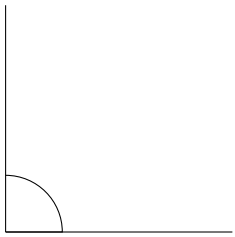

recto

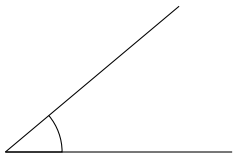

agudo

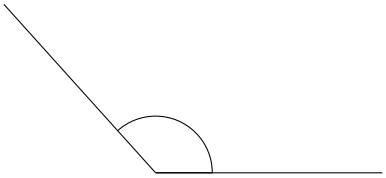

obtuso

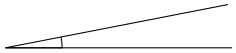

agudo

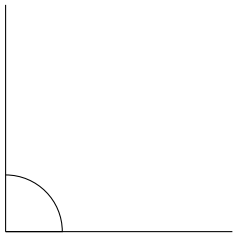

recto

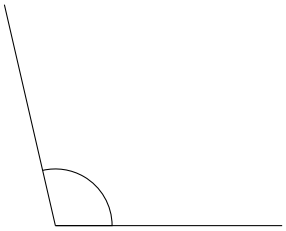

obtuso