Clasificar Ángulos (A)

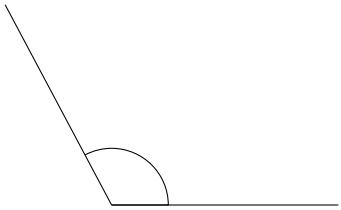

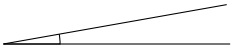

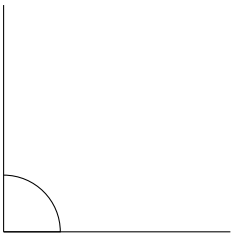

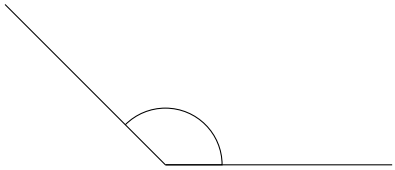

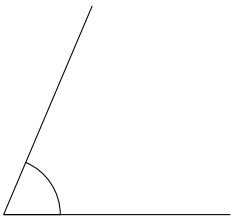

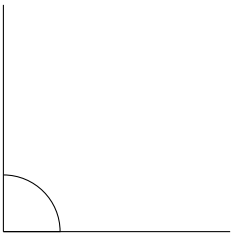

Clasifique cada ángulo como agudo, recto, u obtuso.

Clasificar Ángulos (A) Respuestas

Clasifique cada ángulo como agudo, recto, u obtuso.

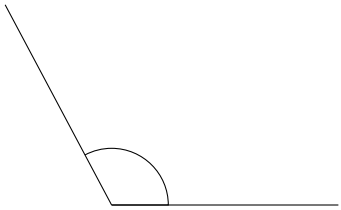

obtuso

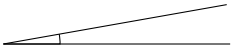

agudo

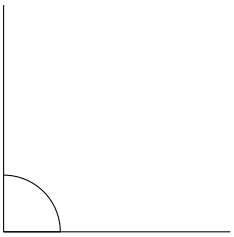

recto

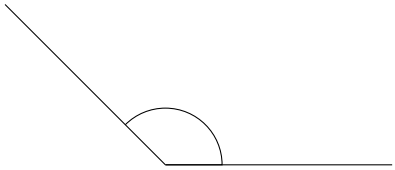

obtuso

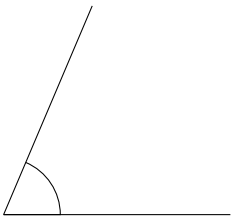

agudo

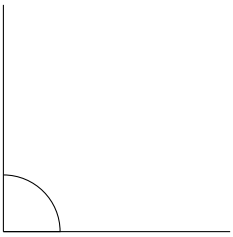

recto

Clasificar Ángulos (B)

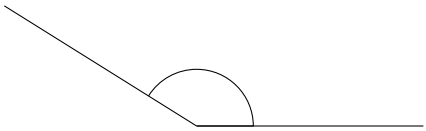

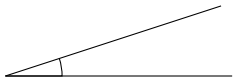

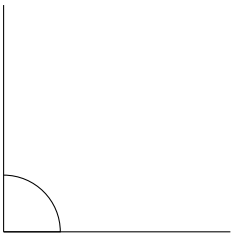

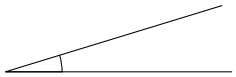

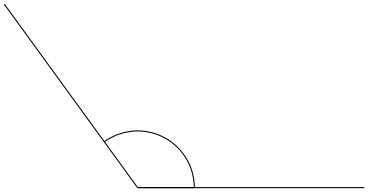

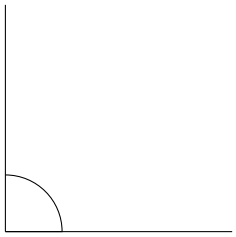

Clasifique cada ángulo como agudo, recto, u obtuso.

Clasificar Ángulos (B) Respuestas

Clasifique cada ángulo como agudo, recto, u obtuso.

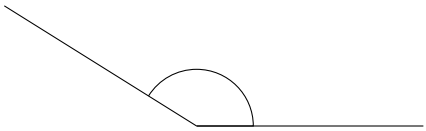

obtuso

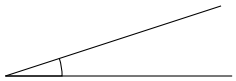

agudo

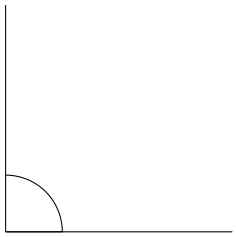

recto

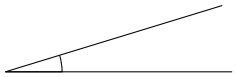

agudo

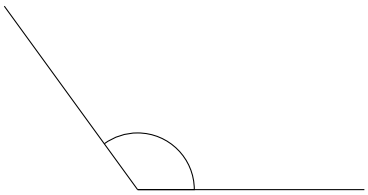

obtuso

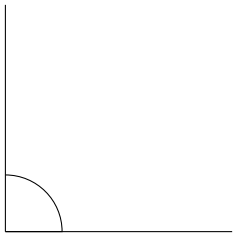

recto

Clasificar Ángulos (C)

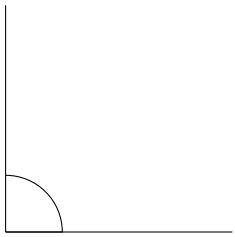

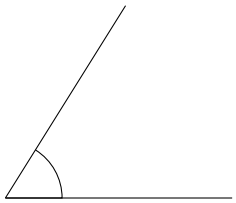

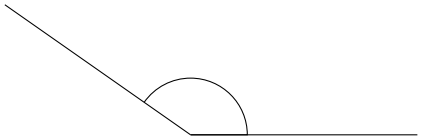

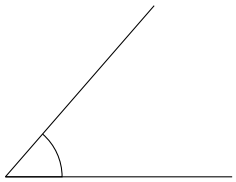

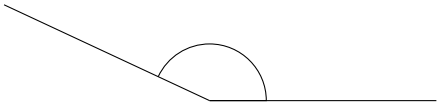

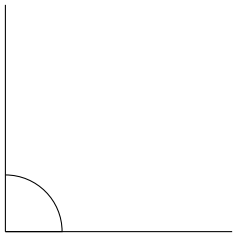

Clasifique cada ángulo como agudo, recto, u obtuso.

Clasificar Ángulos (C) Respuestas

Clasifique cada ángulo como agudo, recto, u obtuso.

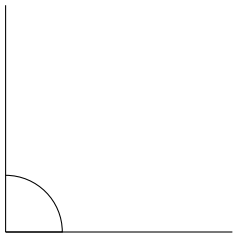

recto

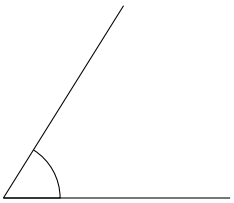

agudo

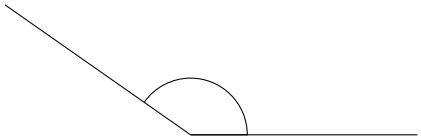

obtuso

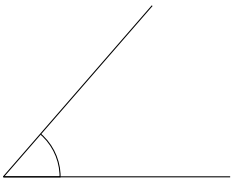

agudo

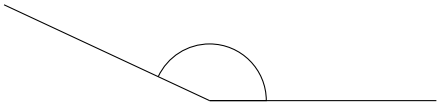

obtuso

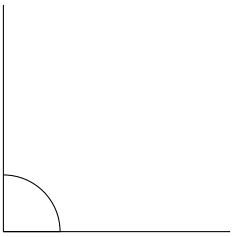

recto

Clasificar Ángulos (D)

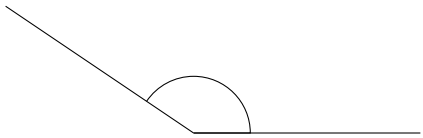

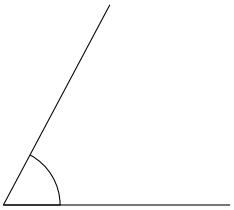

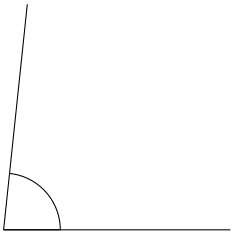

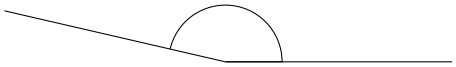

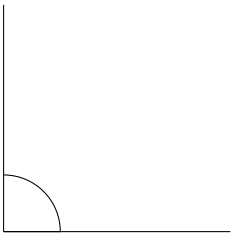

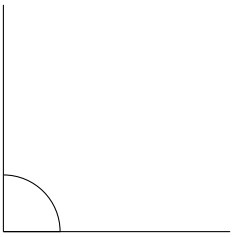

Clasifique cada ángulo como agudo, recto, u obtuso.

Clasificar Ángulos (D) Respuestas

Clasifique cada ángulo como agudo, recto, u obtuso.

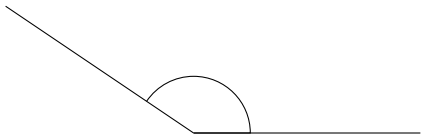

obtuso

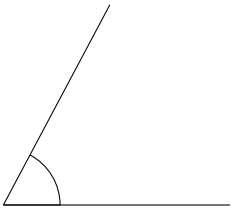

agudo

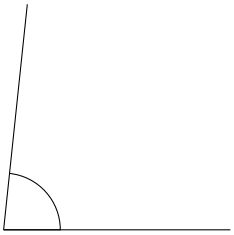

agudo

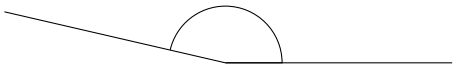

obtuso

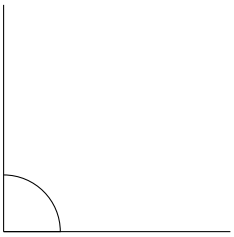

recto

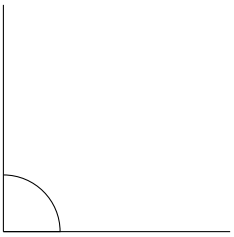

recto

Clasificar Ángulos (E)

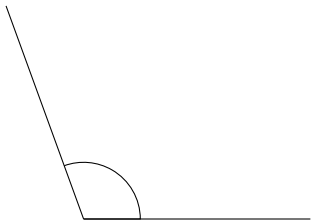

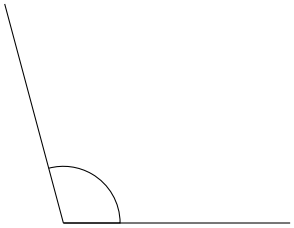

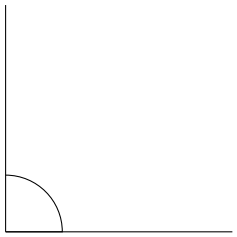

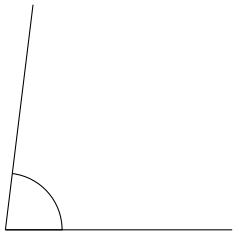

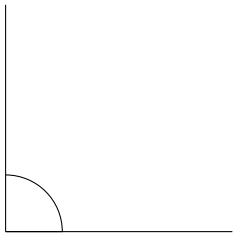

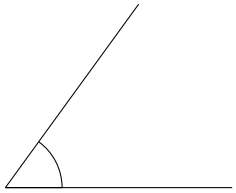

Clasifique cada ángulo como agudo, recto, u obtuso.

Clasificar Ángulos (E) Respuestas

Clasifique cada ángulo como agudo, recto, u obtuso.

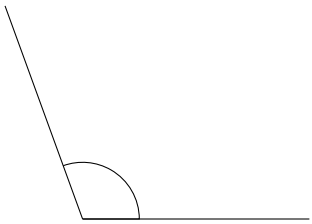

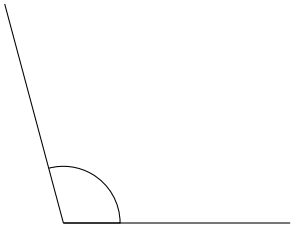

obtuso

obtuso

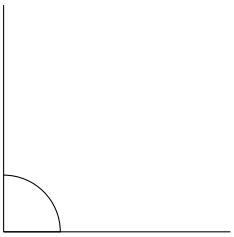

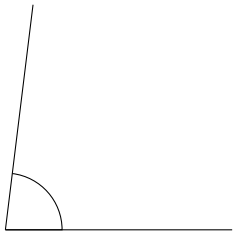

recto

agudo

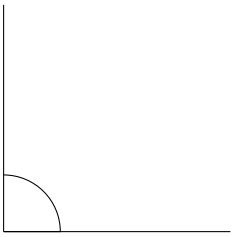

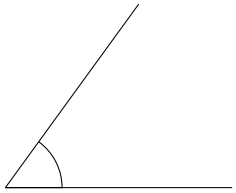

recto

agudo

Clasificar Ángulos (F)

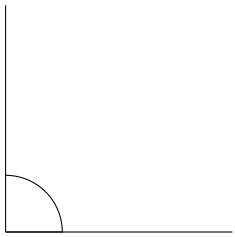

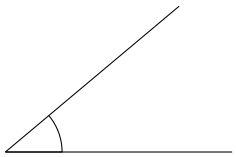

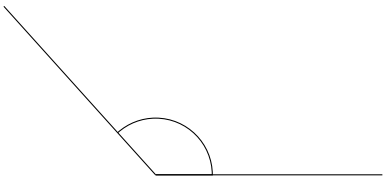

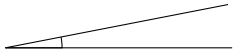

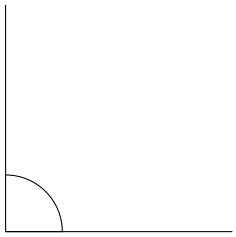

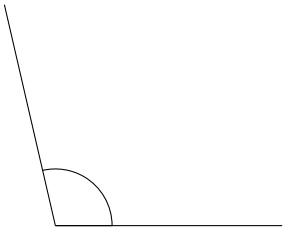

Clasifique cada ángulo como agudo, recto, u obtuso.

Clasificar Ángulos (F) Respuestas

Clasifique cada ángulo como agudo, recto, u obtuso.

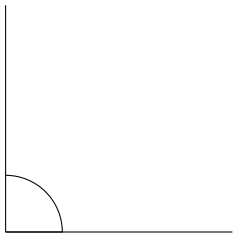

recto

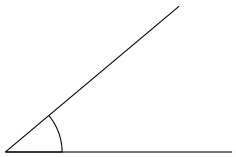

agudo

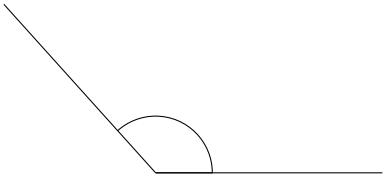

obtuso

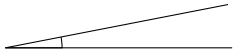

agudo

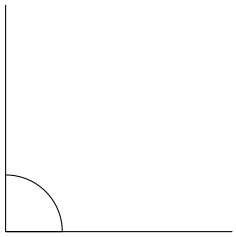

recto

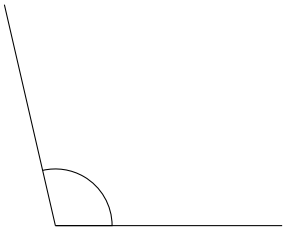

obtuso

Clasificar Ángulos (G)

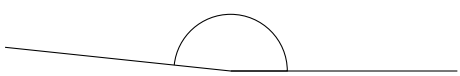

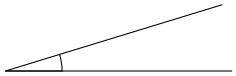

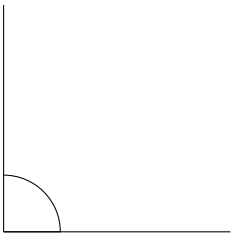

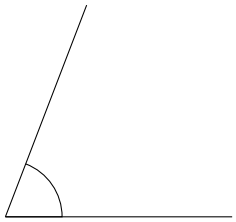

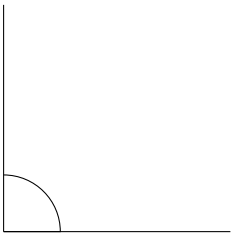

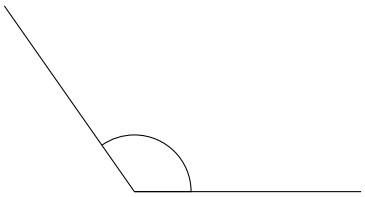

Clasifique cada ángulo como agudo, recto, u obtuso.

Clasificar Ángulos (G) Respuestas

Clasifique cada ángulo como agudo, recto, u obtuso.

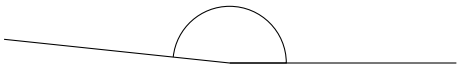

obtuso

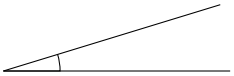

agudo

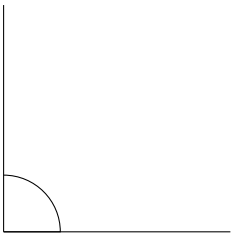

recto

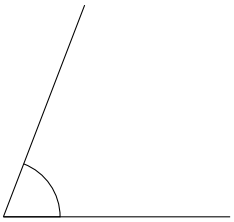

agudo

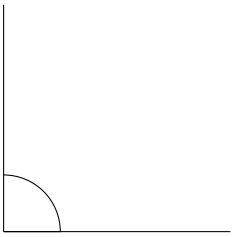

recto

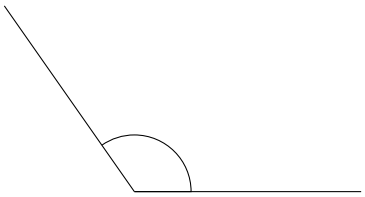

obtuso

Clasificar Ángulos (H)

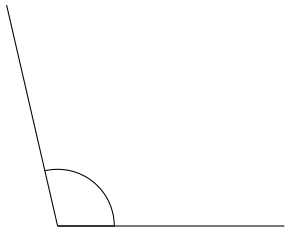

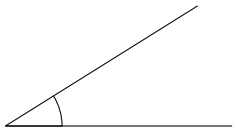

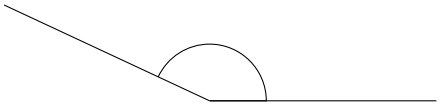

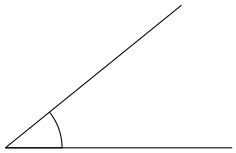

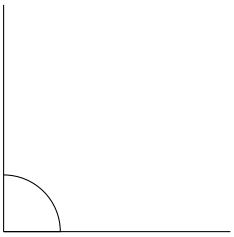

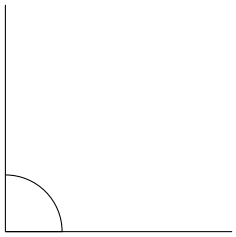

Clasifique cada ángulo como agudo, recto, u obtuso.

Clasificar Ángulos (H) Respuestas

Clasifique cada ángulo como agudo, recto, u obtuso.

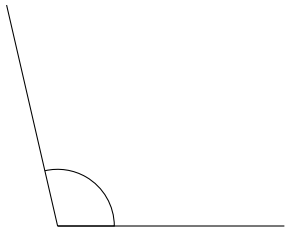

obtuso

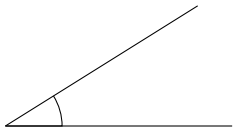

agudo

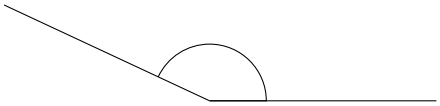

obtuso

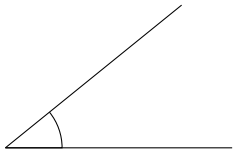

agudo

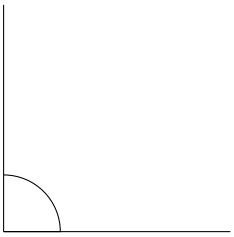

recto

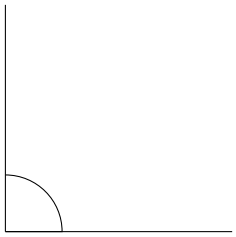

recto

Clasificar Ángulos (I)

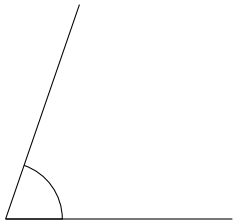

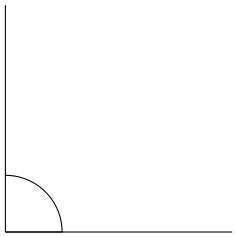

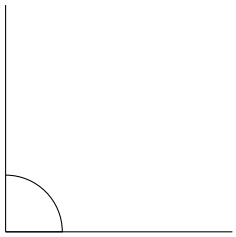

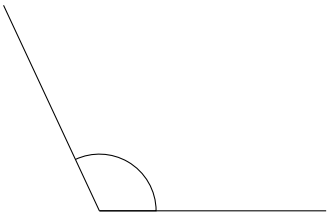

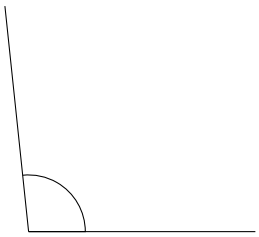

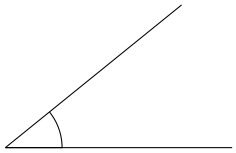

Clasifique cada ángulo como agudo, recto, u obtuso.

Clasificar Ángulos (I) Respuestas

Clasifique cada ángulo como agudo, recto, u obtuso.

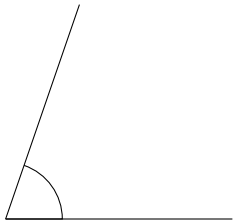

agudo

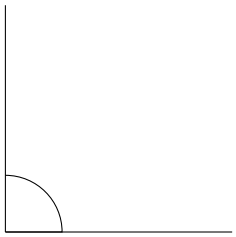

recto

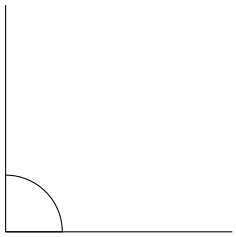

recto

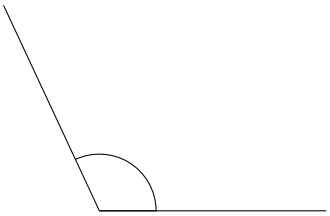

obtuso

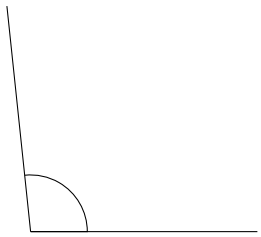

obtuso

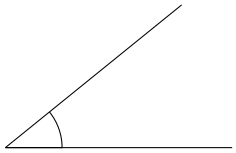

agudo

Clasificar Ángulos (J)

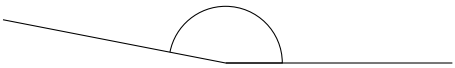

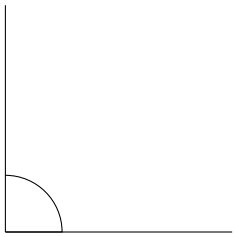

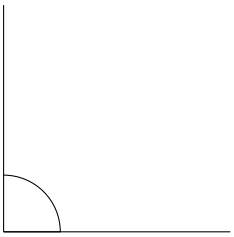

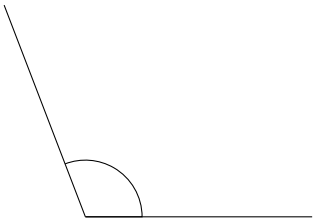

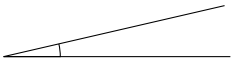

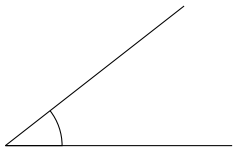

Clasifique cada ángulo como agudo, recto, u obtuso.

Clasificar Ángulos (J) Respuestas

Clasifique cada ángulo como agudo, recto, u obtuso.

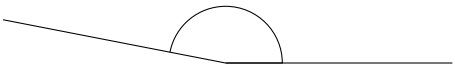

obtuso

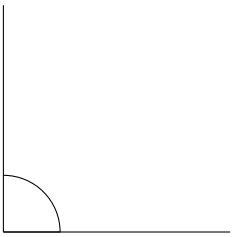

recto

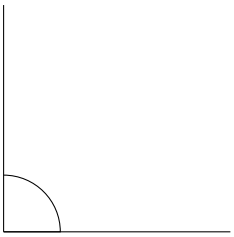

recto

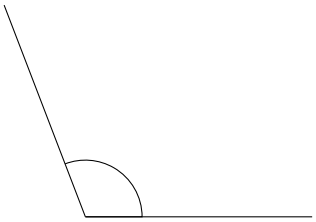

obtuso

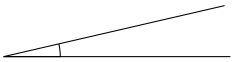

agudo

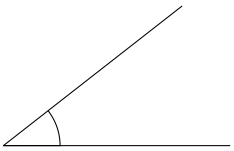

agudo