Leer Relojes Analógicos (E)

Lea y escriba la hora en cada reloj.

1.
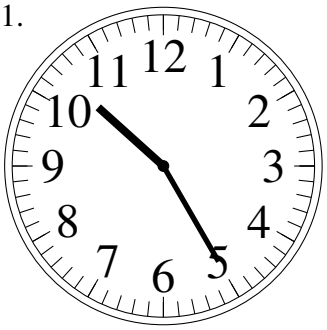

2.
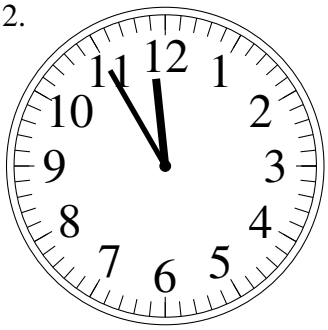

3.
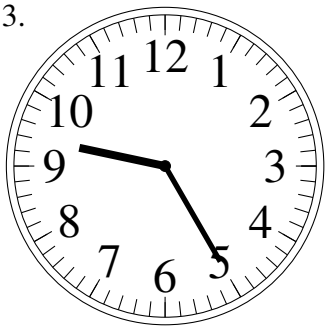

4.
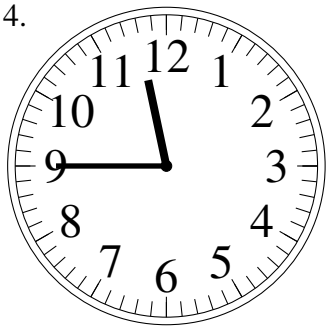

5.
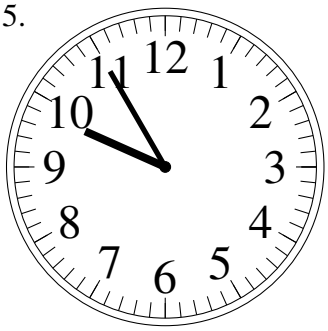

6.
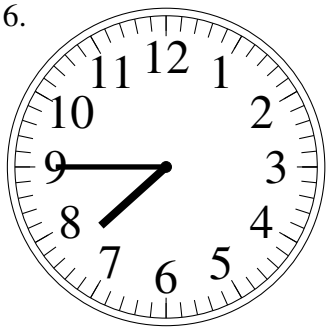

7.
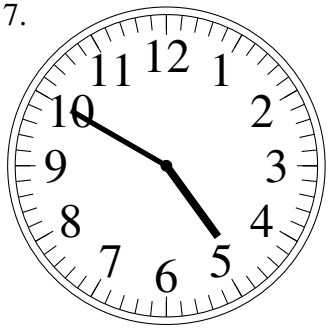

8.
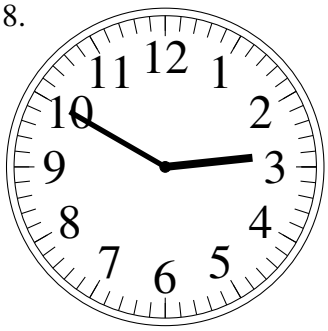

9.
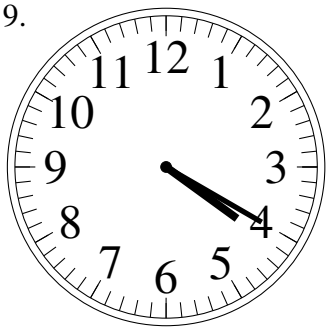

10.
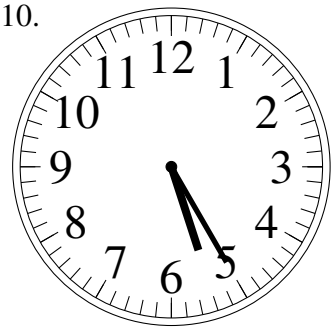

11.
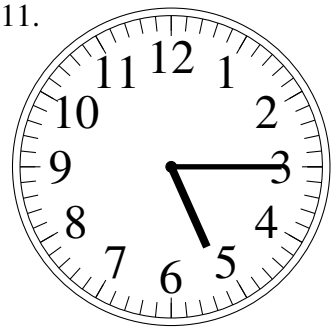

12.
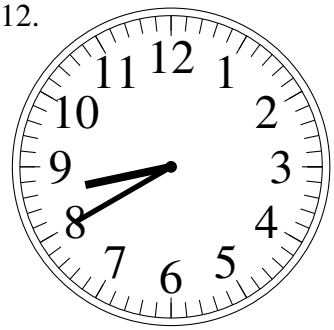