Colocar Números en Rectas Numéricas (A)

Nombre: _____ Fecha: _____ Puntuación: _____

Dibujen una estrella en el lugar de la recta numérica donde se encontraría cada número.

4

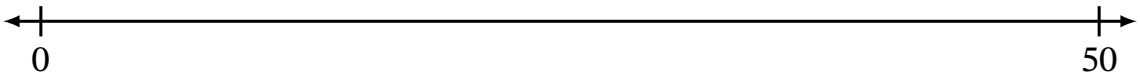

37

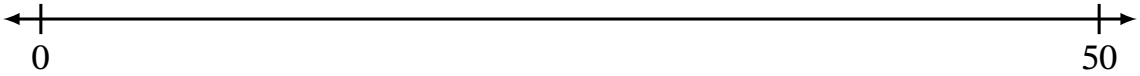

30

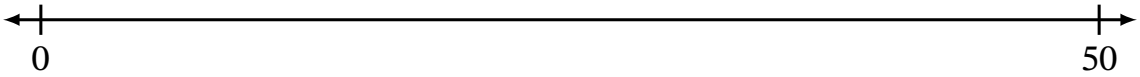

31

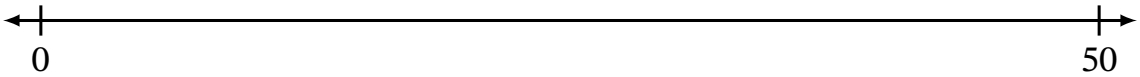

44

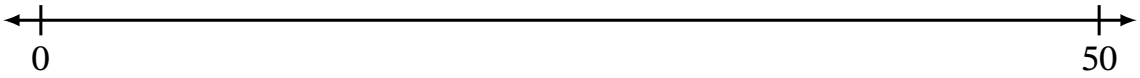

50

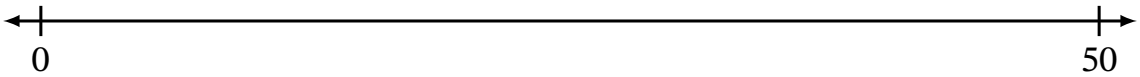

18

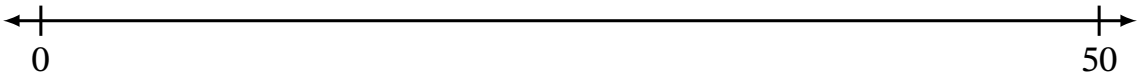

21

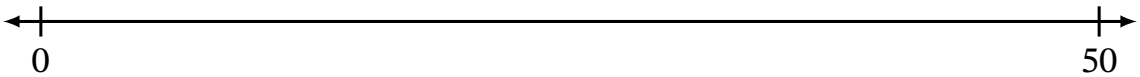

7

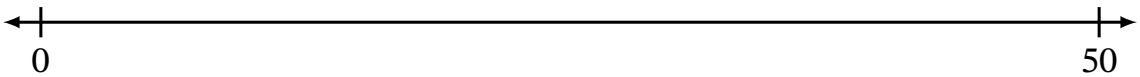

15

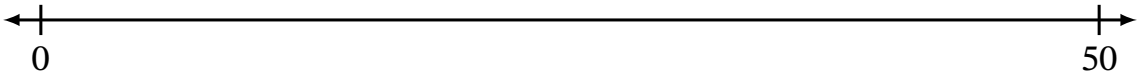

Colocar Números en Rectas Numéricas (A) Respuestas

Nombre: _____ Fecha: _____ Puntuación: _____

Dibujen una estrella en el lugar de la recta numérica donde se encontraría cada número.

4

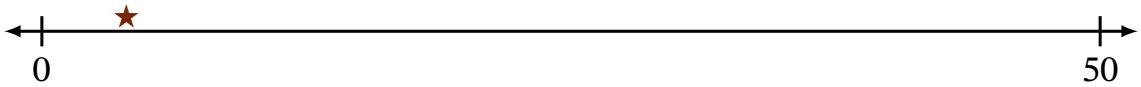

37

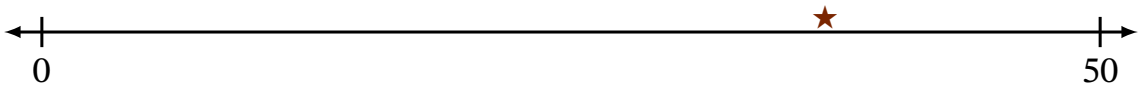

30

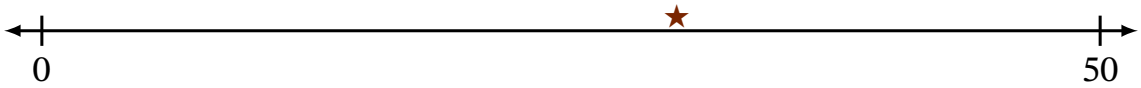

31

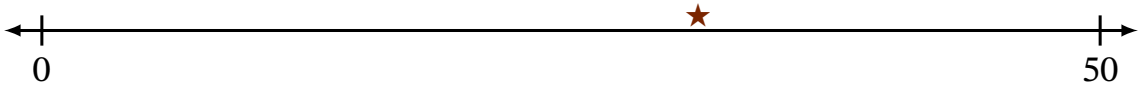

44

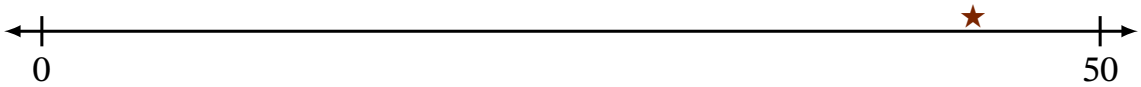

50

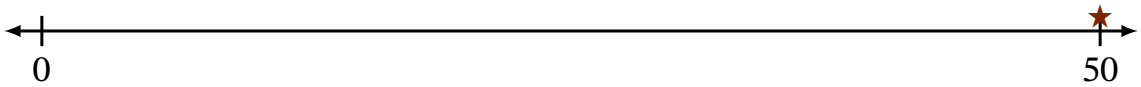

18

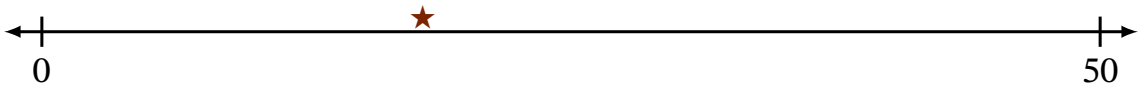

21

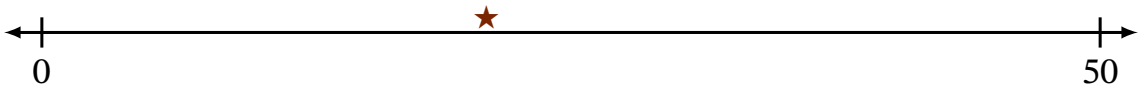

7

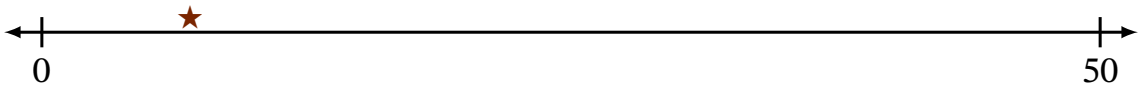

15

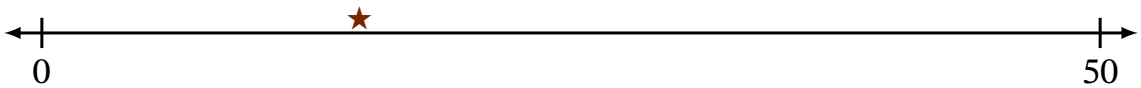

Colocar Números en Rectas Numéricas (B)

Nombre: _____ Fecha: _____ Puntuación: _____

Dibujen una estrella en el lugar de la recta numérica donde se encontraría cada número.

9

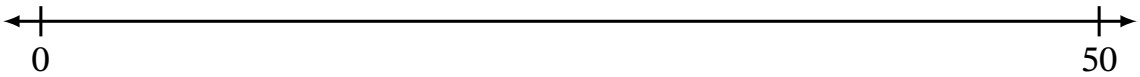

32

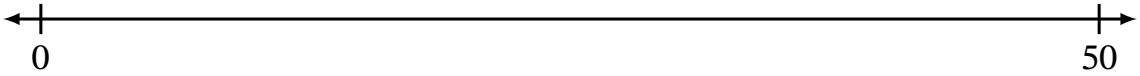

44

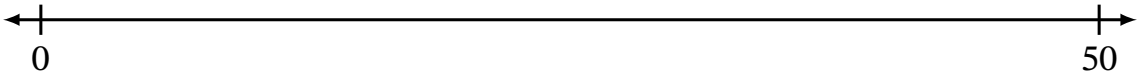

0

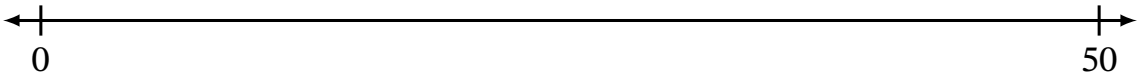

36

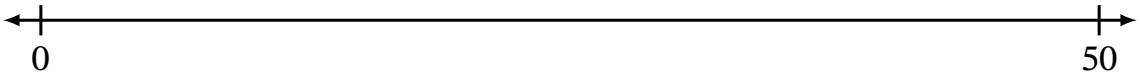

22

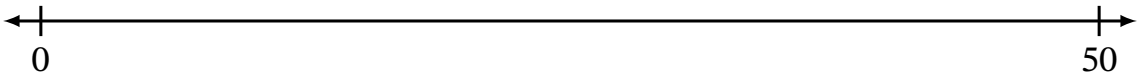

17

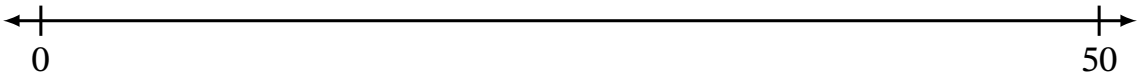

50

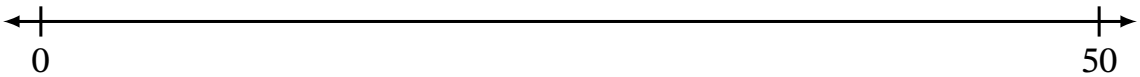

26

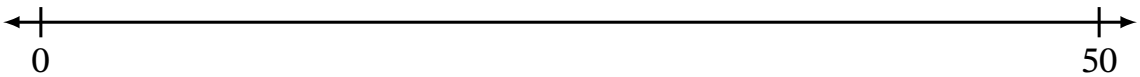

14

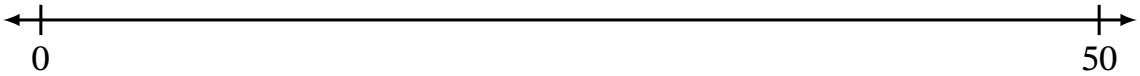

Colocar Números en Rectas Numéricas (B) Respuestas

Nombre: _____ Fecha: _____ Puntuación: _____

Dibujen una estrella en el lugar de la recta numérica donde se encontraría cada número.

9

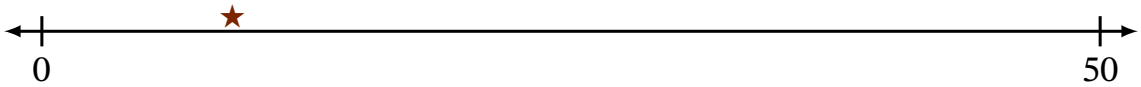

32

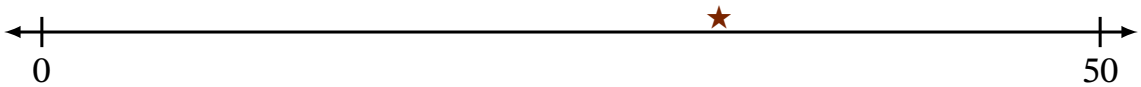

44

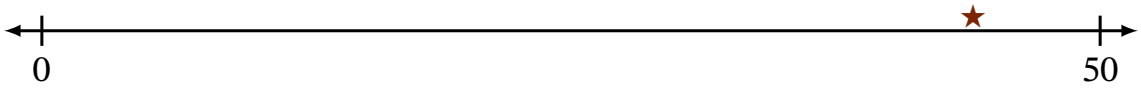

0

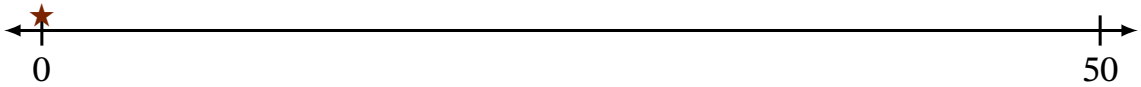

36

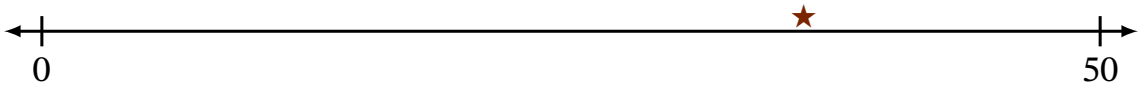

22

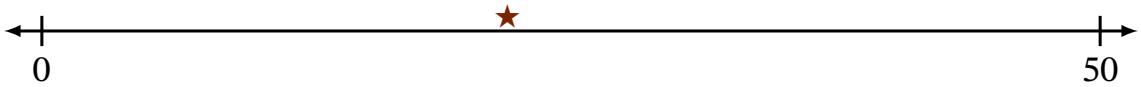

17

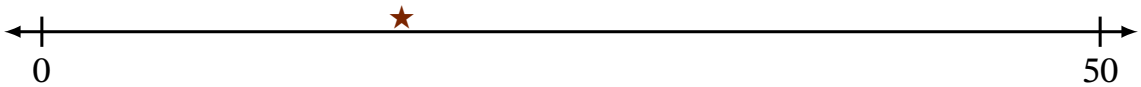

50

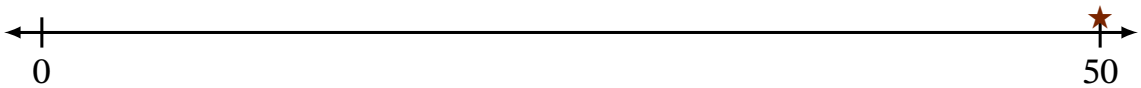

26

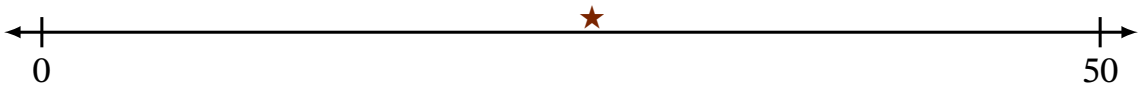

14

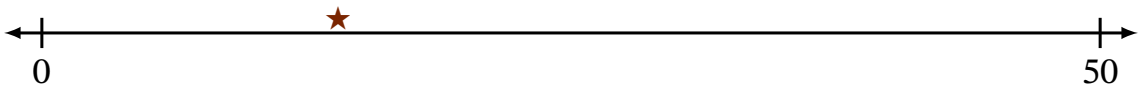

Colocar Números en Rectas Numéricas (C)

Nombre: _____ Fecha: _____ Puntuación: _____

Dibujen una estrella en el lugar de la recta numérica donde se encontraría cada número.

19

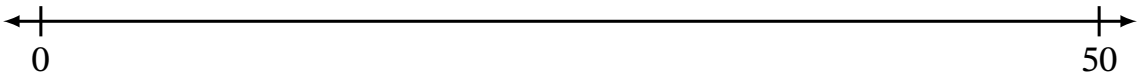

29

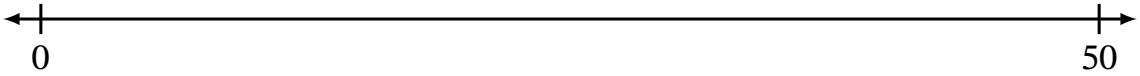

12

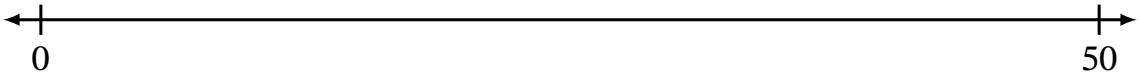

23

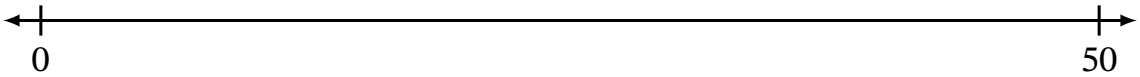

42

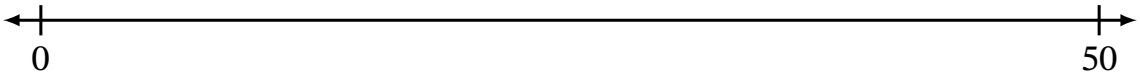

1

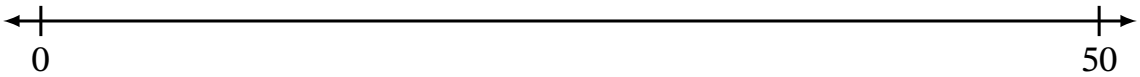

38

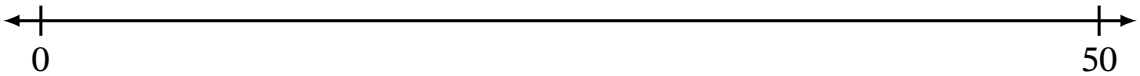

32

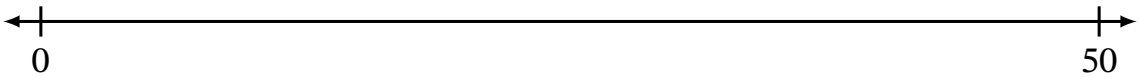

7

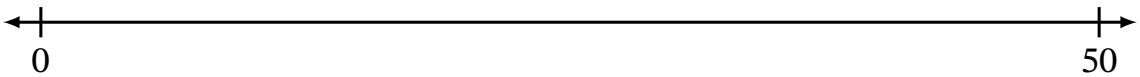

47

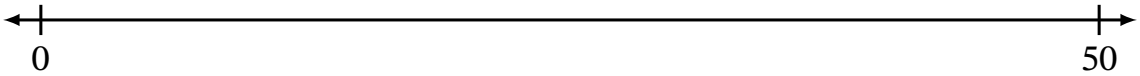

Colocar Números en Rectas Numéricas (C) Respuestas

Nombre: _____ Fecha: _____ Puntuación: _____

Dibujen una estrella en el lugar de la recta numérica donde se encontraría cada número.

19

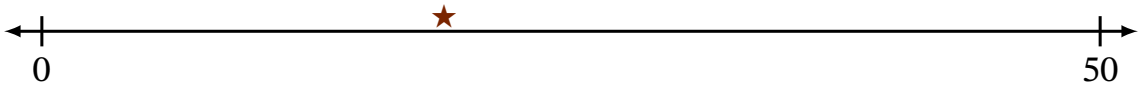

29

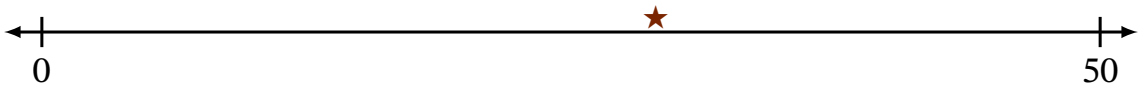

12

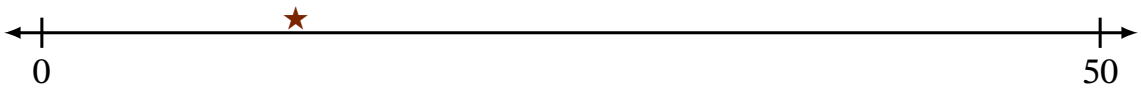

23

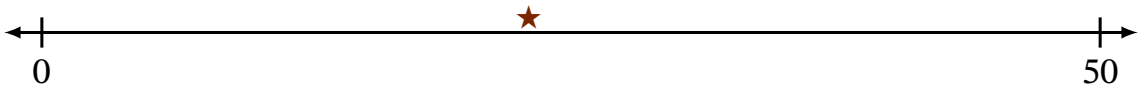

42

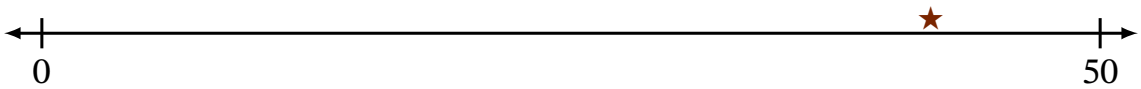

1

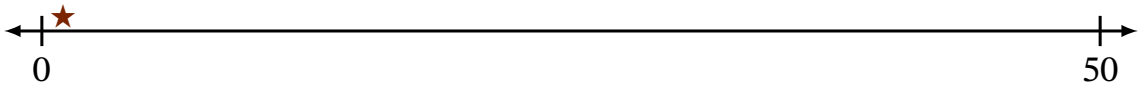

38

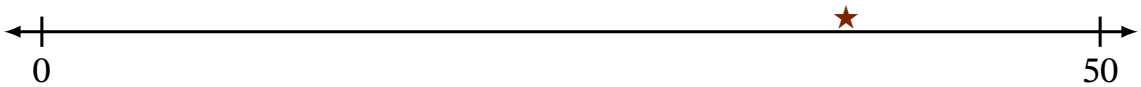

32

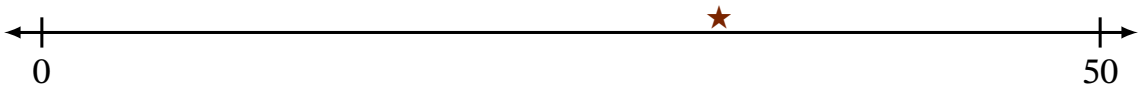

7

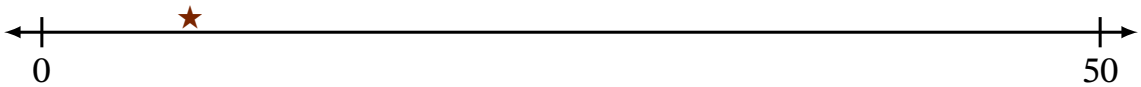

47

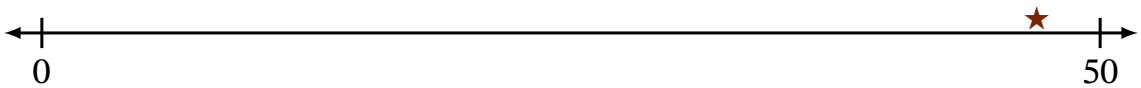

Colocar Números en Rectas Numéricas (D)

Nombre: _____ Fecha: _____ Puntuación: _____

Dibujen una estrella en el lugar de la recta numérica donde se encontraría cada número.

34
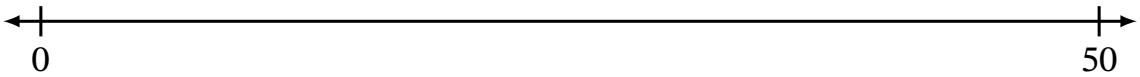

6
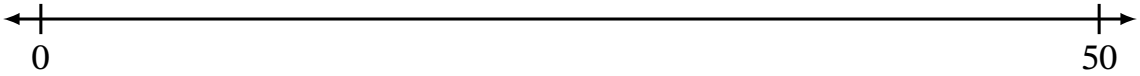

30
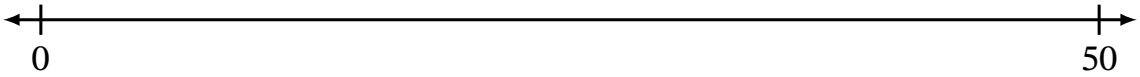

16
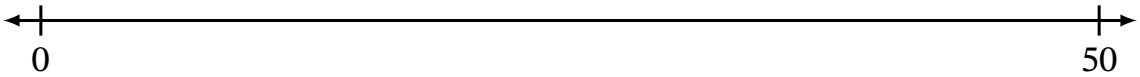

45
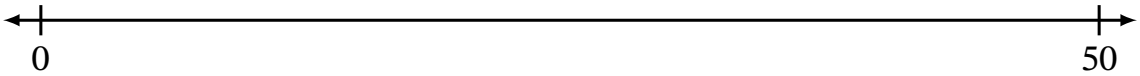

22
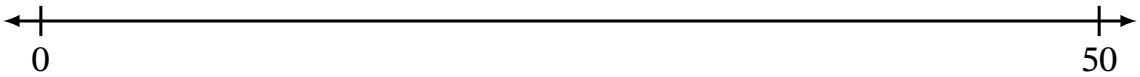

36
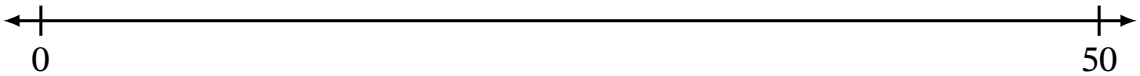

1
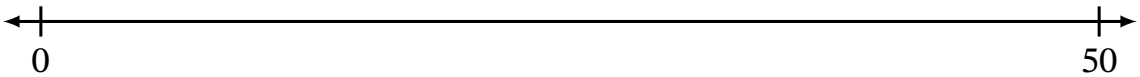

12
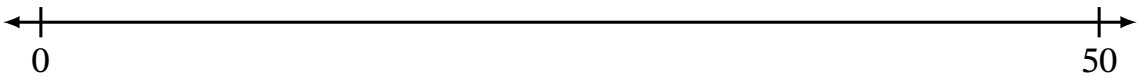

50
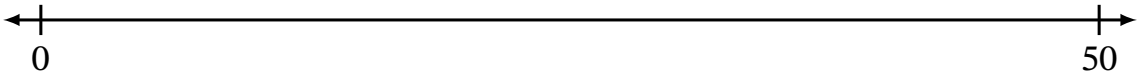

Colocar Números en Rectas Numéricas (D) Respuestas

Nombre: _____ Fecha: _____ Puntuación: _____

Dibujen una estrella en el lugar de la recta numérica donde se encontraría cada número.

34

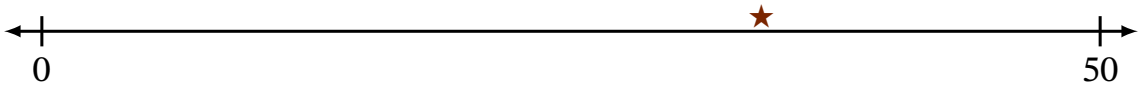

6

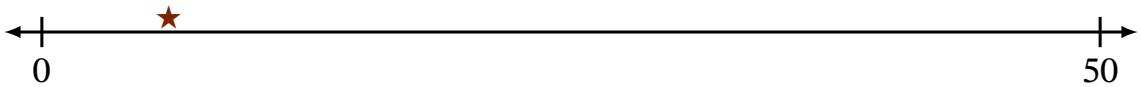

30

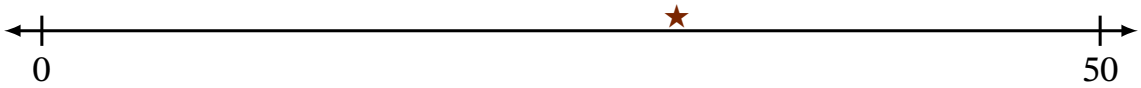

16

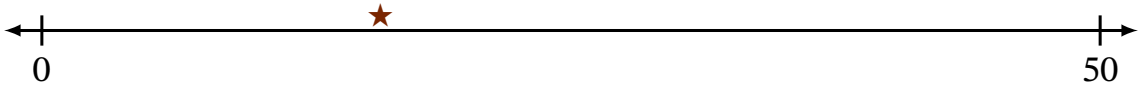

45

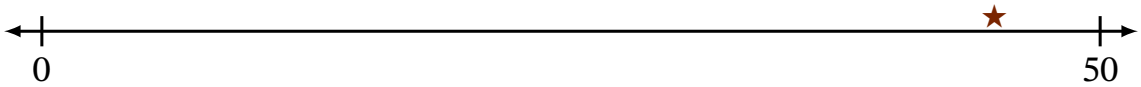

22

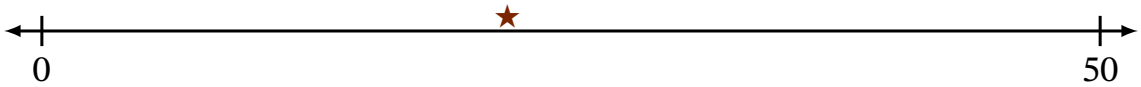

36

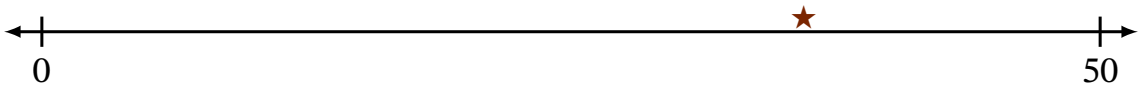

1

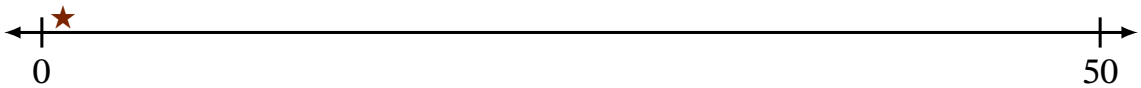

12

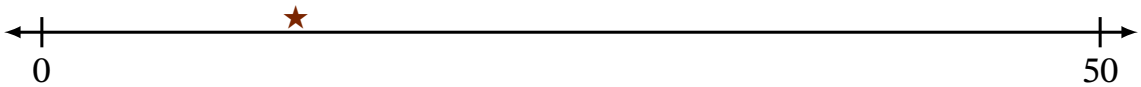

50

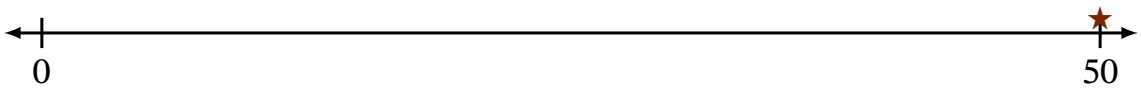

Colocar Números en Rectas Numéricas (E)

Nombre: _____ Fecha: _____ Puntuación: _____

Dibujen una estrella en el lugar de la recta numérica donde se encontraría cada número.

30

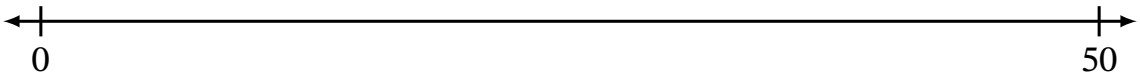

43

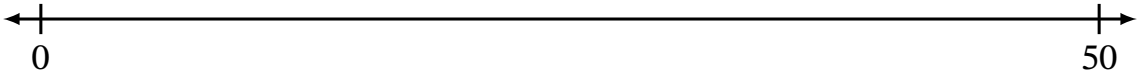

17

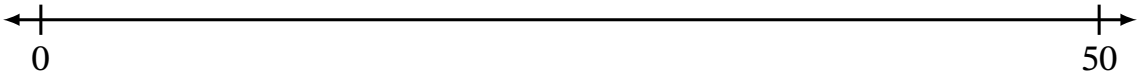

12

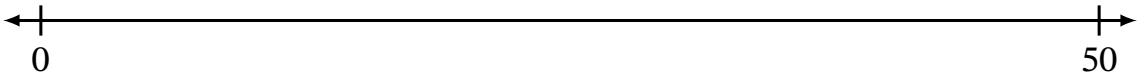

50

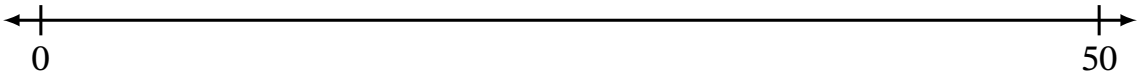

9

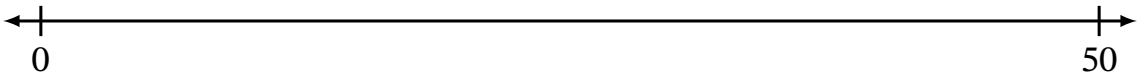

37

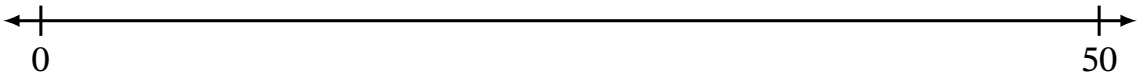

3

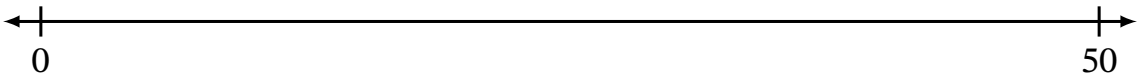

25

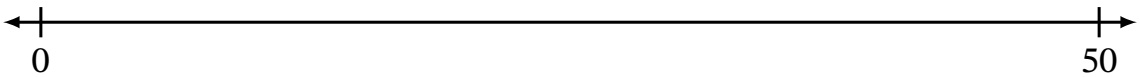

35

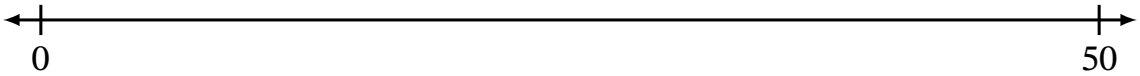

Colocar Números en Rectas Numéricas (E) Respuestas

Nombre: _____ Fecha: _____ Puntuación: _____

Dibujen una estrella en el lugar de la recta numérica donde se encontraría cada número.

30

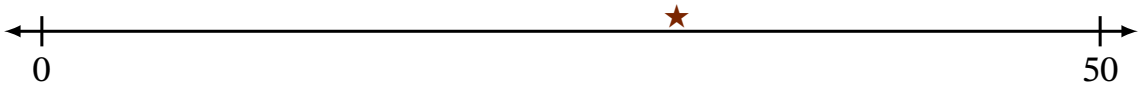

43

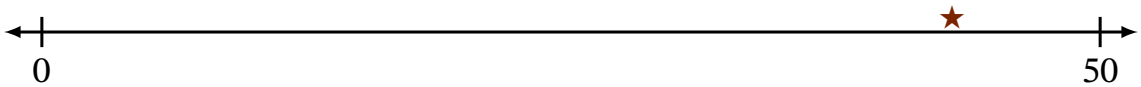

17

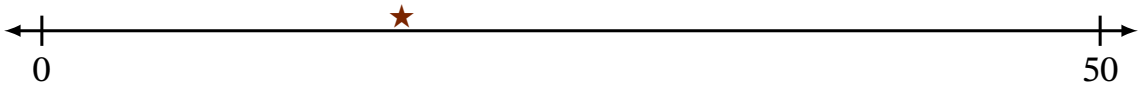

12

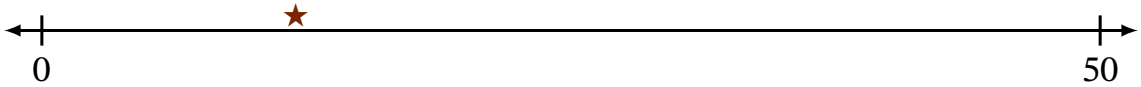

50

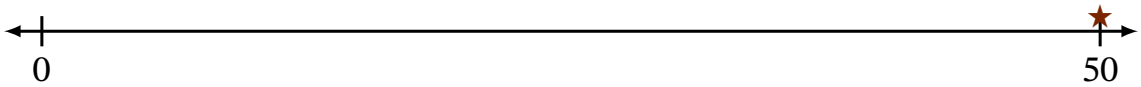

9

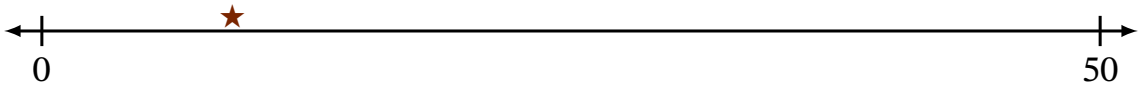

37

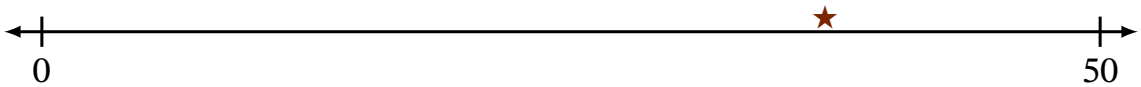

3

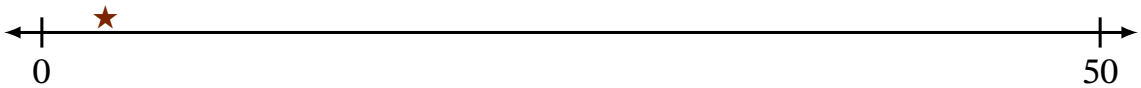

25

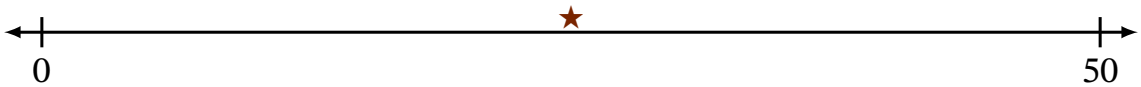

35

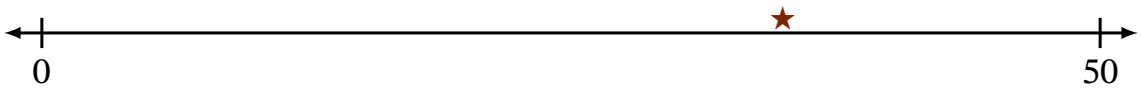

Colocar Números en Rectas Numéricas (F)

Nombre: _____ Fecha: _____ Puntuación: _____

Dibujen una estrella en el lugar de la recta numérica donde se encontraría cada número.

39

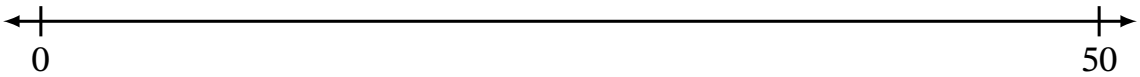

31

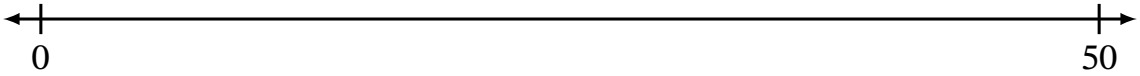

24

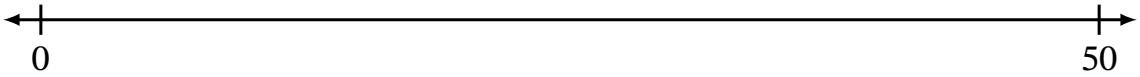

5

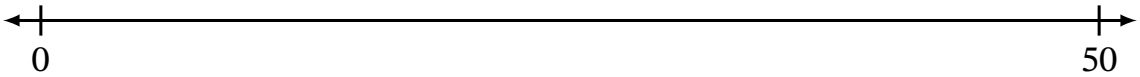

6

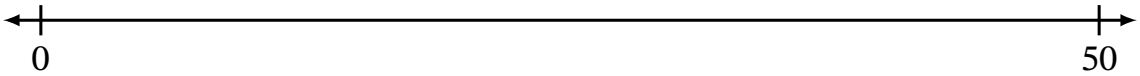

45

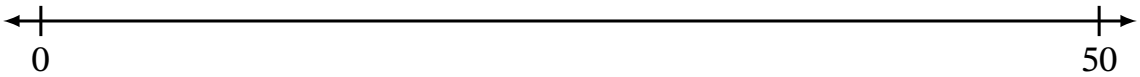

14

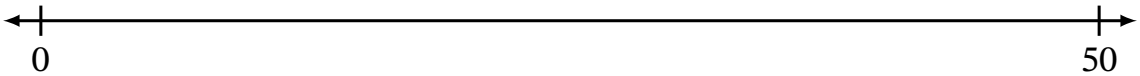

46

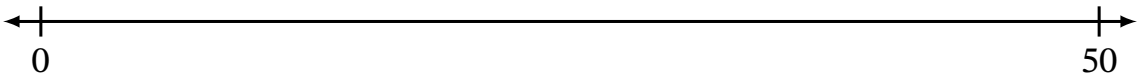

19

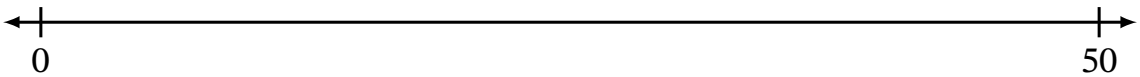

28

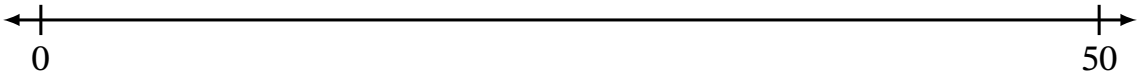

Colocar Números en Rectas Numéricas (F) Respuestas

Nombre: _____ Fecha: _____ Puntuación: _____

Dibujen una estrella en el lugar de la recta numérica donde se encontraría cada número.

39

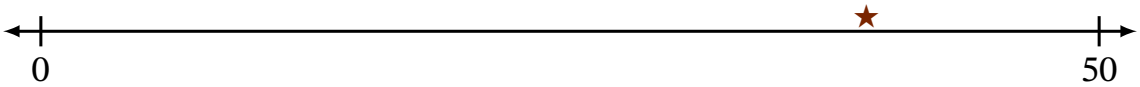

31

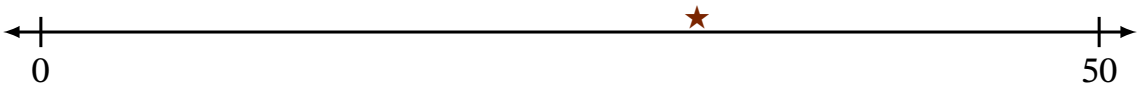

24

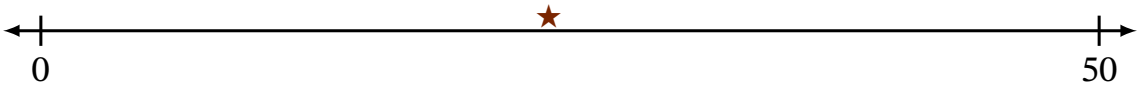

5

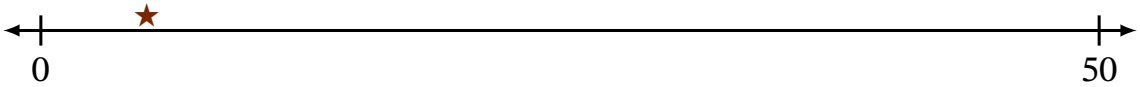

6

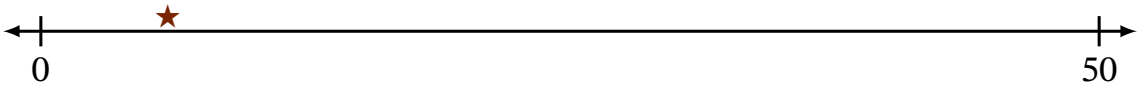

45

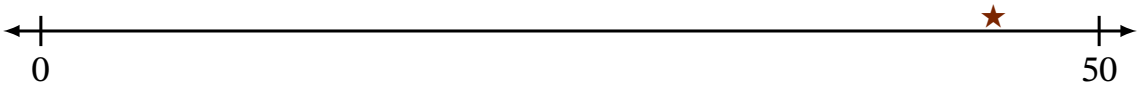

14

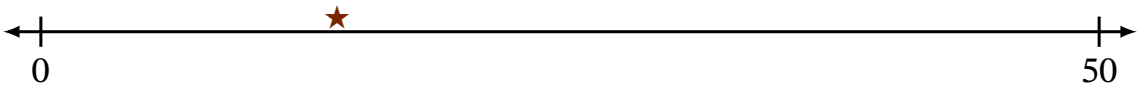

46

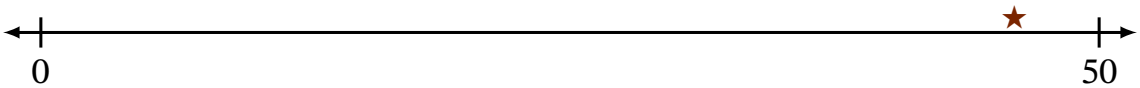

19

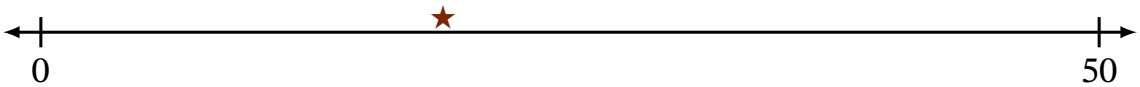

28

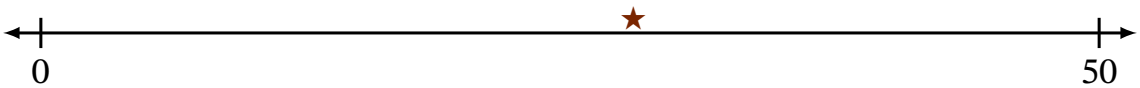

Colocar Números en Rectas Numéricas (G)

Nombre: _____ Fecha: _____ Puntuación: _____

Dibujen una estrella en el lugar de la recta numérica donde se encontraría cada número.

35

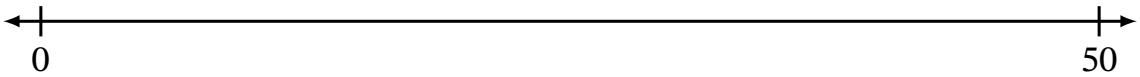

11

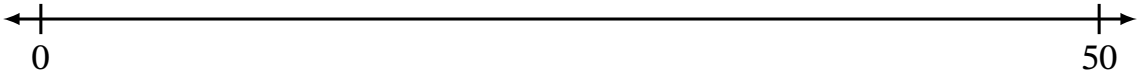

49

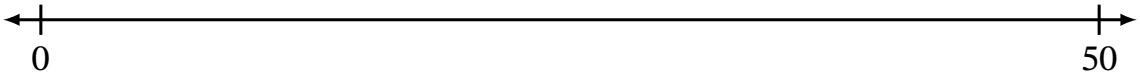

37

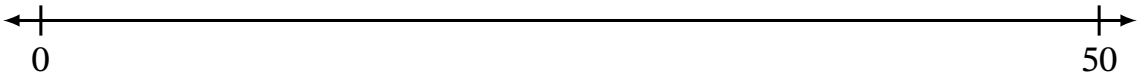

20

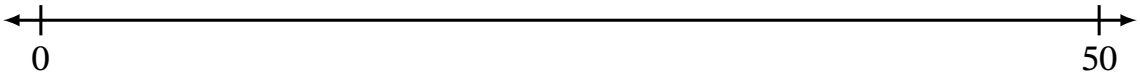

29

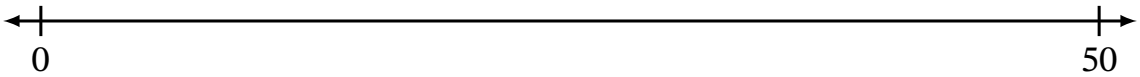

21

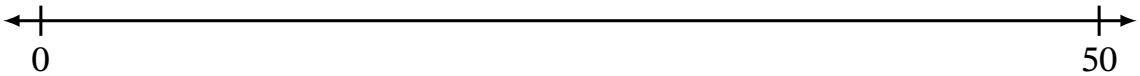

43

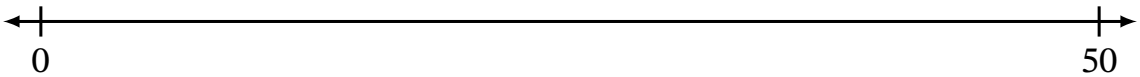

6

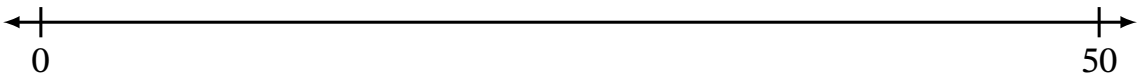

5

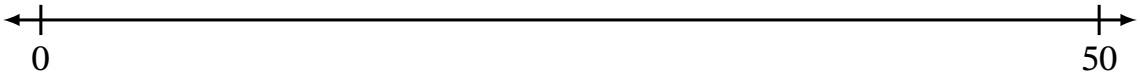

Colocar Números en Rectas Numéricas (G) Respuestas

Nombre: _____ Fecha: _____ Puntuación: _____

Dibujen una estrella en el lugar de la recta numérica donde se encontraría cada número.

35

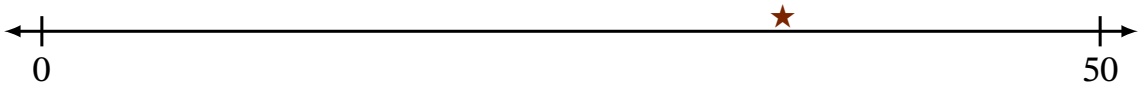

11

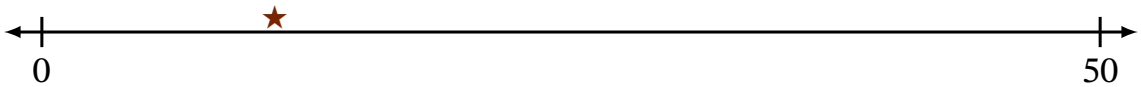

49

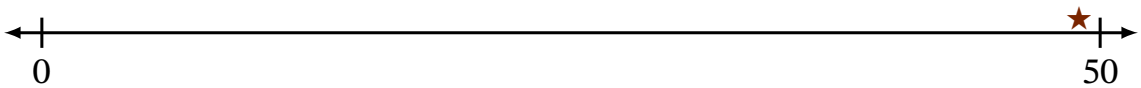

37

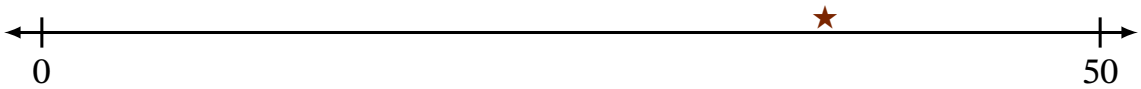

20

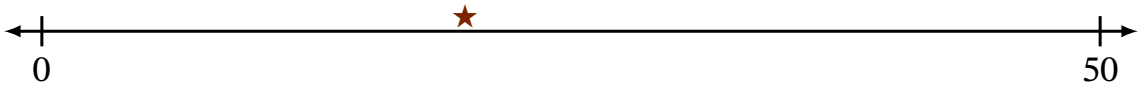

29

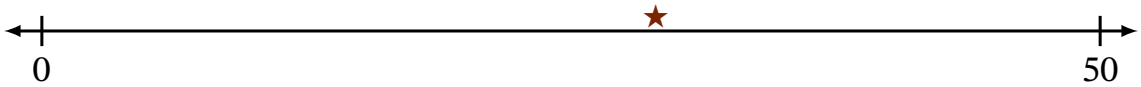

21

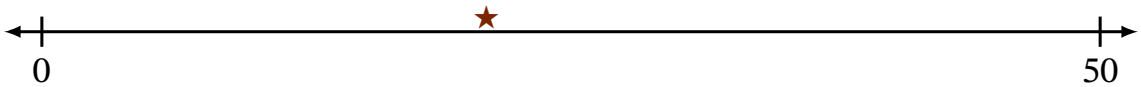

43

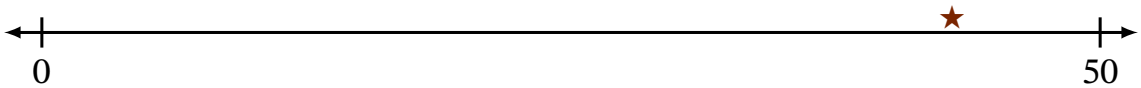

6

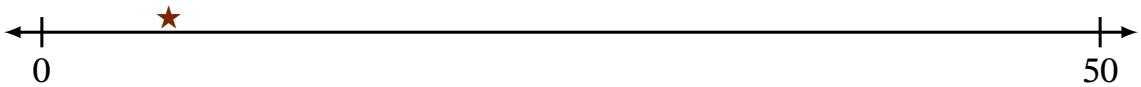

5

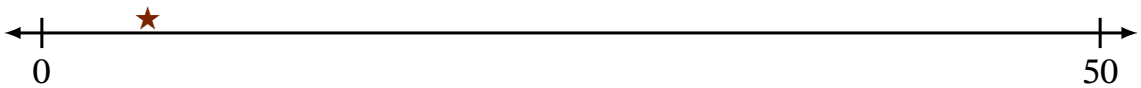

Colocar Números en Rectas Numéricas (H)

Nombre: _____ Fecha: _____ Puntuación: _____

Dibujen una estrella en el lugar de la recta numérica donde se encontraría cada número.

40
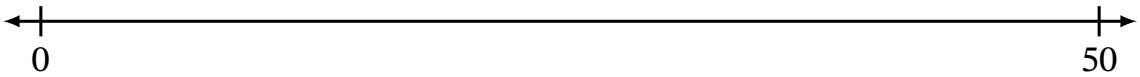

1
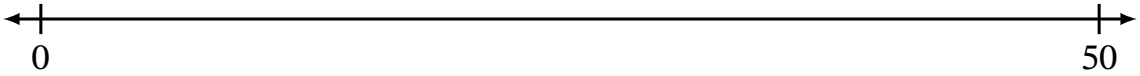

22
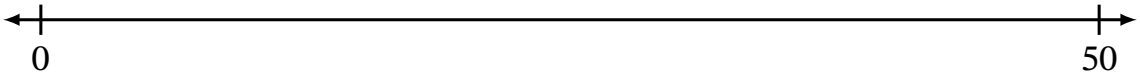

47
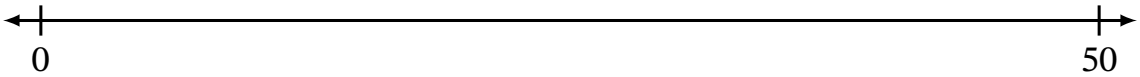

26
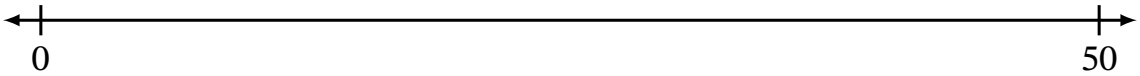

42
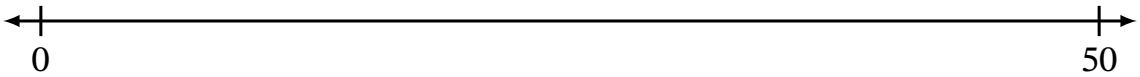

15
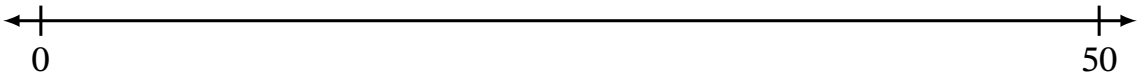

8
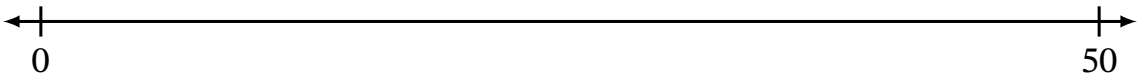

18
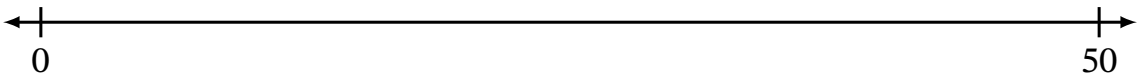

31
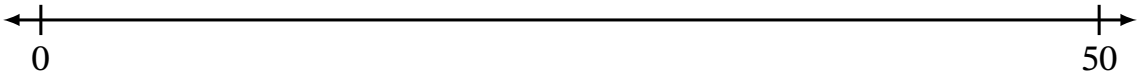

Colocar Números en Rectas Numéricas (H) Respuestas

Nombre: _____ Fecha: _____ Puntuación: _____

Dibujen una estrella en el lugar de la recta numérica donde se encontraría cada número.

40
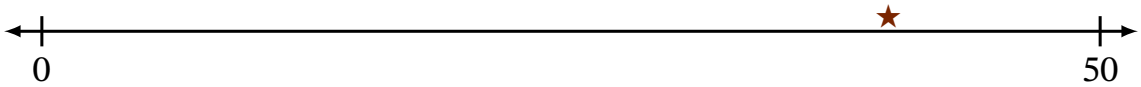

1
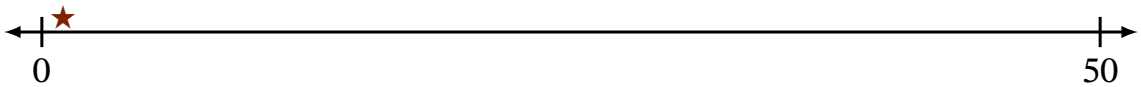

22
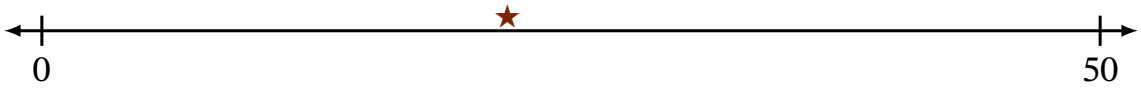

47
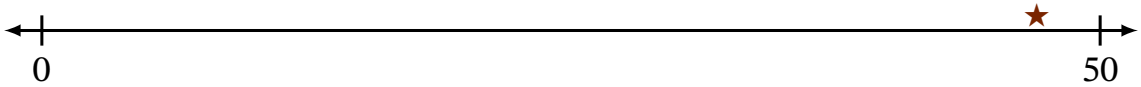

26
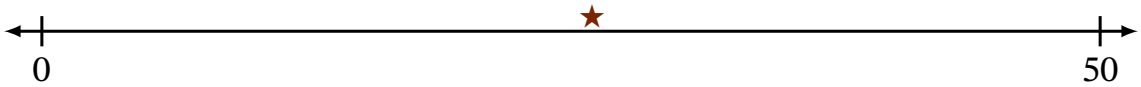

42
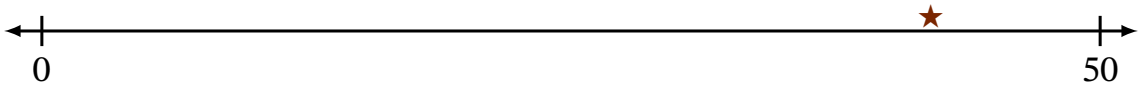

15
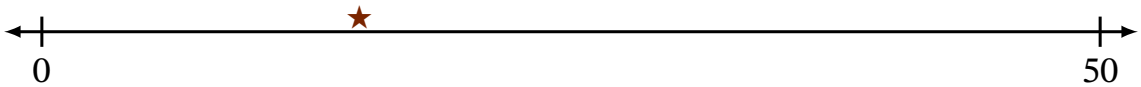

8
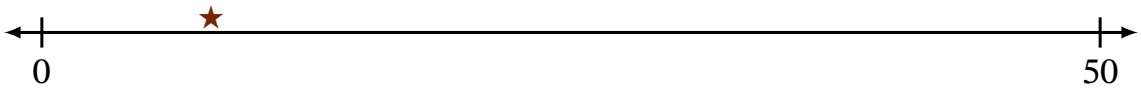

18
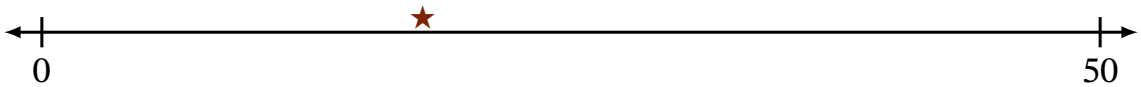

31
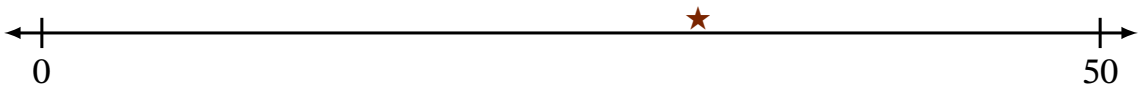

Colocar Números en Rectas Numéricas (I)

Nombre: _____ Fecha: _____ Puntuación: _____

Dibujen una estrella en el lugar de la recta numérica donde se encontraría cada número.

38

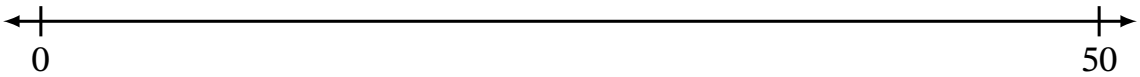

3

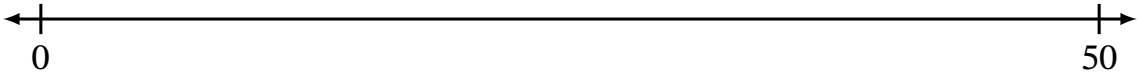

18

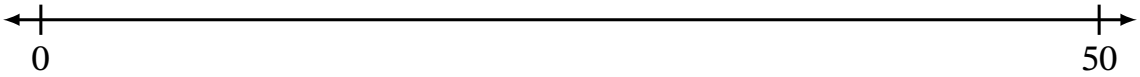

15

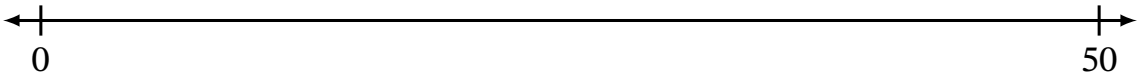

26

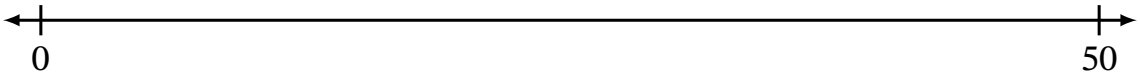

43

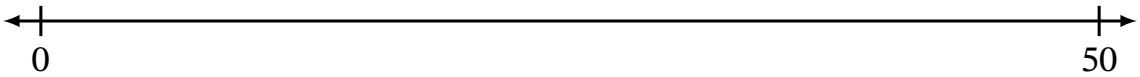

25

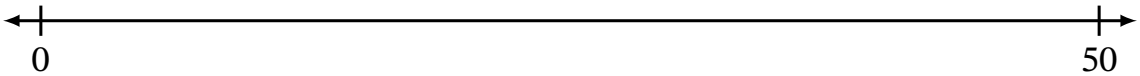

9

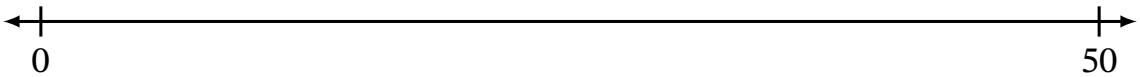

46

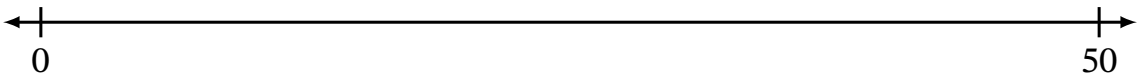

34

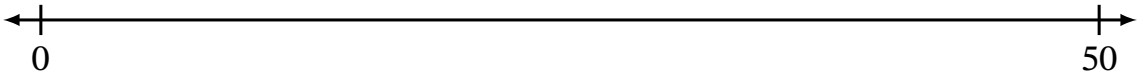

Colocar Números en Rectas Numéricas (I) Respuestas

Nombre: _____ Fecha: _____ Puntuación: _____

Dibujen una estrella en el lugar de la recta numérica donde se encontraría cada número.

38

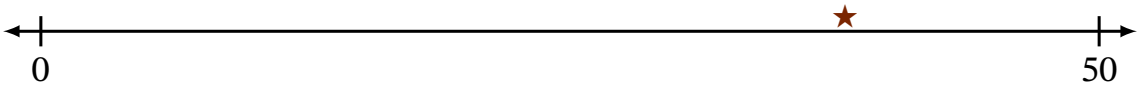

3

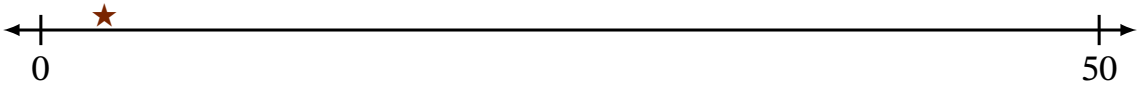

18

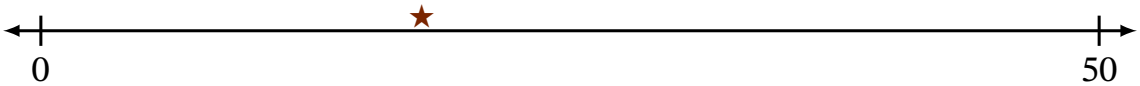

15

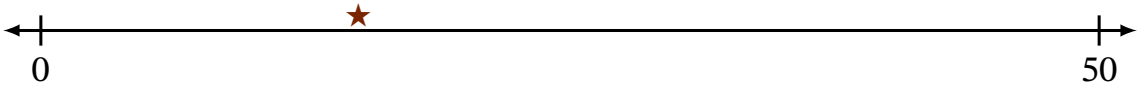

26

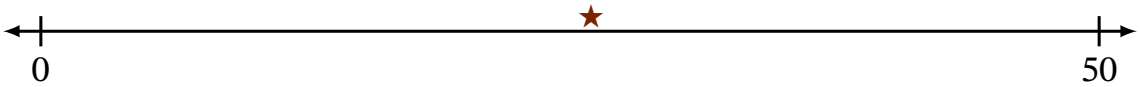

43

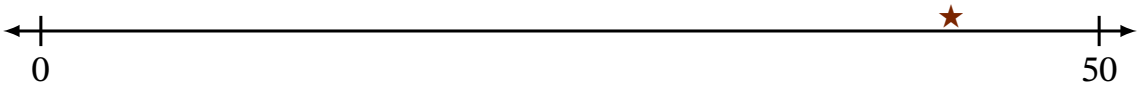

25

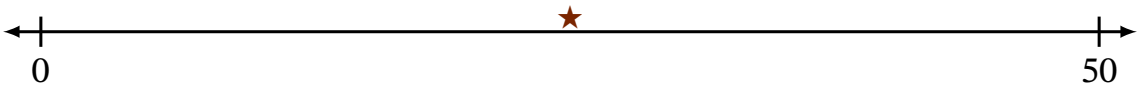

9

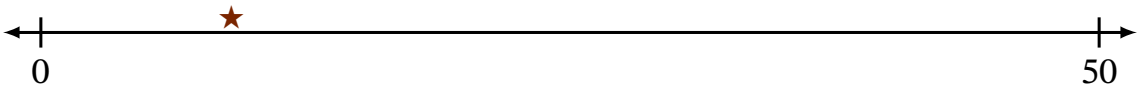

46

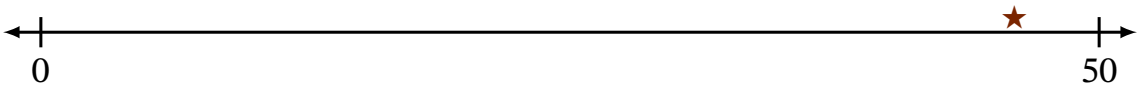

34

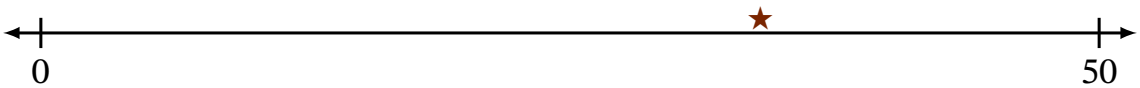

Colocar Números en Rectas Numéricas (J)

Nombre: _____ Fecha: _____ Puntuación: _____

Dibujen una estrella en el lugar de la recta numérica donde se encontraría cada número.

38
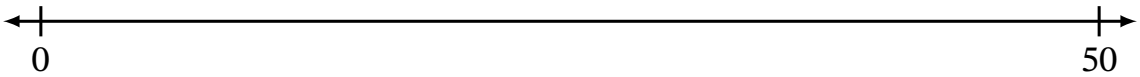

33
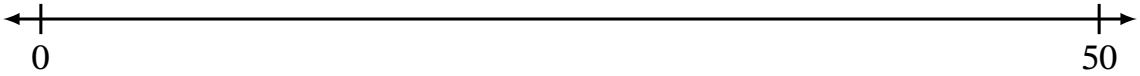

2
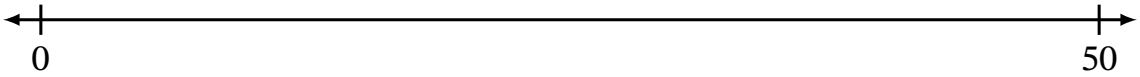

19
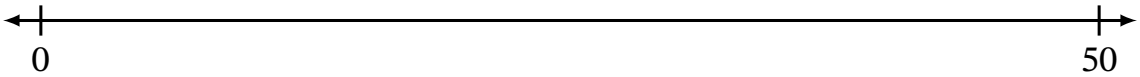

43
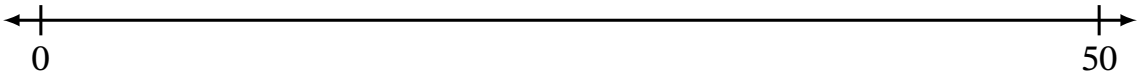

47
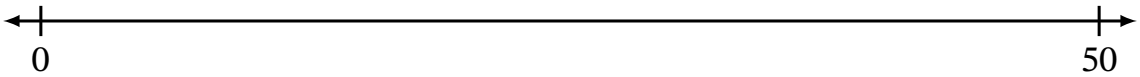

26
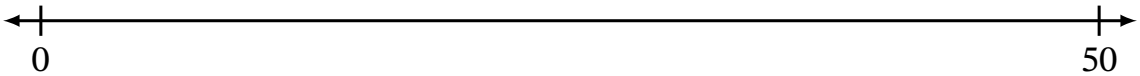

9
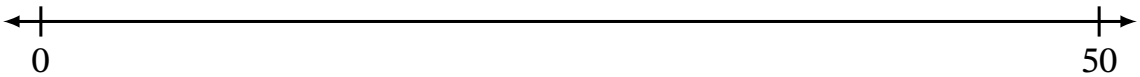

25
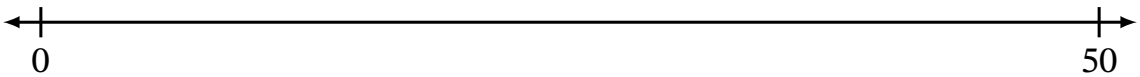

14
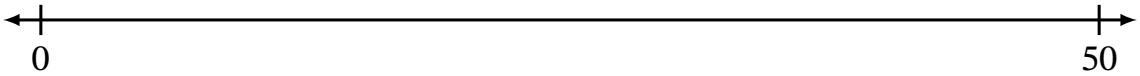

Colocar Números en Rectas Numéricas (J) Respuestas

Nombre: _____ Fecha: _____ Puntuación: _____

Dibujen una estrella en el lugar de la recta numérica donde se encontraría cada número.

38

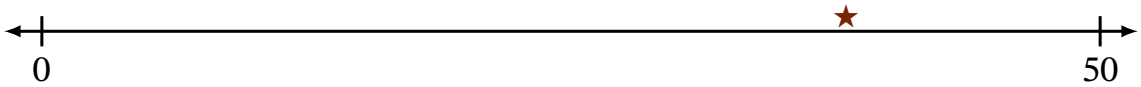

33

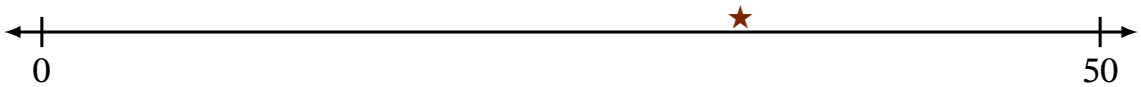

2

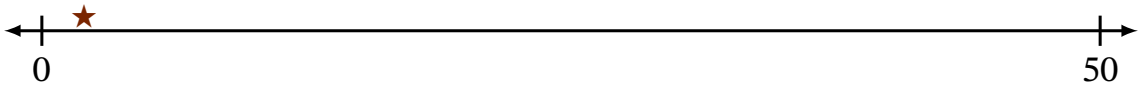

19

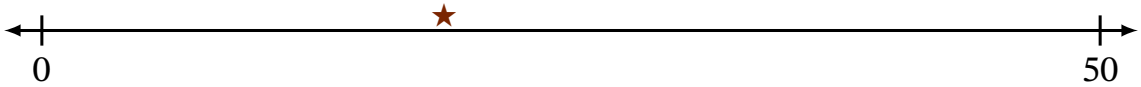

43

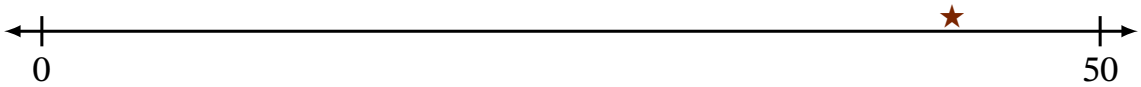

47

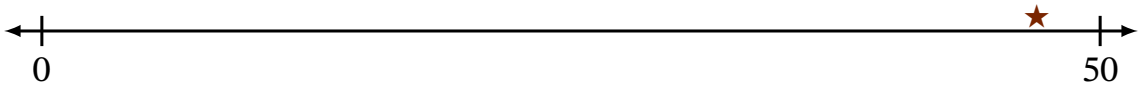

26

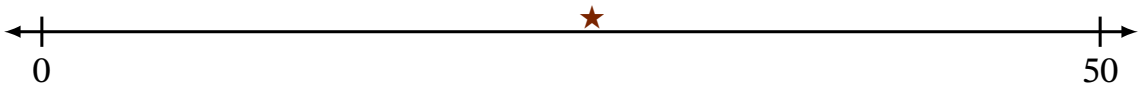

9

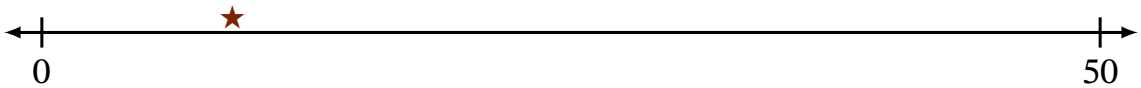

25

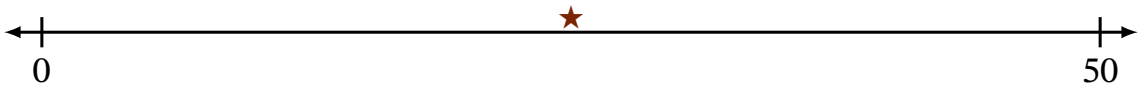

14

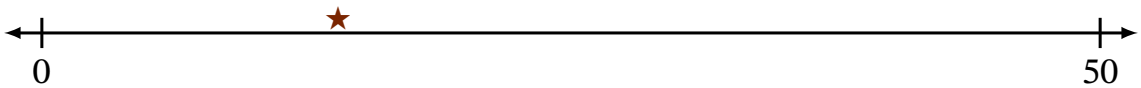