Colocar Números en Rectas Numéricas (A)

Nombre: _____ Fecha: _____ Puntuación: _____

Dibujen una estrella en el lugar de la recta numérica donde se encontraría cada número.

10

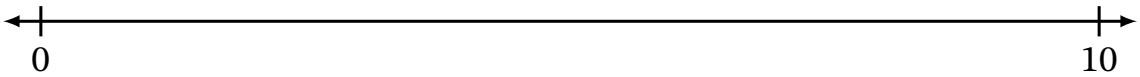

0

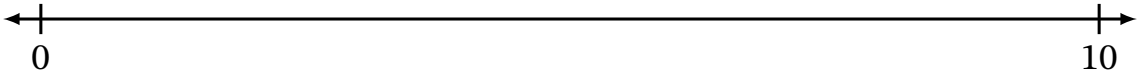

3

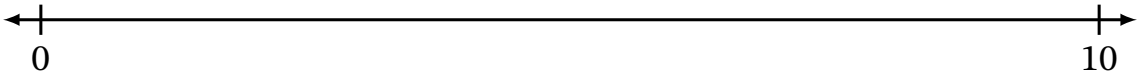

6

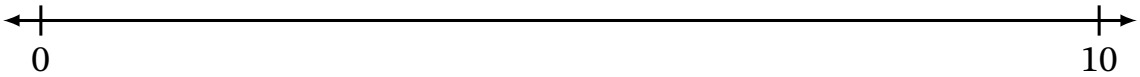

7

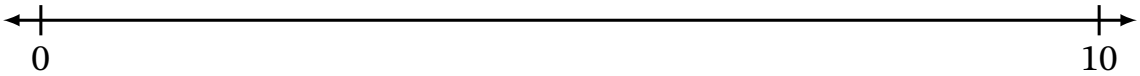

8

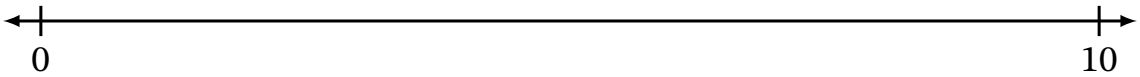

2

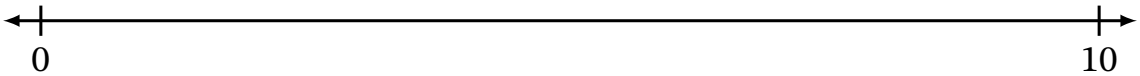

4

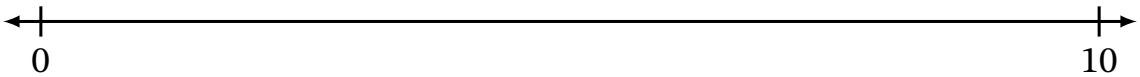

9

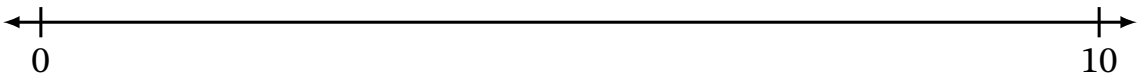

5

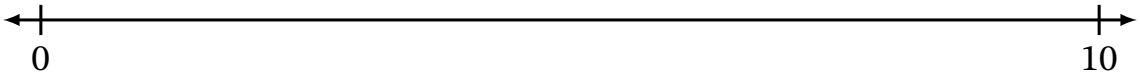

Colocar Números en Rectas Numéricas (A) Respuestas

Nombre: _____ Fecha: _____ Puntuación: _____

Dibujen una estrella en el lugar de la recta numérica donde se encontraría cada número.

10

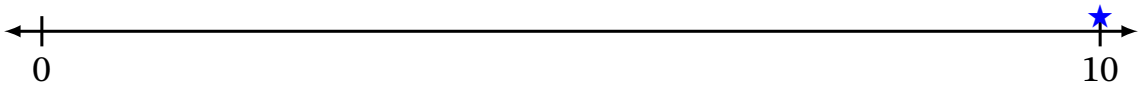

0

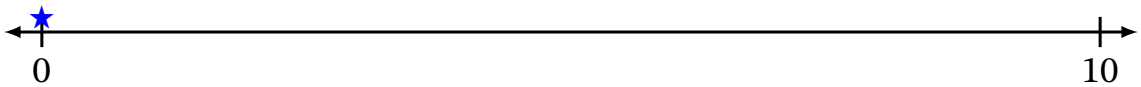

3

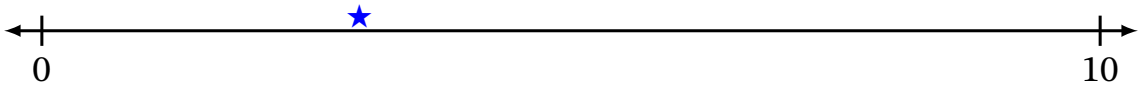

6

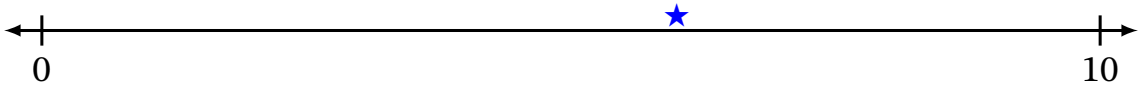

7

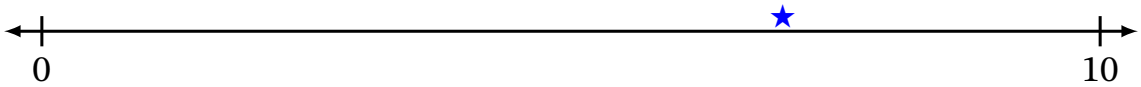

8

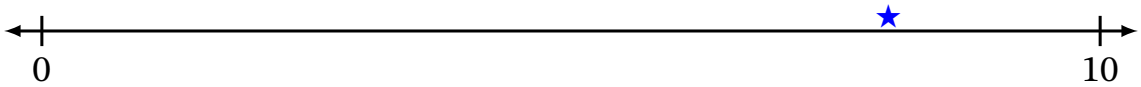

2

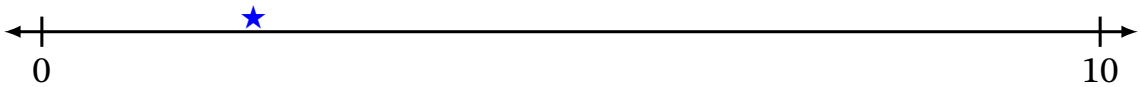

4

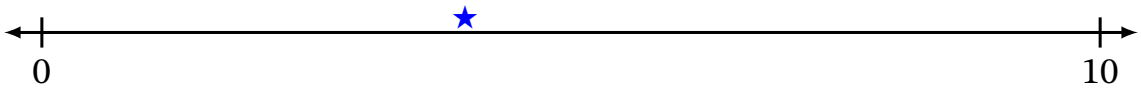

9

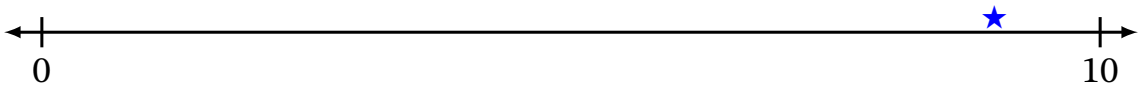

5

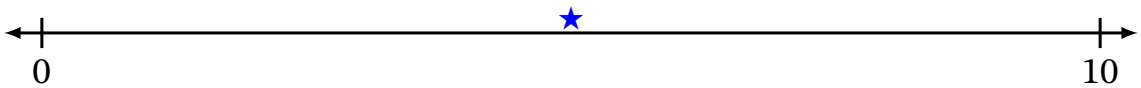

Colocar Números en Rectas Numéricas (B)

Nombre: _____ Fecha: _____ Puntuación: _____

Dibujen una estrella en el lugar de la recta numérica donde se encontraría cada número.

9

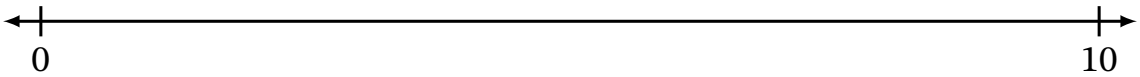

10

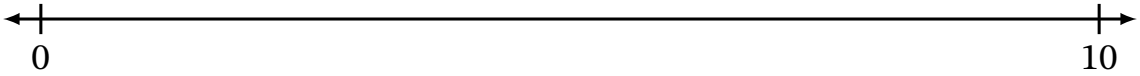

2

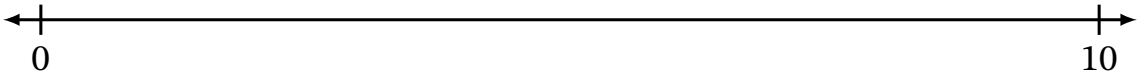

0

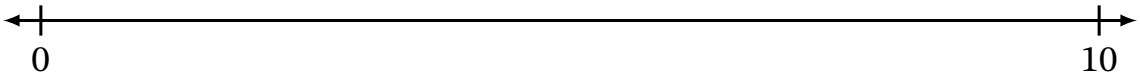

7

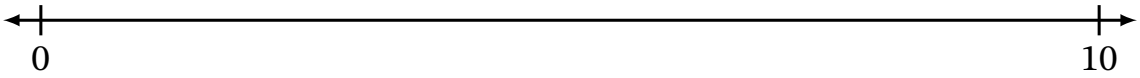

4

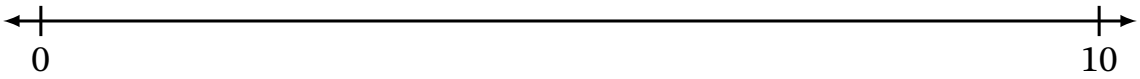

8

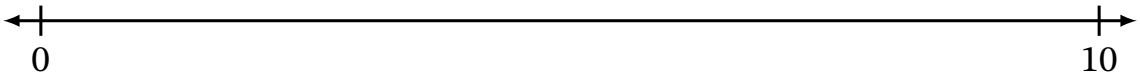

6

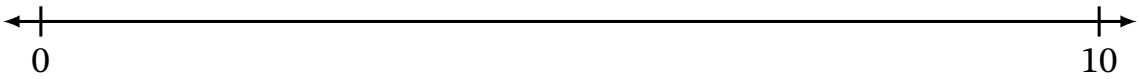

5

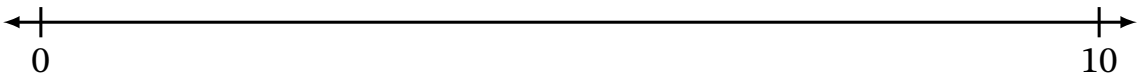

3

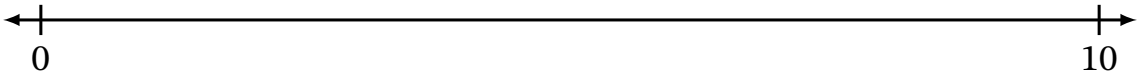

Colocar Números en Rectas Numéricas (B) Respuestas

Nombre: _____ Fecha: _____ Puntuación: _____

Dibujen una estrella en el lugar de la recta numérica donde se encontraría cada número.

9

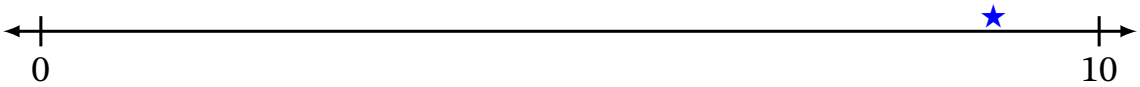

10

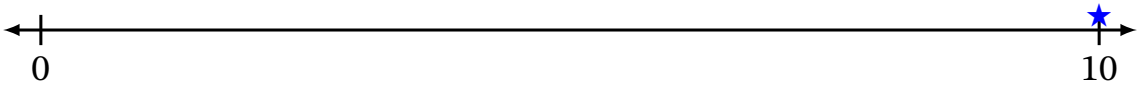

2

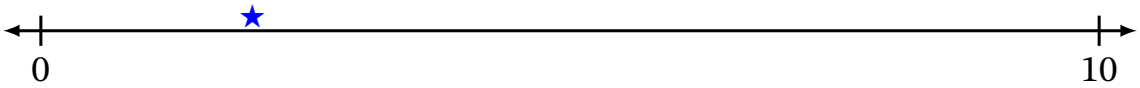

0

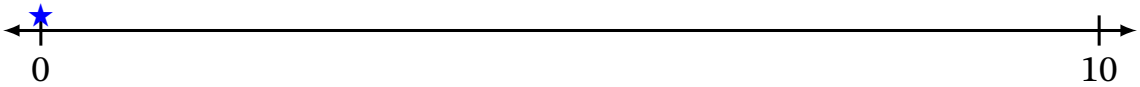

7

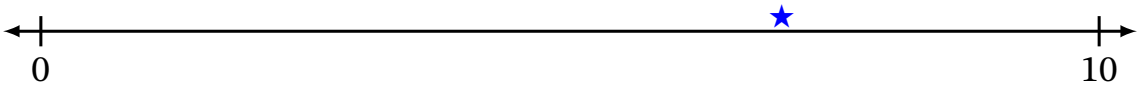

4

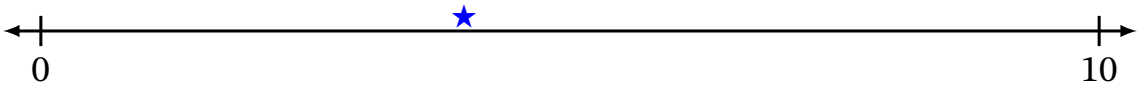

8

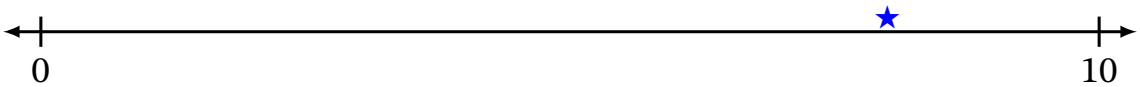

6

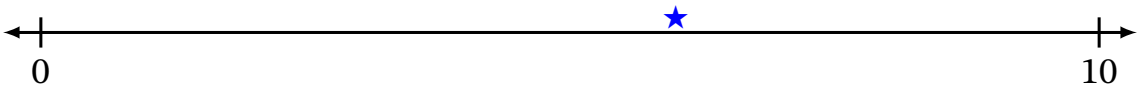

5

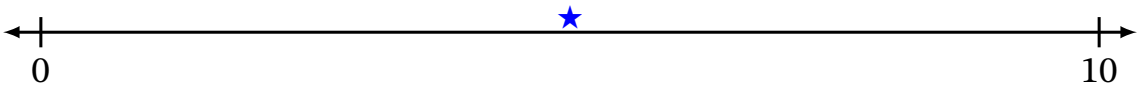

3

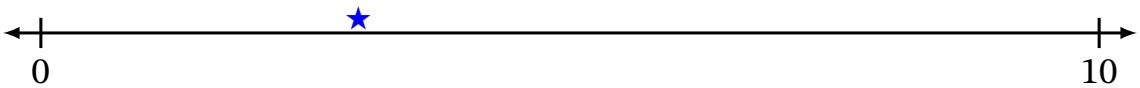

Colocar Números en Rectas Numéricas (C)

Nombre: _____ Fecha: _____ Puntuación: _____

Dibujen una estrella en el lugar de la recta numérica donde se encontraría cada número.

8

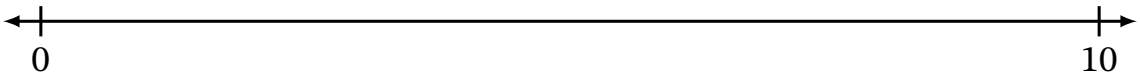

10

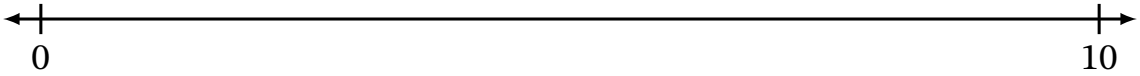

9

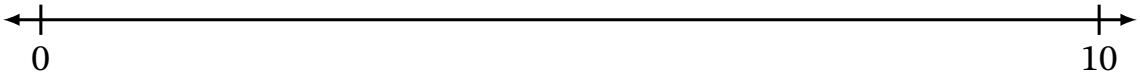

2

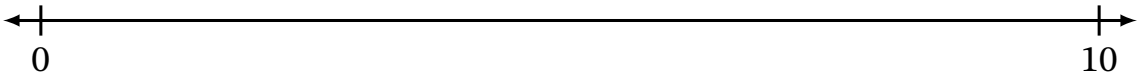

1

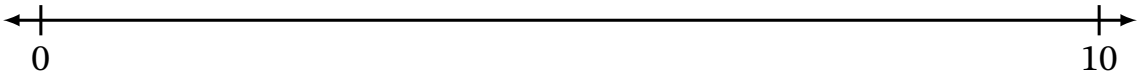

3

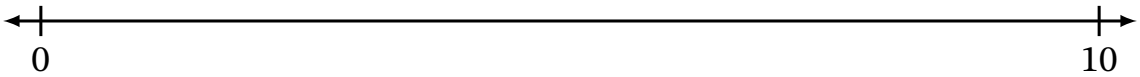

6

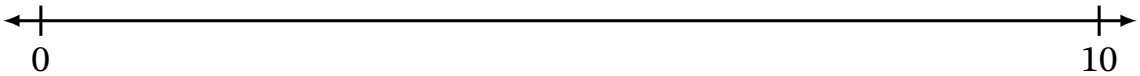

4

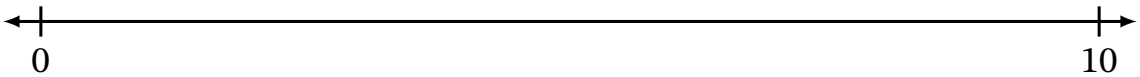

7

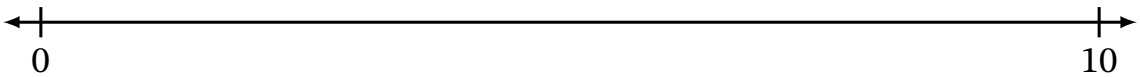

5

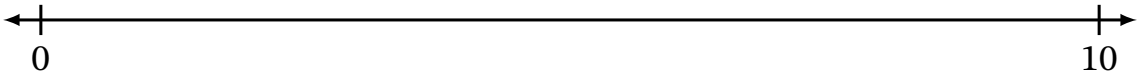

Colocar Números en Rectas Numéricas (C) Respuestas

Nombre: _____ Fecha: _____ Puntuación: _____

Dibujen una estrella en el lugar de la recta numérica donde se encontraría cada número.

8

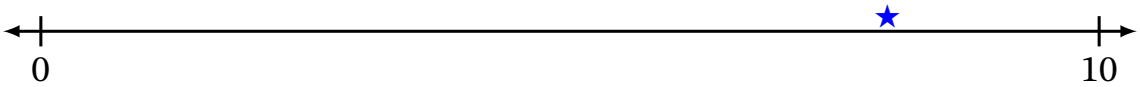

10

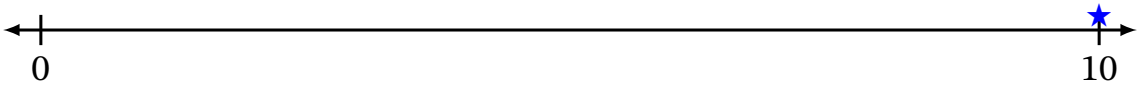

9

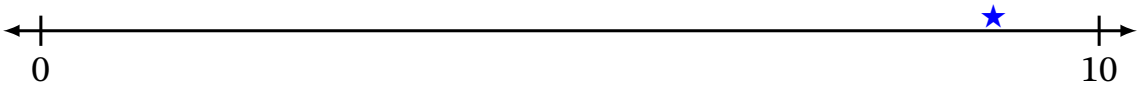

2

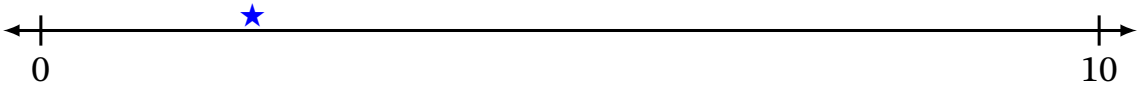

1

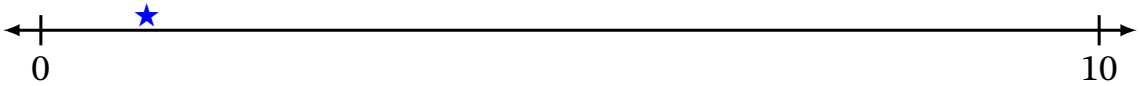

3

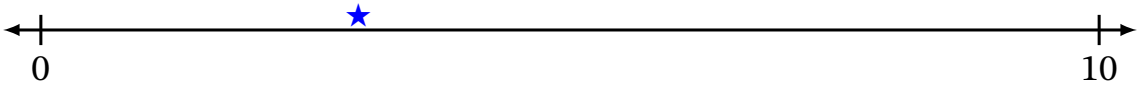

6

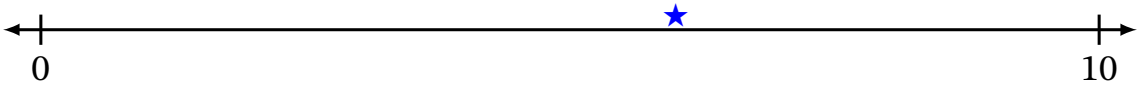

4

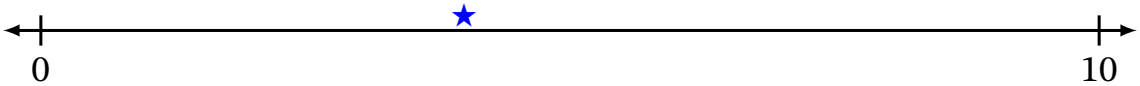

7

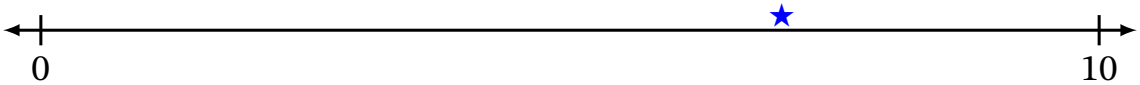

5

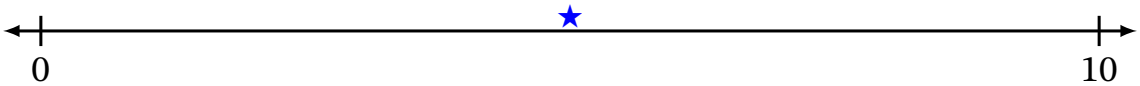

Colocar Números en Rectas Numéricas (D)

Nombre: _____ Fecha: _____ Puntuación: _____

Dibujen una estrella en el lugar de la recta numérica donde se encontraría cada número.

2

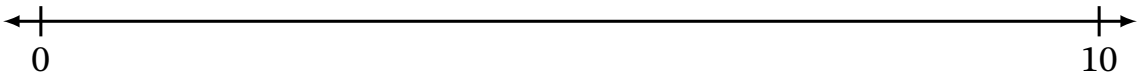

4

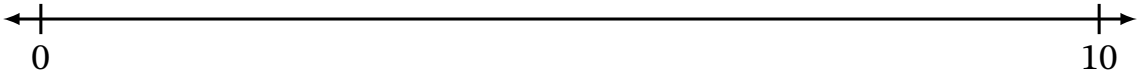

3

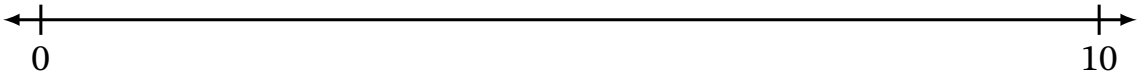

0

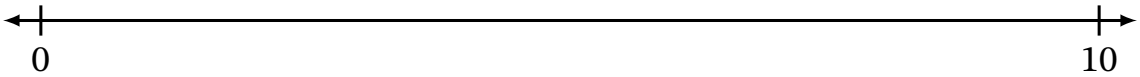

9

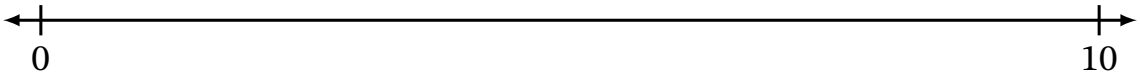

10

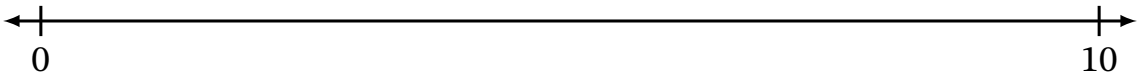

7

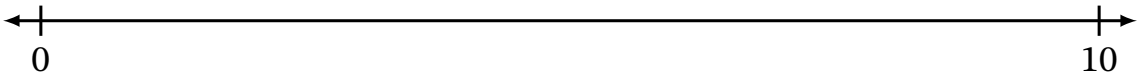

6

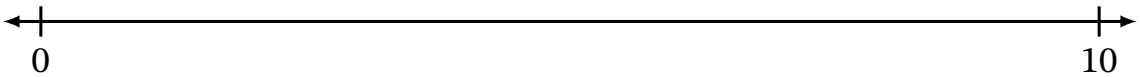

8

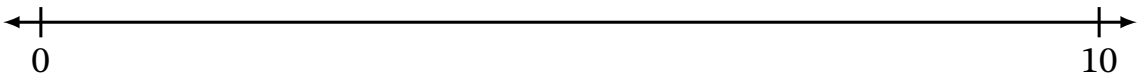

5

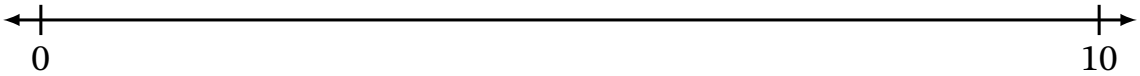

Colocar Números en Rectas Numéricas (D) Respuestas

Nombre: _____ Fecha: _____ Puntuación: _____

Dibujen una estrella en el lugar de la recta numérica donde se encontraría cada número.

2

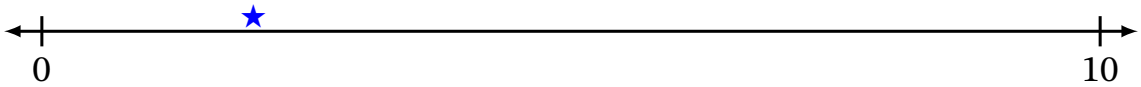

4

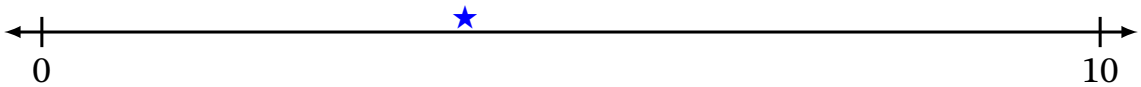

3

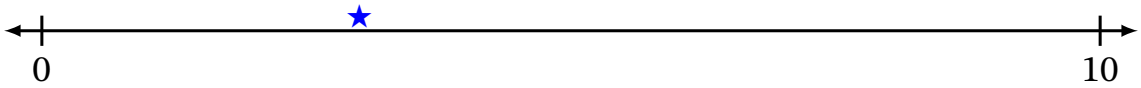

0

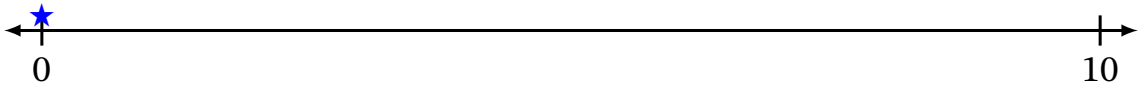

9

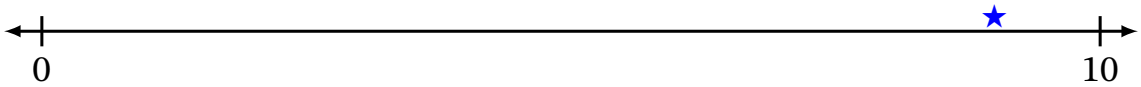

10

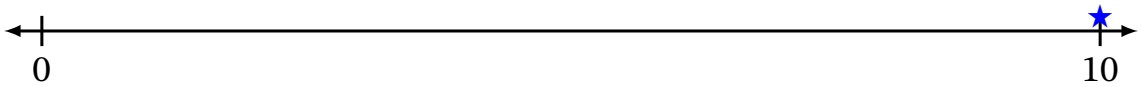

7

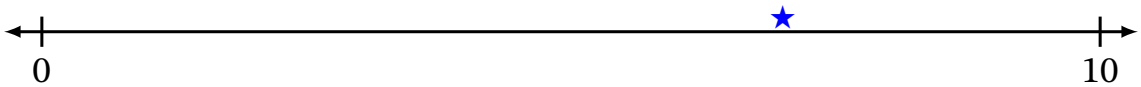

6

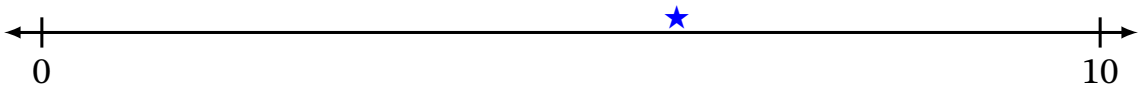

8

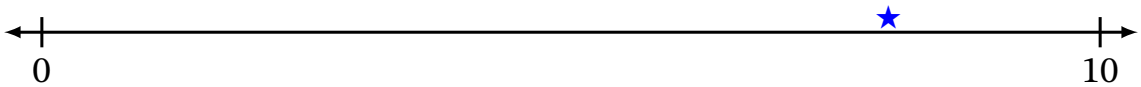

5

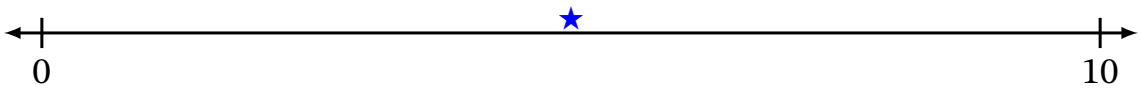

Colocar Números en Rectas Numéricas (E)

Nombre: _____ Fecha: _____ Puntuación: _____

Dibujen una estrella en el lugar de la recta numérica donde se encontraría cada número.

8

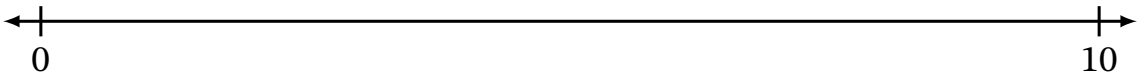

10

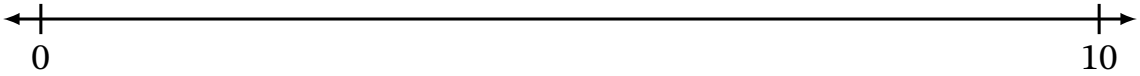

6

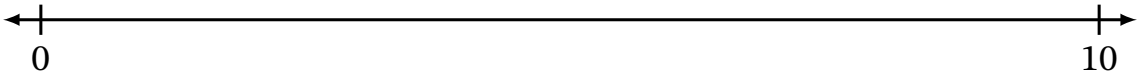

5

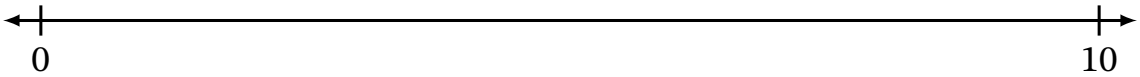

7

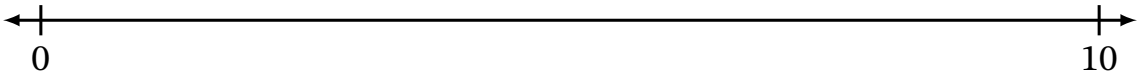

2

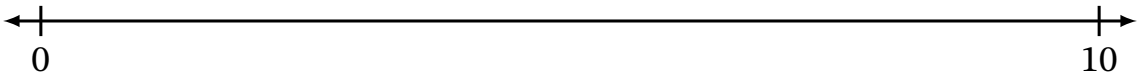

9

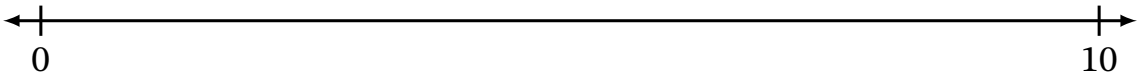

4

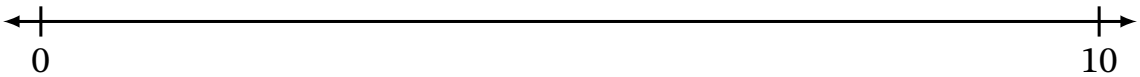

3

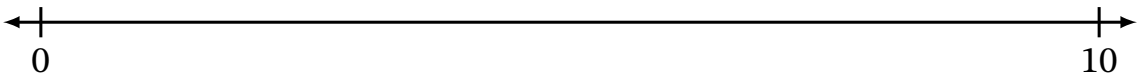

1

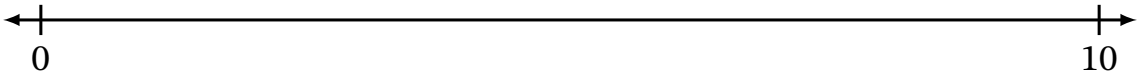

Colocar Números en Rectas Numéricas (E) Respuestas

Nombre: _____ Fecha: _____ Puntuación: _____

Dibujen una estrella en el lugar de la recta numérica donde se encontraría cada número.

8

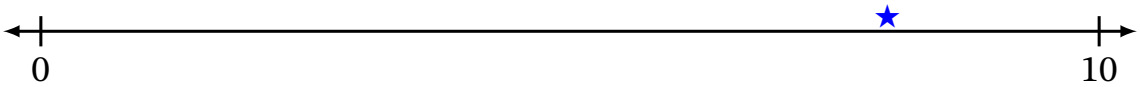

10

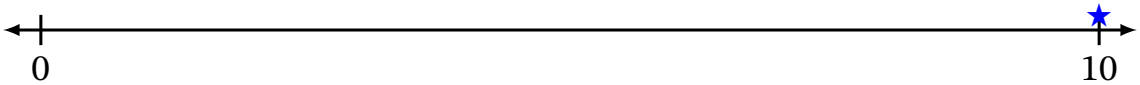

6

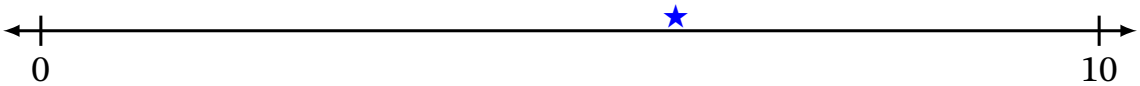

5

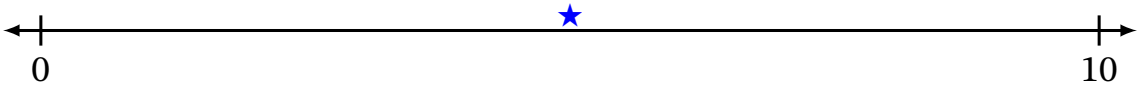

7

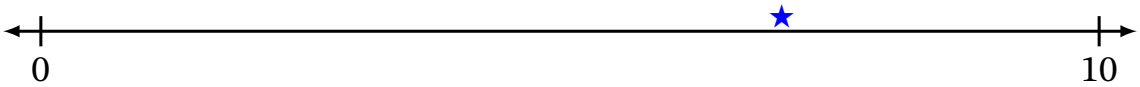

2

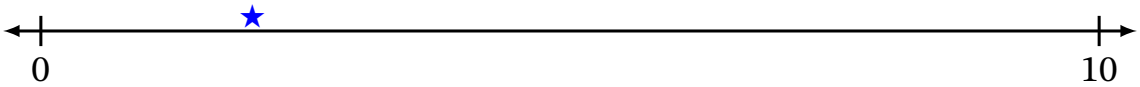

9

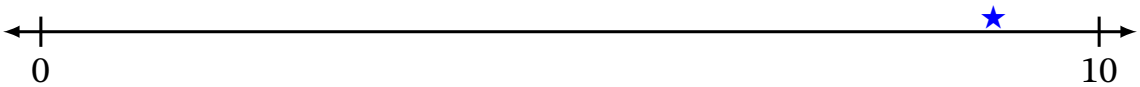

4

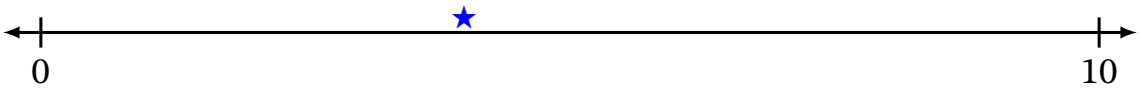

3

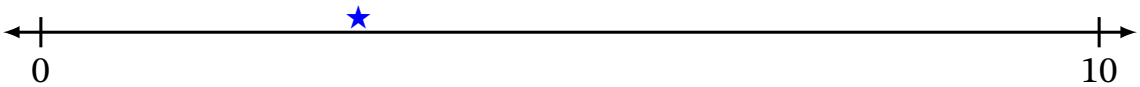

1

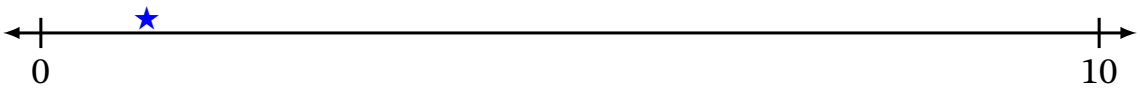

Colocar Números en Rectas Numéricas (F)

Nombre: _____ Fecha: _____ Puntuación: _____

Dibujen una estrella en el lugar de la recta numérica donde se encontraría cada número.

9

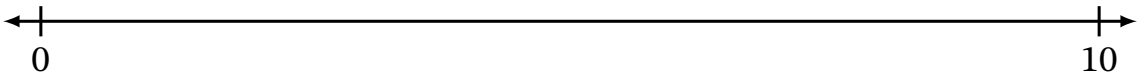

1

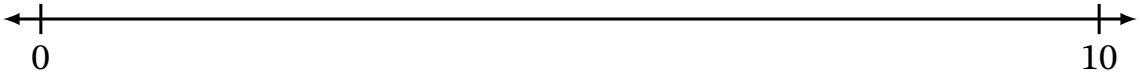

2

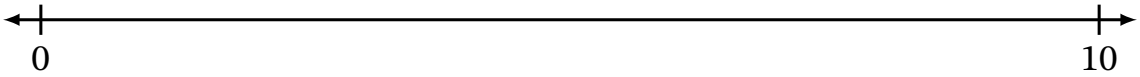

6

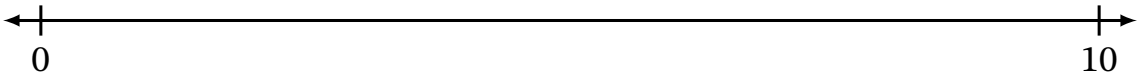

7

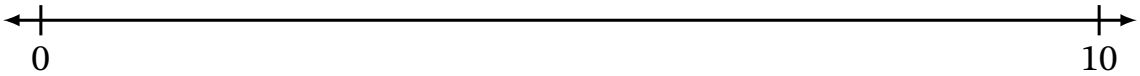

4

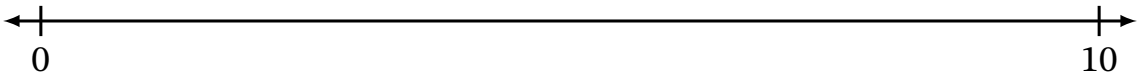

3

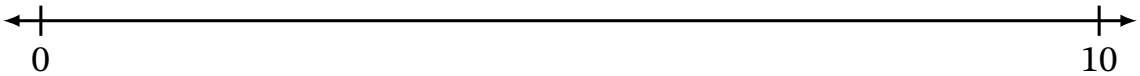

10

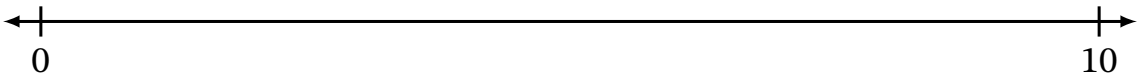

5

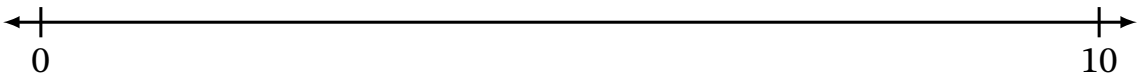

8

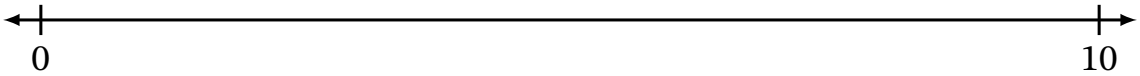

Colocar Números en Rectas Numéricas (F) Respuestas

Nombre: _____ Fecha: _____ Puntuación: _____

Dibujen una estrella en el lugar de la recta numérica donde se encontraría cada número.

9

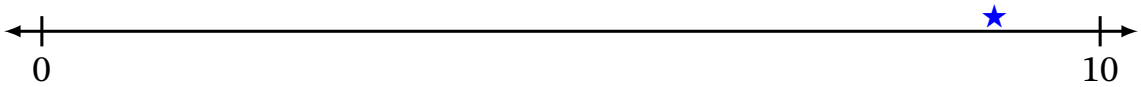

1

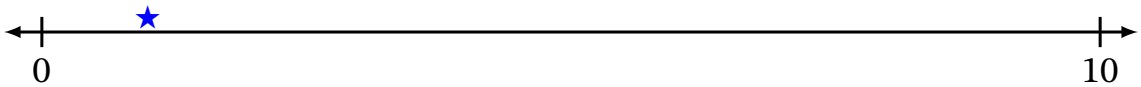

2

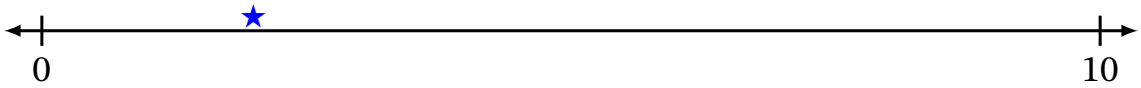

6

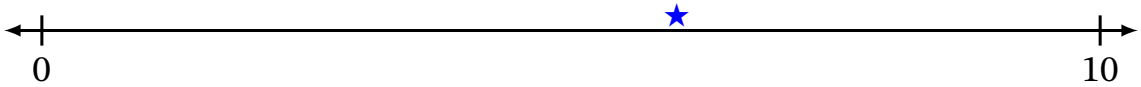

7

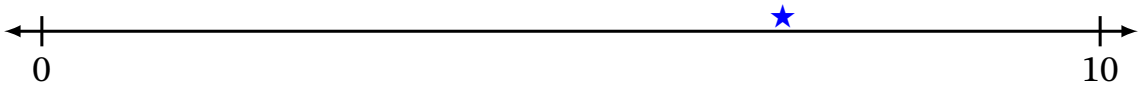

4

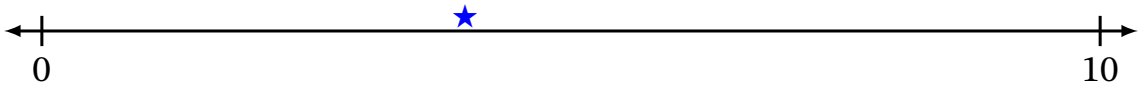

3

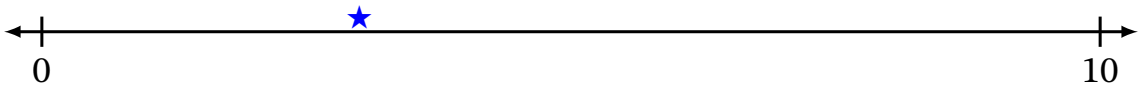

10

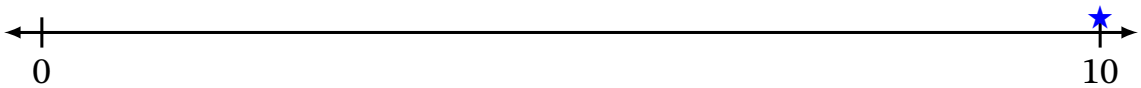

5

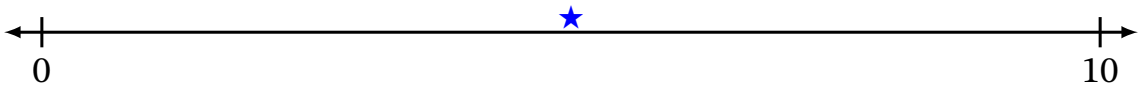

8

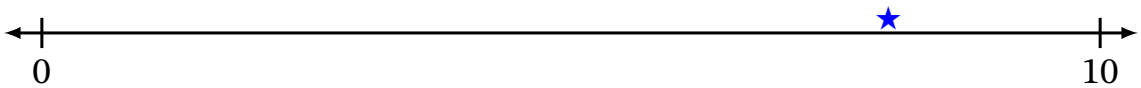

Colocar Números en Rectas Numéricas (G)

Nombre: _____ Fecha: _____ Puntuación: _____

Dibujen una estrella en el lugar de la recta numérica donde se encontraría cada número.

3

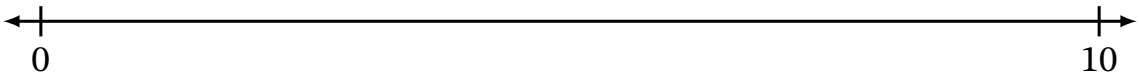

0

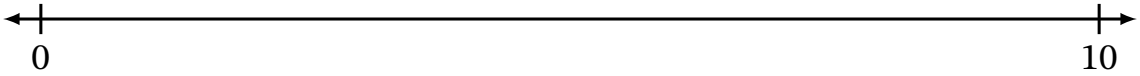

2

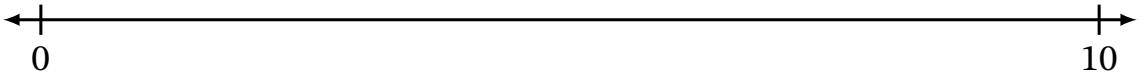

8

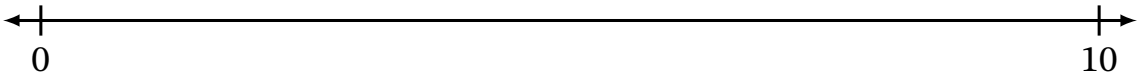

6

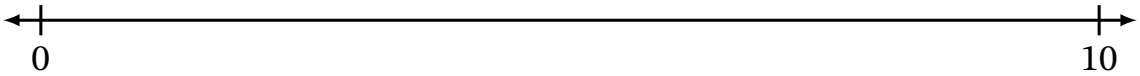

5

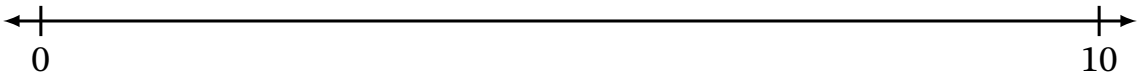

4

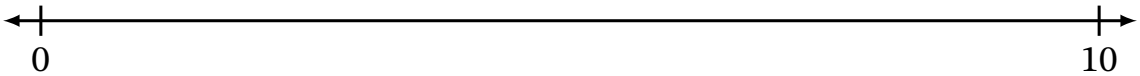

9

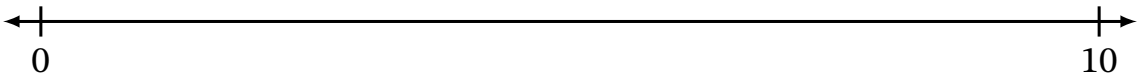

10

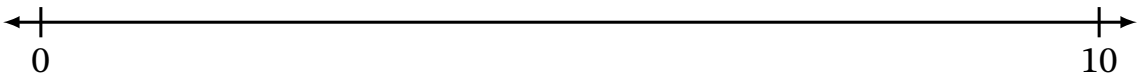

7

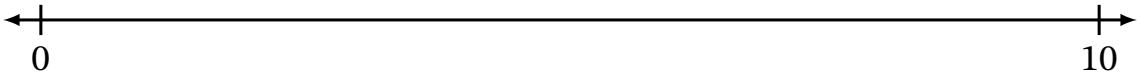

Colocar Números en Rectas Numéricas (G) Respuestas

Nombre: _____ Fecha: _____ Puntuación: _____

Dibujen una estrella en el lugar de la recta numérica donde se encontraría cada número.

3

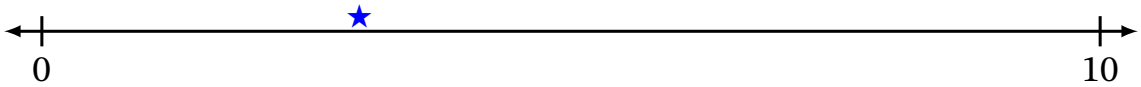

0

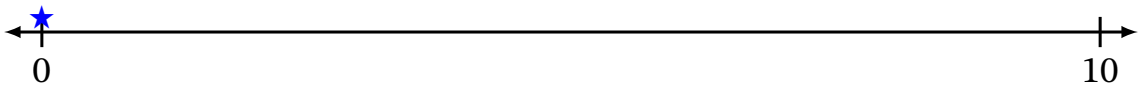

2

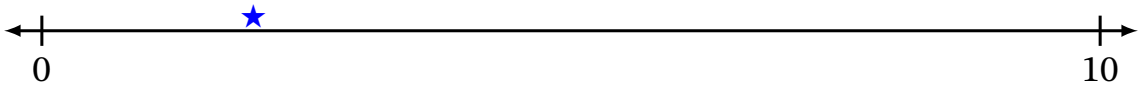

8

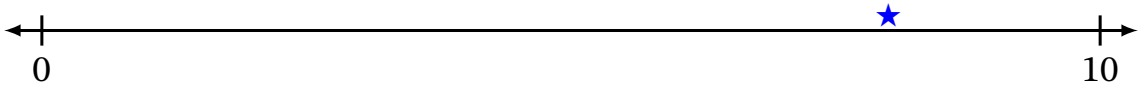

6

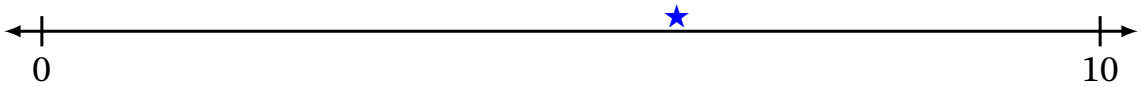

5

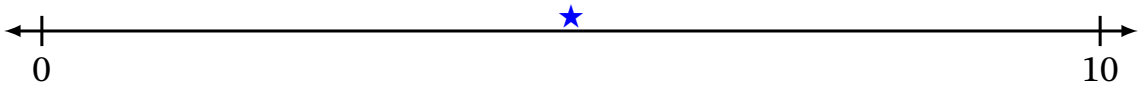

4

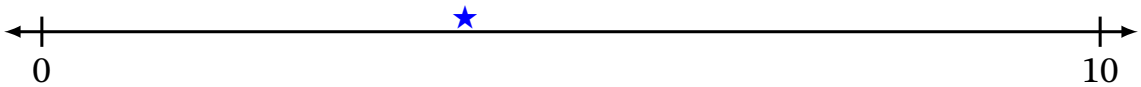

9

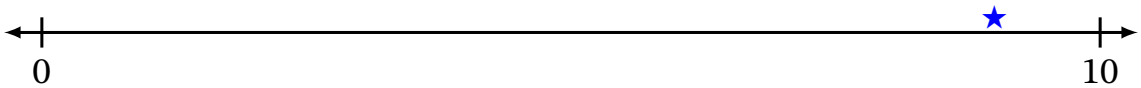

10

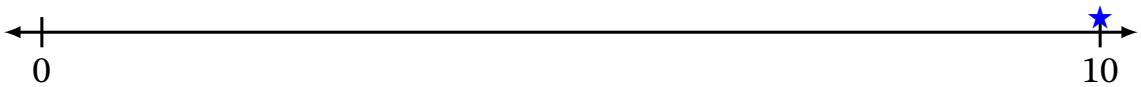

7

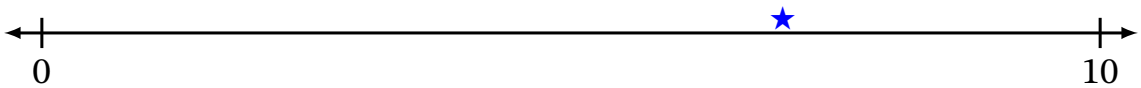

Colocar Números en Rectas Numéricas (H)

Nombre: _____ Fecha: _____ Puntuación: _____

Dibujen una estrella en el lugar de la recta numérica donde se encontraría cada número.

6

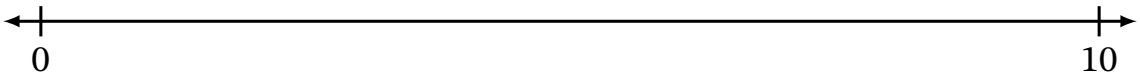

2

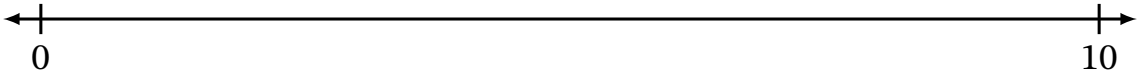

8

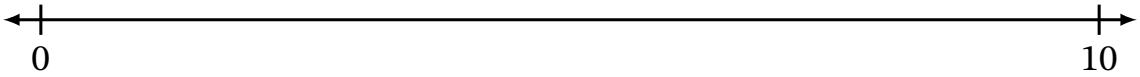

0

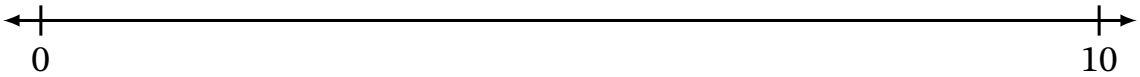

3

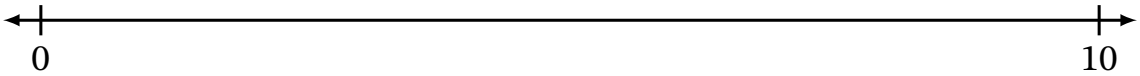

9

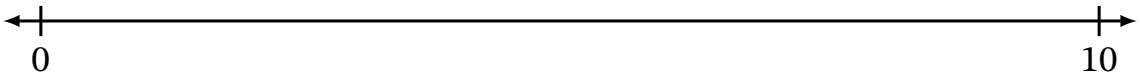

10

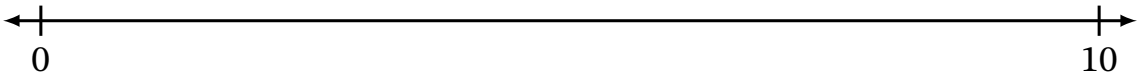

7

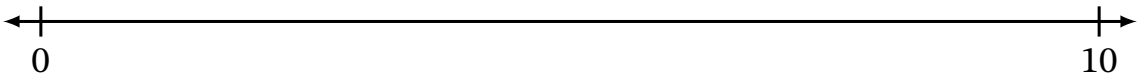

5

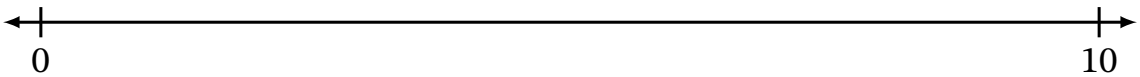

4

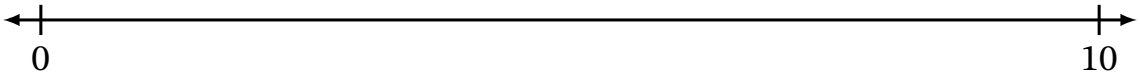

Colocar Números en Rectas Numéricas (H) Respuestas

Nombre: _____ Fecha: _____ Puntuación: _____

Dibujen una estrella en el lugar de la recta numérica donde se encontraría cada número.

6
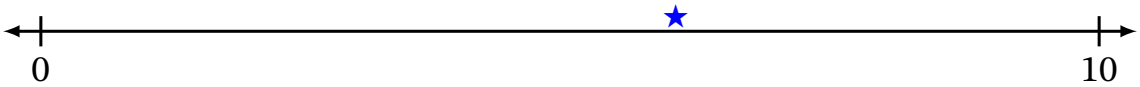

2
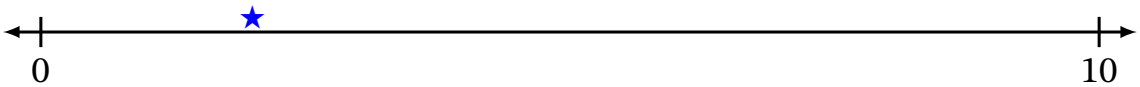

8
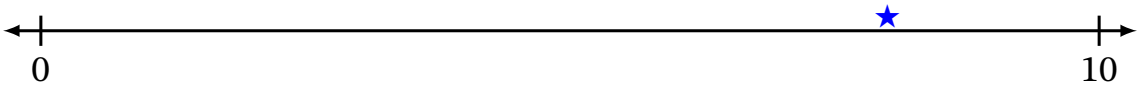

0
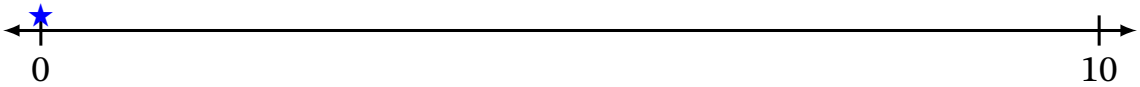

3
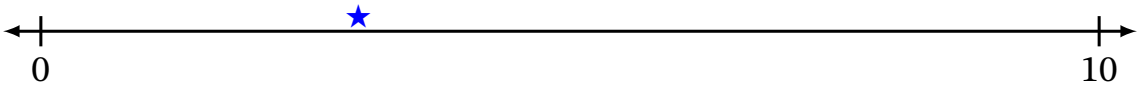

9
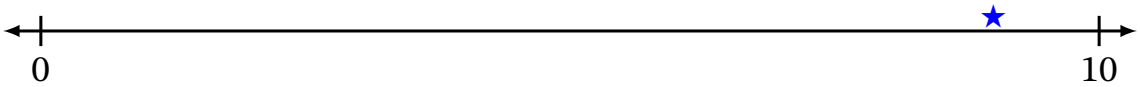

10
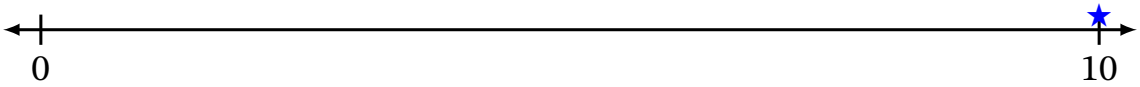

7
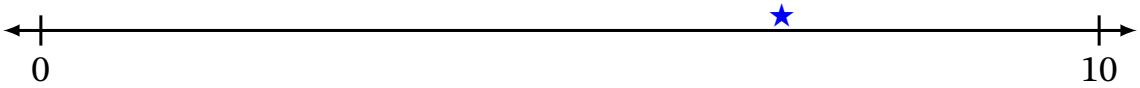

5
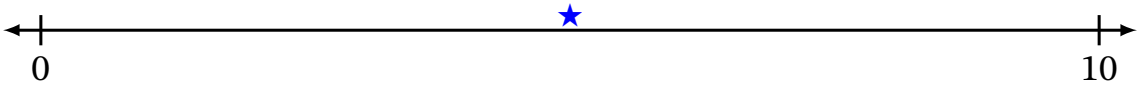

4
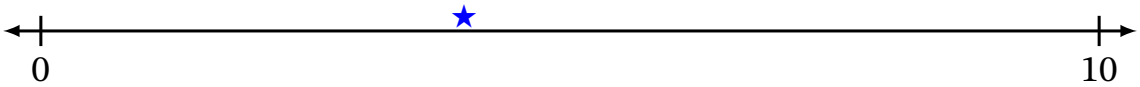

Colocar Números en Rectas Numéricas (I)

Nombre: _____ Fecha: _____ Puntuación: _____

Dibujen una estrella en el lugar de la recta numérica donde se encontraría cada número.

3

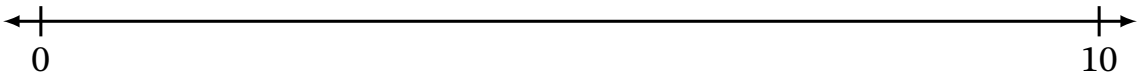

2

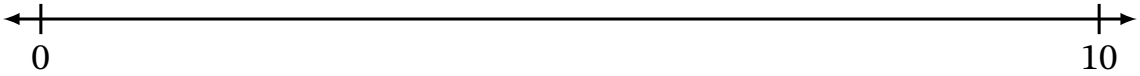

5

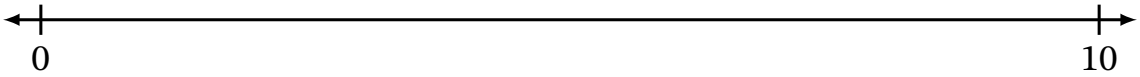

7

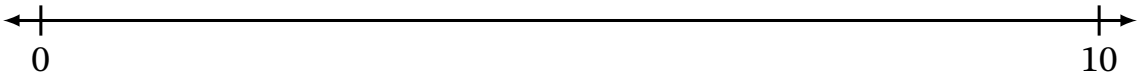

8

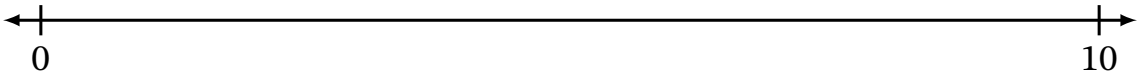

4

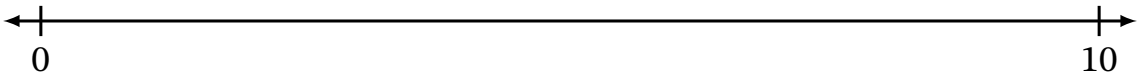

1

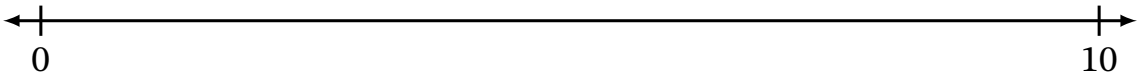

6

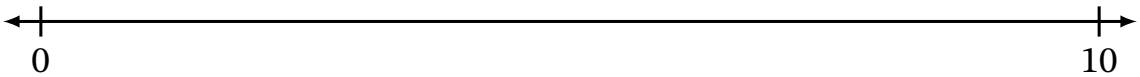

10

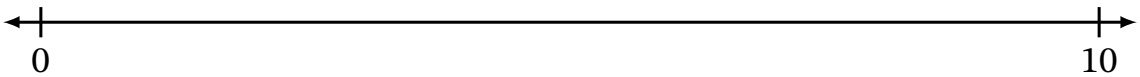

9

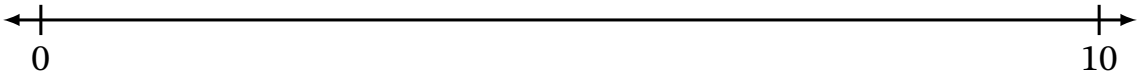

Colocar Números en Rectas Numéricas (I) Respuestas

Nombre: _____ Fecha: _____ Puntuación: _____

Dibujen una estrella en el lugar de la recta numérica donde se encontraría cada número.

3

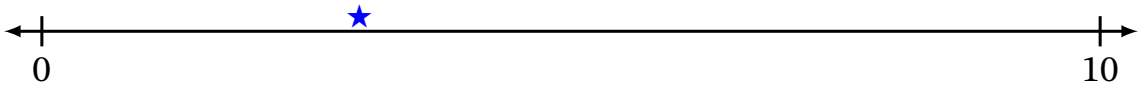

2

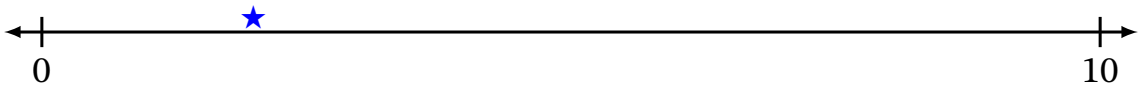

5

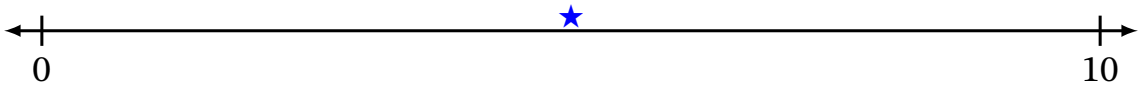

7

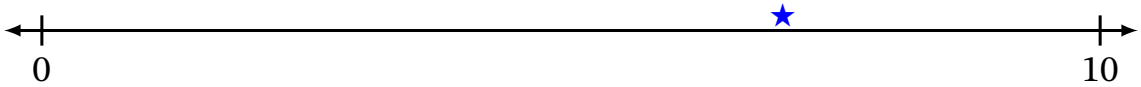

8

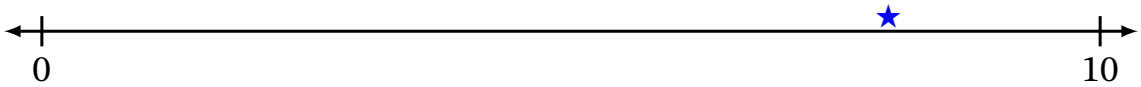

4

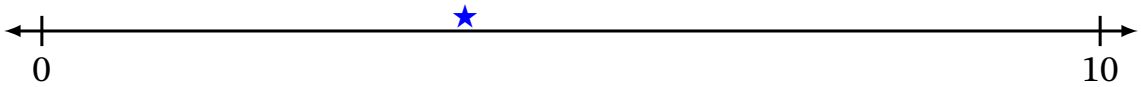

1

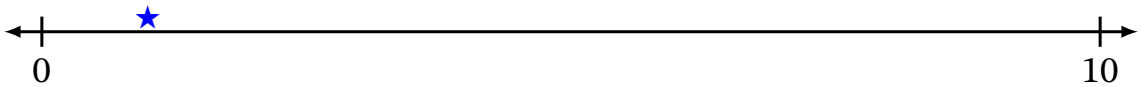

6

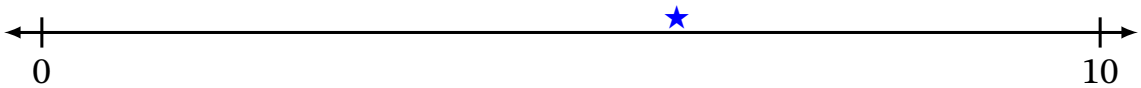

10

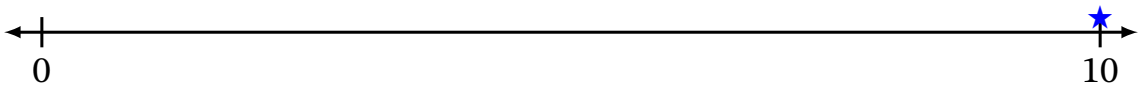

9

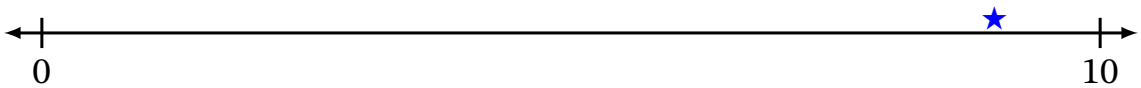

Colocar Números en Rectas Numéricas (J)

Nombre: _____ Fecha: _____ Puntuación: _____

Dibujen una estrella en el lugar de la recta numérica donde se encontraría cada número.

6

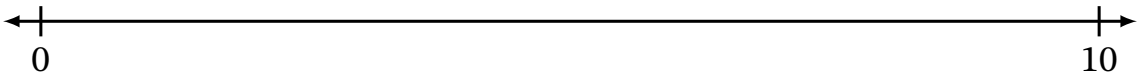

5

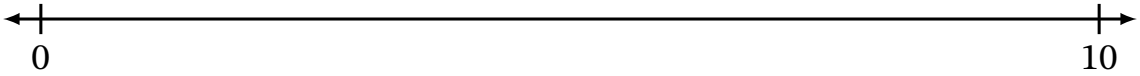

7

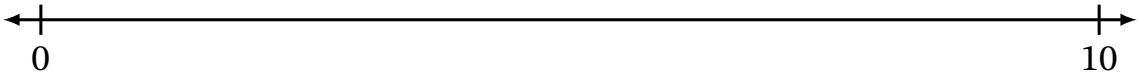

8

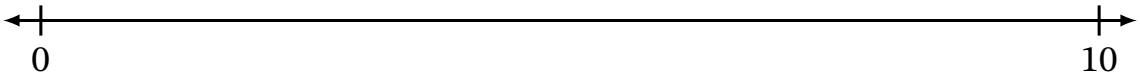

2

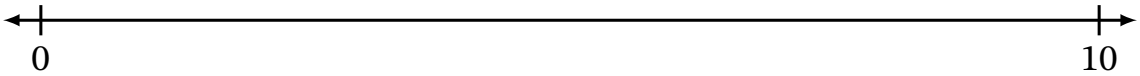

3

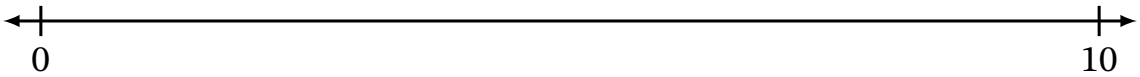

1

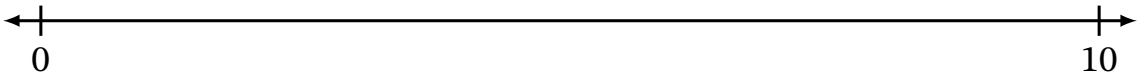

10

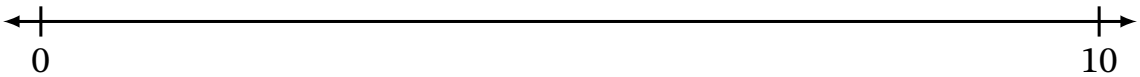

9

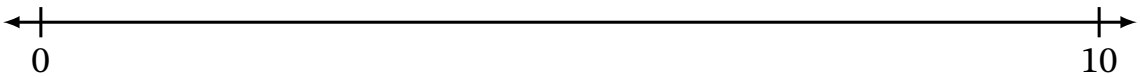

4

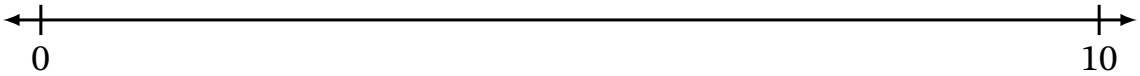

Colocar Números en Rectas Numéricas (J) Respuestas

Nombre: _____ Fecha: _____ Puntuación: _____

Dibujen una estrella en el lugar de la recta numérica donde se encontraría cada número.

6
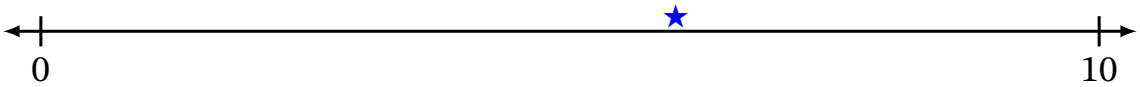

5
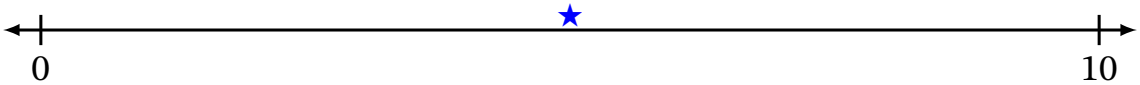

7
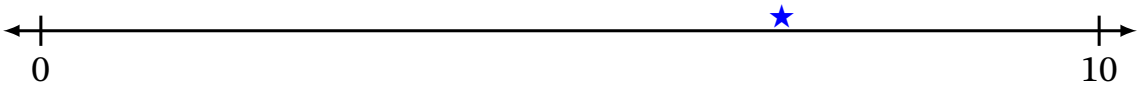

8
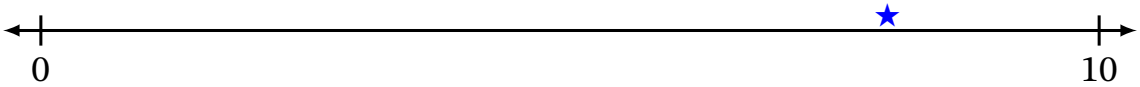

2
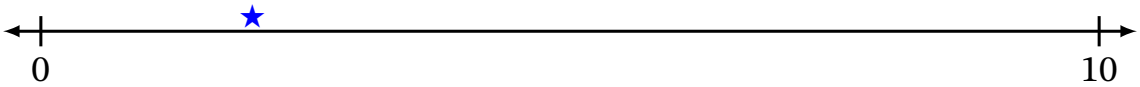

3
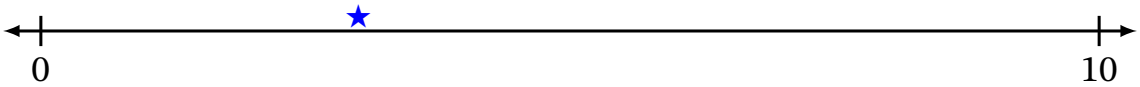

1
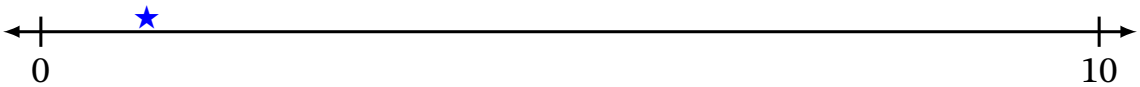

10
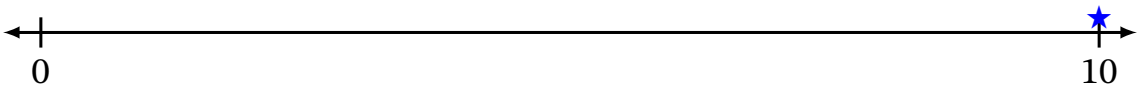

9
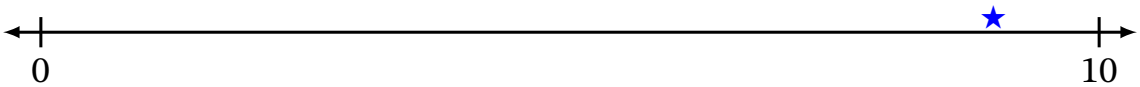

4
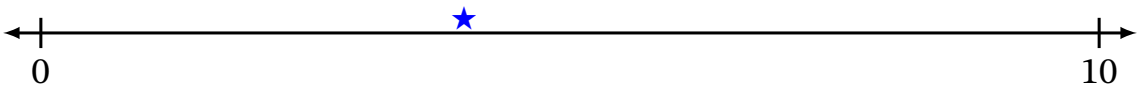