Colocar Números en Rectas Numéricas (A)

Nombre: _____ Fecha: _____ Puntuación: _____

Dibujen una estrella en el lugar de la recta numérica donde se encontraría cada número.

7777

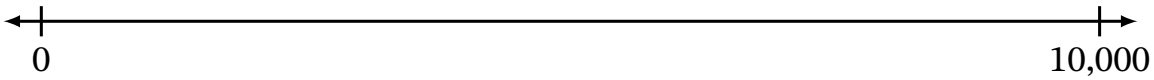

6403

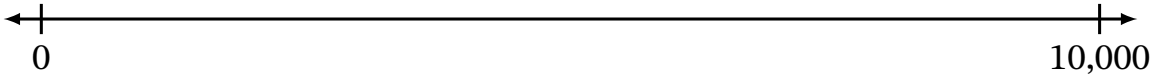

5233

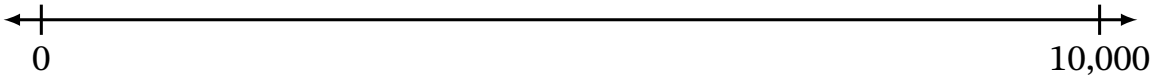

4771

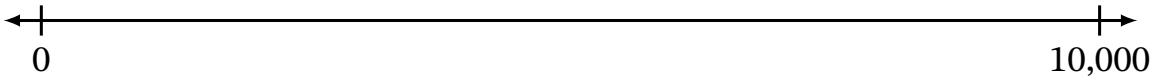

3307

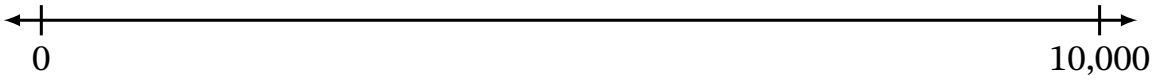

960

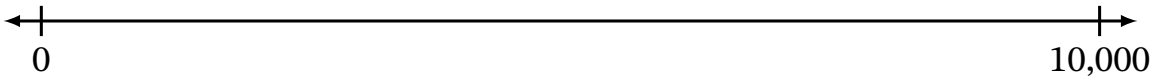

2069

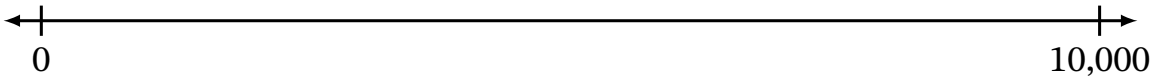

9499

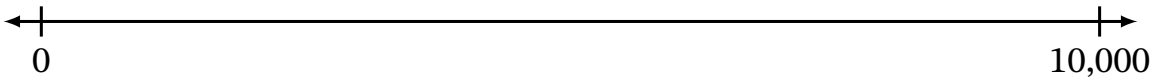

8233

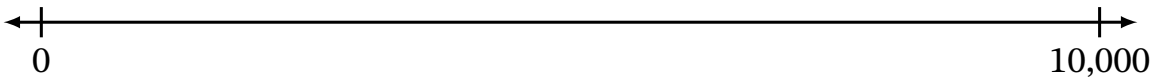

1471

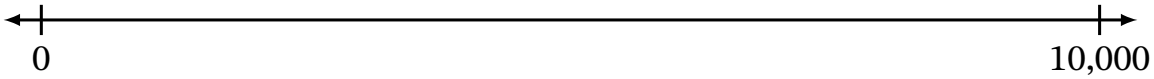

Colocar Números en Rectas Numéricas (A) Respuestas

Nombre: _____ Fecha: _____ Puntuación: _____

Dibujen una estrella en el lugar de la recta numérica donde se encontraría cada número.

7777

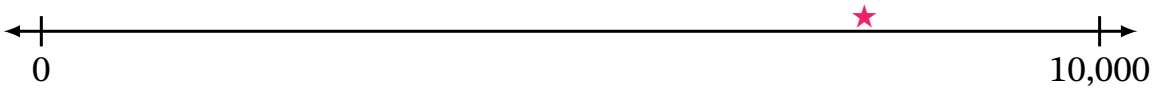

6403

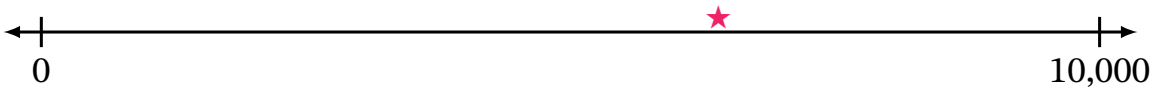

5233

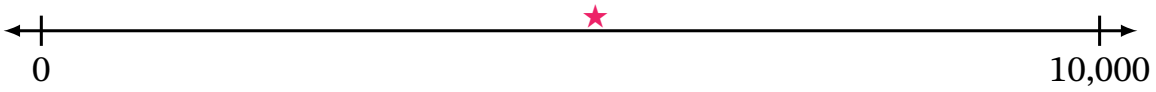

4771

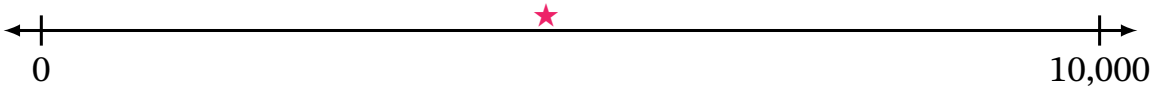

3307

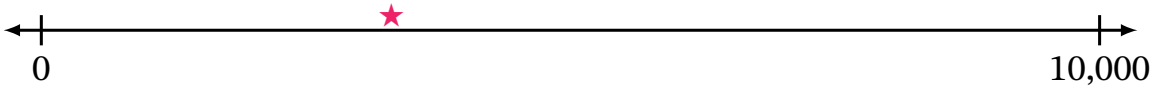

960

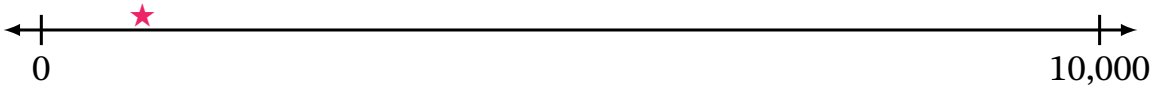

2069

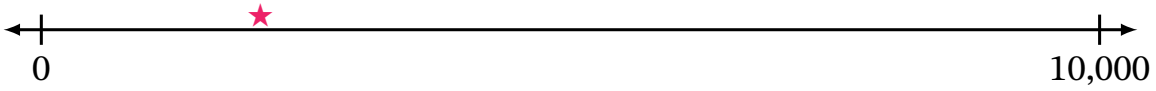

9499

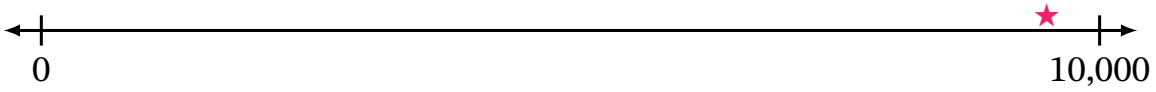

8233

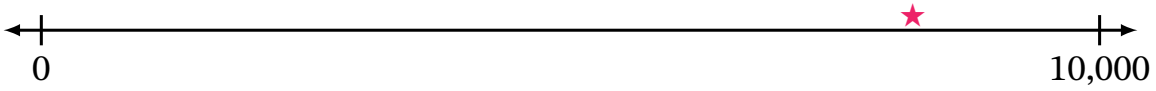

1471

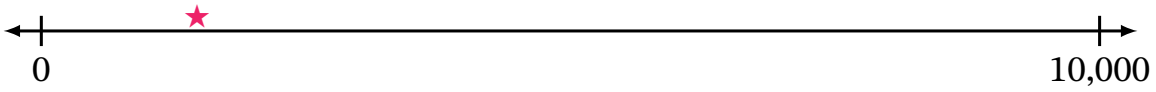

Colocar Números en Rectas Numéricas (B)

Nombre: _____ Fecha: _____ Puntuación: _____

Dibujen una estrella en el lugar de la recta numérica donde se encontraría cada número.

5132

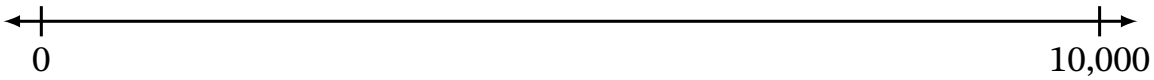

4736

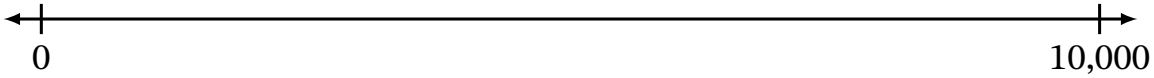

1158

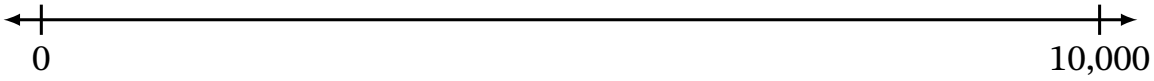

2735

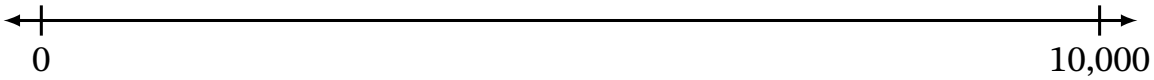

7625

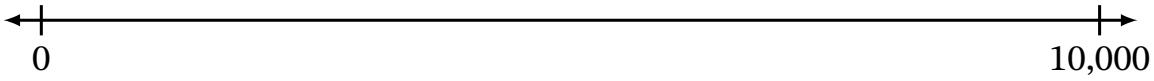

9470

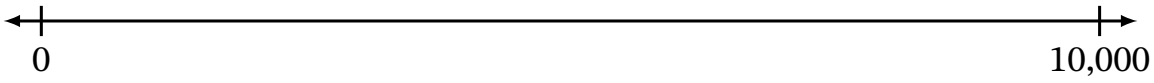

6012

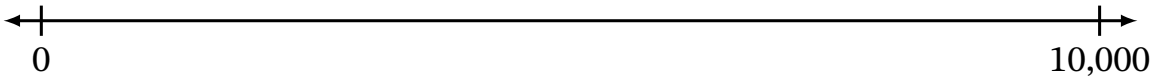

8691

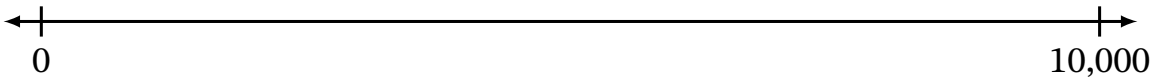

3188

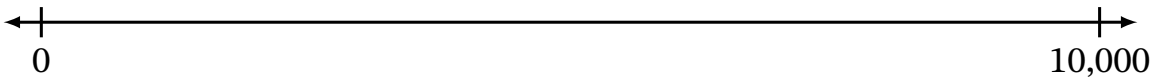

446

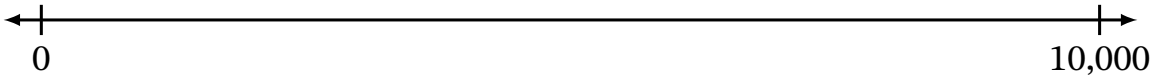

Colocar Números en Rectas Numéricas (B) Respuestas

Nombre: _____ Fecha: _____ Puntuación: _____

Dibujen una estrella en el lugar de la recta numérica donde se encontraría cada número.

5132

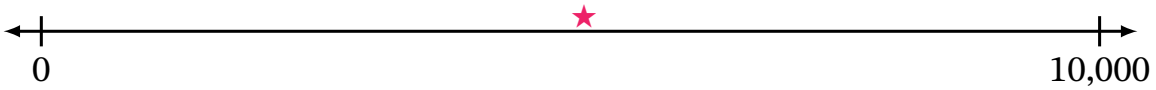

4736

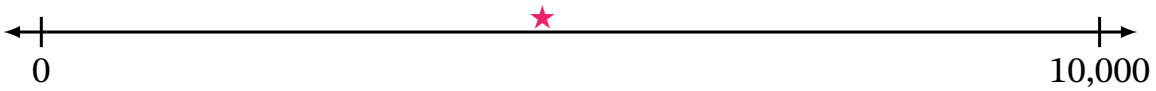

1158

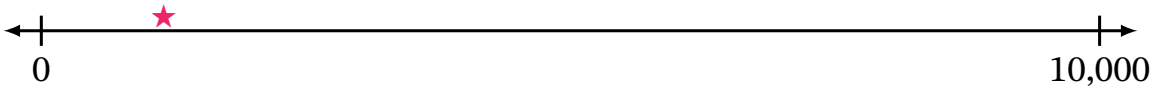

2735

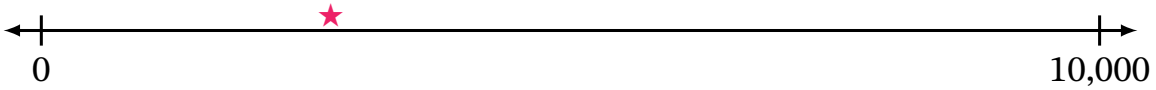

7625

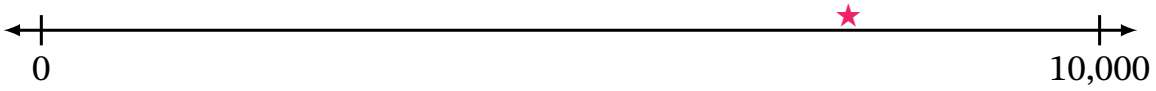

9470

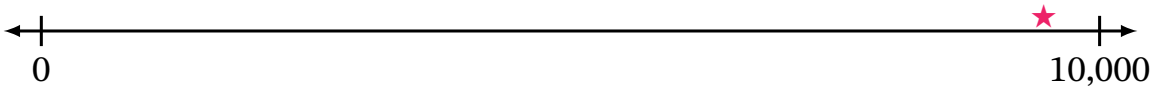

6012

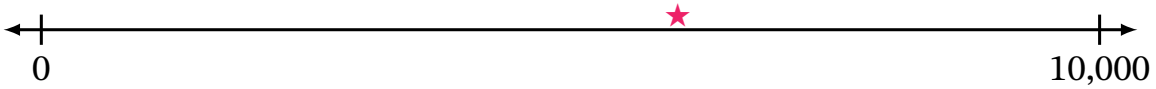

8691

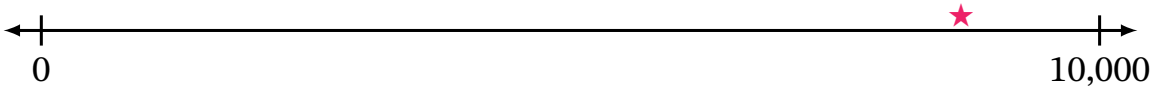

3188

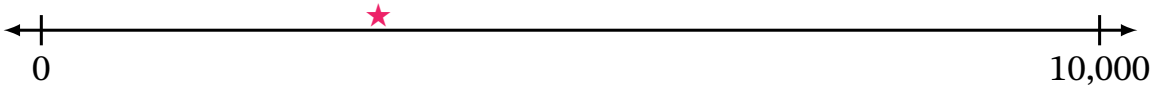

446

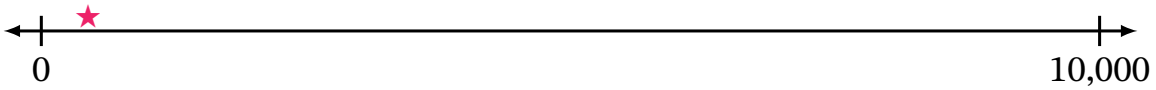

Colocar Números en Rectas Numéricas (C)

Nombre: _____ Fecha: _____ Puntuación: _____

Dibujen una estrella en el lugar de la recta numérica donde se encontraría cada número.

7369

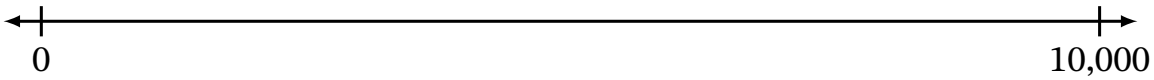

9359

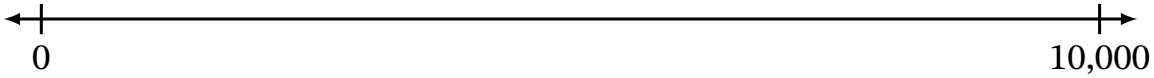

3474

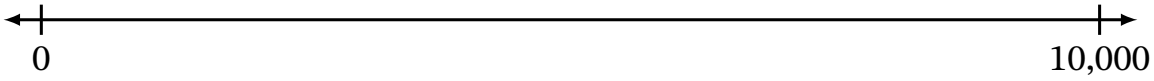

1183

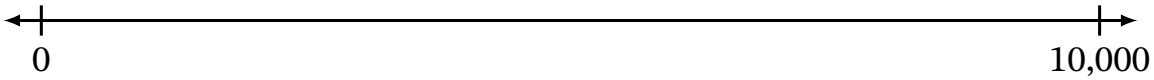

8844

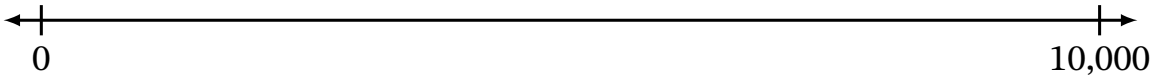

5977

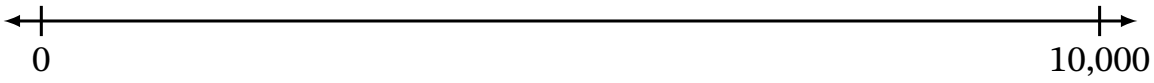

4358

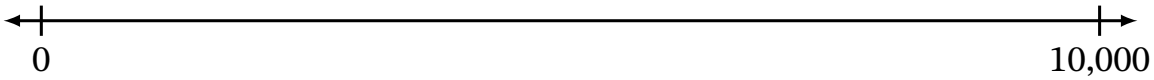

6905

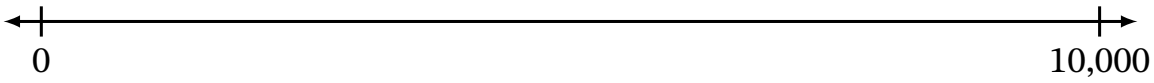

2778

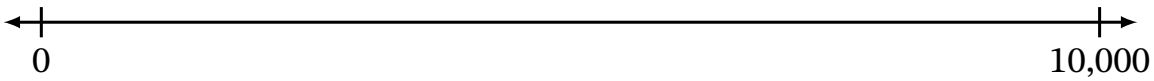

13

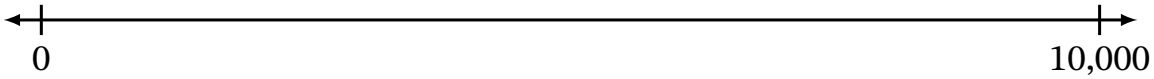

Colocar Números en Rectas Numéricas (C) Respuestas

Nombre: _____ Fecha: _____ Puntuación: _____

Dibujen una estrella en el lugar de la recta numérica donde se encontraría cada número.

7369

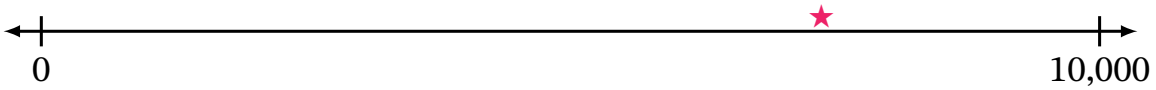

9359

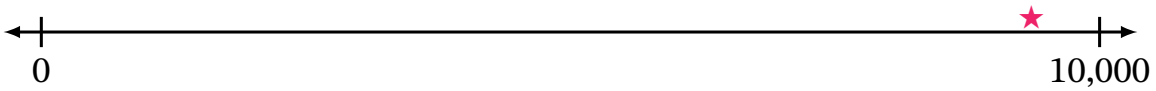

3474

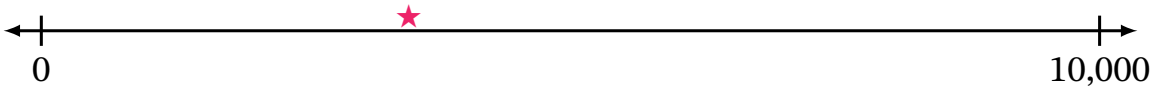

1183

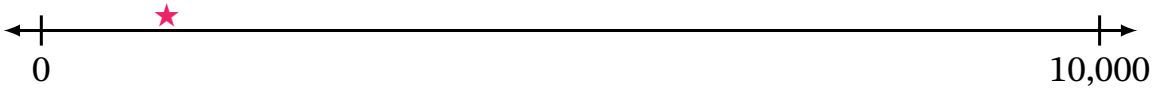

8844

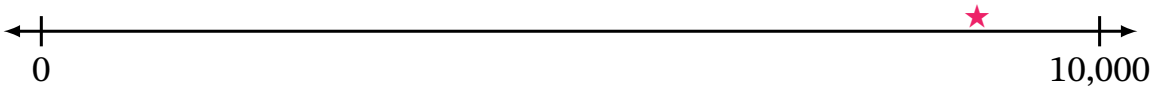

5977

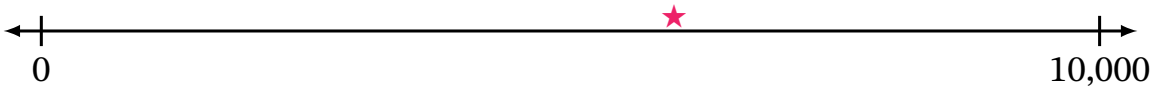

4358

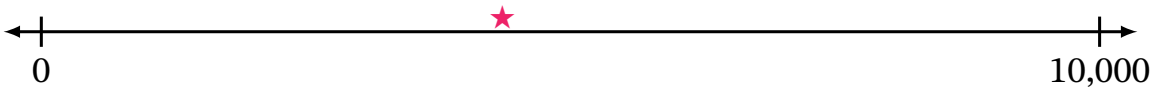

6905

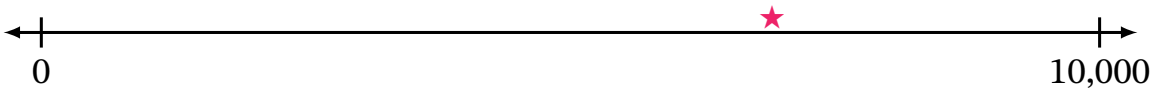

2778

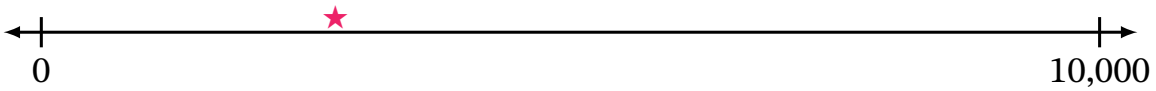

13

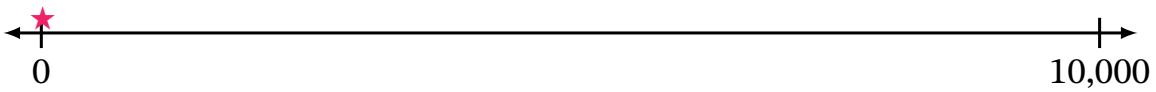

Colocar Números en Rectas Numéricas (D)

Nombre: _____ Fecha: _____ Puntuación: _____

Dibujen una estrella en el lugar de la recta numérica donde se encontraría cada número.

1409

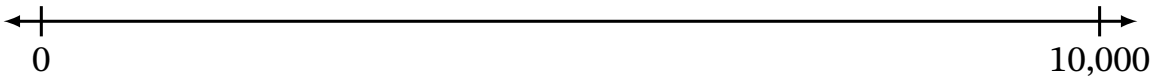

2748

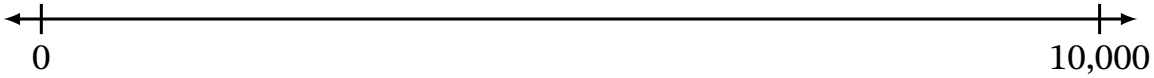

6895

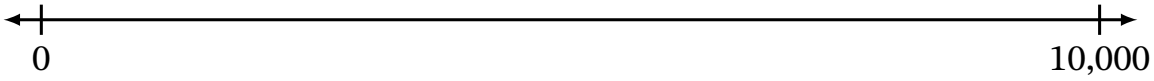

4736

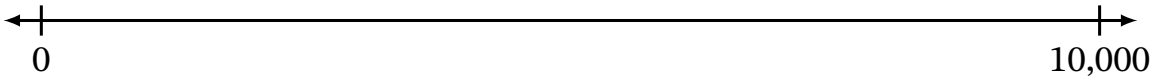

7155

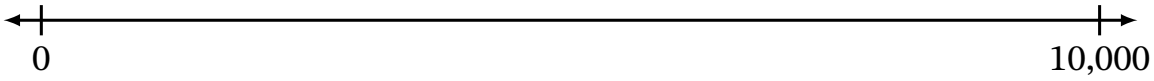

8768

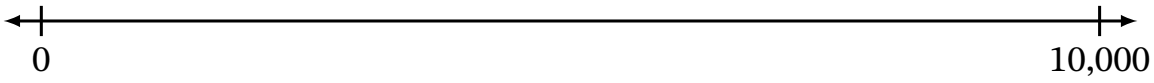

365

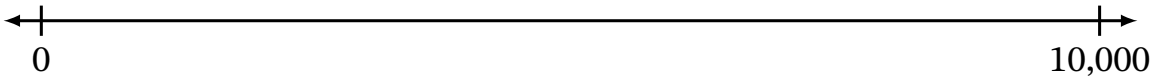

5137

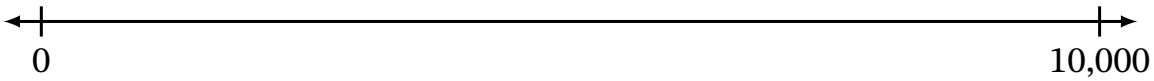

3812

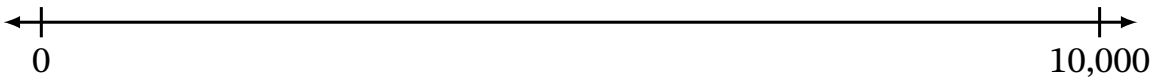

9072

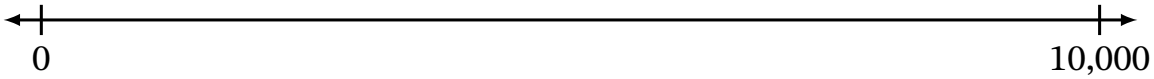

Colocar Números en Rectas Numéricas (D) Respuestas

Nombre: _____ Fecha: _____ Puntuación: _____

Dibujen una estrella en el lugar de la recta numérica donde se encontraría cada número.

1409

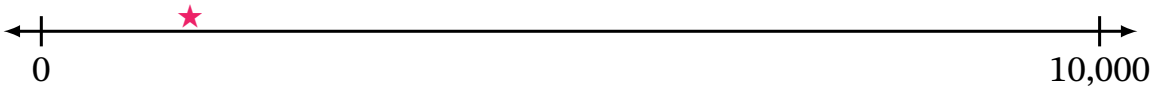

2748

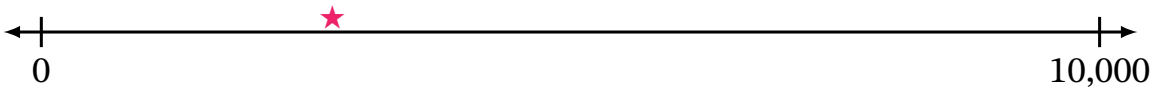

6895

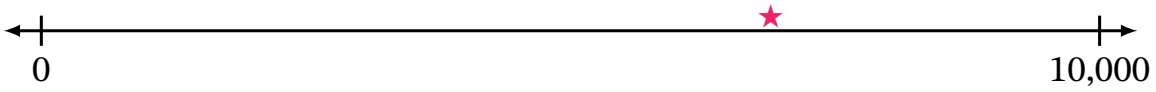

4736

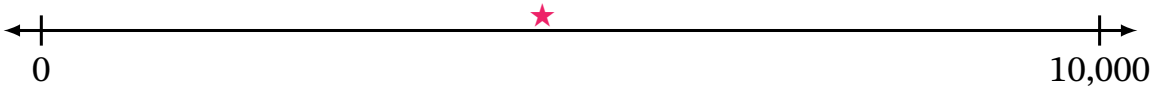

7155

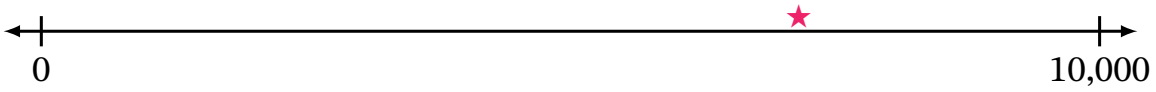

8768

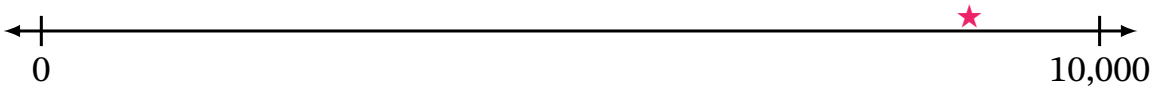

365

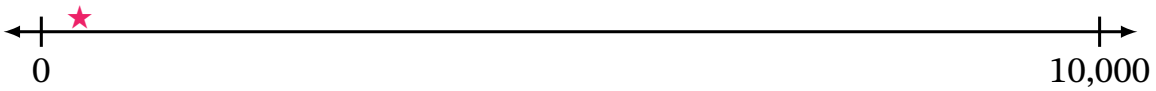

5137

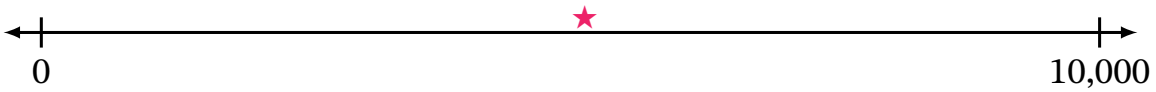

3812

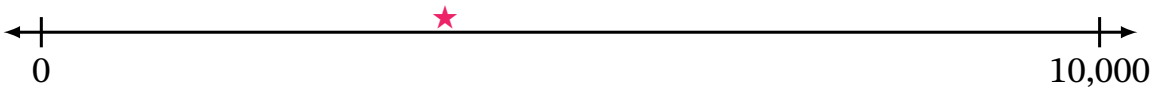

9072

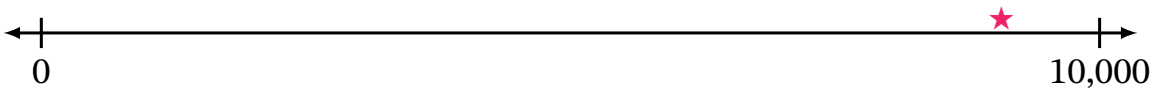

Colocar Números en Rectas Numéricas (E)

Nombre: _____ Fecha: _____ Puntuación: _____

Dibujen una estrella en el lugar de la recta numérica donde se encontraría cada número.

7261

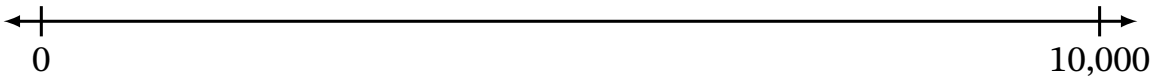

5002

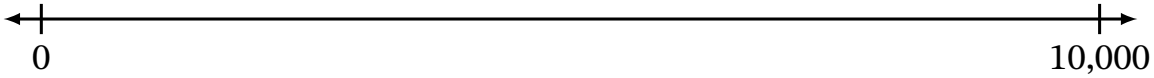

115

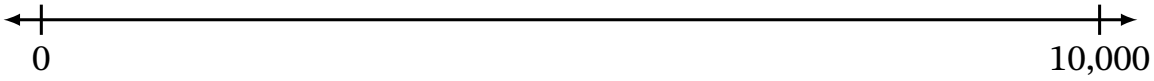

9595

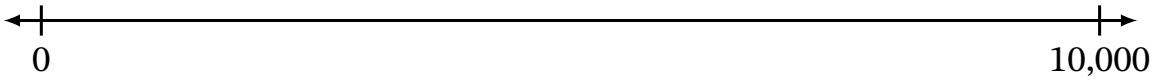

1724

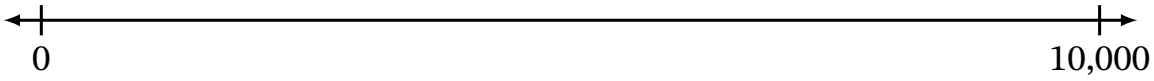

8007

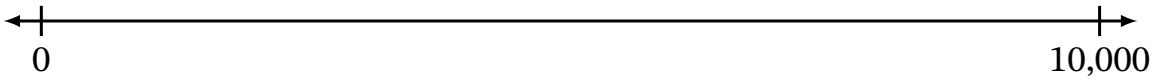

4040

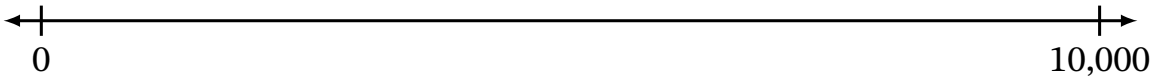

2879

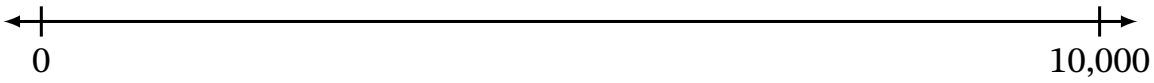

6689

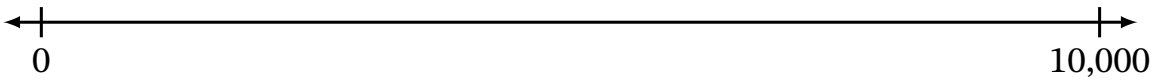

3171

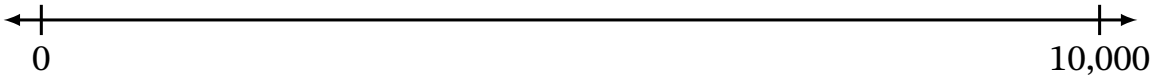

Colocar Números en Rectas Numéricas (E) Respuestas

Nombre: _____ Fecha: _____ Puntuación: _____

Dibujen una estrella en el lugar de la recta numérica donde se encontraría cada número.

7261

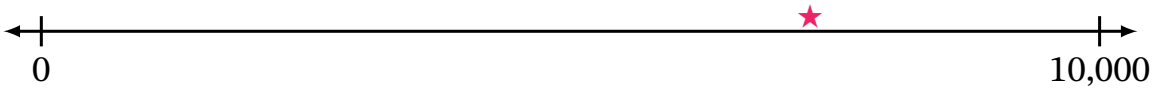

5002

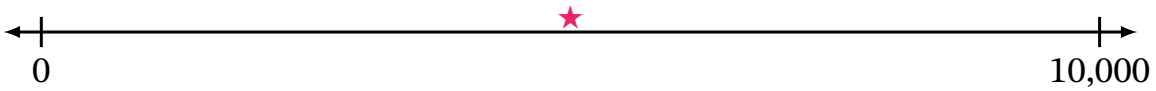

115

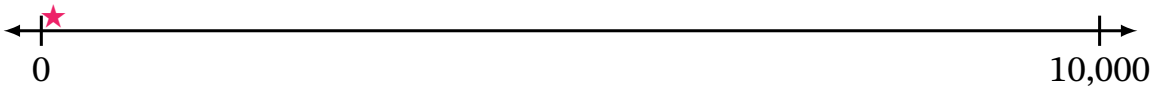

9595

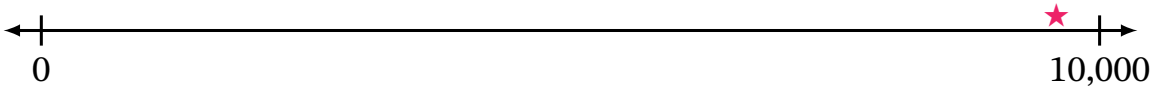

1724

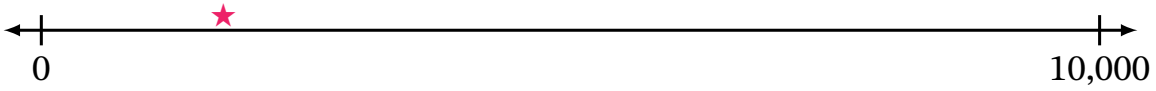

8007

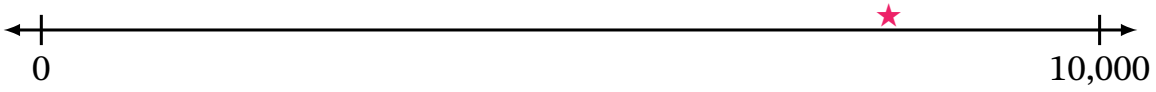

4040

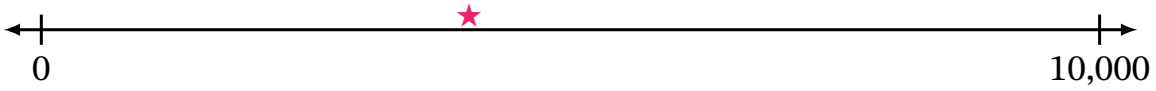

2879

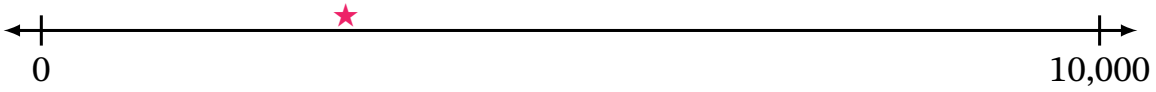

6689

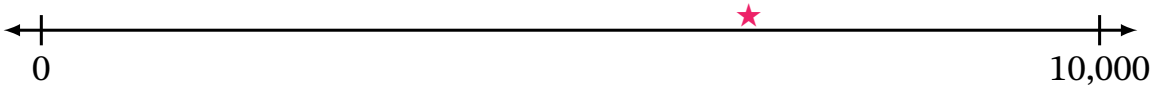

3171

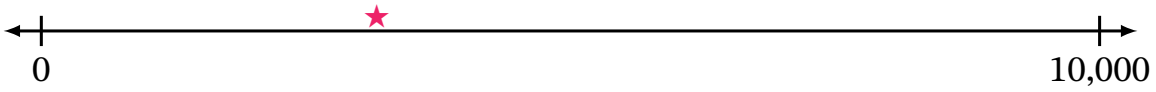

Colocar Números en Rectas Numéricas (F)

Nombre: _____ Fecha: _____ Puntuación: _____

Dibujen una estrella en el lugar de la recta numérica donde se encontraría cada número.

8129

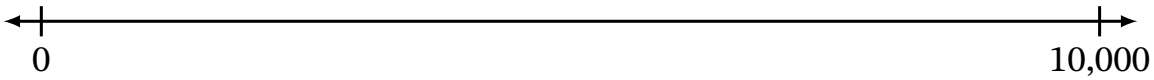

9802

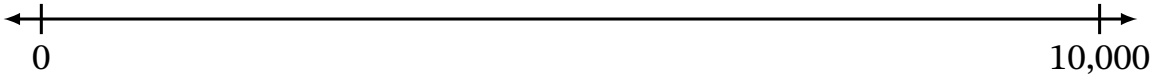

6281

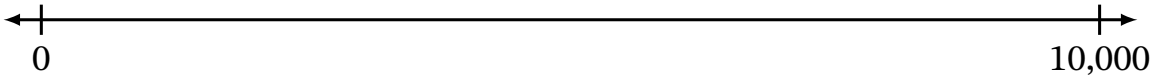

2691

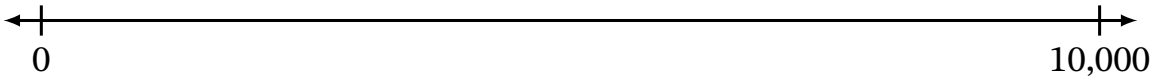

5507

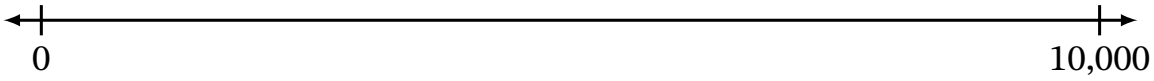

3622

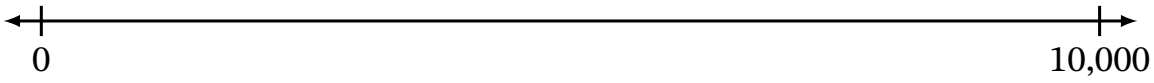

4674

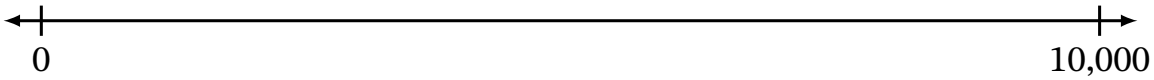

7627

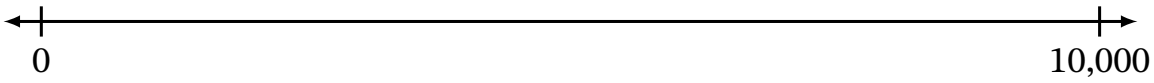

1497

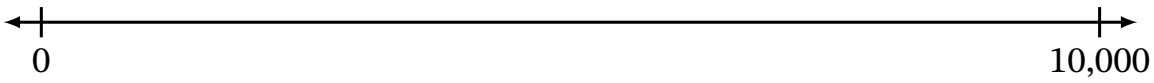

477

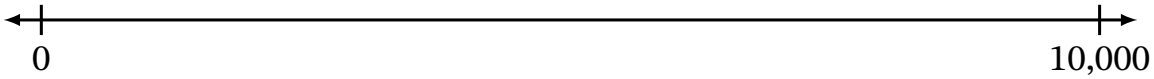

Colocar Números en Rectas Numéricas (F) Respuestas

Nombre: _____ Fecha: _____ Puntuación: _____

Dibujen una estrella en el lugar de la recta numérica donde se encontraría cada número.

8129

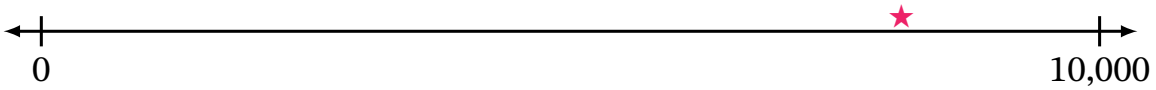

9802

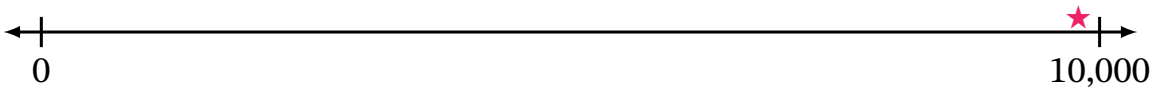

6281

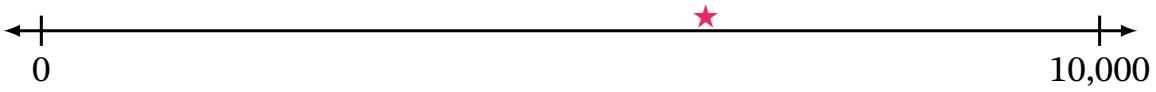

2691

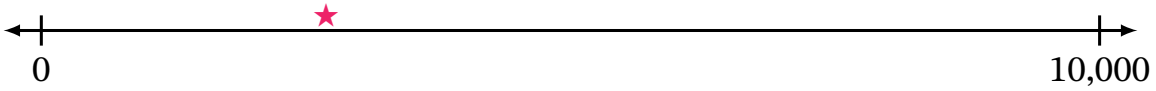

5507

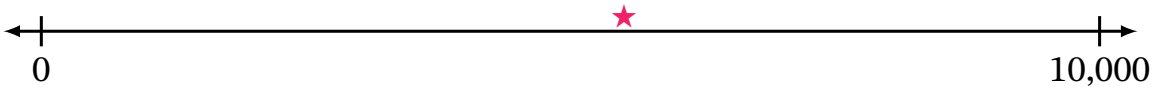

3622

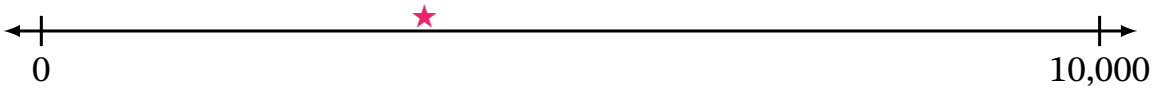

4674

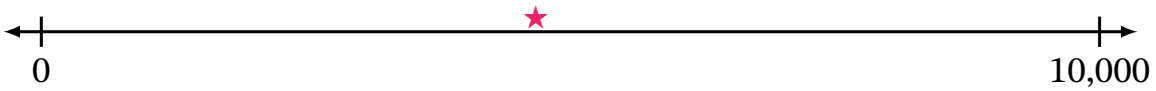

7627

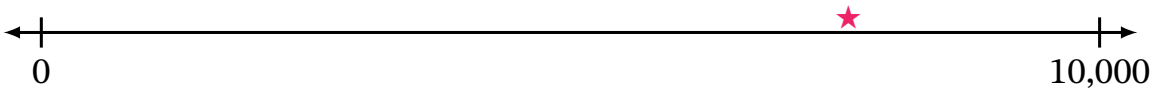

1497

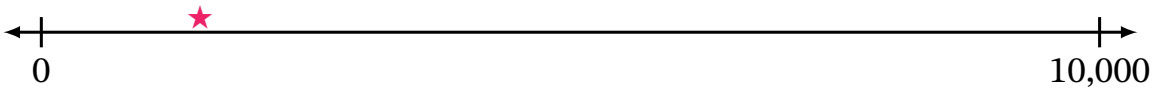

477

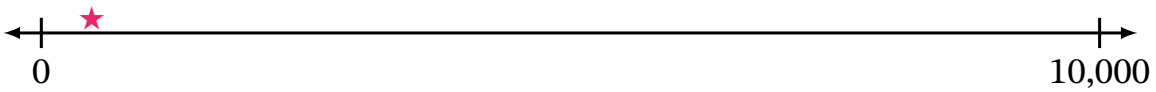

Colocar Números en Rectas Numéricas (G)

Nombre: _____ Fecha: _____ Puntuación: _____

Dibujen una estrella en el lugar de la recta numérica donde se encontraría cada número.

8459

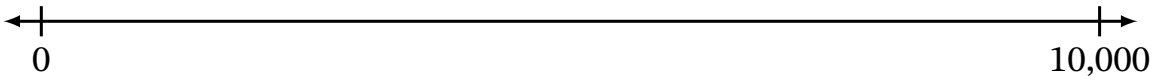

1659

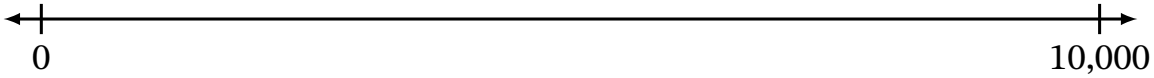

4599

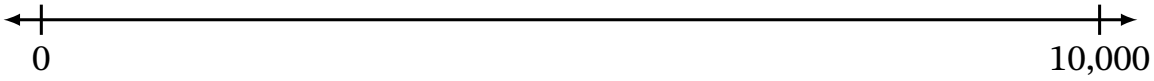

6617

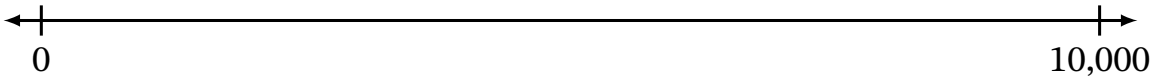

2570

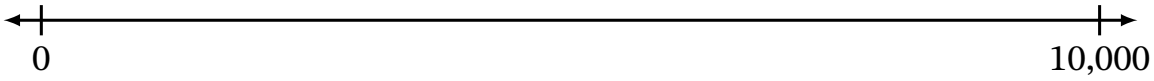

5961

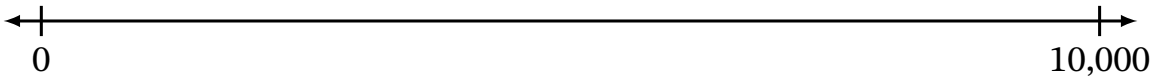

7554

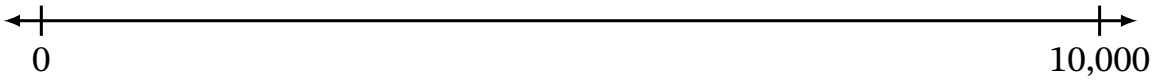

9177

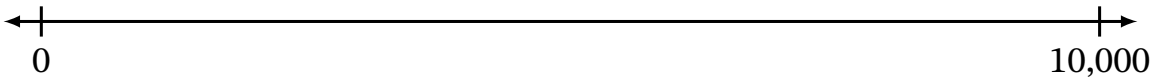

984

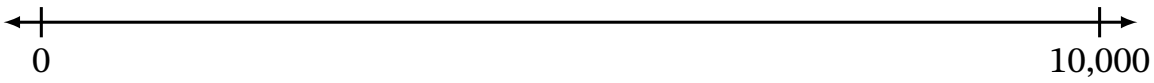

3463

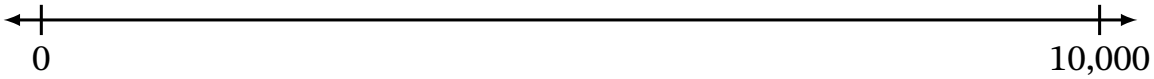

Colocar Números en Rectas Numéricas (G) Respuestas

Nombre: _____ Fecha: _____ Puntuación: _____

Dibujen una estrella en el lugar de la recta numérica donde se encontraría cada número.

8459

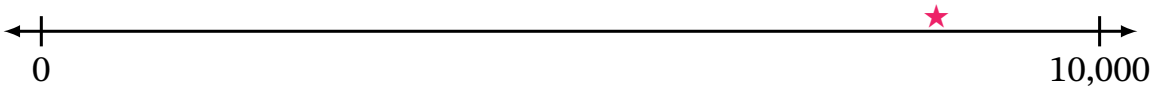

1659

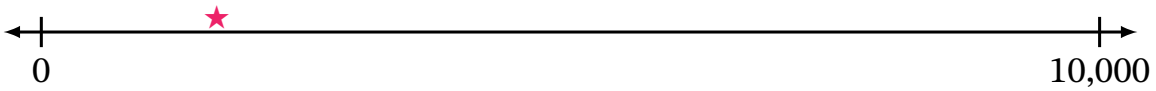

4599

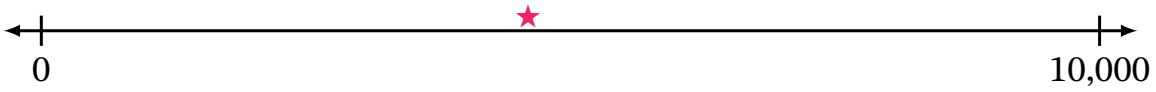

6617

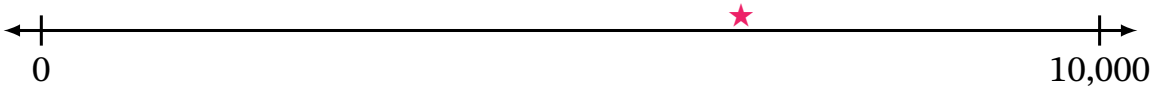

2570

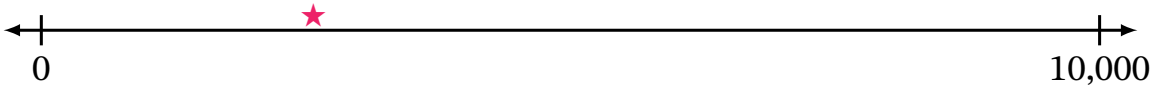

5961

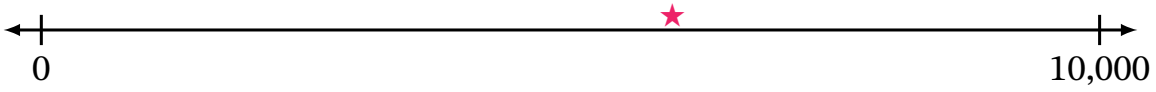

7554

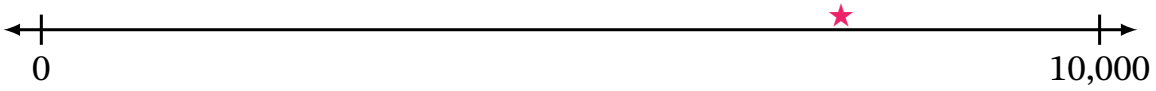

9177

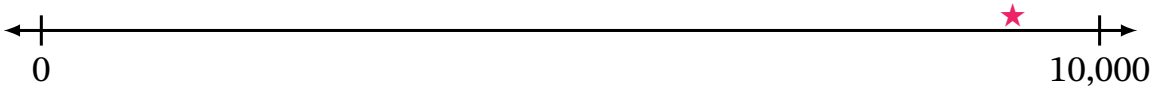

984

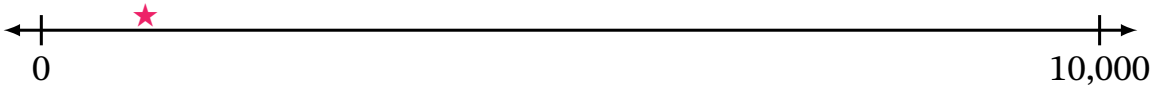

3463

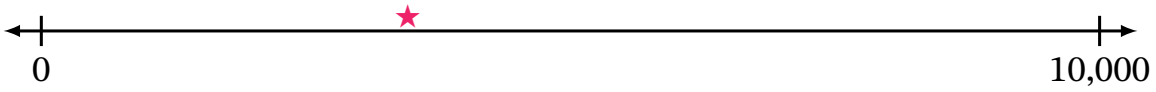

Colocar Números en Rectas Numéricas (H)

Nombre: _____ Fecha: _____ Puntuación: _____

Dibujen una estrella en el lugar de la recta numérica donde se encontraría cada número.

7450

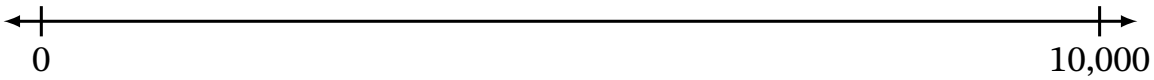

6215

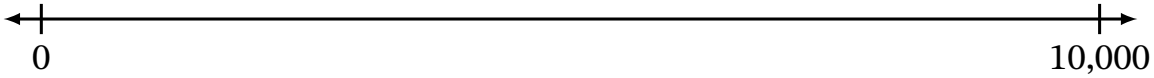

1903

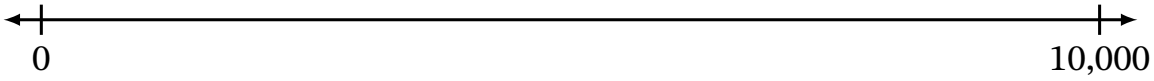

5449

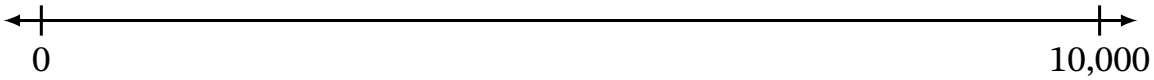

8463

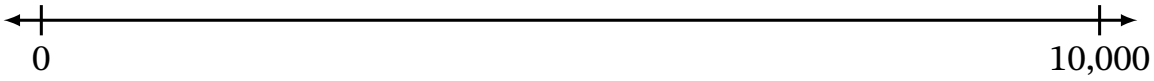

3450

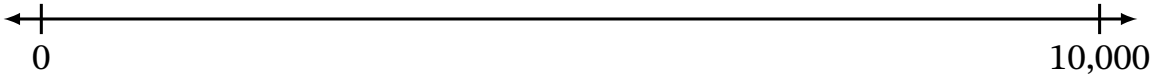

4825

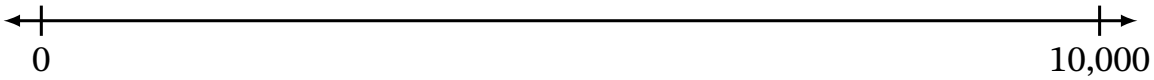

695

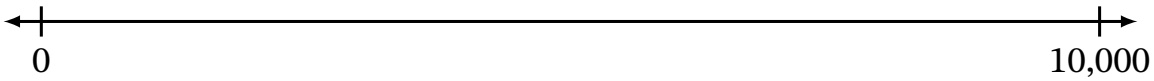

9827

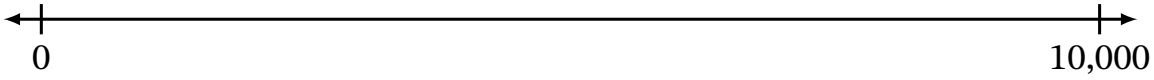

2626

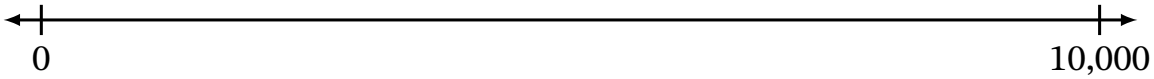

Colocar Números en Rectas Numéricas (H) Respuestas

Nombre: _____ Fecha: _____ Puntuación: _____

Dibujen una estrella en el lugar de la recta numérica donde se encontraría cada número.

7450

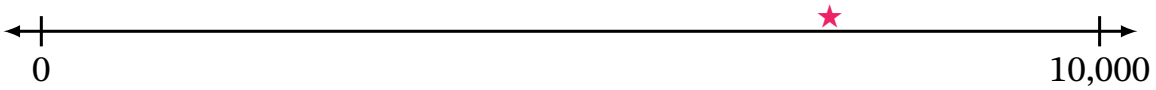

6215

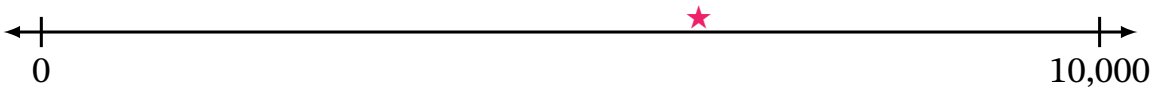

1903

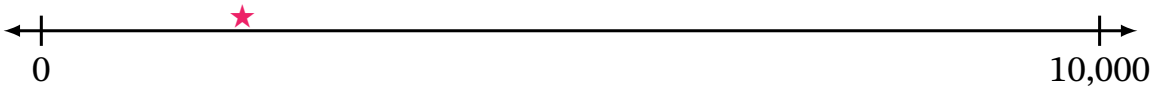

5449

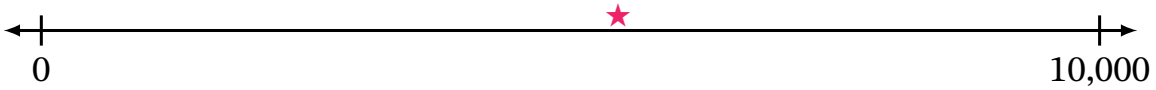

8463

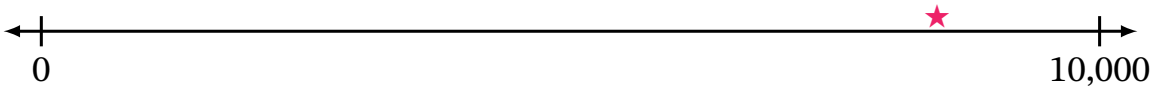

3450

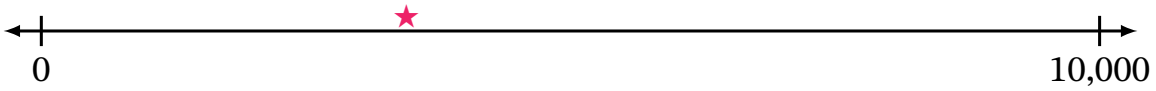

4825

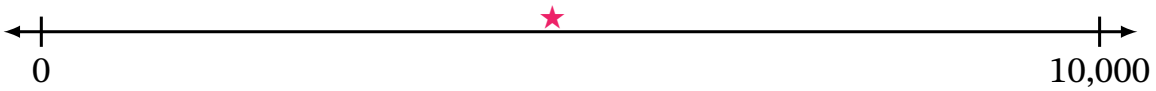

695

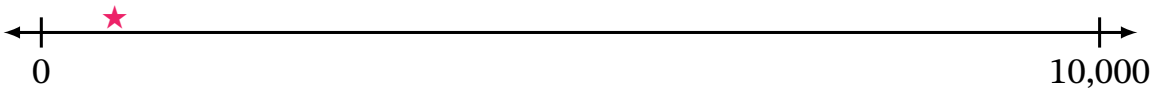

9827

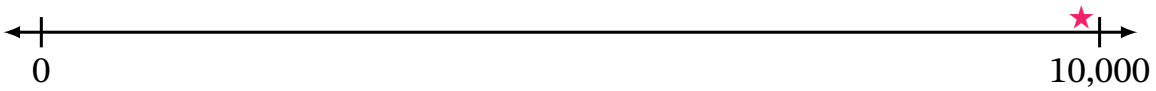

2626

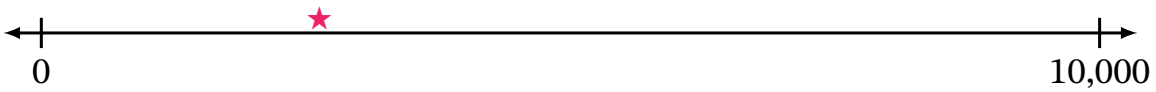

Colocar Números en Rectas Numéricas (I)

Nombre: _____ Fecha: _____ Puntuación: _____

Dibujen una estrella en el lugar de la recta numérica donde se encontraría cada número.

4825

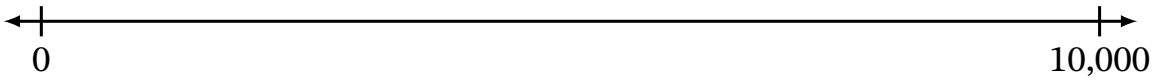

9028

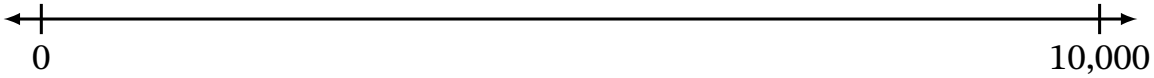

8390

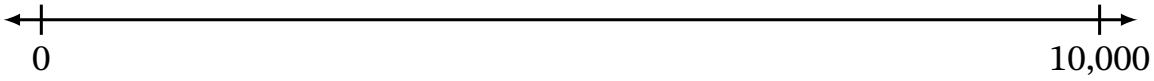

215

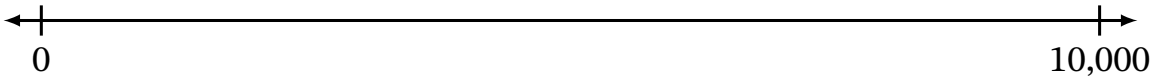

6219

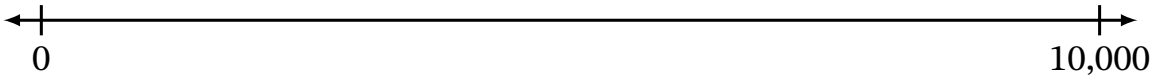

5807

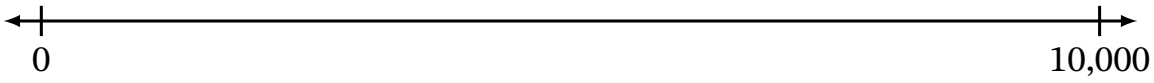

2029

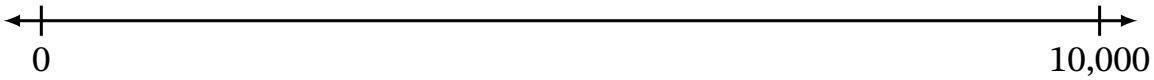

3068

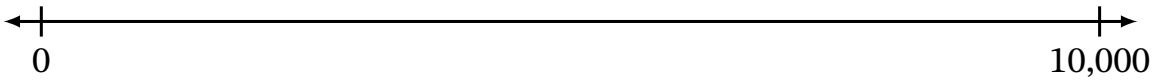

7840

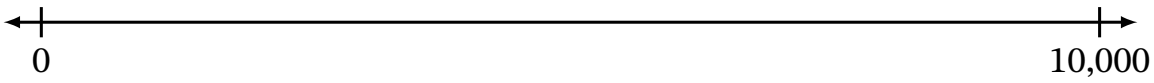

1266

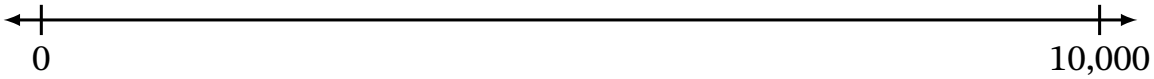

Colocar Números en Rectas Numéricas (I) Respuestas

Nombre: _____ Fecha: _____ Puntuación: _____

Dibujen una estrella en el lugar de la recta numérica donde se encontraría cada número.

4825

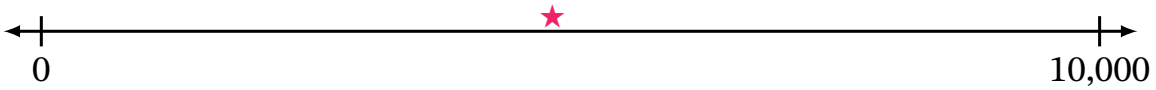

9028

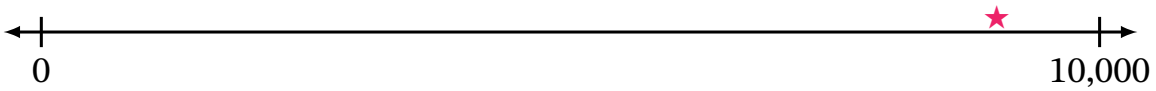

8390

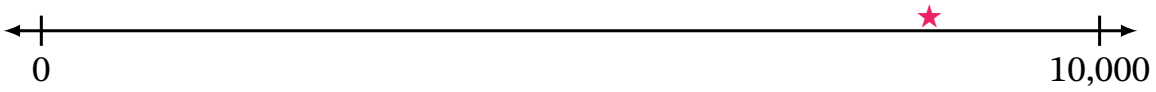

215

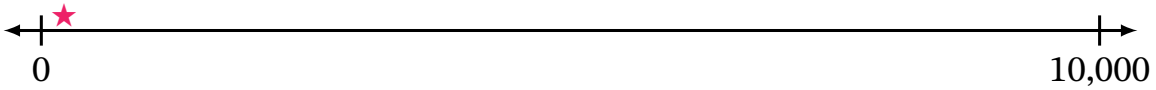

6219

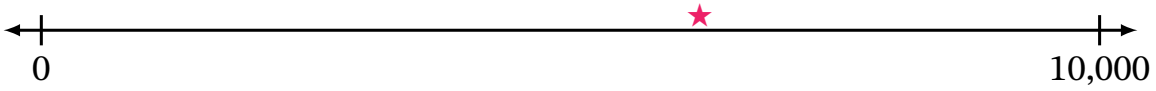

5807

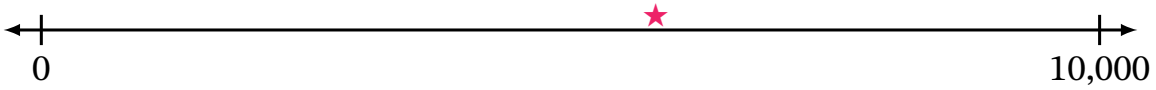

2029

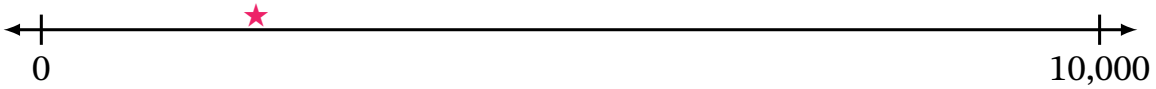

3068

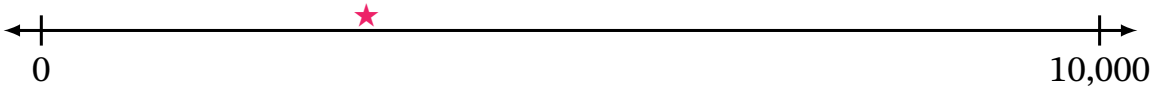

7840

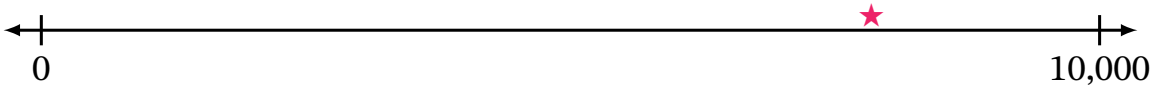

1266

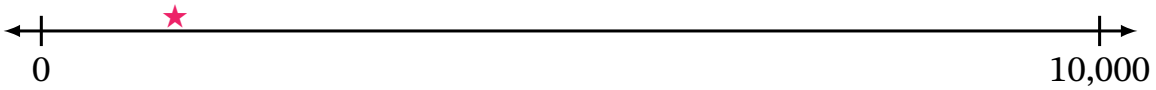

Colocar Números en Rectas Numéricas (J)

Nombre: _____ Fecha: _____ Puntuación: _____

Dibujen una estrella en el lugar de la recta numérica donde se encontraría cada número.

1484

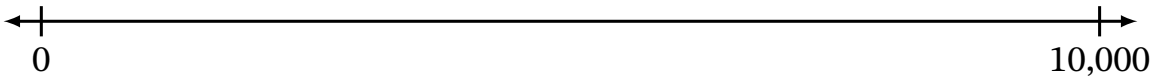

8935

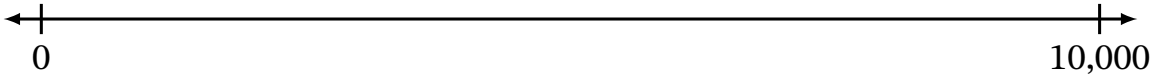

2895

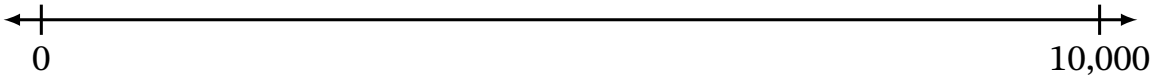

5348

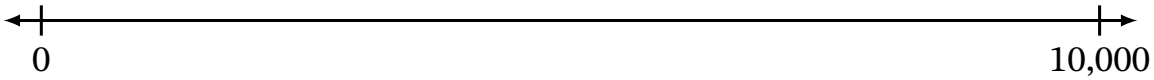

9316

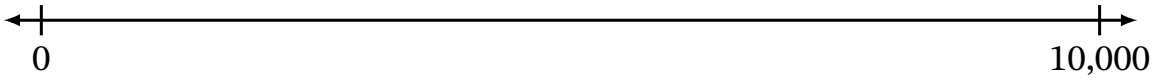

6750

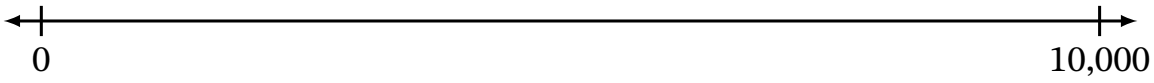

7722

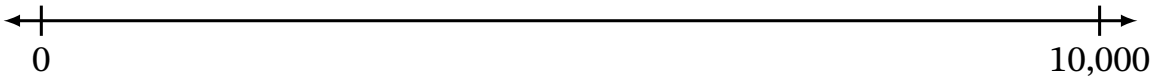

615

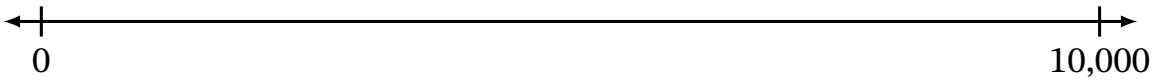

4733

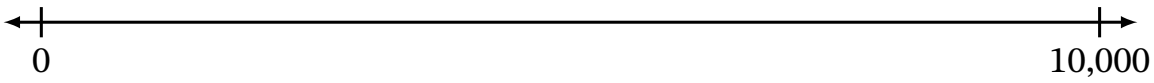

3519

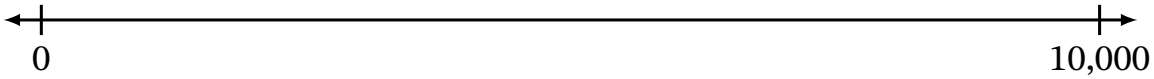

Colocar Números en Rectas Numéricas (J) Respuestas

Nombre: _____ Fecha: _____ Puntuación: _____

Dibujen una estrella en el lugar de la recta numérica donde se encontraría cada número.

1484

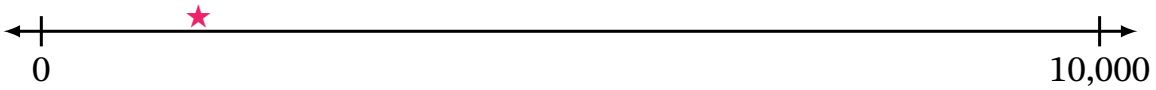

8935

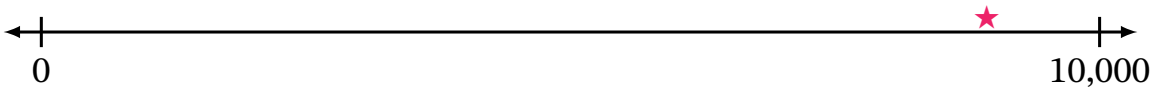

2895

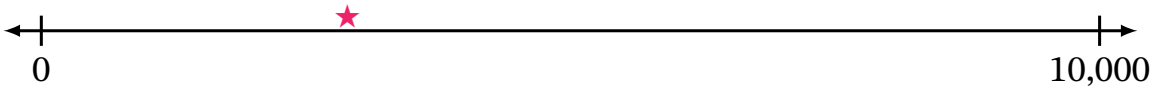

5348

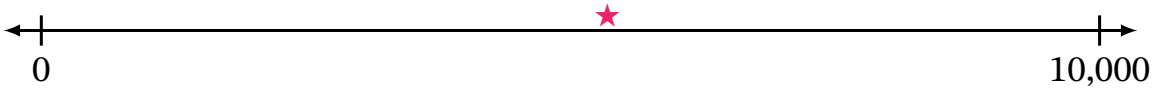

9316

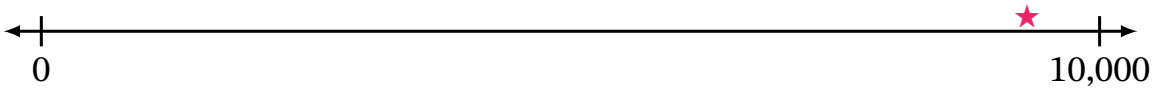

6750

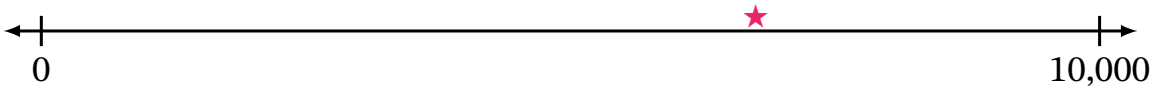

7722

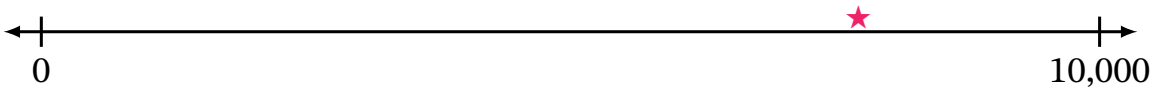

615

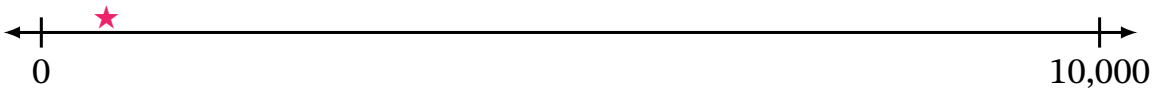

4733

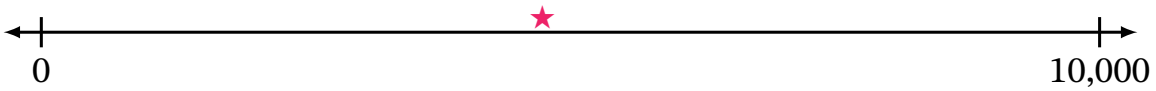

3519

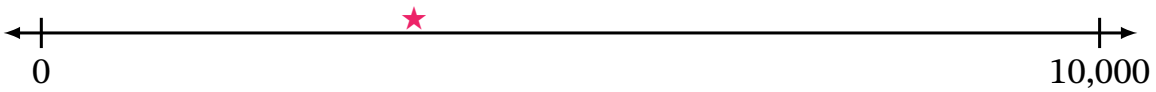