Colocar Números en Rectas Numéricas (A)

Nombre: _____ Fecha: _____ Puntuación: _____

Dibujen una estrella en el lugar de la recta numérica donde se encontraría cada número.

2000

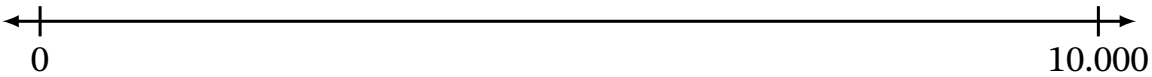

7000

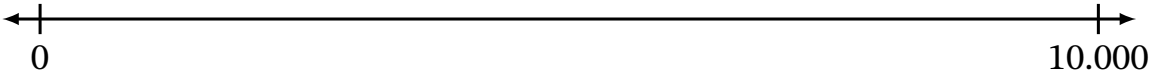

9000

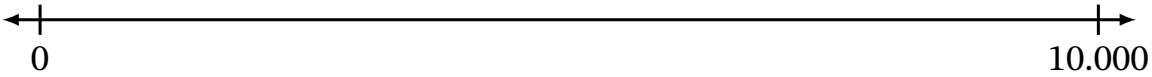

3000

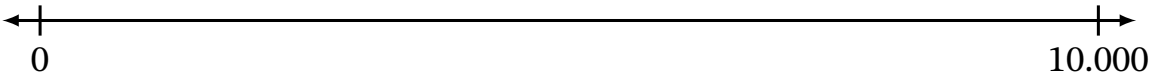

10.000

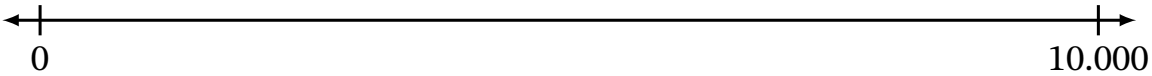

5000

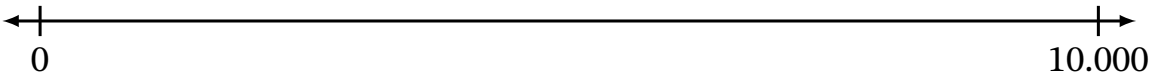

4000

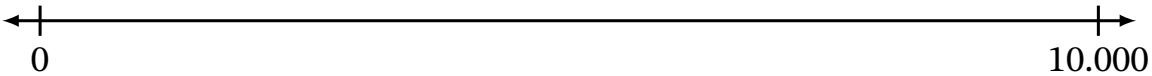

6000

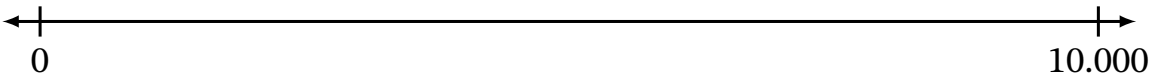

0

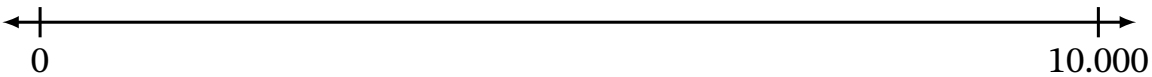

8000

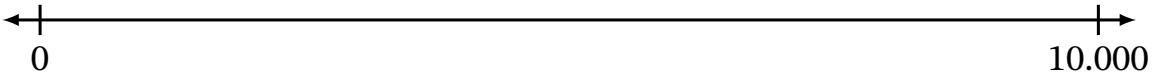

Colocar Números en Rectas Numéricas (A) Respuestas

Nombre: _____ Fecha: _____ Puntuación: _____

Dibujen una estrella en el lugar de la recta numérica donde se encontraría cada número.

2000

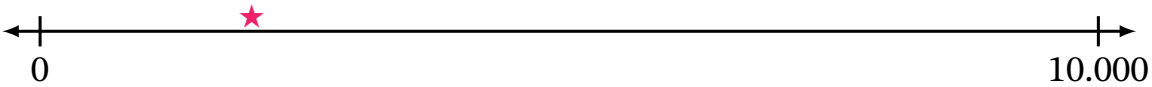

7000

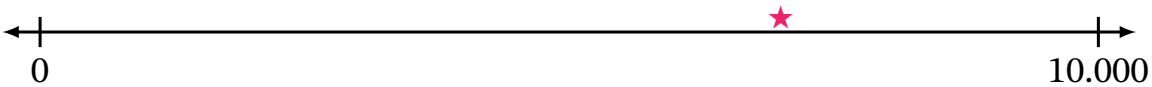

9000

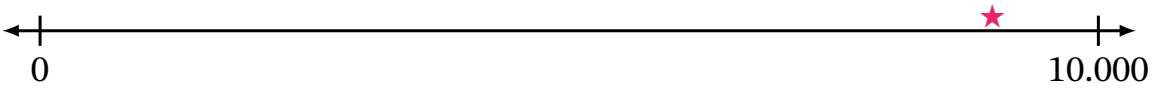

3000

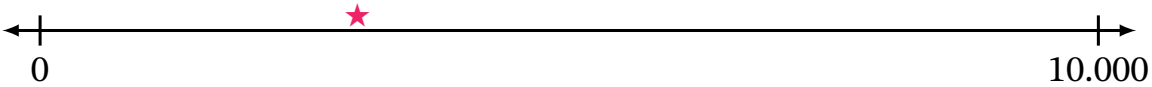

10.000

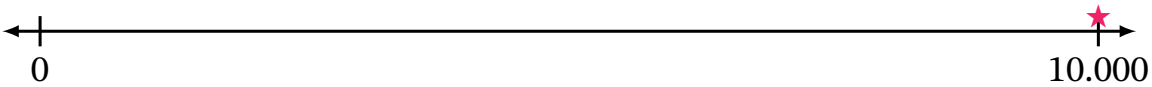

5000

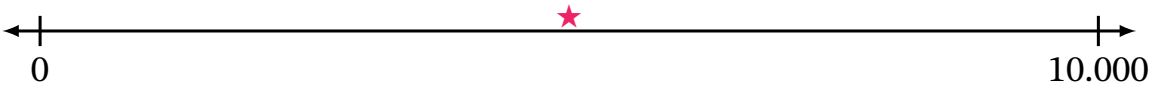

4000

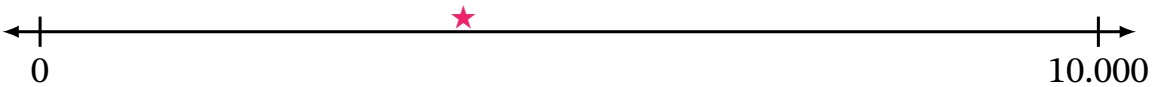

6000

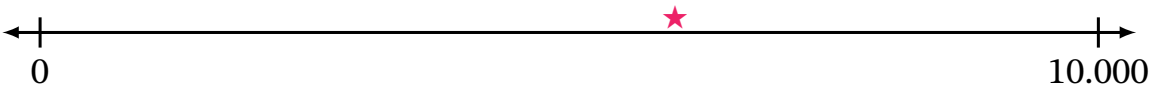

0

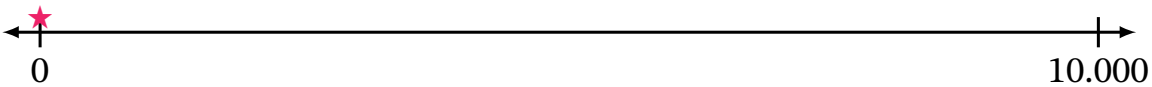

8000

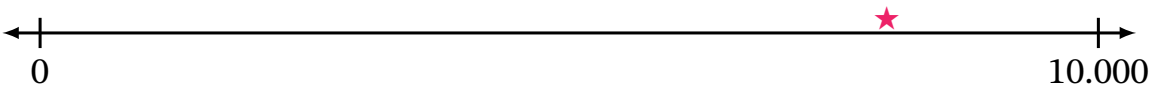

Colocar Números en Rectas Numéricas (B)

Nombre: _____ Fecha: _____ Puntuación: _____

Dibujen una estrella en el lugar de la recta numérica donde se encontraría cada número.

5000

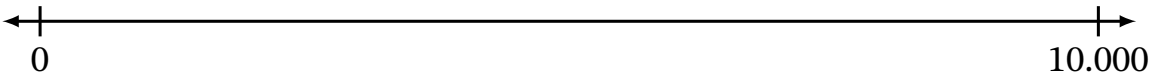

2000

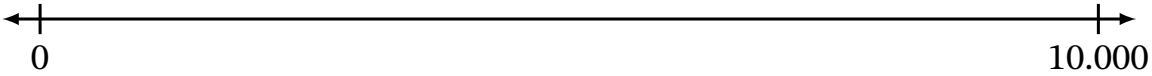

4000

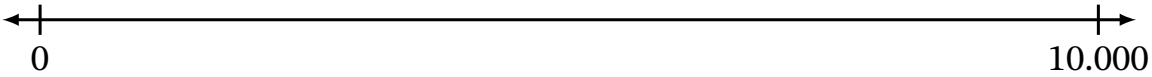

8000

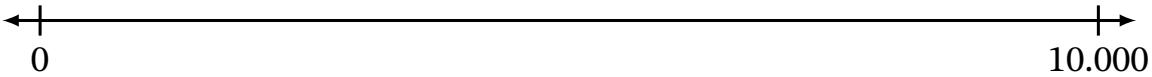

10.000

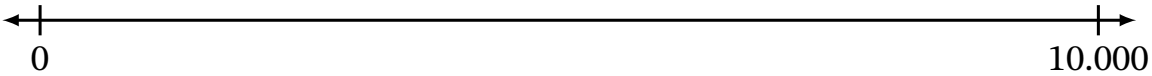

7000

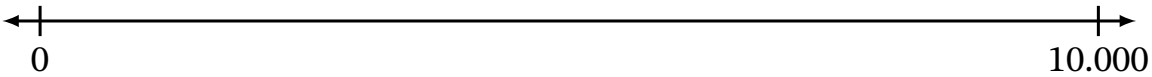

1000

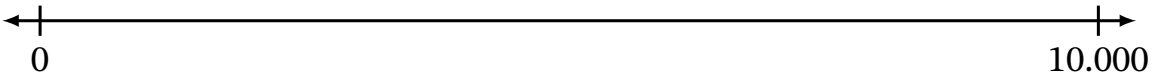

6000

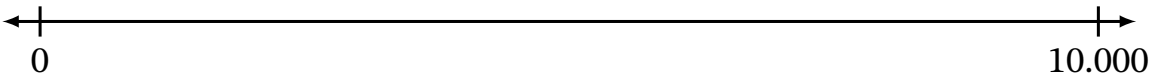

9000

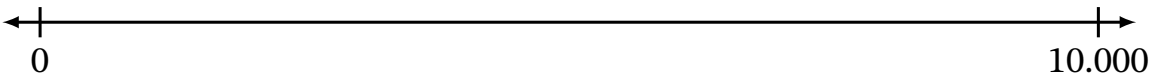

3000

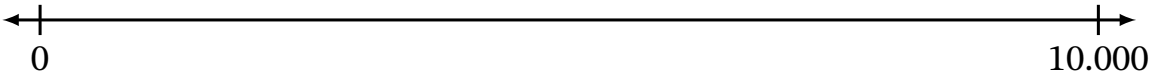

Colocar Números en Rectas Numéricas (B) Respuestas

Nombre: _____ Fecha: _____ Puntuación: _____

Dibujen una estrella en el lugar de la recta numérica donde se encontraría cada número.

5000

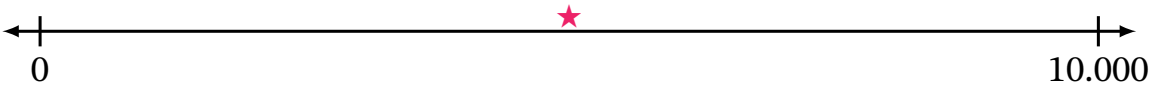

2000

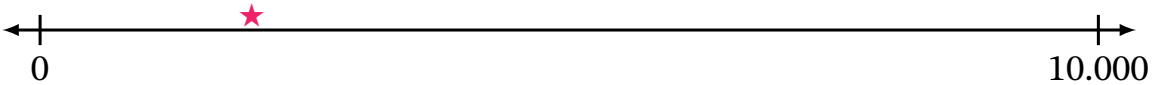

4000

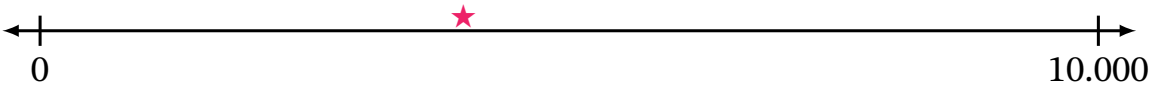

8000

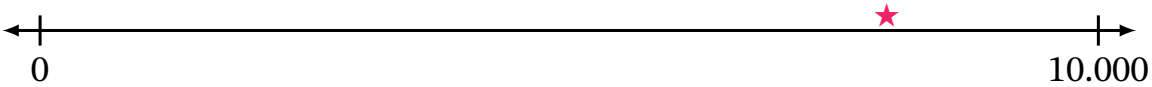

10.000

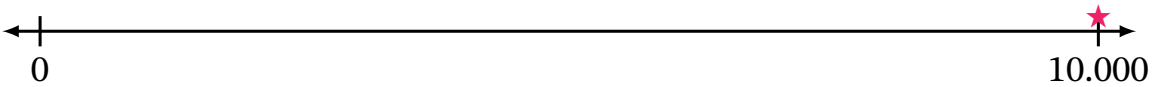

7000

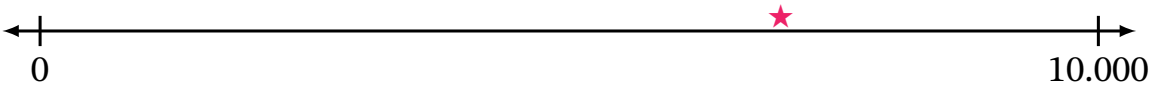

1000

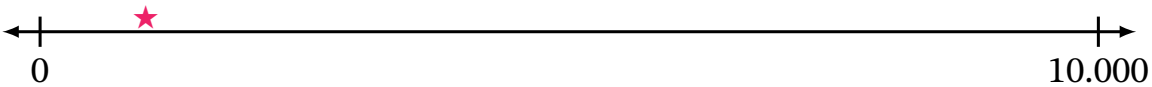

6000

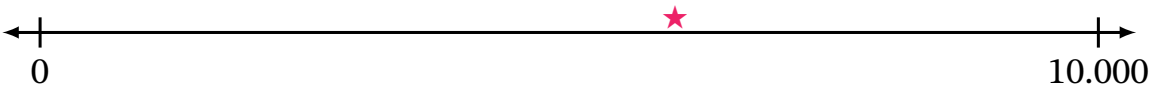

9000

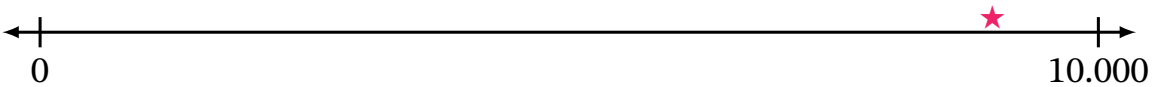

3000

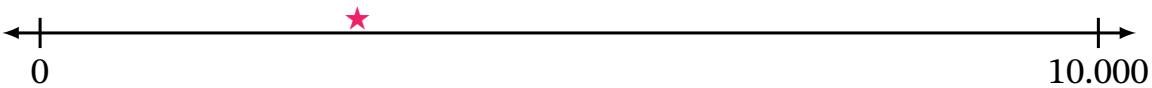

Colocar Números en Rectas Numéricas (C)

Nombre: _____ Fecha: _____ Puntuación: _____

Dibujen una estrella en el lugar de la recta numérica donde se encontraría cada número.

9000

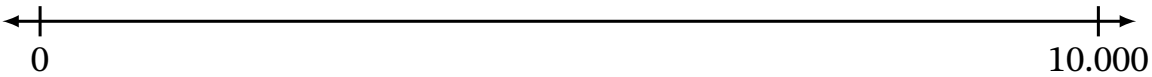

2000

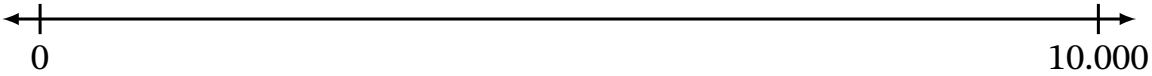

8000

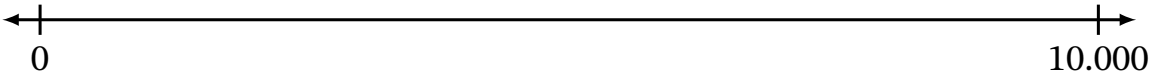

3000

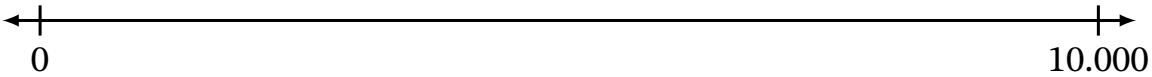

1000

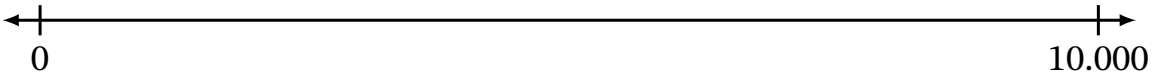

5000

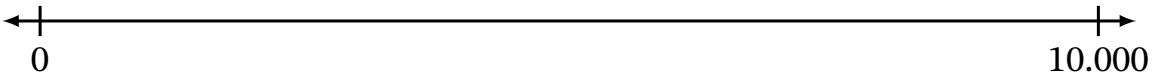

4000

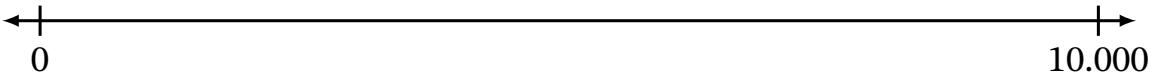

10.000

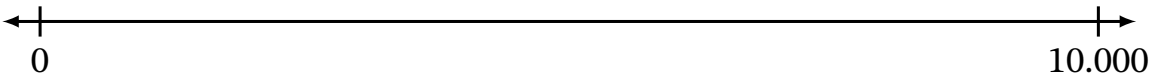

6000

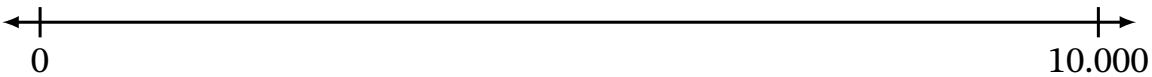

7000

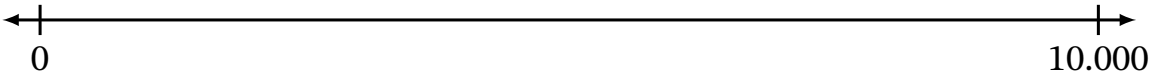

Colocar Números en Rectas Numéricas (C) Respuestas

Nombre: _____ Fecha: _____ Puntuación: _____

Dibujen una estrella en el lugar de la recta numérica donde se encontraría cada número.

9000

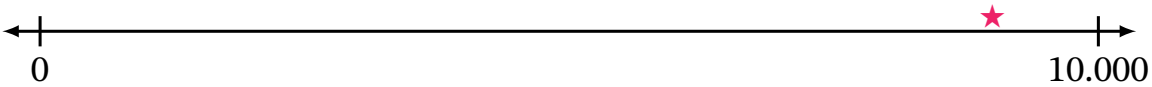

2000

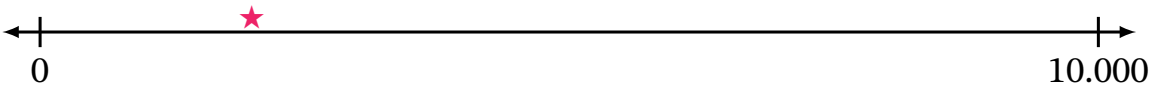

8000

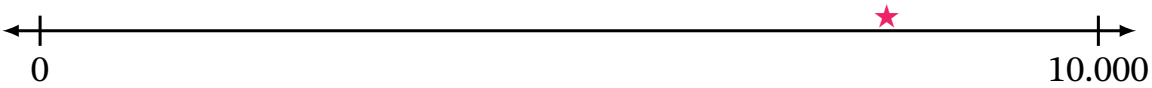

3000

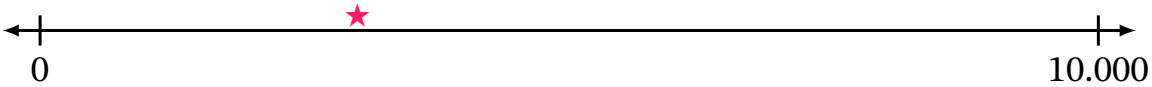

1000

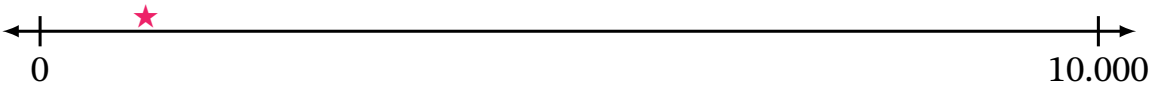

5000

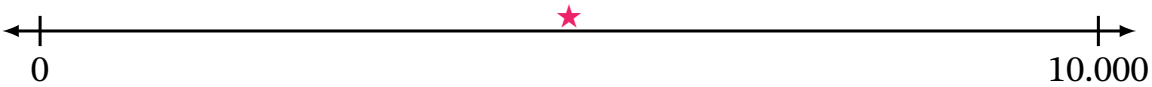

4000

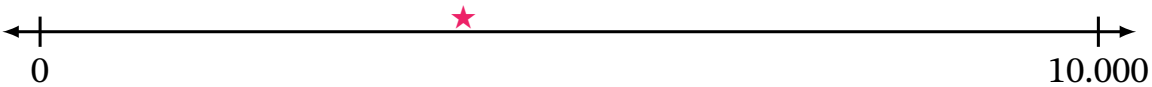

10.000

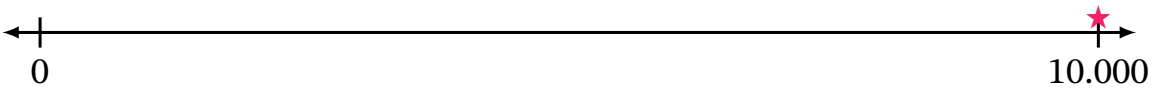

6000

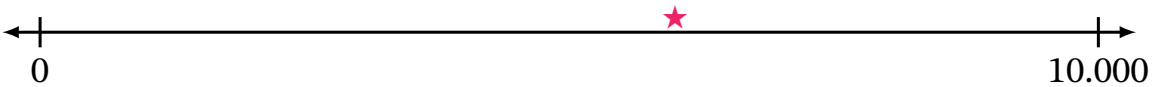

7000

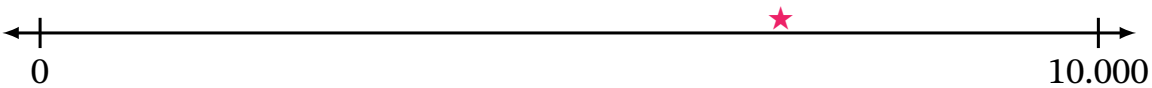

Colocar Números en Rectas Numéricas (D)

Nombre: _____ Fecha: _____ Puntuación: _____

Dibujen una estrella en el lugar de la recta numérica donde se encontraría cada número.

5000

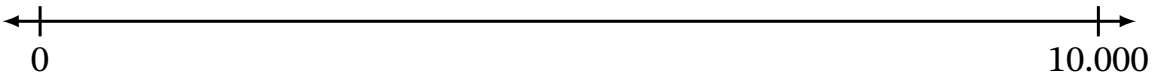

0

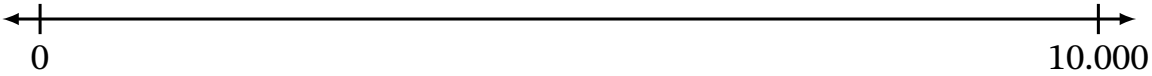

3000

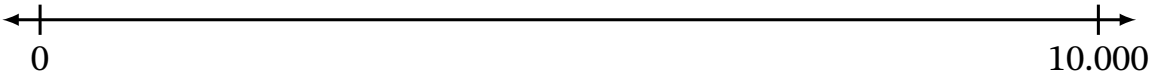

4000

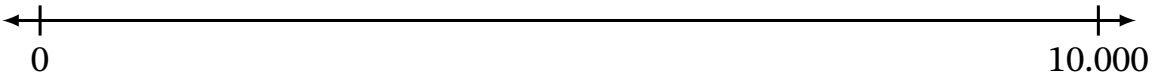

6000

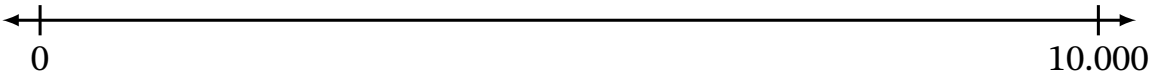

9000

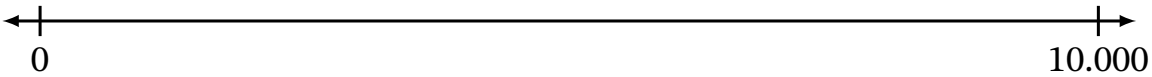

2000

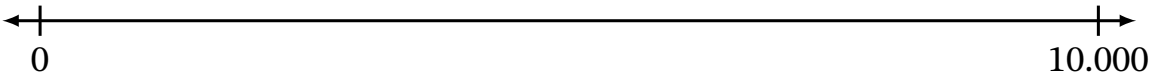

10.000

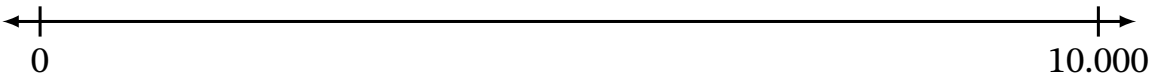

7000

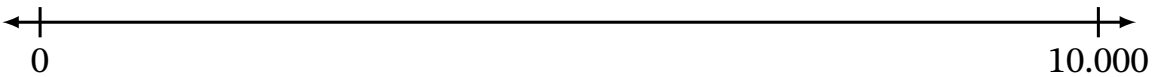

8000

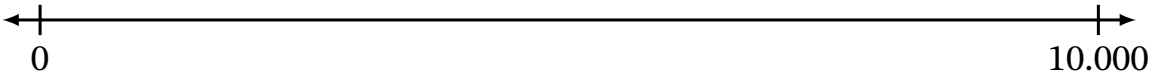

Colocar Números en Rectas Numéricas (D) Respuestas

Nombre: _____ Fecha: _____ Puntuación: _____

Dibujen una estrella en el lugar de la recta numérica donde se encontraría cada número.

5000

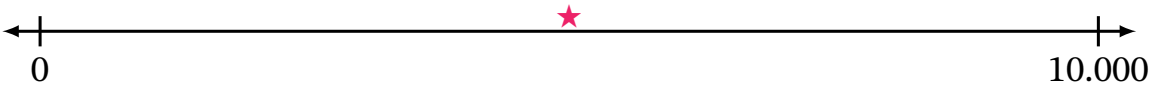

0

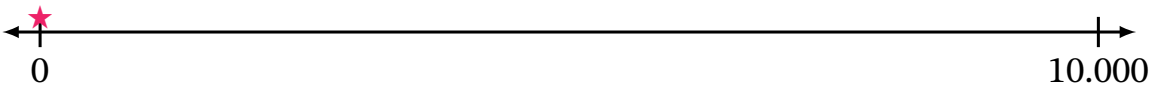

3000

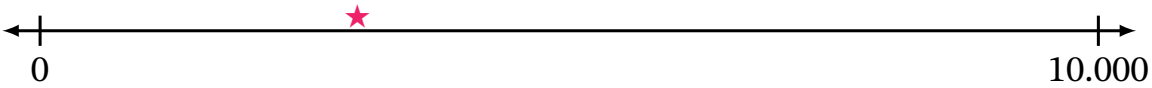

4000

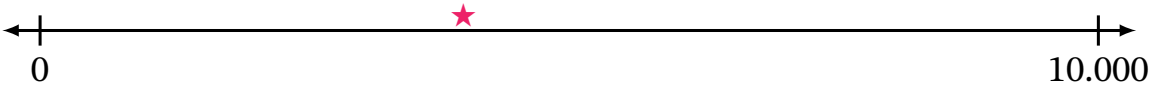

6000

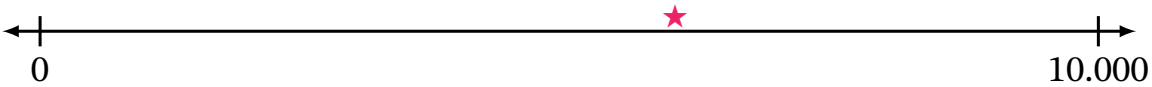

9000

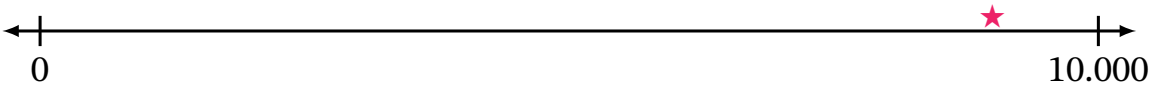

2000

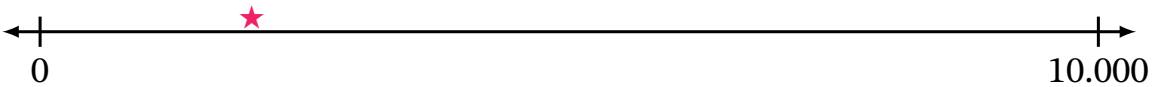

10.000

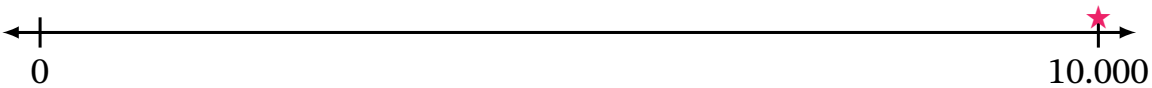

7000

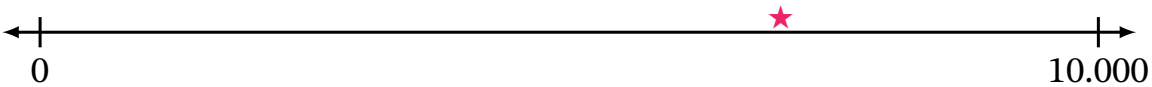

8000

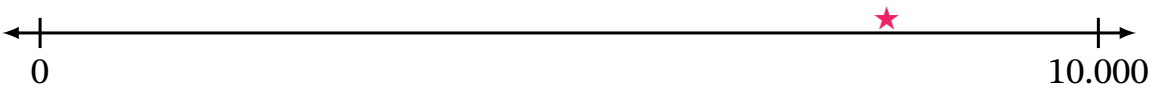

Colocar Números en Rectas Numéricas (E)

Nombre: _____ Fecha: _____ Puntuación: _____

Dibujen una estrella en el lugar de la recta numérica donde se encontraría cada número.

5000

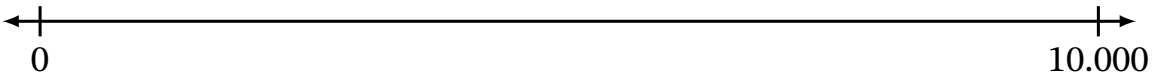

8000

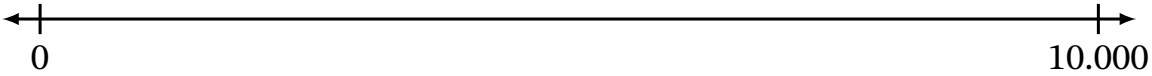

6000

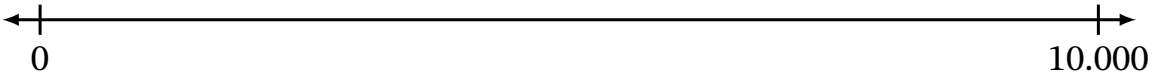

3000

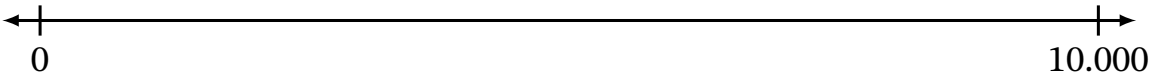

4000

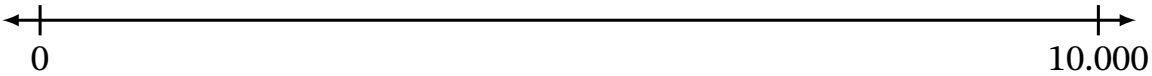

7000

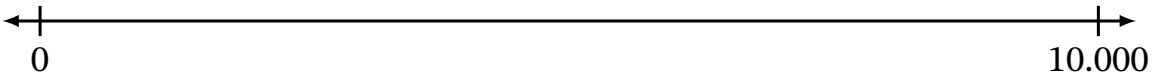

9000

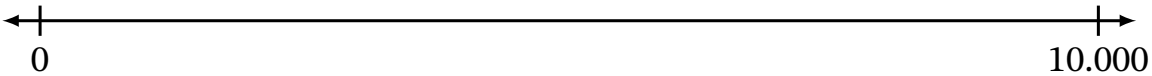

10.000

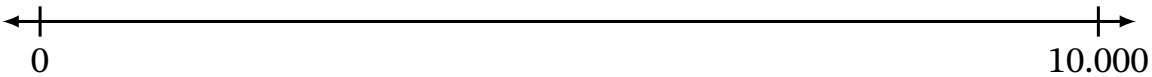

0

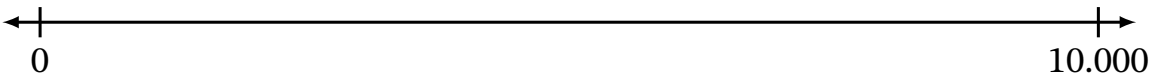

2000

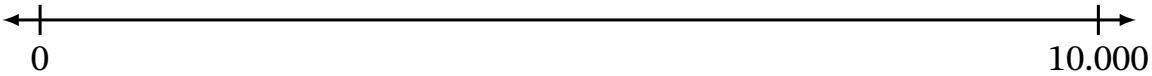

Colocar Números en Rectas Numéricas (E) Respuestas

Nombre: _____ Fecha: _____ Puntuación: _____

Dibujen una estrella en el lugar de la recta numérica donde se encontraría cada número.

5000

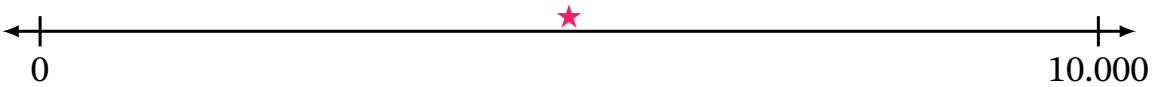

8000

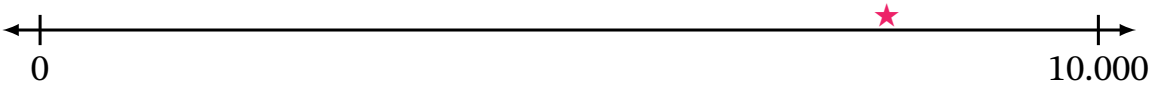

6000

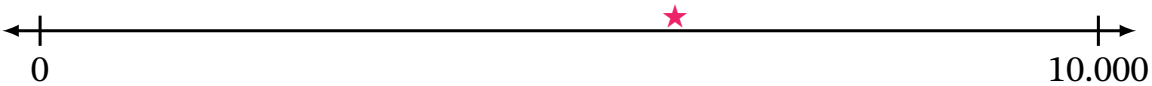

3000

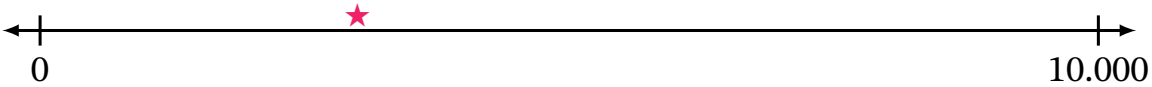

4000

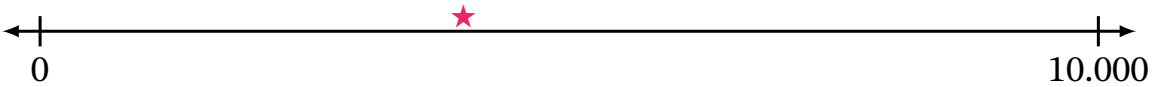

7000

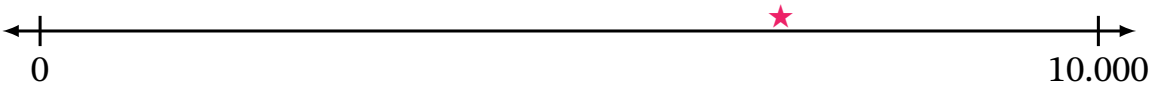

9000

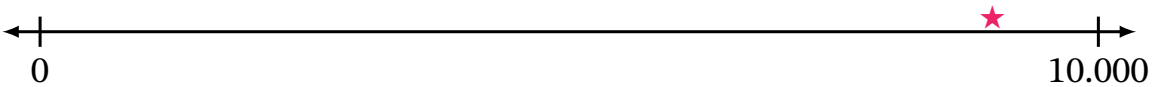

10.000

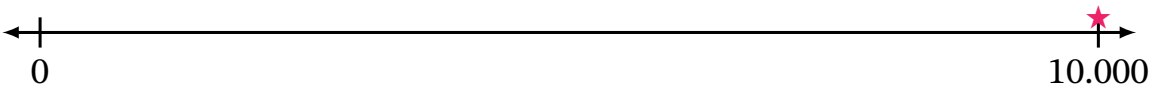

0

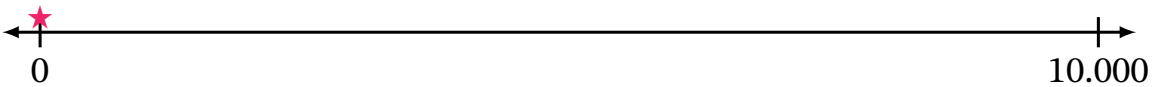

2000

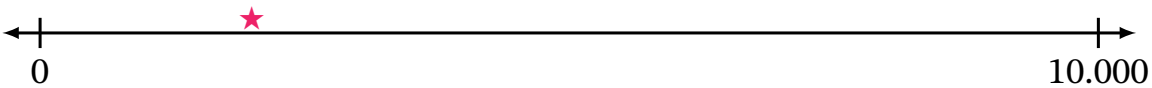

Colocar Números en Rectas Numéricas (F)

Nombre: _____ Fecha: _____ Puntuación: _____

Dibujen una estrella en el lugar de la recta numérica donde se encontraría cada número.

9000

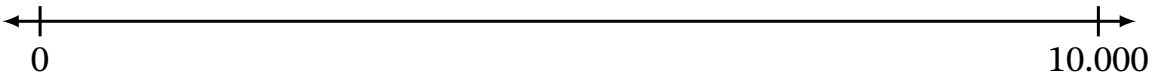

3000

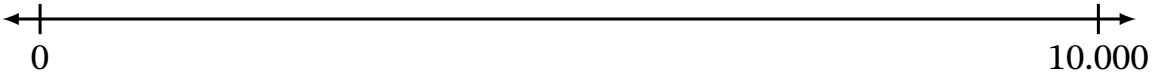

1000

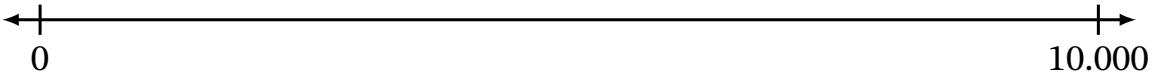

7000

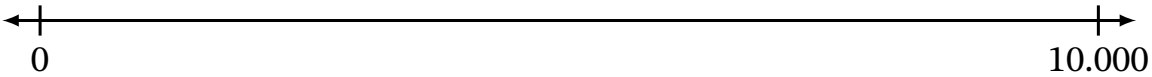

10.000

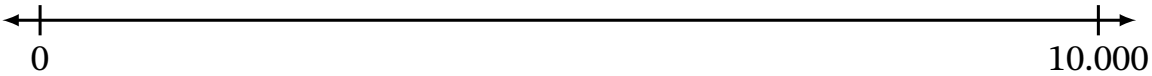

8000

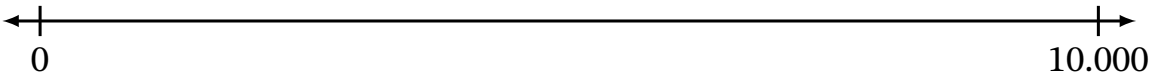

4000

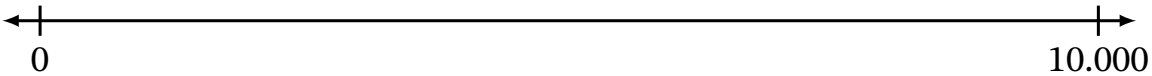

5000

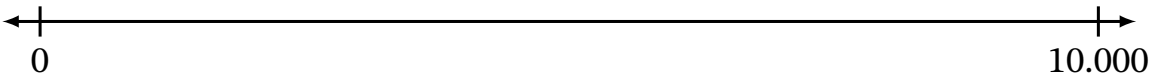

6000

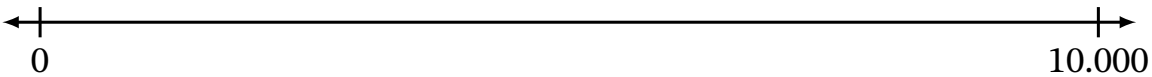

2000

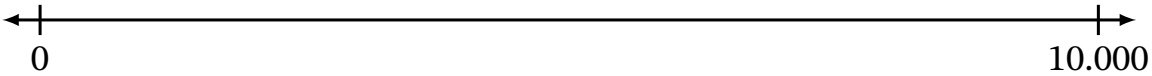

Colocar Números en Rectas Numéricas (F) Respuestas

Nombre: _____ Fecha: _____ Puntuación: _____

Dibujen una estrella en el lugar de la recta numérica donde se encontraría cada número.

9000

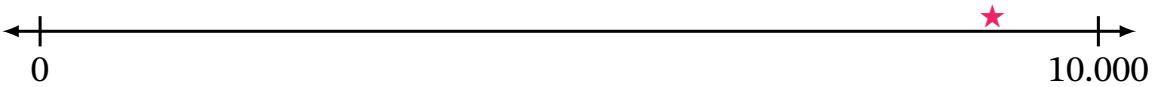

3000

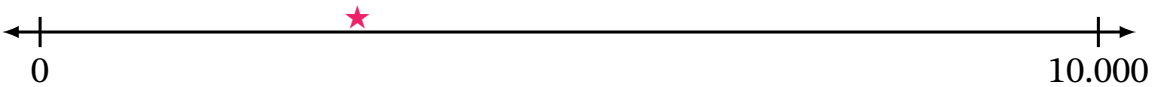

1000

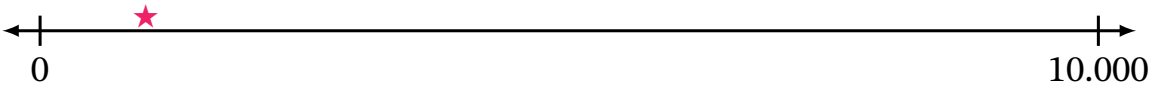

7000

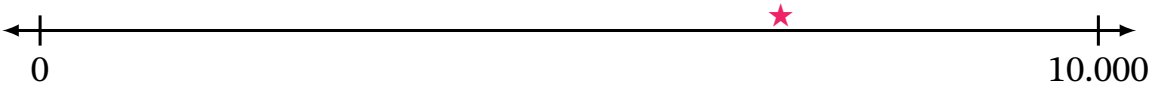

10.000

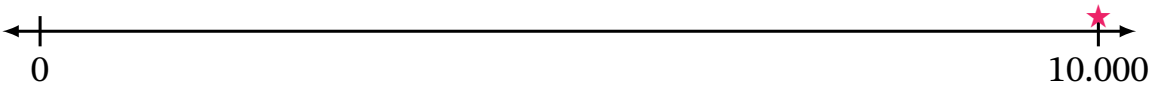

8000

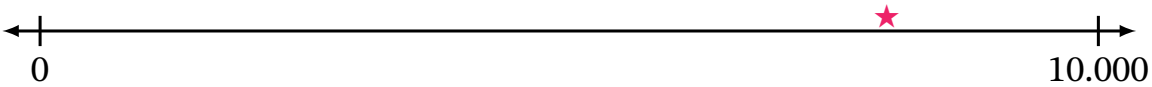

4000

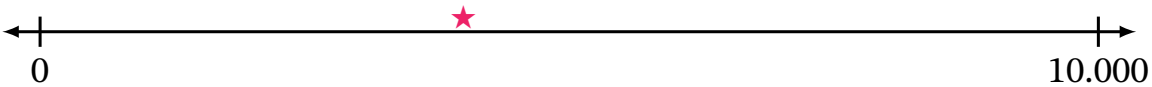

5000

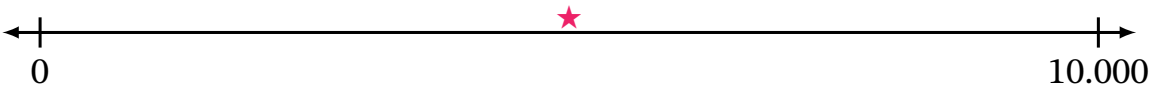

6000

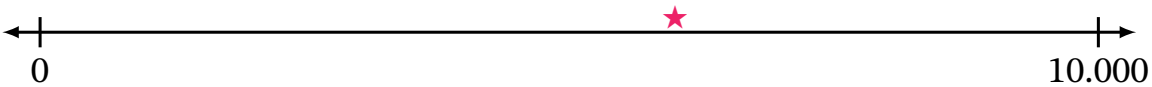

2000

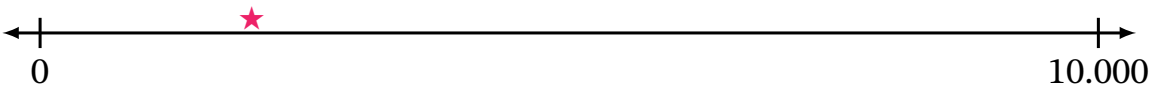

Colocar Números en Rectas Numéricas (G)

Nombre: _____ Fecha: _____ Puntuación: _____

Dibujen una estrella en el lugar de la recta numérica donde se encontraría cada número.

5000

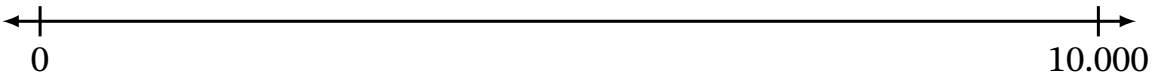

4000

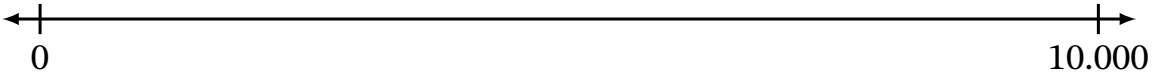

2000

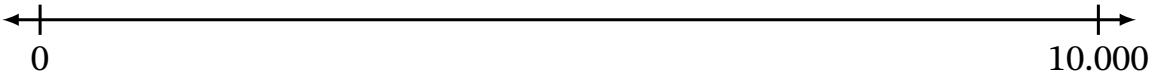

6000

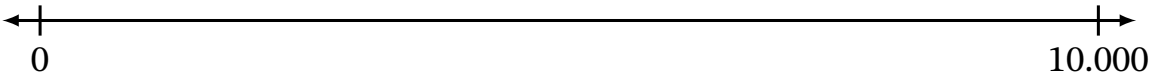

7000

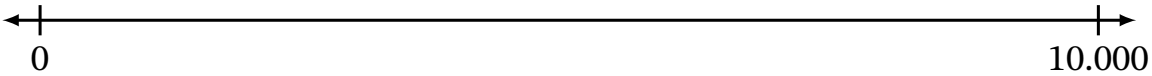

0

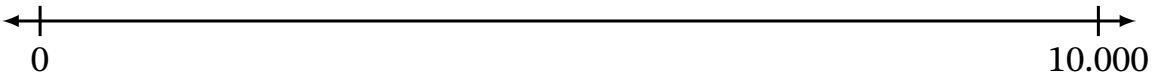

10.000

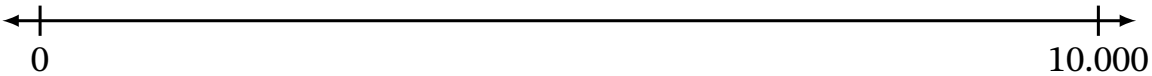

8000

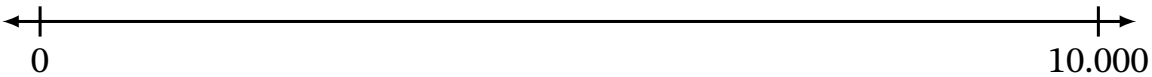

3000

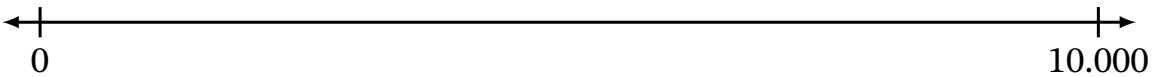

9000

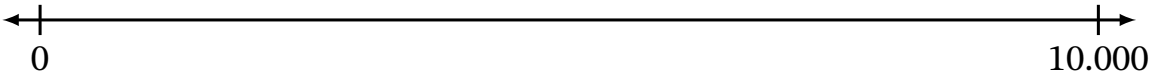

Colocar Números en Rectas Numéricas (G) Respuestas

Nombre: _____ Fecha: _____ Puntuación: _____

Dibujen una estrella en el lugar de la recta numérica donde se encontraría cada número.

5000

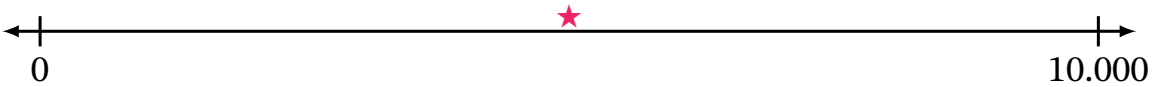

4000

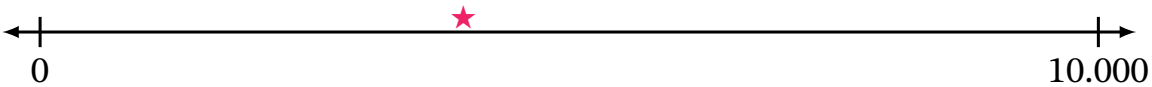

2000

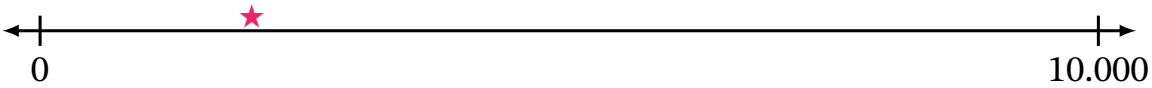

6000

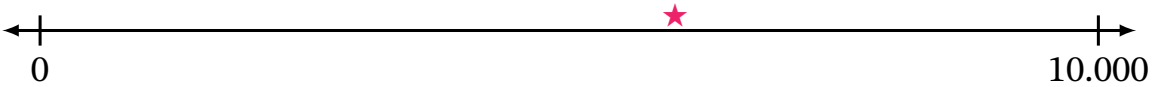

7000

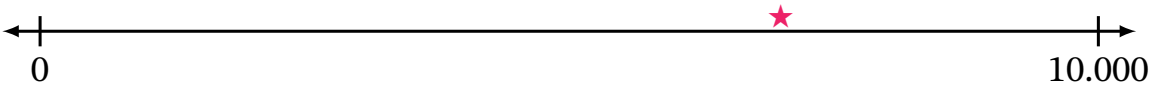

0

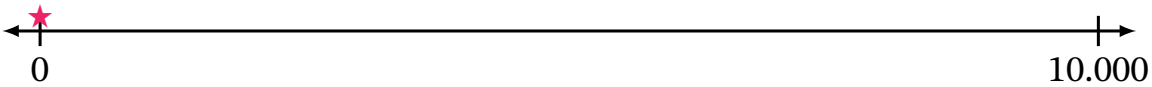

10.000

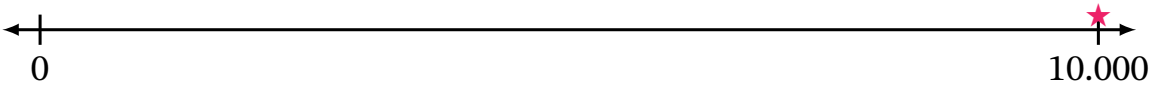

8000

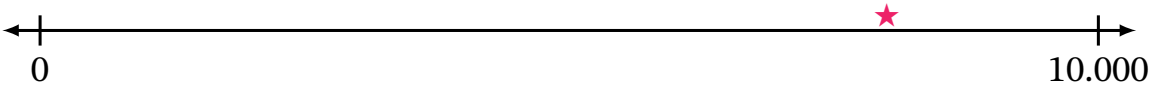

3000

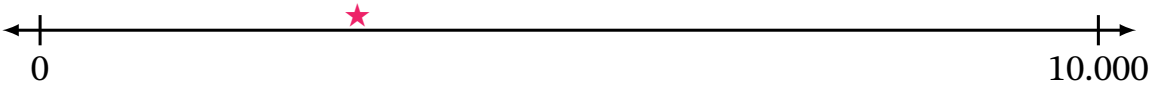

9000

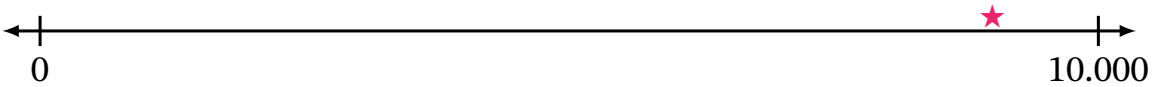

Colocar Números en Rectas Numéricas (H)

Nombre: _____ Fecha: _____ Puntuación: _____

Dibujen una estrella en el lugar de la recta numérica donde se encontraría cada número.

6000

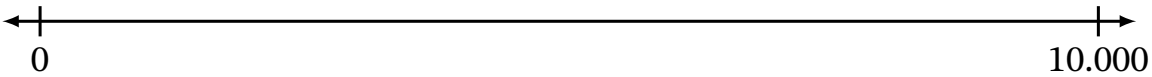

0

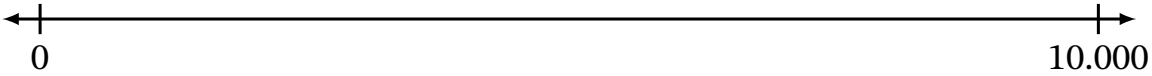

2000

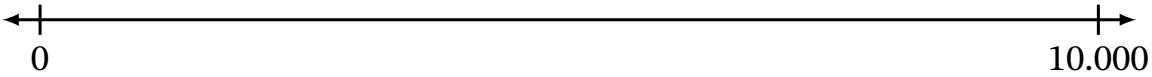

9000

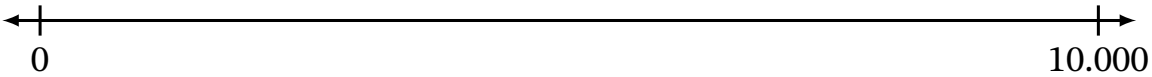

8000

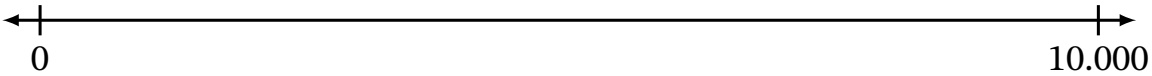

5000

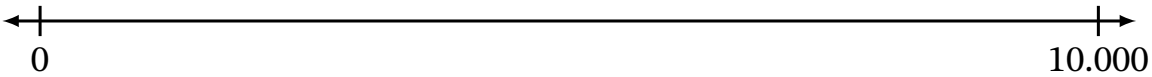

3000

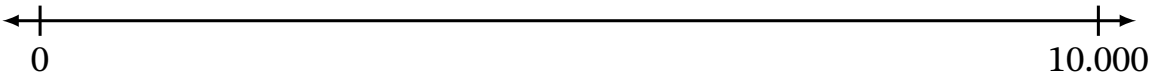

10.000

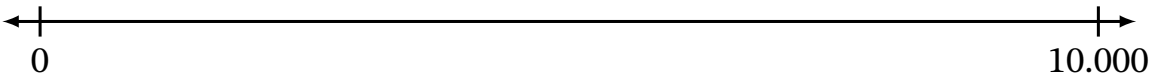

4000

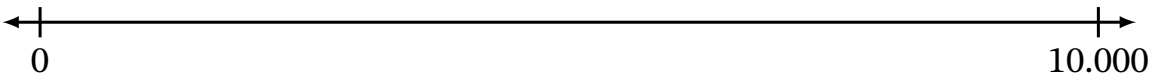

7000

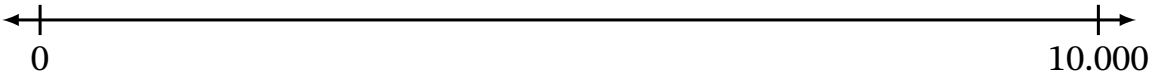

Colocar Números en Rectas Numéricas (H) Respuestas

Nombre: _____ Fecha: _____ Puntuación: _____

Dibujen una estrella en el lugar de la recta numérica donde se encontraría cada número.

6000

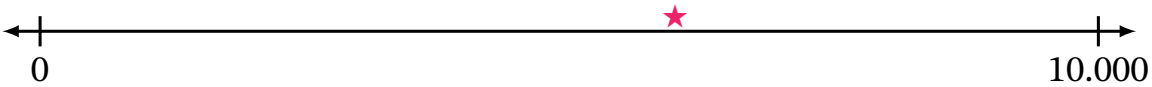

0

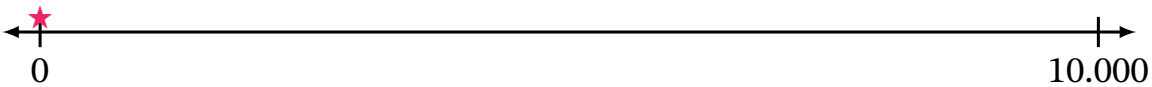

2000

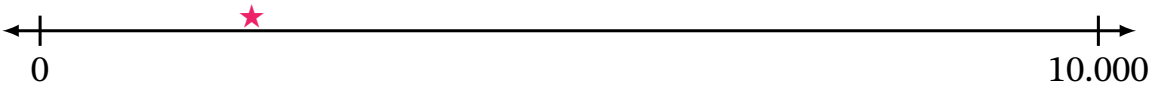

9000

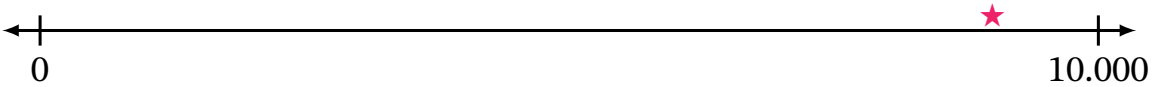

8000

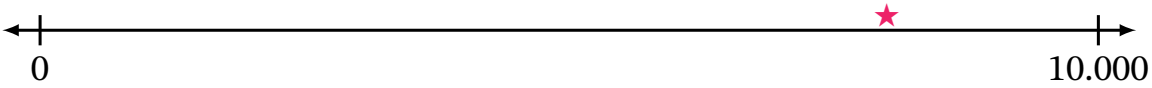

5000

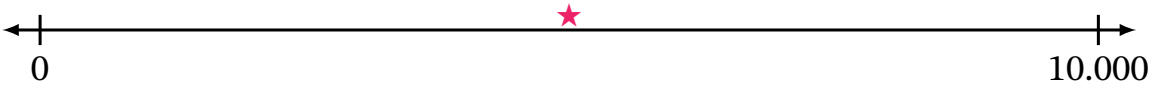

3000

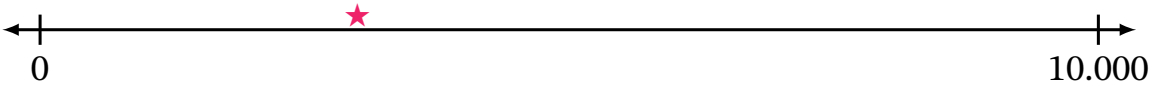

10.000

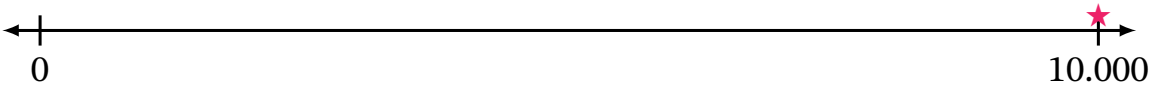

4000

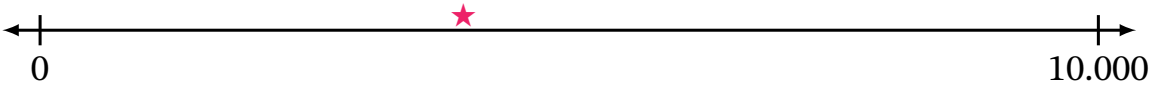

7000

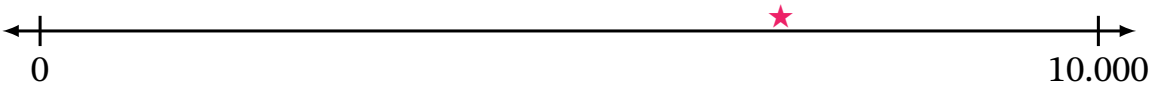

Colocar Números en Rectas Numéricas (I)

Nombre: _____ Fecha: _____ Puntuación: _____

Dibujen una estrella en el lugar de la recta numérica donde se encontraría cada número.

9000

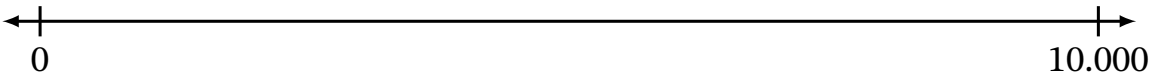

7000

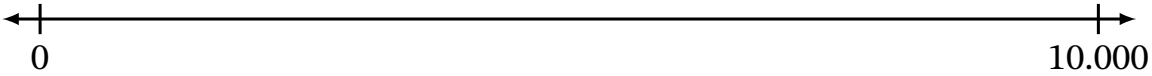

4000

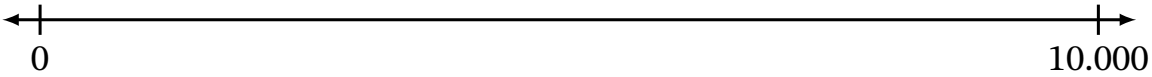

0

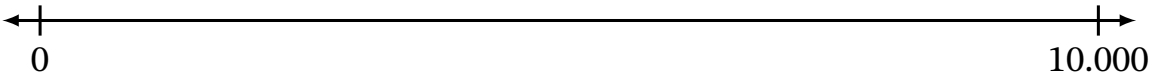

5000

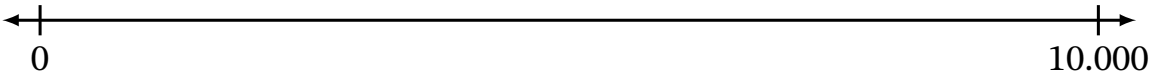

8000

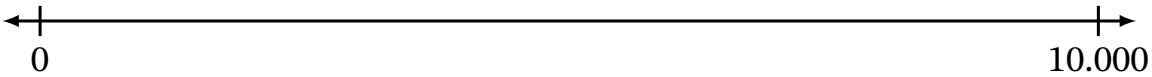

10.000

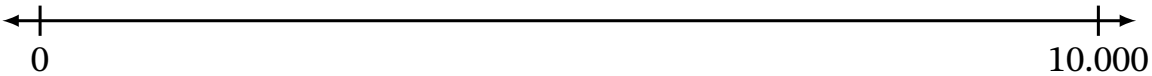

2000

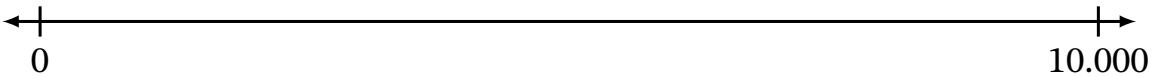

3000

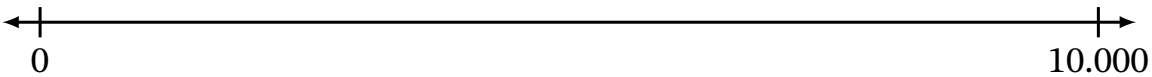

6000

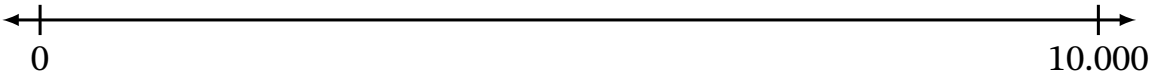

Colocar Números en Rectas Numéricas (I) Respuestas

Nombre: _____ Fecha: _____ Puntuación: _____

Dibujen una estrella en el lugar de la recta numérica donde se encontraría cada número.

9000

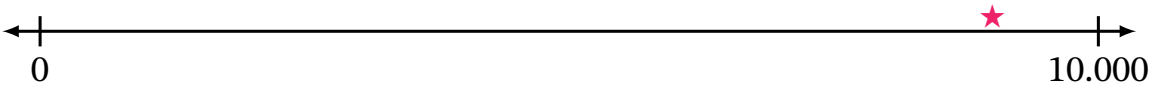

7000

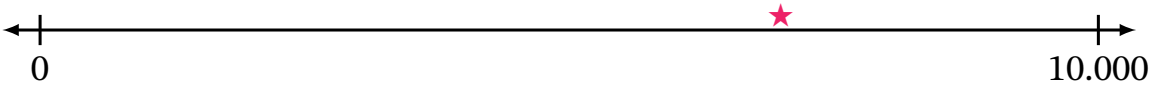

4000

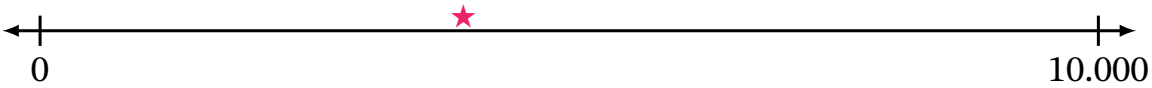

0

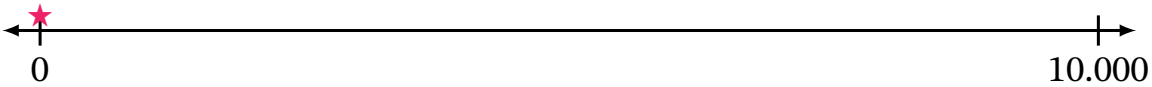

5000

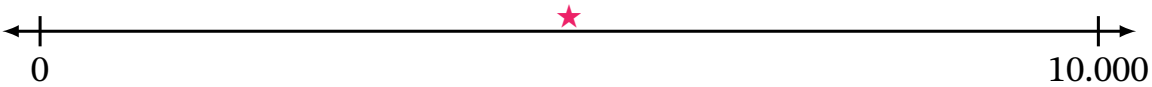

8000

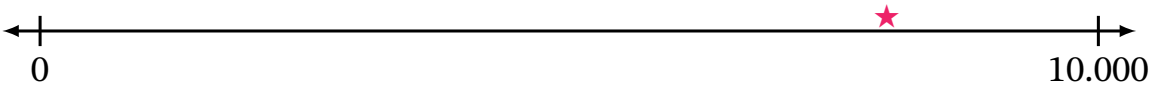

10.000

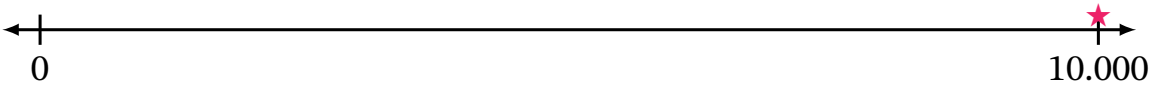

2000

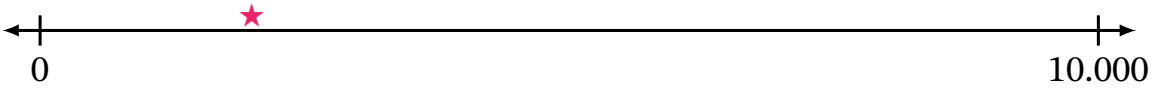

3000

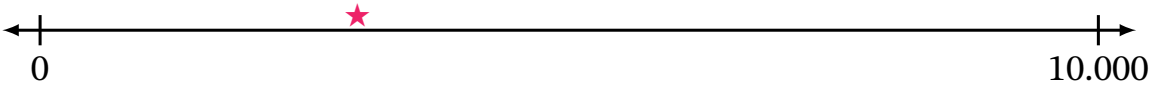

6000

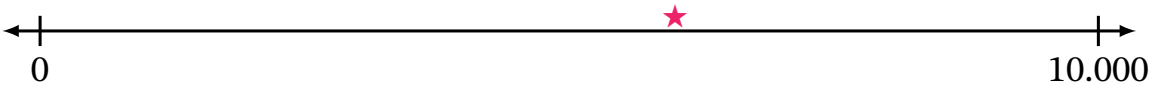

Colocar Números en Rectas Numéricas (J)

Nombre: _____ Fecha: _____ Puntuación: _____

Dibujen una estrella en el lugar de la recta numérica donde se encontraría cada número.

3000

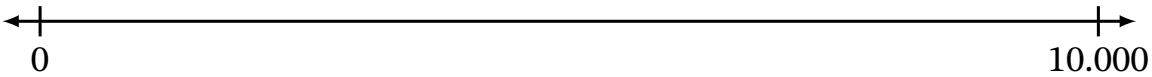

7000

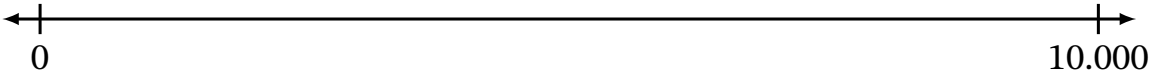

4000

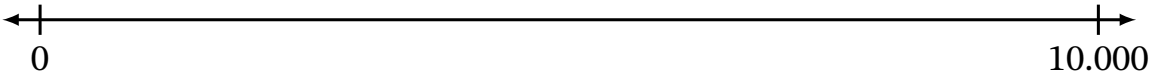

5000

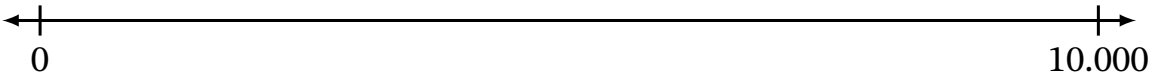

8000

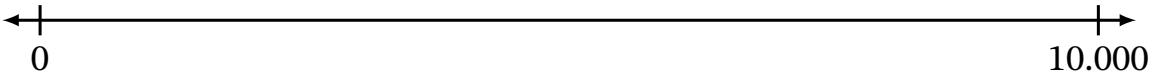

10.000

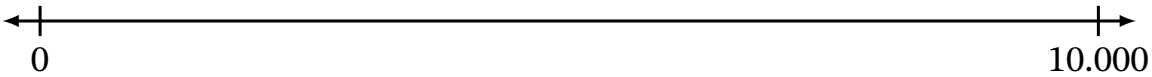

6000

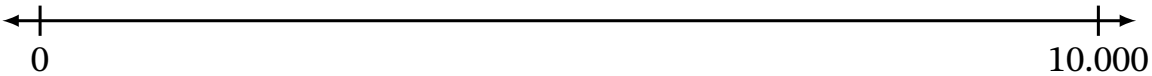

2000

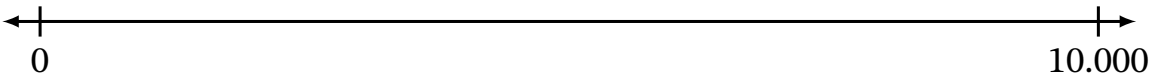

0

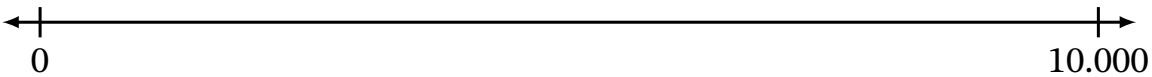

9000

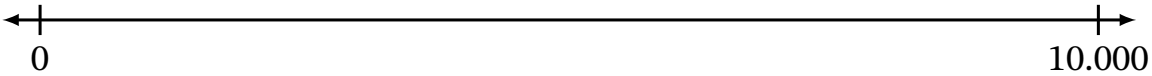

Colocar Números en Rectas Numéricas (J) Respuestas

Nombre: _____ Fecha: _____ Puntuación: _____

Dibujen una estrella en el lugar de la recta numérica donde se encontraría cada número.

3000

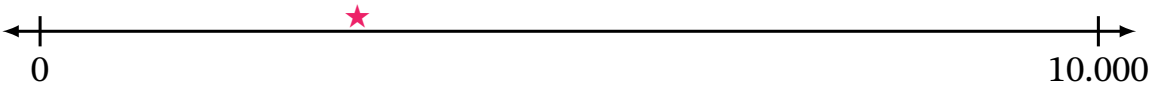

7000

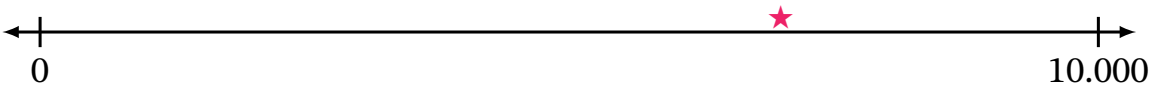

4000

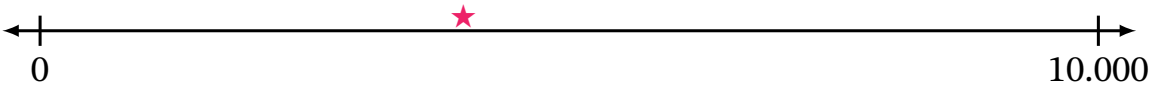

5000

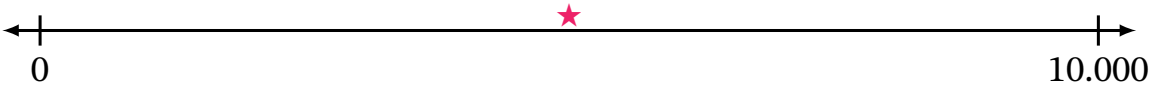

8000

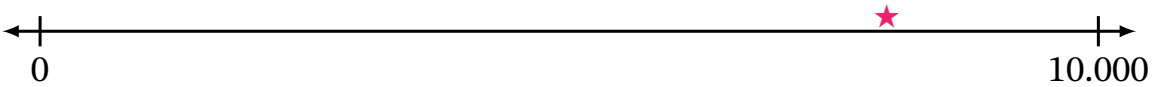

10.000

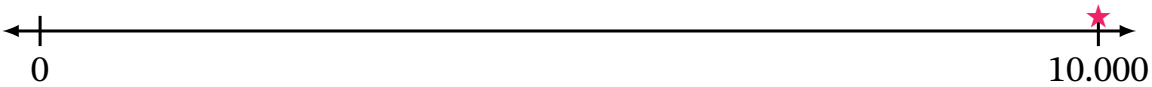

6000

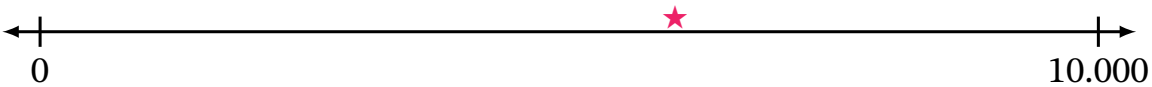

2000

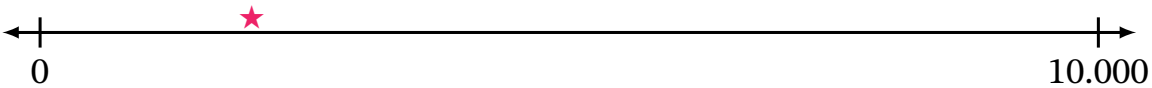

0

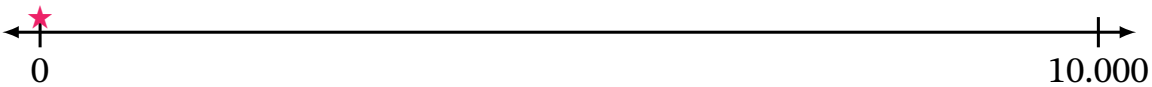

9000

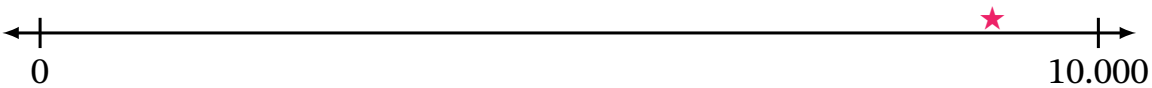