Dibujar la Hora en Relojes Analógicos (B)

Nombre: _____ Fecha: _____

Dibuje cada hora en el reloj que tiene encima.

1.

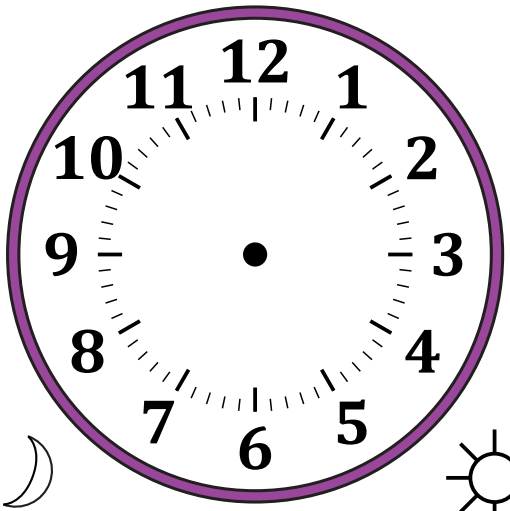

Medianoche Mediodía

6:18 AM

2.

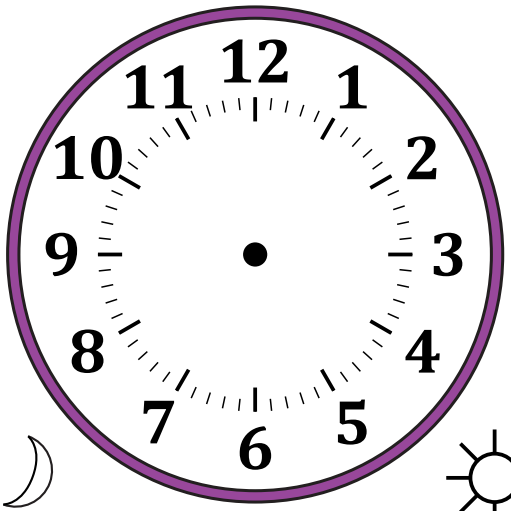

Medianoche Mediodía

4:51 AM

3.

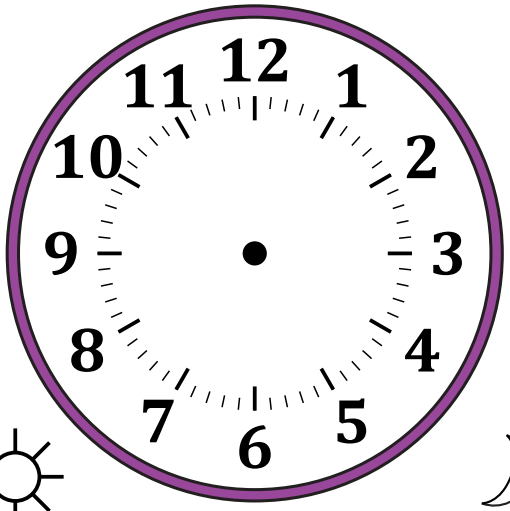

Mediodía Medianoche

1:51 PM

4.

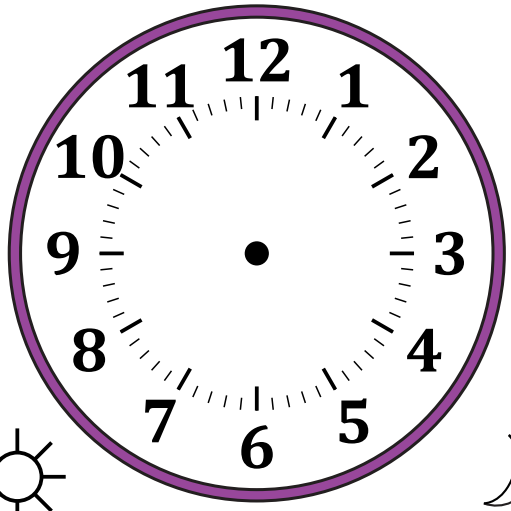

Mediodía Medianoche

11:32 PM

Dibujar la Hora en Relojes Analógicos (B) Respuestas

Nombre: _____ Fecha: _____

Dibuje cada hora en el reloj que tiene encima.

1.

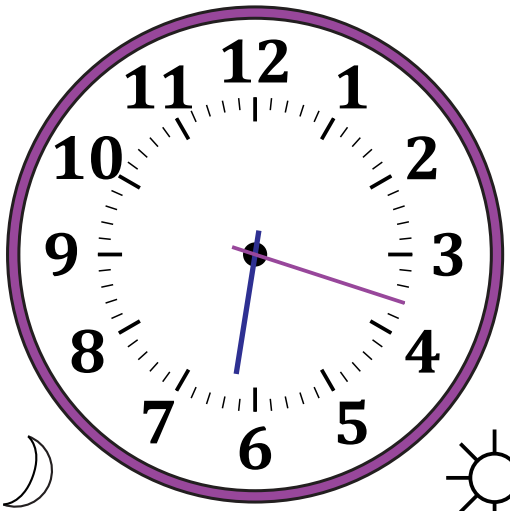

Medianoche Mediodía

6:18 AM

2.

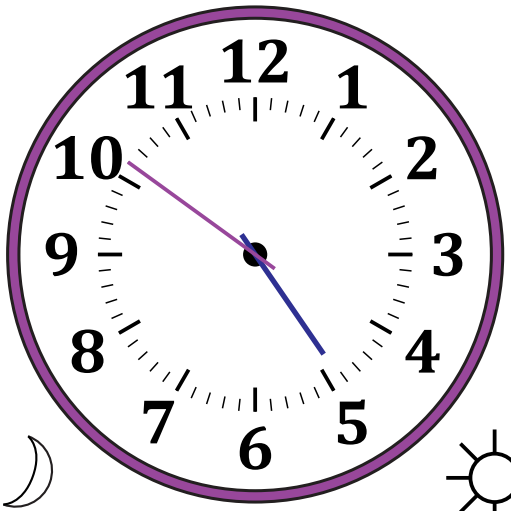

Medianoche Mediodía

4:51 AM

3.

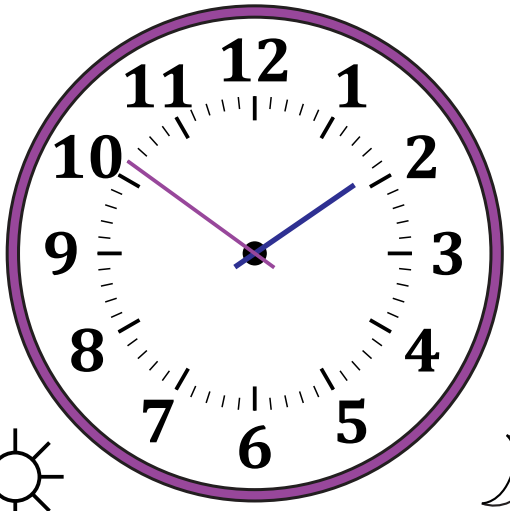

Mediodía Medianoche

1:51 PM

4.

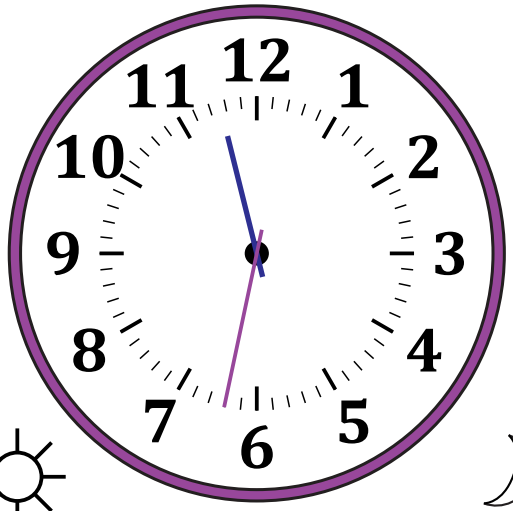

Mediodía Medianoche

11:32 PM