Dibujar la Hora en Relojes Analógicos (F)

Nombre: _____ Fecha: _____

Dibuje cada hora en el reloj que tiene encima.

1.

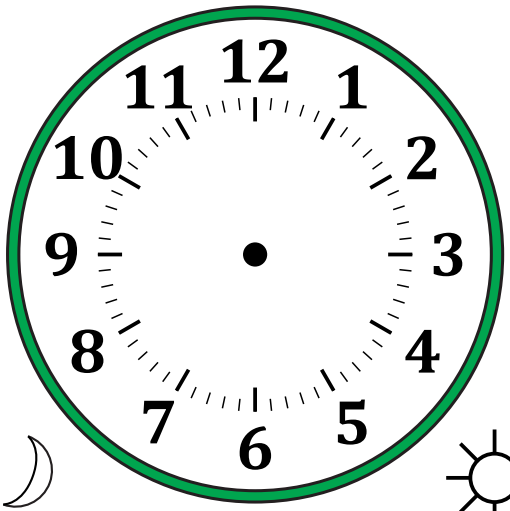

Medianoche Mediodía

12:44:50 AM

2.

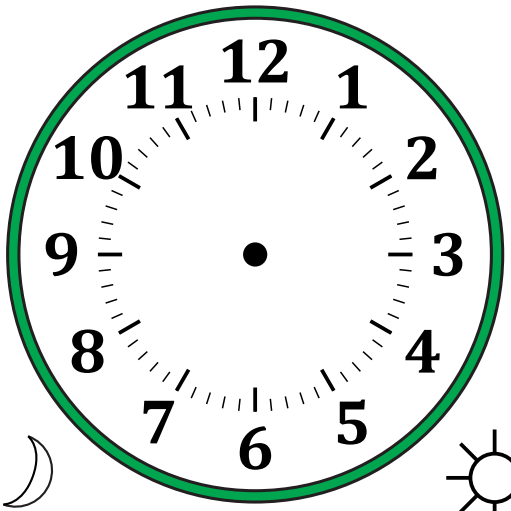

Medianoche Mediodía

7:13:00 AM

3.

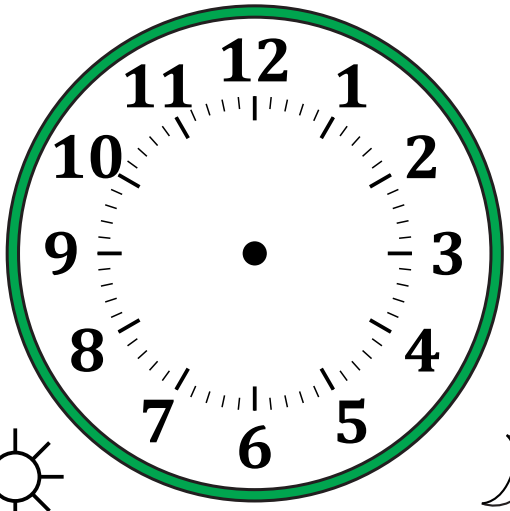

Mediodía Medianoche

10:06:15 PM

4.

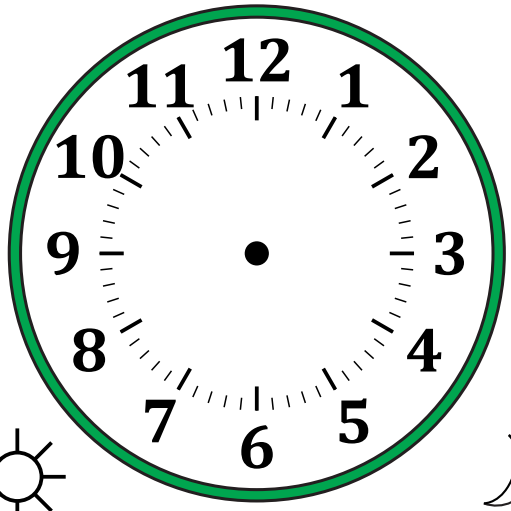

Mediodía Medianoche

2:51:30 PM

Dibujar la Hora en Relojes Analógicos (F) Respuestas

Nombre: _____ Fecha: _____

Dibuje cada hora en el reloj que tiene encima.

1.

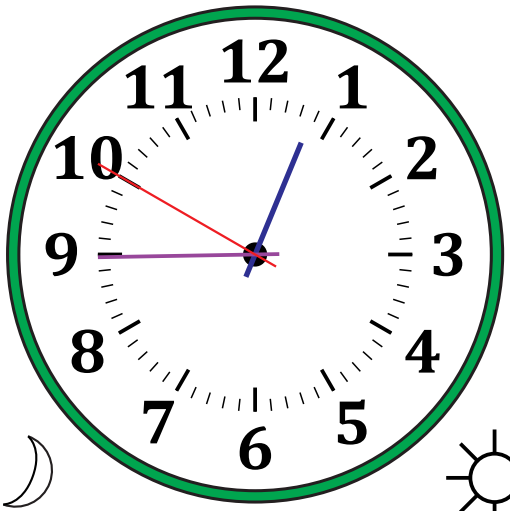

Medianoche Mediodía

12:44:50 AM

2.

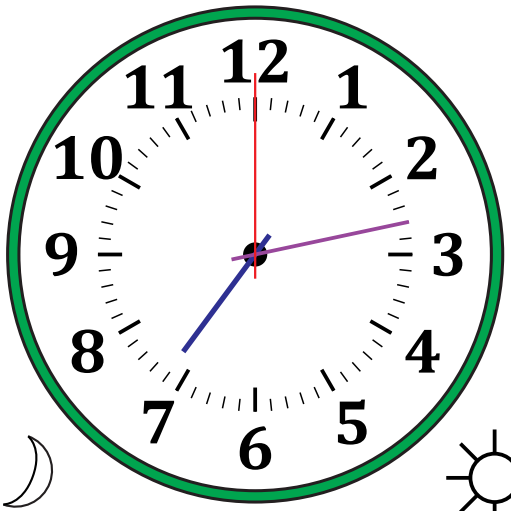

Medianoche Mediodía

7:13:00 AM

3.

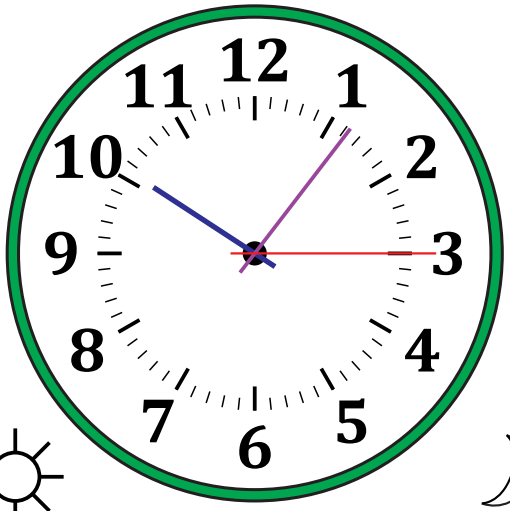

Mediodía Medianoche

10:06:15 PM

4.

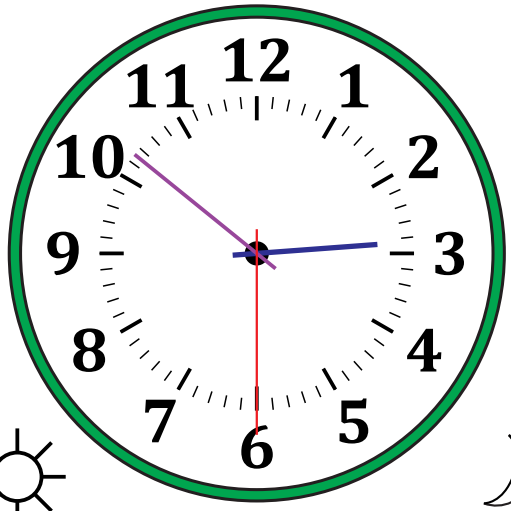

Mediodía Medianoche

2:51:30 PM