Dibujar la Hora en Relojes Analógicos (D)

Nombre: _____ Fecha: _____

Dibuje cada hora en el reloj que tiene encima.

1.

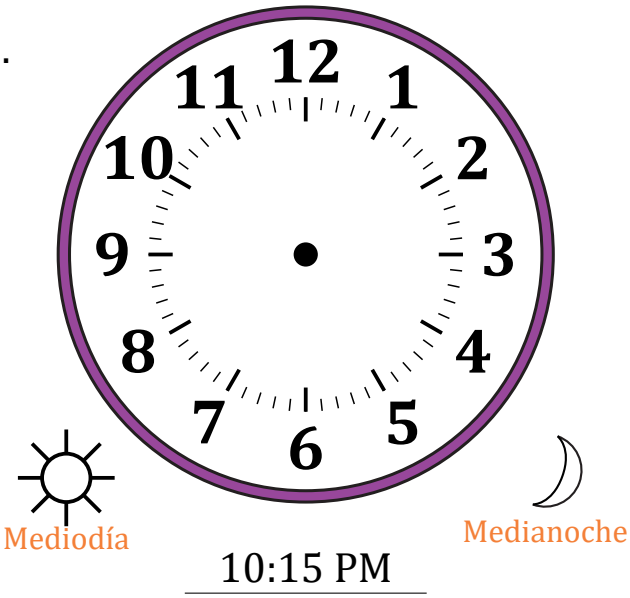

10:15 PM

2.

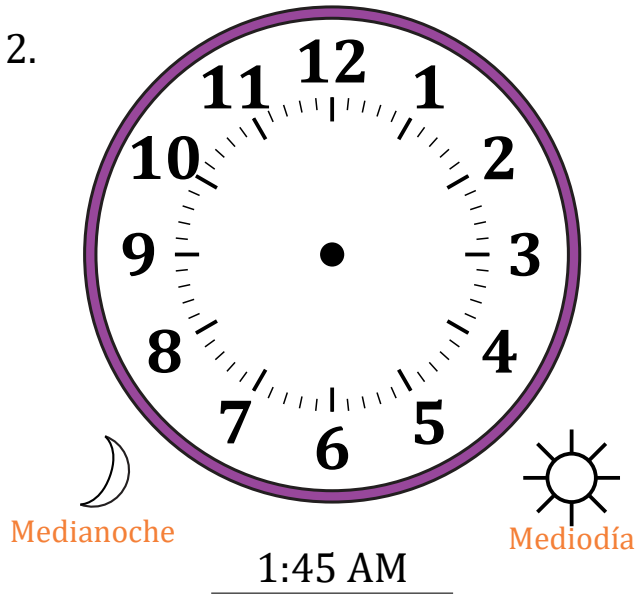

1:45 AM

3.

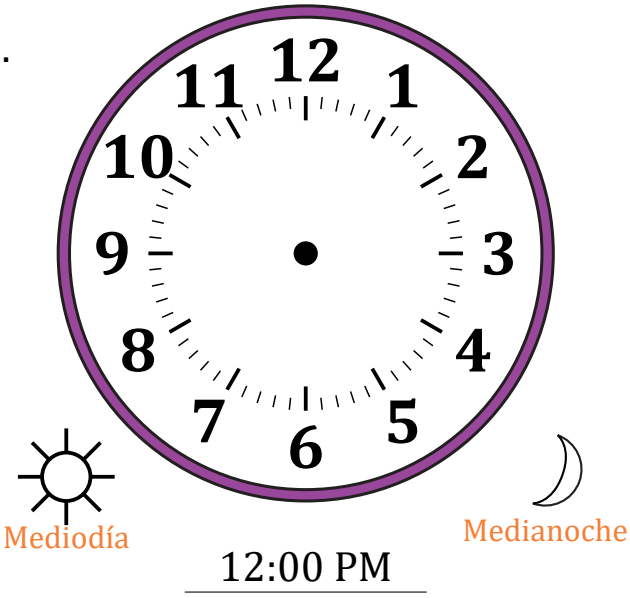

12:00 PM

4.

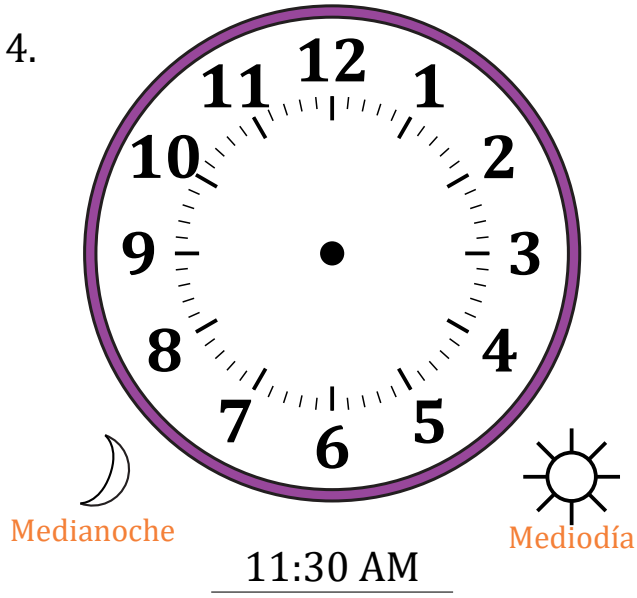

11:30 AM

Dibujar la Hora en Relojes Analógicos (D) Respuestas

Nombre: _____ Fecha: _____

Dibuje cada hora en el reloj que tiene encima.

1.

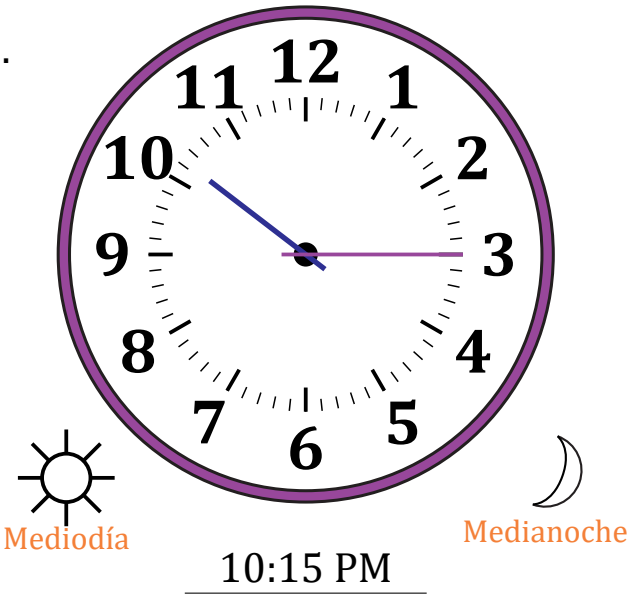

10:15 PM

2.

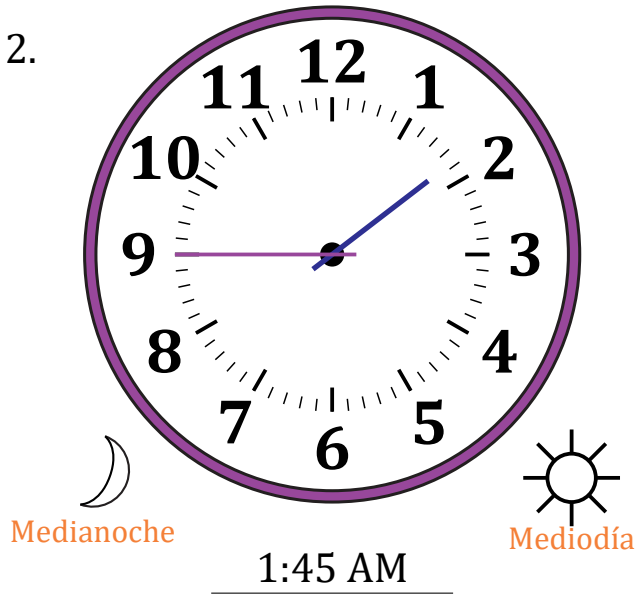

1:45 AM

3.

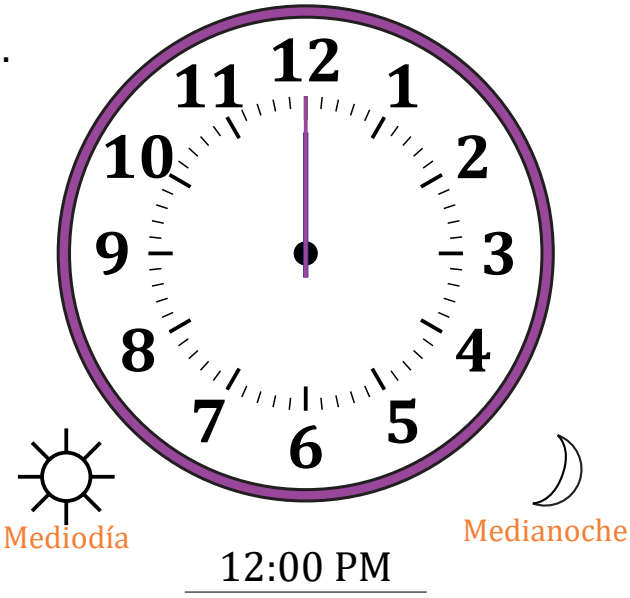

12:00 PM

4.

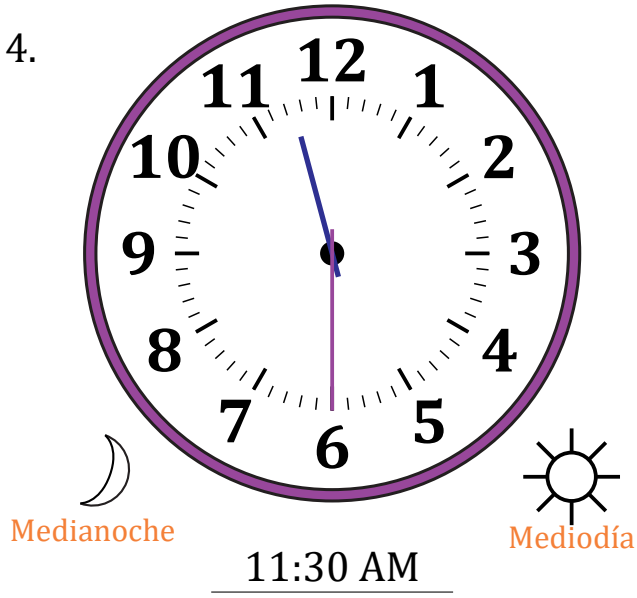

11:30 AM