Dibujar la Hora en Relojes Analógicos (E)

Nombre: _____ Fecha: _____

Dibuje cada hora en el reloj que tiene encima.

1.

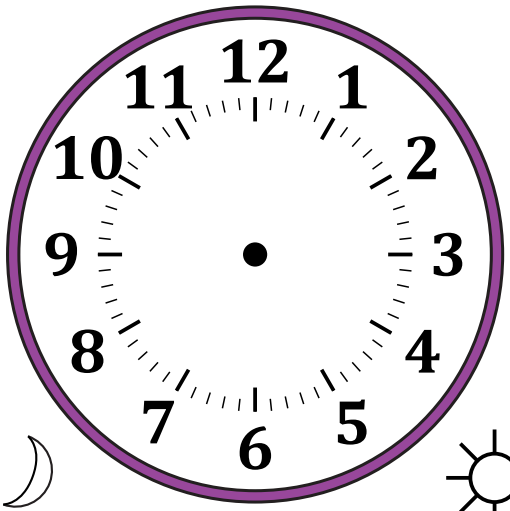

Medianoche Mediodía

11:15 AM

2.

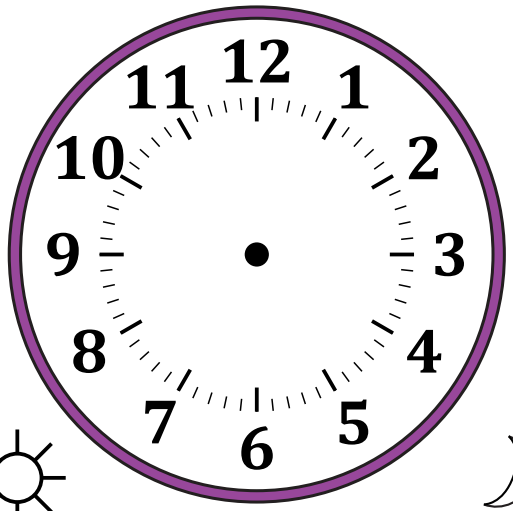

Mediodía Medianoche

2:00 PM

3.

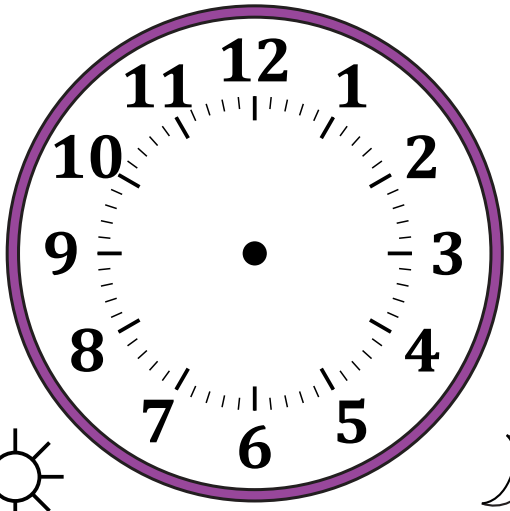

Mediodía Medianoche

11:45 PM

4.

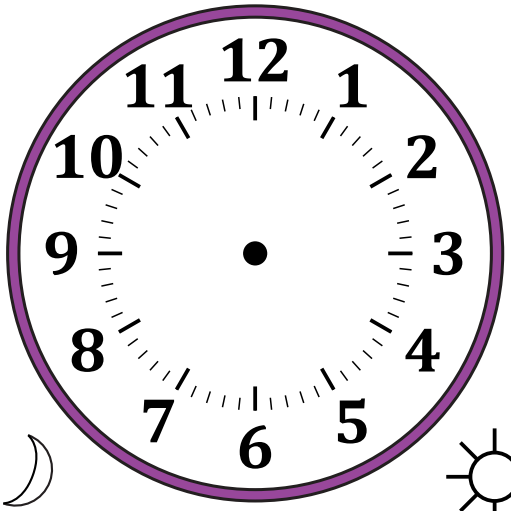

Medianoche Mediodía

12:30 AM

Dibujar la Hora en Relojes Analógicos (E) Respuestas

Nombre: _____ Fecha: _____

Dibuje cada hora en el reloj que tiene encima.

1.

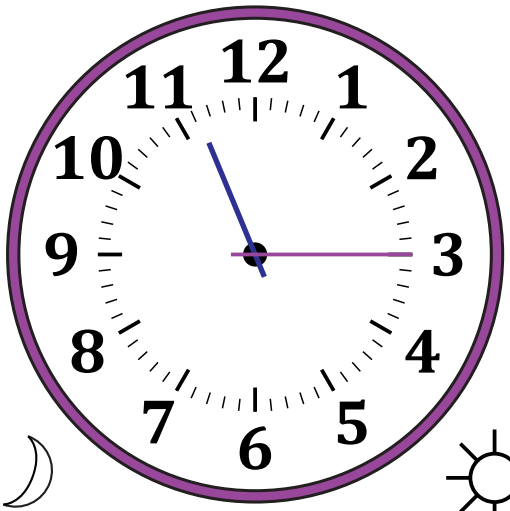

Medianoche Mediodía

11:15 AM

2.

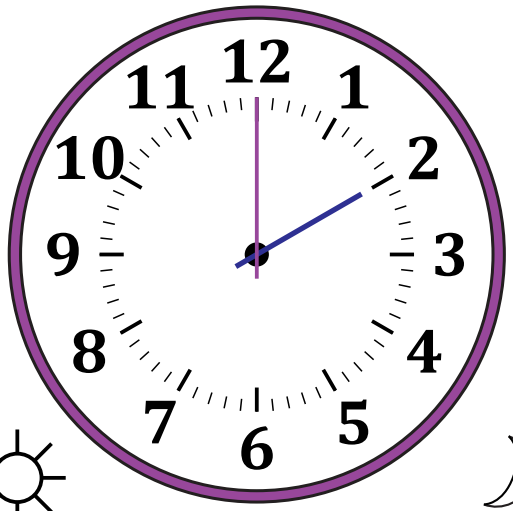

Mediodía Medianoche

2:00 PM

3.

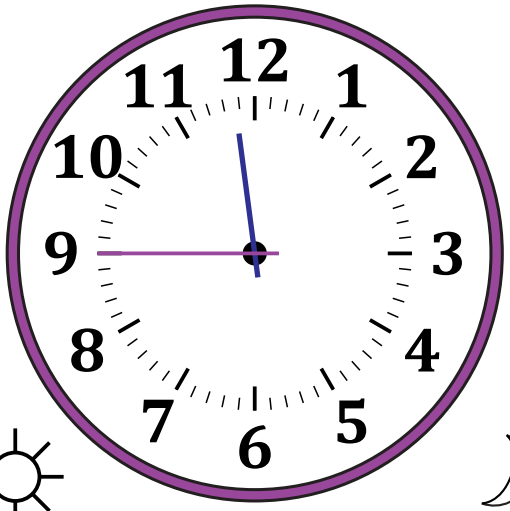

Mediodía Medianoche

11:45 PM

4.

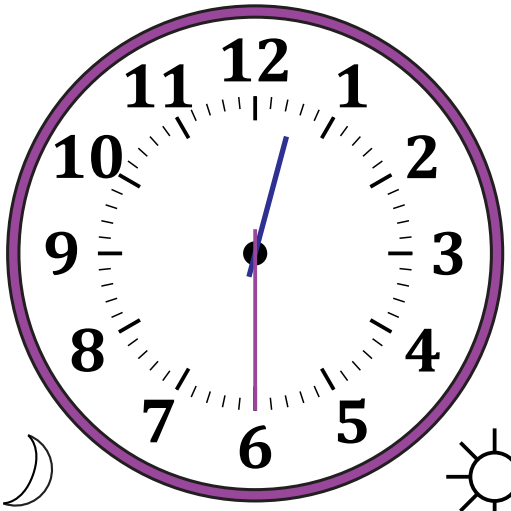

Medianoche Mediodía

12:30 AM