Dibujar la Hora en Relojes Analógicos (H)

Nombre: _____ Fecha: _____

Dibuje cada hora en el reloj que tiene encima.

1.

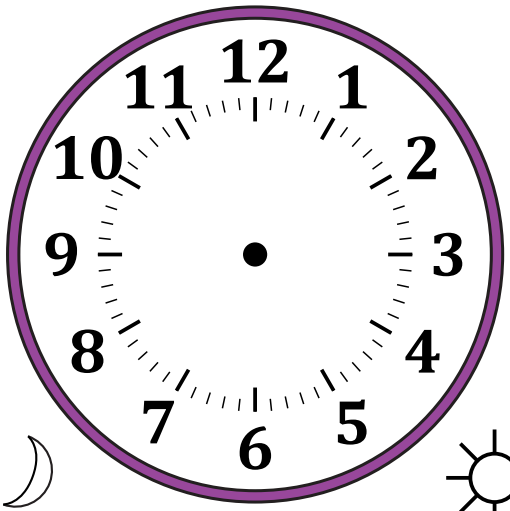

Medianoche Mediodía

12:30 AM

2.

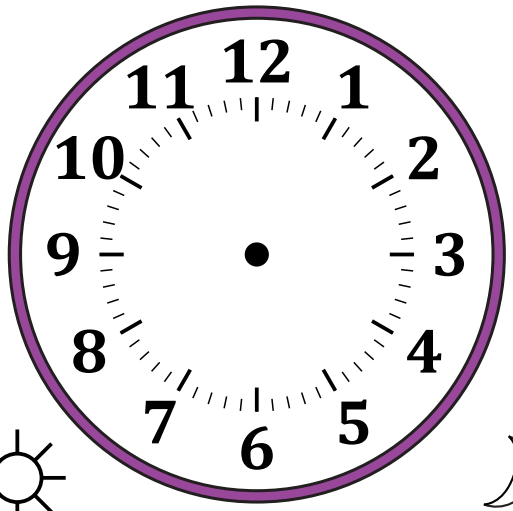

Mediodía Medianoche

1:00 PM

3.

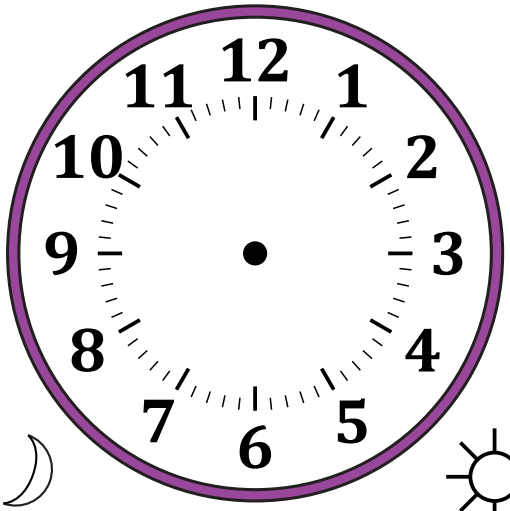

Medianoche Mediodía

11:00 AM

4.

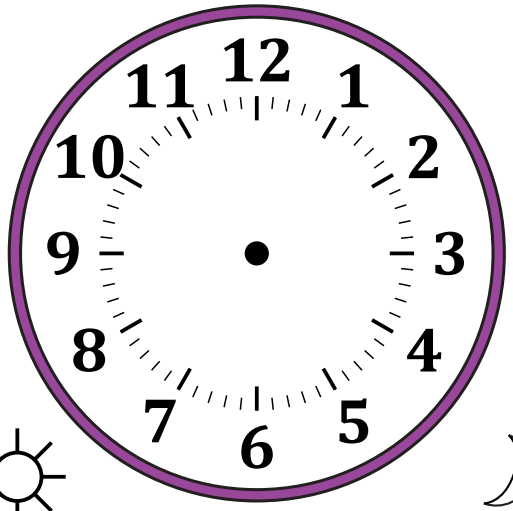

Mediodía Medianoche

7:30 PM

Dibujar la Hora en Relojes Analógicos (H) Respuestas

Nombre: _____ Fecha: _____

Dibuje cada hora en el reloj que tiene encima.

1.

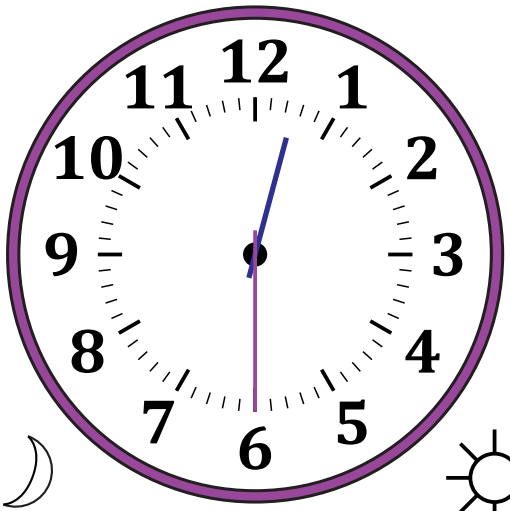

Medianoche Mediodía

12:30 AM

2.

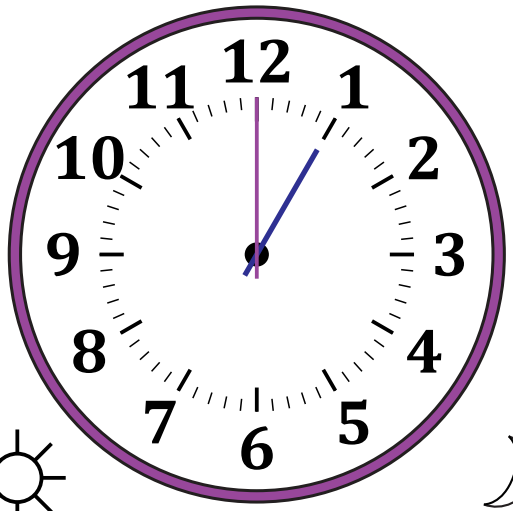

Mediodía Medianoche

1:00 PM

3.

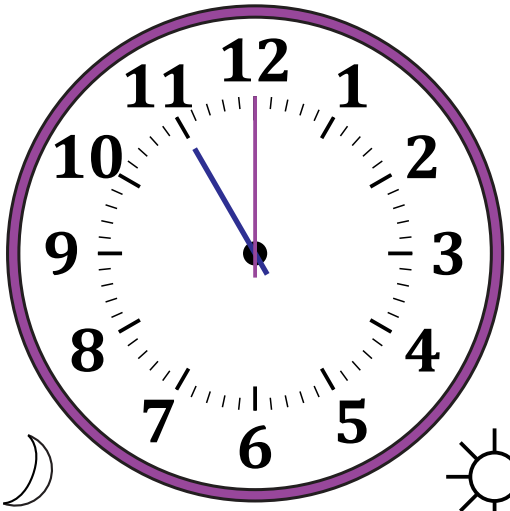

Medianoche Mediodía

11:00 AM

4.

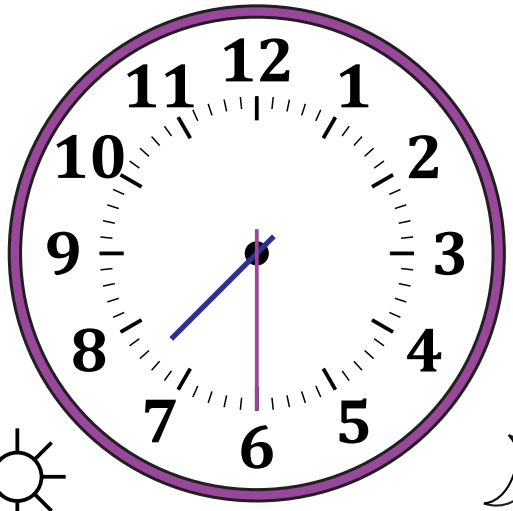

Mediodía Medianoche

7:30 PM