Dibujar la Hora en Relojes Analógicos (D)

Nombre: _____ Fecha: _____

Dibuje cada hora en el reloj que tiene encima.

1.

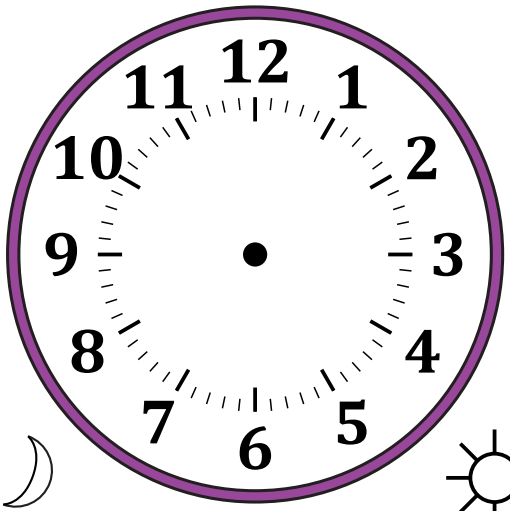

Medianoche Mediodía

1:00 AM

2.

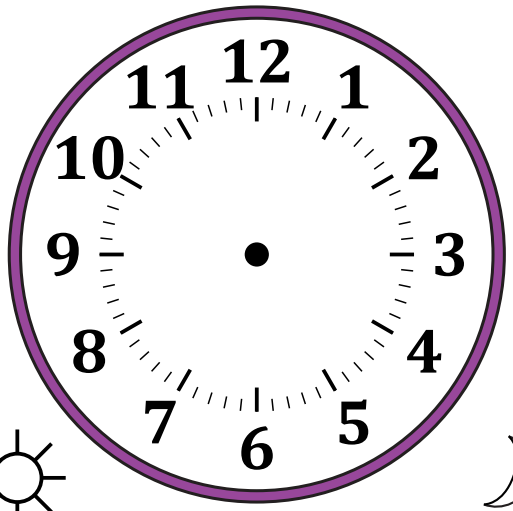

Mediodía Medianoche

6:00 PM

3.

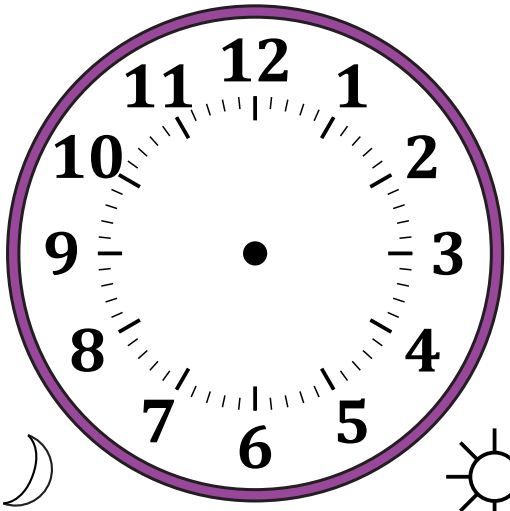

Medianoche Mediodía

6:00 AM

4.

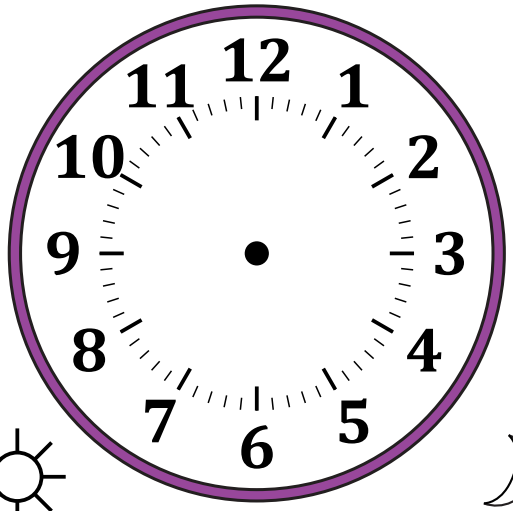

Mediodía Medianoche

4:00 PM

Dibujar la Hora en Relojes Analógicos (D) Respuestas

Nombre: _____ Fecha: _____

Dibuje cada hora en el reloj que tiene encima.

1.

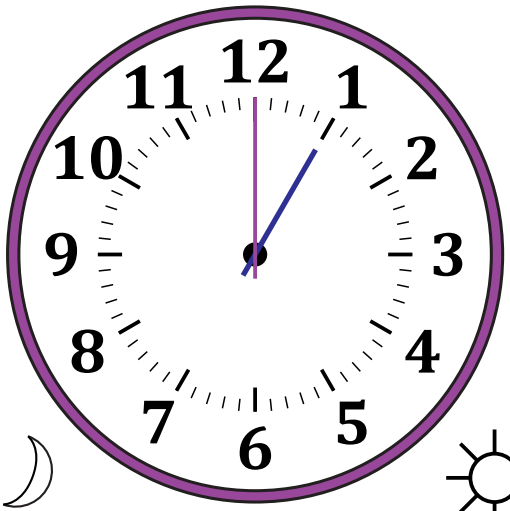

Medianoche Mediodía

1:00 AM

2.

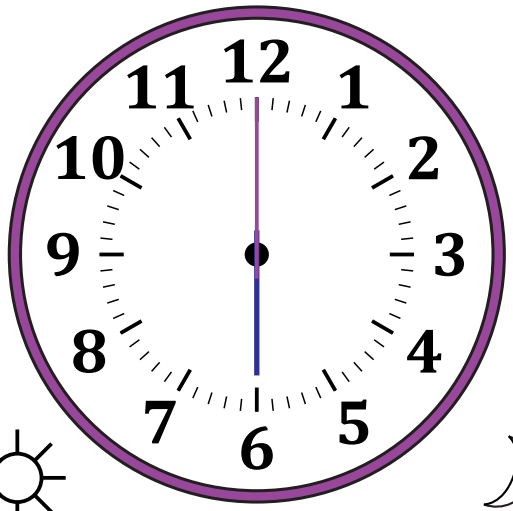

Mediodía Medianoche

6:00 PM

3.

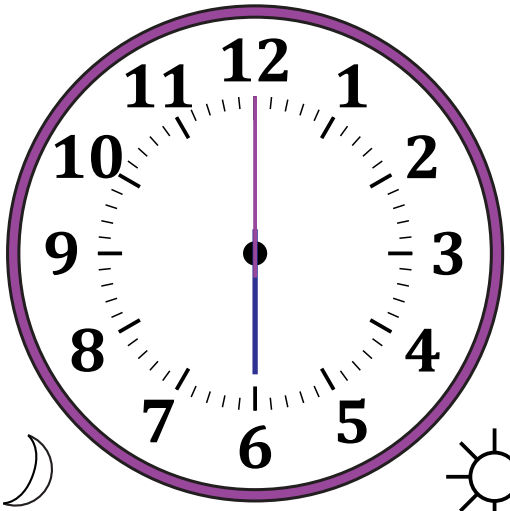

Medianoche Mediodía

6:00 AM

4.

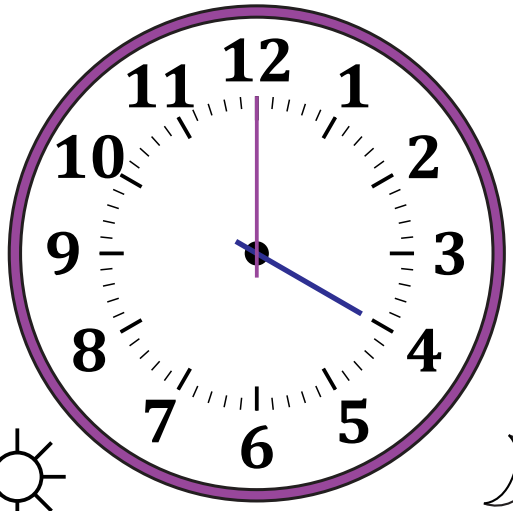

Mediodía Medianoche

4:00 PM