Dibujar la Hora en Relojes Analógicos (C)

Nombre: _____ Fecha: _____

Dibuje cada hora en el reloj que tiene encima.

1. 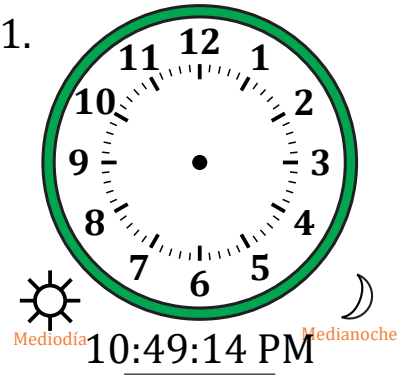

10:49:14 PM

2. 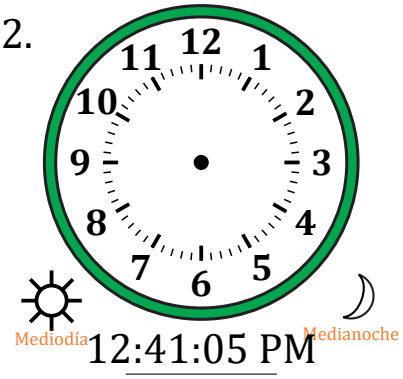

12:41:05 PM

3. 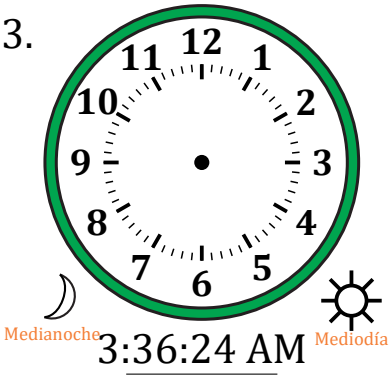

3:36:24 AM

4. 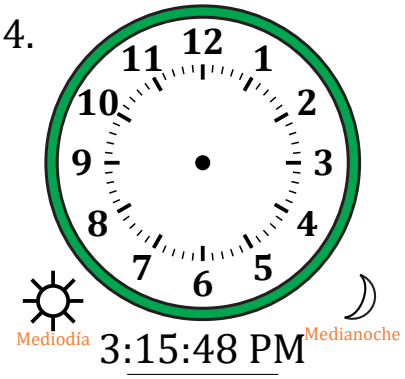

3:15:48 PM

5. 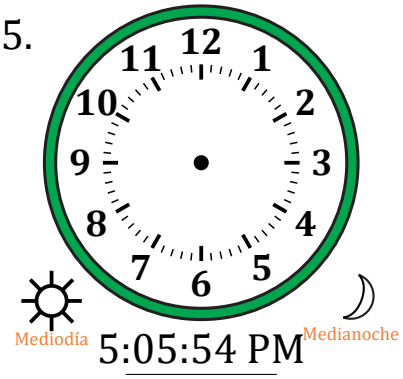

5:05:54 PM

6. 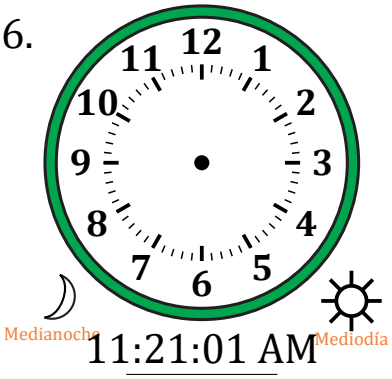

11:21:01 AM

7. 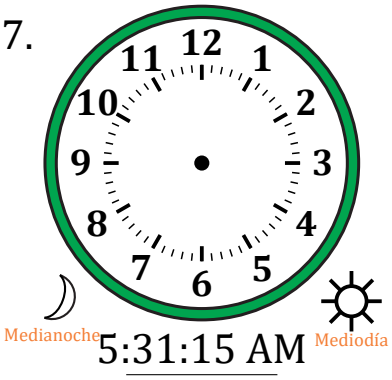

5:31:15 AM

8. 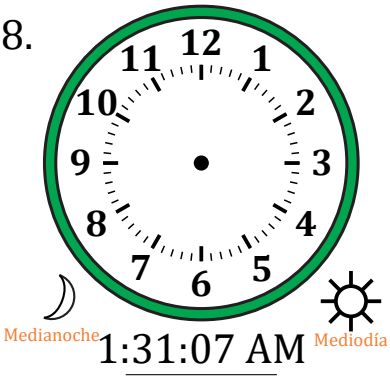

1:31:07 AM

9. 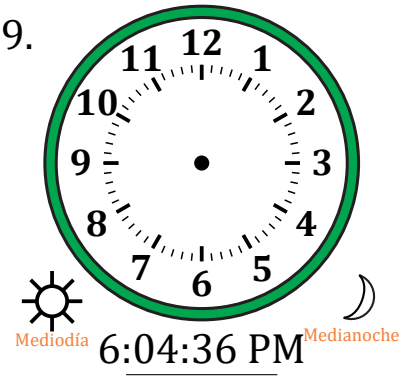

6:04:36 PM

10. 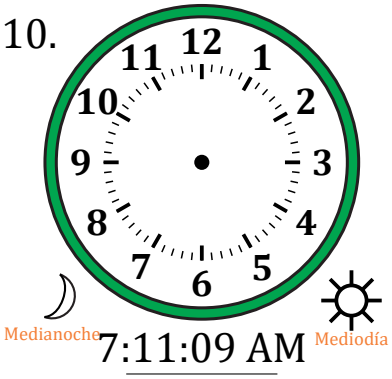

7:11:09 AM

11. 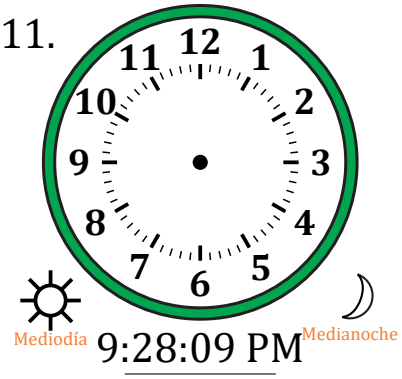

9:28:09 PM

12. 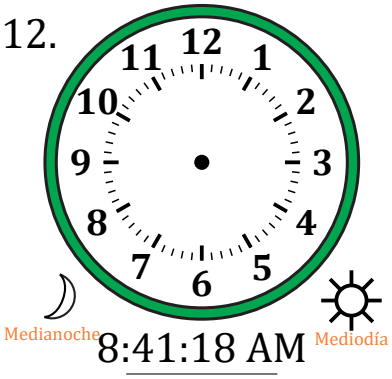

8:41:18 AM

Dibujar la Hora en Relojes Analógicos (C) Respuestas

Nombre: _____ Fecha: _____

Dibuje cada hora en el reloj que tiene encima.

1.
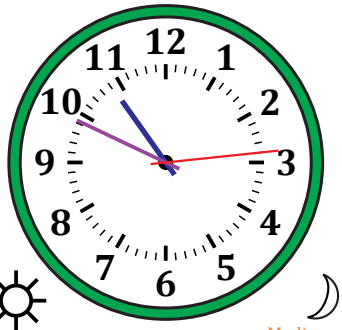

10:49:14 PM

2.
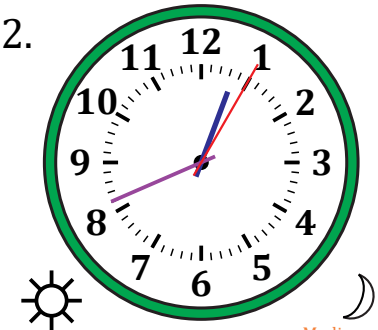

12:41:05 PM

3.
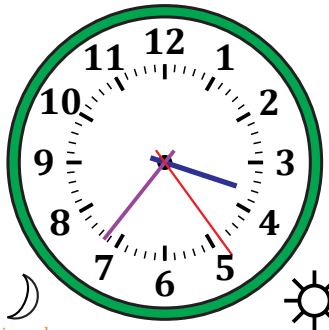

3:36:24 AM

4.
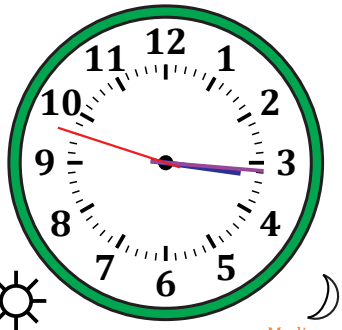

3:15:48 PM

5.
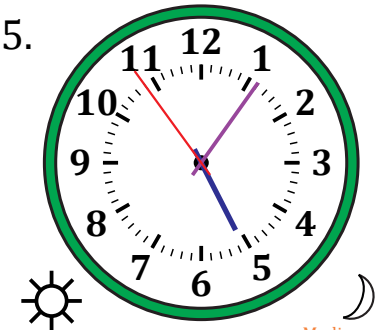

5:05:54 PM

6.
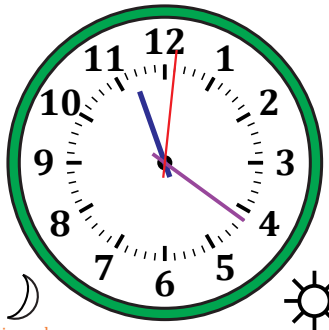

11:21:01 AM

7.
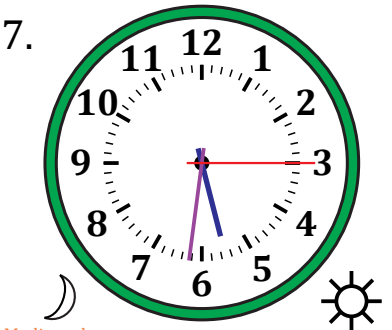

5:31:15 AM

8.
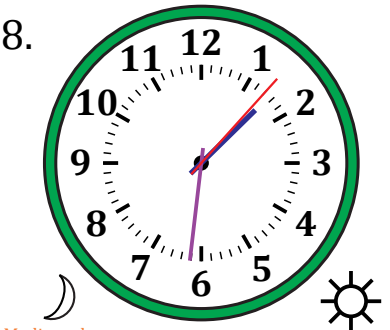

1:31:07 AM

9.
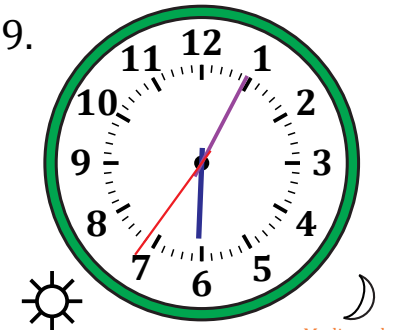

6:04:36 PM

10.
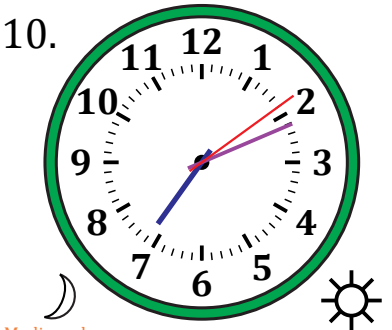

7:11:09 AM

11.
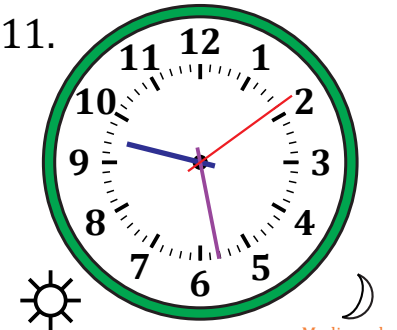

9:28:09 PM

12.
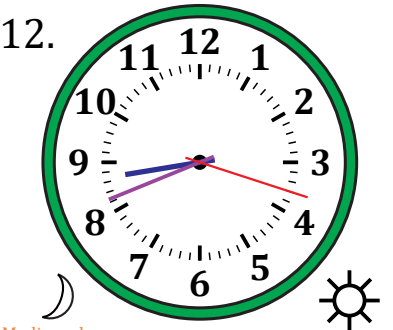

8:41:18 AM