Dibujar la Hora en Relojes Analógicos (C)

Nombre: _____ Fecha: _____

Dibuje cada hora en el reloj que tiene encima.

1. 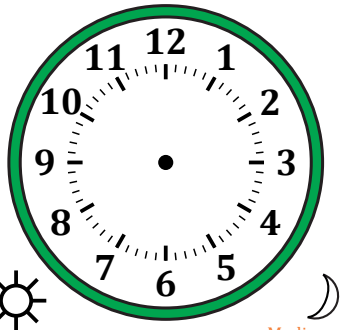

5:32:20 PM

2. 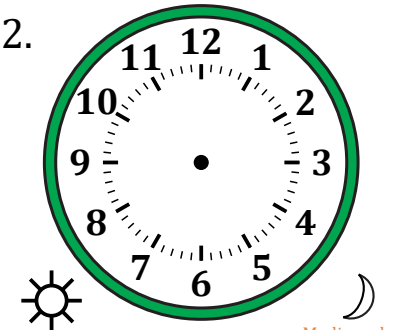

1:09:45 PM

3. 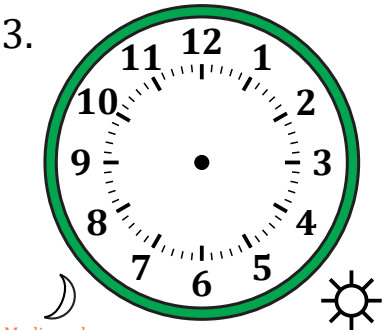

5:00:40 AM

4. 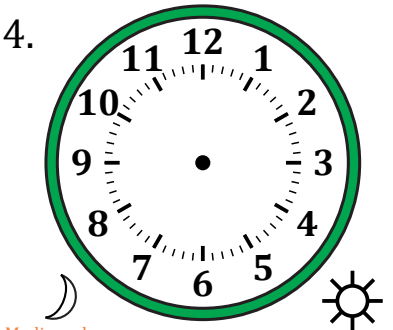

12:08:35 AM

5. 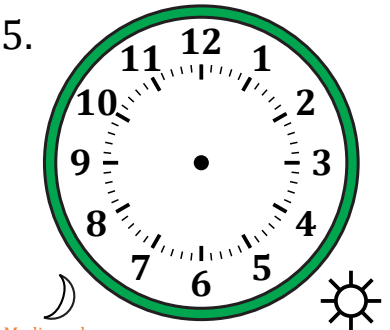

7:12:00 AM

6. 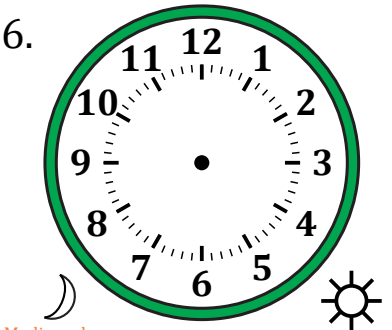

8:56:50 AM

7. 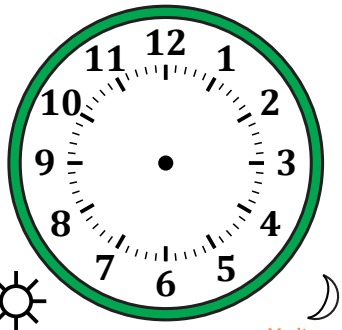

10:35:55 PM

8. 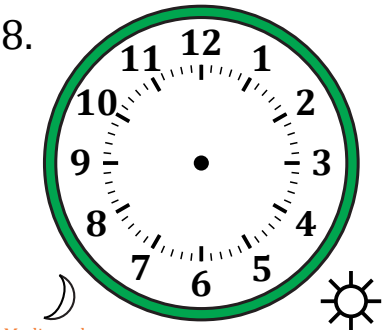

2:21:10 AM

9. 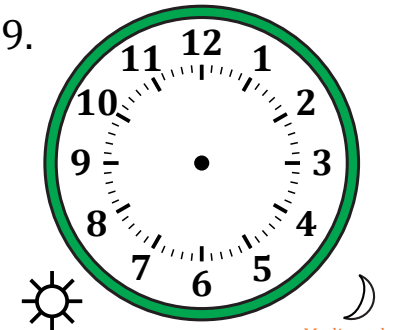

6:43:25 PM

10. 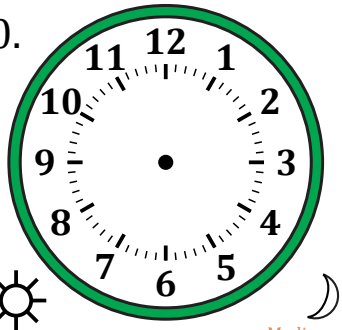

3:26:15 PM

11. 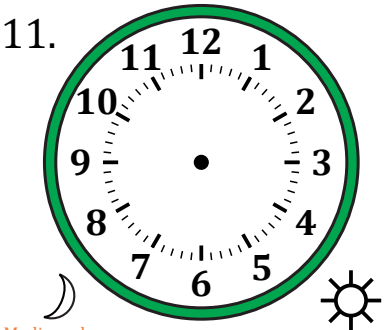

11:07:30 AM

12. 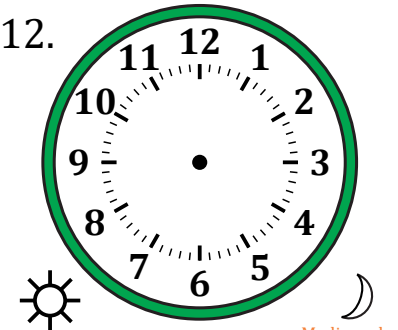

9:20:05 PM

Dibujar la Hora en Relojes Analógicos (C) Respuestas

Nombre: _____ Fecha: _____

Dibuje cada hora en el reloj que tiene encima.

1.
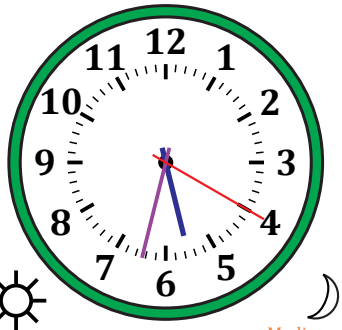

5:32:20 PM

2.
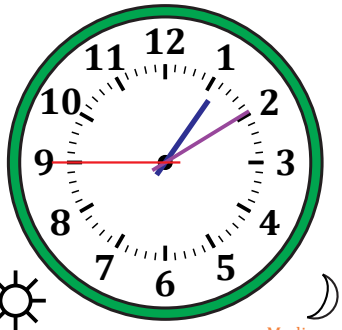

1:09:45 PM

3.
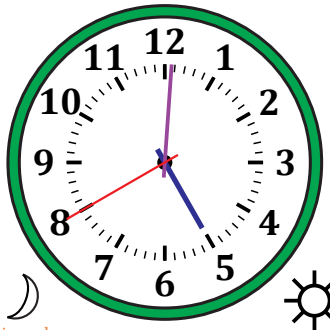

5:00:40 AM

4.
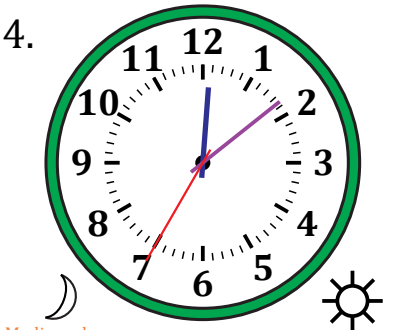

12:08:35 AM

5.
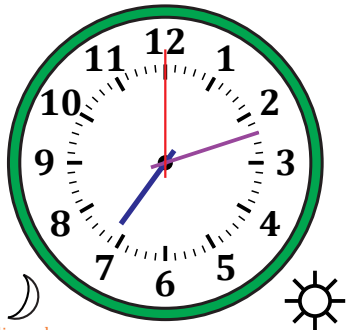

7:12:00 AM

6.
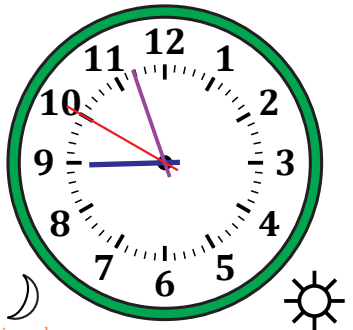

8:56:50 AM

7.
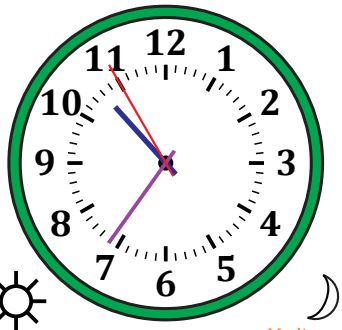

10:35:55 PM

8.
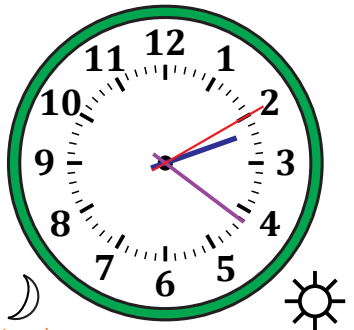

2:21:10 AM

9.
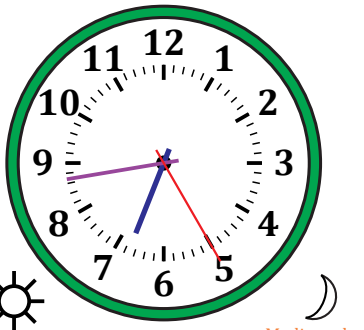

6:43:25 PM

10.
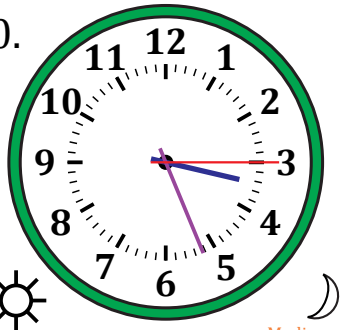

3:26:15 PM

11.
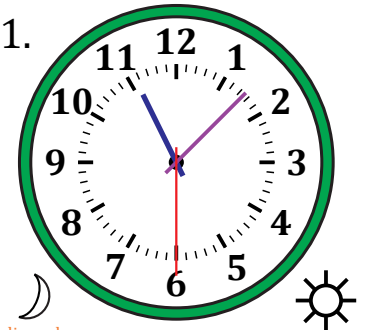

11:07:30 AM

12.
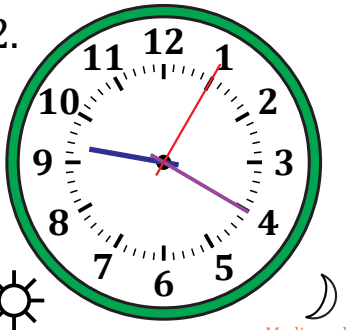

9:20:05 PM