Dibujar la Hora en Relojes Analógicos (G)

Nombre: _____ Fecha: _____

Dibuje cada hora en el reloj que tiene encima.

1. 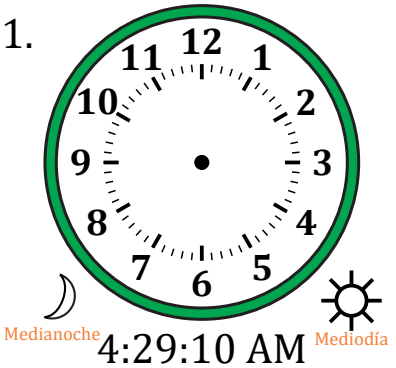

4:29:10 AM

2. 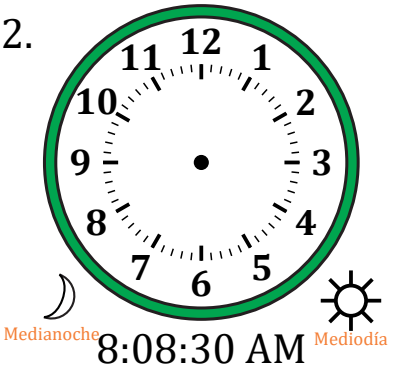

8:08:30 AM

3. 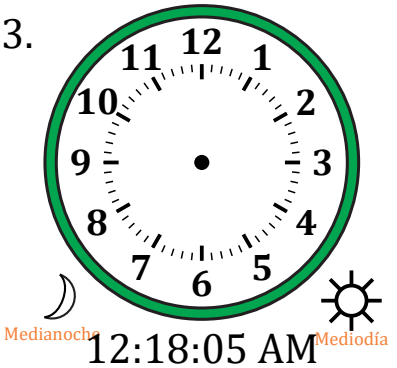

12:18:05 AM

4. 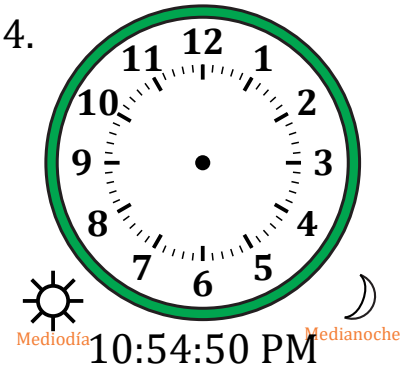

10:54:50 PM

5. 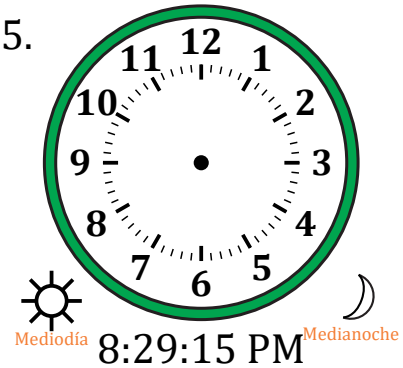

8:29:15 PM

6. 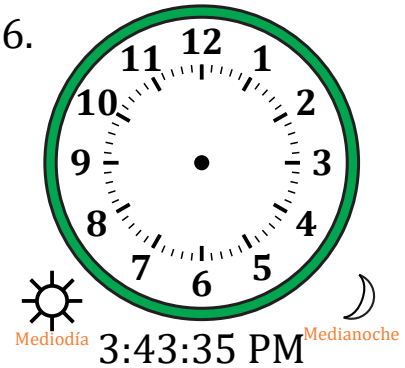

3:43:35 PM

7. 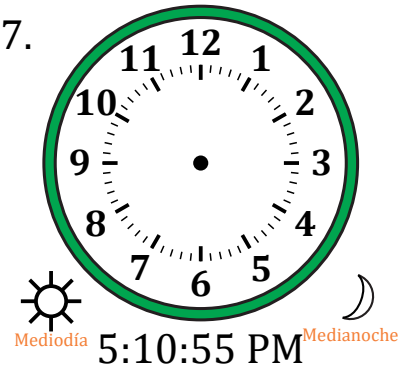

5:10:55 PM

8. 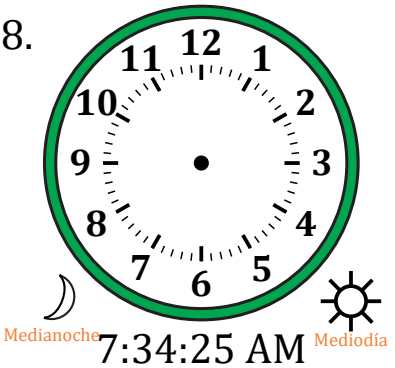

7:34:25 AM

9. 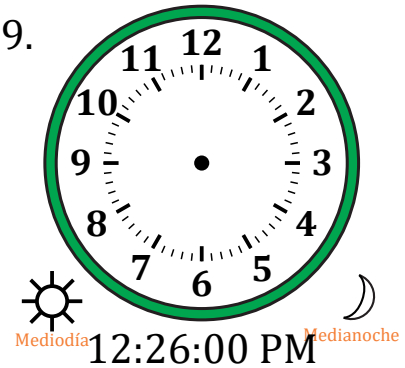

12:26:00 PM

10. 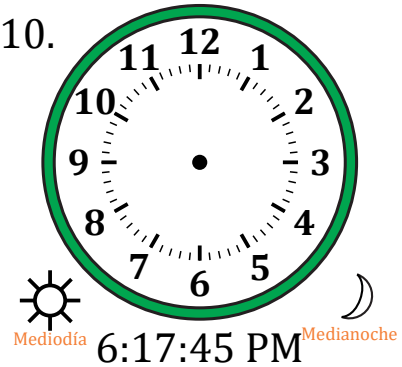

6:17:45 PM

11. 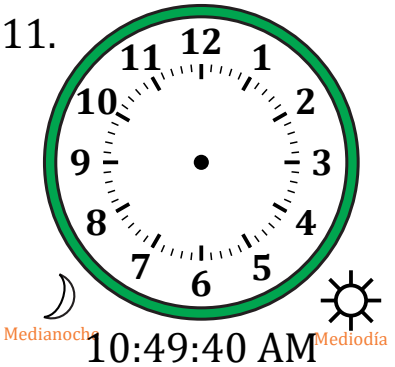

10:49:40 AM

12. 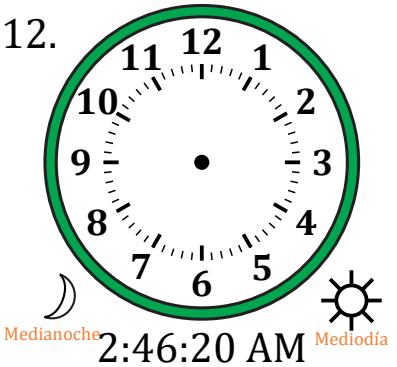

2:46:20 AM

Dibujar la Hora en Relojes Analógicos (G) Respuestas

Nombre: _____ Fecha: _____

Dibuje cada hora en el reloj que tiene encima.

1.
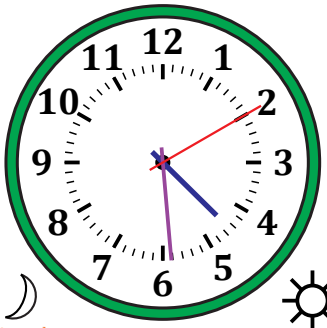

4:29:10 AM

2.
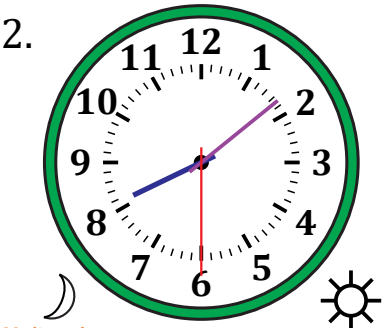

8:08:30 AM

3.
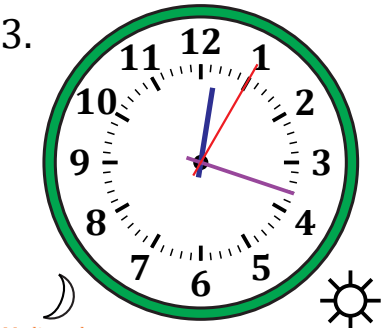

12:18:05 AM

4.
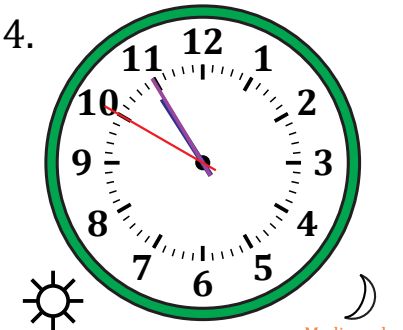

10:54:50 PM

5.
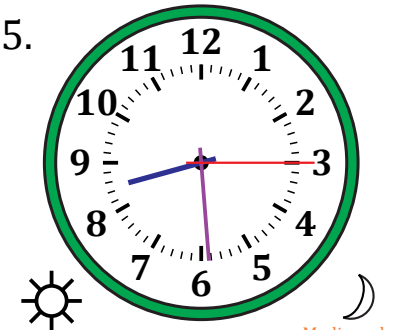

8:29:15 PM

6.
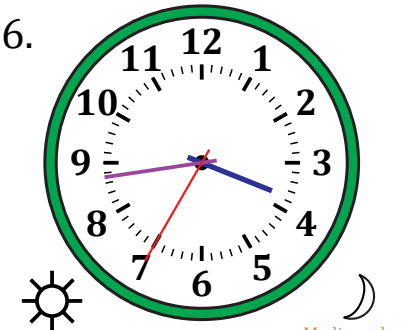

3:43:35 PM

7.
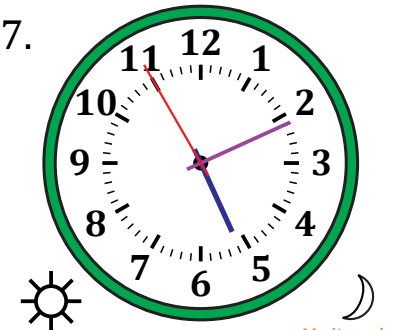

5:10:55 PM

8.
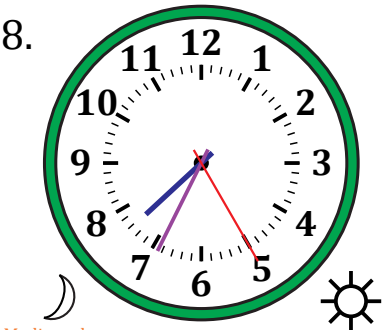

7:34:25 AM

9.
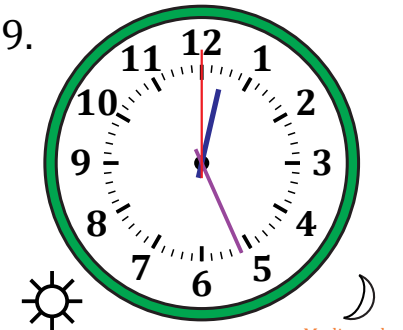

12:26:00 PM

10.
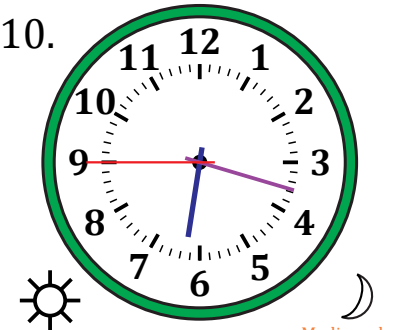

6:17:45 PM

11.
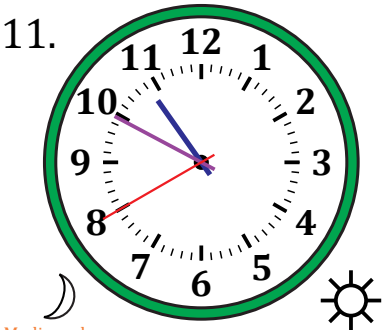

10:49:40 AM

12.
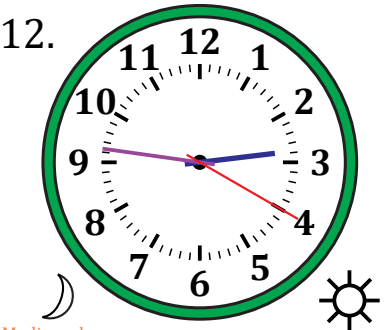

2:46:20 AM