Dibujar la Hora en Relojes Analógicos (I)

Nombre: _____ Fecha: _____

Dibuje cada hora en el reloj que tiene encima.

1. 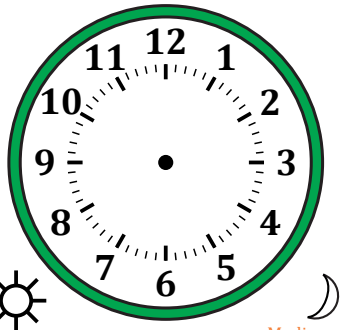

4:45:35 PM

2. 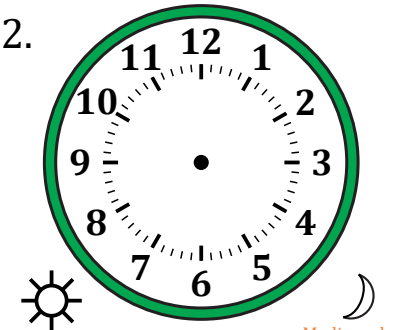

12:40:25 PM

3. 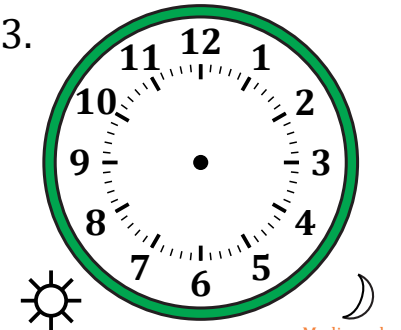

11:40:50 PM

4. 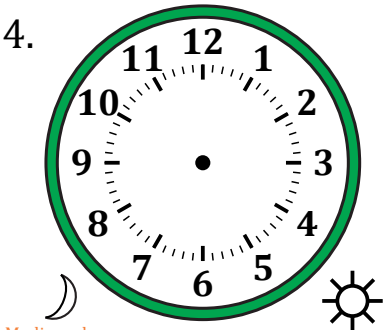

5:53:40 AM

5. 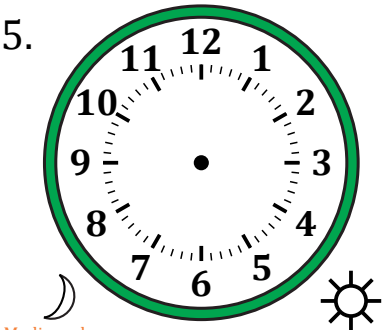

6:52:15 AM

6. 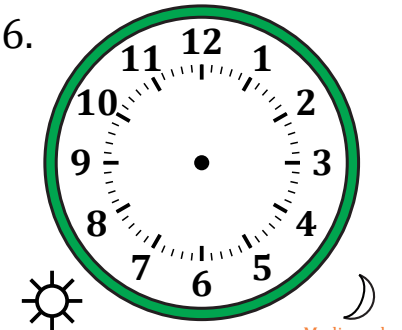

7:09:55 PM

7. 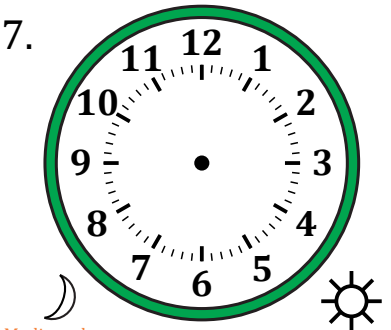

9:24:00 AM

8. 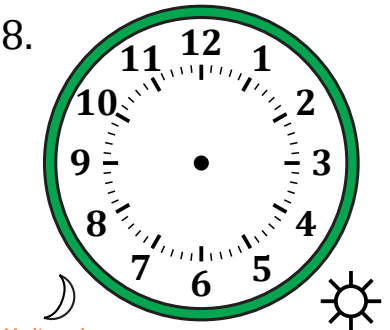

10:49:20 AM

9. 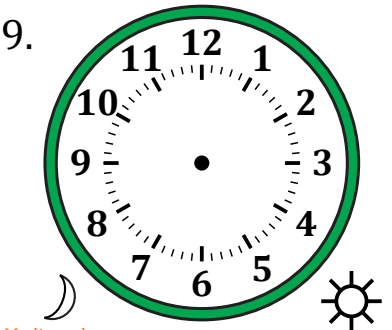

12:36:45 AM

10. 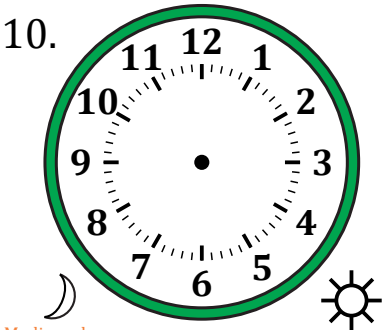

3:21:05 AM

11. 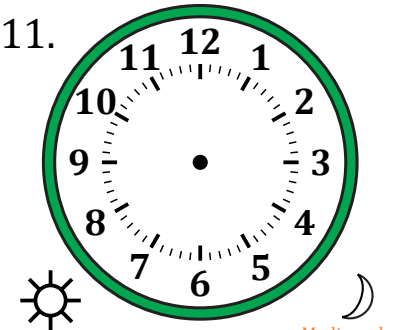

3:50:10 PM

12. 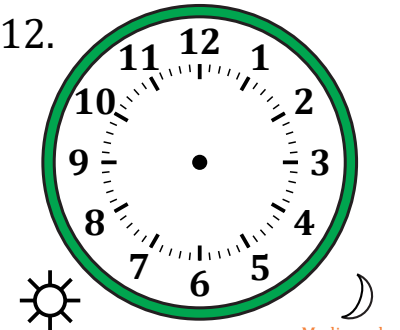

9:24:30 PM

Dibujar la Hora en Relojes Analógicos (I) Respuestas

Nombre: _____ Fecha: _____

Dibuje cada hora en el reloj que tiene encima.

1.
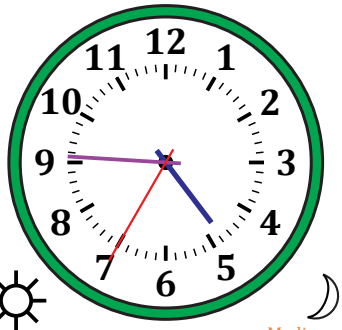

4:45:35 PM

2.
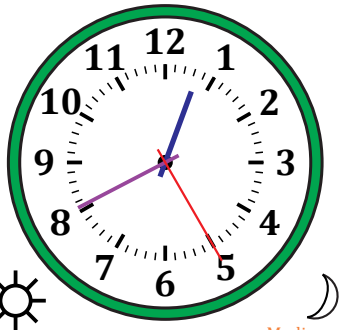

12:40:25 PM

3.
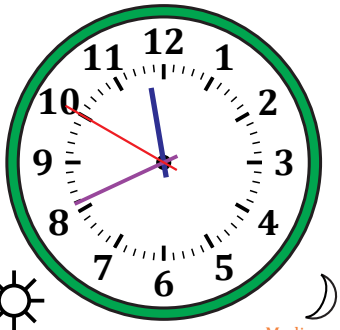

11:40:50 PM

4.
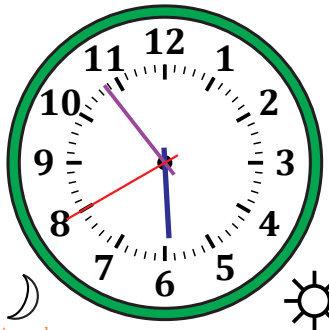

5:53:40 AM

5.
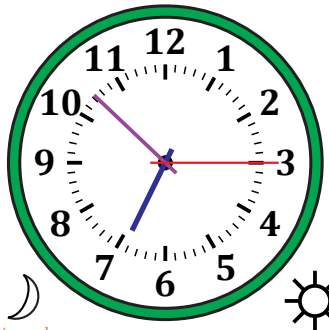

6:52:15 AM

6.
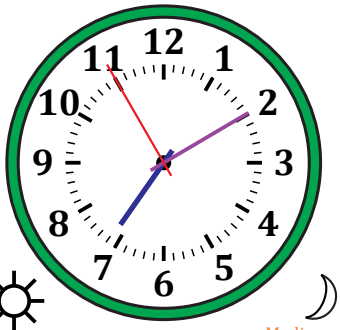

7:09:55 PM

7.
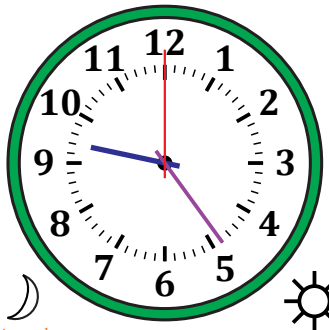

9:24:00 AM

8.
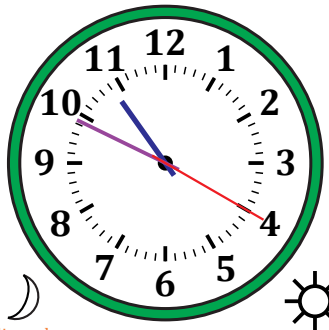

10:49:20 AM

9.
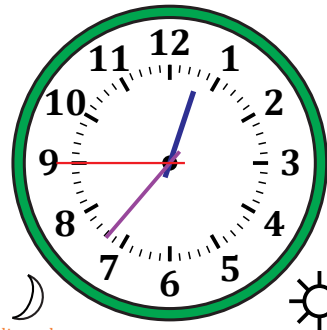

12:36:45 AM

10.
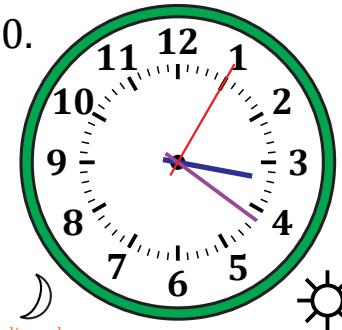

3:21:05 AM

11.
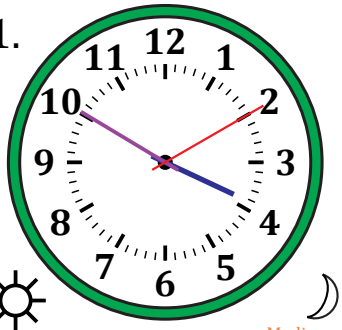

3:50:10 PM

12.
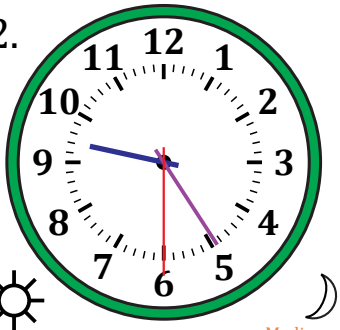

9:24:30 PM