Dibujar la Hora en Relojes Analógicos (A)

Nombre: _____ Fecha: _____

Dibuje cada hora en el reloj que tiene encima.

1. 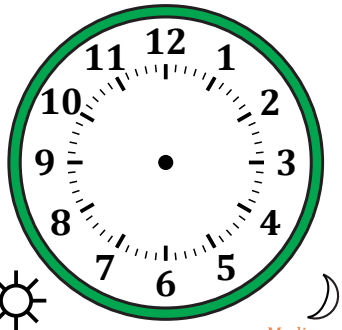

5:16:45 PM

2. 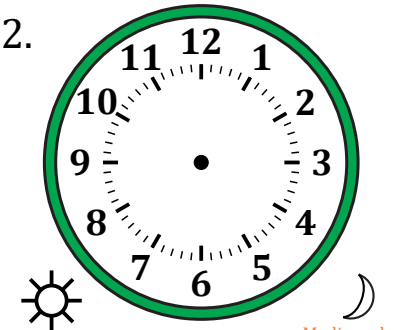

10:10:00 PM

3. 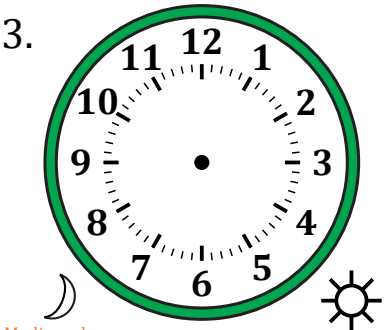

12:34:30 AM

4. 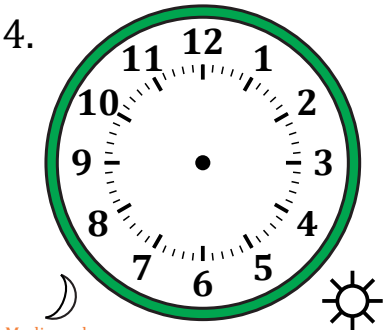

11:46:00 AM

5. 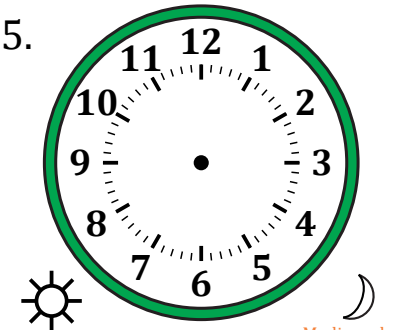

9:56:30 PM

6. 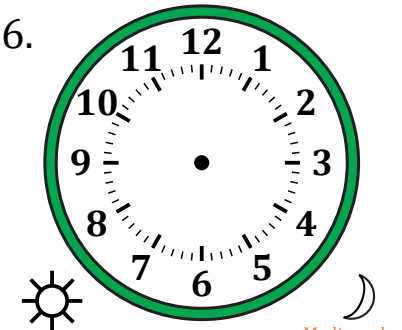

6:35:45 PM

7. 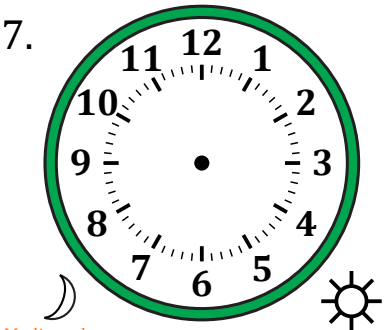

8:58:15 AM

8. 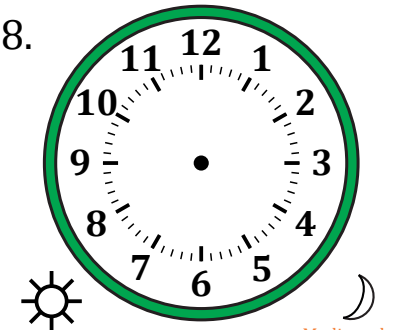

3:03:30 PM

9. 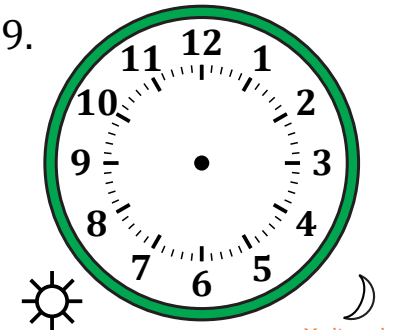

12:21:15 PM

10. 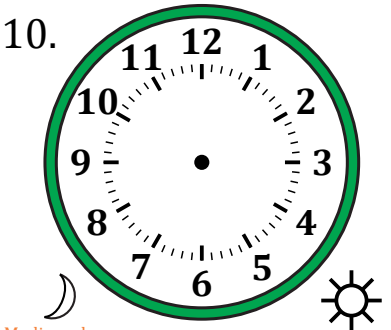

4:34:45 AM

11. 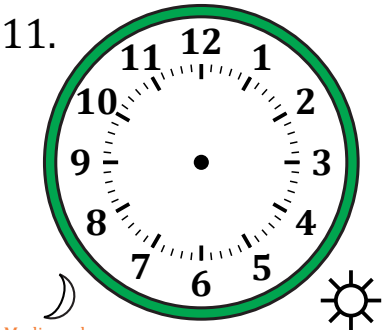

7:00:15 AM

12. 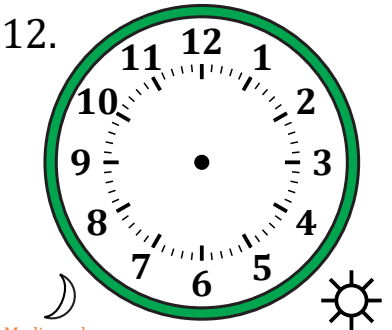

3:31:00 AM

Dibujar la Hora en Relojes Analógicos (A) Respuestas

Nombre: _____ Fecha: _____

Dibuje cada hora en el reloj que tiene encima.

1. 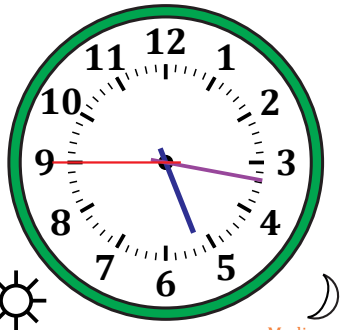

5:16:45 PM

2. 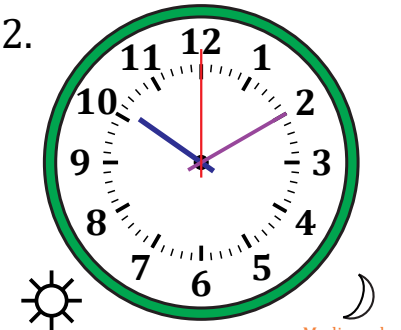

10:10:00 PM

3. 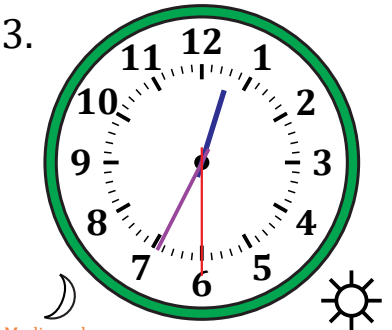

12:34:30 AM

4. 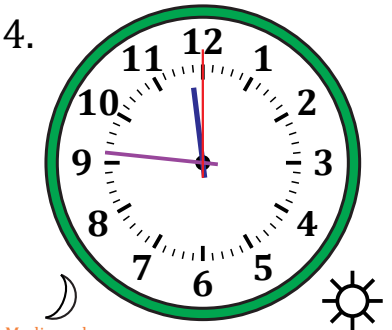

11:46:00 AM

5. 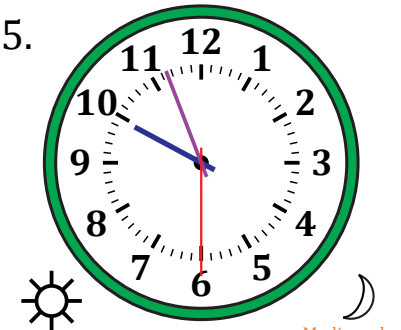

9:56:30 PM

6. 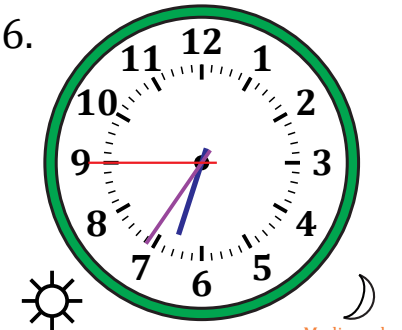

6:35:45 PM

7. 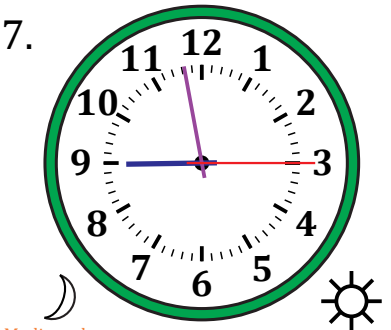

8:58:15 AM

8. 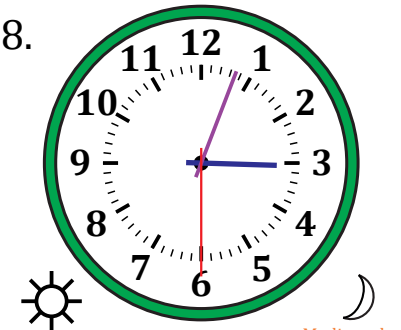

3:03:30 PM

9. 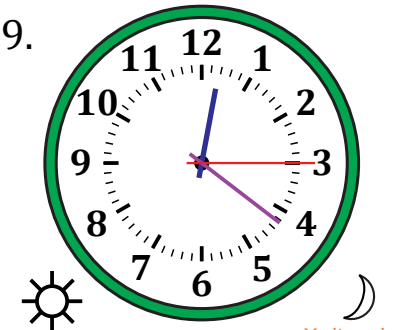

12:21:15 PM

10. 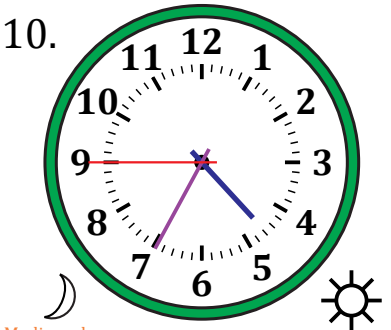

4:34:45 AM

11. 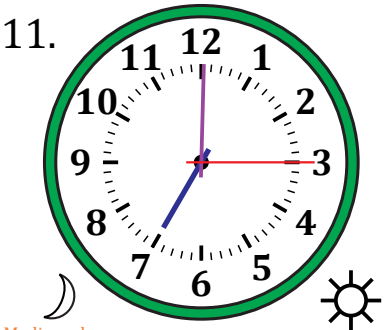

7:00:15 AM

12. 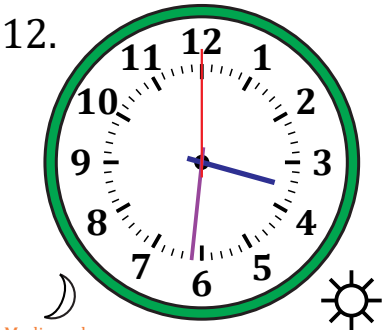

3:31:00 AM