Dibujar la Hora en Relojes Analógicos (G)

Nombre: _____ Fecha: _____

Dibuje cada hora en el reloj que tiene encima.

1. 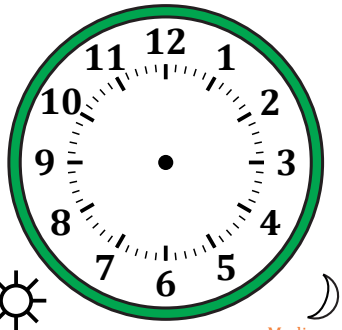

4:29:15 PM

2. 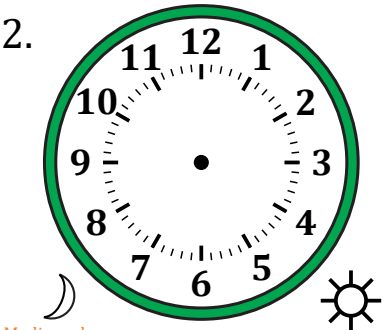

7:32:15 AM

3. 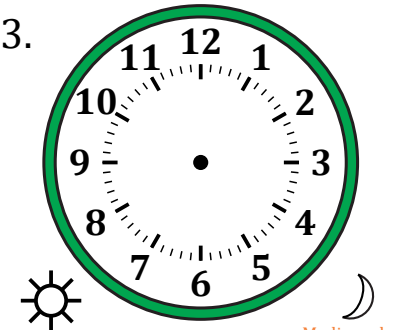

8:13:00 PM

4. 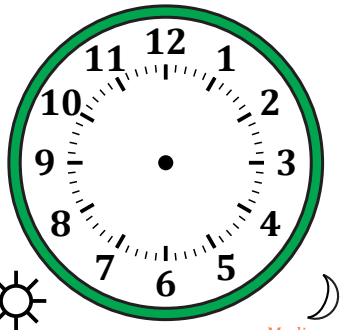

7:53:45 PM

5. 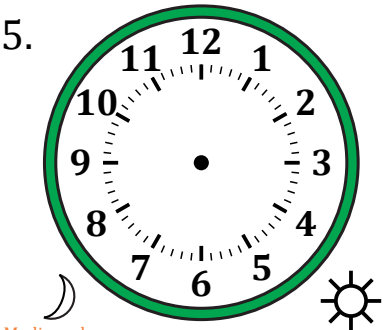

5:23:15 AM

6. 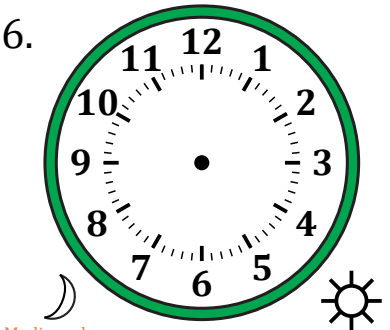

1:51:00 AM

7. 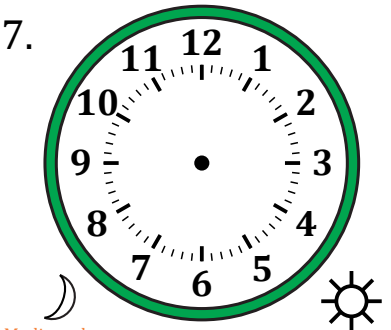

8:33:30 AM

8. 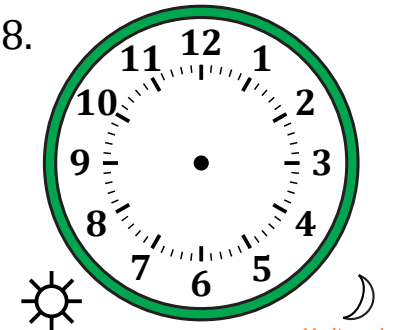

12:39:30 PM

9. 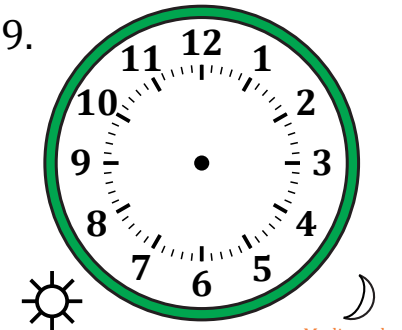

3:20:00 PM

10. 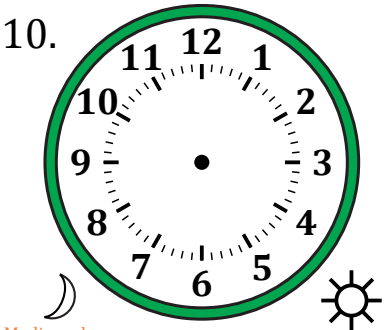

2:03:30 AM

11. 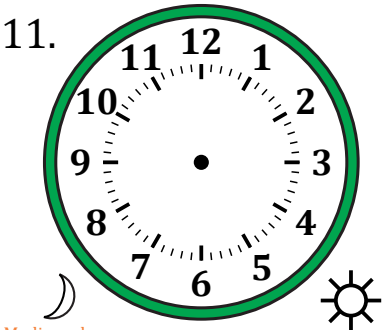

10:19:45 AM

12. 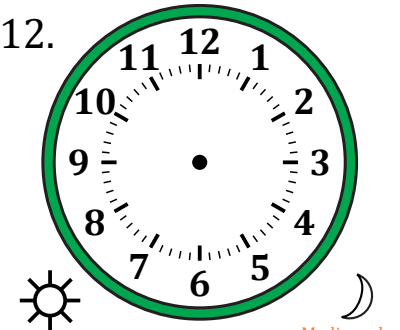

10:15:45 PM

Dibujar la Hora en Relojes Analógicos (G) Respuestas

Nombre: _____ Fecha: _____

Dibuje cada hora en el reloj que tiene encima.

1.
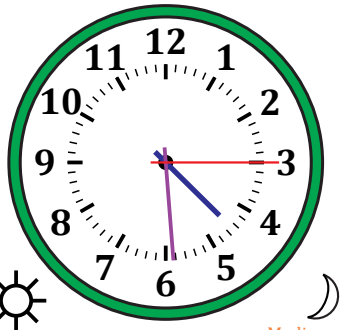

4:29:15 PM

2.
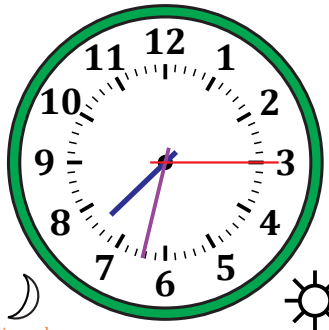

7:32:15 AM

3.
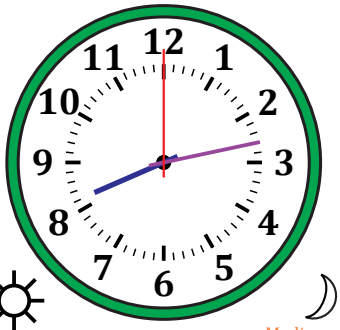

8:13:00 PM

4.
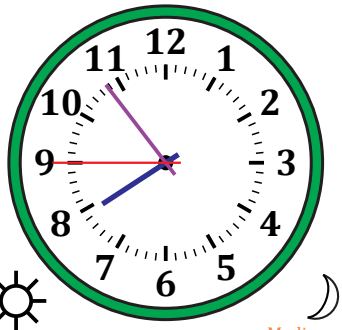

7:53:45 PM

5.
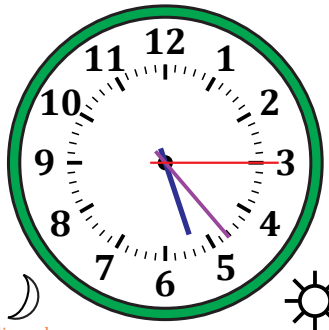

5:23:15 AM

6.
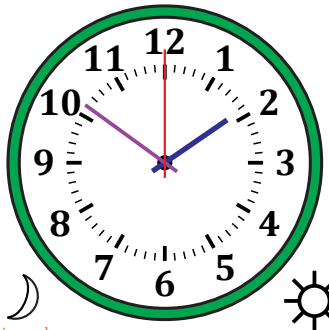

1:51:00 AM

7.
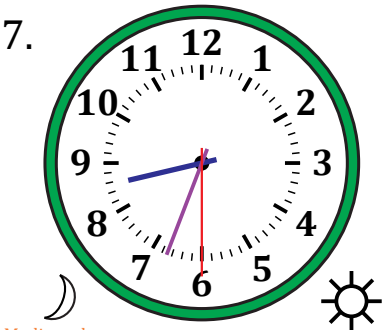

8:33:30 AM

8.
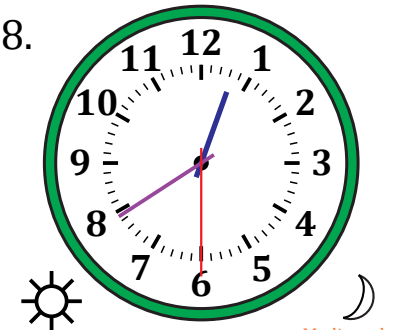

12:39:30 PM

9.
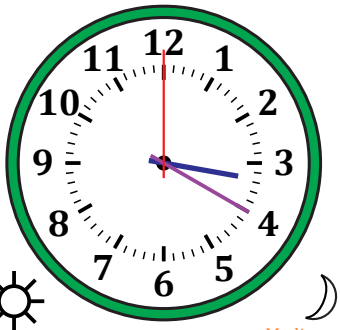

3:20:00 PM

10.
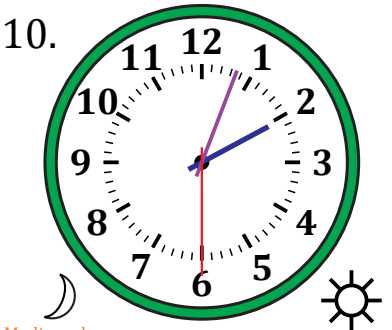

2:03:30 AM

11.
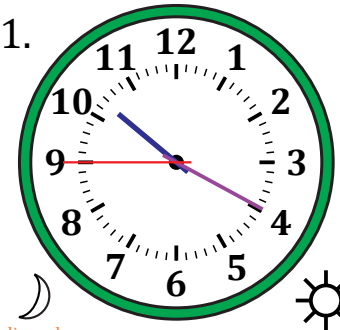

10:19:45 AM

12.
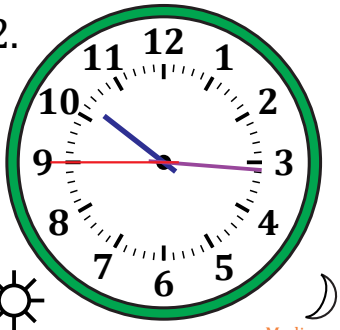

10:15:45 PM