# Dibujar la Hora en Relojes Analógicos (I)

Nombre: _____ Fecha: _____

Dibuje cada hora en el reloj que tiene encima.

1. 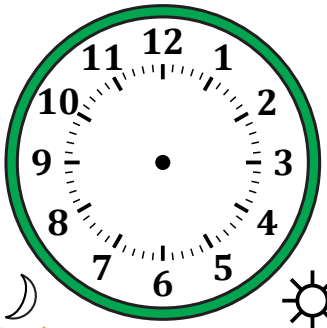

6:53:15 AM

2. 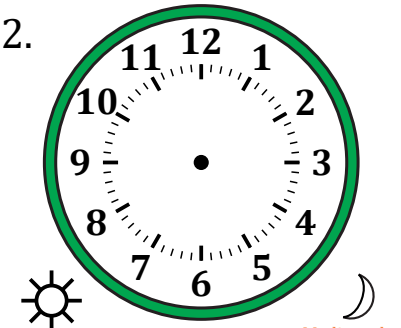

7:55:30 PM

3. 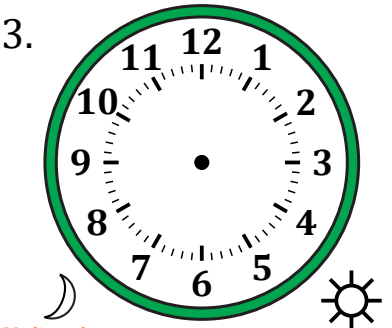

10:16:00 AM

4. 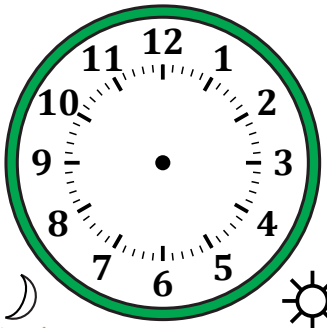

2:08:45 AM

5. 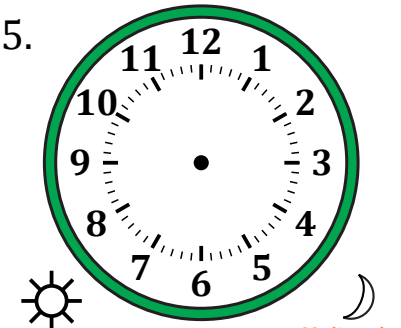

3:41:30 PM

6. 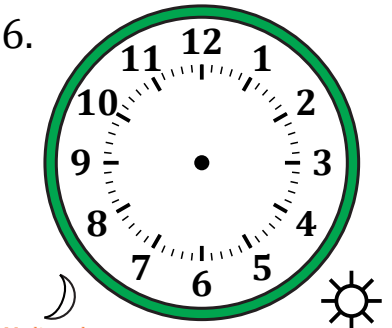

1:45:30 AM

7. 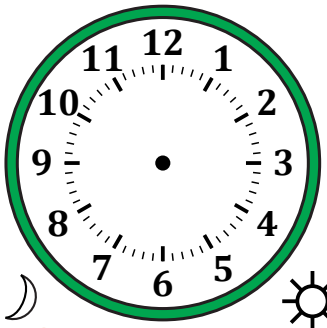

5:26:00 AM

8. 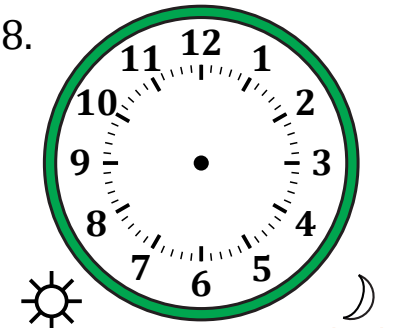

9:15:45 PM

9. 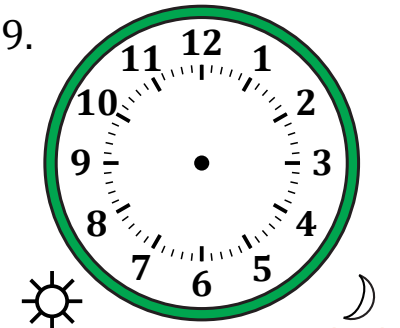

10:32:00 PM

10. 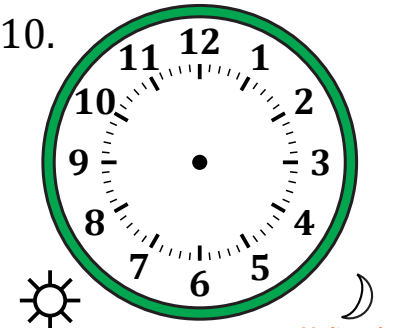

5:51:45 PM

11. 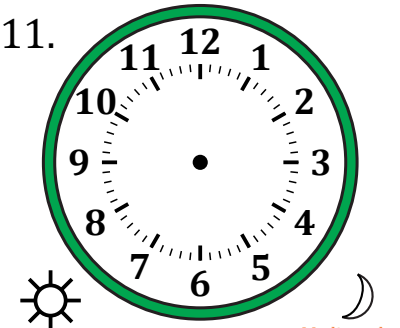

12:12:15 PM

12. 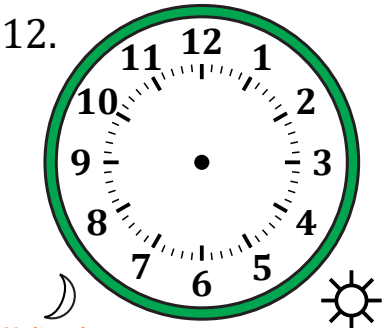

8:07:15 AM

# Dibujar la Hora en Relojes Analógicos (I) Respuestas

Nombre: _____ Fecha: _____

Dibuje cada hora en el reloj que tiene encima.

1.
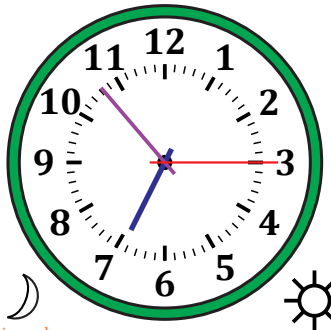

6:53:15 AM

2.
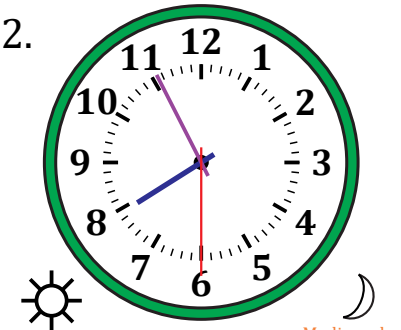

7:55:30 PM

3.
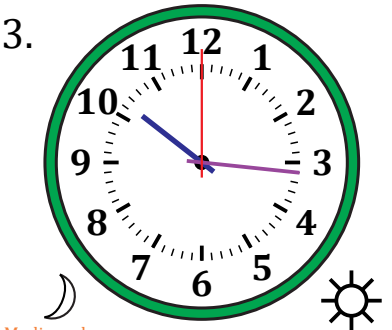

10:16:00 AM

4.
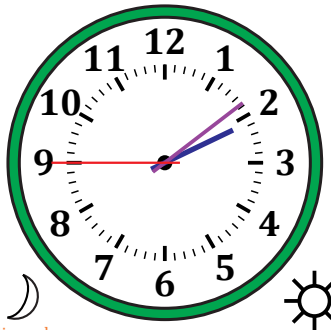

2:08:45 AM

5.
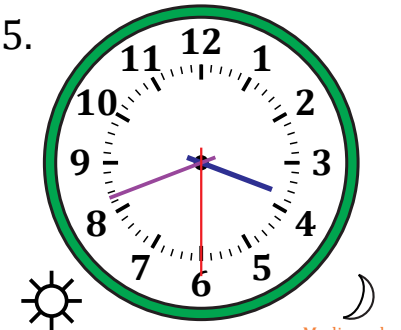

3:41:30 PM

6.
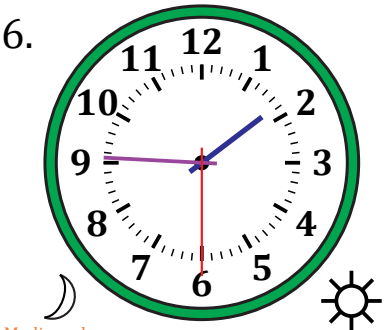

1:45:30 AM

7.
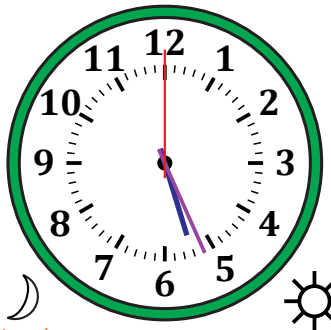

5:26:00 AM

8.
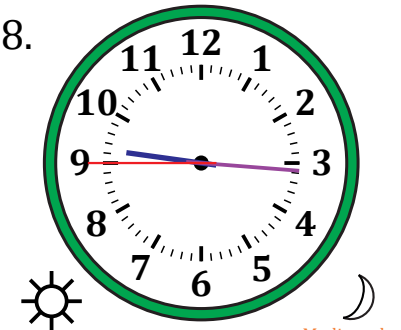

9:15:45 PM

9.
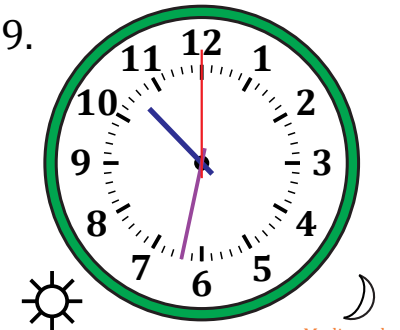

10:32:00 PM

10.
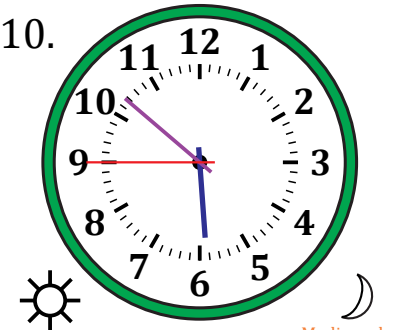

5:51:45 PM

11.
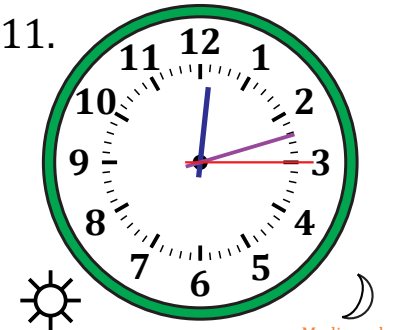

12:12:15 PM

12.
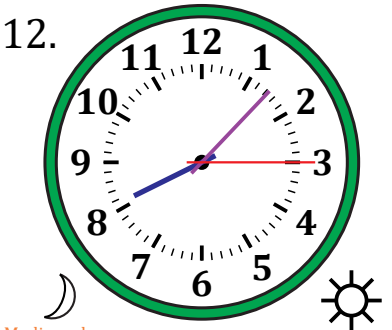

8:07:15 AM