Dibujar la Hora en Relojes Analógicos (A)

Nombre: _____ Fecha: _____

Dibuje cada hora en el reloj que tiene encima.

1. 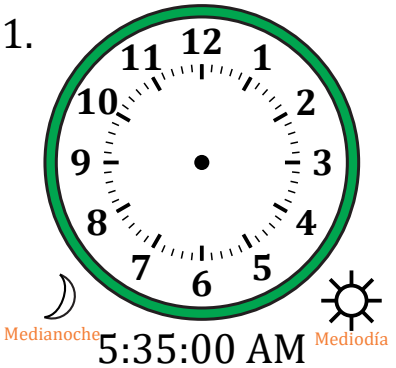

5:35:00 AM

2. 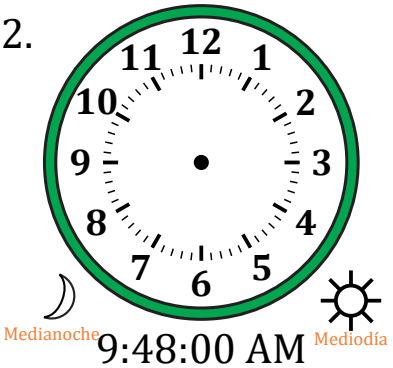

9:48:00 AM

3. 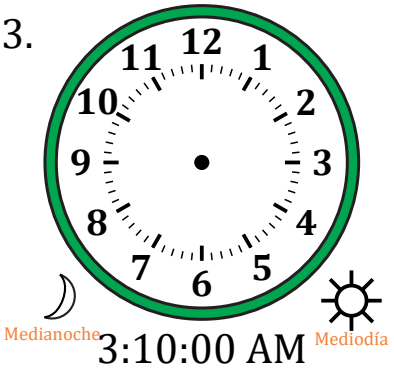

3:10:00 AM

4. 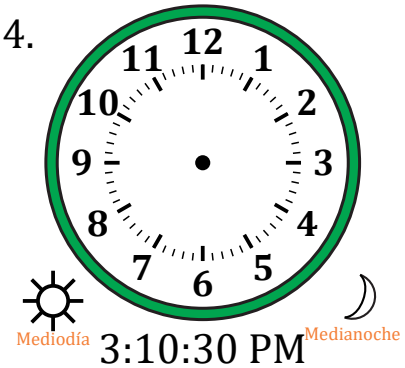

3:10:30 PM

5. 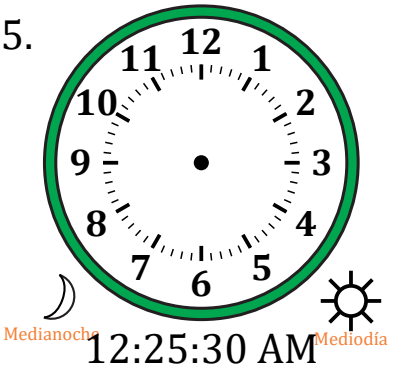

12:25:30 AM

6. 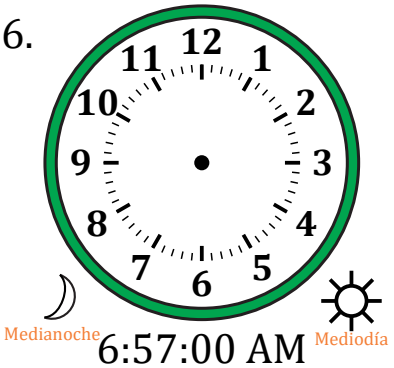

6:57:00 AM

7. 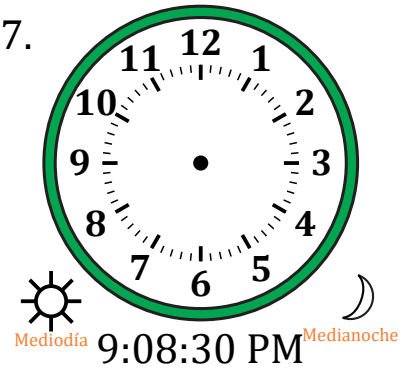

9:08:30 PM

8. 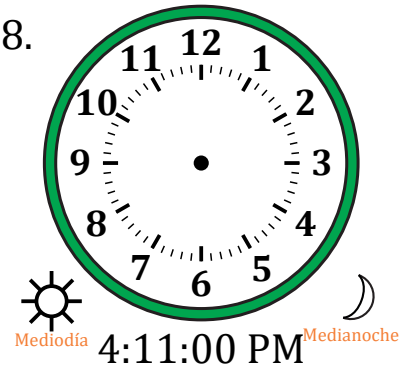

4:11:00 PM

9. 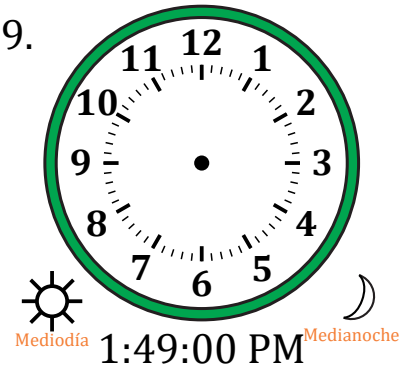

1:49:00 PM

10. 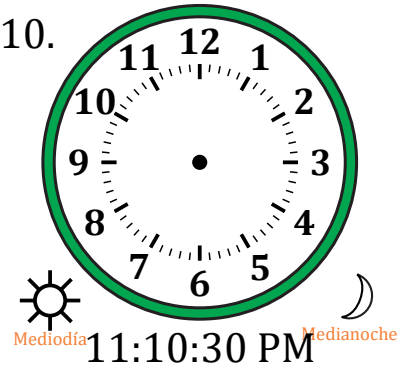

11:10:30 PM

11. 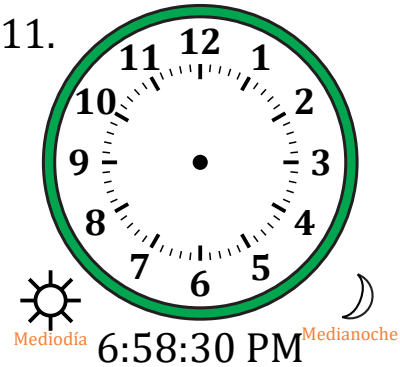

6:58:30 PM

12. 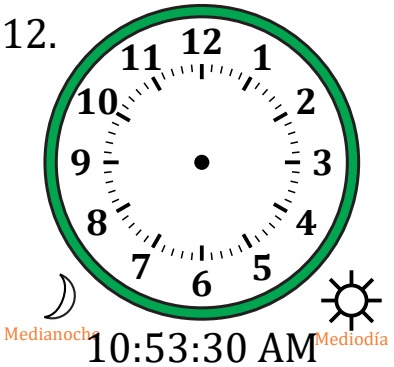

10:53:30 AM

Dibujar la Hora en Relojes Analógicos (A) Respuestas

Nombre: _____ Fecha: _____

Dibuje cada hora en el reloj que tiene encima.

1. 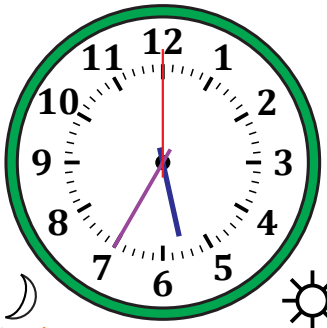

5:35:00 AM

2. 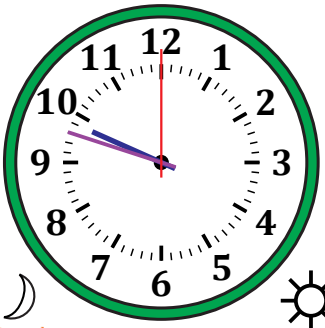

9:48:00 AM

3. 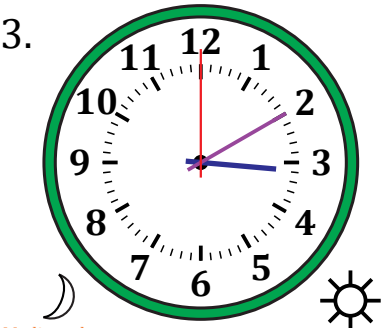

3:10:00 AM

4. 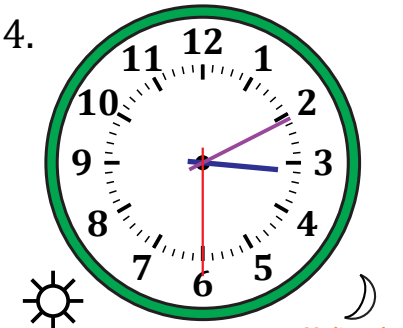

3:10:30 PM

5. 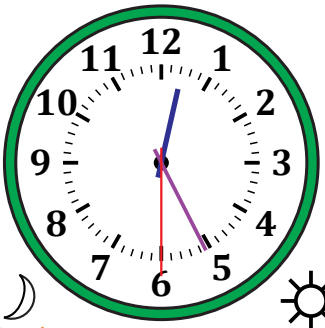

12:25:30 AM

6. 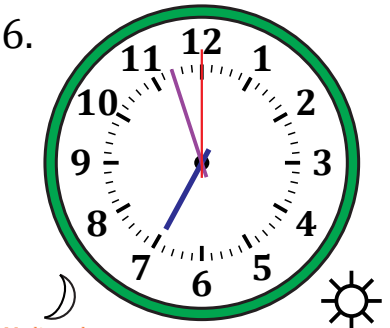

6:57:00 AM

7. 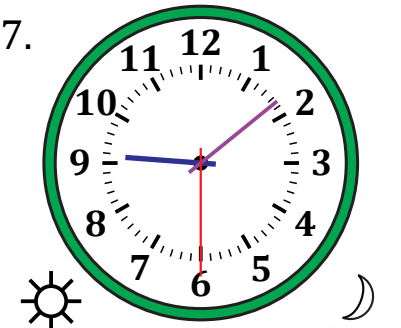

9:08:30 PM

8. 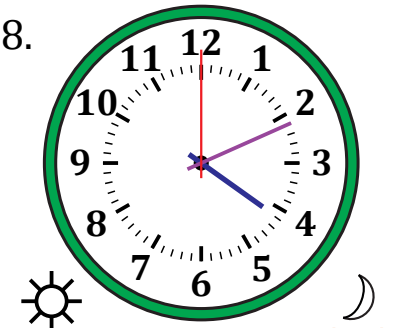

4:11:00 PM

9. 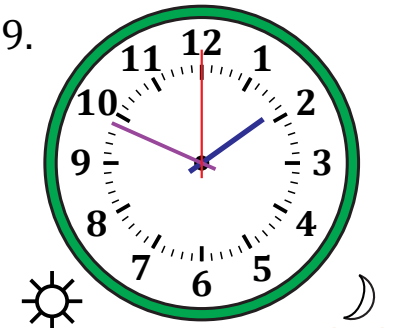

1:49:00 PM

10. 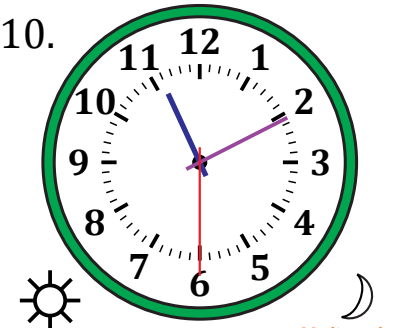

11:10:30 PM

11. 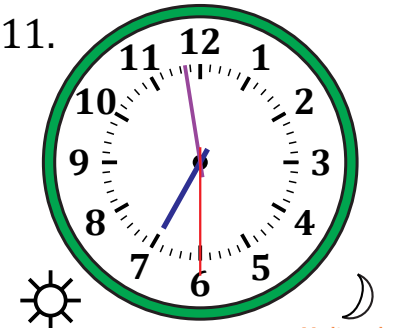

6:58:30 PM

12. 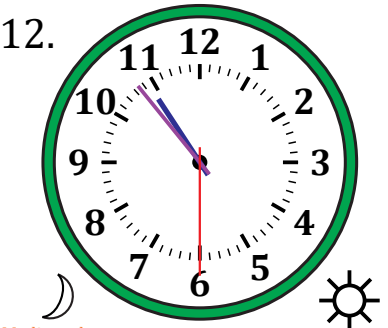

10:53:30 AM