Dibujar la Hora en Relojes Analógicos (B)

Nombre: _____ Fecha: _____

Dibuje cada hora en el reloj que tiene encima.

1. 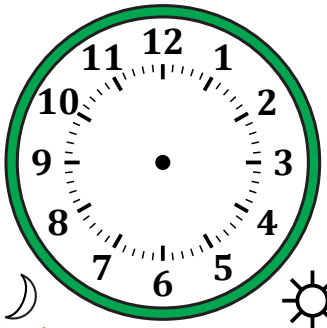

7:08:30 AM

2. 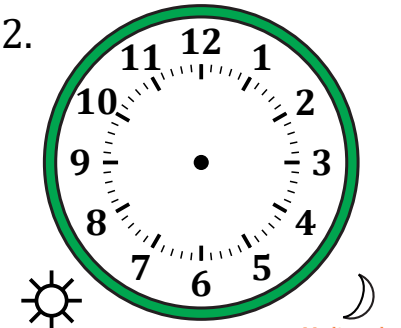

4:43:30 PM

3. 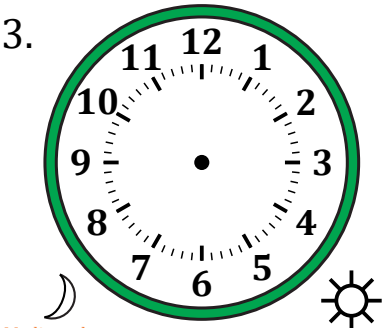

10:19:30 AM

4. 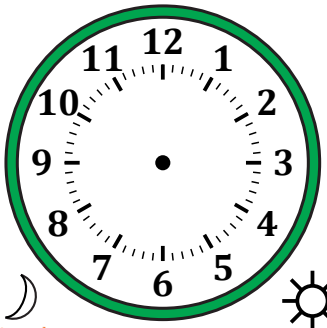

8:02:30 AM

5. 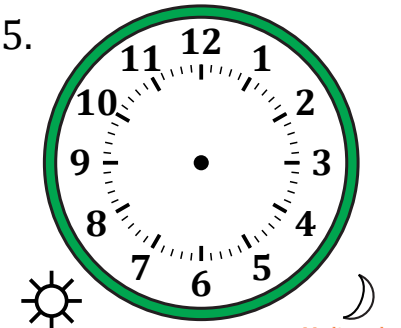

6:27:30 PM

6. 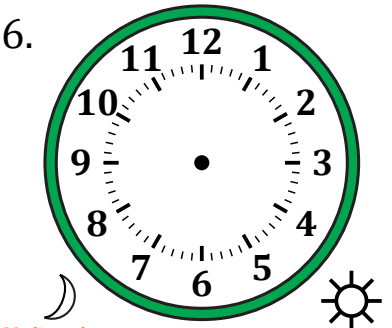

1:54:30 AM

7. 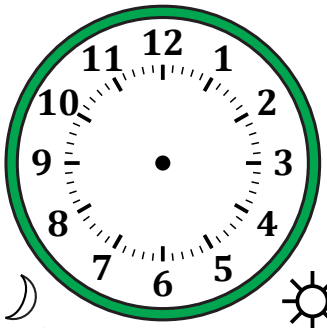

3:59:00 AM

8. 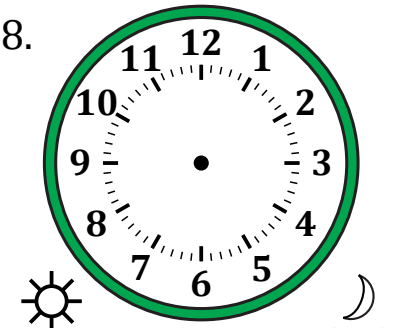

1:09:00 PM

9. 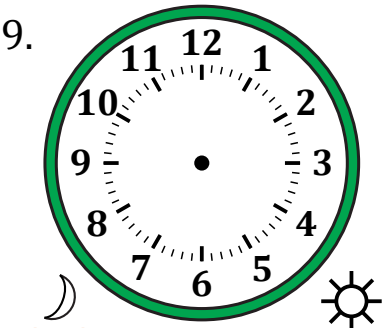

4:25:00 AM

10. 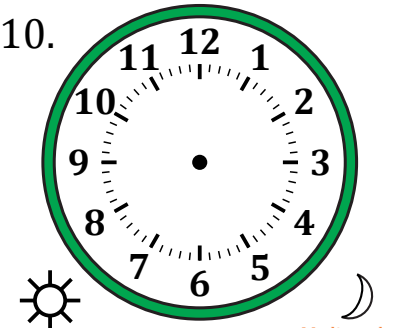

8:29:00 PM

11. 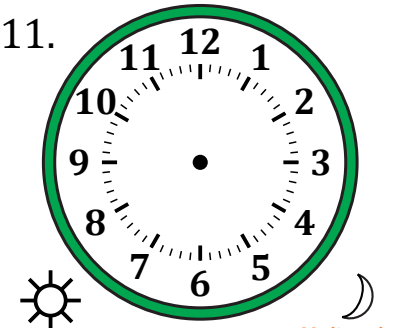

3:07:00 PM

12. 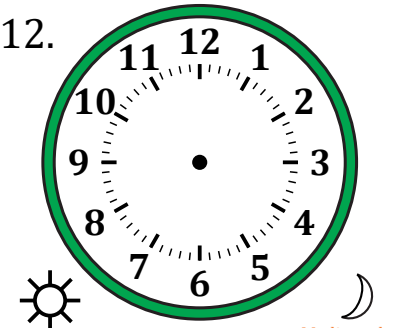

11:59:00 PM

Dibujar la Hora en Relojes Analógicos (B) Respuestas

Nombre: _____ Fecha: _____

Dibuje cada hora en el reloj que tiene encima.

1.
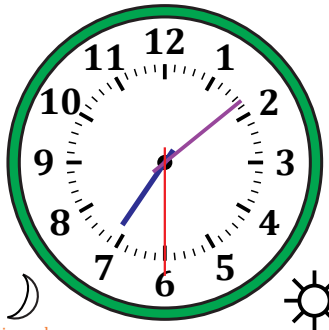

7:08:30 AM

2.
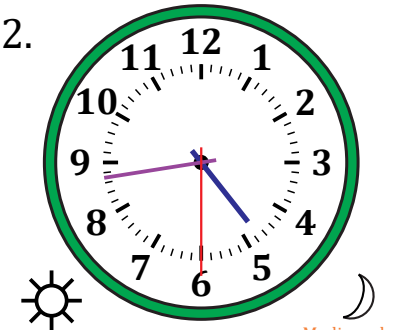

4:43:30 PM

3.
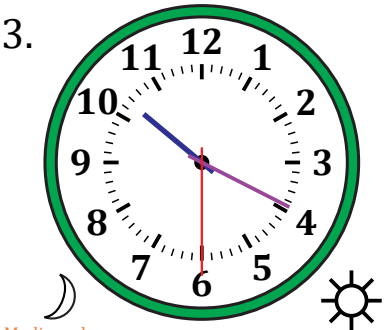

10:19:30 AM

4.
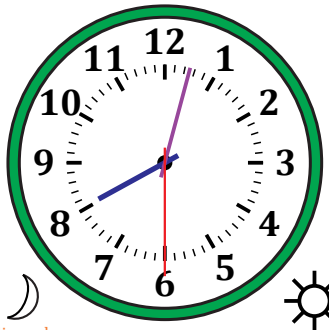

8:02:30 AM

5.
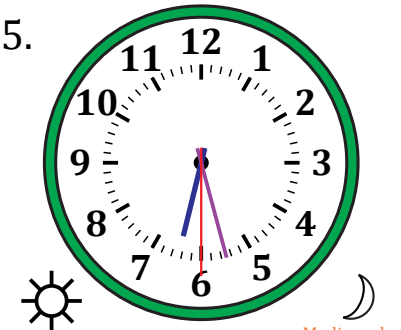

6:27:30 PM

6.
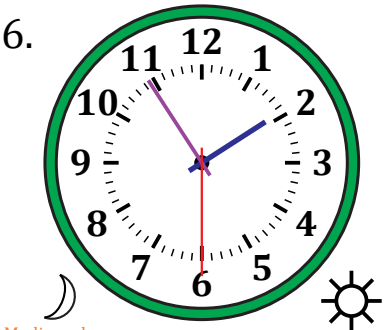

1:54:30 AM

7.
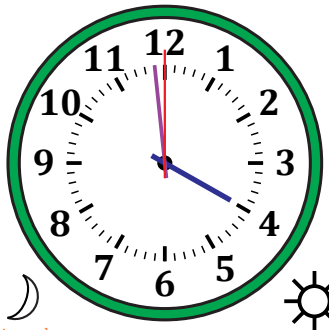

3:59:00 AM

8.
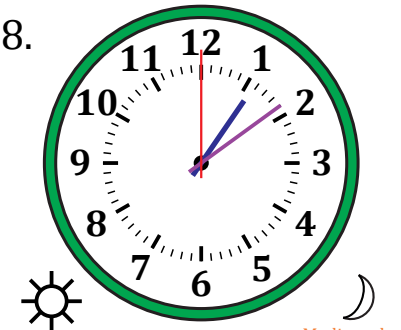

1:09:00 PM

9.
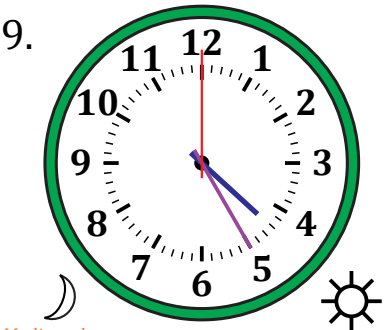

4:25:00 AM

10.
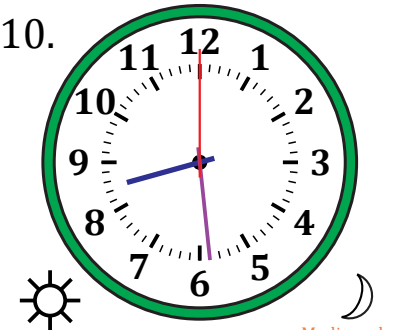

8:29:00 PM

11.
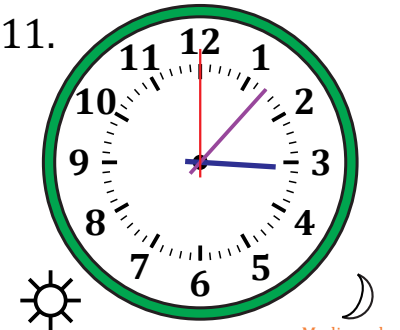

3:07:00 PM

12.
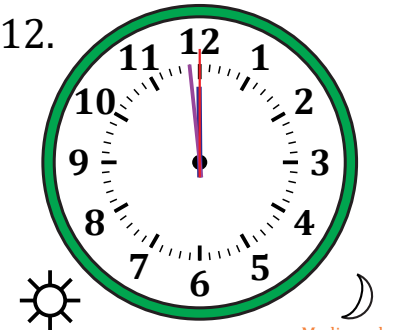

11:59:00 PM