Dibujar la Hora en Relojes Analógicos (G)

Nombre: _____ Fecha: _____

Dibuje cada hora en el reloj que tiene encima.

1. 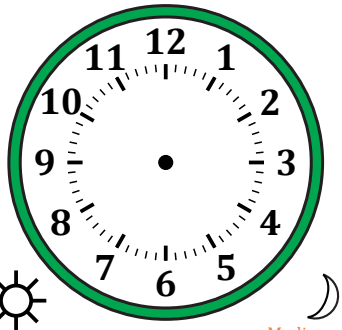

1:12:00 PM

2. 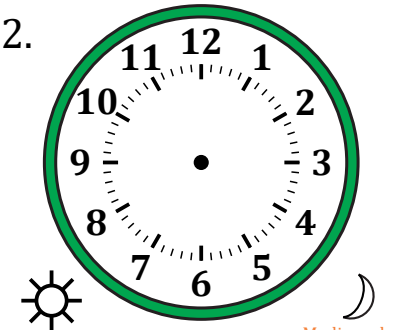

4:17:30 PM

3. 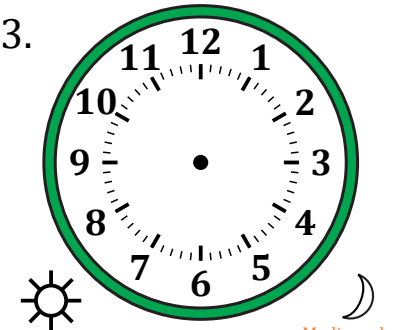

10:01:30 PM

4. 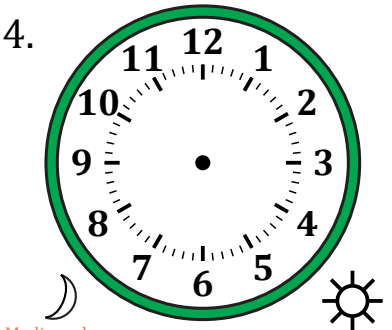

9:22:00 AM

5. 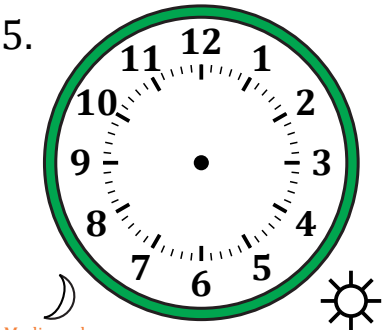

7:50:30 AM

6. 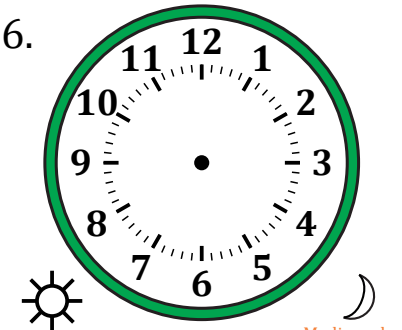

7:17:30 PM

7. 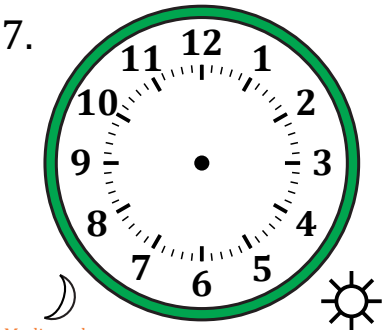

12:44:30 AM

8. 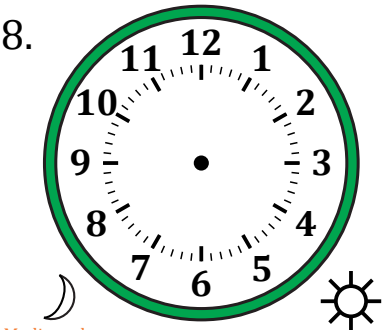

2:59:00 AM

9. 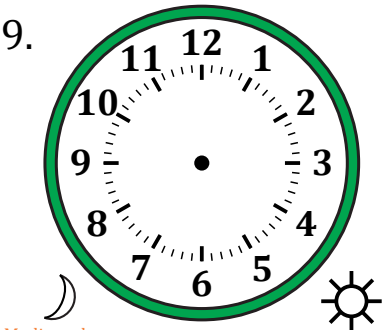

4:38:00 AM

10. 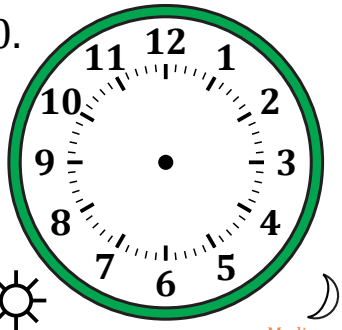

3:31:00 PM

11. 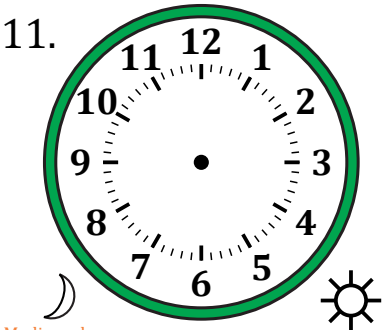

10:35:00 AM

12. 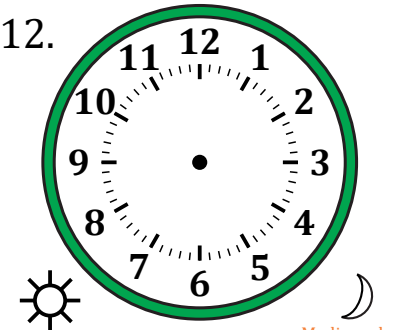

8:10:30 PM

Dibujar la Hora en Relojes Analógicos (G) Respuestas

Nombre: _____ Fecha: _____

Dibuje cada hora en el reloj que tiene encima.

1.
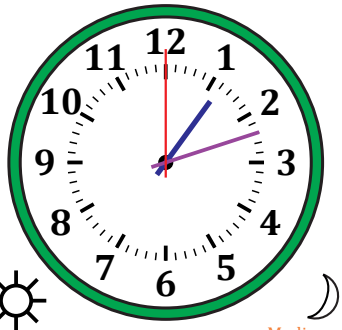

1:12:00 PM

2.
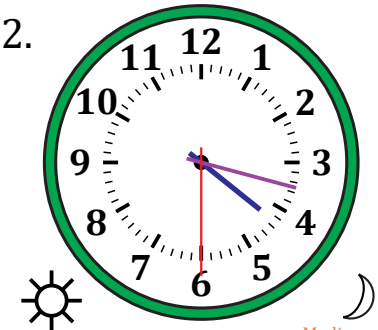

4:17:30 PM

3.
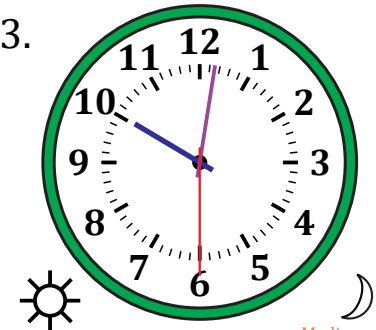

10:01:30 PM

4.
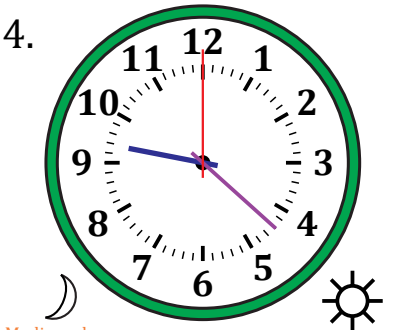

9:22:00 AM

5.
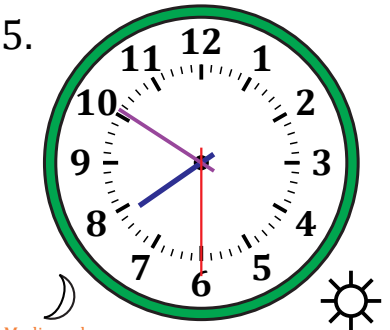

7:50:30 AM

6.
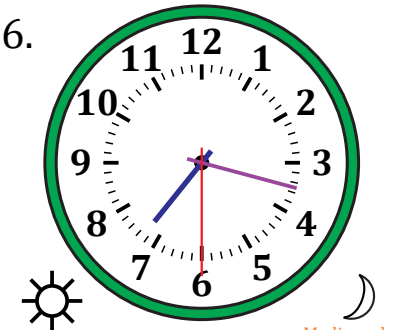

7:17:30 PM

7.
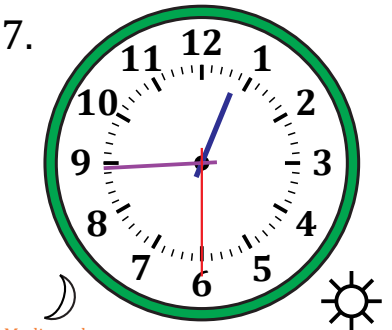

12:44:30 AM

8.
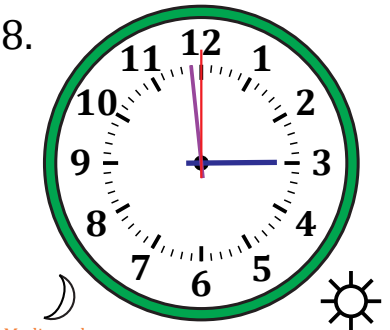

2:59:00 AM

9.
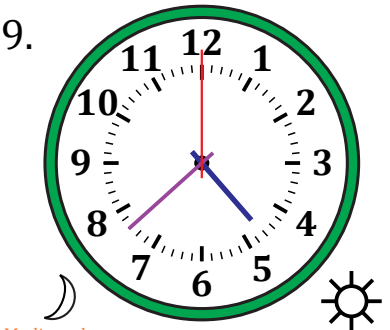

4:38:00 AM

10.
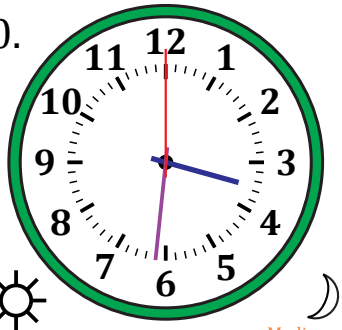

3:31:00 PM

11.
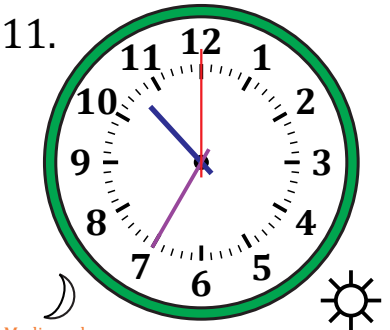

10:35:00 AM

12.
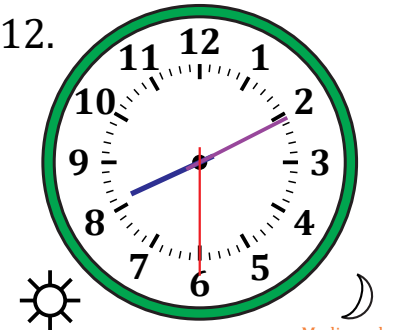

8:10:30 PM