Dibujar la Hora en Relojes Analógicos (C)

Nombre: _____ Fecha: _____

Dibuje cada hora en el reloj que tiene encima.

1.

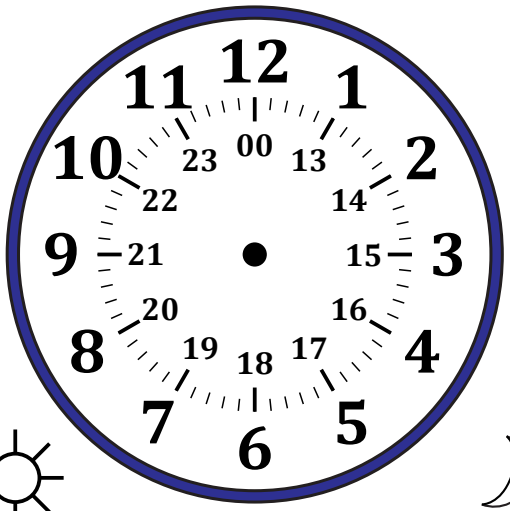

Mediodía Medianoche

23:01

2.

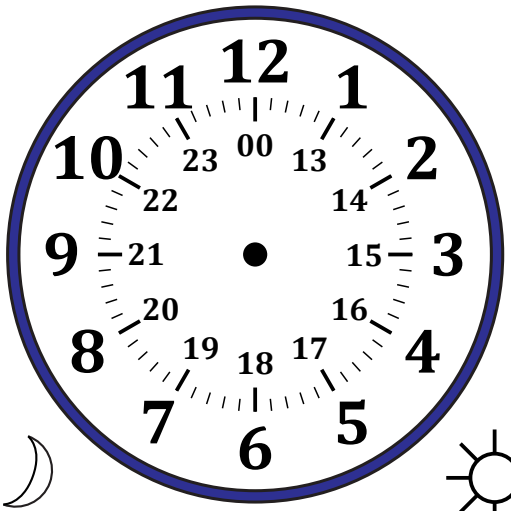

Medianoche Mediodía

00:52

3.

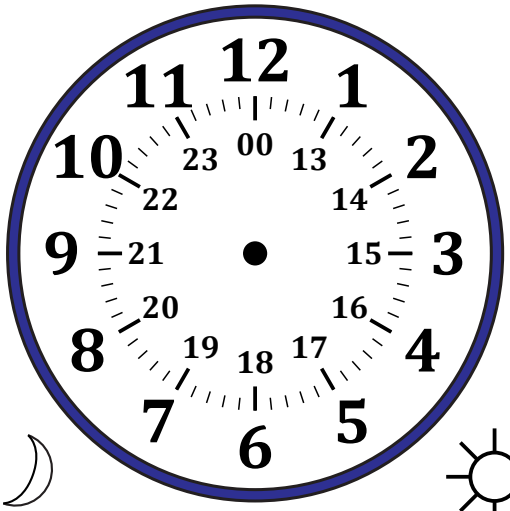

Medianoche Mediodía

11:36

4.

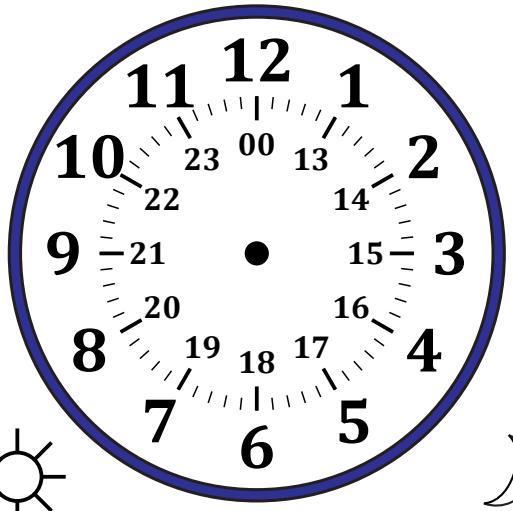

Mediodía Medianoche

14:30

Dibujar la Hora en Relojes Analógicos (C) Respuestas

Nombre: _____ Fecha: _____

Dibuje cada hora en el reloj que tiene encima.

1.

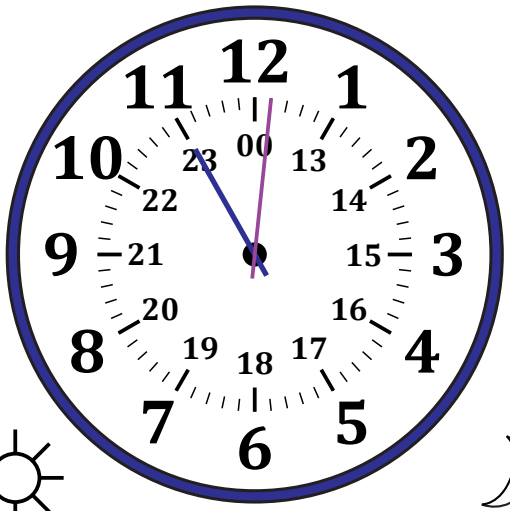

Mediodía Medianoche

23:01

2.

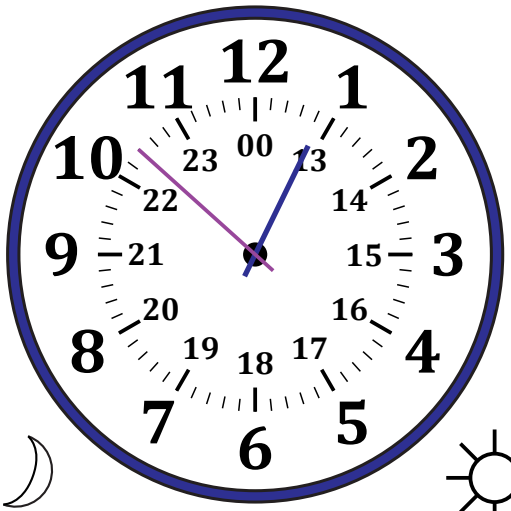

Medianoche Mediodía

00:52

3.

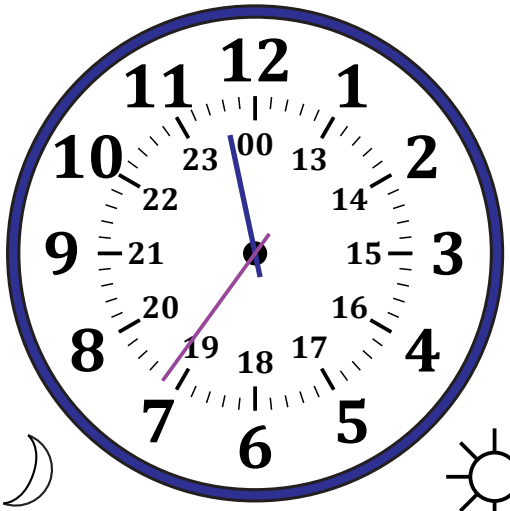

Medianoche Mediodía

11:36

4.

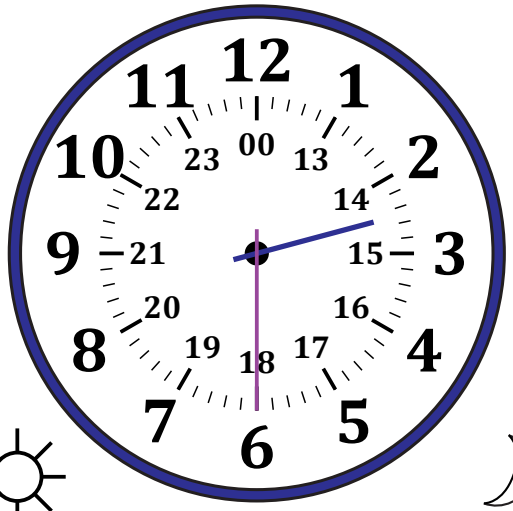

Mediodía Medianoche

14:30