Dibujar la Hora en Relojes Analógicos (E)

Nombre: _____ Fecha: _____

Dibuje cada hora en el reloj que tiene encima.

1.

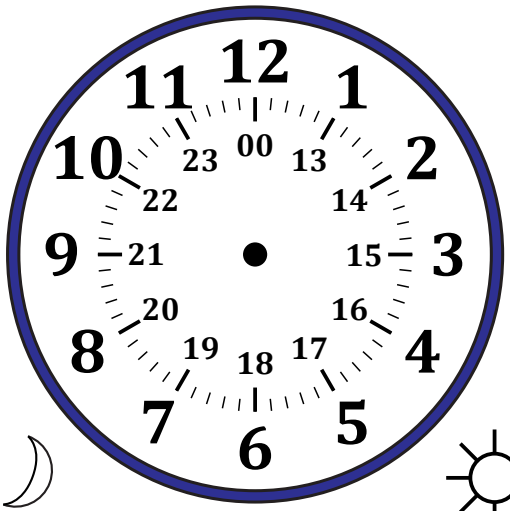

Medianoche Mediodía

11:25

2.

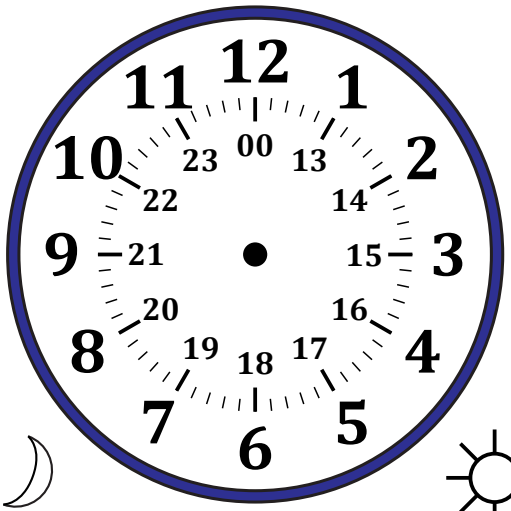

Medianoche Mediodía

04:05

3.

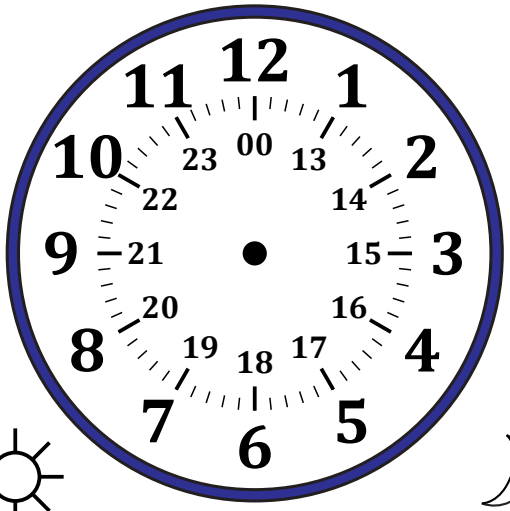

Mediodía Medianoche

15:13

4.

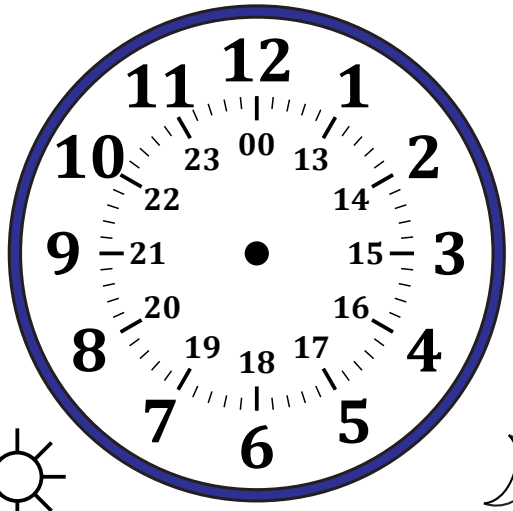

Mediodía Medianoche

23:32

Dibujar la Hora en Relojes Analógicos (E) Respuestas

Nombre: _____ Fecha: _____

Dibuje cada hora en el reloj que tiene encima.

1.

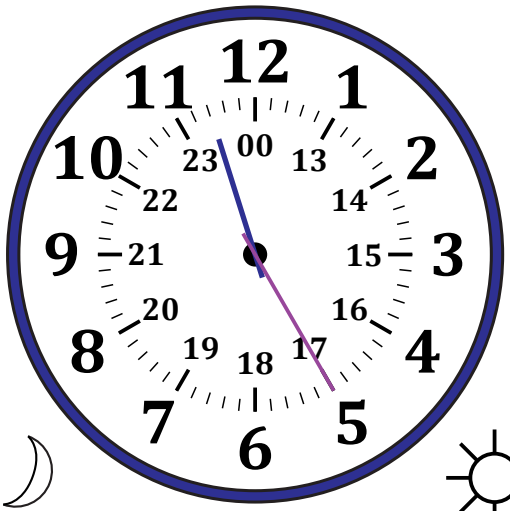

Medianoche Mediodía

11:25

2.

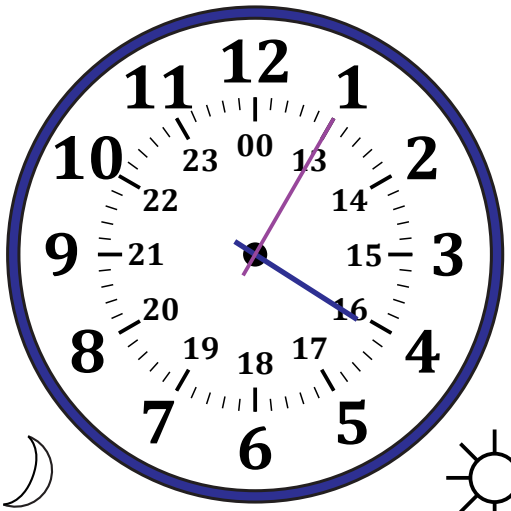

Medianoche Mediodía

04:05

3.

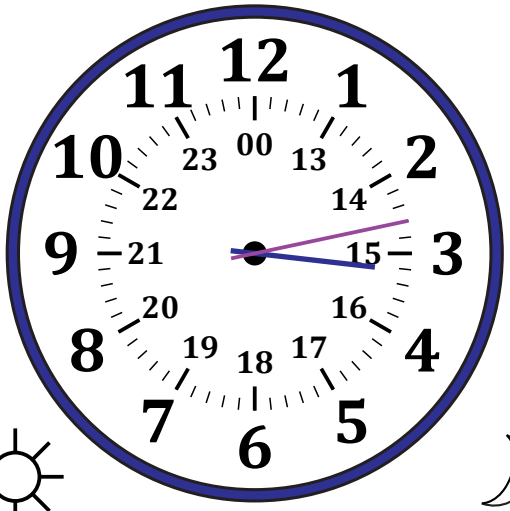

Mediodía Medianoche

15:13

4.

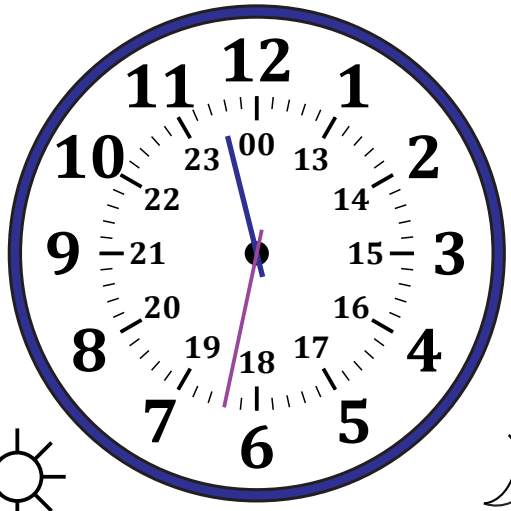

Mediodía Medianoche

23:32