Dibujar la Hora en Relojes Analógicos (J)

Nombre: _____ Fecha: _____

Dibuje cada hora en el reloj que tiene encima.

1.

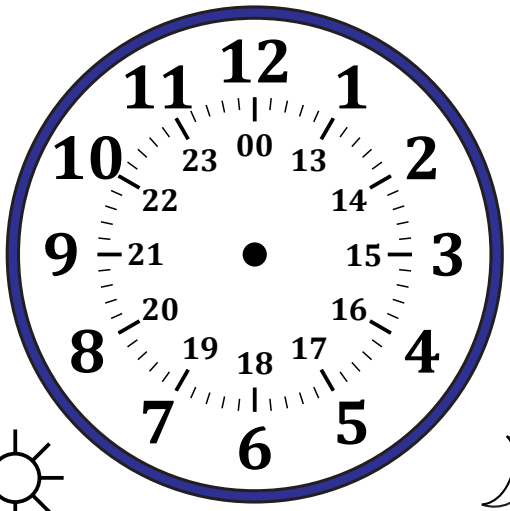

Mediodía Medianoche

17:00

2.

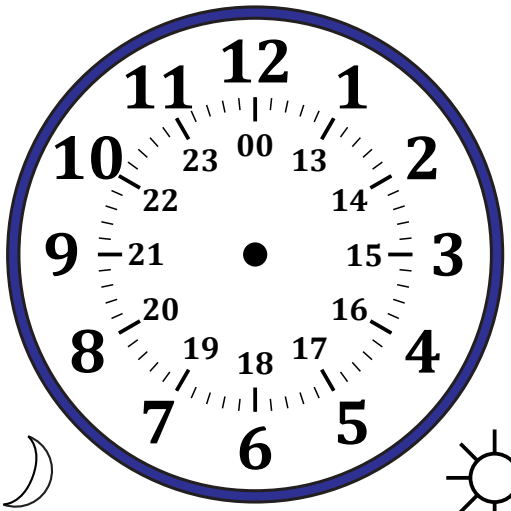

Medianoche Mediodía

01:40

3.

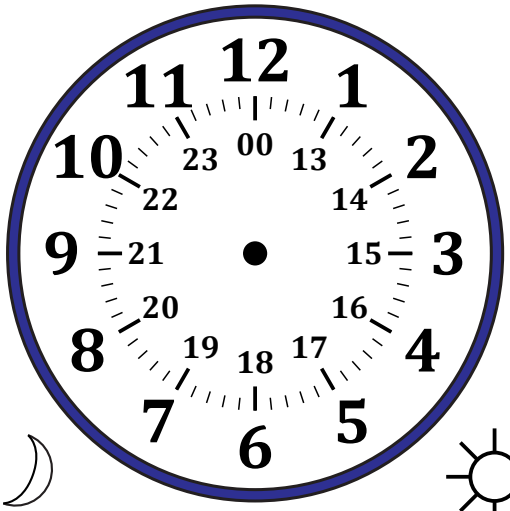

Medianoche Mediodía

10:15

4.

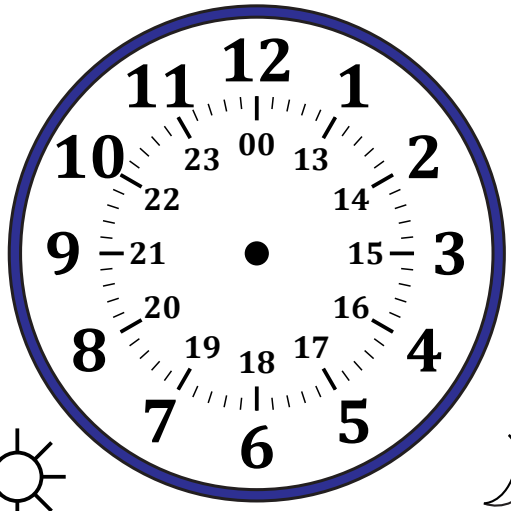

Mediodía Medianoche

19:55

Dibujar la Hora en Relojes Analógicos (J) Respuestas

Nombre: _____ Fecha: _____

Dibuje cada hora en el reloj que tiene encima.

1.

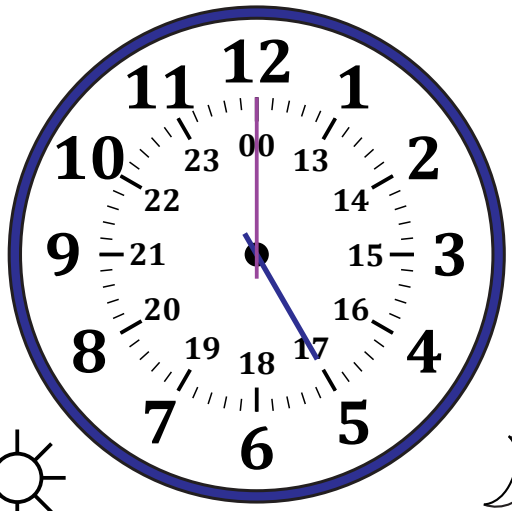

Mediodía Medianoche

17:00

2.

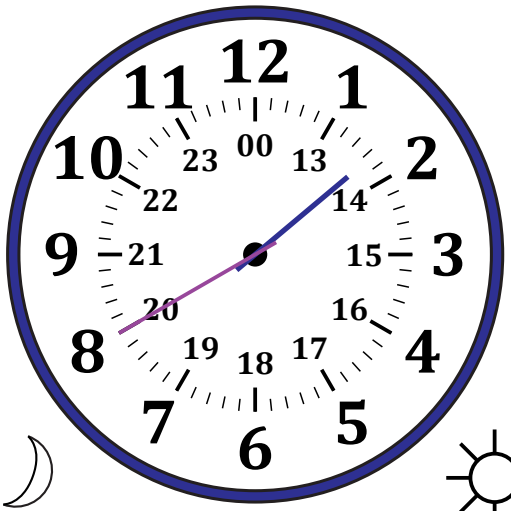

Medianoche Mediodía

01:40

3.

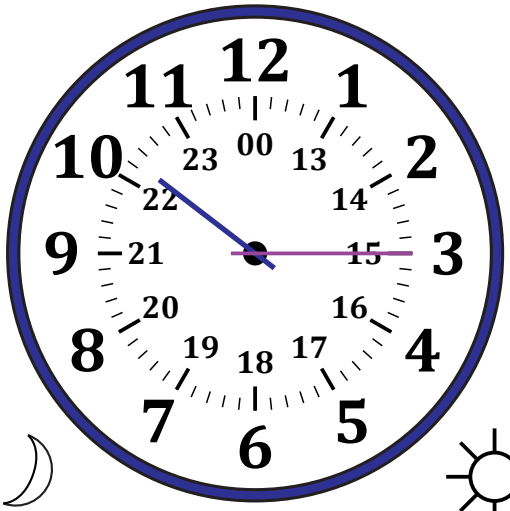

Medianoche Mediodía

10:15

4.

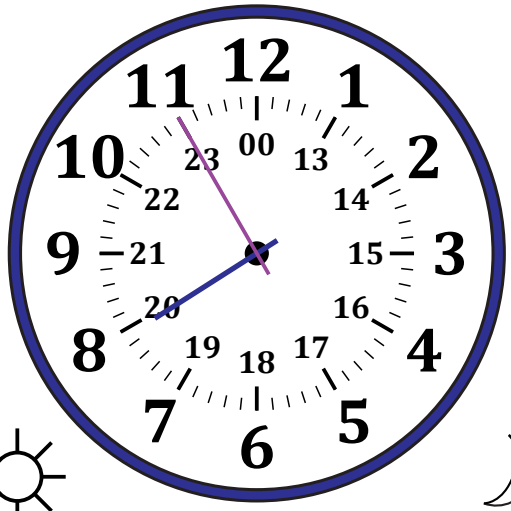

Mediodía Medianoche

19:55