Dibujar la Hora en Relojes Analógicos (B)

Nombre: _____ Fecha: _____

Dibuje cada hora en el reloj que tiene encima.

1.

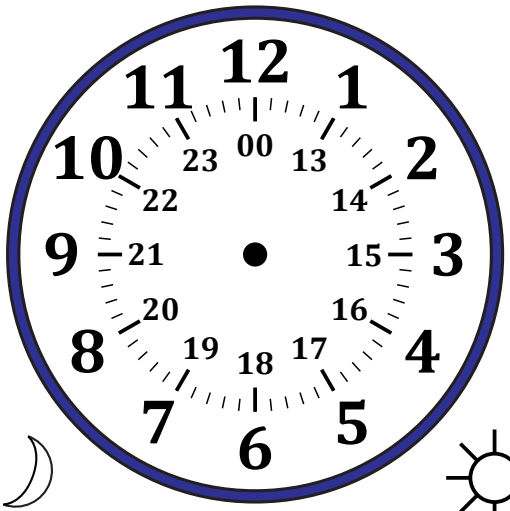

Medianoche Mediodía

08:15

2.

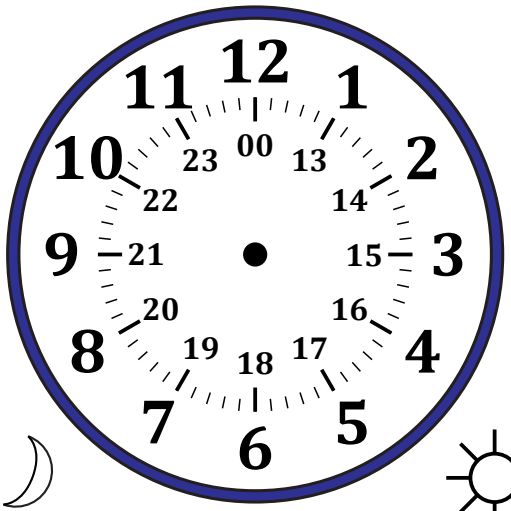

Medianoche Mediodía

02:30

3.

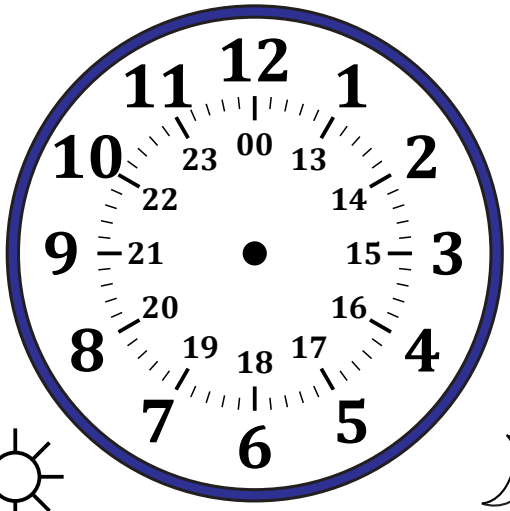

Mediodía Medianoche

18:00

4.

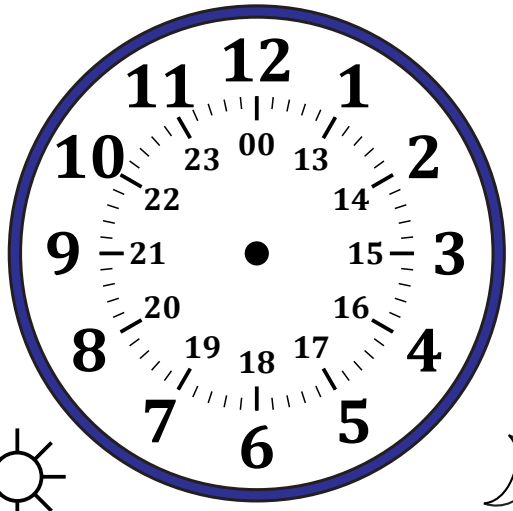

Mediodía Medianoche

14:45

Dibujar la Hora en Relojes Analógicos (B) Respuestas

Nombre: _____ Fecha: _____

Dibuje cada hora en el reloj que tiene encima.

1.

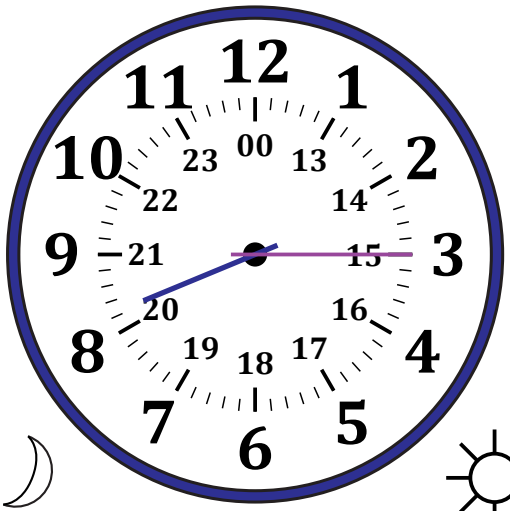

Medianoche Mediodía

08:15

2.

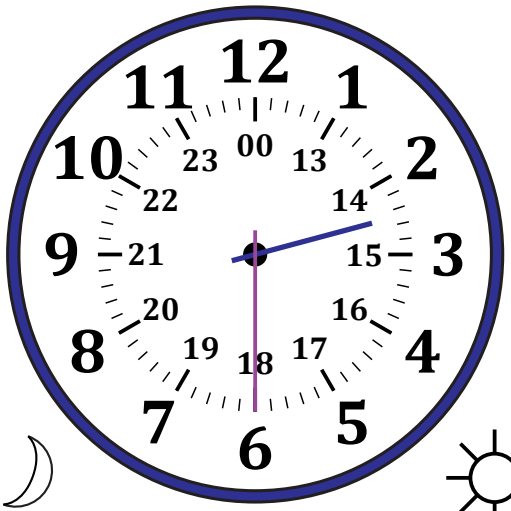

Medianoche Mediodía

02:30

3.

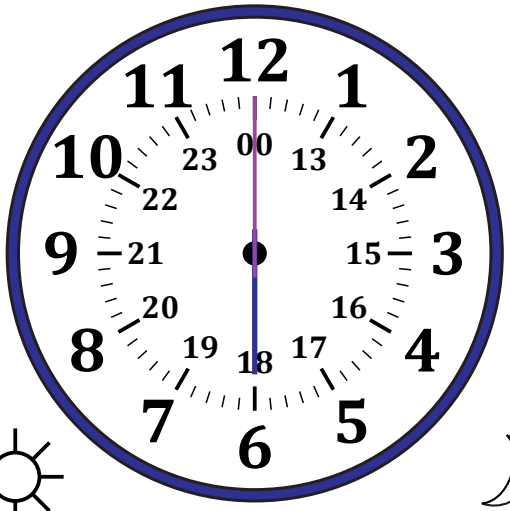

Mediodía Medianoche

18:00

4.

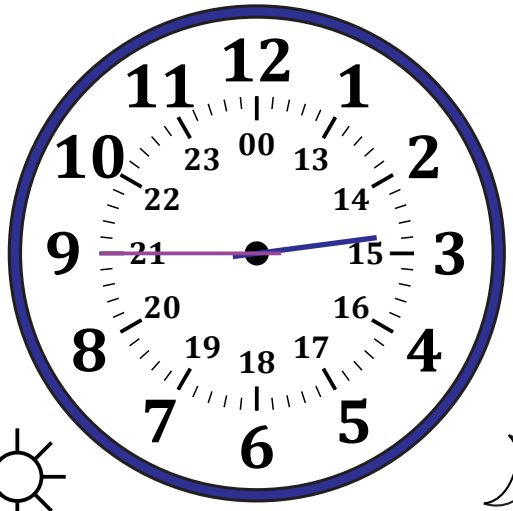

Mediodía Medianoche

14:45