Dibujar la Hora en Relojes Analógicos (A)

Nombre: _____ Fecha: _____

Dibuje cada hora en el reloj que tiene encima.

1.

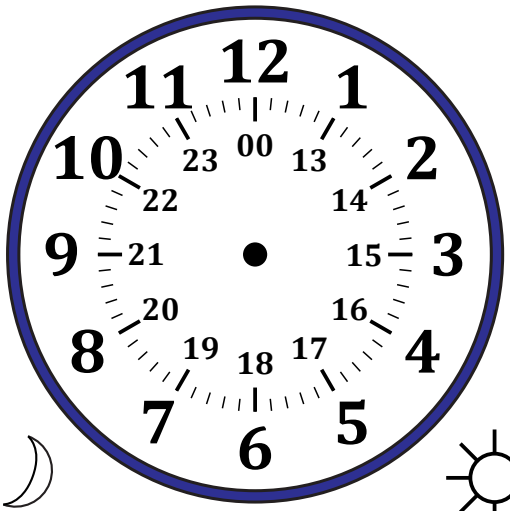

Medianoche Mediodía

06:00

2.

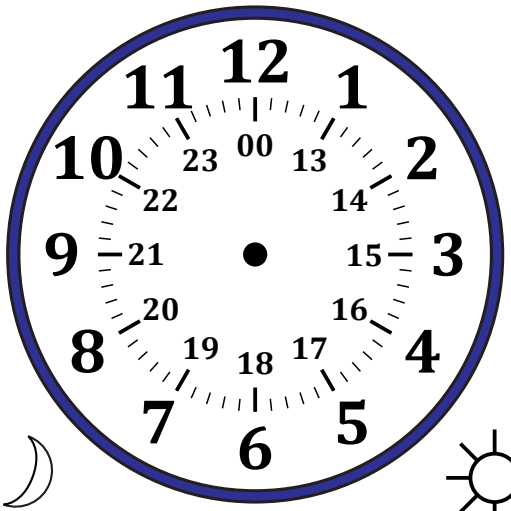

Medianoche Mediodía

03:00

3.

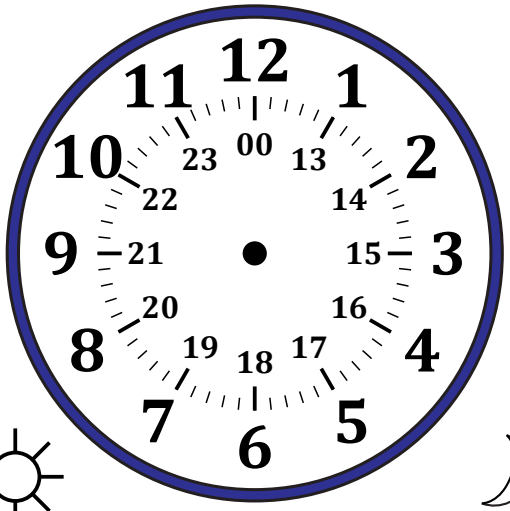

Mediodía Medianoche

21:00

4.

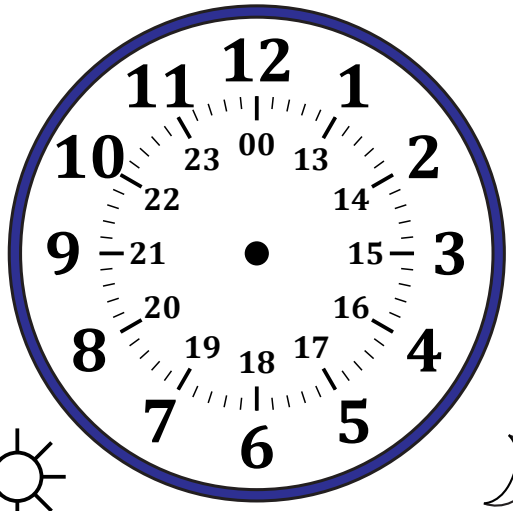

Mediodía Medianoche

16:00

Dibujar la Hora en Relojes Analógicos (A) Respuestas

Nombre: _____ Fecha: _____

Dibuje cada hora en el reloj que tiene encima.

1.

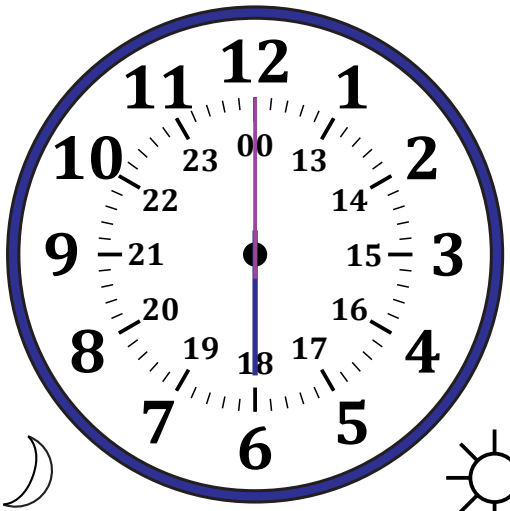

Medianoche Mediodía

06:00

2.

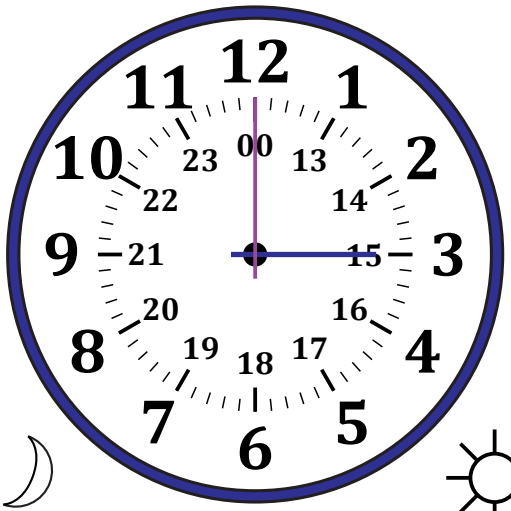

Medianoche Mediodía

03:00

3.

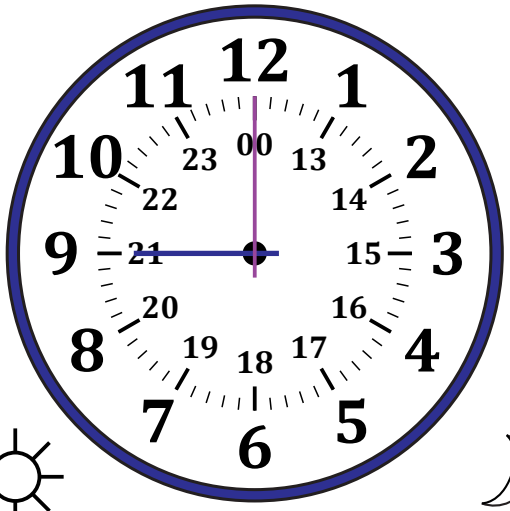

Mediodía Medianoche

21:00

4.

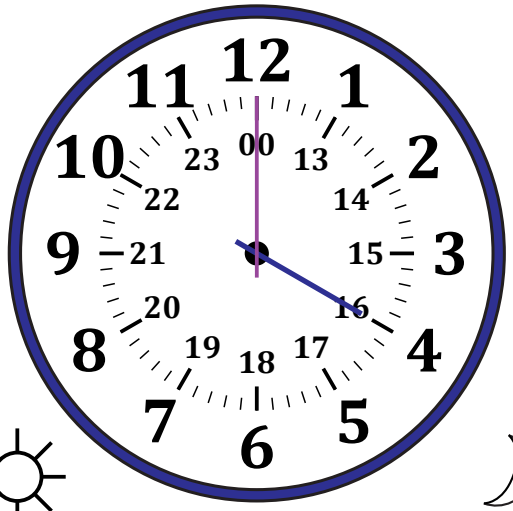

Mediodía Medianoche

16:00