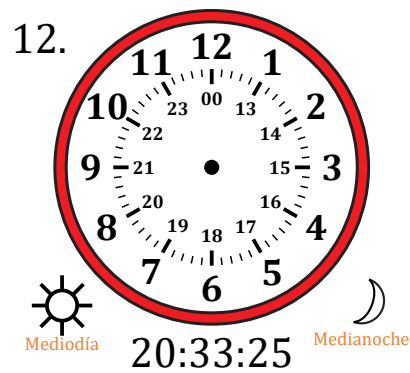
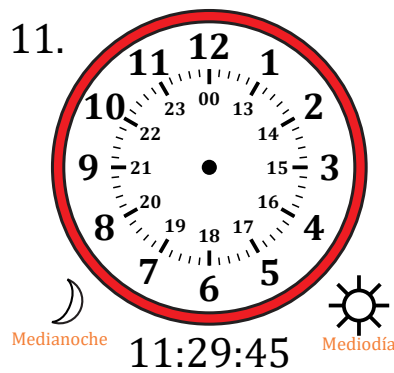
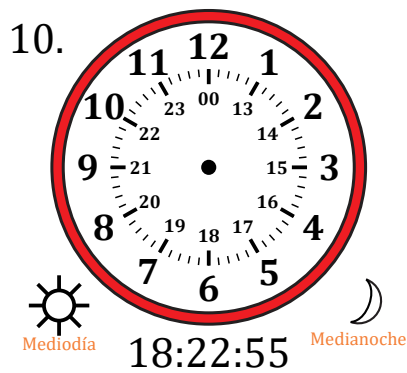
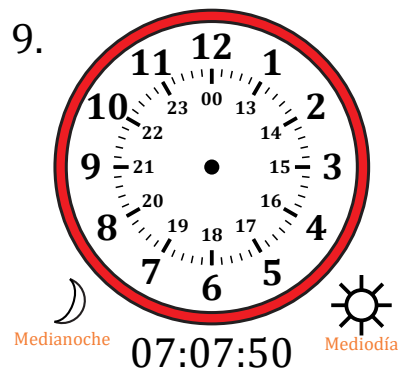
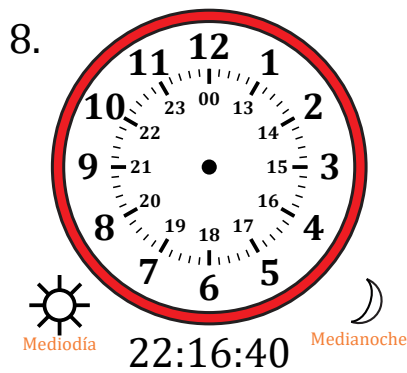
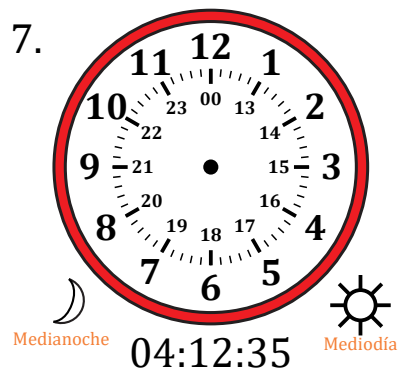
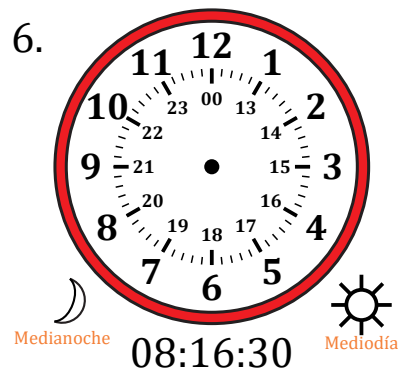

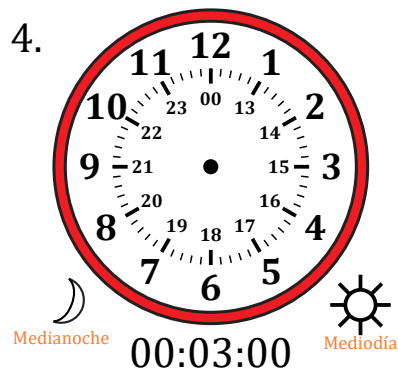
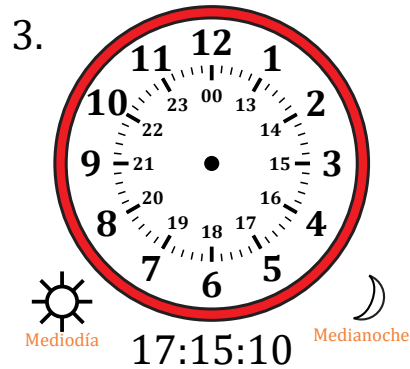
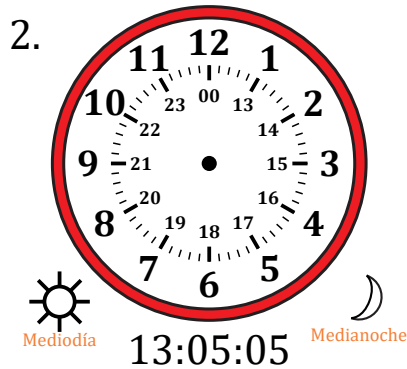
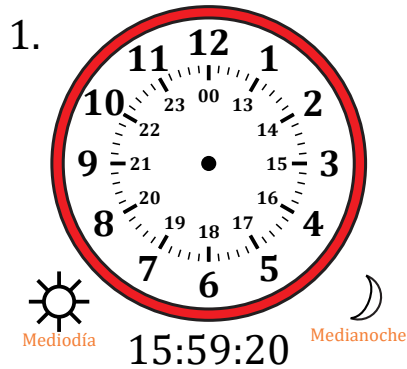


Dibujar la Hora en Relojes Analógicos (I)

Nombre: _____

Fecha: _____

Dibuje cada hora en el reloj que tiene encima.




Dibujar la Hora en Relojes Analógicos (I) Respuestas

Nombre: _____

Fecha: _____

Dibuje cada hora en el reloj que tiene encima.

1.




Mediodía

15:59:20



Medianoche

2.



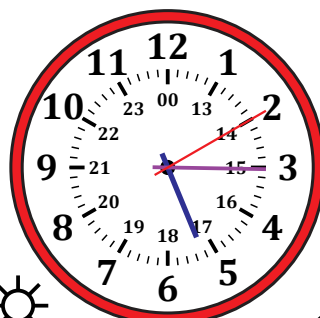
Mediodía

13:05:05



Medianoche

3.




Mediodía

17:15:10



Medianoche

4.




Medianoche

00:03:00



Mediodía

5.




Medianoche

02:33:15



Mediodía

6.




Medianoche

08:16:30



Mediodía

7.



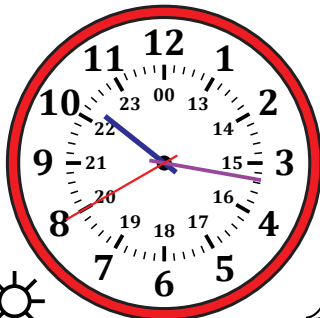
Medianoche

04:12:35



Mediodía

8.




Mediodía

22:16:40



Medianoche

9.



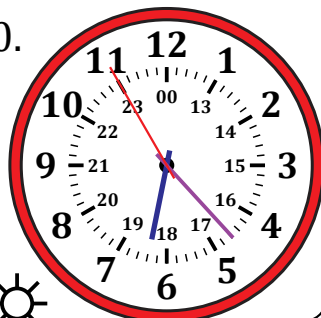
Medianoche

07:07:50



Mediodía

10.



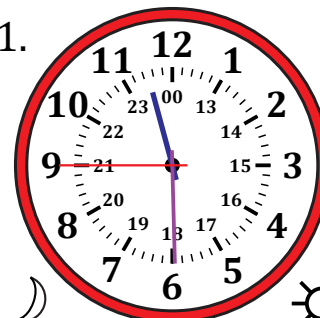
Mediodía

18:22:55



Medianoche

11.




Medianoche

11:29:45



Mediodía

12.



Mediodía

20:33:25



Medianoche