Leer la Hora en Relojes Analógicos (G)

Nombre: _____ Fecha: _____

Lea cada hora y escríbala en el espacio debajo del reloj.

1.

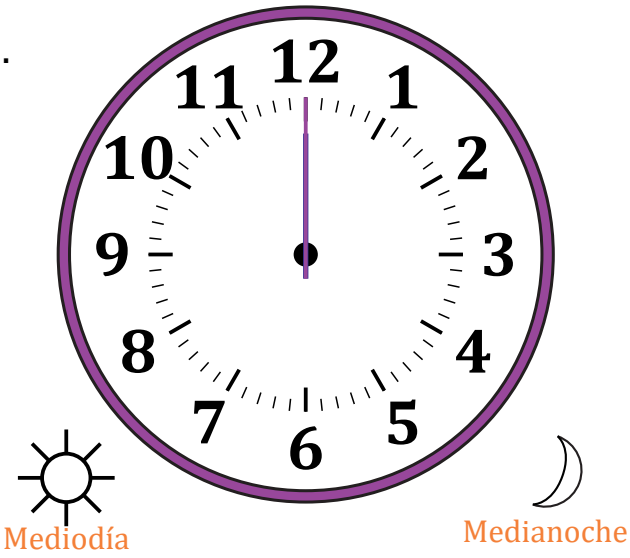

_____

2.

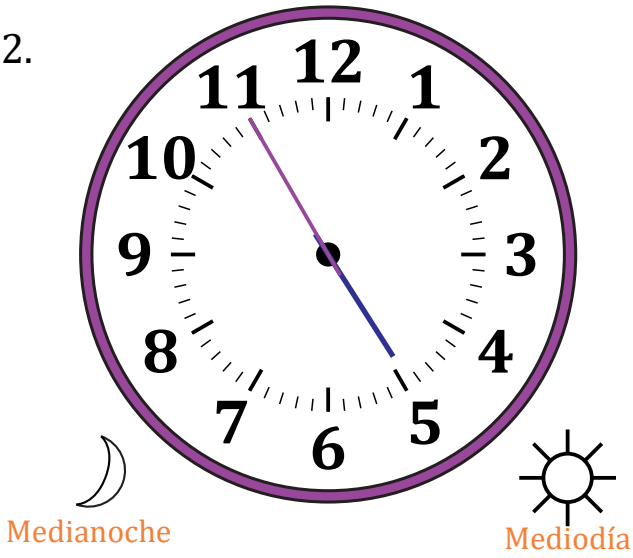

_____

3.

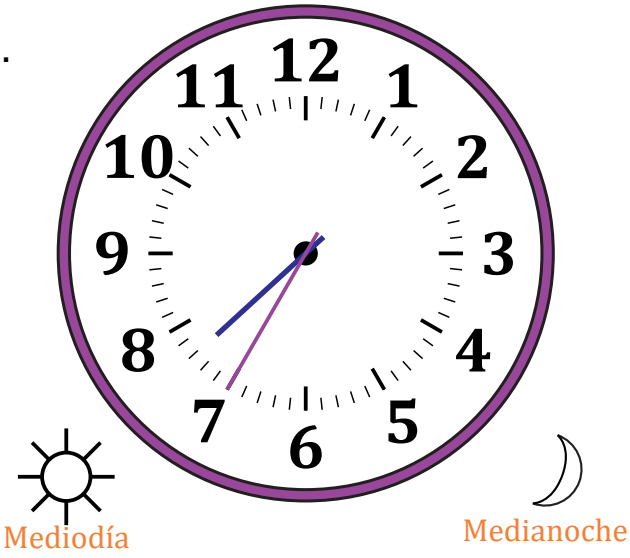

_____

4.

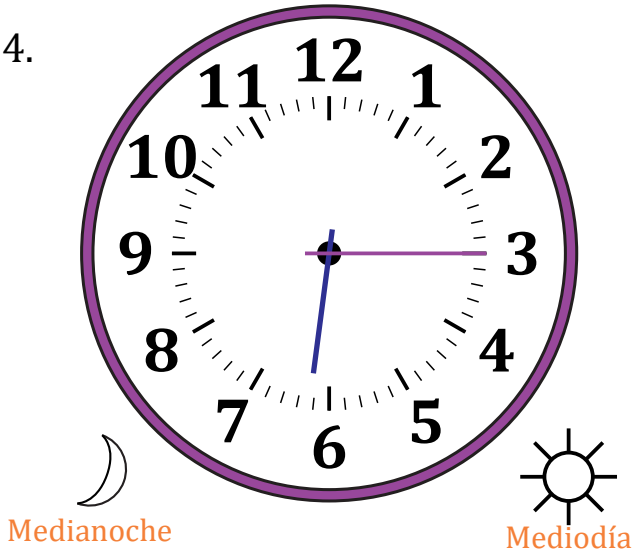

_____

Leer la Hora en Relojes Analógicos (G) Respuestas

Nombre: _____ Fecha: _____

Lea cada hora y escríbala en el espacio debajo del reloj.

1.

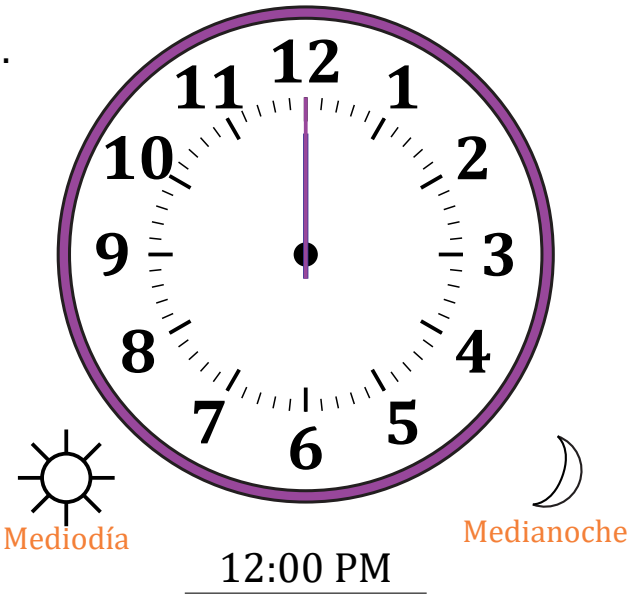

12:00 PM

2.

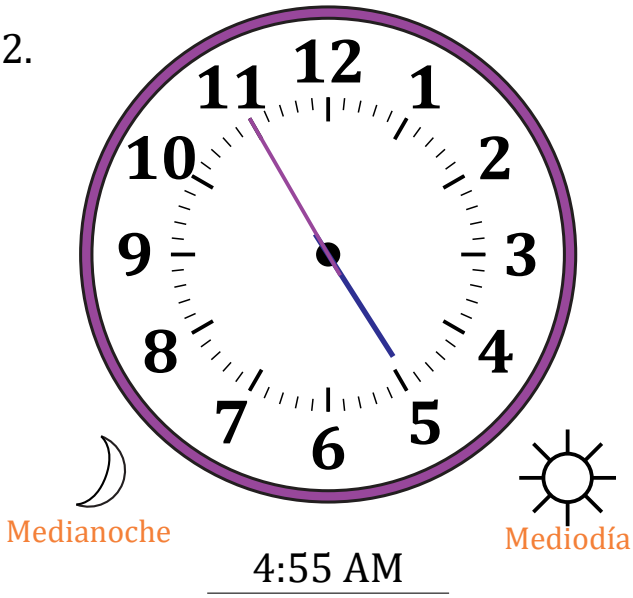

4:55 AM

3.

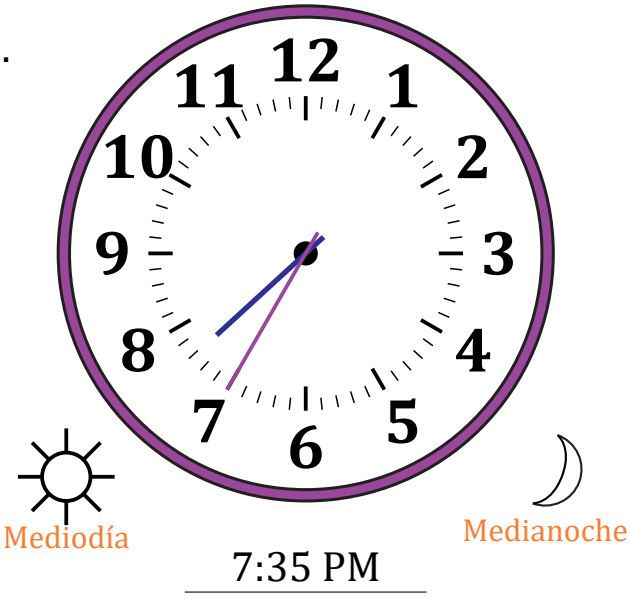

7:35 PM

4.

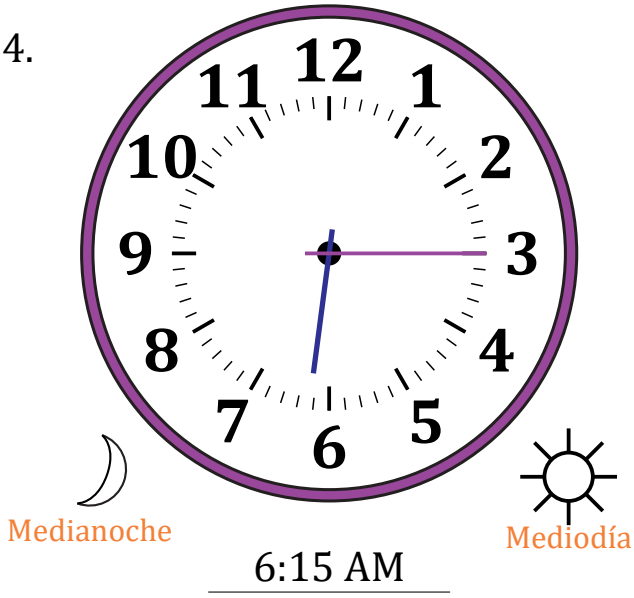

6:15 AM