











# Leer la Hora en Relojes Analógicos (B)

Nombre: \_\_\_\_\_

Fecha: \_\_\_\_\_

Lea cada hora y escríbala en el espacio debajo del reloj.




# Leer la Hora en Relojes Analógicos (B) Respuestas

Nombre: \_\_\_\_\_

Fecha: \_\_\_\_\_

Lea cada hora y escríbala en el espacio debajo del reloj.

1.




Mediodía

15:15:05



Medianoche

2.




Mediodía

12:37:45



Medianoche

3.




Mediodía

18:54:35



Medianoche

4.




Medianoche

01:39:40



Mediodía

5.




Mediodía

17:21:30



Medianoche

6.




Medianoche

07:05:20



Mediodía

7.



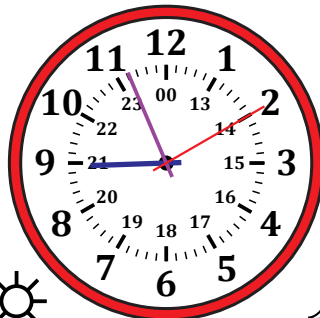
Medianoche

10:11:15



Mediodía

8.




Mediodía

20:56:10



Medianoche

9.



Medianoche

05:34:00



Mediodía

10.




Mediodía

22:25:55



Medianoche

11.




Medianoche

03:15:25



Mediodía

12.



Medianoche

08:58:50



Mediodía