Leer la Hora en Relojes Analógicos (D)

Nombre: _____ Fecha: _____

Lea cada hora y escríbala en el espacio debajo del reloj.

1.

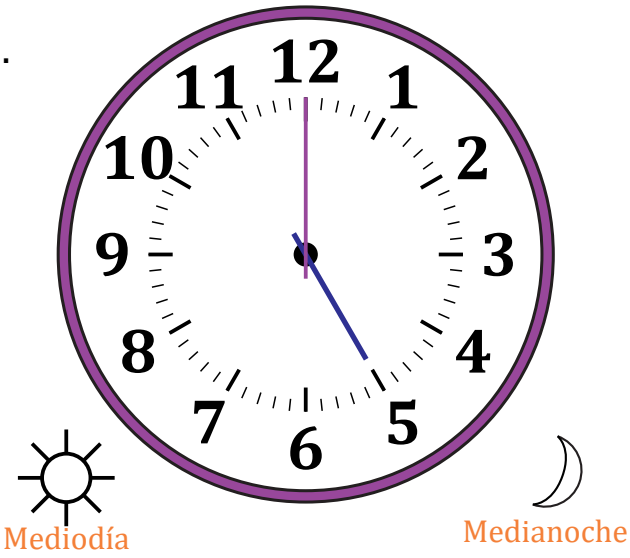

_____

2.

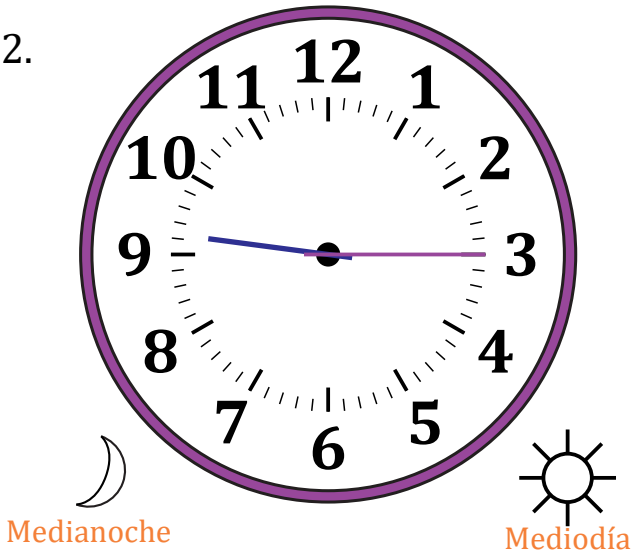

_____

3.

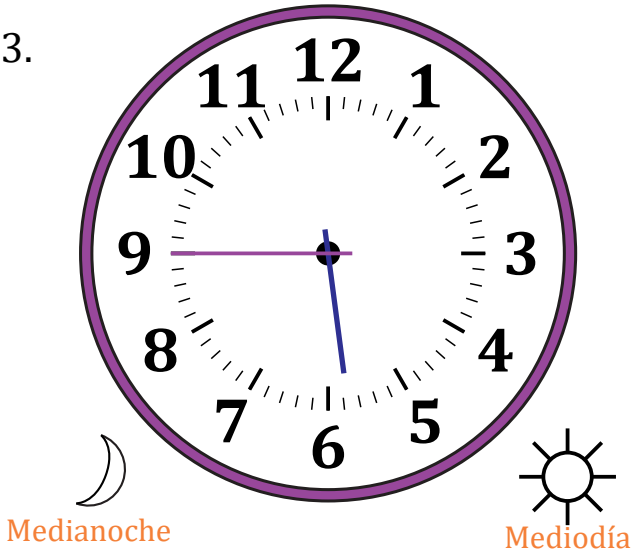

_____

4.

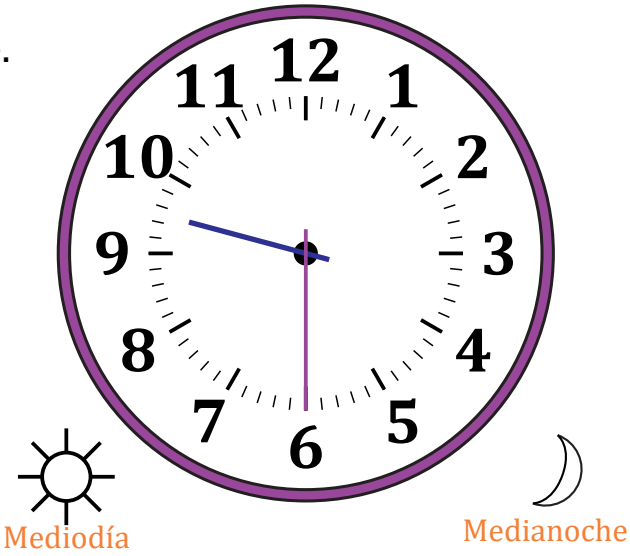

_____

Leer la Hora en Relojes Analógicos (D) Respuestas

Nombre: _____ Fecha: _____

Lea cada hora y escríbala en el espacio debajo del reloj.

1.

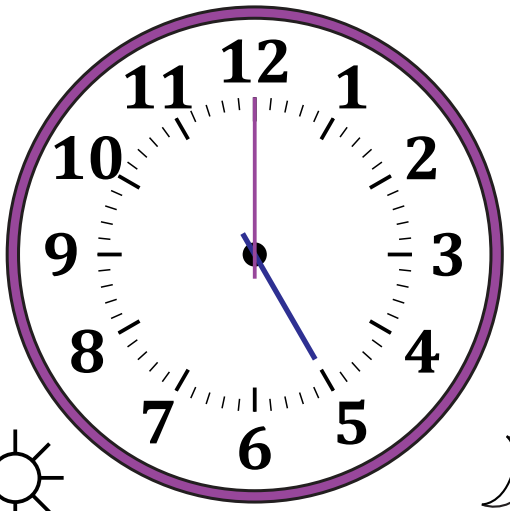

Mediodía Medianoche

5:00 PM

2.

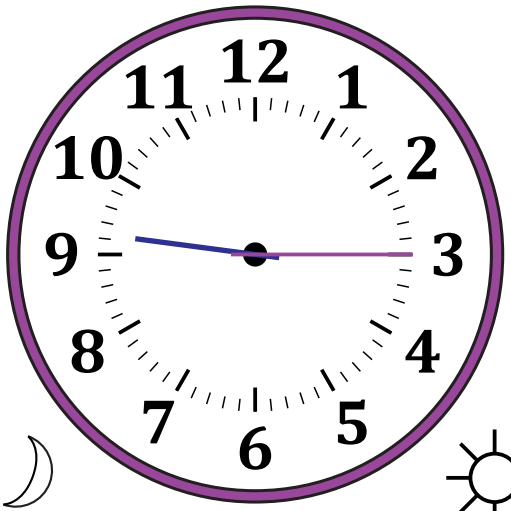

Medianoche Mediodía

9:15 AM

3.

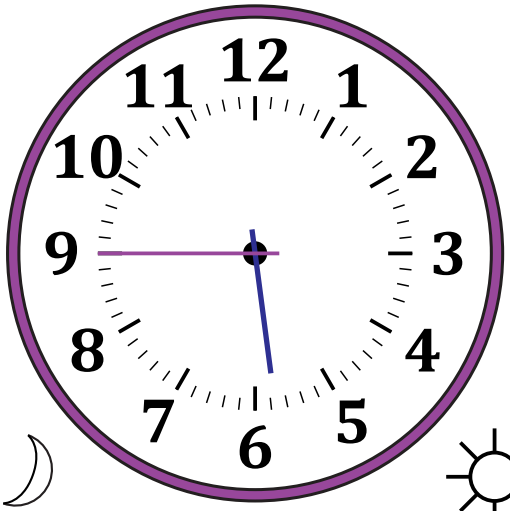

Medianoche Mediodía

5:45 AM

4.

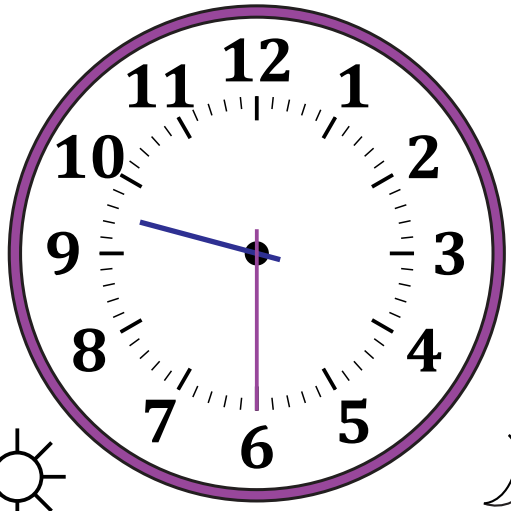

Mediodía Medianoche

9:30 PM