Leer la Hora en Relojes Analógicos (G)

Nombre: _____ Fecha: _____

Lea cada hora y escríbala en el espacio debajo del reloj.

1.

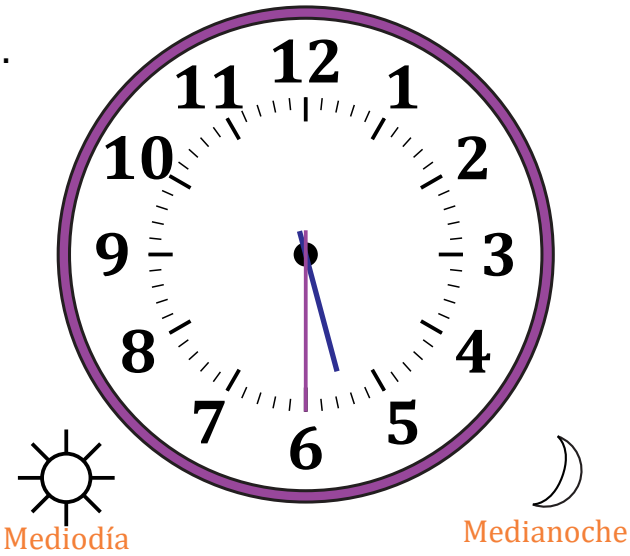

_____

2.

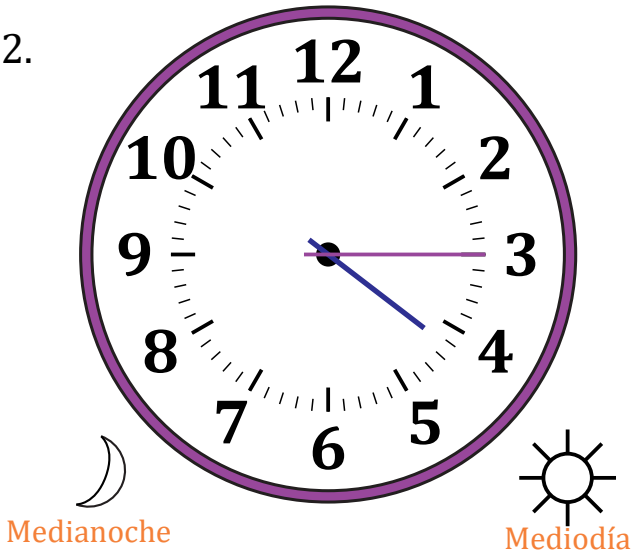

_____

3.

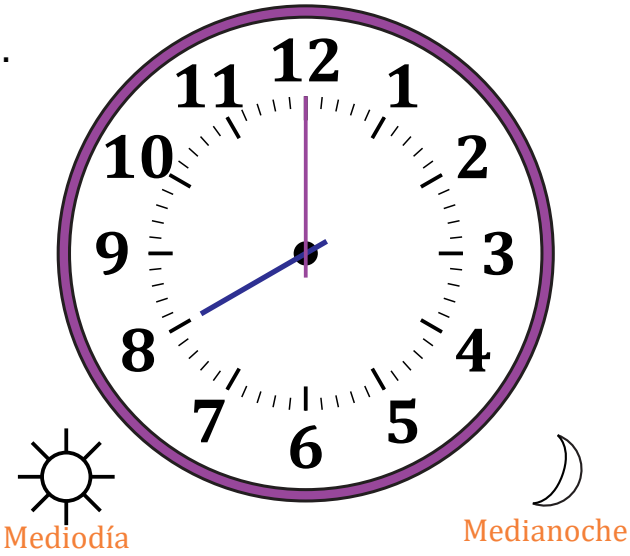

_____

4.

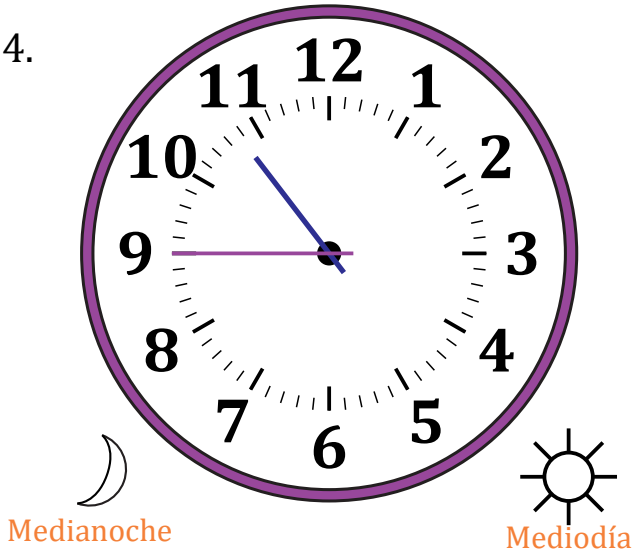

_____

Leer la Hora en Relojes Analógicos (G) Respuestas

Nombre: _____ Fecha: _____

Lea cada hora y escríbala en el espacio debajo del reloj.

1.

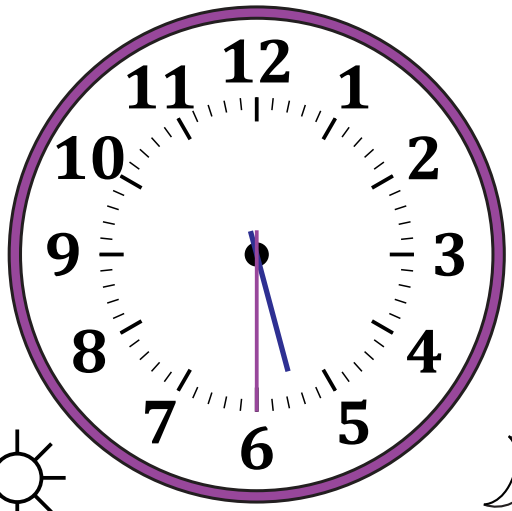

Mediodía Medianoche

5:30 PM

2.

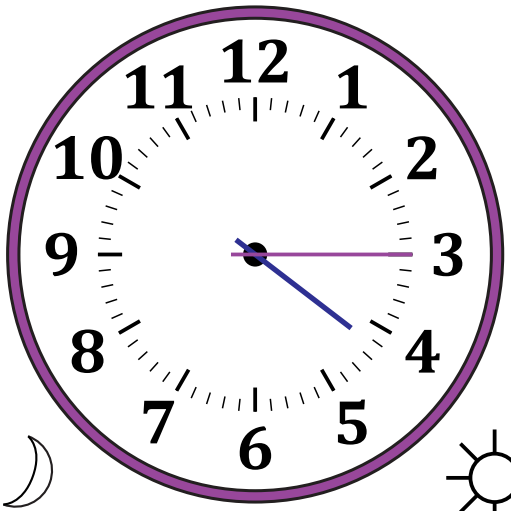

Medianoche Mediodía

4:15 AM

3.

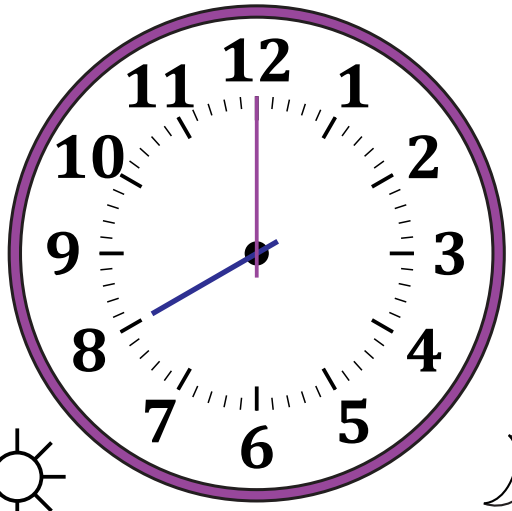

Mediodía Medianoche

8:00 PM

4.

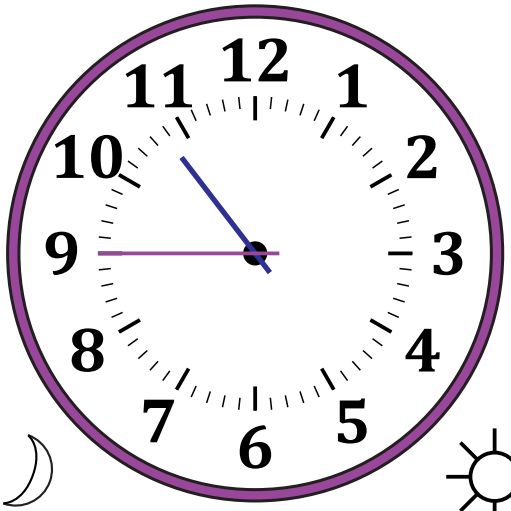

Medianoche Mediodía

10:45 AM