Leer la Hora en Relojes Analógicos (A)

Nombre: _____ Fecha: _____

Lea cada hora y escríbala en el espacio debajo del reloj.

1.
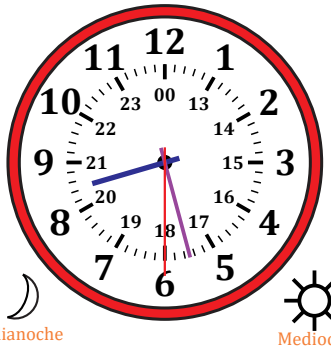

_____

2.
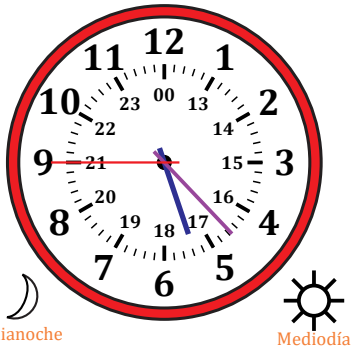

_____

3.
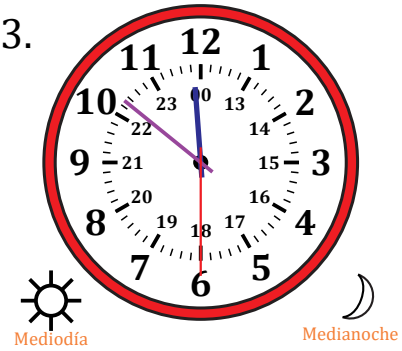

_____

4.
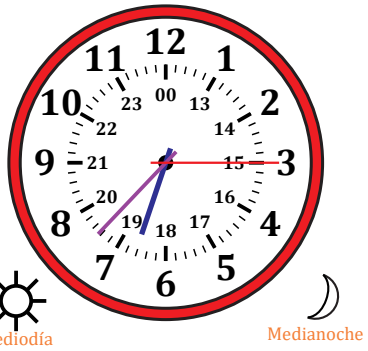

_____

5.
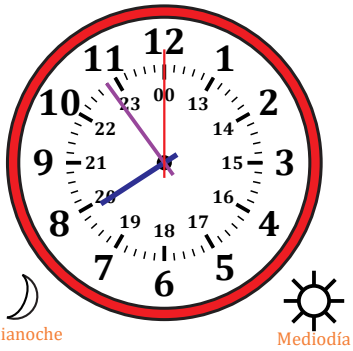

_____

6.
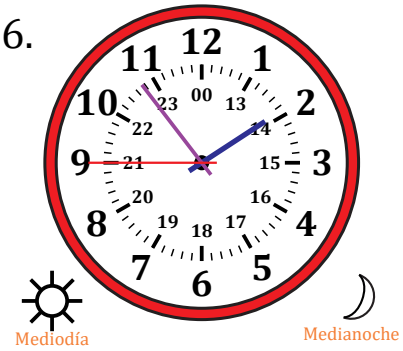

_____

7.
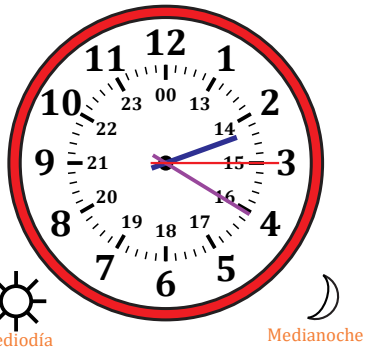

_____

8.
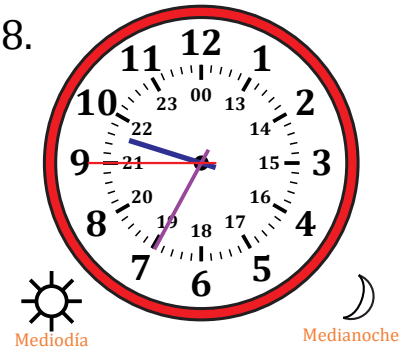

_____

9.
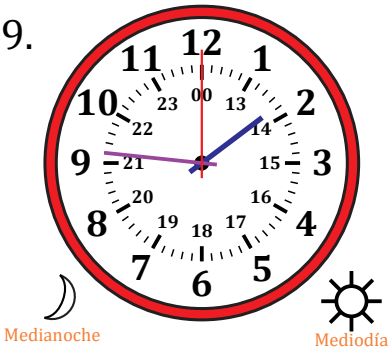

_____

10.
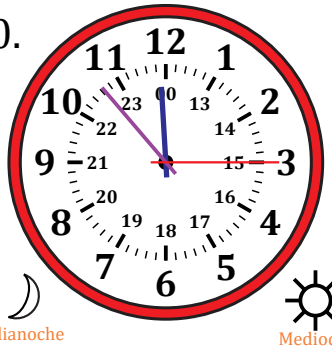

_____

11.
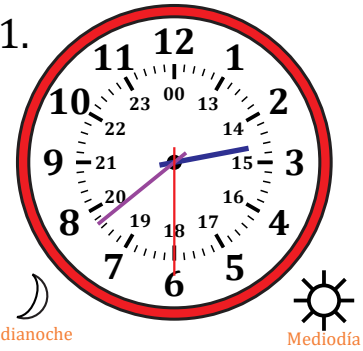

_____

12.
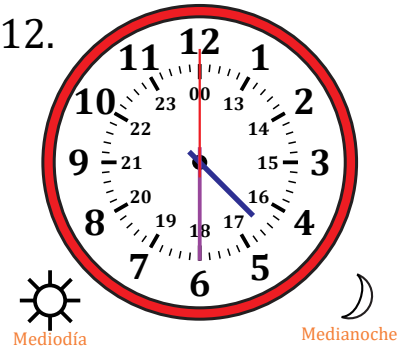

_____

Leer la Hora en Relojes Analógicos (A) Respuestas

Nombre: _____ Fecha: _____

Lea cada hora y escríbala en el espacio debajo del reloj.

1. 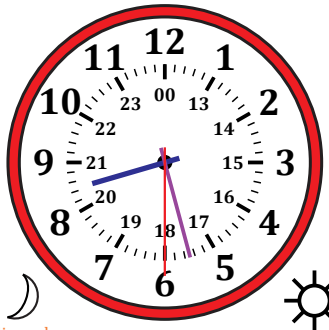

08:27:30

2. 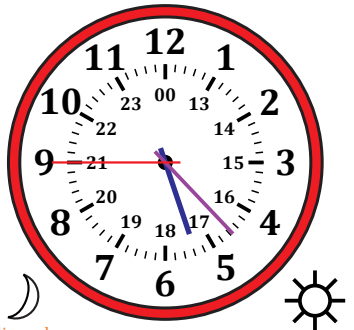

05:22:45

3. 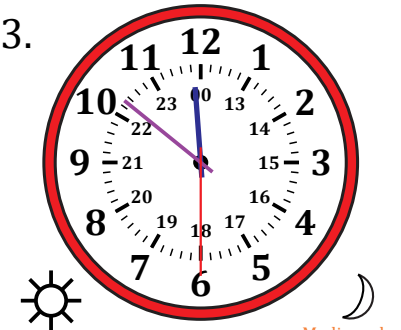

23:51:30

4. 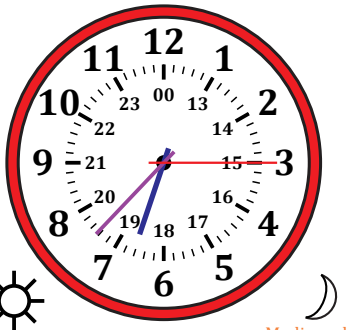

18:37:15

5. 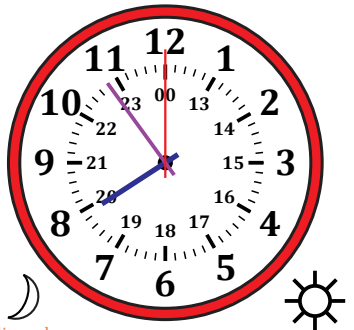

07:54:00

6. 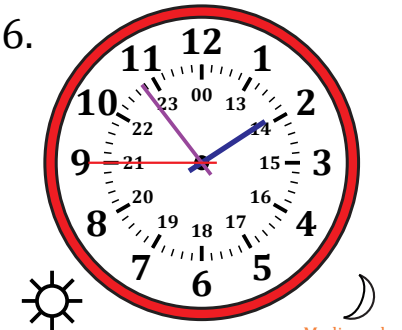

13:53:45

7. 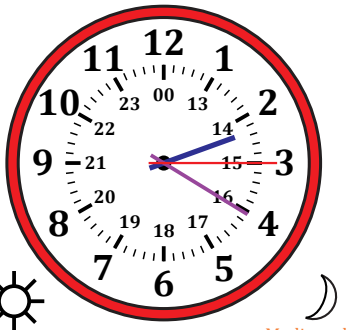

14:20:15

8. 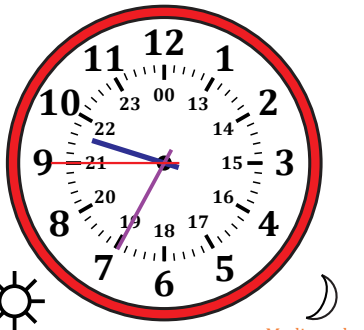

21:34:45

9. 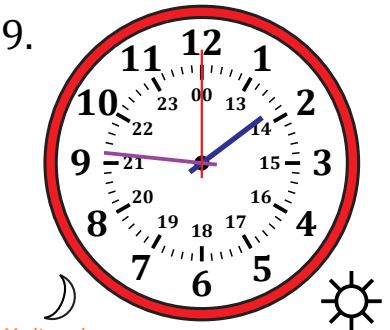

01:46:00

10. 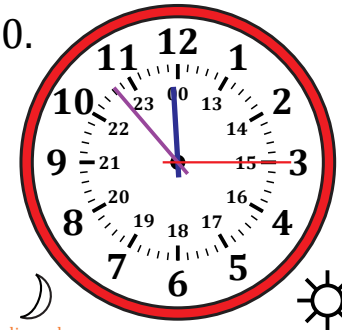

11:53:15

11. 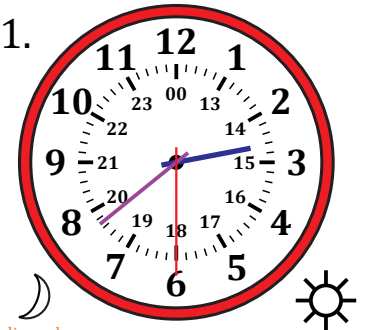

02:38:30

12. 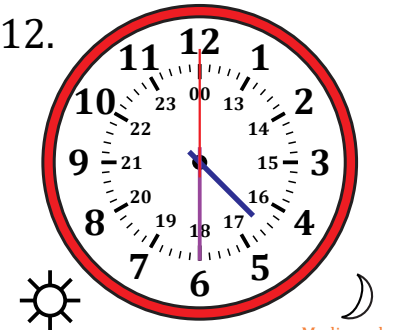

16:30:00