Leer la Hora en Relojes Analógicos (A)

Nombre: _____ Fecha: _____

Lea cada hora y escríbala en el espacio debajo del reloj.

1.
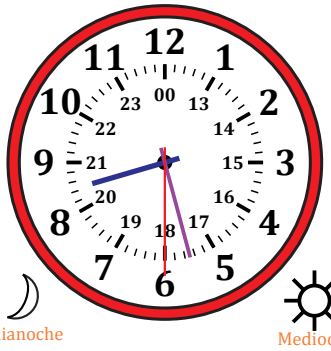

_____

2.
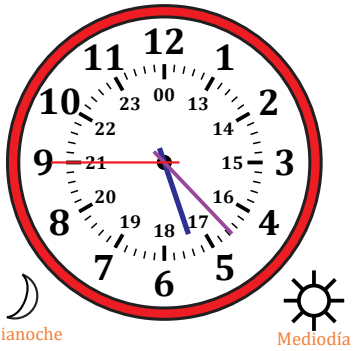

_____

3.
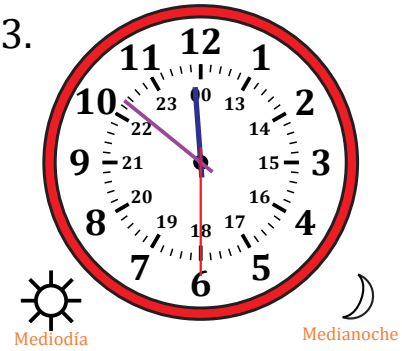

_____

4.
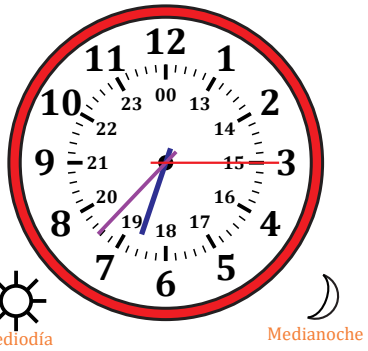

_____

5.
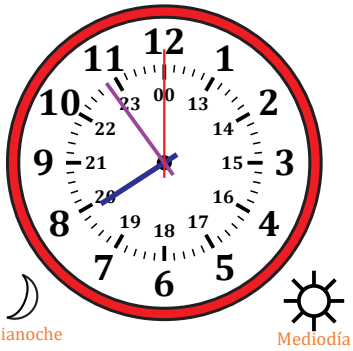

_____

6.
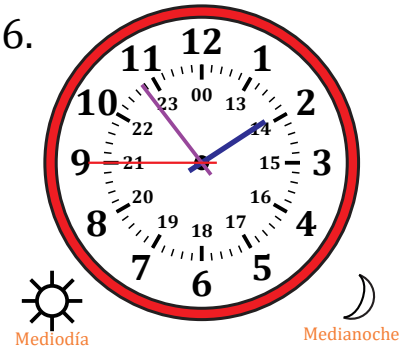

_____

7.
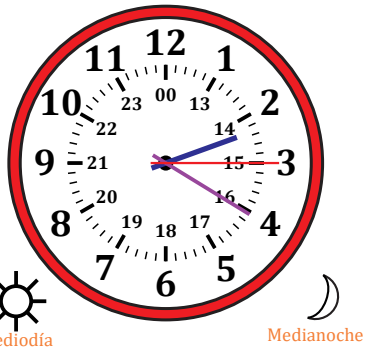

_____

8.
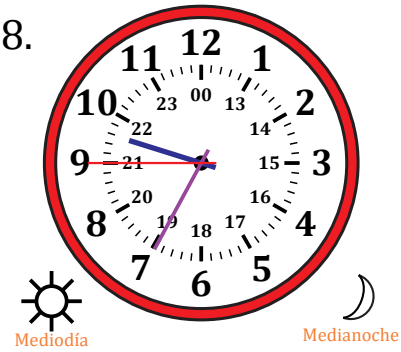

_____

9.
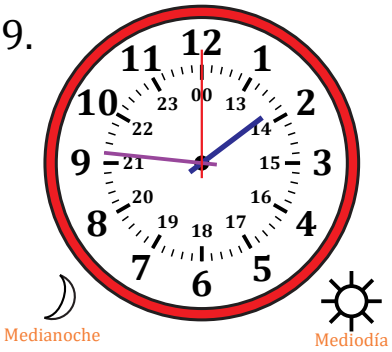

_____

10.
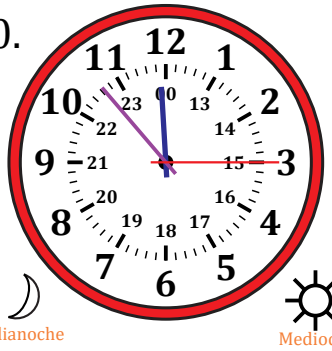

_____

11.
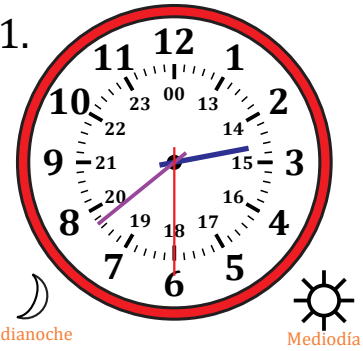

_____

12.
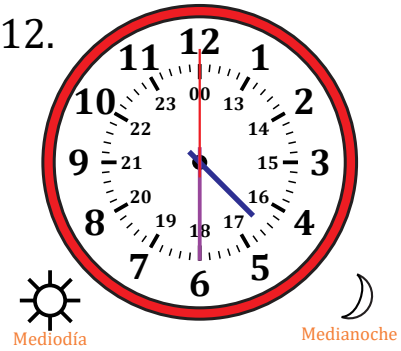

_____

Leer la Hora en Relojes Analógicos (A) Respuestas

Nombre: _____ Fecha: _____

Lea cada hora y escríbala en el espacio debajo del reloj.

1. 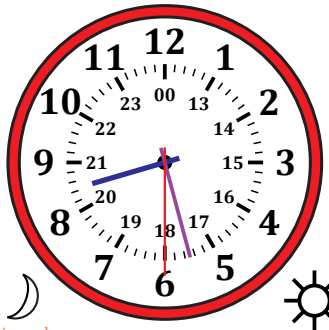

08:27:30

2. 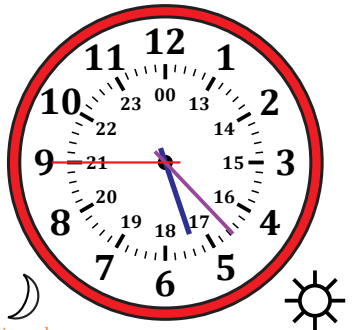

05:22:45

3. 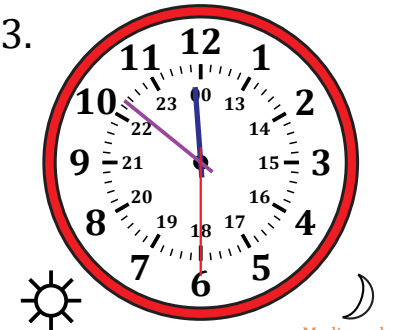

23:51:30

4. 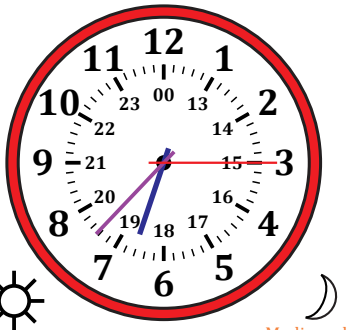

18:37:15

5. 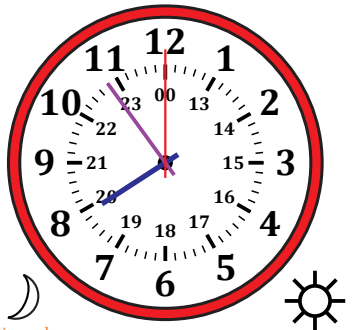

07:54:00

6. 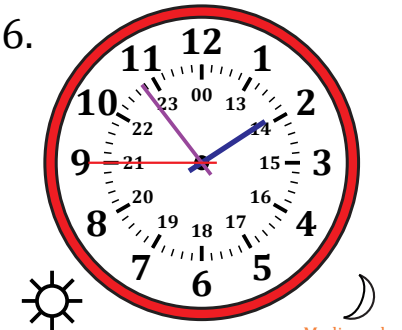

13:53:45

7. 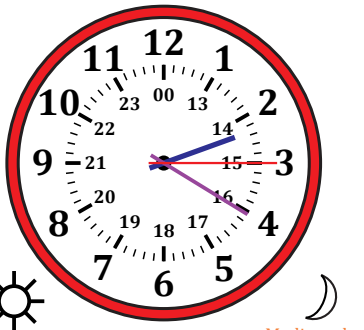

14:20:15

8. 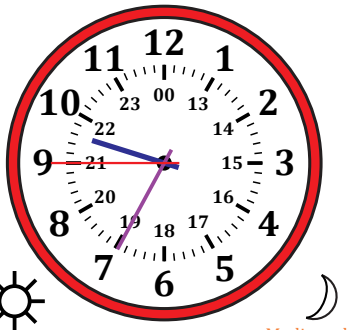

21:34:45

9. 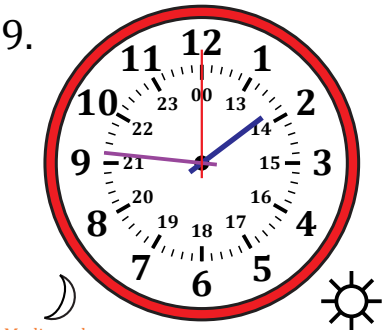

01:46:00

10. 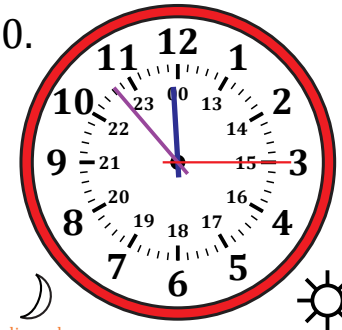

11:53:15

11. 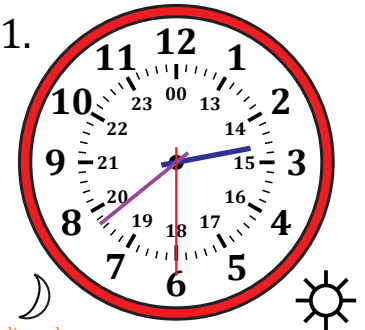

02:38:30

12. 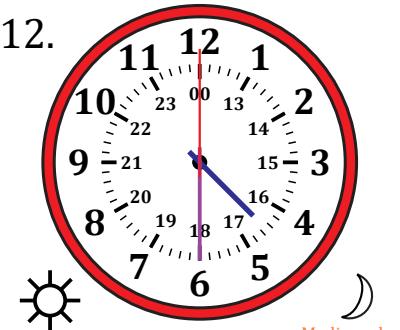

16:30:00

Leer la Hora en Relojes Analógicos (B)

Nombre: _____ Fecha: _____

Lea cada hora y escríbala en el espacio debajo del reloj.

1.
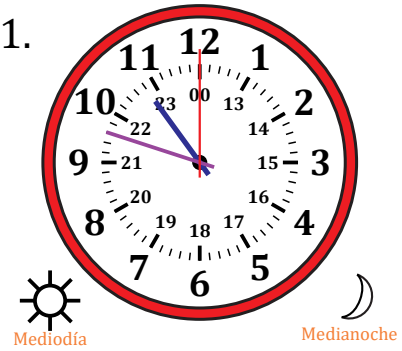

_____

2.
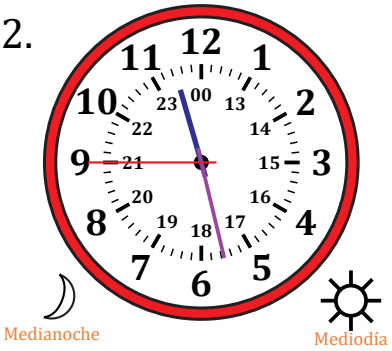

_____

3.
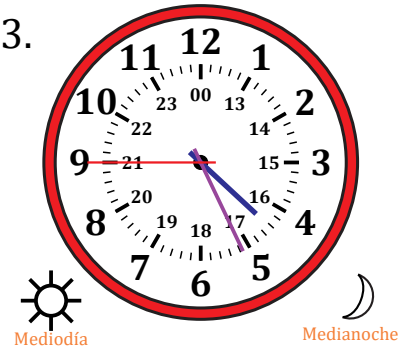

_____

4.
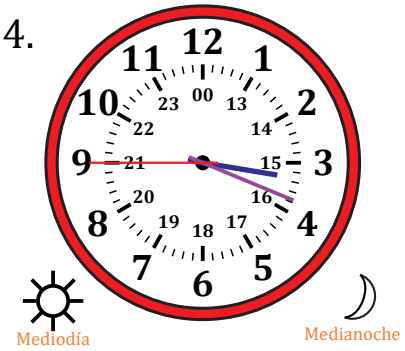

_____

5.
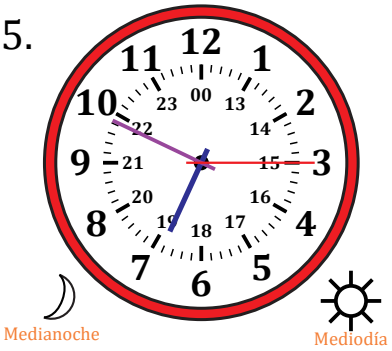

_____

6.
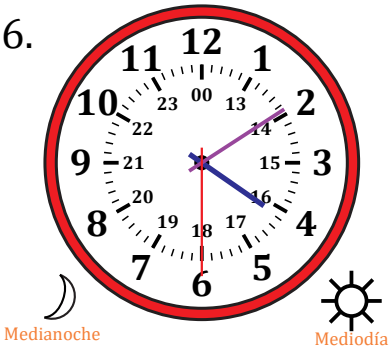

_____

7.
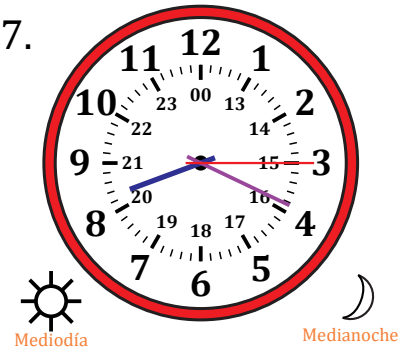

_____

8.
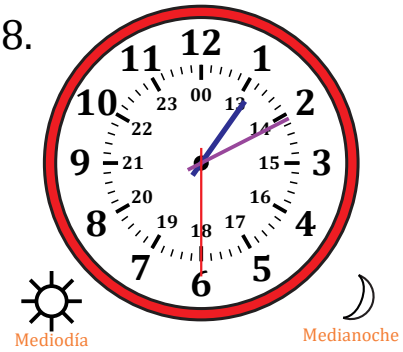

_____

9.
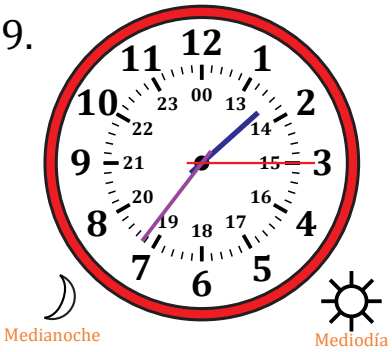

_____

10.
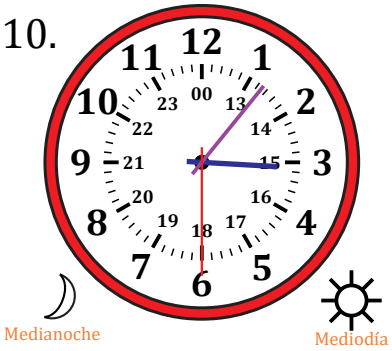

_____

11.
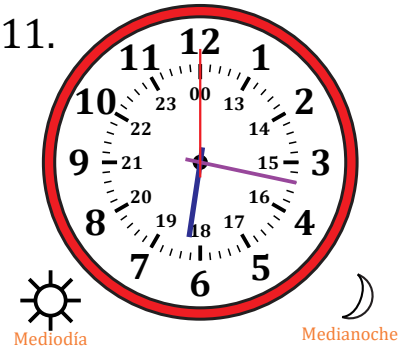

_____

12.
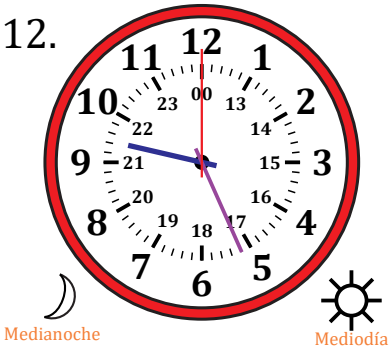

_____

Leer la Hora en Relojes Analógicos (B) Respuestas

Nombre: _____ Fecha: _____

Lea cada hora y escríbala en el espacio debajo del reloj.

1.
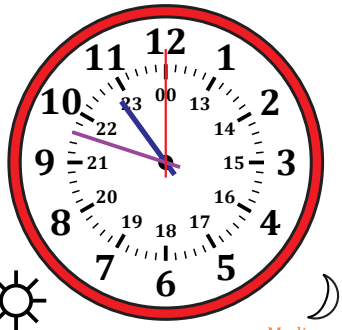

22:48:00

2.
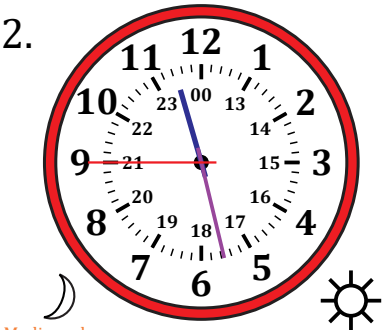

11:27:45

3.
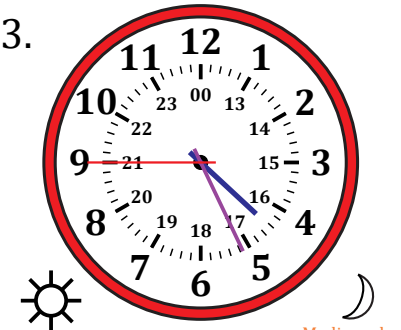

16:25:45

4.
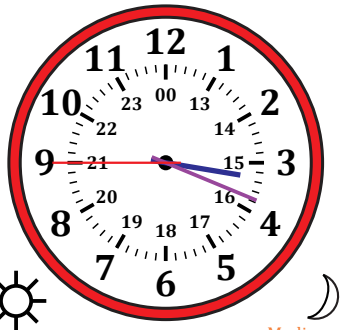

15:18:45

5.
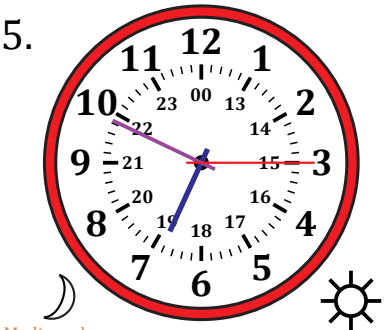

06:49:15

6.
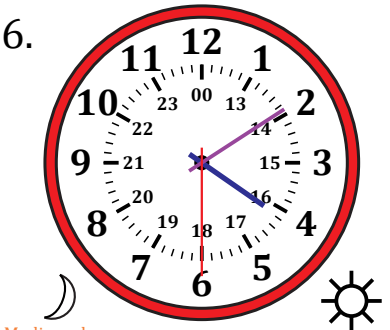

04:09:30

7.
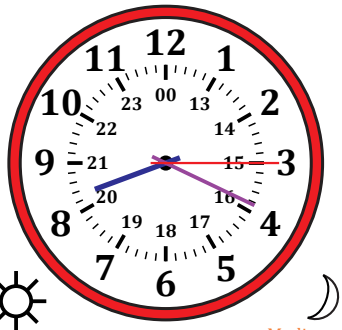

20:19:15

8.
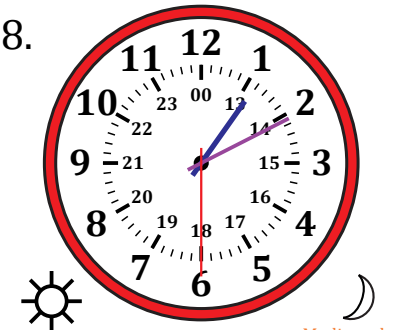

13:10:30

9.
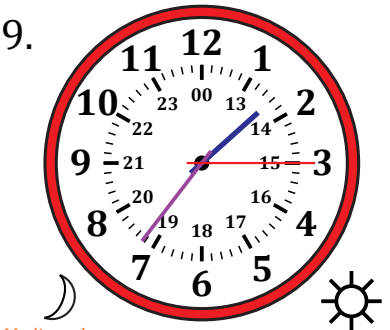

01:36:15

10.
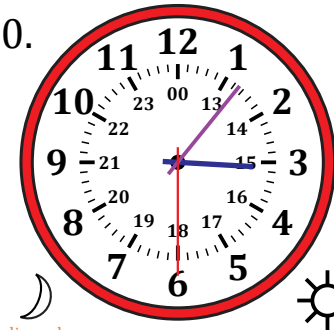

03:06:30

11.
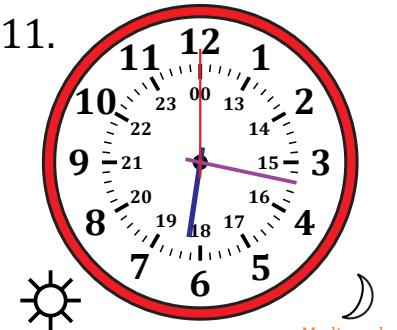

18:17:00

12.
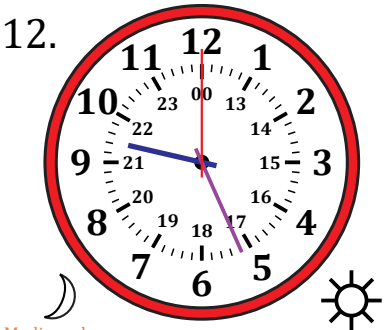

09:26:00

Leer la Hora en Relojes Analógicos (C)

Nombre: _____ Fecha: _____

Lea cada hora y escríbala en el espacio debajo del reloj.

1.
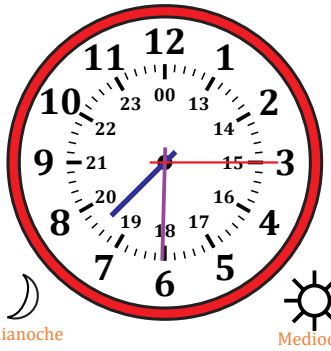

_____

2.
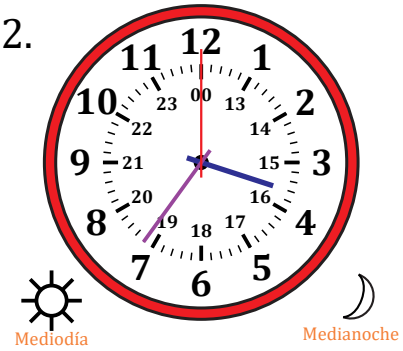

_____

3.
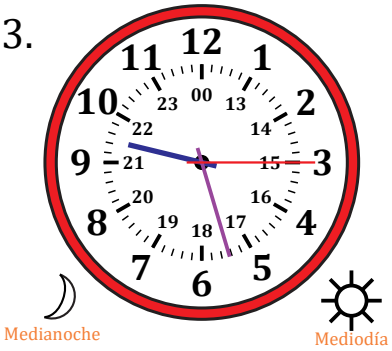

_____

4.
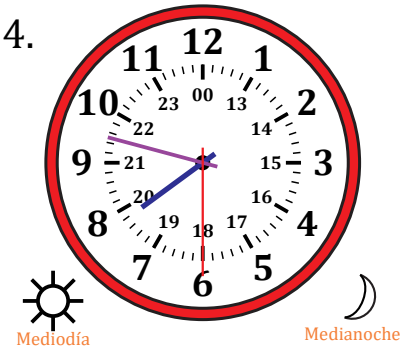

_____

5.
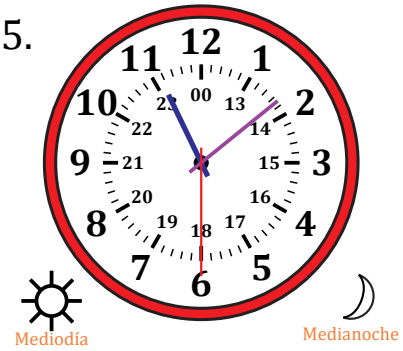

_____

6.
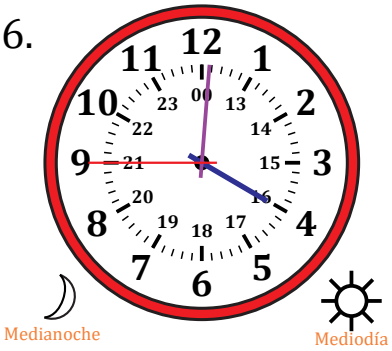

_____

7.
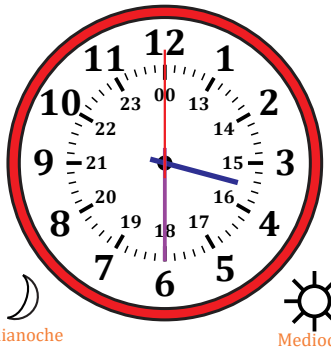

_____

8.
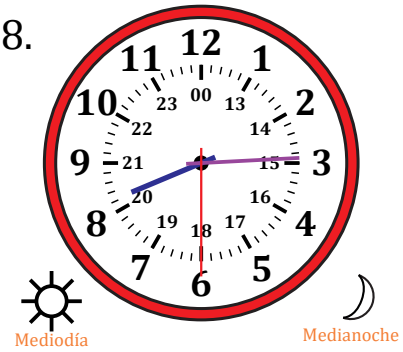

_____

9.
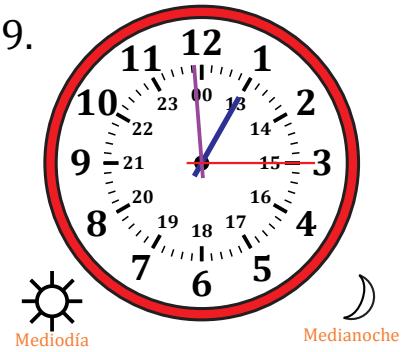

_____

10.
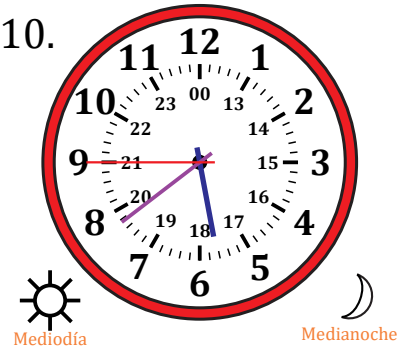

_____

11.
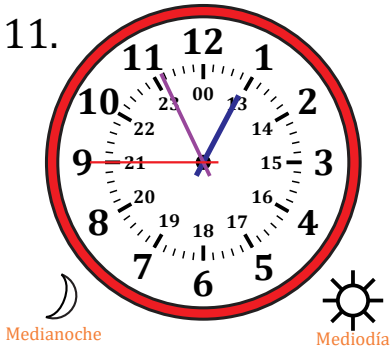

_____

12.
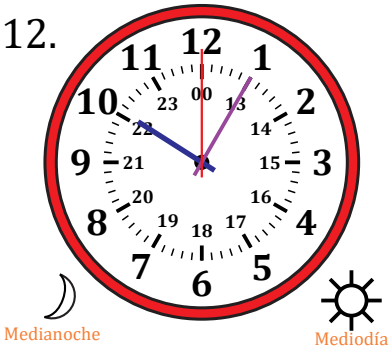

_____

Leer la Hora en Relojes Analógicos (C) Respuestas

Nombre: _____ Fecha: _____

Lea cada hora y escríbala en el espacio debajo del reloj.

1. 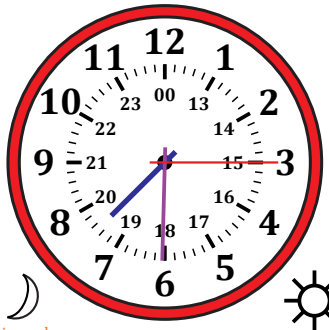

07:30:15

2. 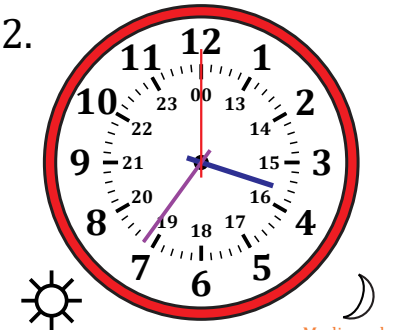

15:36:00

3. 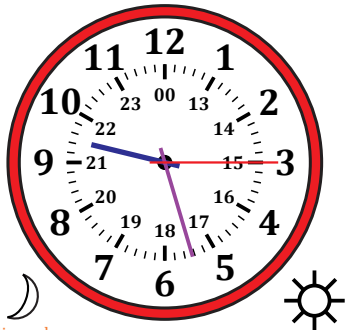

09:27:15

4. 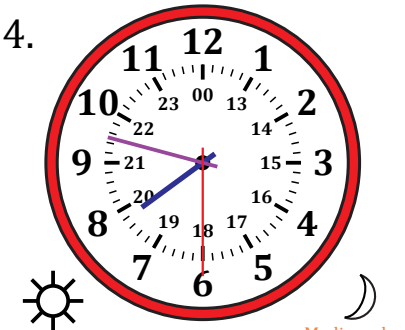

19:47:30

5. 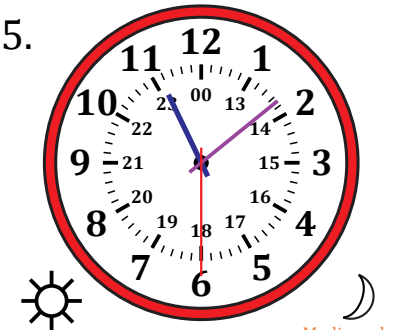

23:08:30

6. 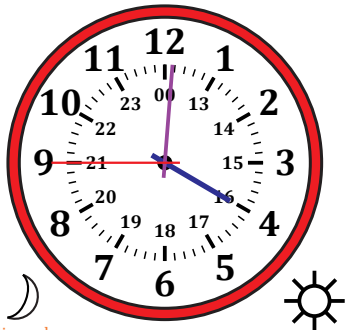

04:00:45

7. 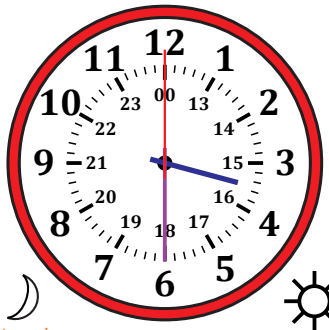

03:30:00

8. 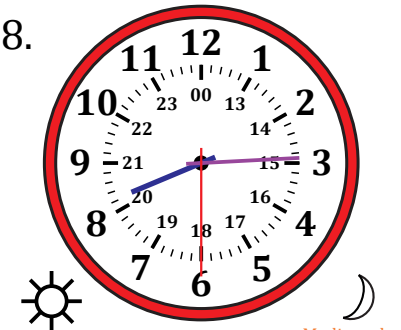

20:14:30

9. 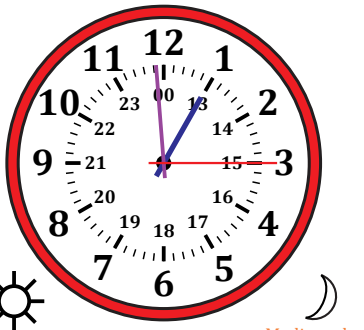

12:59:15

10. 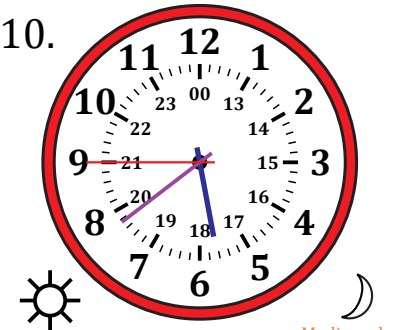

17:38:45

11. 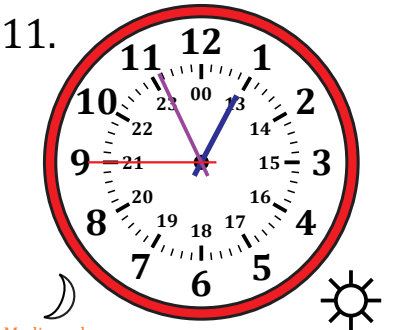

00:55:45

12. 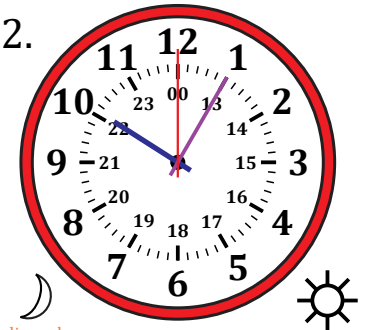

10:05:00

Leer la Hora en Relojes Analógicos (D)

Nombre: _____ Fecha: _____

Lea cada hora y escríbala en el espacio debajo del reloj.

1.
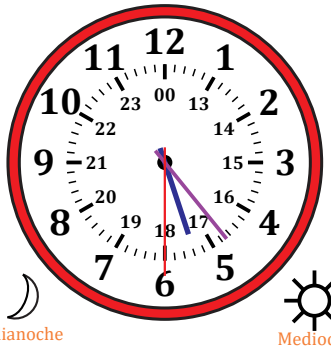

_____

2.
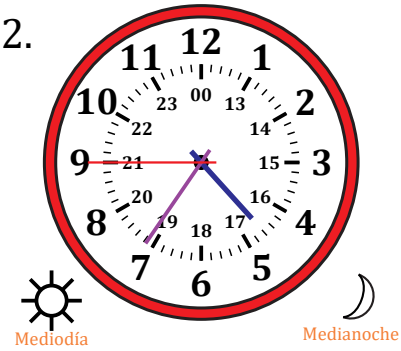

_____

3.
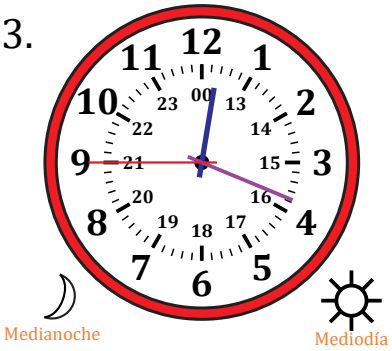

_____

4.
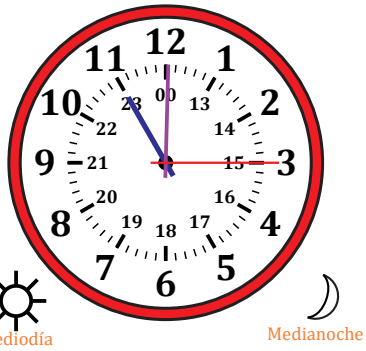

_____

5.
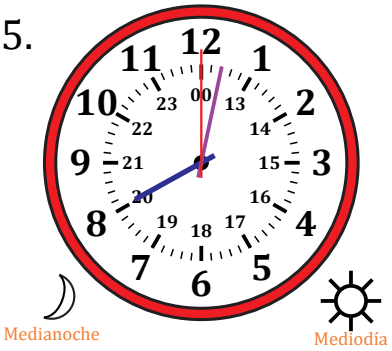

_____

6.
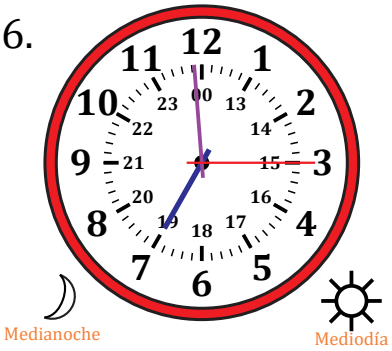

_____

7.
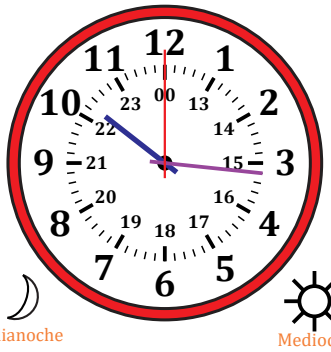

_____

8.
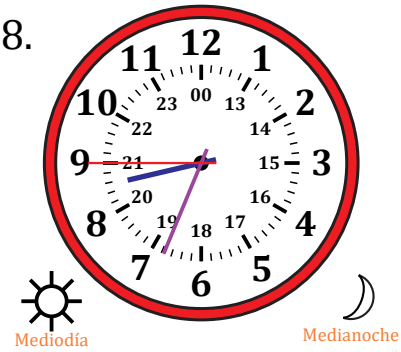

_____

9.
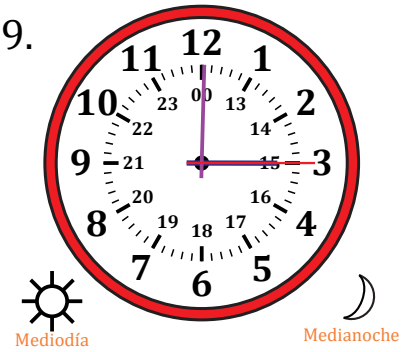

_____

10.
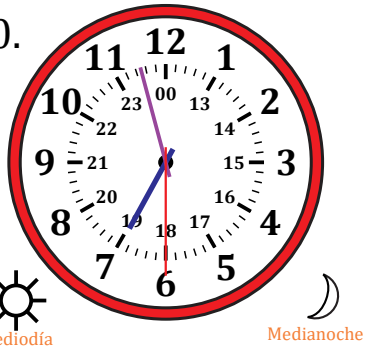

_____

11.
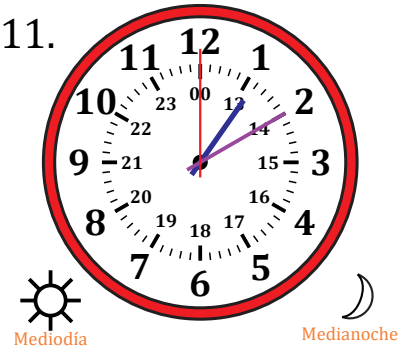

_____

12.
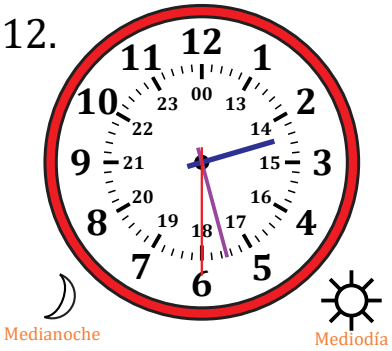

_____

Leer la Hora en Relojes Analógicos (D) Respuestas

Nombre: _____ Fecha: _____

Lea cada hora y escríbala en el espacio debajo del reloj.

1.
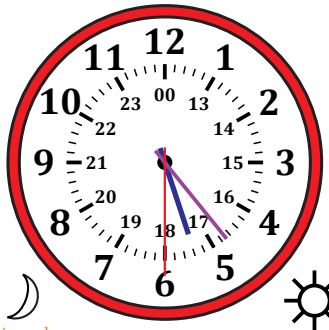

05:23:30

2.
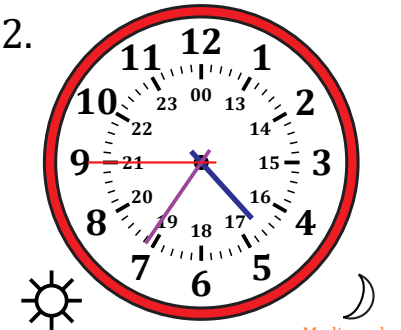

16:35:45

3.
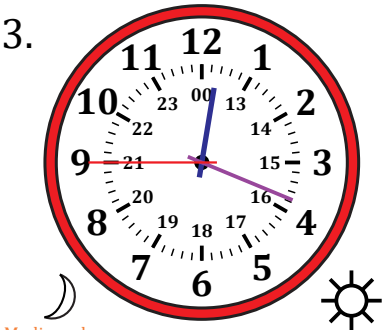

00:18:45

4.
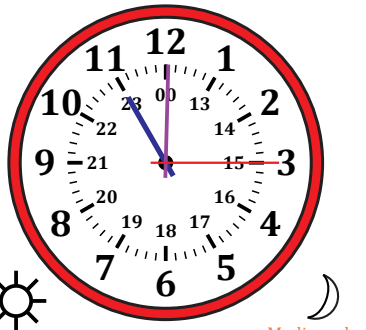

23:00:15

5.
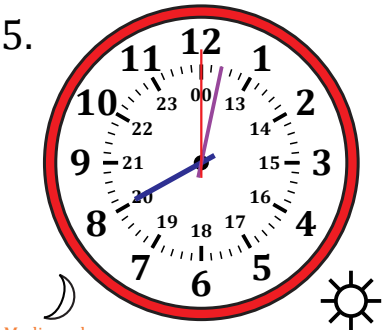

08:02:00

6.
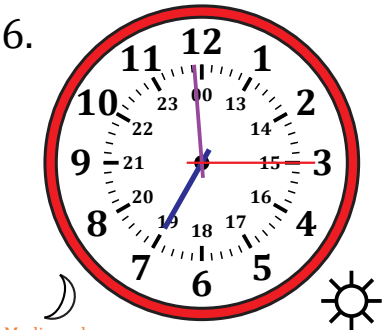

06:59:15

7.
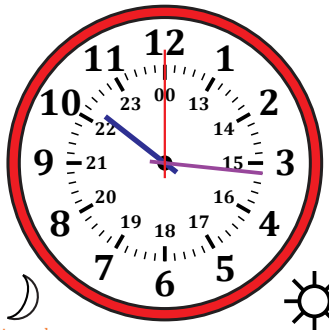

10:16:00

8.
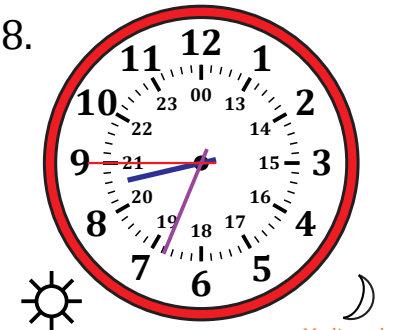

20:33:45

9.
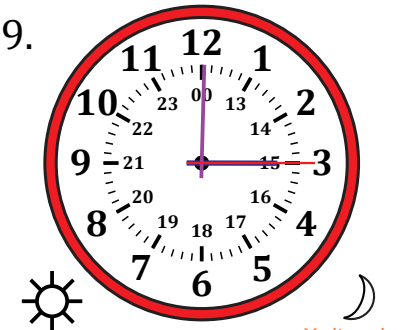

15:00:15

10.
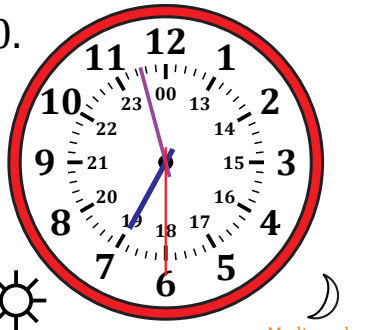

18:57:30

11.
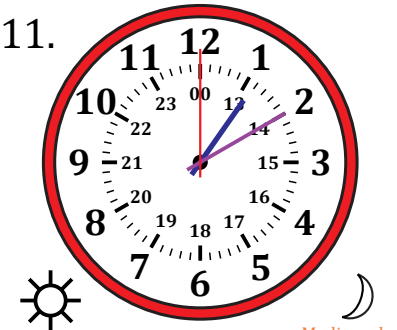

13:10:00

12.
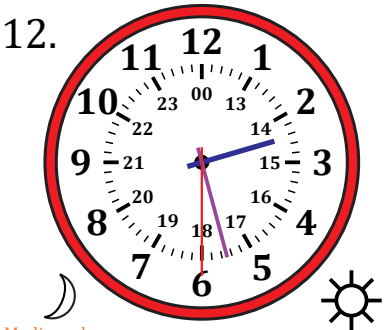

02:27:30

Leer la Hora en Relojes Analógicos (E)

Nombre: _____ Fecha: _____

Lea cada hora y escríbala en el espacio debajo del reloj.

1.
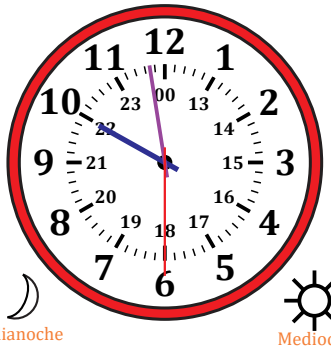

_____

2.
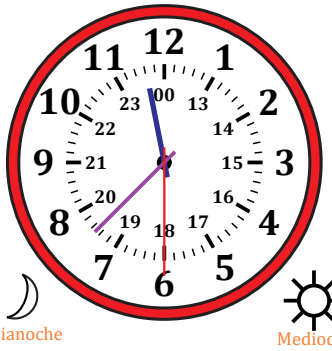

_____

3.
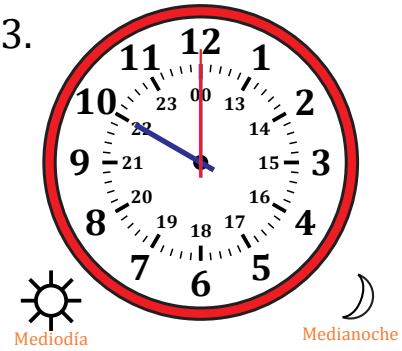

_____

4.
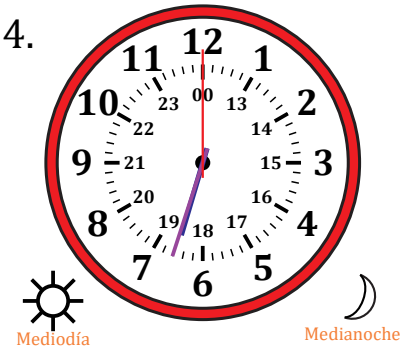

_____

5.
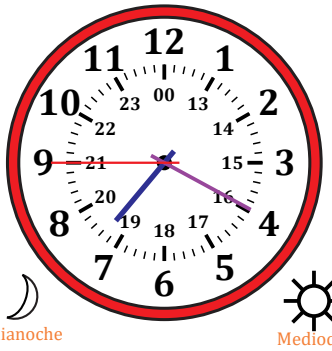

_____

6.
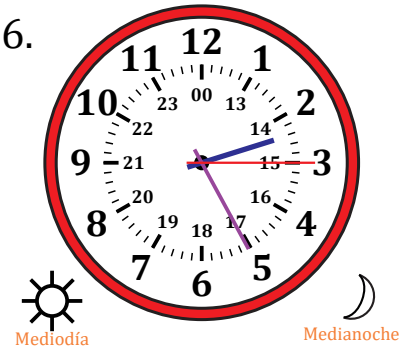

_____

7.
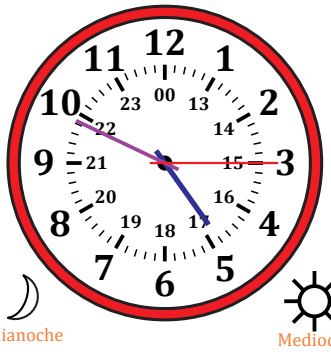

_____

8.
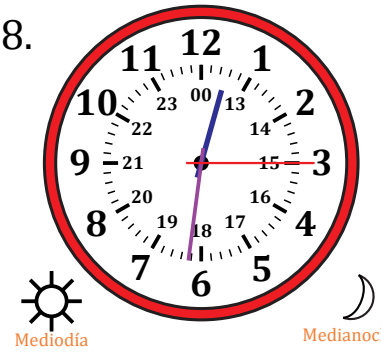

_____

9.
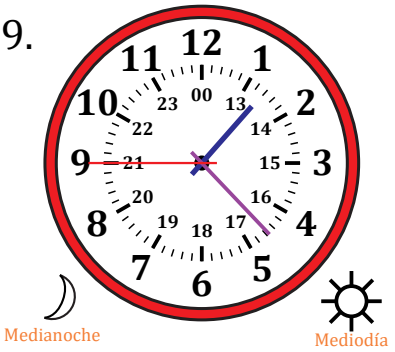

_____

10.
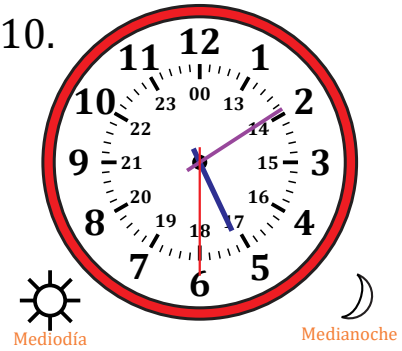

_____

11.
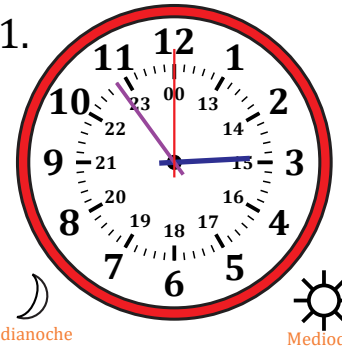

_____

12.
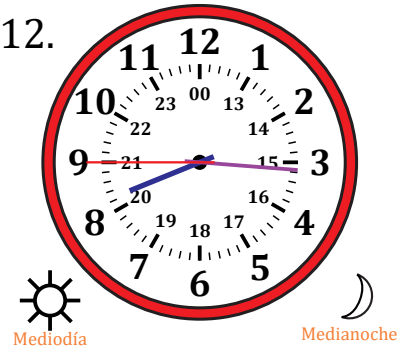

_____

Leer la Hora en Relojes Analógicos (E) Respuestas

Nombre: _____ Fecha: _____

Lea cada hora y escríbala en el espacio debajo del reloj.

1.
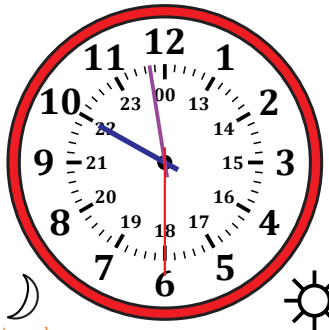

09:58:30

2.
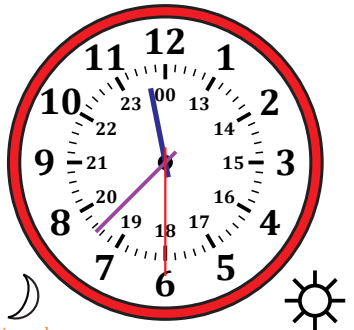

11:37:30

3.
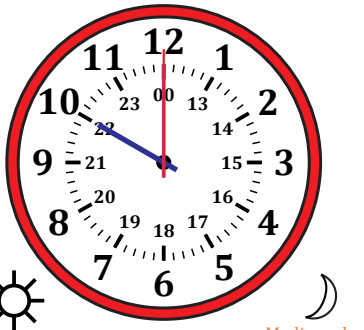

22:00:00

4.
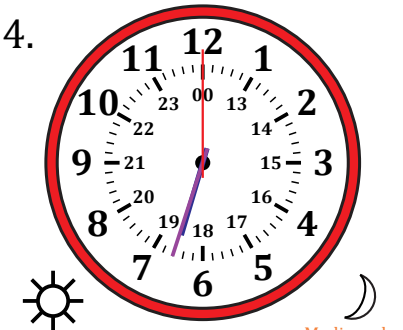

18:33:00

5.
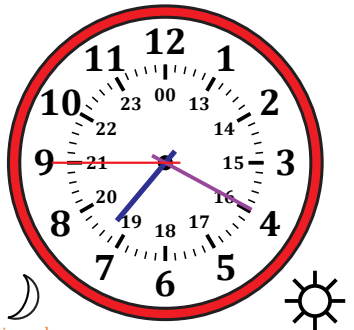

07:19:45

6.
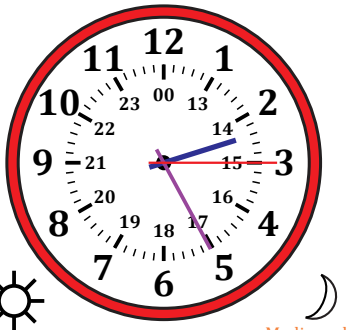

14:25:15

7.
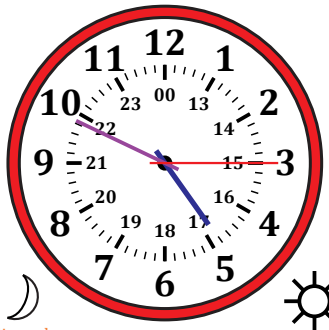

04:49:15

8.
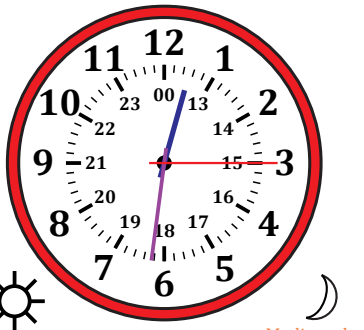

12:31:15

9.
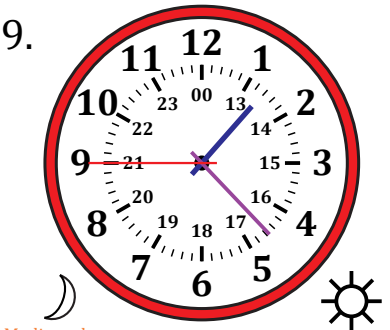

01:22:45

10.
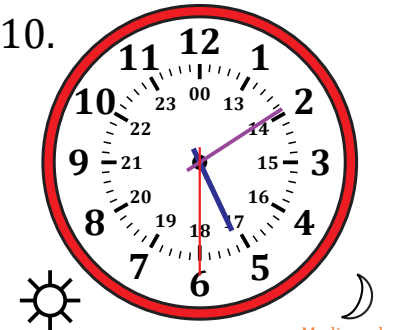

17:09:30

11.
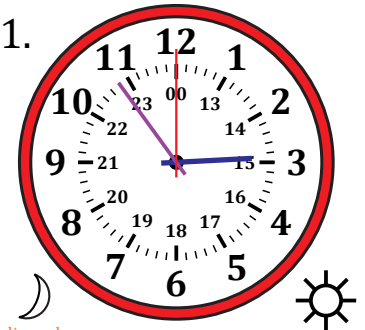

02:54:00

12.
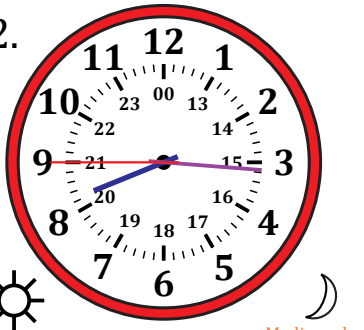

20:15:45

Leer la Hora en Relojes Analógicos (F)

Nombre: _____ Fecha: _____

Lea cada hora y escríbala en el espacio debajo del reloj.

1.
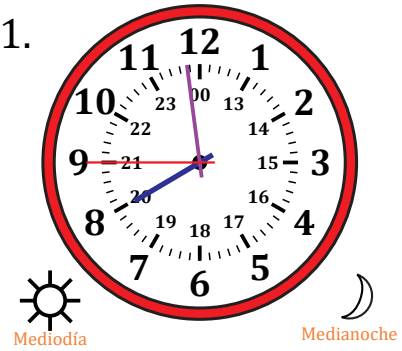

_____

2.
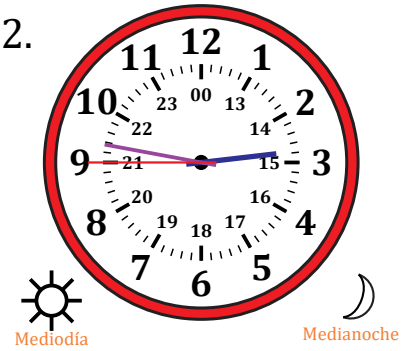

_____

3.
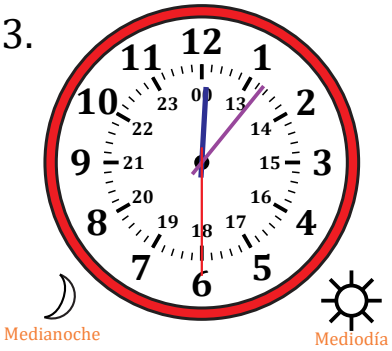

_____

4.
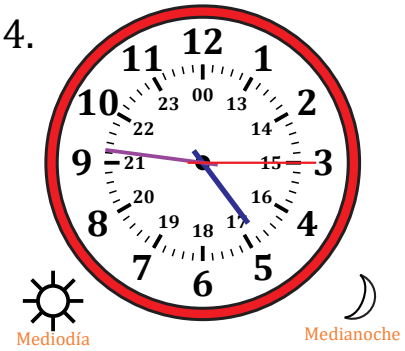

_____

5.
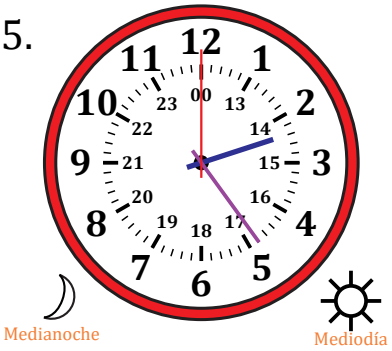

_____

6.
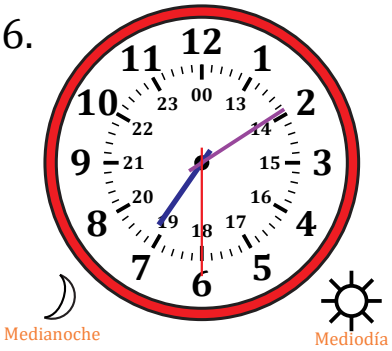

_____

7.
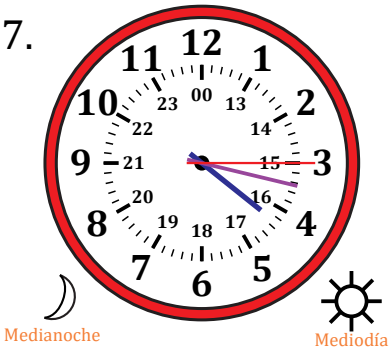

_____

8.
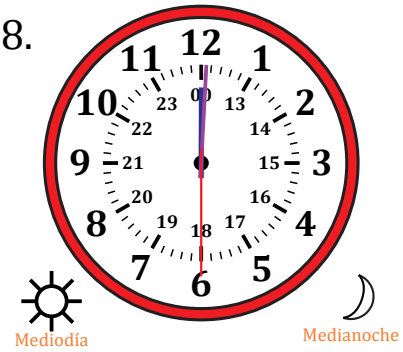

_____

9.
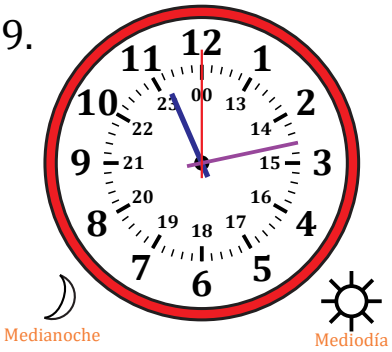

_____

10.
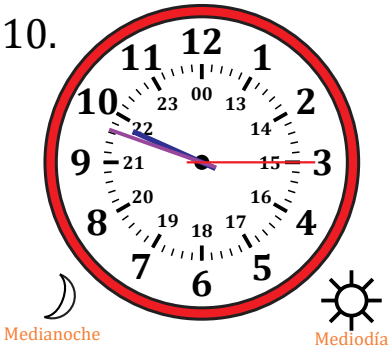

_____

11.
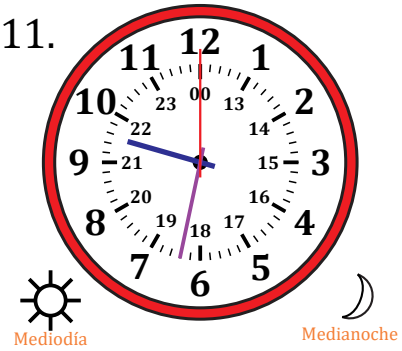

_____

12.
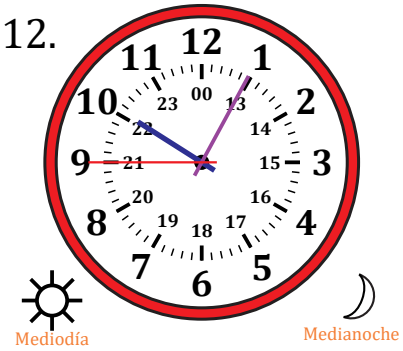

_____

Leer la Hora en Relojes Analógicos (F) Respuestas

Nombre: _____ Fecha: _____

Lea cada hora y escríbala en el espacio debajo del reloj.

1.
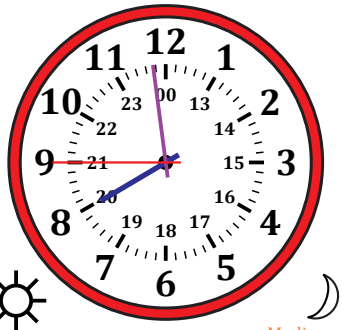

19:58:45

2.
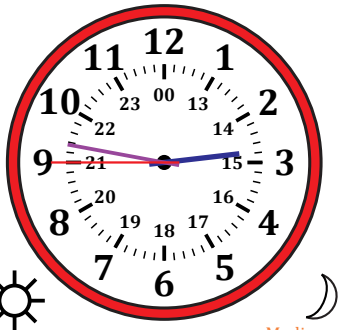

14:46:45

3.
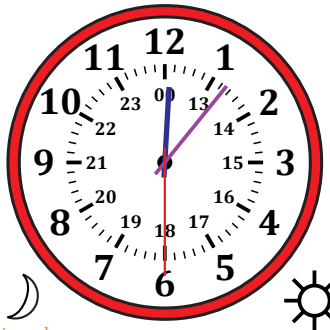

00:06:30

4.
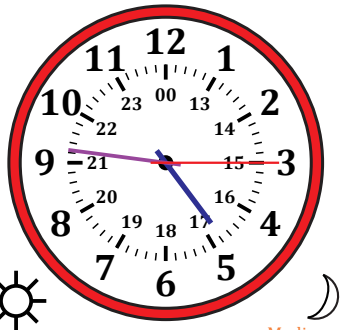

16:46:15

5.
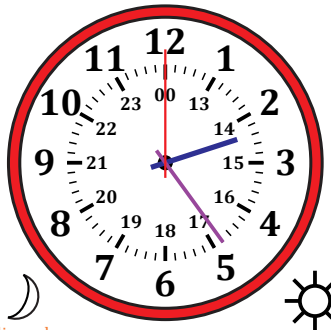

02:24:00

6.
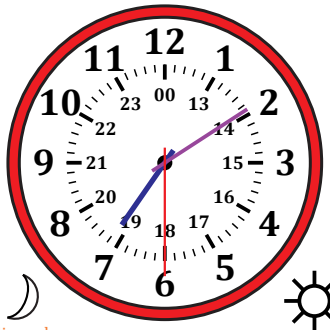

07:09:30

7.
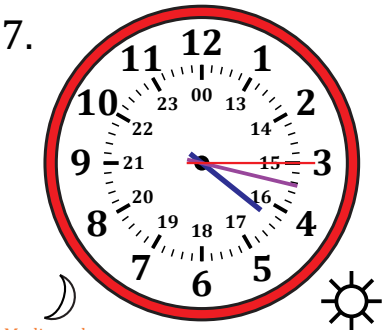

04:17:15

8.
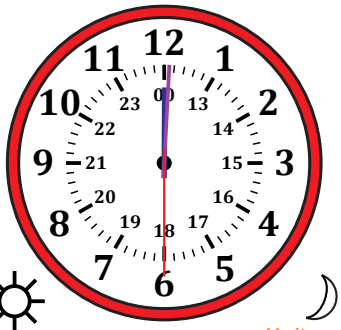

12:00:30

9.
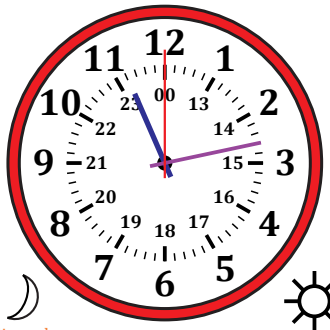

11:13:00

10.
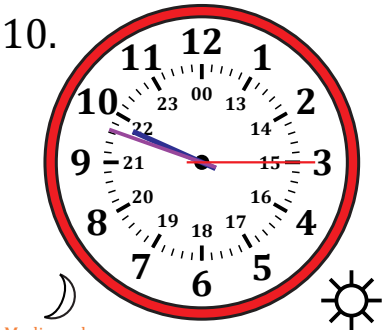

09:48:15

11.
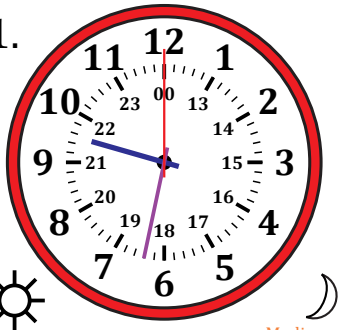

21:32:00

12.
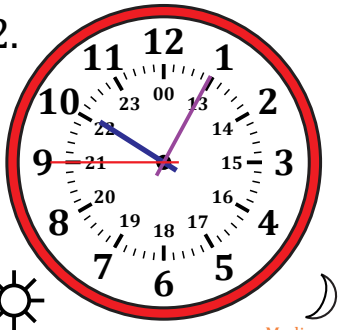

22:04:45

Leer la Hora en Relojes Analógicos (G)

Nombre: _____ Fecha: _____

Lea cada hora y escríbala en el espacio debajo del reloj.

1.
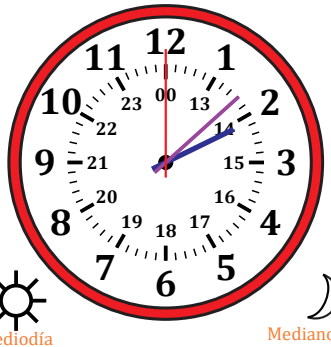

_____

2.
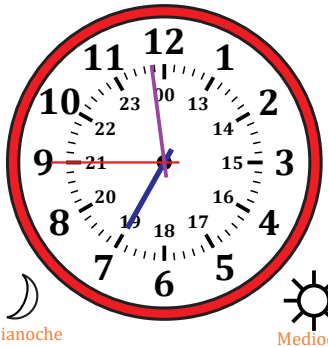

_____

3.
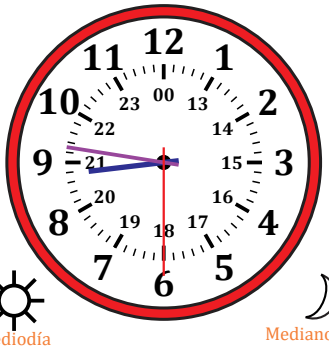

_____

4.
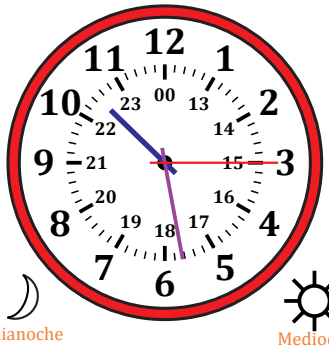

_____

5.
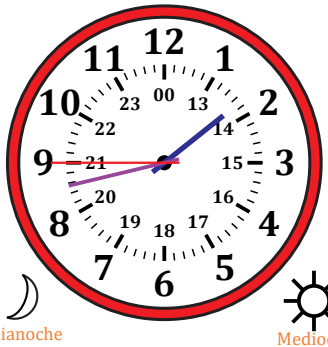

_____

6.
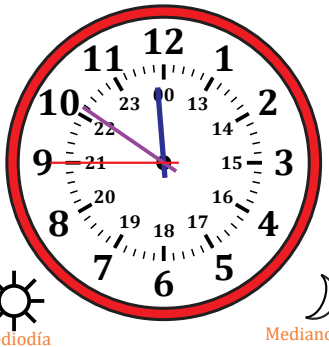

_____

7.
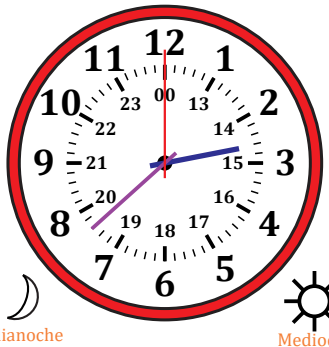

_____

8.
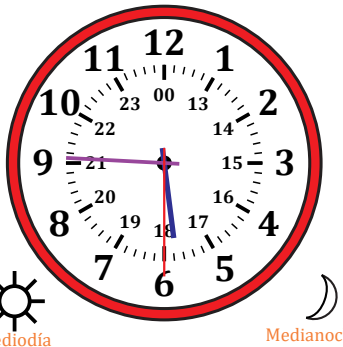

_____

9.
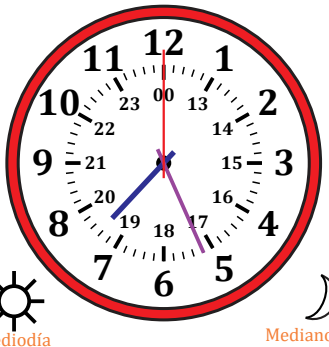

_____

10.
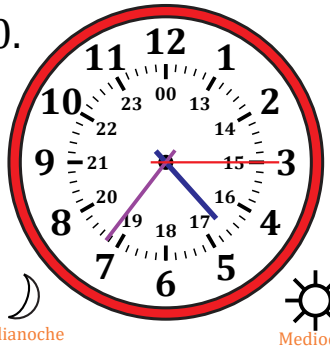

_____

11.
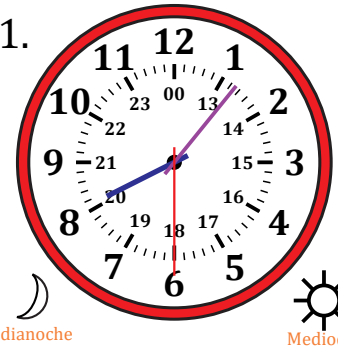

_____

12.
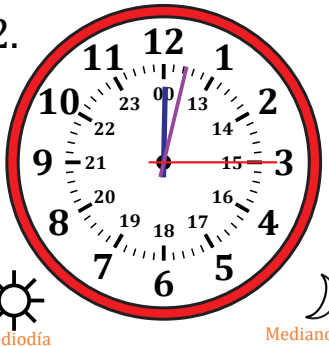

_____

Leer la Hora en Relojes Analógicos (G) Respuestas

Nombre: _____ Fecha: _____

Lea cada hora y escríbala en el espacio debajo del reloj.

1.
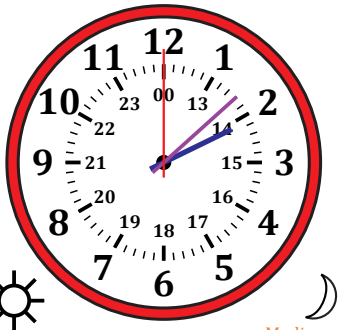

14:08:00

2.
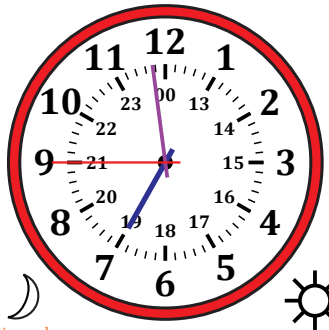

06:58:45

3.
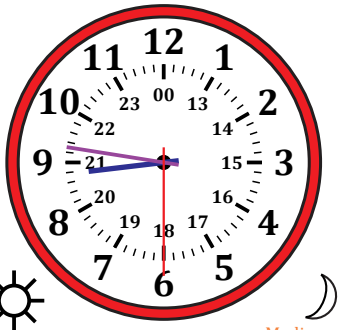

20:46:30

4.
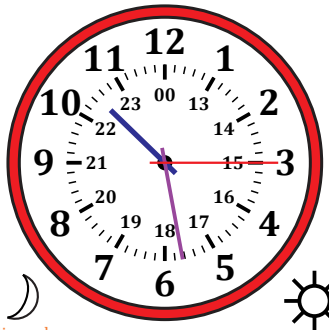

10:28:15

5.
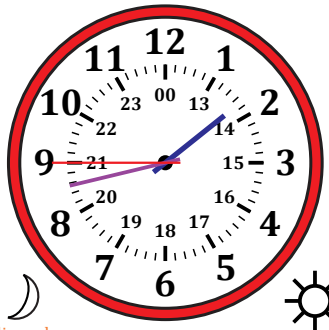

01:42:45

6.
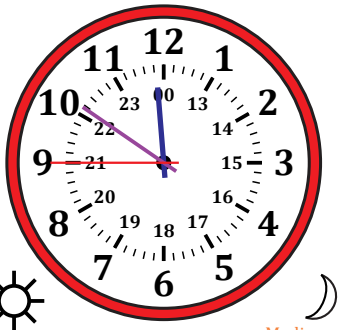

23:50:45

7.
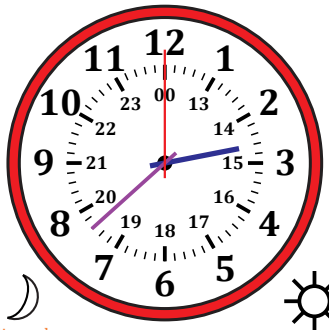

02:38:00

8.
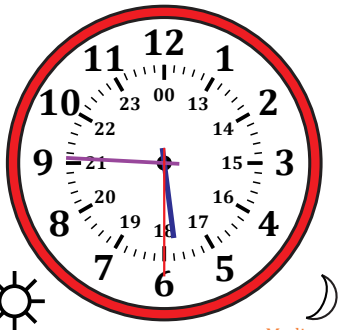

17:45:30

9.
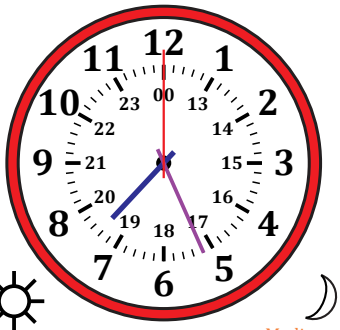

19:26:00

10.
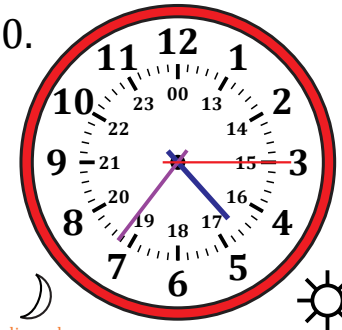

04:36:15

11.
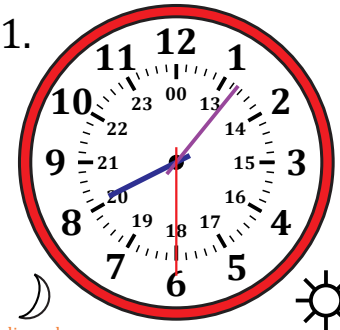

08:06:30

12.
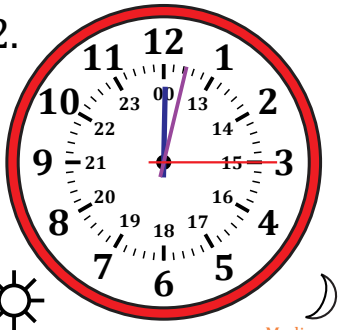

12:02:15

Leer la Hora en Relojes Analógicos (H)

Nombre: _____ Fecha: _____

Lea cada hora y escríbala en el espacio debajo del reloj.

1.
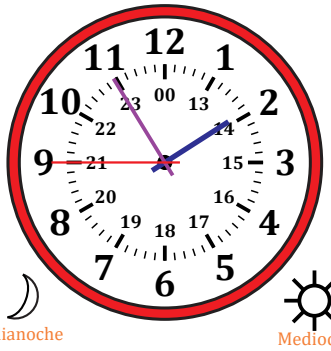

_____

2.
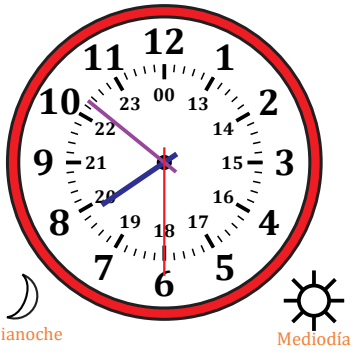

_____

3.
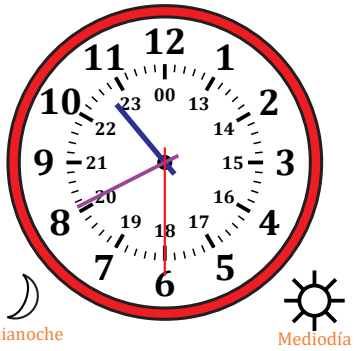

_____

4.
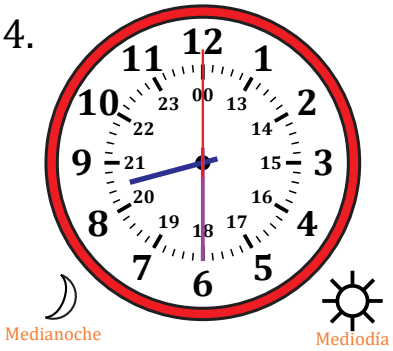

_____

5.
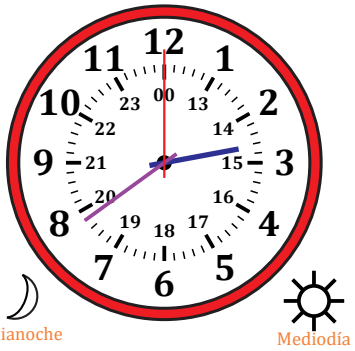

_____

6.
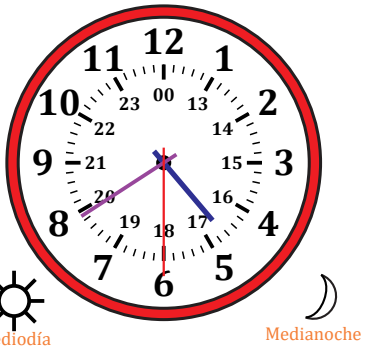

_____

7.
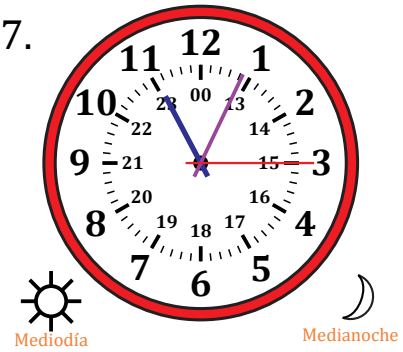

_____

8.
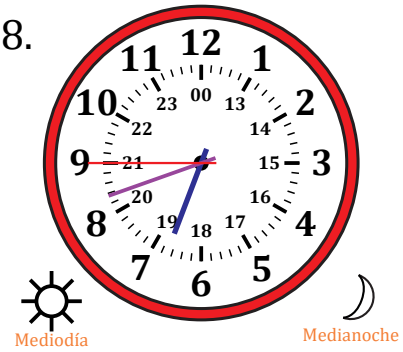

_____

9.
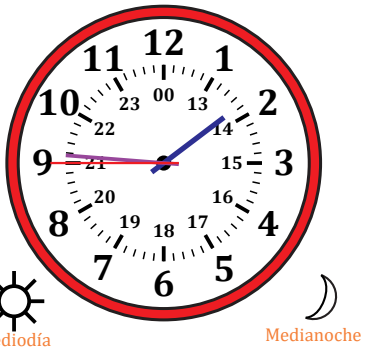

_____

10.
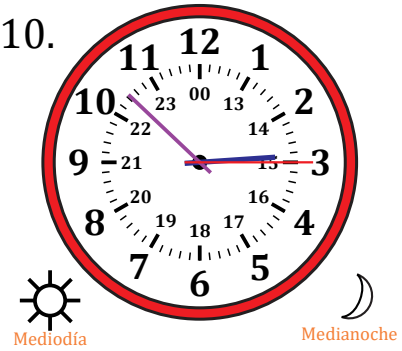

_____

11.
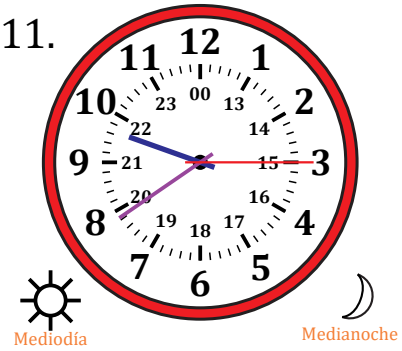

_____

12.
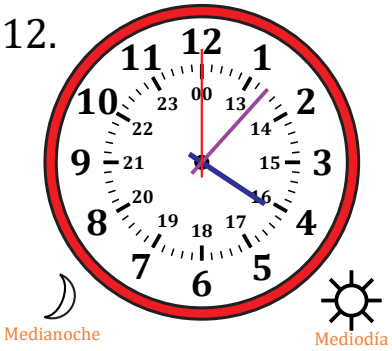

_____

Leer la Hora en Relojes Analógicos (H) Respuestas

Nombre: _____ Fecha: _____

Lea cada hora y escríbala en el espacio debajo del reloj.

1.
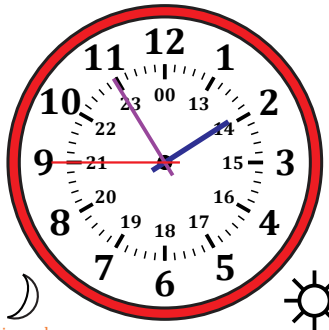

01:54:45

2.
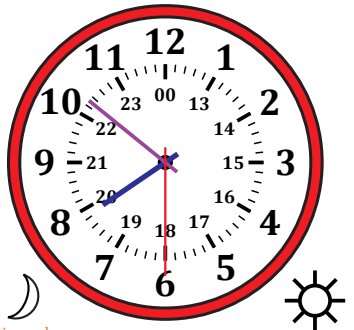

07:51:30

3.
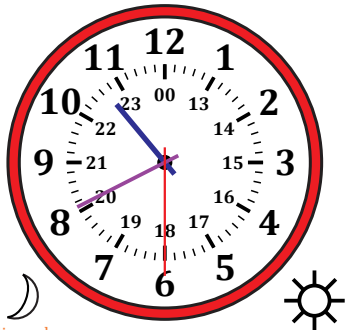

10:40:30

4.
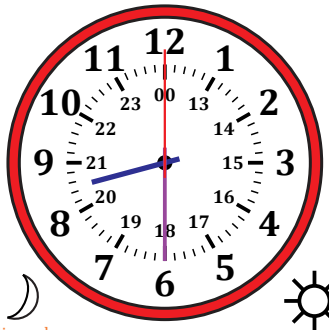

08:30:00

5.
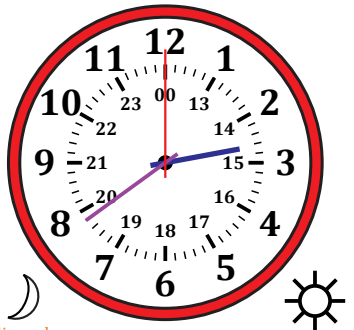

02:39:00

6.
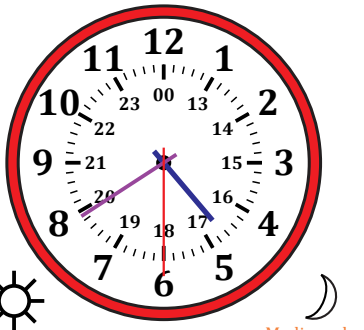

16:39:30

7.
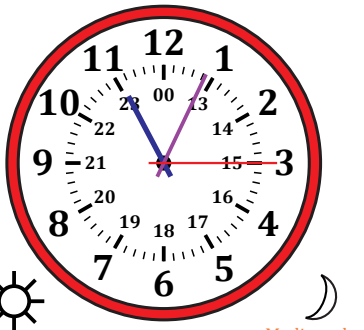

23:04:15

8.
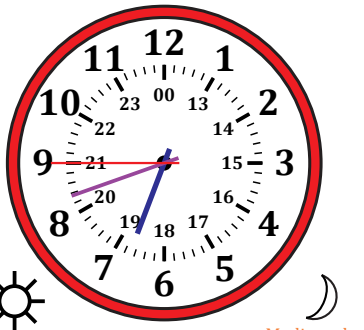

18:41:45

9.
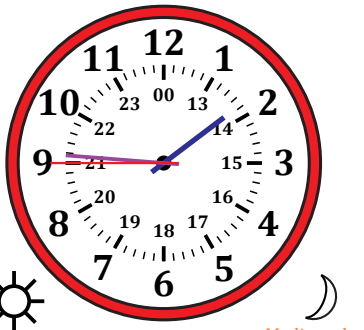

13:45:45

10.
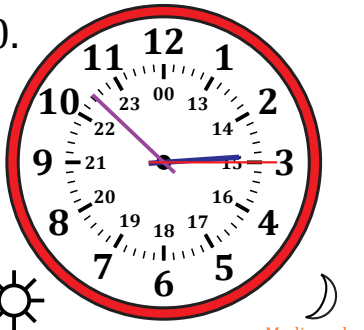

14:52:15

11.
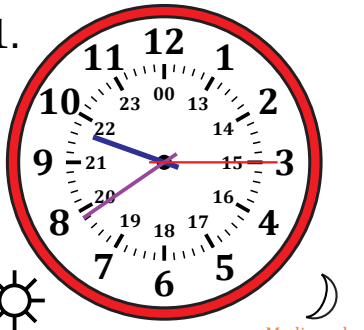

21:39:15

12.
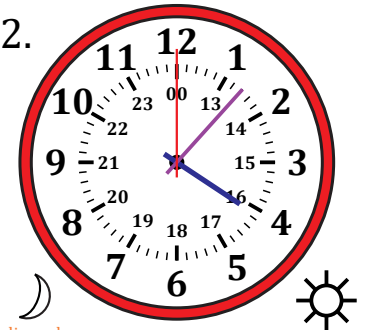

04:07:00

Leer la Hora en Relojes Analógicos (I)

Nombre: _____ Fecha: _____

Lea cada hora y escríbala en el espacio debajo del reloj.

1.
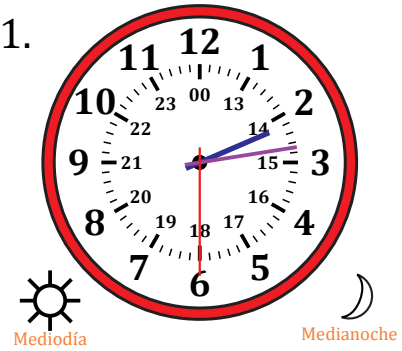

_____

2.
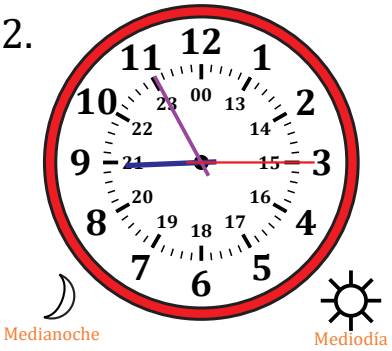

_____

3.
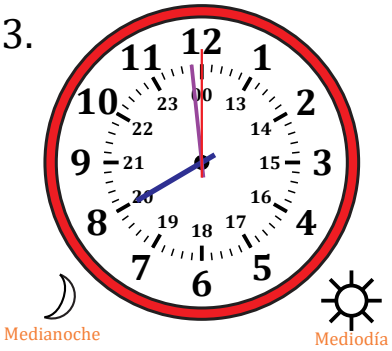

_____

4.
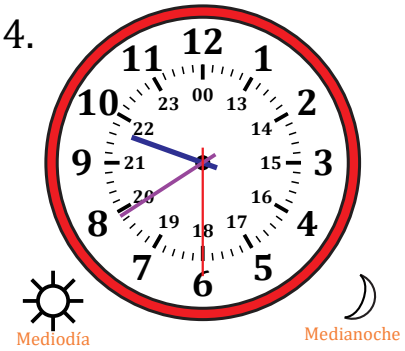

_____

5.
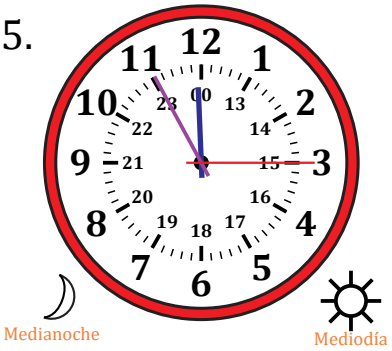

_____

6.
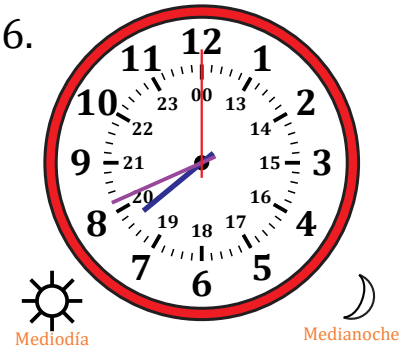

_____

7.
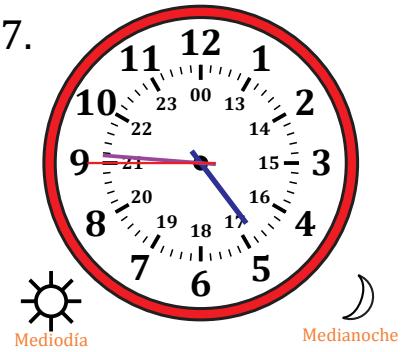

_____

8.
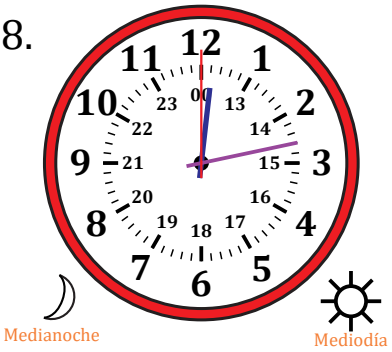

_____

9.
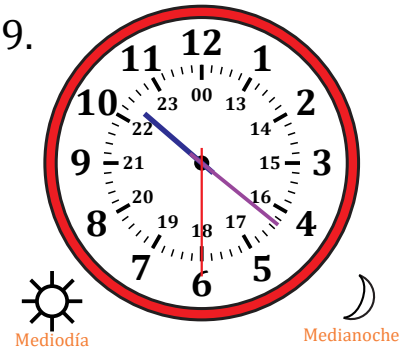

_____

10.
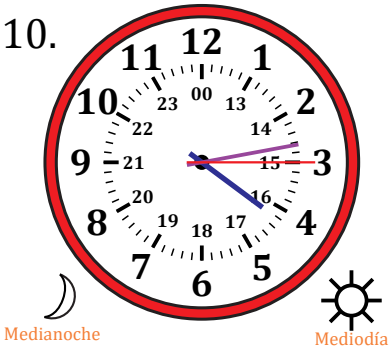

_____

11.
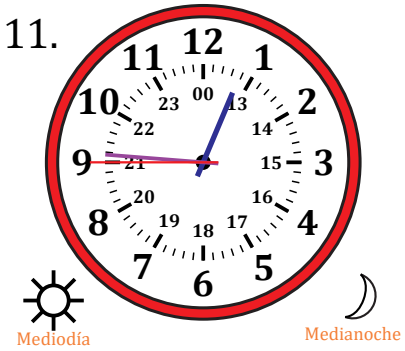

_____

12.
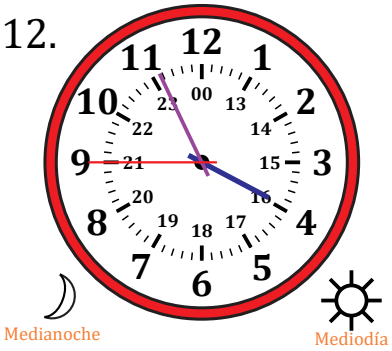

_____

Leer la Hora en Relojes Analógicos (I) Respuestas

Nombre: _____ Fecha: _____

Lea cada hora y escríbala en el espacio debajo del reloj.

1.
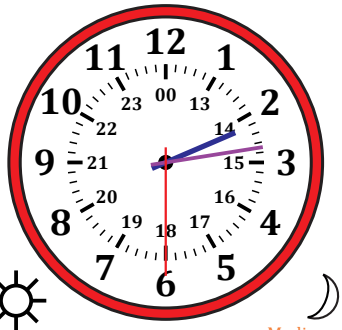

14:13:30

2.
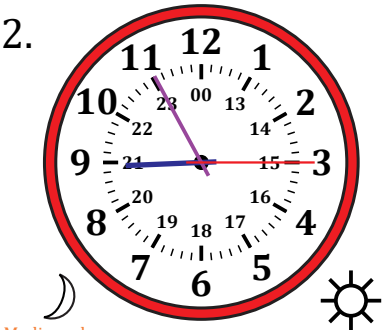

08:55:15

3.
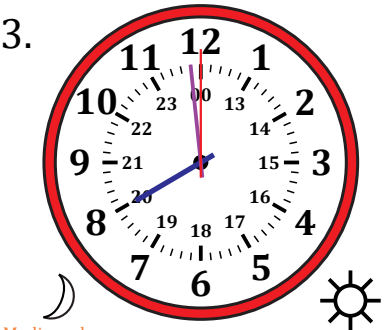

07:59:00

4.
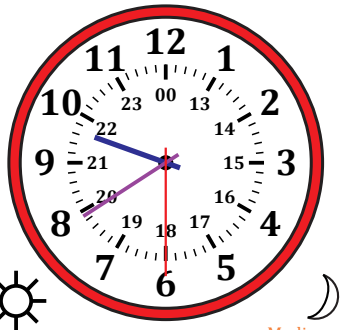

21:39:30

5.
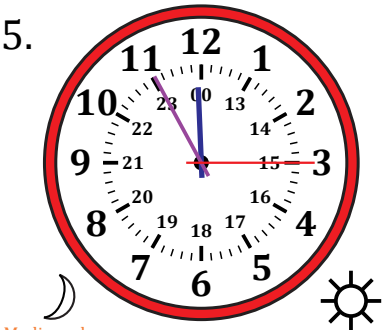

11:55:15

6.
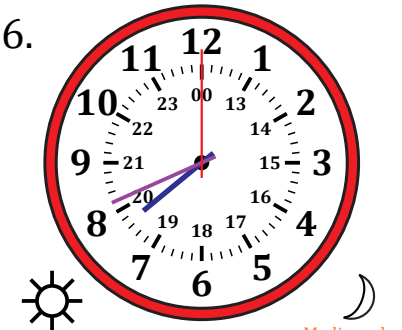

19:41:00

7.
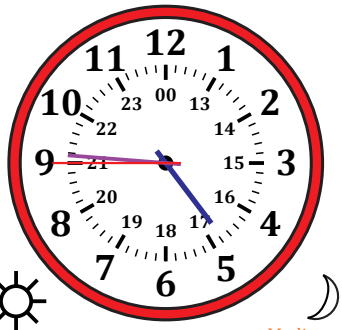

16:45:45

8.
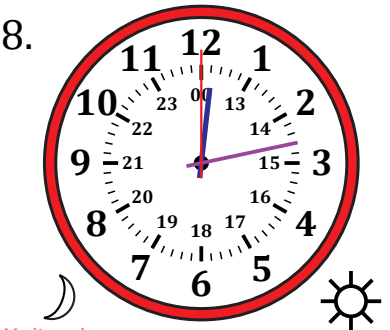

00:13:00

9.
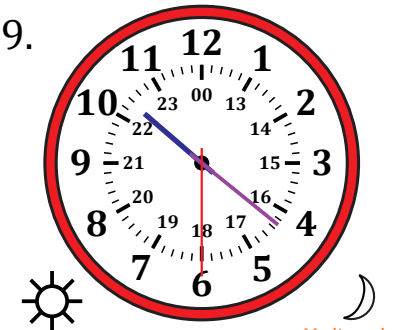

22:21:30

10.
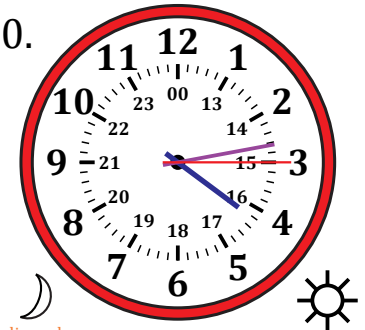

04:13:15

11.
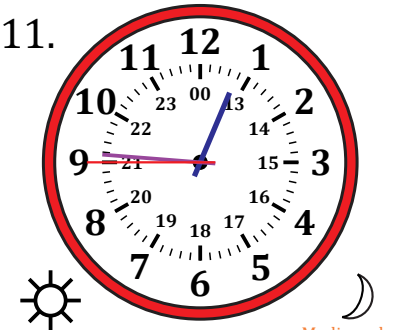

12:45:45

12.
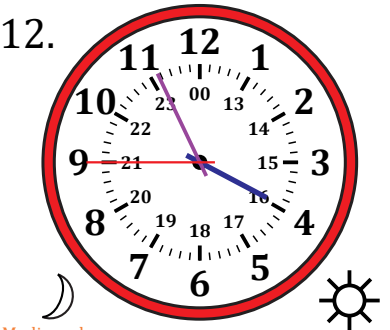

03:55:45

Leer la Hora en Relojes Analógicos (J)

Nombre: _____ Fecha: _____

Lea cada hora y escríbala en el espacio debajo del reloj.

1.
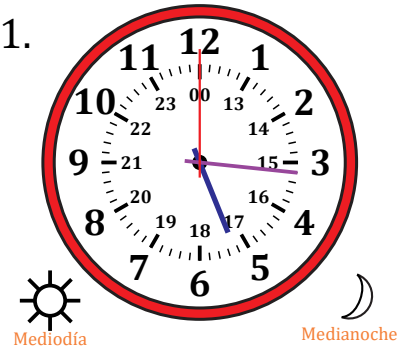

_____

2.
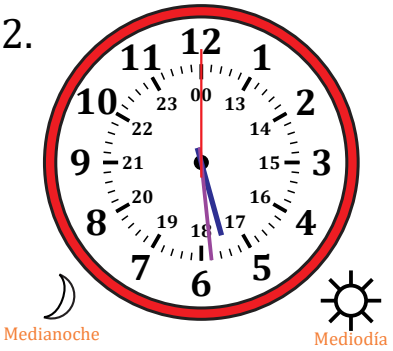

_____

3.
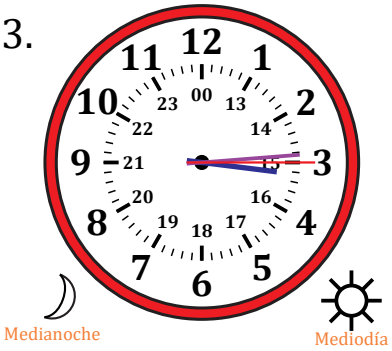

_____

4.
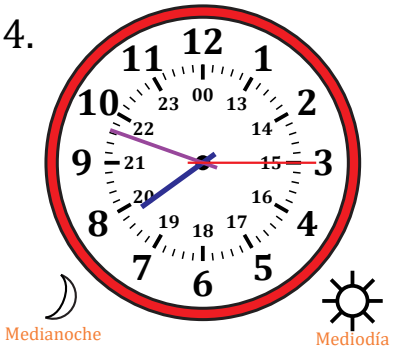

_____

5.
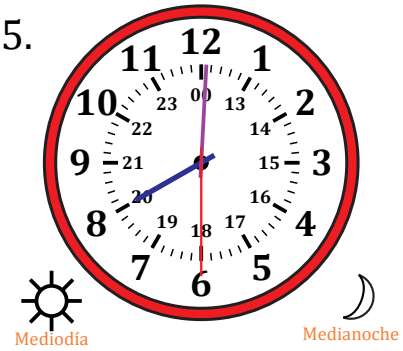

_____

6.
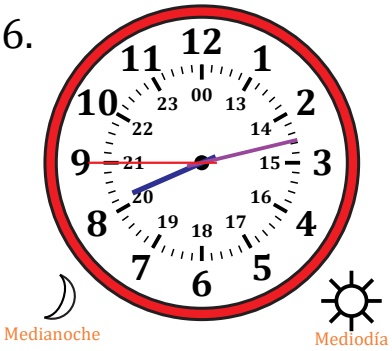

_____

7.
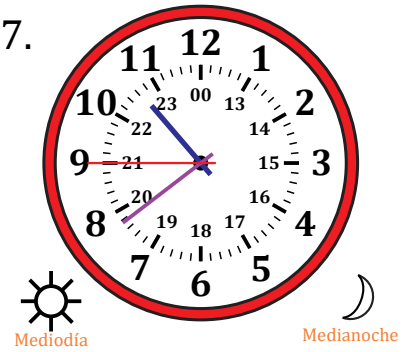

_____

8.
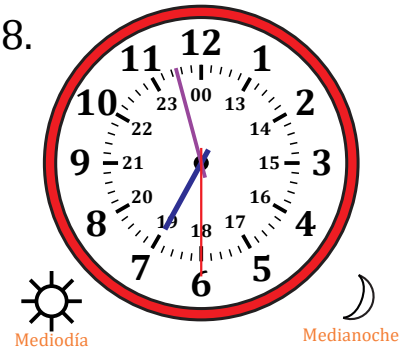

_____

9.
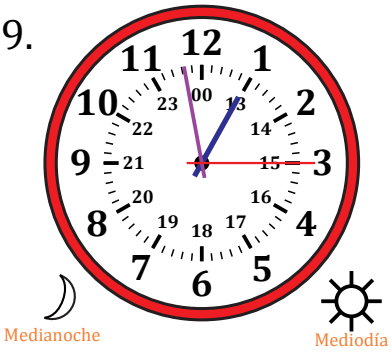

_____

10.
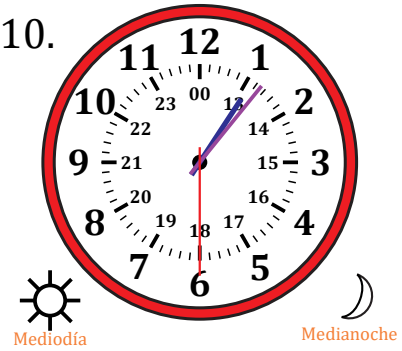

_____

11.
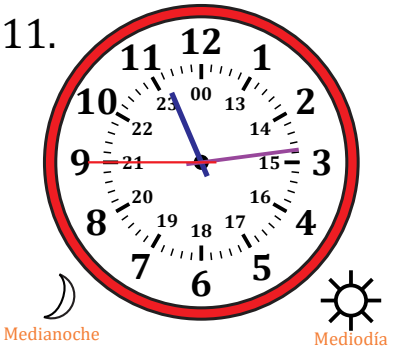

_____

12.
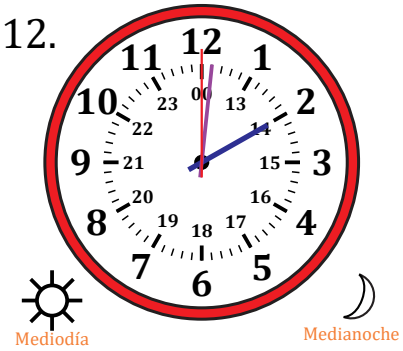

_____

Leer la Hora en Relojes Analógicos (J) Respuestas

Nombre: _____ Fecha: _____

Lea cada hora y escríbala en el espacio debajo del reloj.

1.
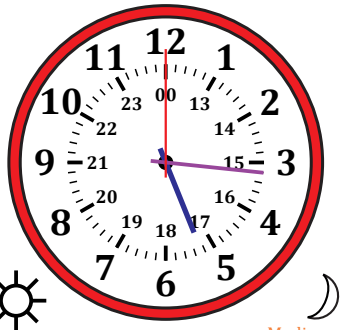

17:16:00

2.
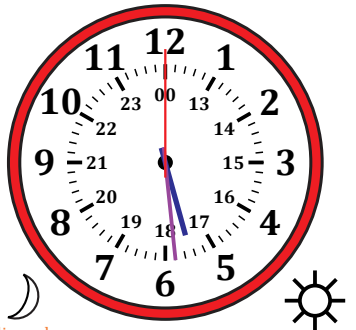

05:29:00

3.
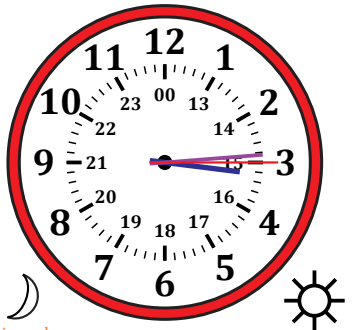

03:14:15

4.
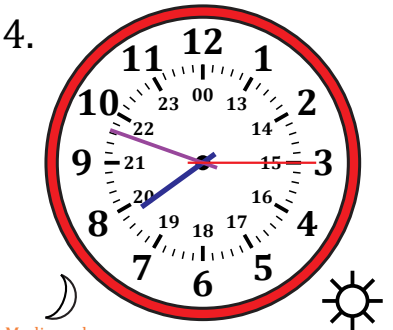

07:48:15

5.
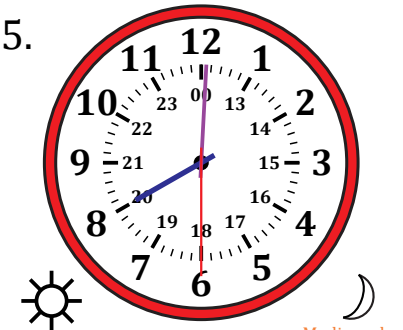

20:00:30

6.
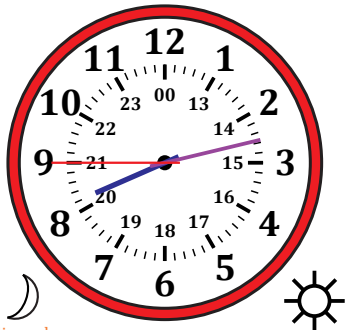

08:12:45

7.
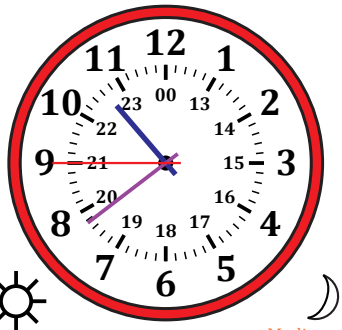

22:38:45

8.
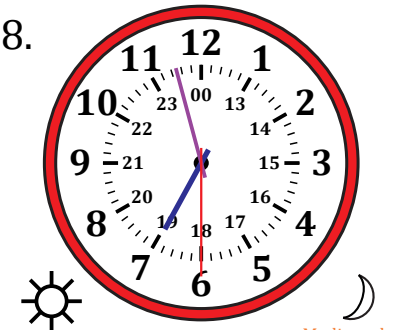

18:57:30

9.
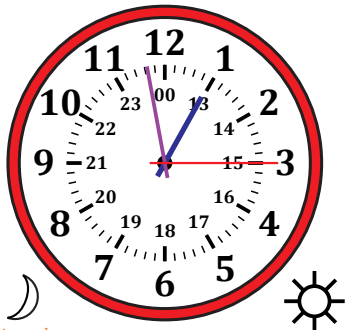

00:58:15

10.
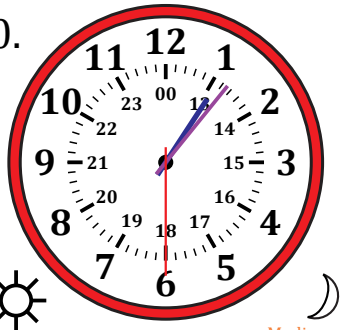

13:06:30

11.
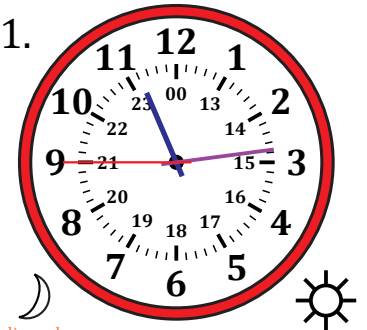

11:13:45

12.
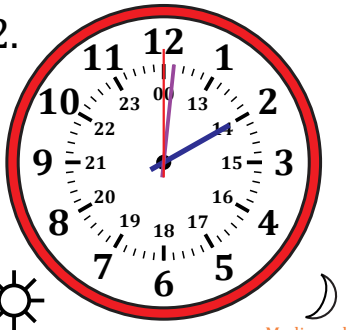

14:01:00