












Leer la Hora en Relojes Analógicos (G)

Nombre: _____

Fecha: _____

Lea cada hora y escríbala en el espacio debajo del reloj.




Leer la Hora en Relojes Analógicos (G) Respuestas

Nombre: _____

Fecha: _____

Lea cada hora y escríbala en el espacio debajo del reloj.

1.




Mediodía

16:56:30



Medianoche

2.




Mediodía

21:58:00



Medianoche

3.




Medianoche

05:51:00



Mediodía

4.



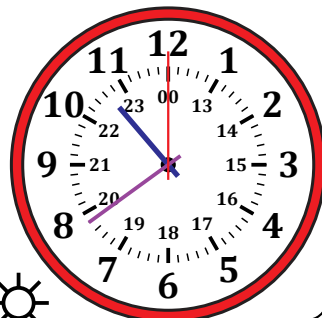
Mediodía

13:04:30



Medianoche

5.




Mediodía

22:39:00



Medianoche

6.




Medianoche

08:48:30



Mediodía

7.




Medianoche

07:36:00



Mediodía

8.



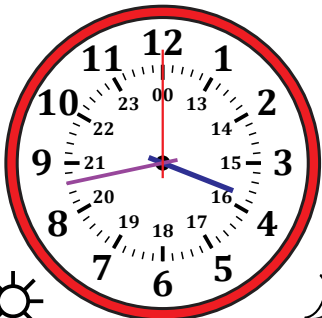
Medianoche

00:46:30



Mediodía

9.



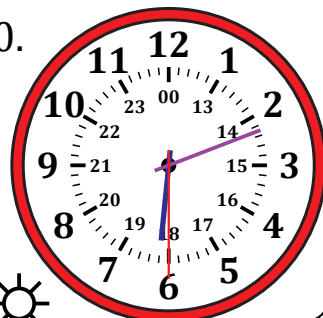
Mediodía

15:43:00



Medianoche

10.




Mediodía

18:11:30



Medianoche

11.




Medianoche

03:14:00



Mediodía

12.



Medianoche

10:16:30



Mediodía