Leer la Hora en Relojes Analógicos (A)

Nombre: _____ Fecha: _____

Lea cada hora y escríbala en el espacio debajo del reloj.

1.
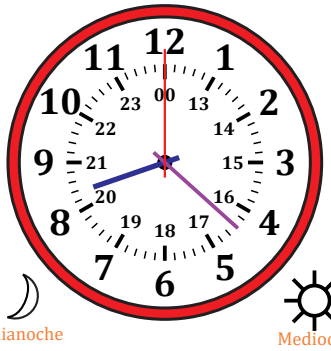

_____

2.
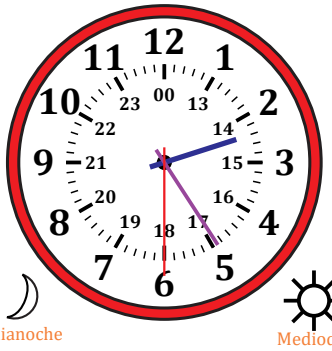

_____

3.
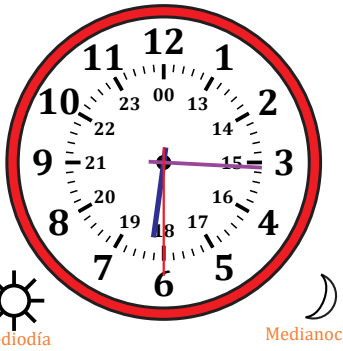

_____

4.
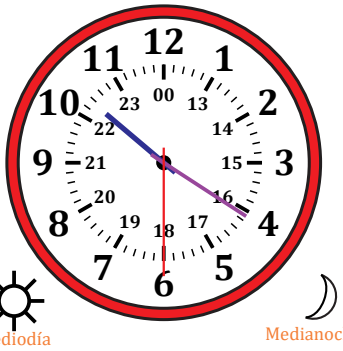

_____

5.
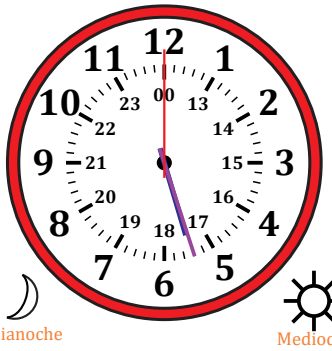

_____

6.
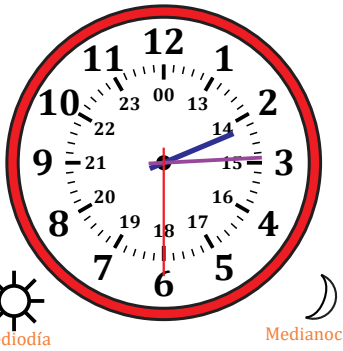

_____

7.
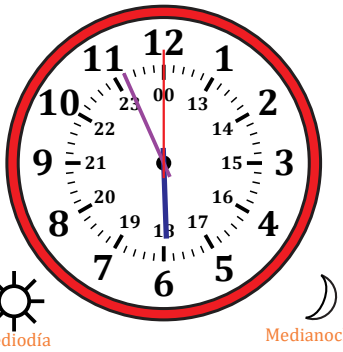

_____

8.
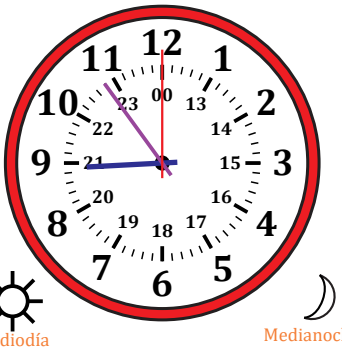

_____

9.
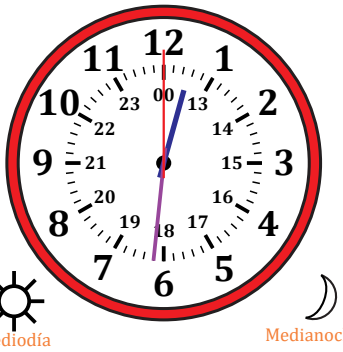

_____

10.
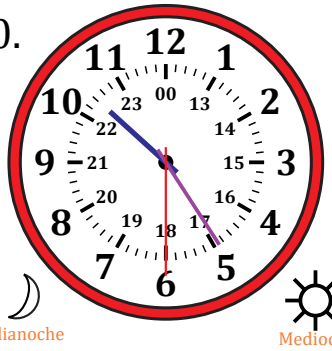

_____

11.
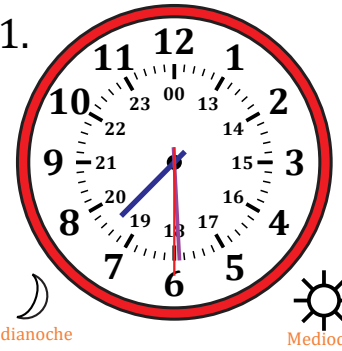

_____

12.
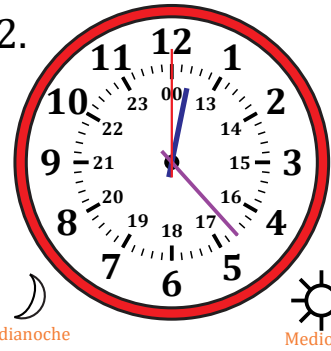

_____

Leer la Hora en Relojes Analógicos (A) Respuestas

Nombre: _____ Fecha: _____

Lea cada hora y escríbala en el espacio debajo del reloj.

1. 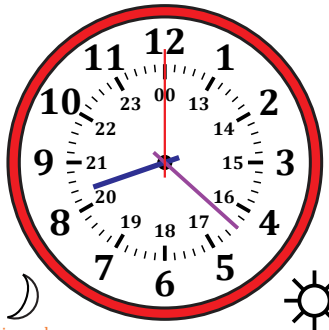

08:22:00

2. 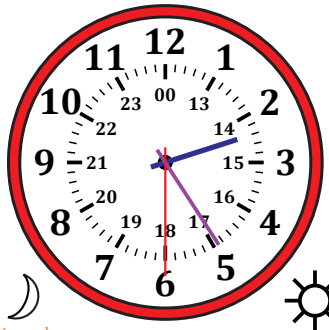

02:24:30

3. 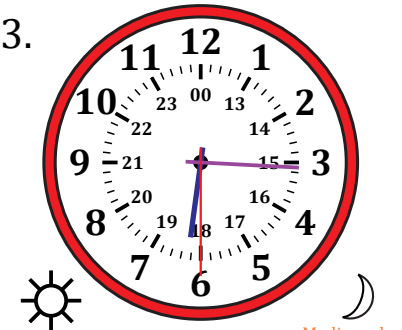

18:15:30

4. 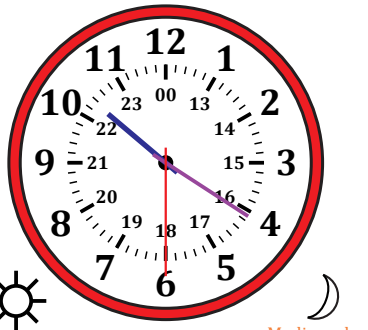

22:20:30

5. 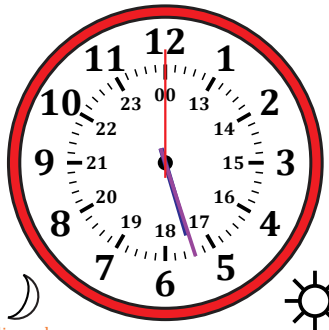

05:27:00

6. 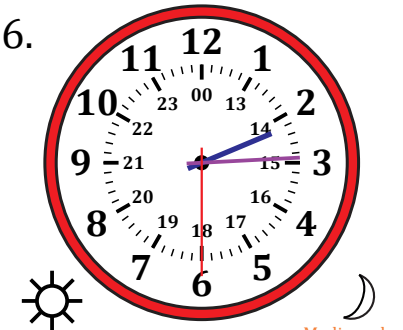

14:14:30

7. 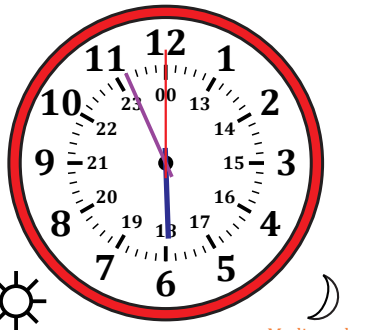

17:56:00

8. 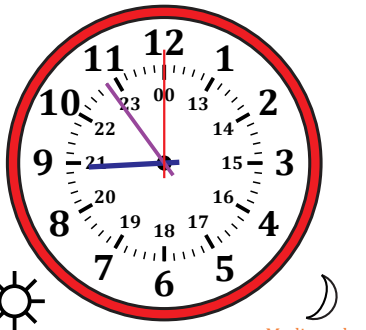

20:54:00

9. 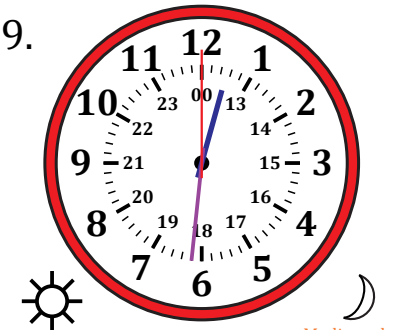

12:31:00

10. 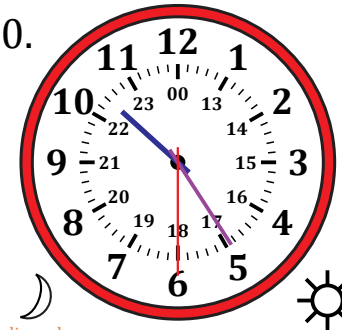

10:24:30

11. 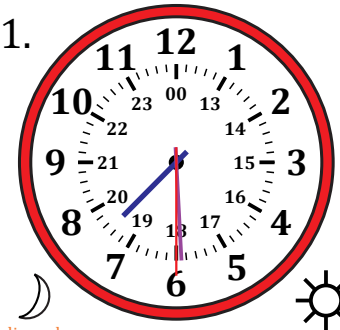

07:29:30

12. 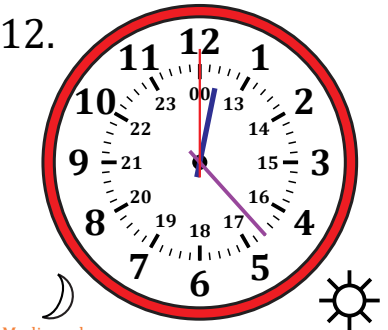

00:23:00

Leer la Hora en Relojes Analógicos (B)

Nombre: _____ Fecha: _____

Lea cada hora y escríbala en el espacio debajo del reloj.

1.
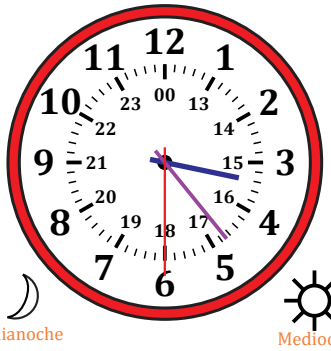

_____

2.
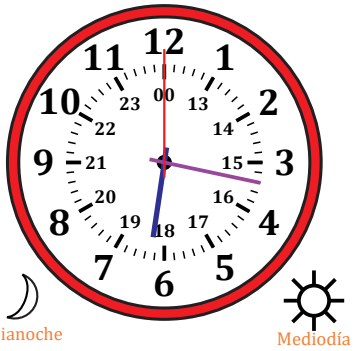

_____

3.
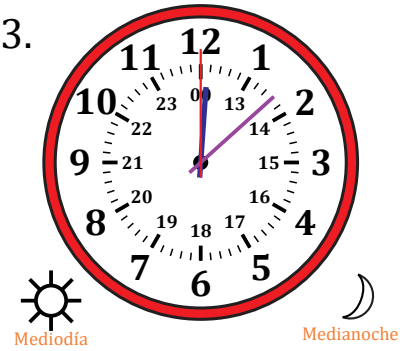

_____

4.
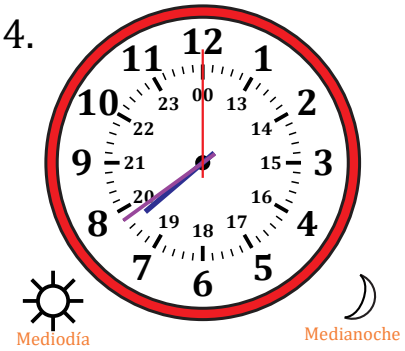

_____

5.
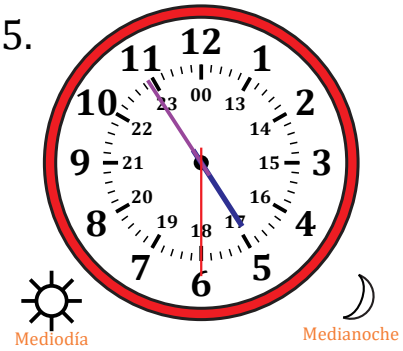

_____

6.
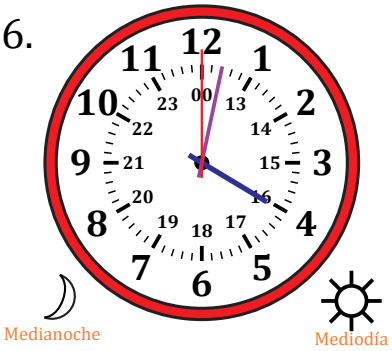

_____

7.
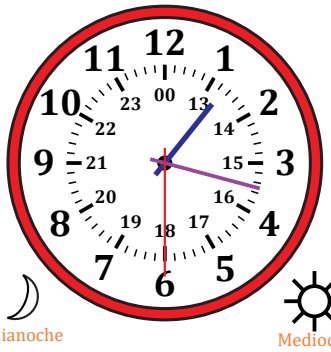

_____

8.
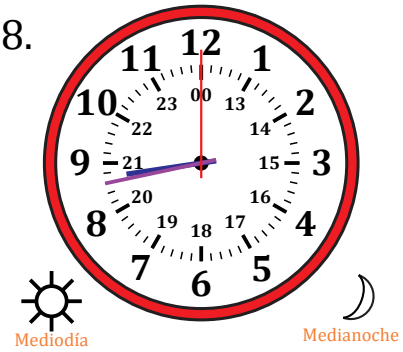

_____

9.
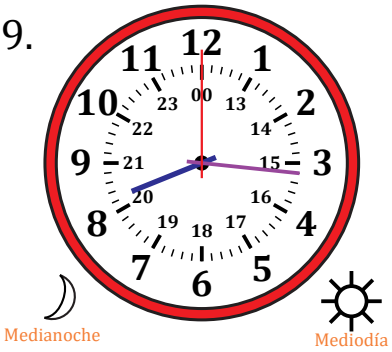

_____

10.
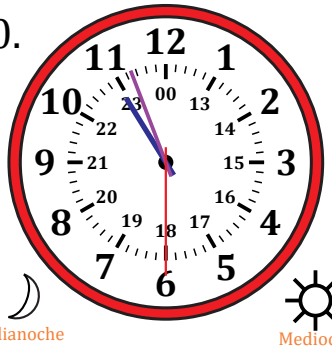

_____

11.
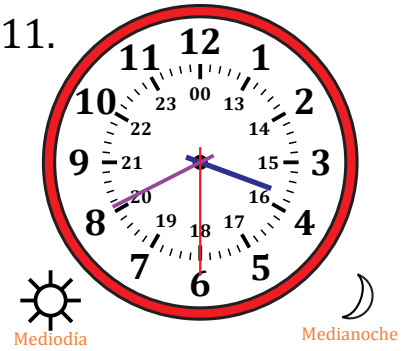

_____

12.
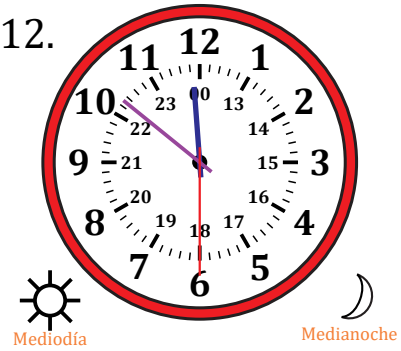

_____

Leer la Hora en Relojes Analógicos (B) Respuestas

Nombre: _____ Fecha: _____

Lea cada hora y escríbala en el espacio debajo del reloj.

1. 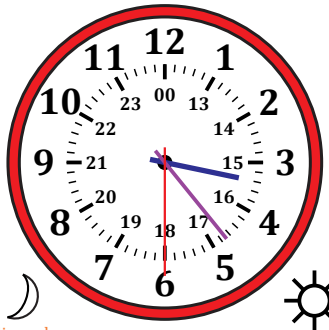

03:23:30

2. 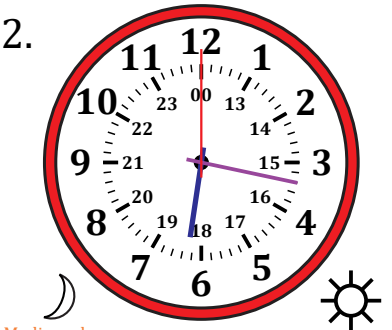

06:17:00

3. 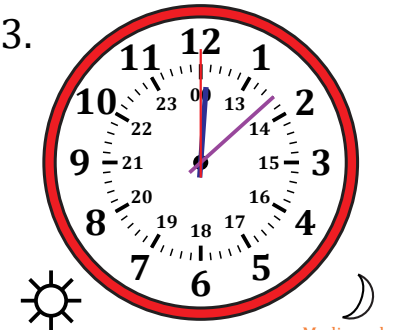

12:08:00

4. 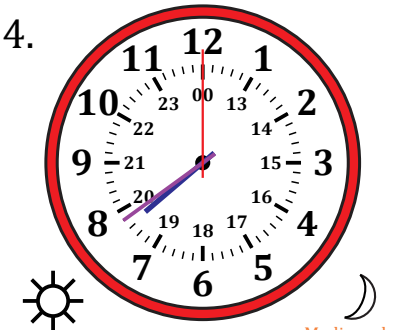

19:39:00

5. 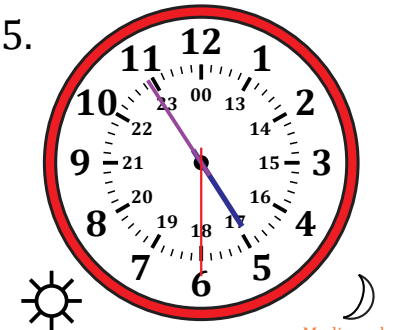

16:54:30

6. 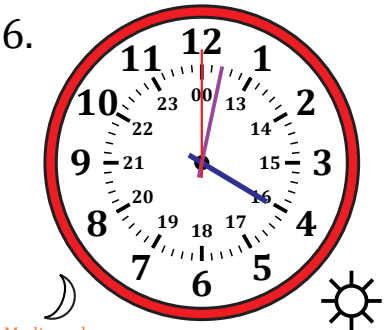

04:02:00

7. 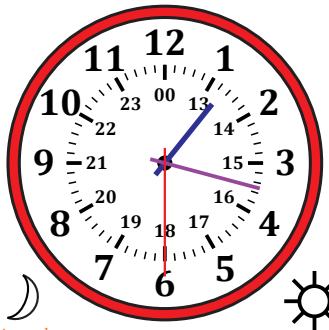

01:17:30

8. 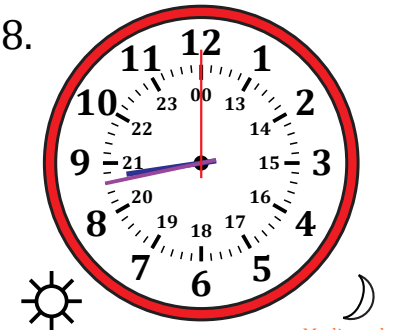

20:43:00

9. 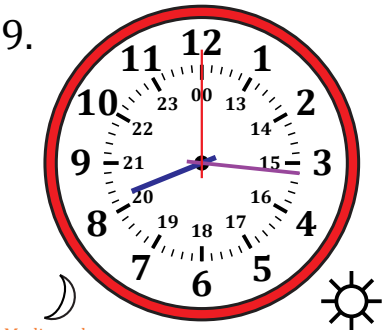

08:16:00

10. 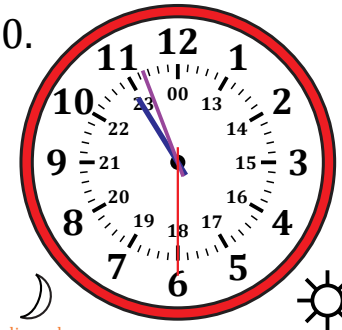

10:56:30

11. 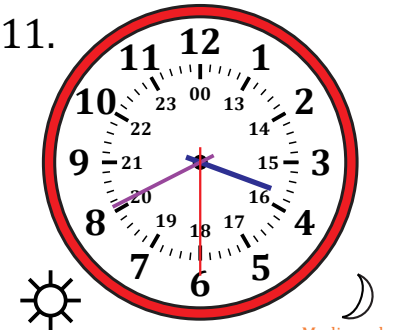

15:40:30

12. 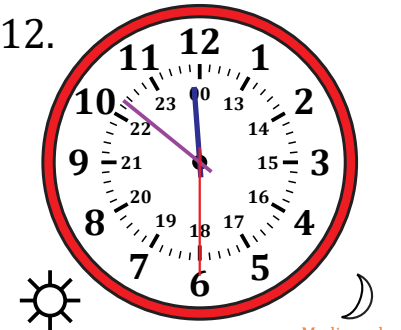

23:51:30

Leer la Hora en Relojes Analógicos (C)

Nombre: _____ Fecha: _____

Lea cada hora y escríbala en el espacio debajo del reloj.

1.
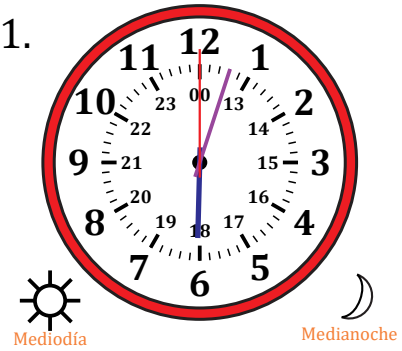

_____

2.
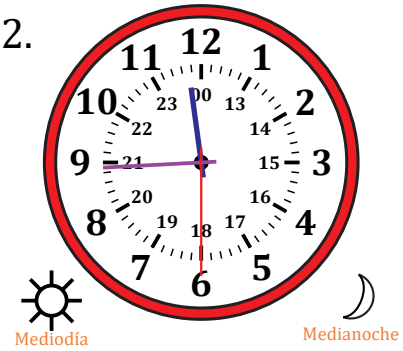

_____

3.
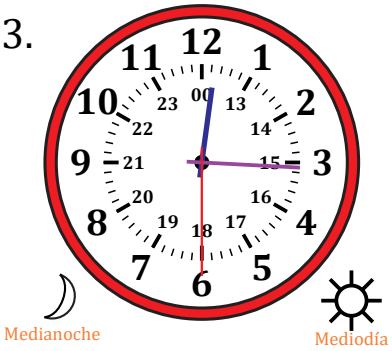

_____

4.
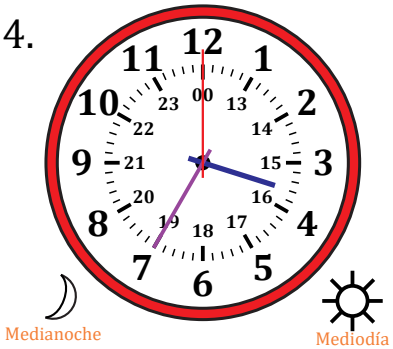

_____

5.
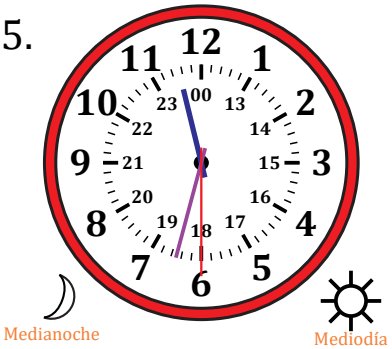

_____

6.
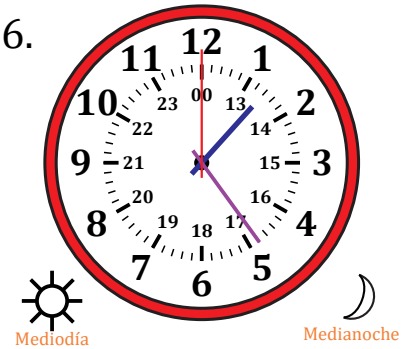

_____

7.
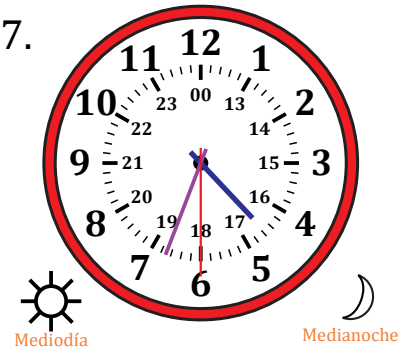

_____

8.
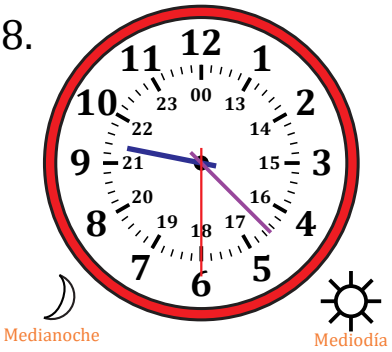

_____

9.
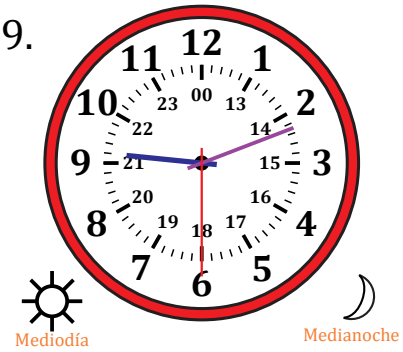

_____

10.
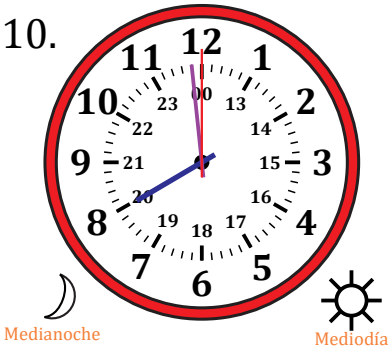

_____

11.
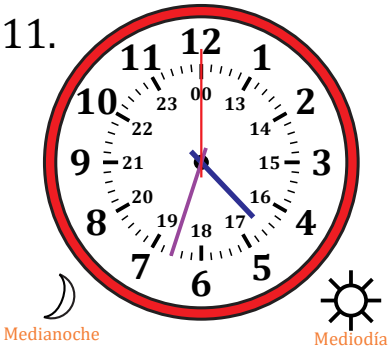

_____

12.
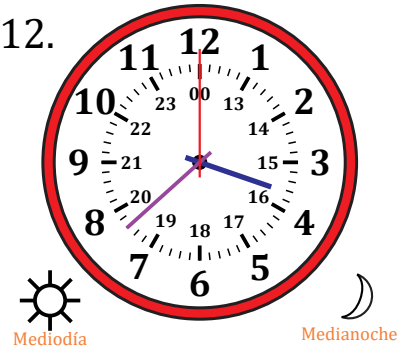

_____

Leer la Hora en Relojes Analógicos (C) Respuestas

Nombre: _____ Fecha: _____

Lea cada hora y escríbala en el espacio debajo del reloj.

1.
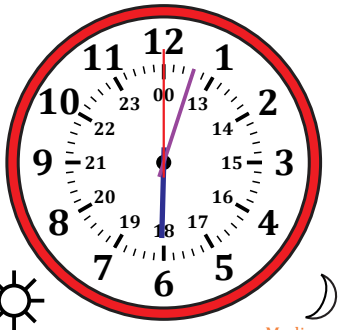

18:03:00

2.
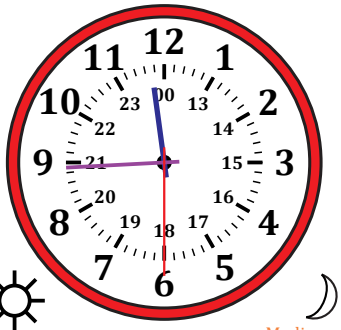

23:44:30

3.
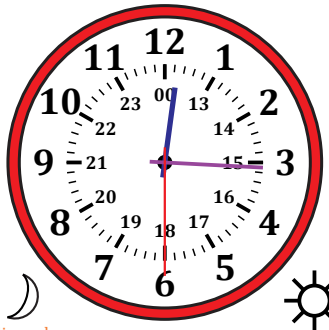

00:15:30

4.
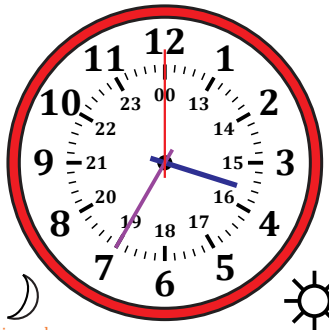

03:35:00

5.
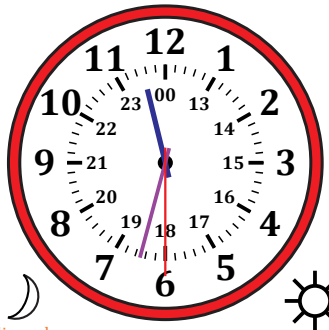

11:32:30

6.
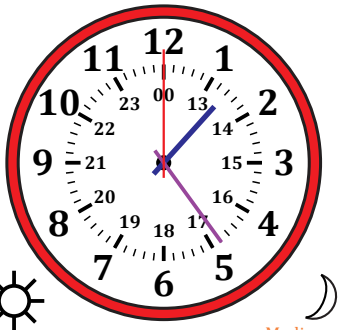

13:24:00

7.
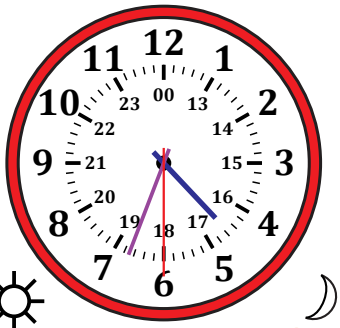

16:33:30

8.
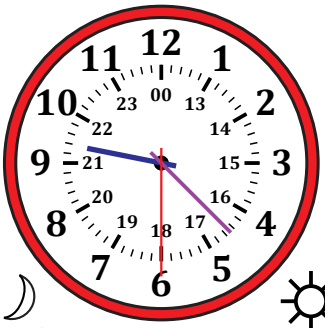

09:22:30

9.
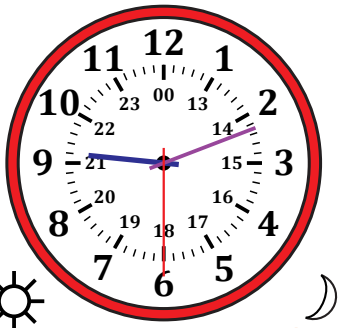

21:11:30

10.
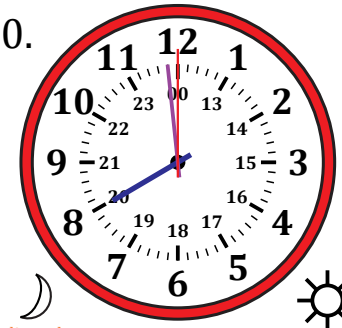

07:59:00

11.
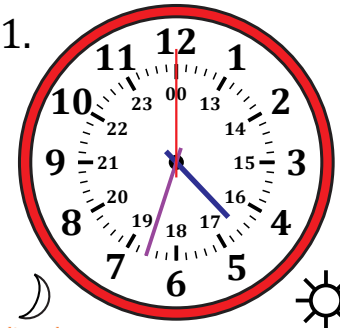

04:33:00

12.
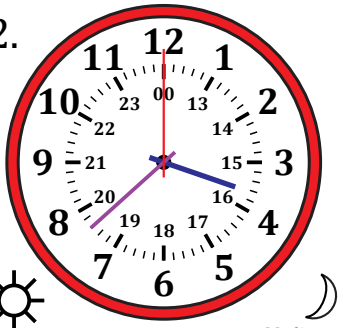

15:38:00

Leer la Hora en Relojes Analógicos (D)

Nombre: _____ Fecha: _____

Lea cada hora y escríbala en el espacio debajo del reloj.

1.
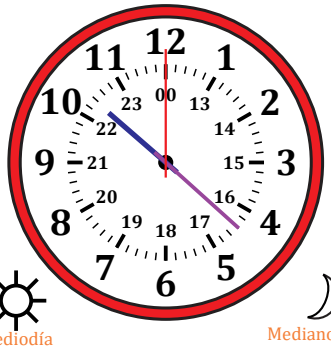

_____

2.
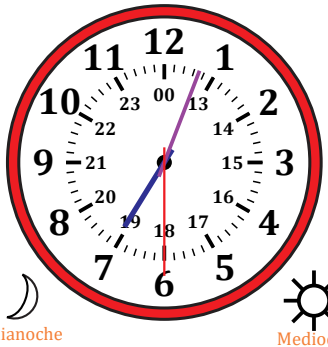

_____

3.
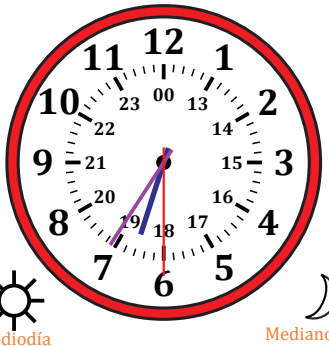

_____

4.
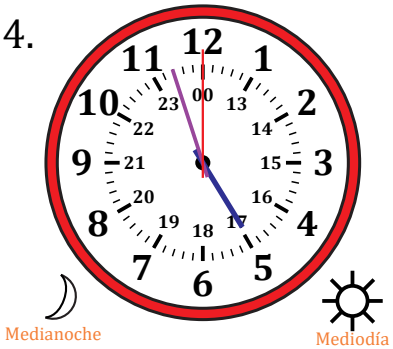

_____

5.
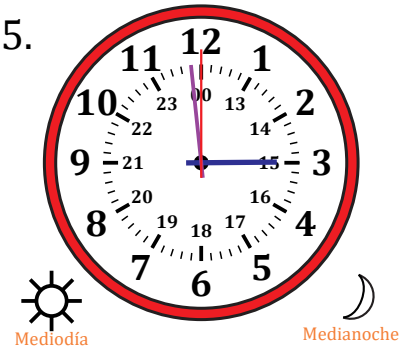

_____

6.
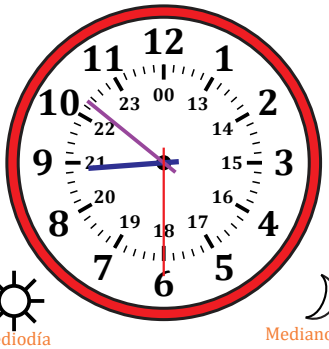

_____

7.
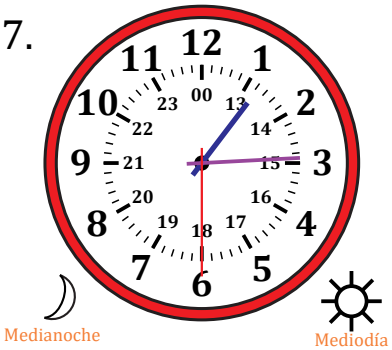

_____

8.
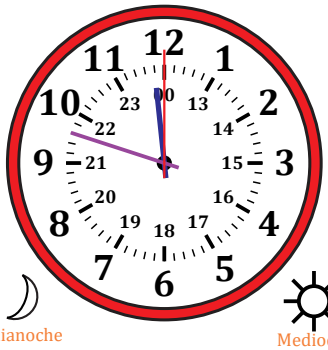

_____

9.
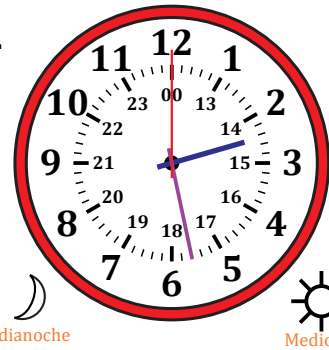

_____

10.
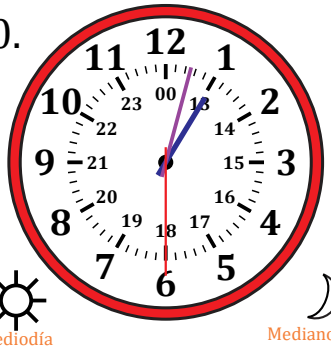

_____

11.
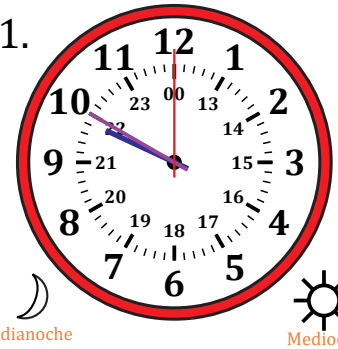

_____

12.
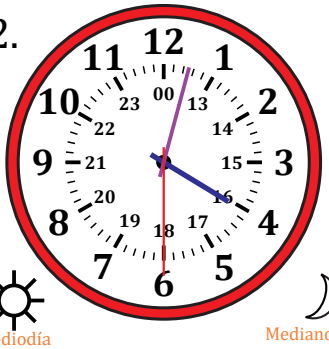

_____

Leer la Hora en Relojes Analógicos (D) Respuestas

Nombre: _____ Fecha: _____

Lea cada hora y escríbala en el espacio debajo del reloj.

1.
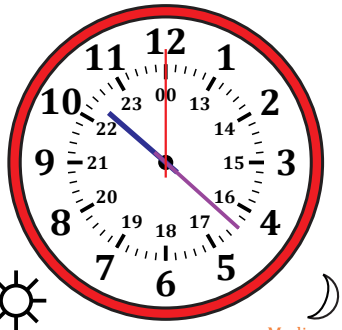

22:22:00

2.
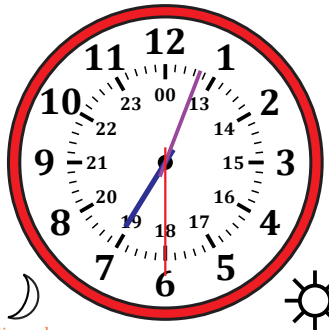

07:03:30

3.
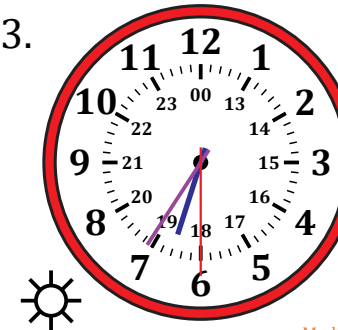

18:35:30

4.
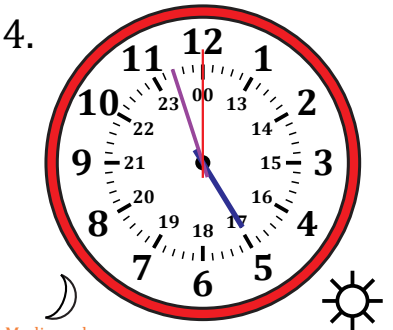

04:57:00

5.
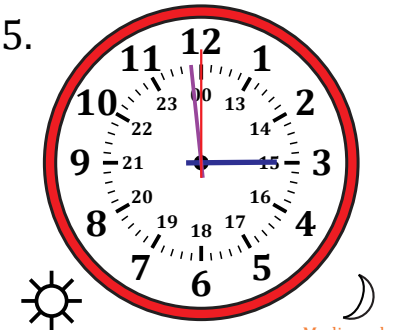

14:59:00

6.
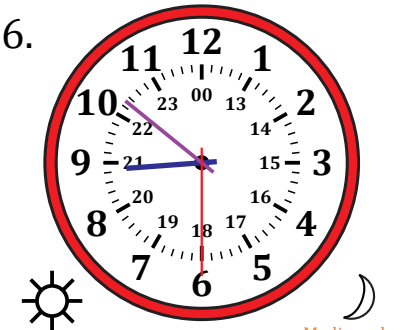

20:51:30

7.
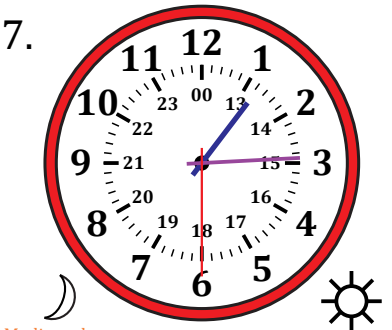

01:14:30

8.
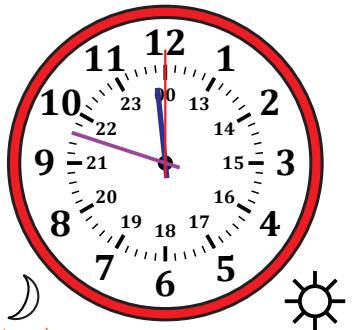

11:48:00

9.
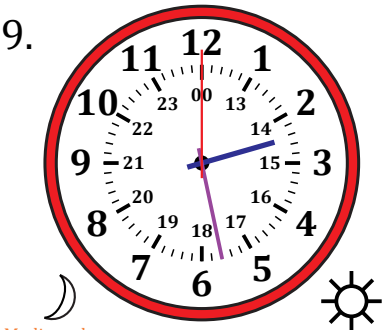

02:28:00

10.
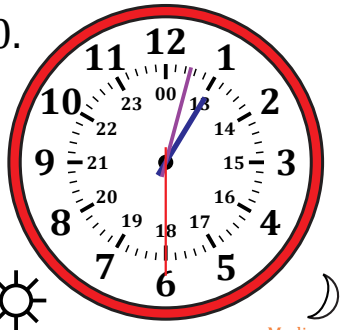

13:02:30

11.
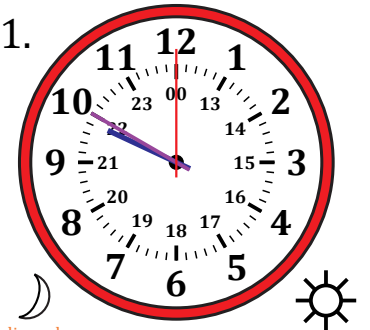

09:50:00

12.
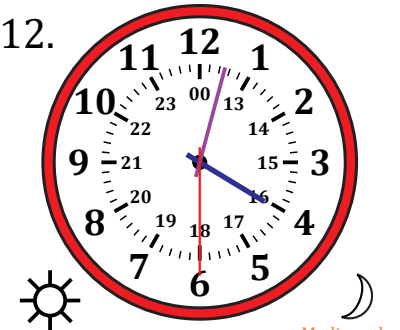

16:02:30

Leer la Hora en Relojes Analógicos (E)

Nombre: _____ Fecha: _____

Lea cada hora y escríbala en el espacio debajo del reloj.

1.
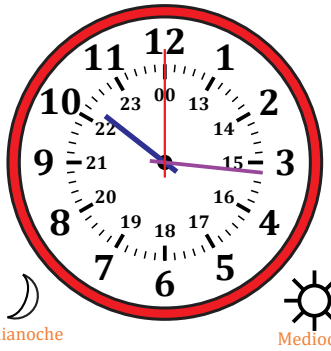

_____

2.
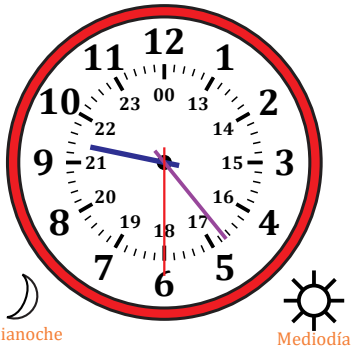

_____

3.
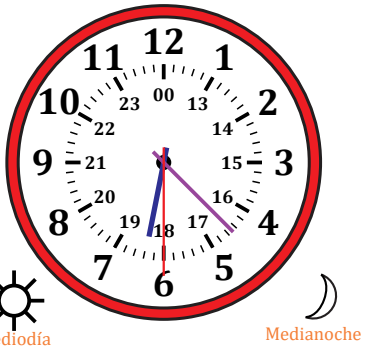

_____

4.
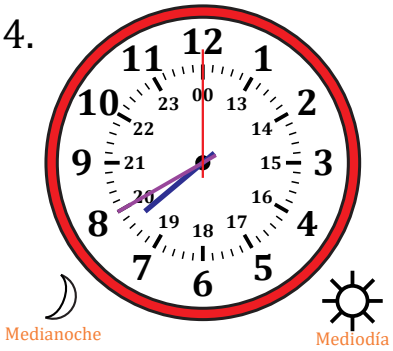

_____

5.
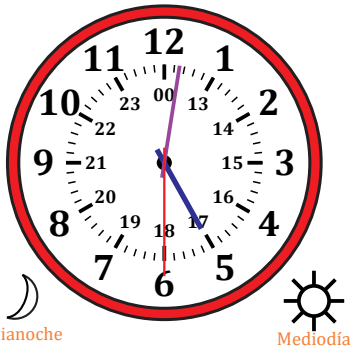

_____

6.
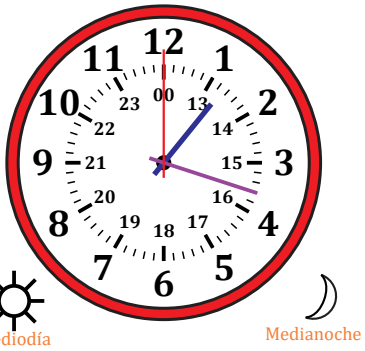

_____

7.
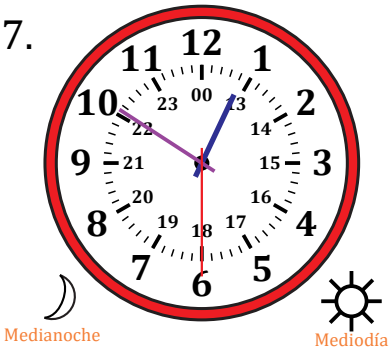

_____

8.
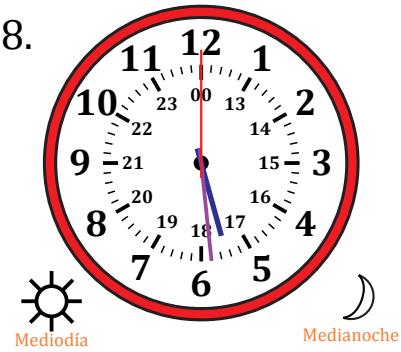

_____

9.
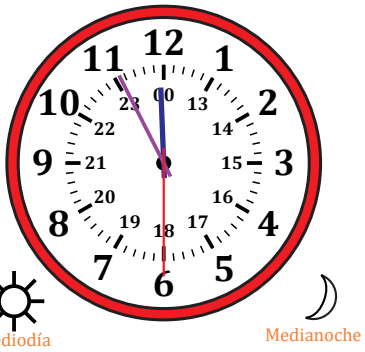

_____

10.
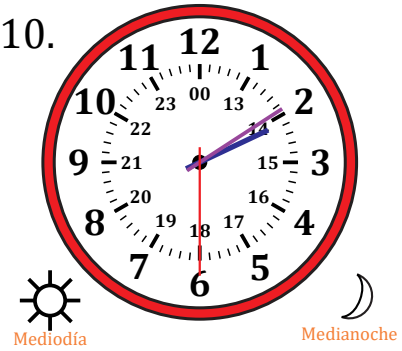

_____

11.
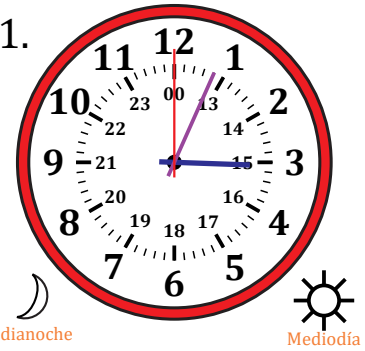

_____

12.
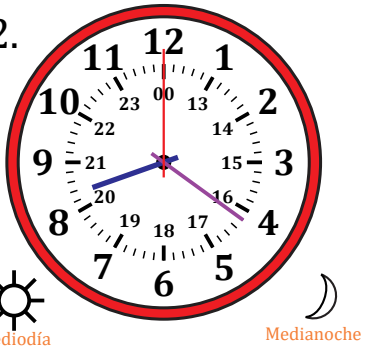

_____

Leer la Hora en Relojes Analógicos (E) Respuestas

Nombre: _____ Fecha: _____

Lea cada hora y escríbala en el espacio debajo del reloj.

1.
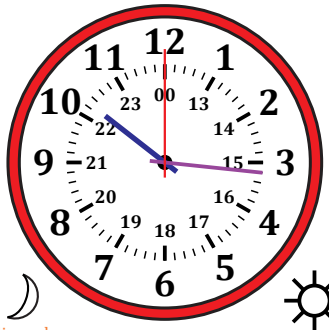

10:16:00

2.
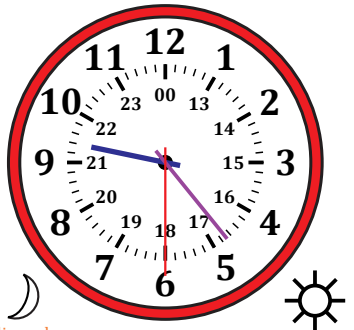

09:23:30

3.
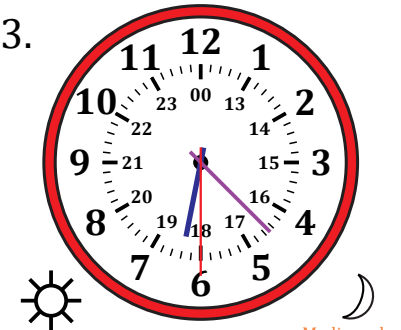

18:22:30

4.
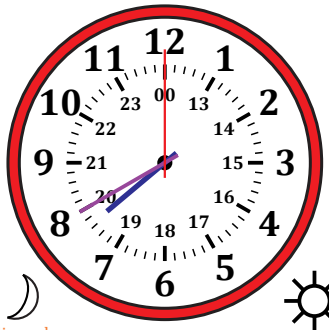

07:40:00

5.
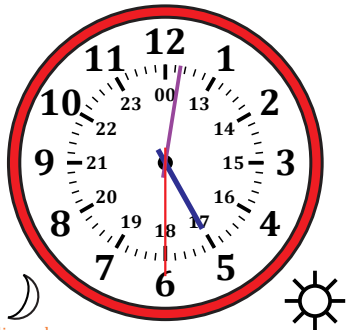

05:01:30

6.
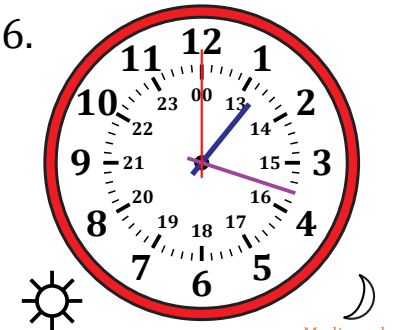

13:18:00

7.
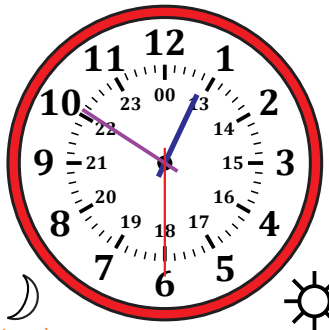

00:50:30

8.
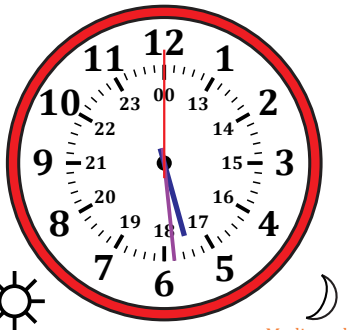

17:29:00

9.
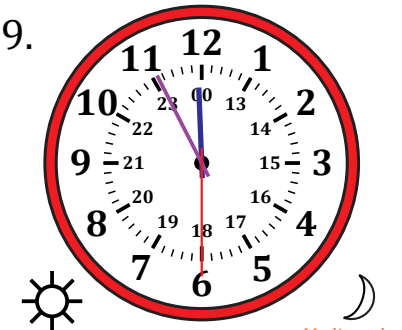

23:55:30

10.
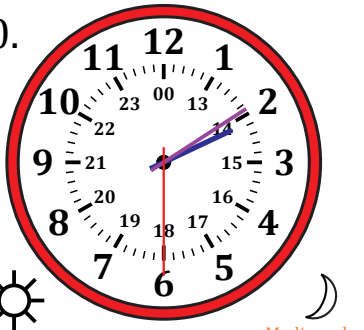

14:09:30

11.
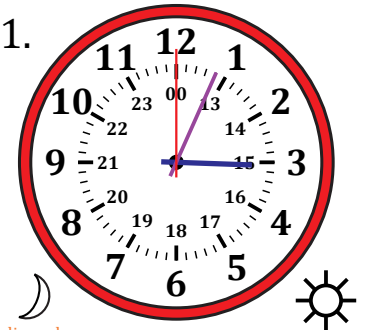

03:04:00

12.
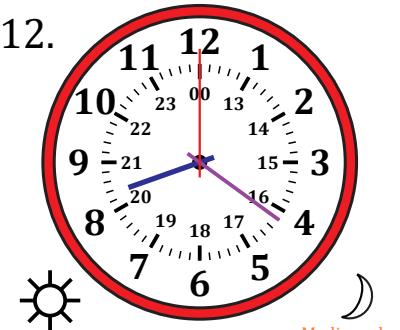

20:21:00

Leer la Hora en Relojes Analógicos (F)

Nombre: _____ Fecha: _____

Lea cada hora y escríbala en el espacio debajo del reloj.

1.
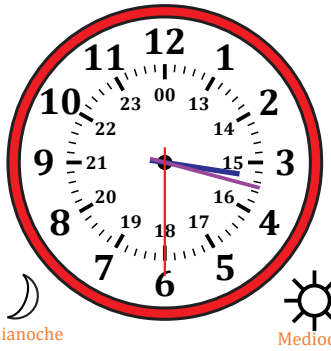

_____

2.
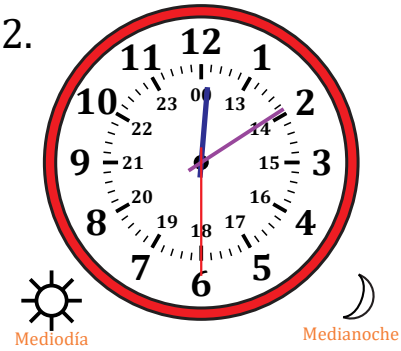

_____

3.
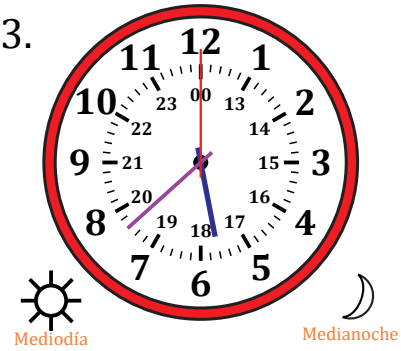

_____

4.
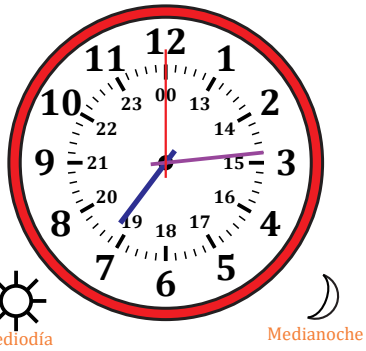

_____

5.
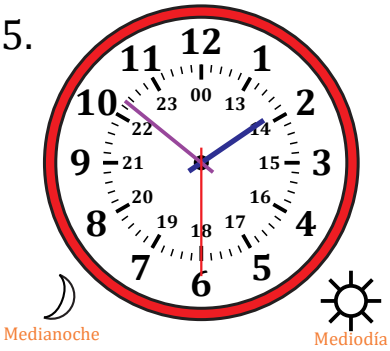

_____

6.
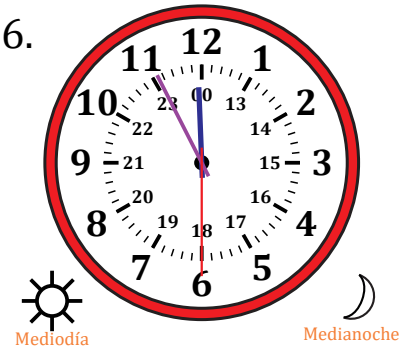

_____

7.
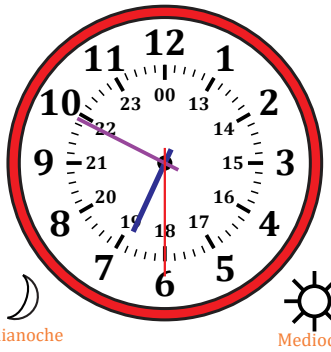

_____

8.
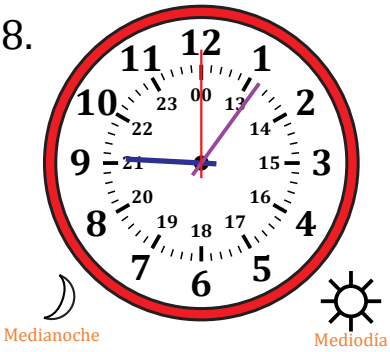

_____

9.
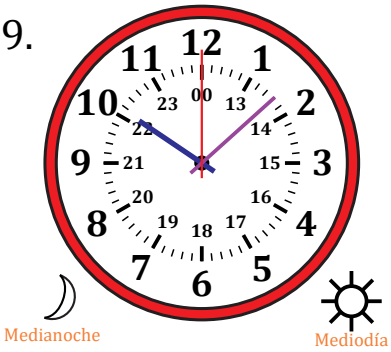

_____

10.
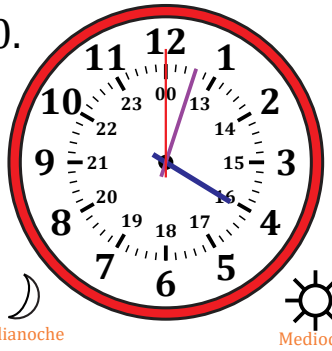

_____

11.
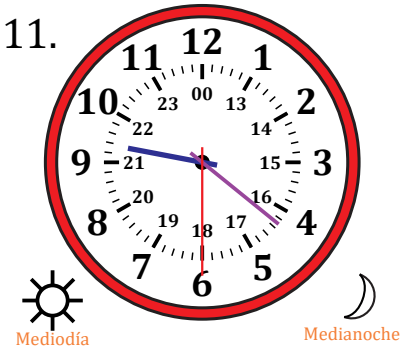

_____

12.
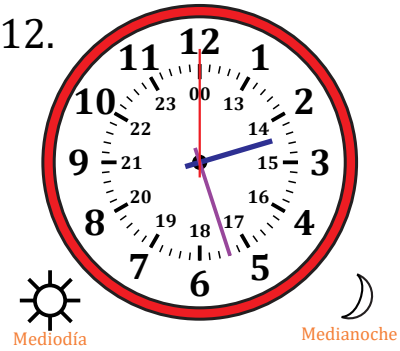

_____

Leer la Hora en Relojes Analógicos (F) Respuestas

Nombre: _____ Fecha: _____

Lea cada hora y escríbala en el espacio debajo del reloj.

1.
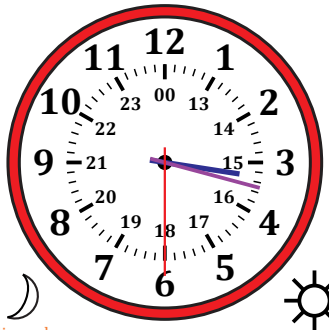

03:17:30

2.
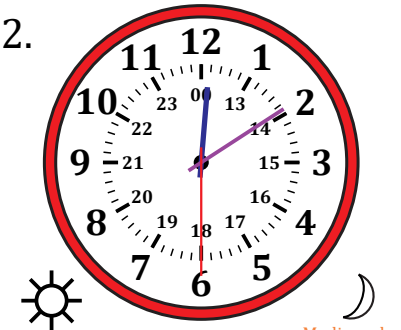

12:09:30

3.
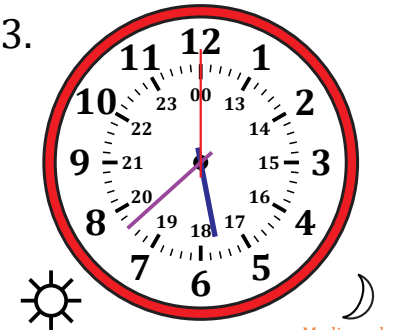

17:38:00

4.
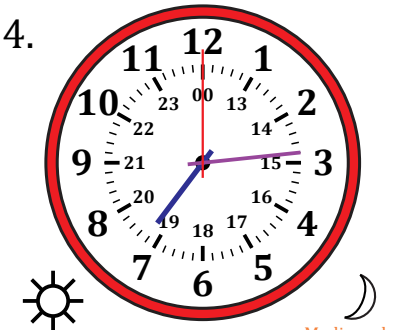

19:14:00

5.
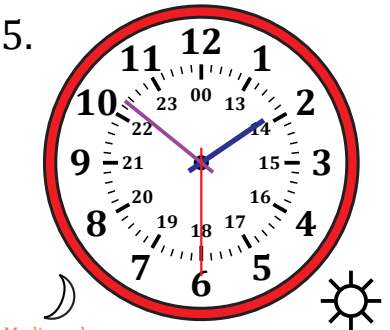

01:51:30

6.
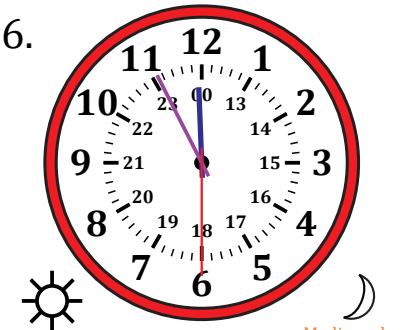

23:55:30

7.
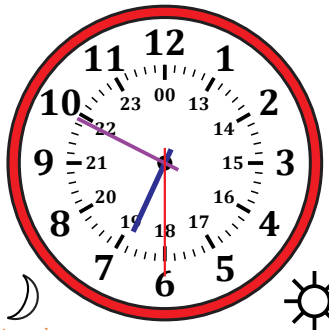

06:49:30

8.
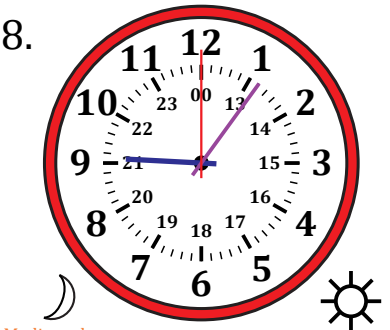

09:06:00

9.
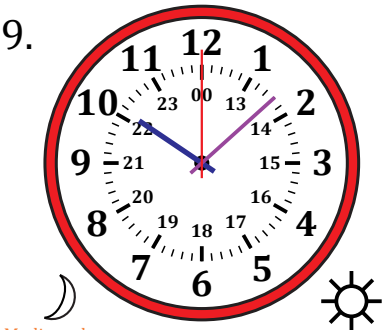

10:08:00

10.
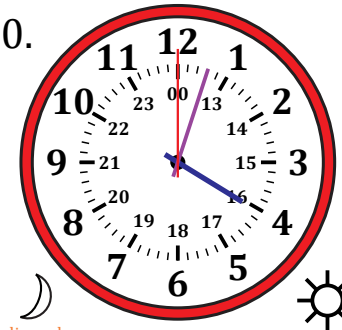

04:03:00

11.
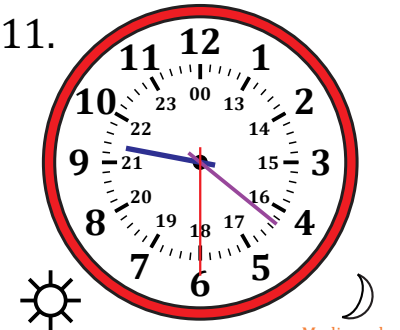

21:21:30

12.
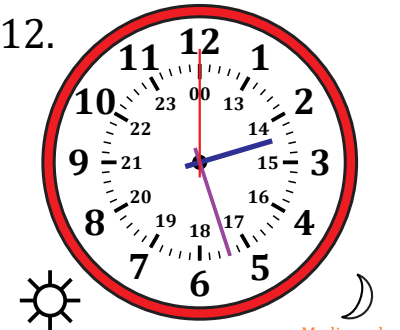

14:27:00

Leer la Hora en Relojes Analógicos (G)

Nombre: _____ Fecha: _____

Lea cada hora y escríbala en el espacio debajo del reloj.

1.
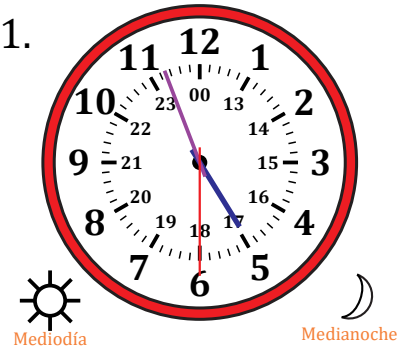

_____

2.
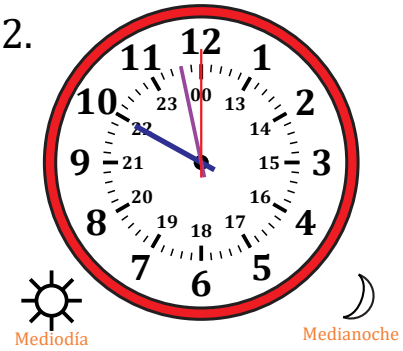

_____

3.
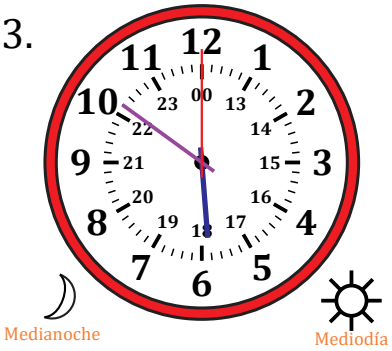

_____

4.
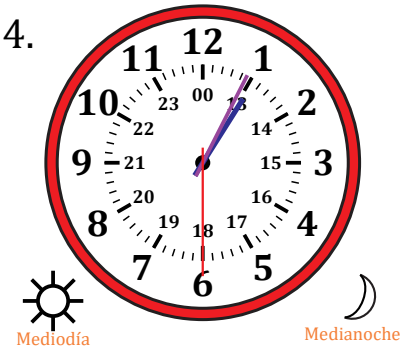

_____

5.
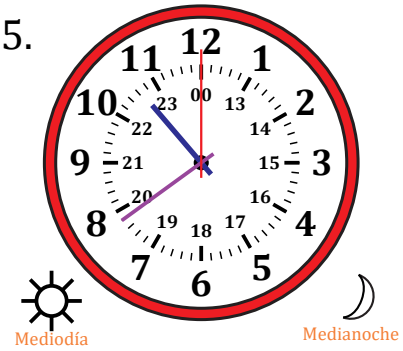

_____

6.
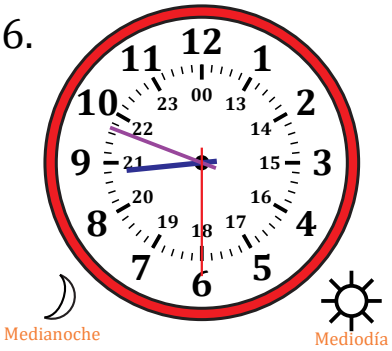

_____

7.
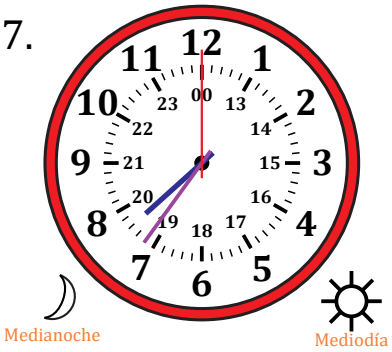

_____

8.
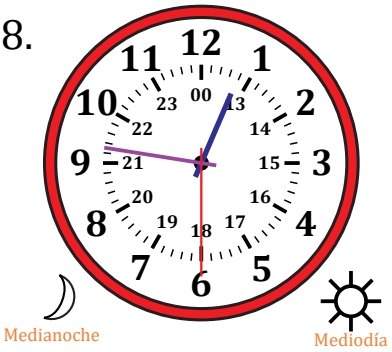

_____

9.
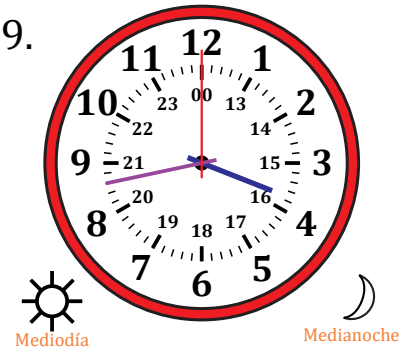

_____

10.
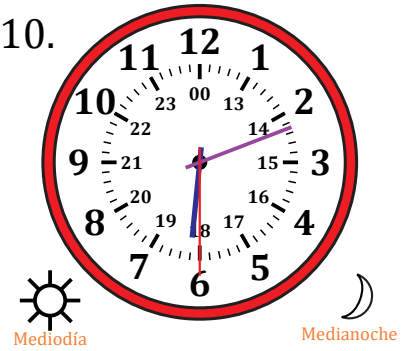

_____

11.
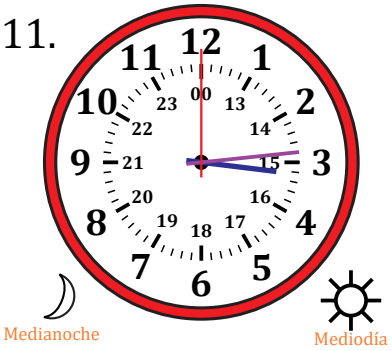

_____

12.
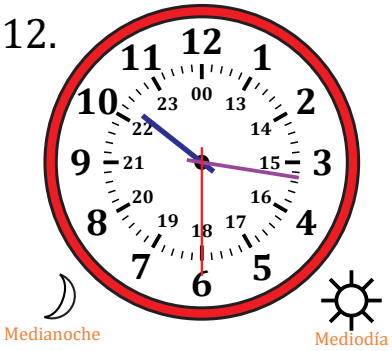

_____

Leer la Hora en Relojes Analógicos (G) Respuestas

Nombre: _____ Fecha: _____

Lea cada hora y escríbala en el espacio debajo del reloj.

1.
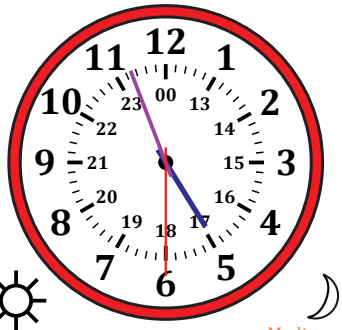

16:56:30

2.
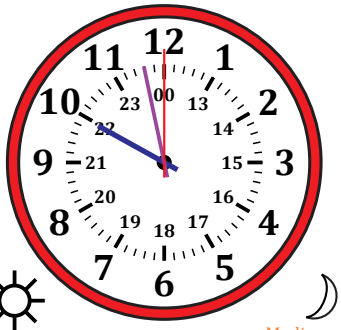

21:58:00

3.
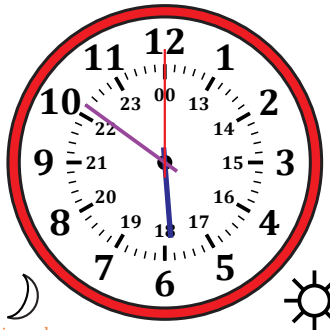

05:51:00

4.
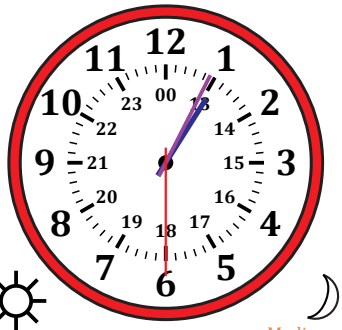

13:04:30

5.
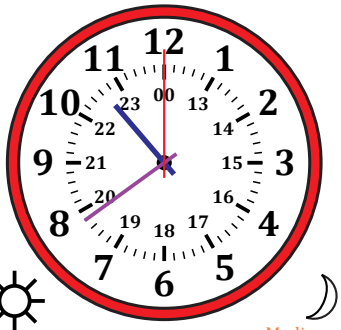

22:39:00

6.
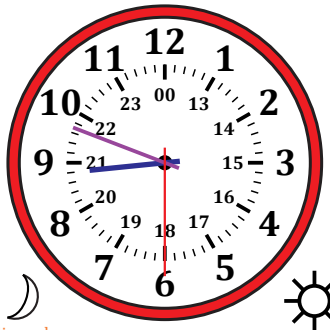

08:48:30

7.
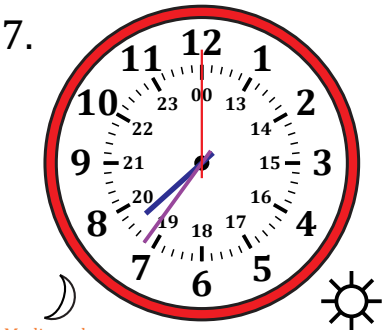

07:36:00

8.
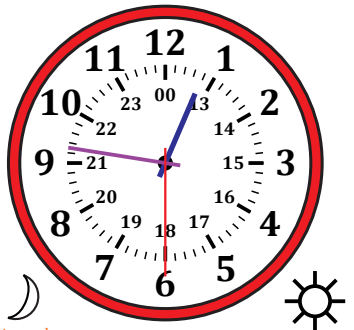

00:46:30

9.
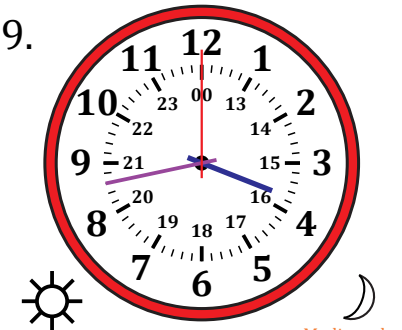

15:43:00

10.
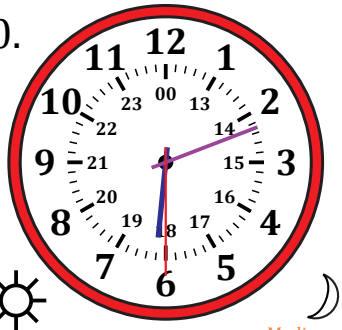

18:11:30

11.
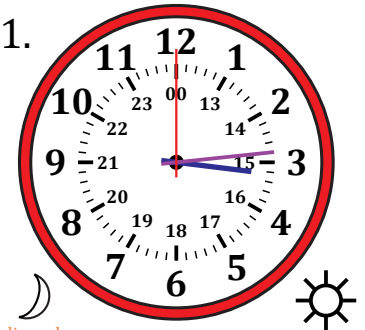

03:14:00

12.
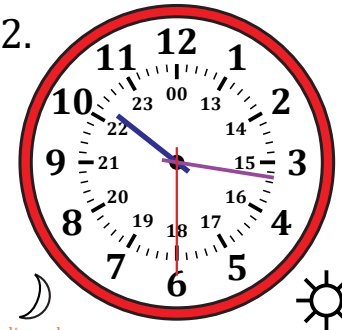

10:16:30

Leer la Hora en Relojes Analógicos (H)

Nombre: _____ Fecha: _____

Lea cada hora y escríbala en el espacio debajo del reloj.

1.
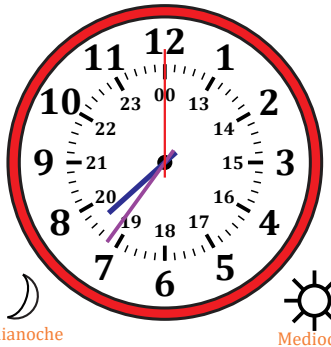

_____

2.
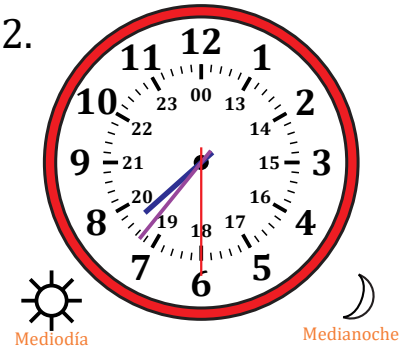

_____

3.
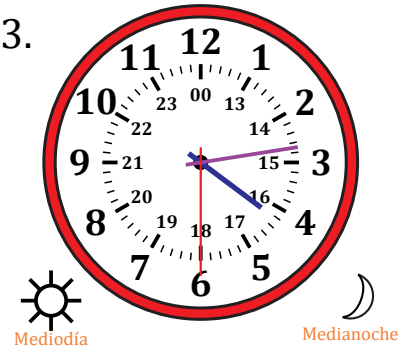

_____

4.
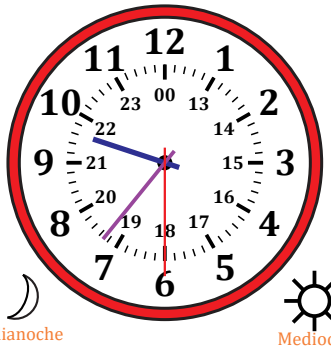

_____

5.
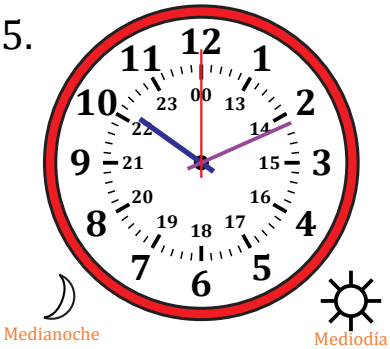

_____

6.
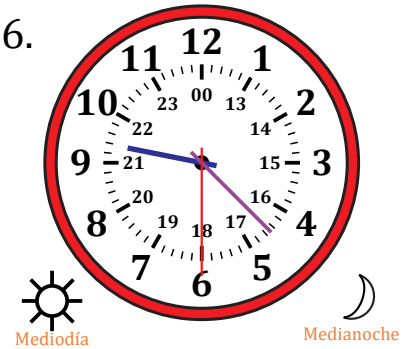

_____

7.
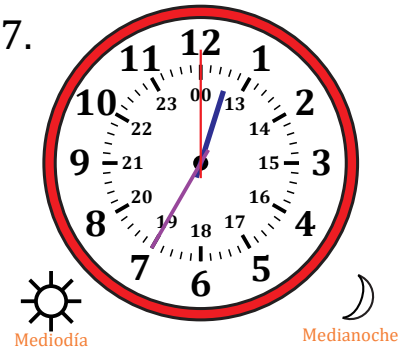

_____

8.
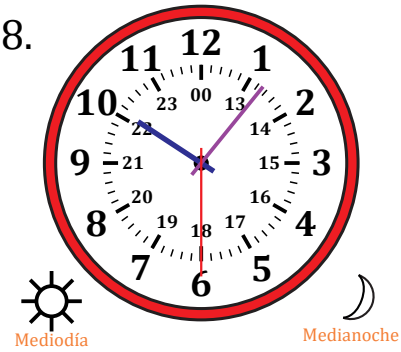

_____

9.
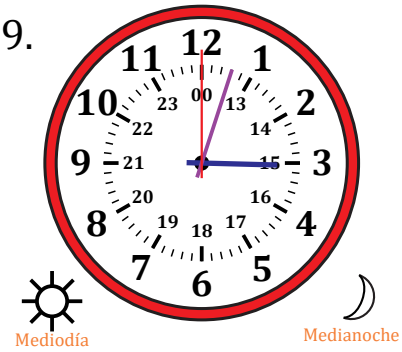

_____

10.
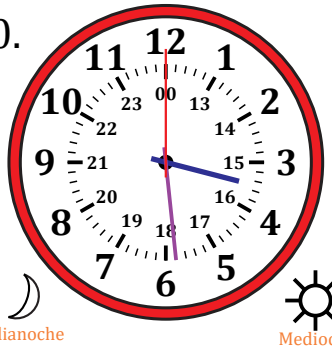

_____

11.
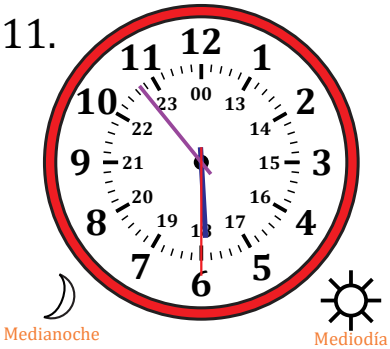

_____

12.
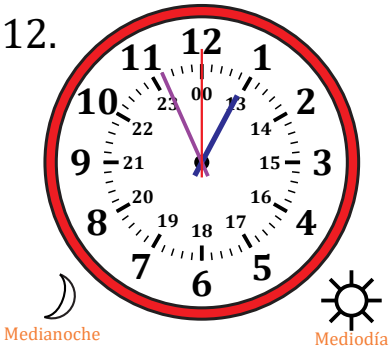

_____

Leer la Hora en Relojes Analógicos (H) Respuestas

Nombre: _____ Fecha: _____

Lea cada hora y escríbala en el espacio debajo del reloj.

1.
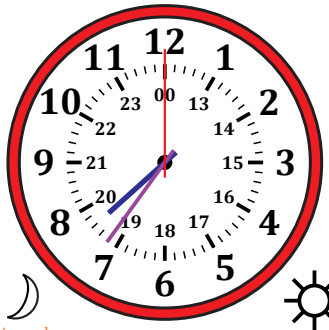

07:36:00

2.
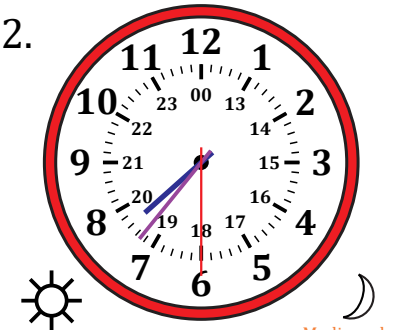

19:36:30

3.
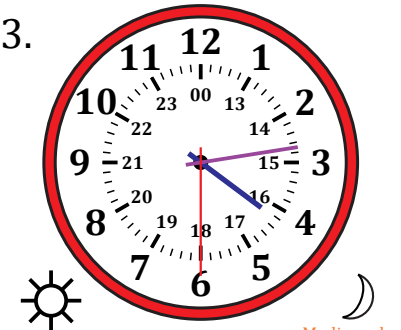

16:13:30

4.
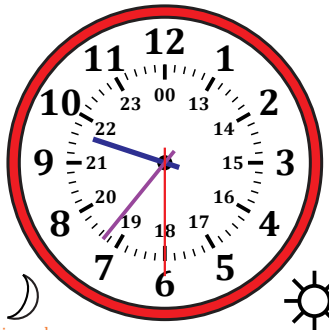

09:36:30

5.
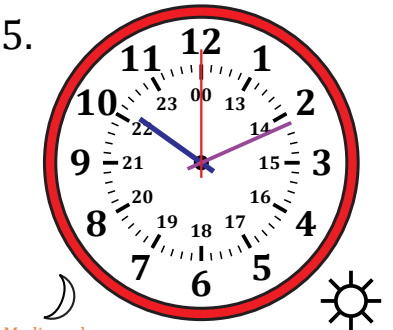

10:11:00

6.
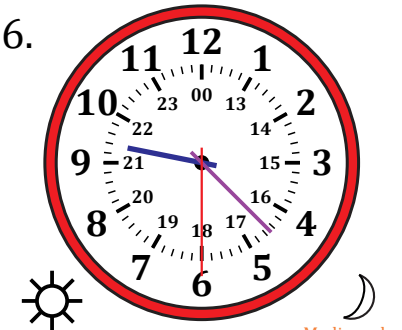

21:22:30

7.
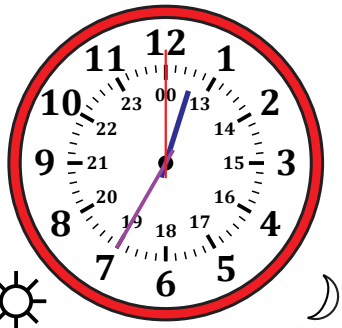

12:35:00

8.
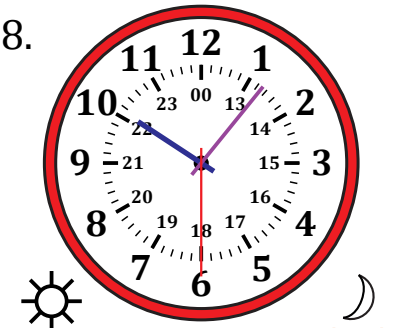

22:06:30

9.
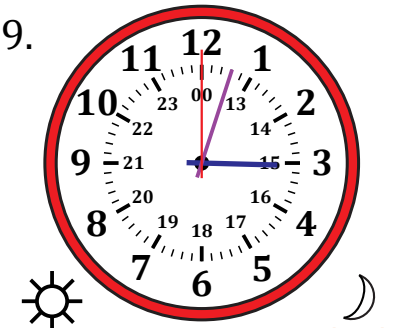

15:03:00

10.
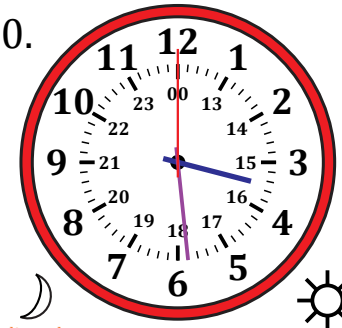

03:29:00

11.
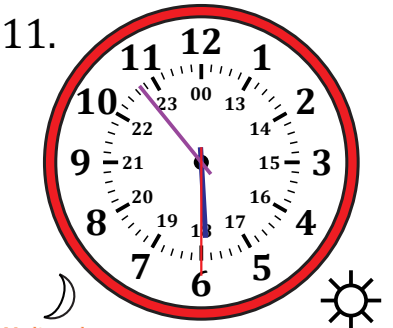

05:53:30

12.
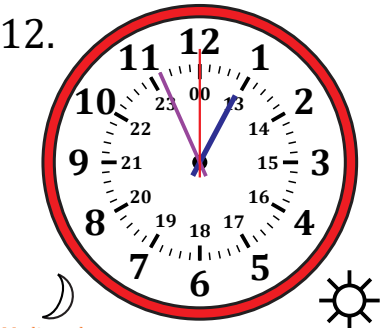

00:56:00

Leer la Hora en Relojes Analógicos (I)

Nombre: _____ Fecha: _____

Lea cada hora y escríbala en el espacio debajo del reloj.

1.
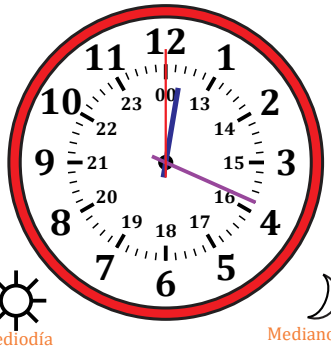

_____

2.
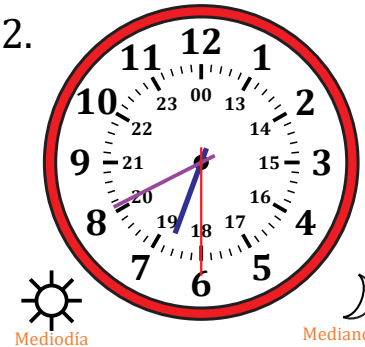

_____

3.
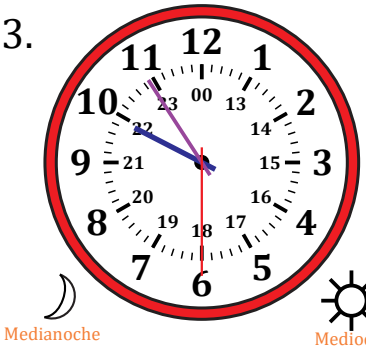

_____

4.
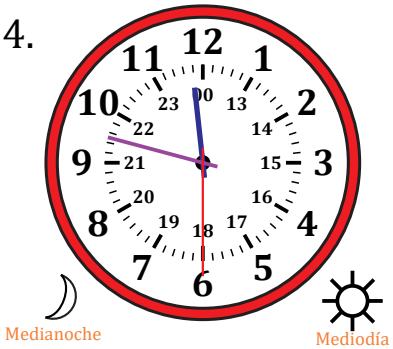

_____

5.
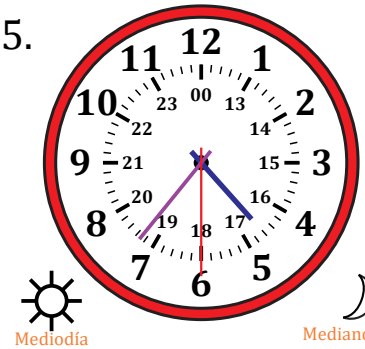

_____

6.
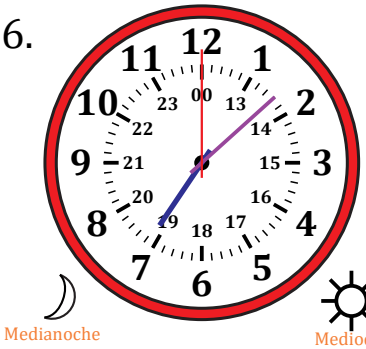

_____

7.
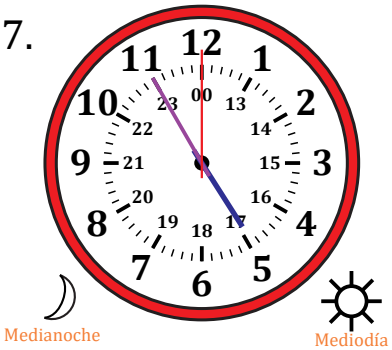

_____

8.
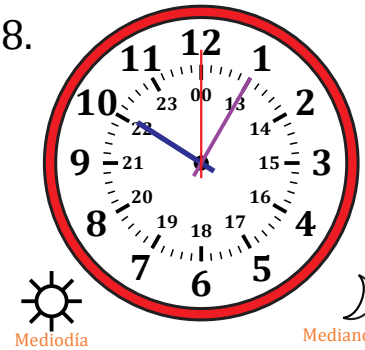

_____

9.
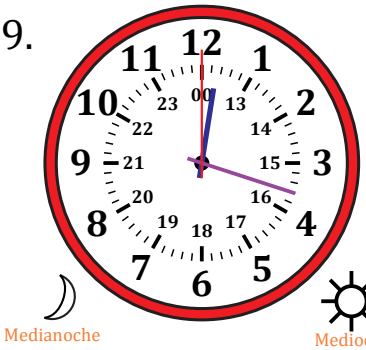

_____

10.
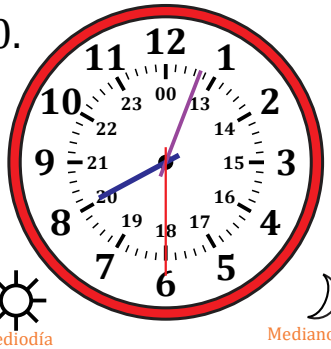

_____

11.
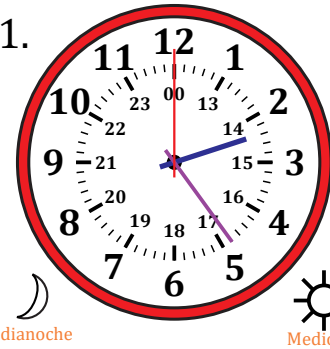

_____

12.
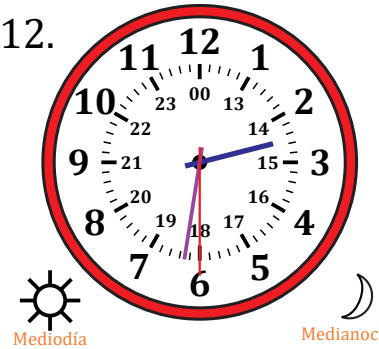

_____

Leer la Hora en Relojes Analógicos (I) Respuestas

Nombre: _____ Fecha: _____

Lea cada hora y escríbala en el espacio debajo del reloj.

1.
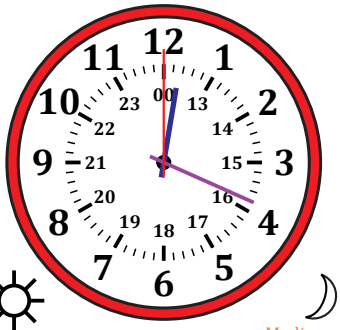

12:19:00

2.
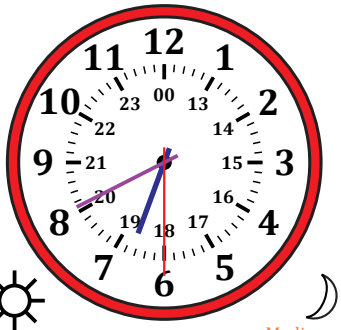

18:40:30

3.
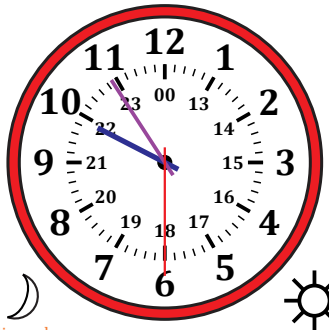

09:54:30

4.
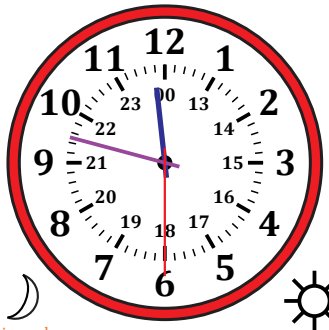

11:47:30

5.
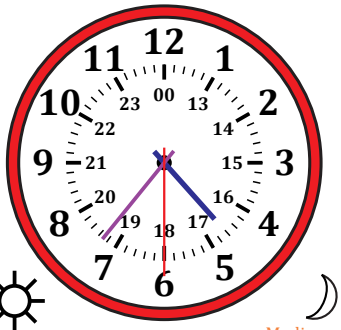

16:36:30

6.
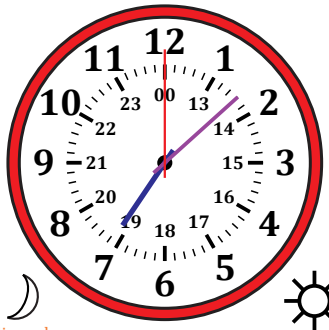

07:08:00

7.
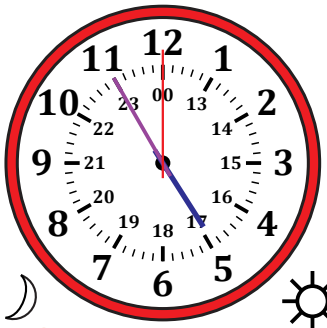

04:55:00

8.
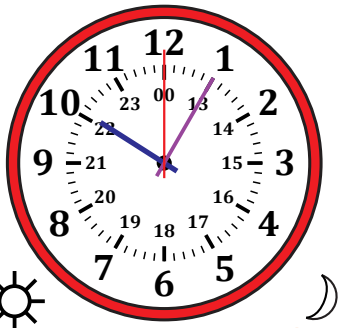

22:05:00

9.
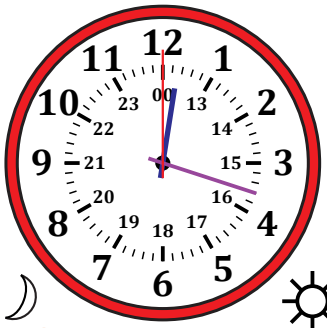

00:18:00

10.
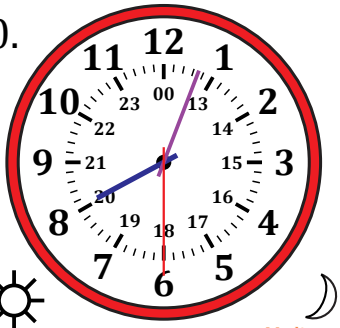

20:03:30

11.
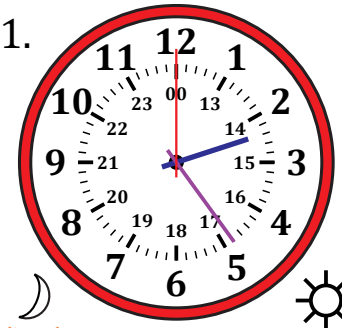

02:24:00

12.
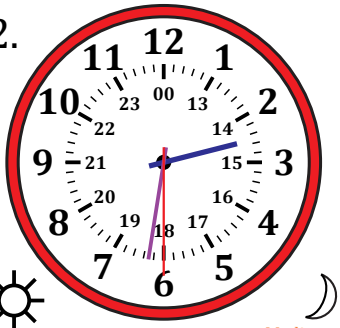

14:31:30

Leer la Hora en Relojes Analógicos (J)

Nombre: _____ Fecha: _____

Lea cada hora y escríbala en el espacio debajo del reloj.

1.
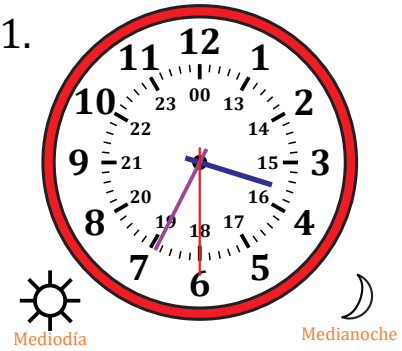

_____

2.
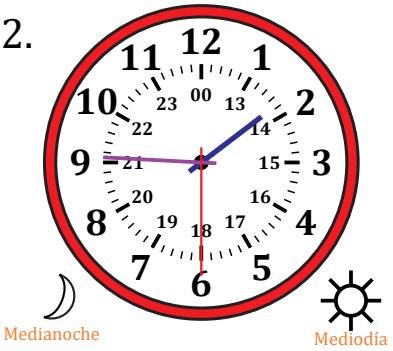

_____

3.
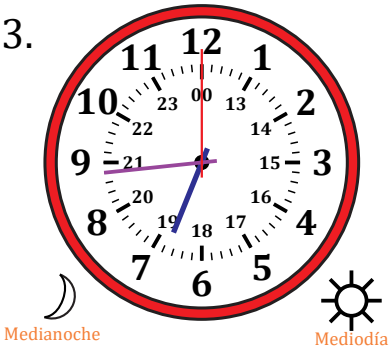

_____

4.
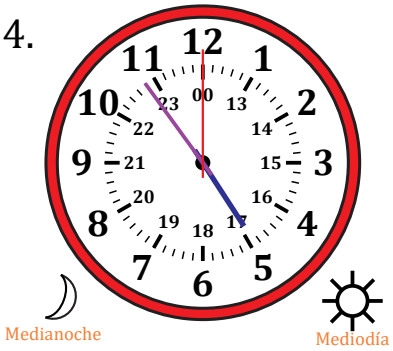

_____

5.
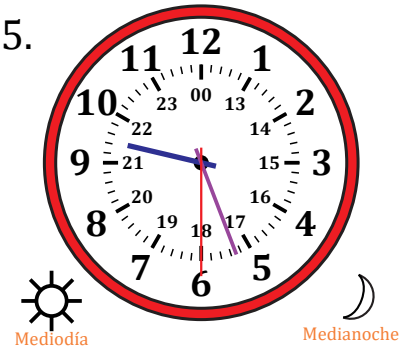

_____

6.
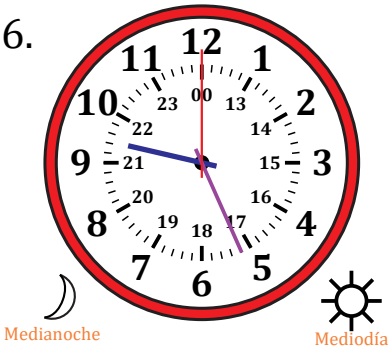

_____

7.
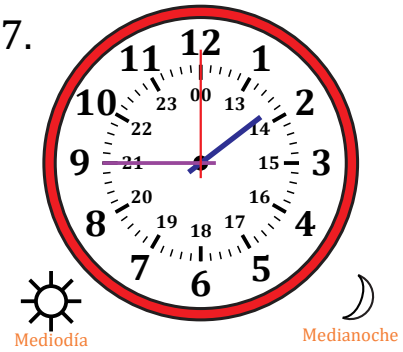

_____

8.
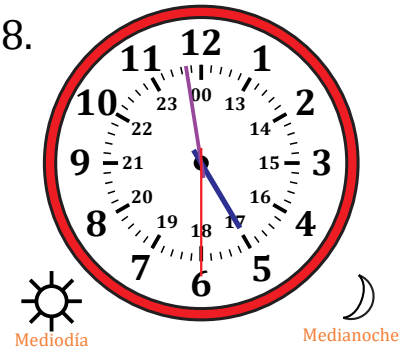

_____

9.
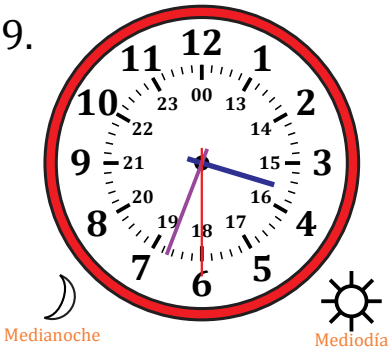

_____

10.
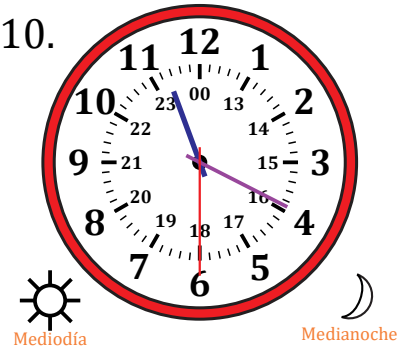

_____

11.
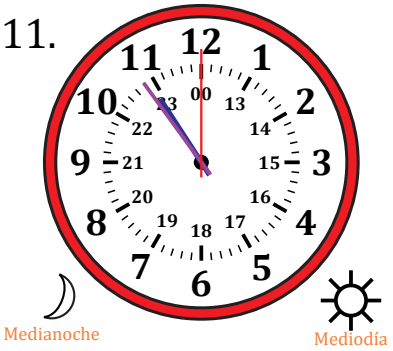

_____

12.
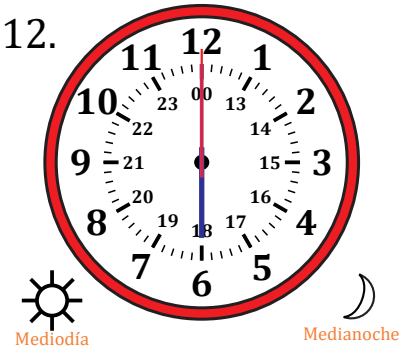

_____

Leer la Hora en Relojes Analógicos (J) Respuestas

Nombre: _____ Fecha: _____

Lea cada hora y escríbala en el espacio debajo del reloj.

1.
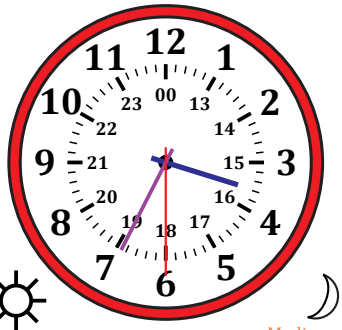

15:34:30

2.
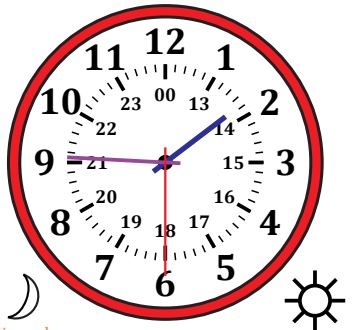

01:45:30

3.
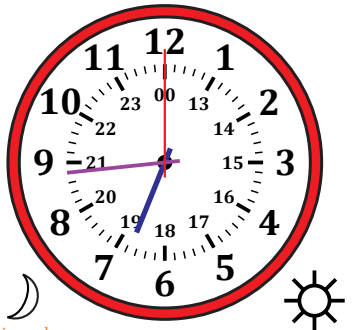

06:44:00

4.
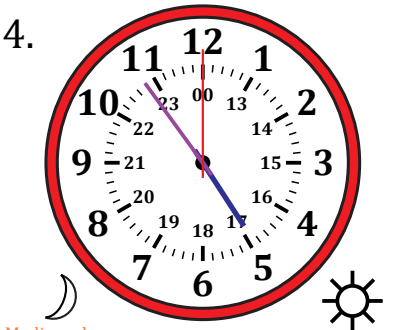

04:54:00

5.
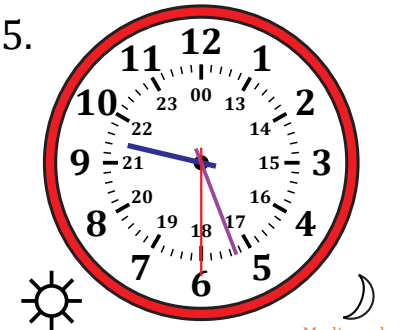

21:26:30

6.
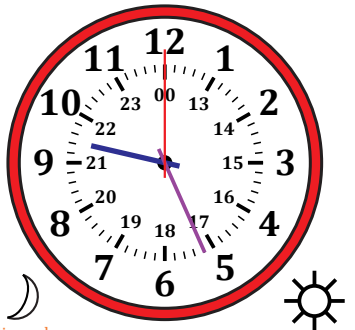

09:26:00

7.
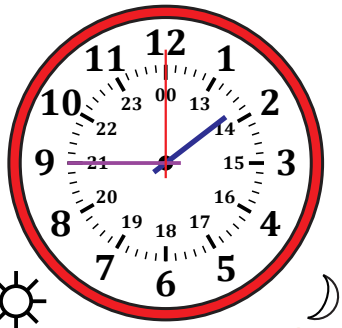

13:45:00

8.
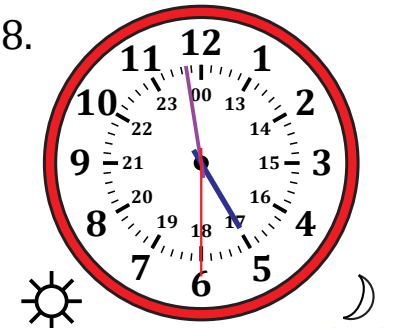

16:58:30

9.
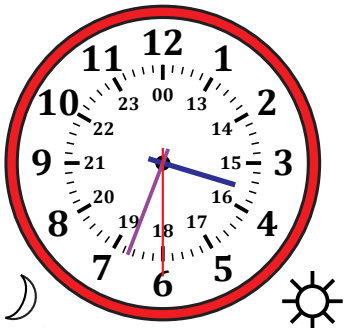

03:33:30

10.
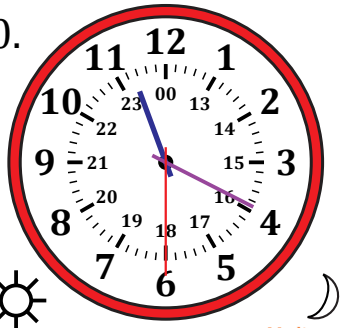

23:19:30

11.
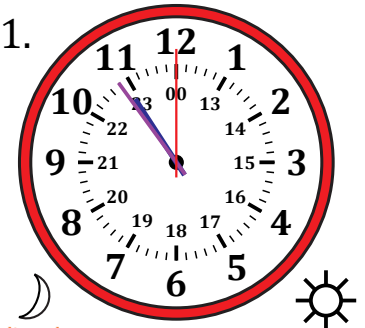

10:54:00

12.
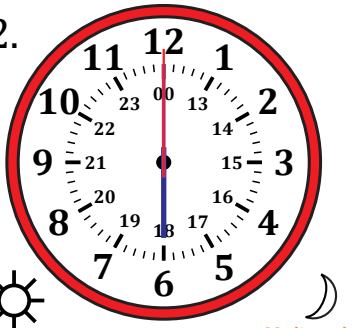

18:00:00