Leer la Hora en Relojes Analógicos (B)

Nombre: _____ Fecha: _____

Lea cada hora y escríbala en el espacio debajo del reloj.

1.

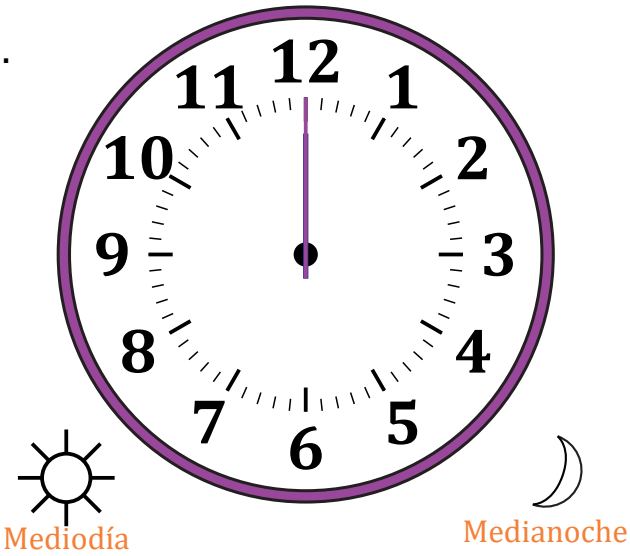

_____

2.

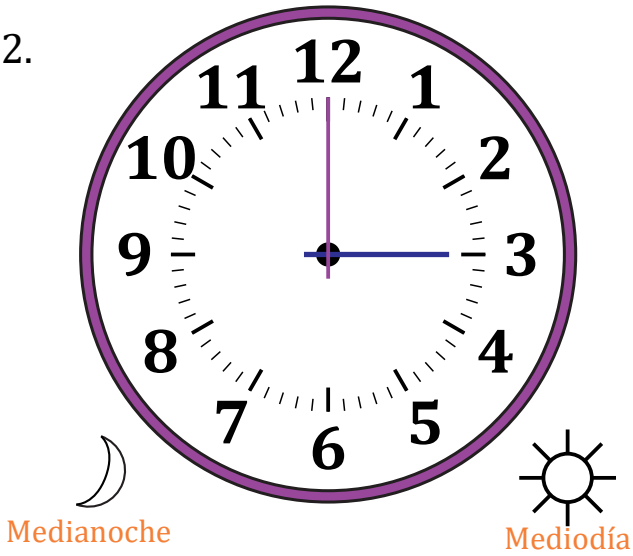

_____

3.

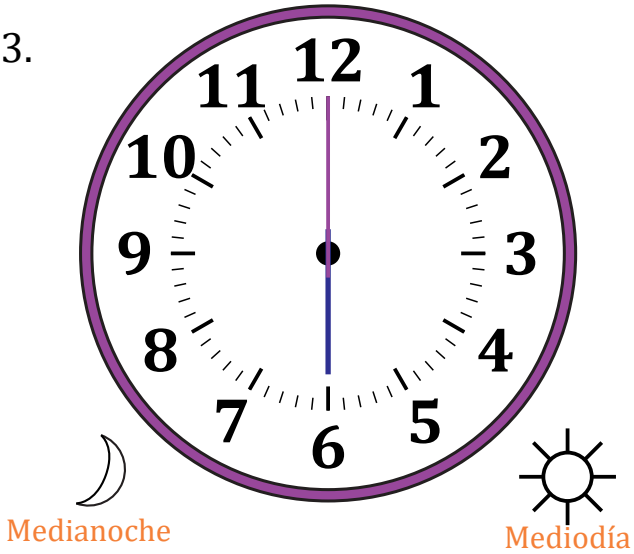

_____

4.

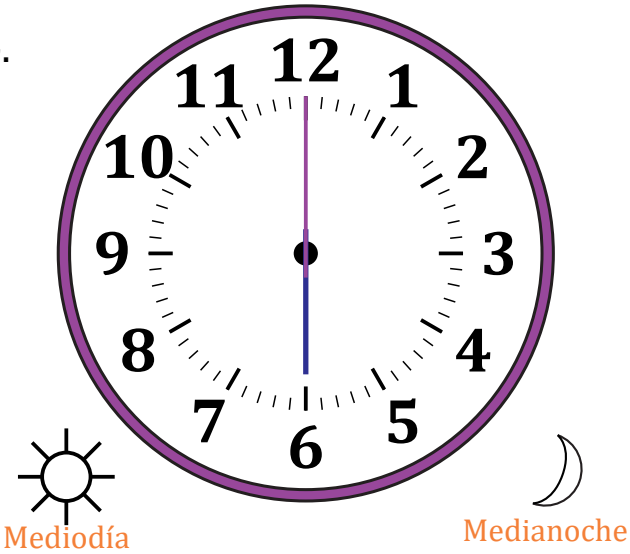

_____

Leer la Hora en Relojes Analógicos (B) Respuestas

Nombre: _____ Fecha: _____

Lea cada hora y escríbala en el espacio debajo del reloj.

1.

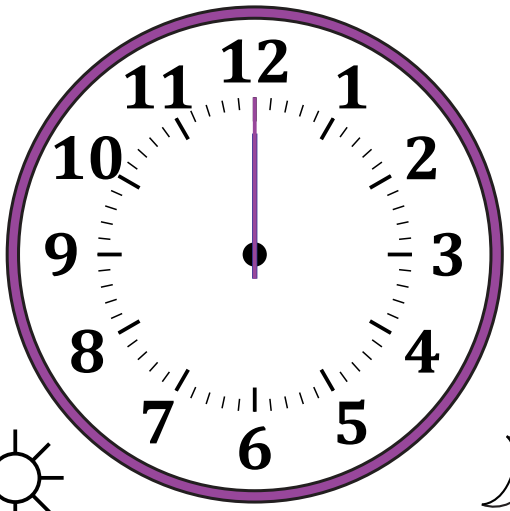

Mediodía Medianoche

12:00 PM

2.

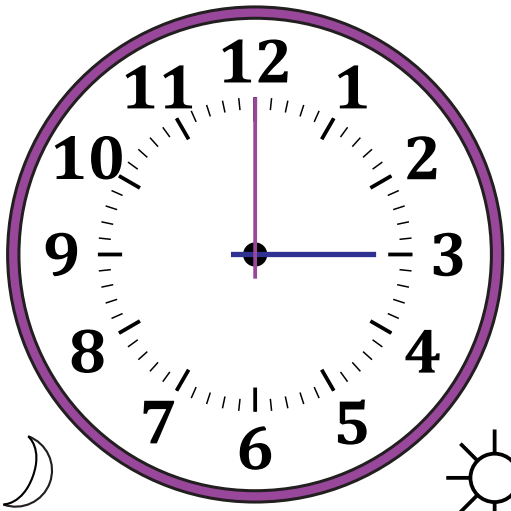

Medianoche Mediodía

3:00 AM

3.

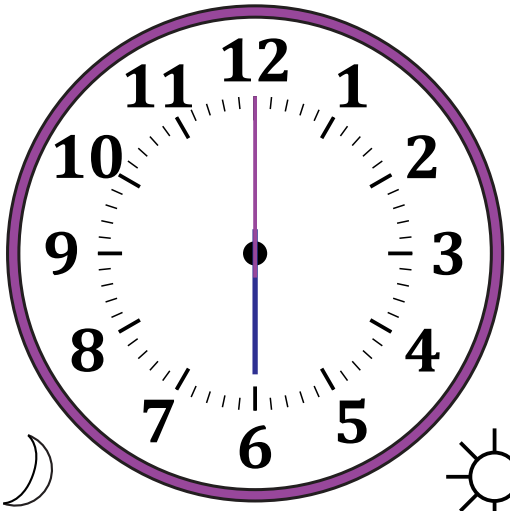

Medianoche Mediodía

6:00 AM

4.

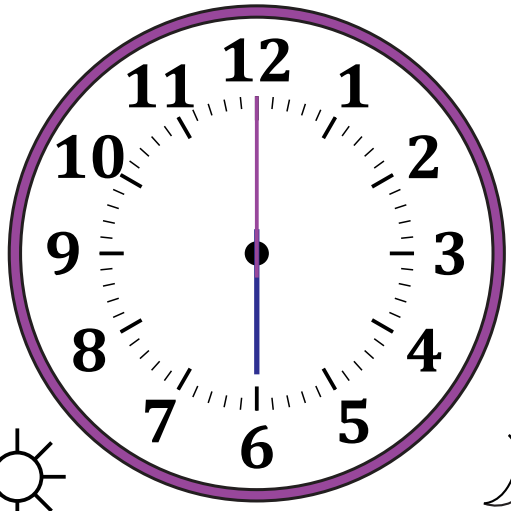

Mediodía Medianoche

6:00 PM