







Leer la Hora en Relojes Analógicos (D)




Nombre: _____




Fecha: _____

Lea cada hora y escríbala en el espacio debajo del reloj.



1.   Mediodía  Medianoche




2.   Medianoche  Mediodía




3.   Mediodía  Medianoche




4.   Mediodía  Medianoche

5.   Medianoche  Mediodía




6.   Medianoche  Mediodía

7.   Mediodía  Medianoche

8.   Mediodía  Medianoche

9.   Medianoche  Mediodía

10.   Medianoche  Mediodía

11.   Mediodía  Medianoche

12.   Medianoche  Mediodía

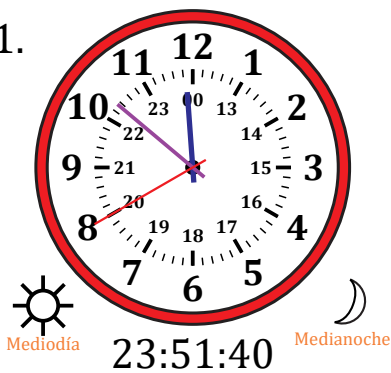
Leer la Hora en Relojes Analógicos (D) Respuestas

Nombre: _____

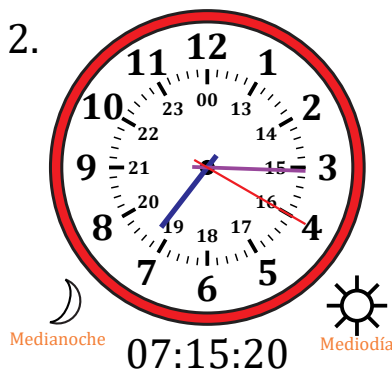
Fecha: _____

Lea cada hora y escríbala en el espacio debajo del reloj.

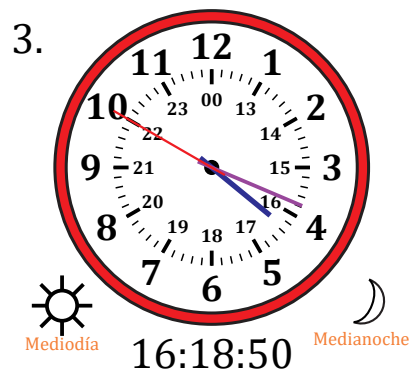
1.




2.



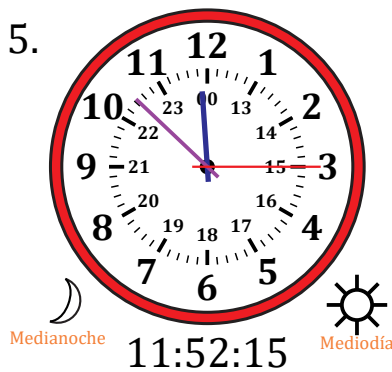
3.




4.



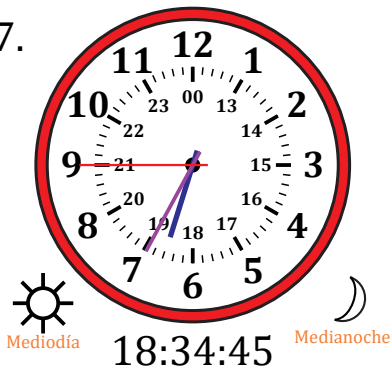
5.



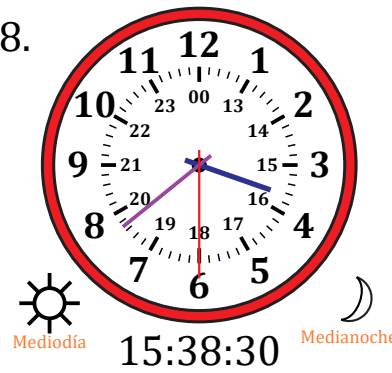
6.



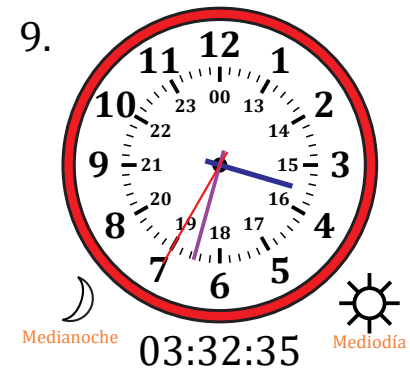
7.



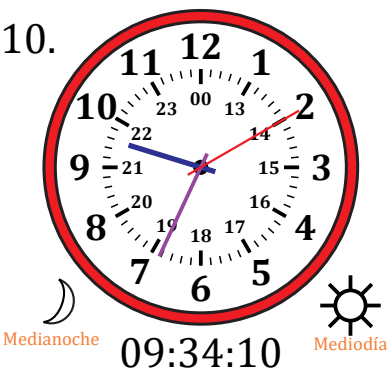
8.



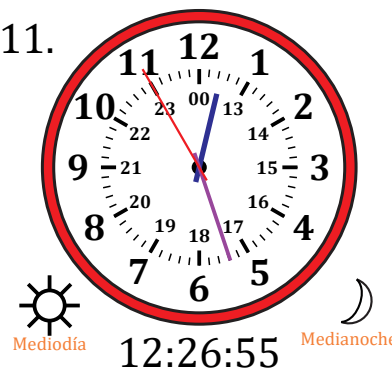
9.



10.



11.



12.

