Leer la Hora en Relojes Analógicos (G)

Nombre: _____ Fecha: _____

Lea cada hora y escríbala en el espacio debajo del reloj.

1.
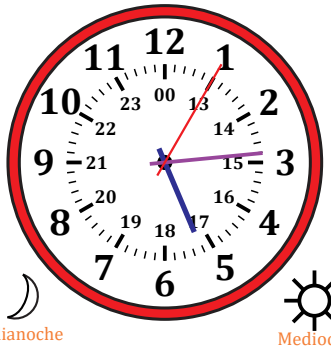

_____

2.
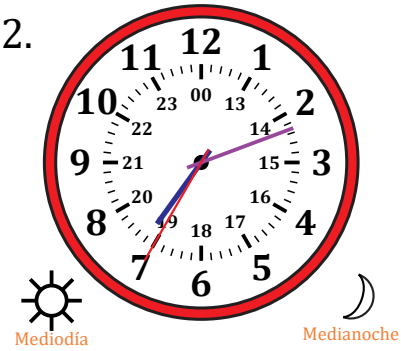

_____

3.
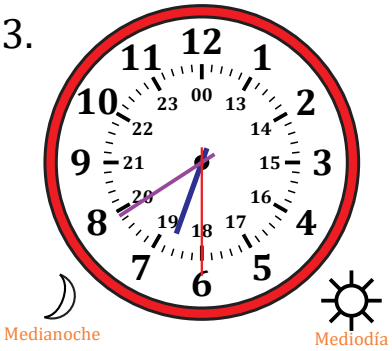

_____

4.
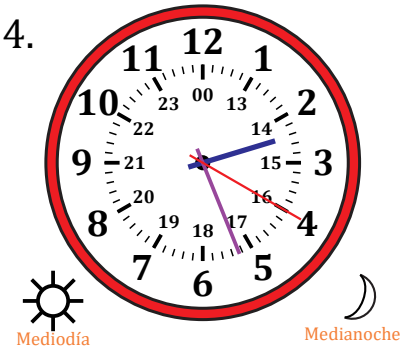

_____

5.
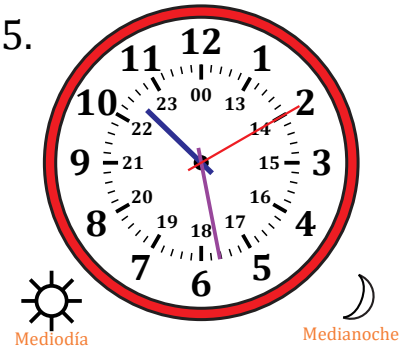

_____

6.
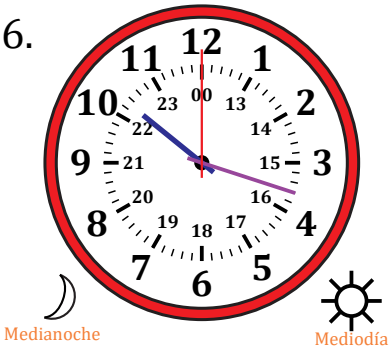

_____

7.
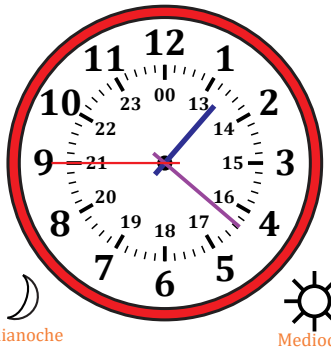

_____

8.
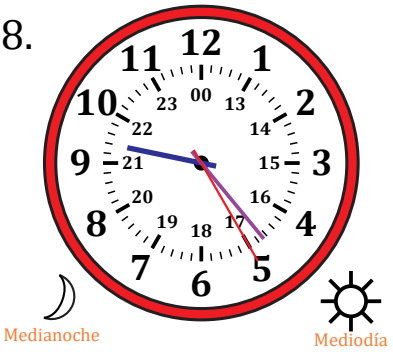

_____

9.
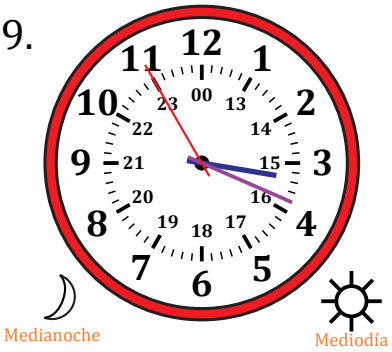

_____

10.
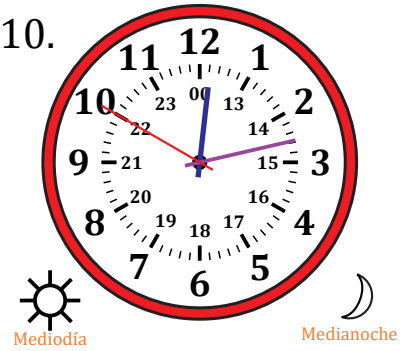

_____

11.
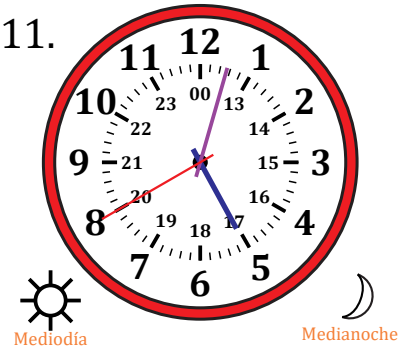

_____

12.
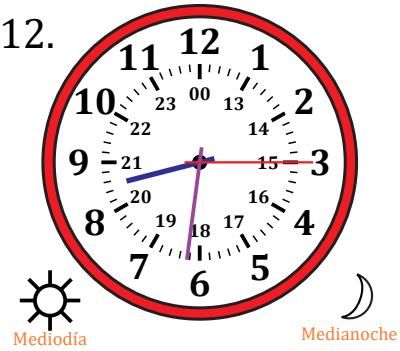

_____

Leer la Hora en Relojes Analógicos (G) Respuestas

Nombre: _____ Fecha: _____

Lea cada hora y escríbala en el espacio debajo del reloj.

1. 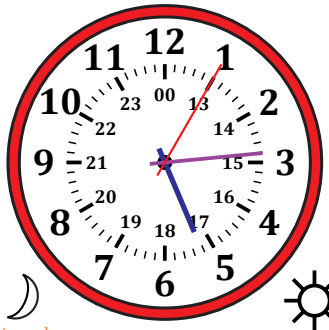

05:14:05

2. 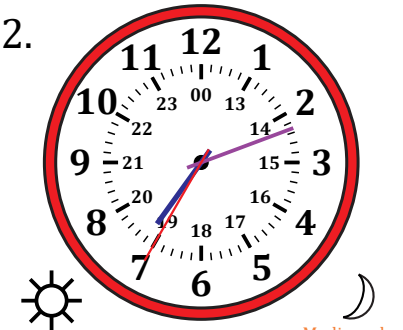

19:11:35

3. 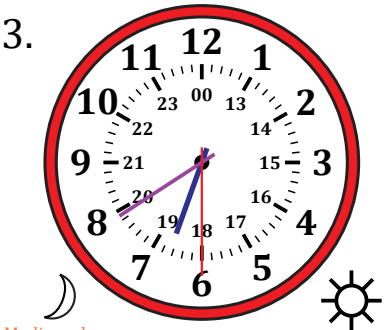

06:39:30

4. 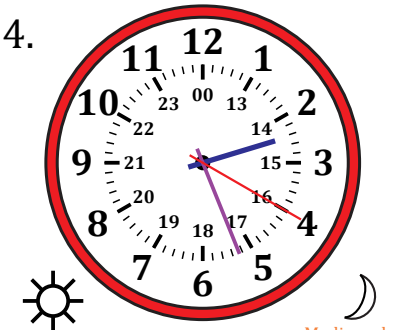

14:26:20

5. 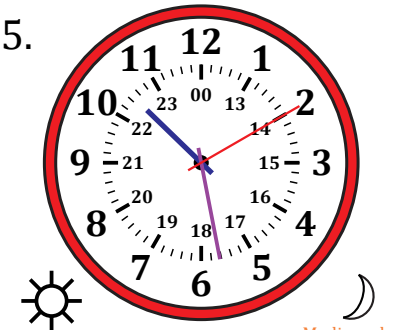

22:28:10

6. 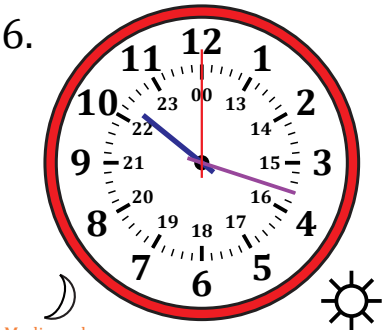

10:18:00

7. 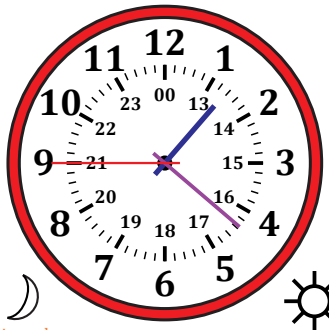

01:21:45

8. 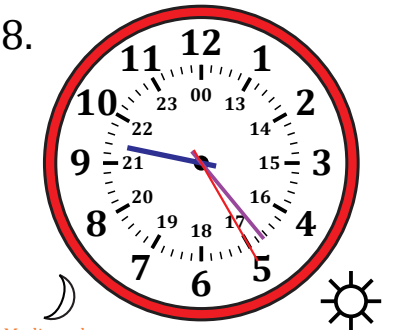

09:23:25

9. 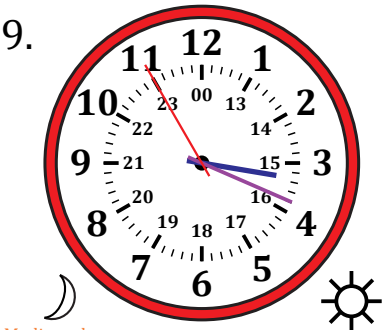

03:18:55

10. 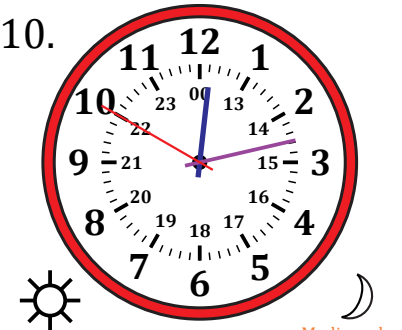

12:12:50

11. 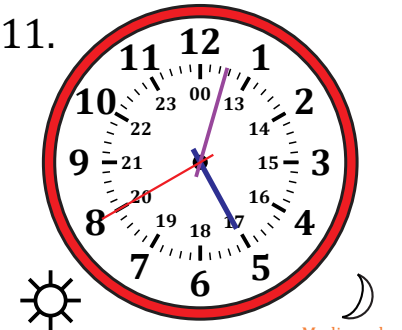

17:02:40

12. 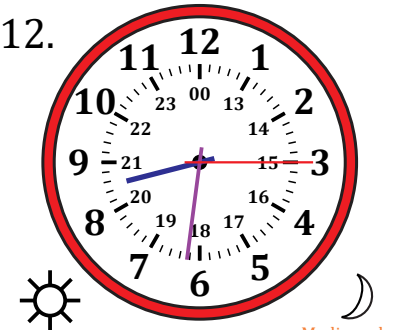

20:31:15